GK-M1-Lesson 22

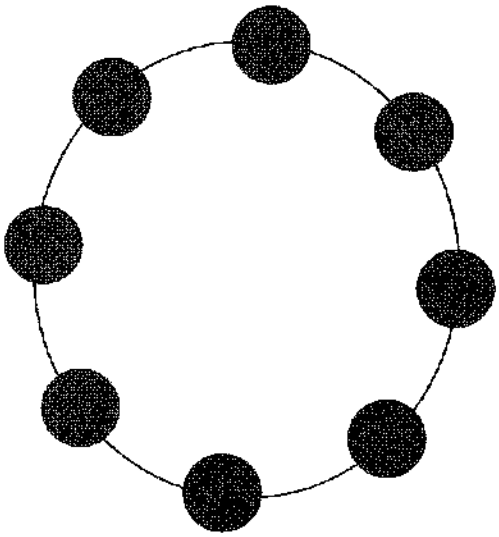

Draw 8 beads around the circle.

How did you count? What is your strategy?

This path shows how I counted the stars. How did you count?

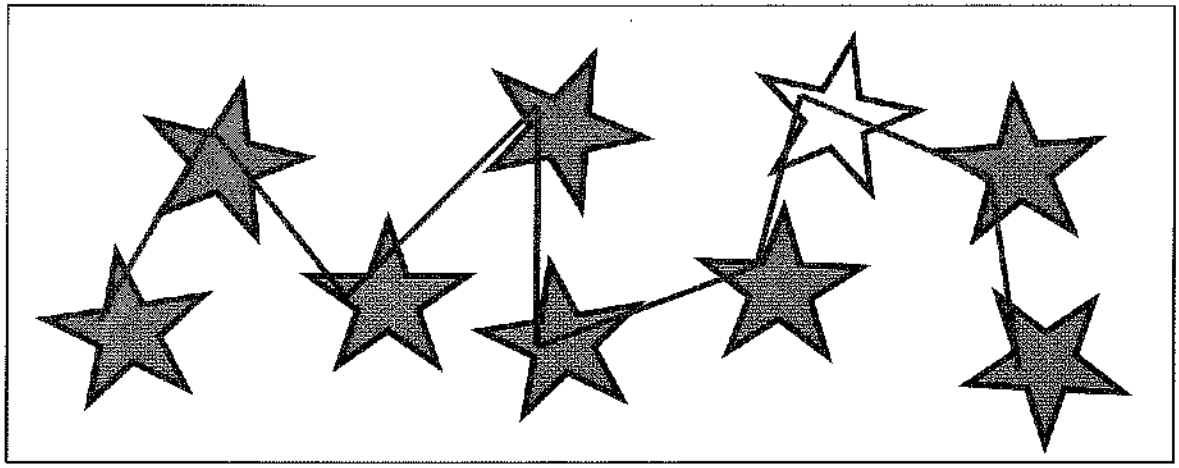

Color 8. Draw a line to show your counting path.

Lesson 22: Arrange and strategize to count 8 beans in circular (around a cup) and scattered configurations. Write numeral 8. Find a path through the scattered set, and compare paths with a partner.

©2016 Great Minds. eureka-math.org
GK-M1-HWH-1.3.1-06.2016

EUREKA MATH

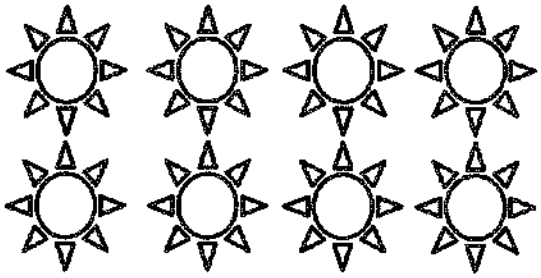

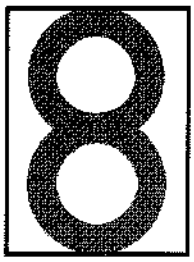

Count how many. Write the number in the box

I can write 8. Make an S, and do not stop. Go right back up, and an 8 you've got!

©2016 Great Minds. eureka-math.org
GK-M1-HWH-1.3.1-06.2016