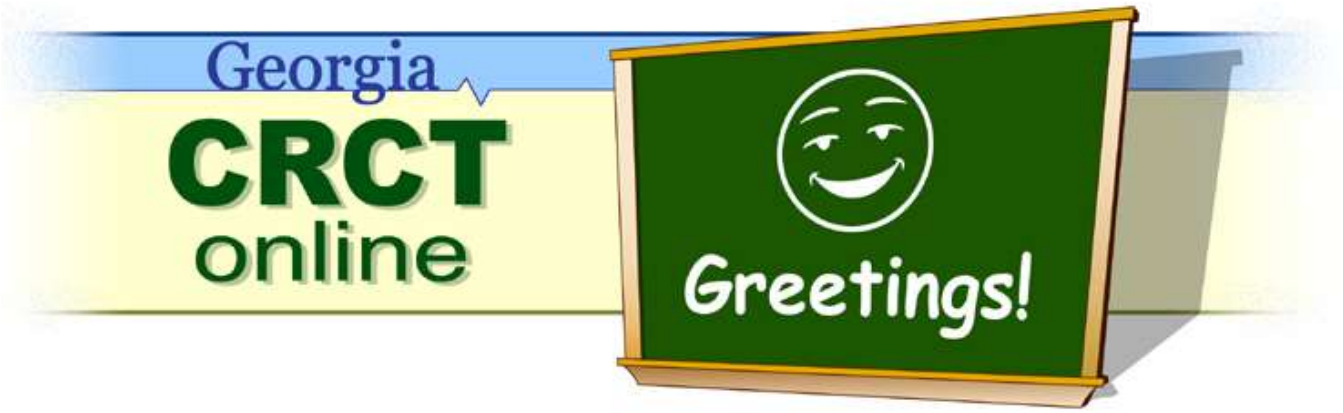


# First Grade Math Quiz 2

First Grade Mathematics
Quiz

Gloria Phelps

Name: _____ Date: _____

## Instructions:

Copyright ©2000-2002 Measured Progress, All Rights Reserved

**Name:** _____ **Quiz:** **First Grade Math Quiz 2**

**Date:** _____ **Teacher:** **Gloria Phelps**

---

1.

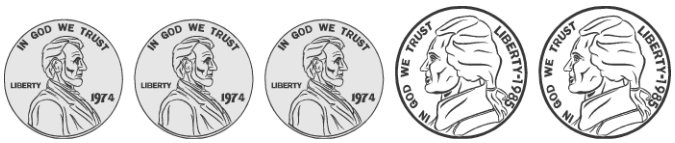

How much are these coins worth?

A. 5¢
B. 13¢
C. 23¢

---

2. Which of these is used to measure time?

A. minutes
B. pounds
C. yards

---

3.

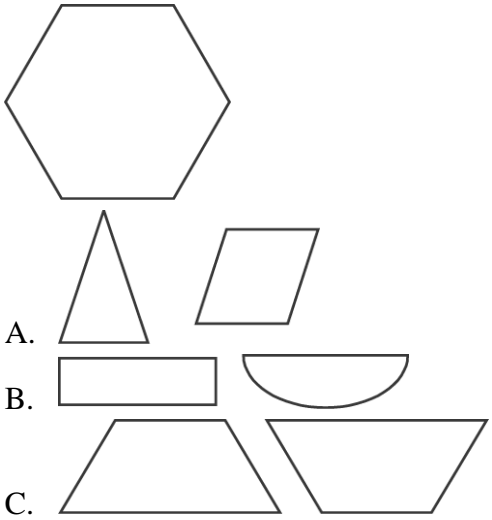

Which shapes can be put together to form this figure?

---

**Name:** _____ **Quiz:** **First Grade Math Quiz 2**

**Date:** _____ **Teacher:** **Gloria Phelps**

---

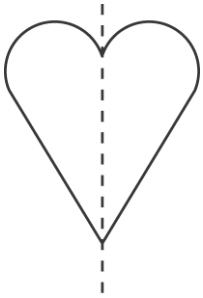

Look at the shape below.

4. What would it look like if it were folded in half?

A. 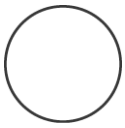

B. 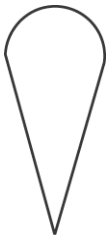

C. 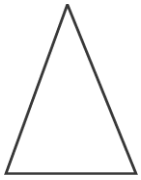

---

**Name:** _____ **Quiz:** **First Grade Math Quiz 2**

**Date:** _____ **Teacher:** **Gloria Phelps**

---

5. Which set of coins is worth $0.35?

A. 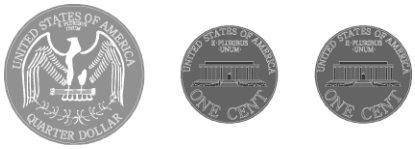


B. 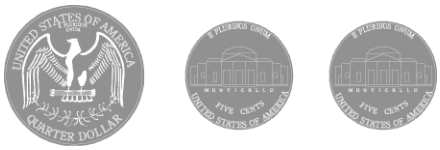


C. 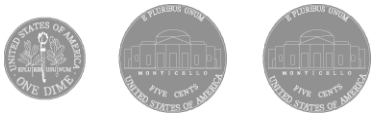


---

6.

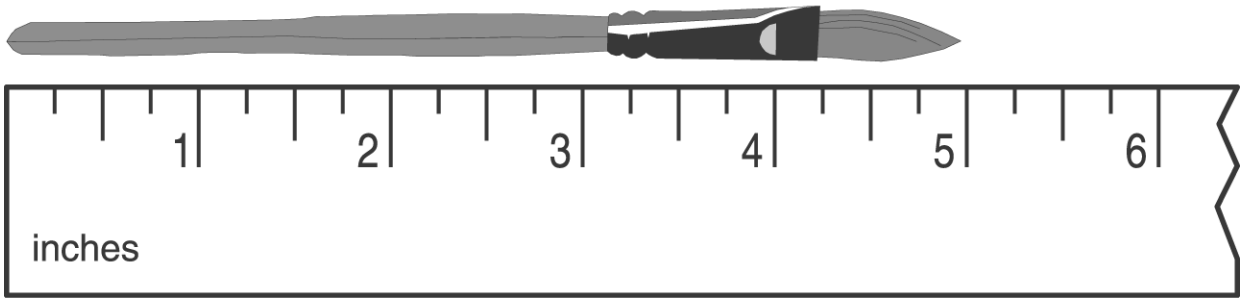

About how long is this paintbrush?

A. 4 inches
B. 5 inches
C. 6 inches

---

**Name:** _____ **Quiz:** **First Grade Math Quiz 2**

**Date:** _____ **Teacher:** **Gloria Phelps**

---

7.

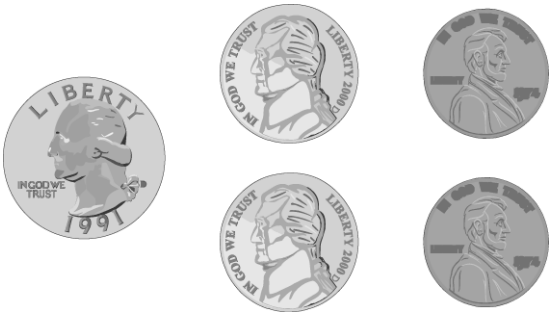

How much money is shown below?

A. 35¢
B. 37¢
C. 47¢

---

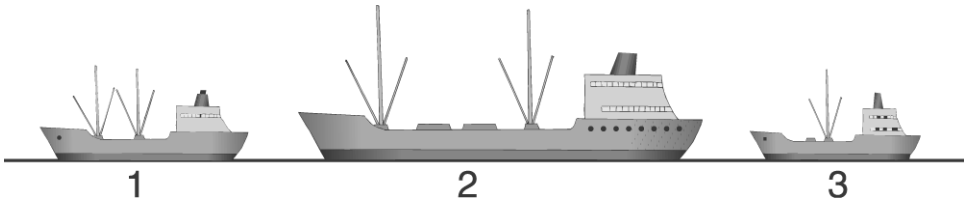

Look at the picture of three boats below.

8. Which boat is smallest?

A. boat 1
B. boat 2
C. boat 3

---

**Name:** _____ **Quiz:** **First Grade Math Quiz 2**

**Date:** _____ **Teacher:** **Gloria Phelps**

---

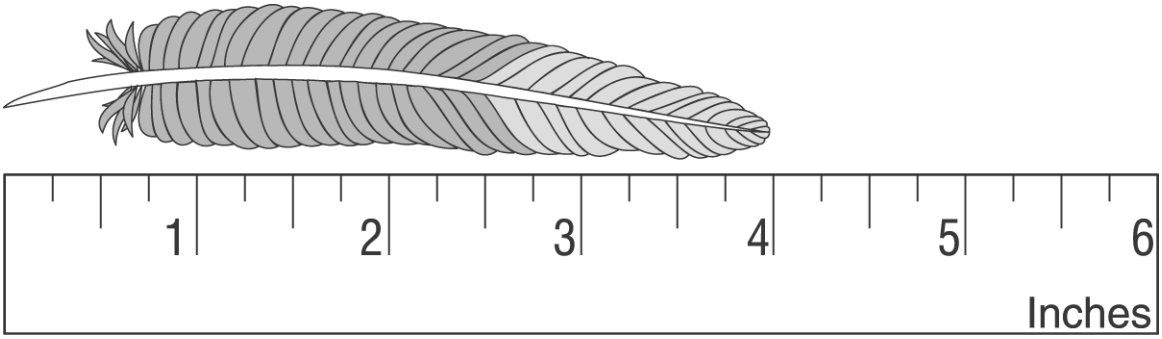

*Use the drawing below to answer question 9.*

9. About how long is this feather?

   A. 2 inches
   B. 3 inches
   C. 4 inches

---

10. Which holds the most water?

   A. a bathtub
   B. a watering can
   C. a teacup

---

**Name:** _____ **Quiz:** **First Grade Math Quiz 2**

**Date:** _____ **Teacher:** **Gloria Phelps**

---

11.

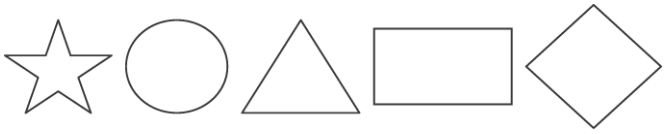

What shape is between the circle and the rectangle?

A. 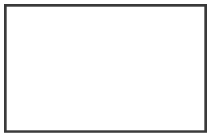

B. 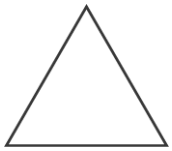

C. 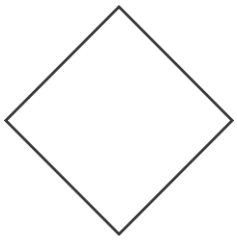

---

**Name:** _____ **Quiz:** First Grade Math Quiz 2

**Date:** _____ **Teacher:** Gloria Phelps

---

12. Which weighs the most?

A. 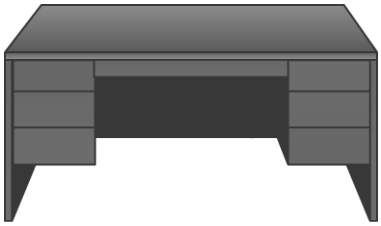

B. 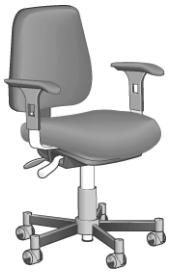

C. 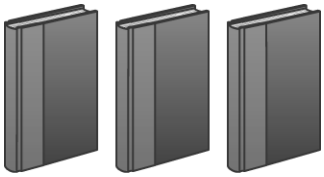

---

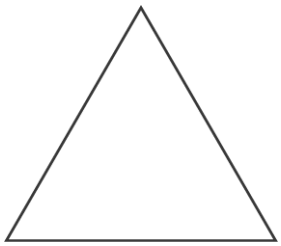

Look at the shape below.

13. What is the shape?

A. triangle
B. square
C. rectangle

---

**Name:** _____ **Quiz:** First Grade Math Quiz 2

**Date:** _____ **Teacher:** Gloria Phelps

---

14.

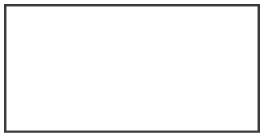

Look at the shape below.

Which two shapes below can be put together to make this shape?

A. 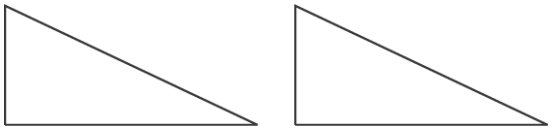

B. 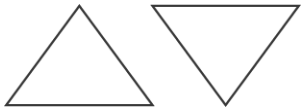

C. 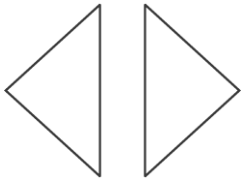

---

15.

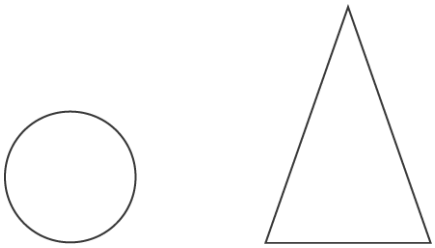

The circle is _____ the triangle.

A. smaller than
B. larger than
C. equal to

---