Lesson 6: Compose and Decompose Shapes

Cool Down: Look for Equal Parts

1.

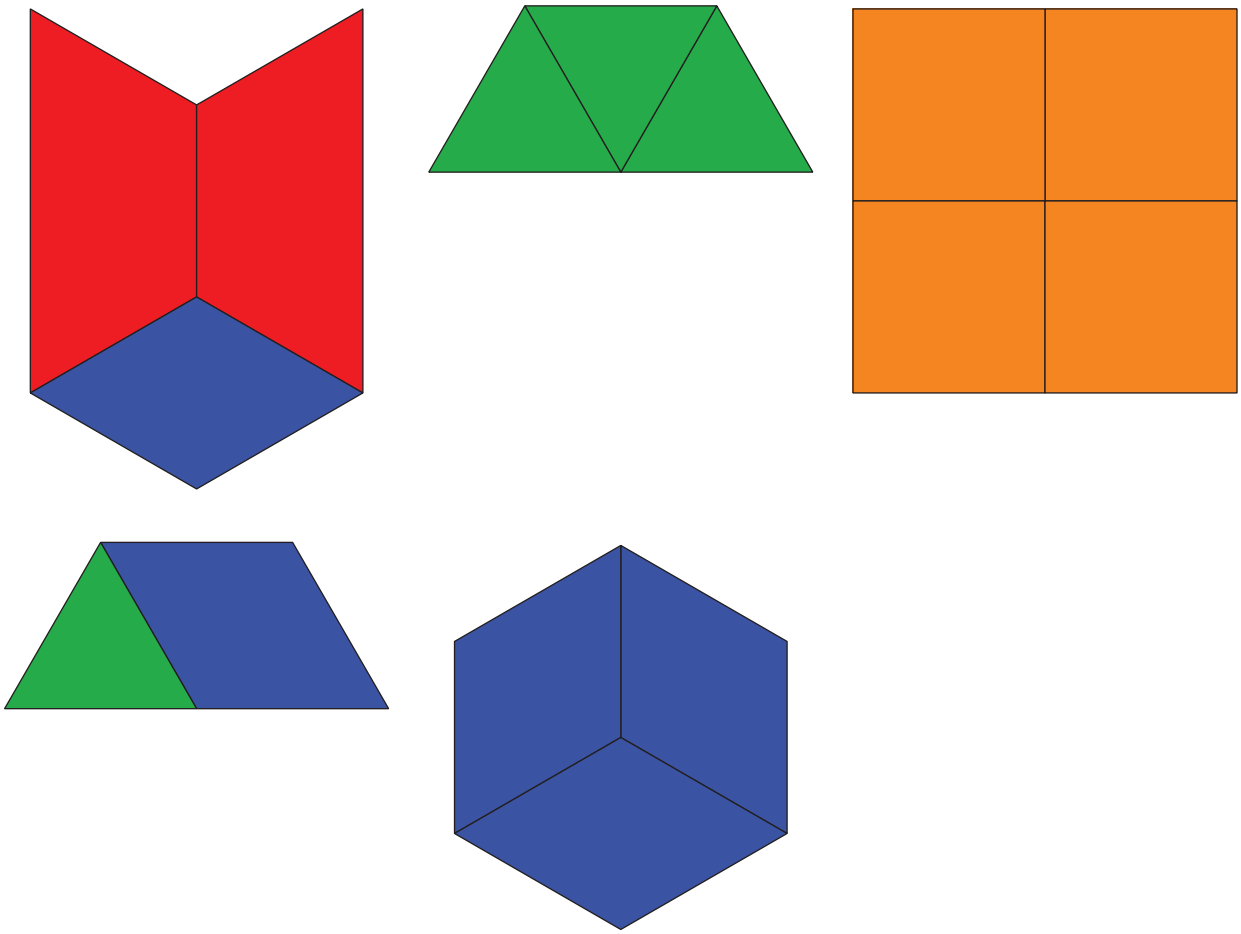

Circle the shapes that are composed of equal-sized smaller shapes.

2. Choose 1 shape that you circled and describe the shapes that compose it.

The _____ is made up of _____.