1.

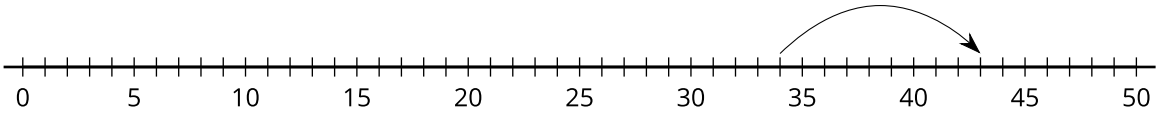

Which of the following expressions matches the number line?

   A. 34 – 9

   B. 34 + 9

   C. 34 + 43

   D. 43 – 9

2. What number makes each equation true? Represent your thinking on the number line.

   a.

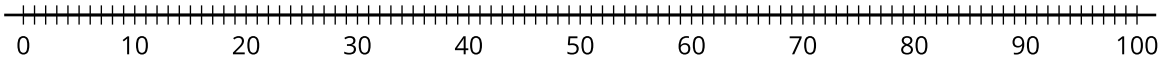

29 + 39 = ?

   b.

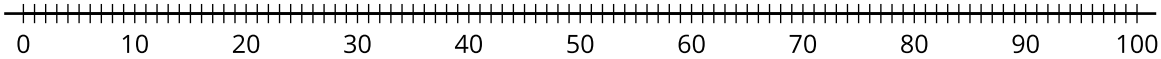

95 – 19 = ?

3. Mai created a bracelet that was 17 cm long. She made a necklace that was 38 cm longer. How long was the necklace?

   a. Write an equation to represent the problem with a ? for the unknown.

   b. Solve the problem.

   c.

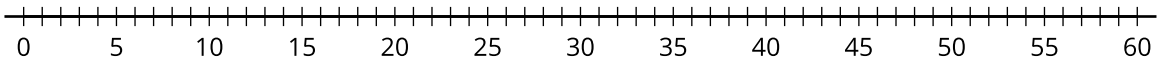

Represent your thinking on the number line.