Barnett Educational

5 x 4___ = ___ ___5

What digits could fill the blanks?

Barnett Educational

Prove that 0.1 is larger than 0.01

Barnett Educational

44 + _____ = 74 + _____

What numbers could fill the blanks?

Barnett Educational

Kat sold ice blocks for $4 and smoothies for $3.50 at the school market day.

If she made over $300 in total sales, how many of each product might Kat have sold?

Barnett Educational

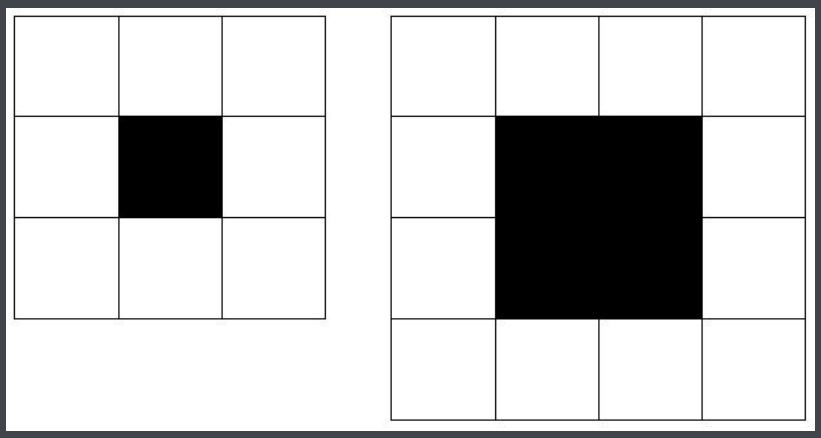

What do you notice in this pattern?

Barnett Educational

How many shoe boxes do you think it would take to entirely fill the inside of your classroom?

Barnett Educational

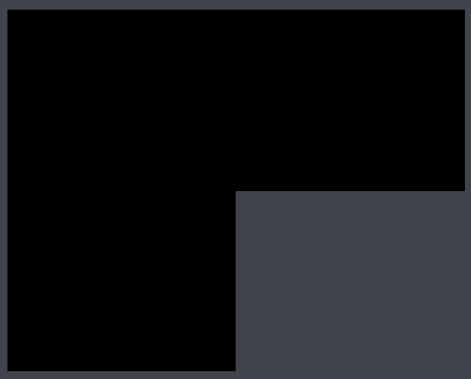

This is the outline of a pile of black cubes as if you were above it looking directly down.

What could this pile look like from a different perspective?