1st Grade Chapter 10

"Represent Data" Reteach Lessons 10.1-10.7

Name _____

Lesson 10.1
Reteach

COMMON CORE STANDARD MACC.1.MD.3.4
Represent and interpret data.

Read Picture Graphs

A **picture graph** uses pictures to show how many.
Count the in each row.

Snack We Like					
apple					
pretzel					

Each stands for 1 child who chose that snack.

There are 5 children who chose .

There are 3 children who chose .

Name _____

Lesson 10.2
Reteach

COMMON CORE STANDARD MACC.1.MD.3.4
Represent and interpret data.

Make Picture Graphs

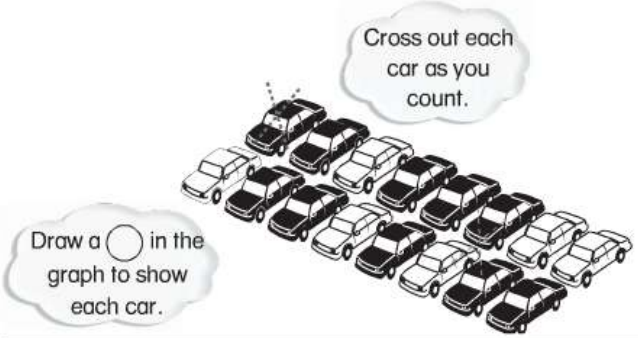

Are there more black cars or white cars?
Complete the picture graph to find out.

Black and White Cars										
black										
white										

Each ◯ stands for 1 car.

Name _____

Lesson 10.3
Reteach

COMMON CORE STANDARD MACC.1.MD.3.4
Represent and interpret data.

Read Bar Graphs

A **bar graph** uses a bar to show how many.

This graph shows 6 children chose 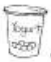 .

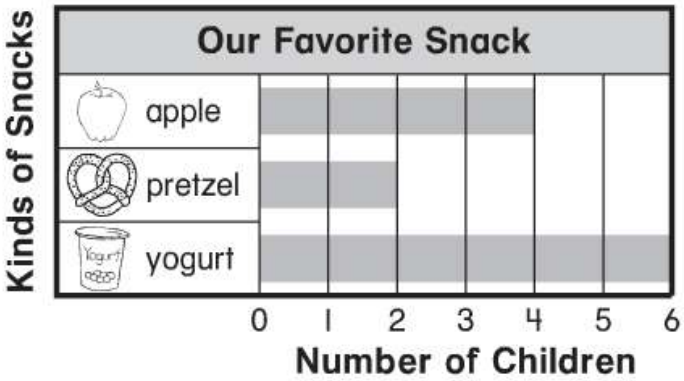

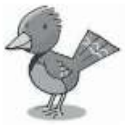

The longest bar shows the snack most children chose.

Name _____

Lesson 10.4
Reteach

COMMON CORE STANDARD MACC.1.MD.3.4
Represent and interpret data.

Make Bar Graphs

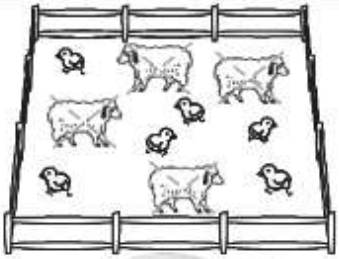

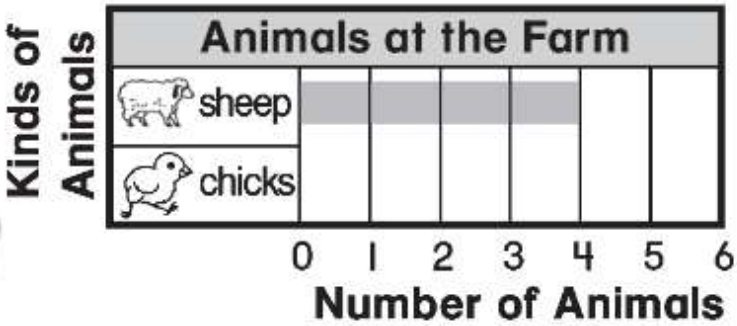

Make a bar graph to show each animal in the picture.

Cross out each animal as you show it in the graph.

Name _____

Lesson 10.5
Reteach

COMMON CORE STANDARD MACC.1.MD.3.4
Represent and interpret data.

Read Tally Charts

Some children named their favorite collections.
Each | stands for 1 child.
Each ~~||||~~ stands for 5 children.

Our Favorite Thing to Collect		Total
shells	1 2 3 4	4
stamps	5 6 7	7

More children like to collect stamps.

Name _____

Lesson 10.6
Reteach

COMMON CORE STANDARD MACC.1.MD.3.4
Represent and interpret data.

Make Tally Charts

The picture shows shapes.
Make a tally chart to show how many of each shape.

Cross out each shape as you count.

Shapes in the Picture		Total
circles		6
stars		3
triangles		8

Name _____

Lesson 10.7
Reteach

COMMON CORE STANDARD MACC.1.MD.3.4
Represent and interpret data.

Problem Solving • Represent Data

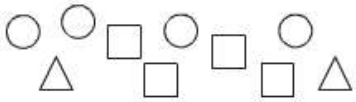

Ava has these beads to make a bracelet.
How can you find how many beads she has?

Unlock the Problem

What do I need to find?	What information do I need to use?
how many beads Ava has	the number of ○, △ and □ in the picture

Show how to solve the problem.

Color the first bar to show there are 4 circles.

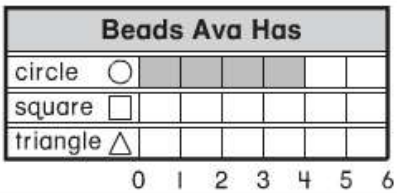