Name: _____

Unit 2 Assessment Review

Question #11

1.

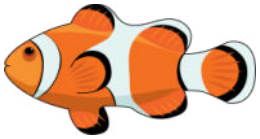

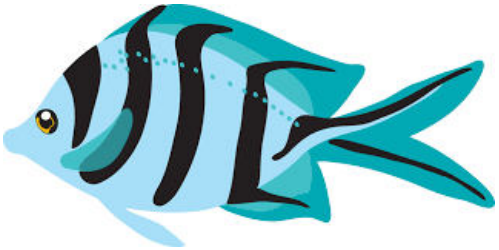

If the small fish is 4 inches long, about how long is the large fish? How do you know? Explain your thinking with a words, a multiplication equation and repeated addition equation.

2.

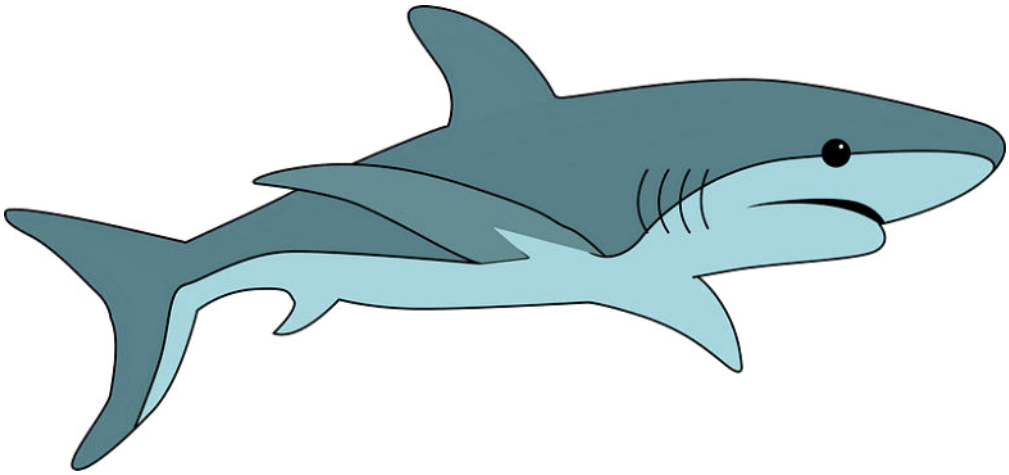

About how long is this shark?

3.

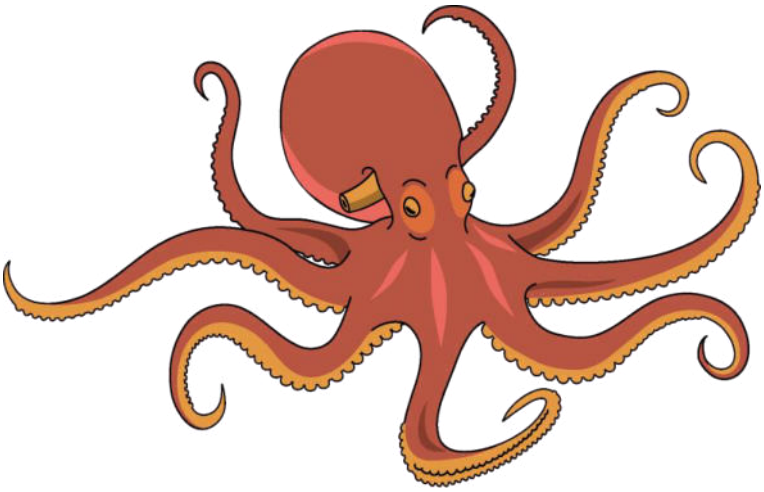

About how long is this octopus?

4.

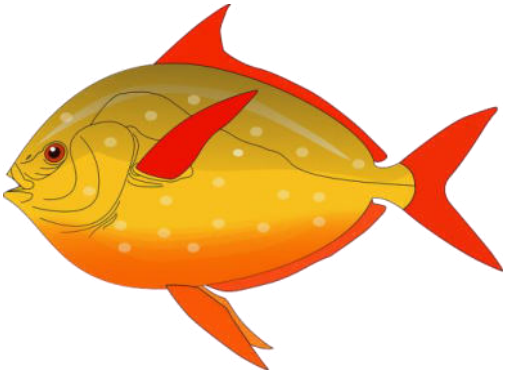

About how long is this fish?

Reference:

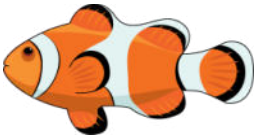

Unit 2 Assessment Review

Question #11

1.

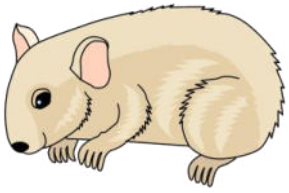

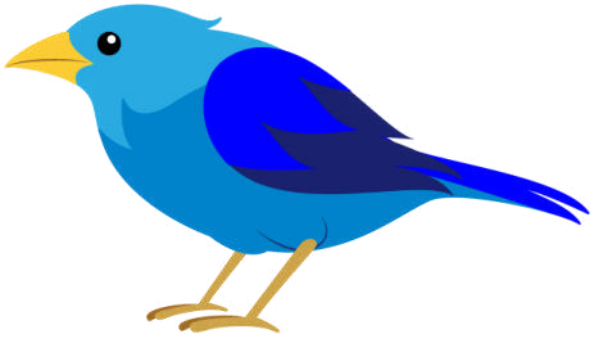

If the hamster is 6 inches long, about how long is the bird? How do you know? Explain your thinking with a words, a multiplication equation and repeated addition equation.

2.

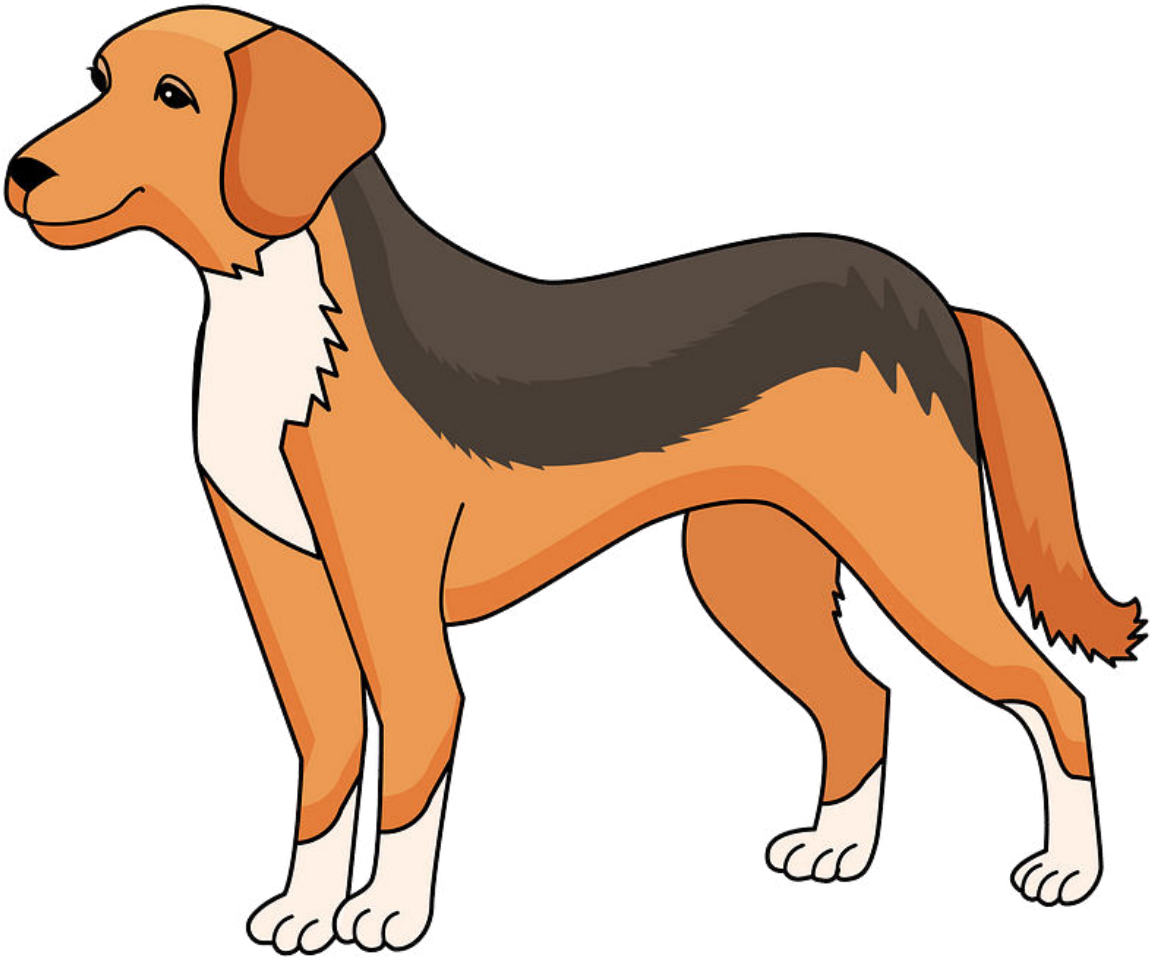

How about the dog?

3.

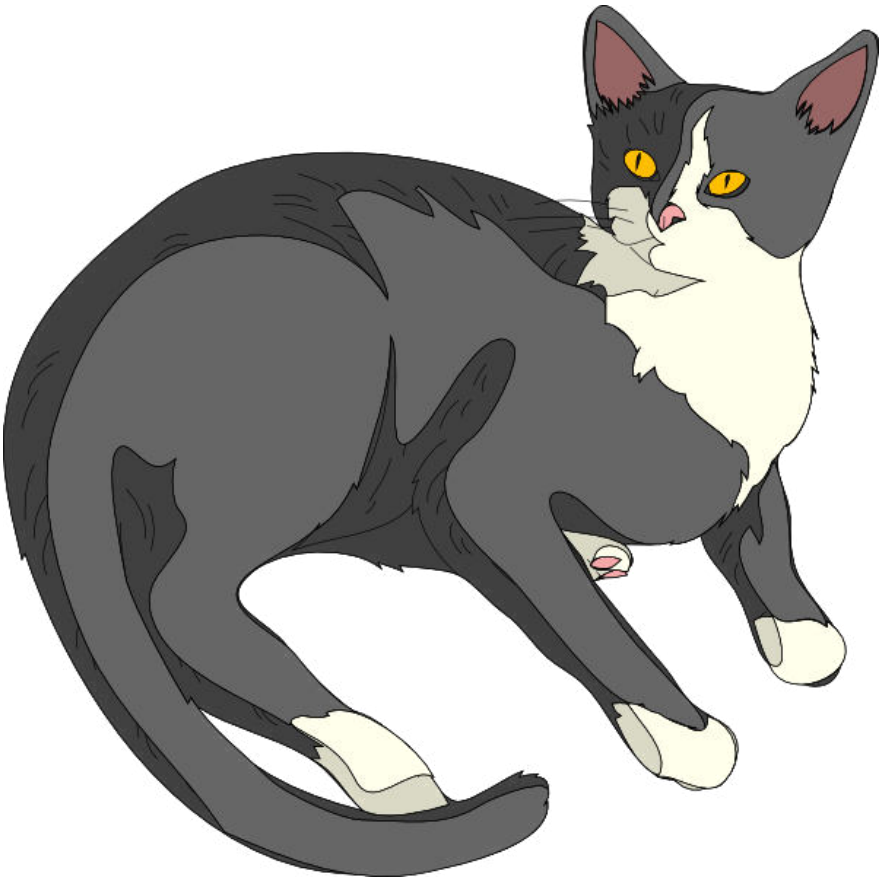

How about the cat?

Reference: 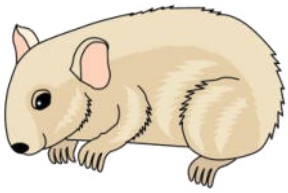