Time

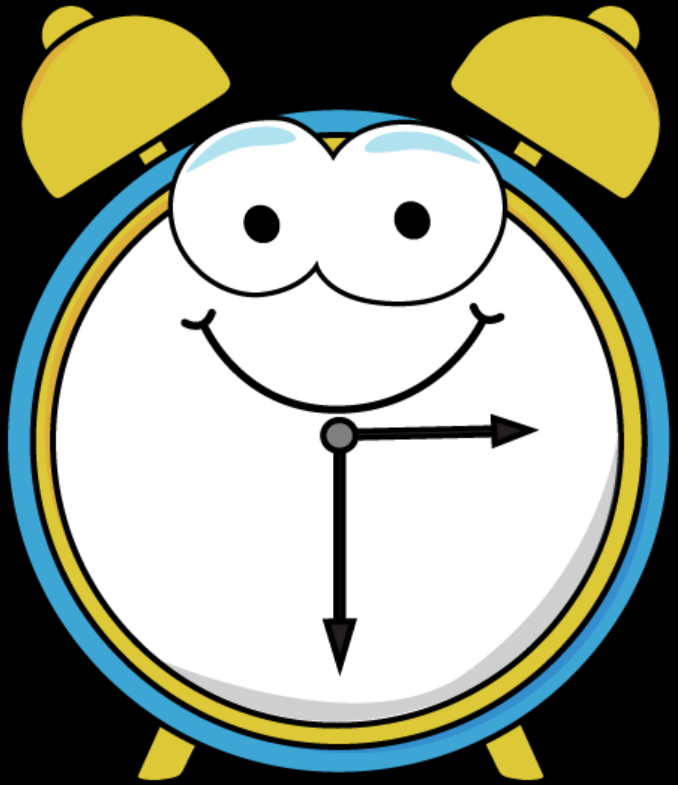

Same? Different?

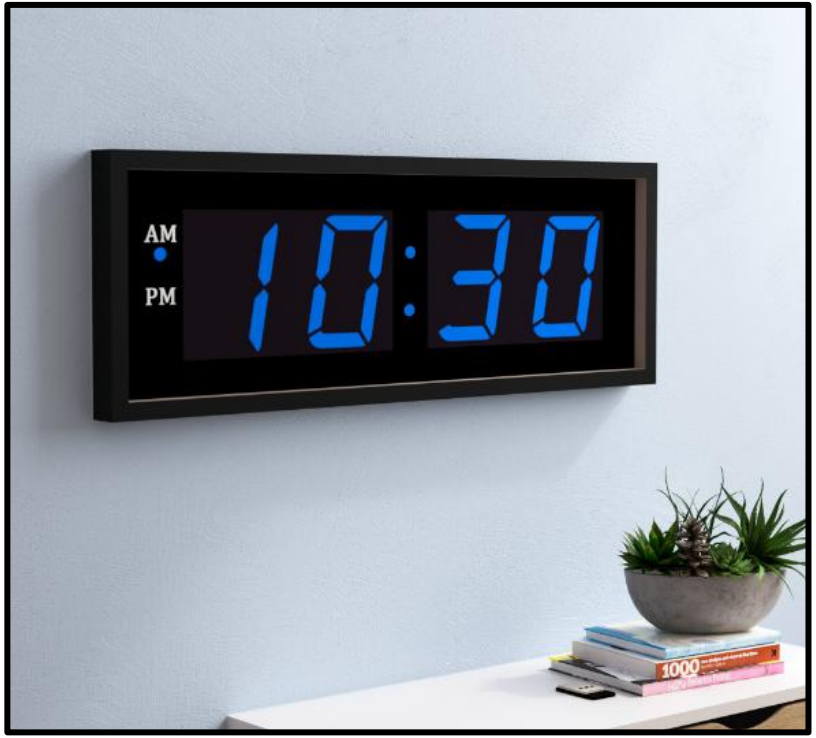

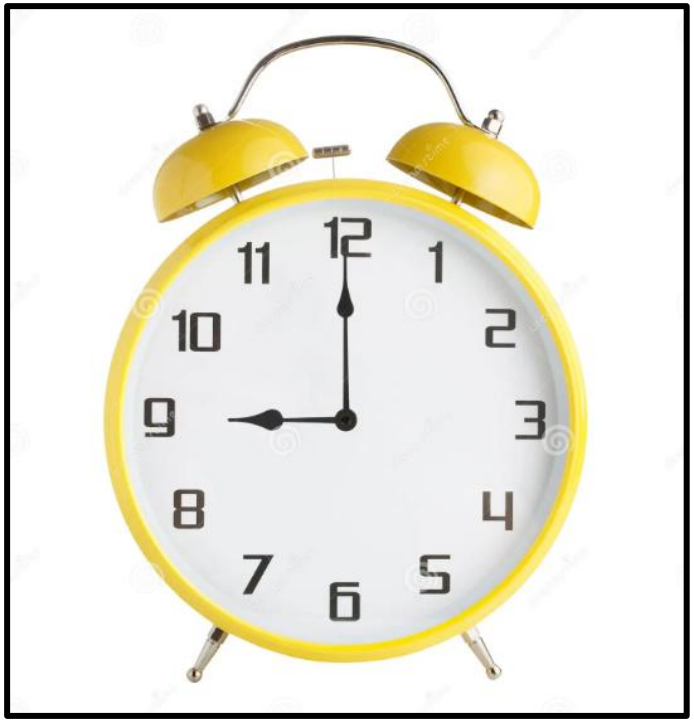

Same? Different?

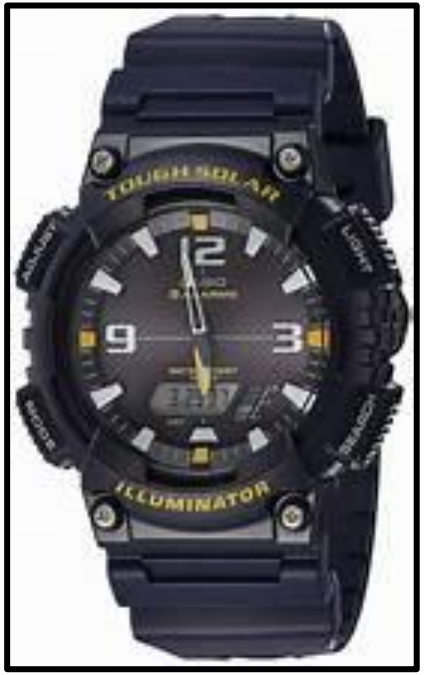

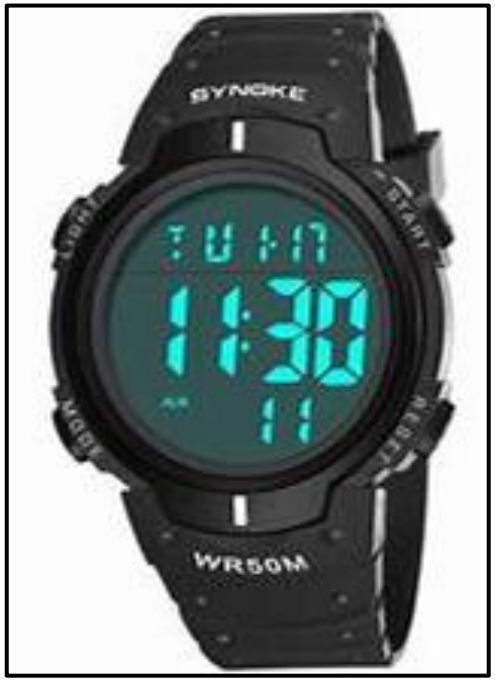

TASK

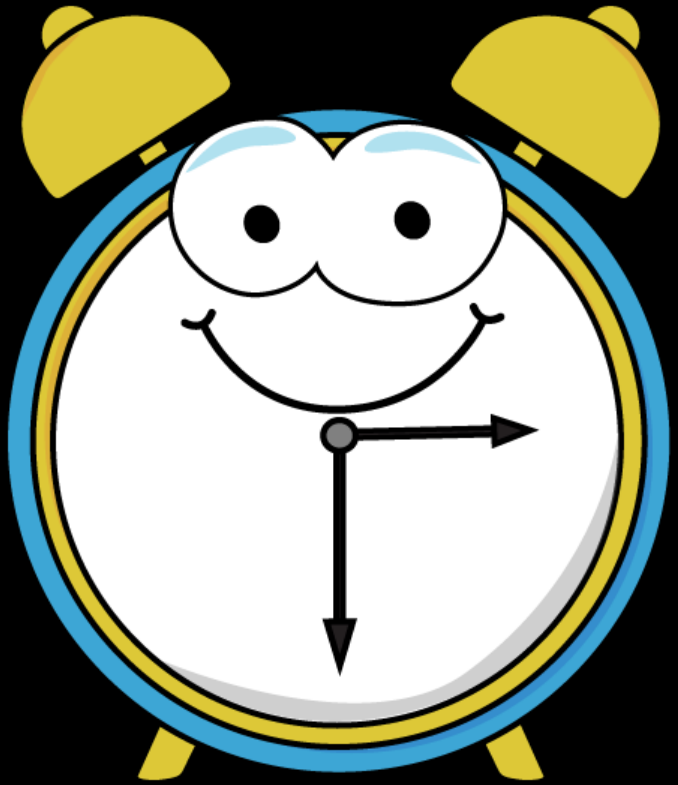

Let’s Read!

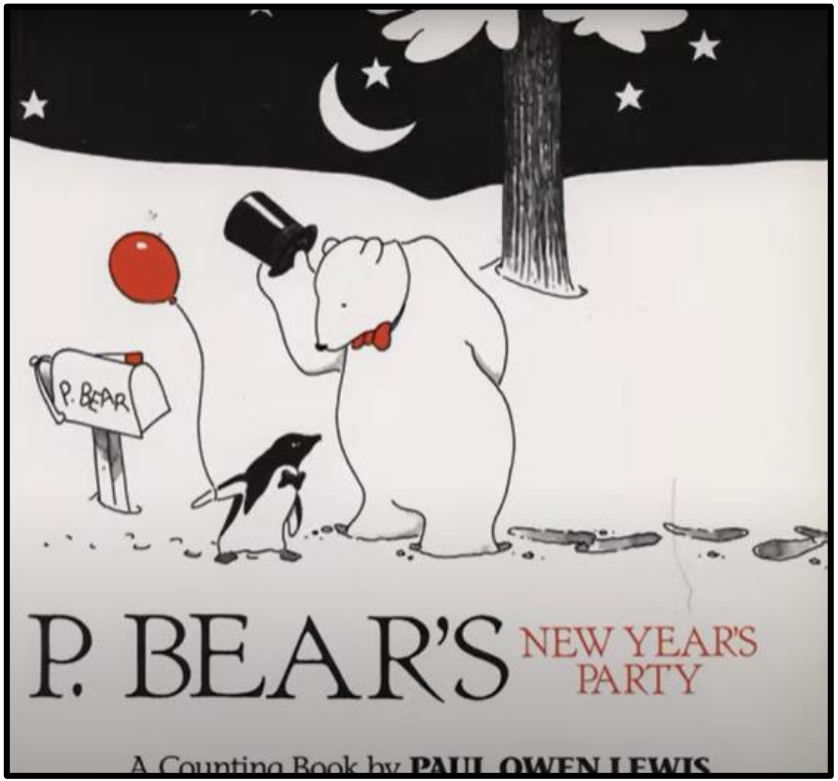
P. BEAR
P. BEAR'S
NEW YEAR'S PARTY
A Counting Book by PAUL OWEN LEWIS

Let's Think!

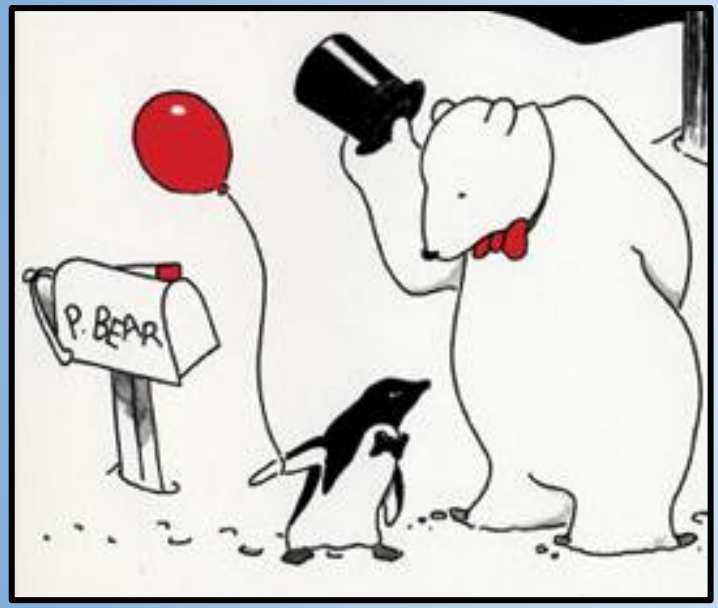

How many guests came to P.Bear's New Years Eve Party**?**

TASK

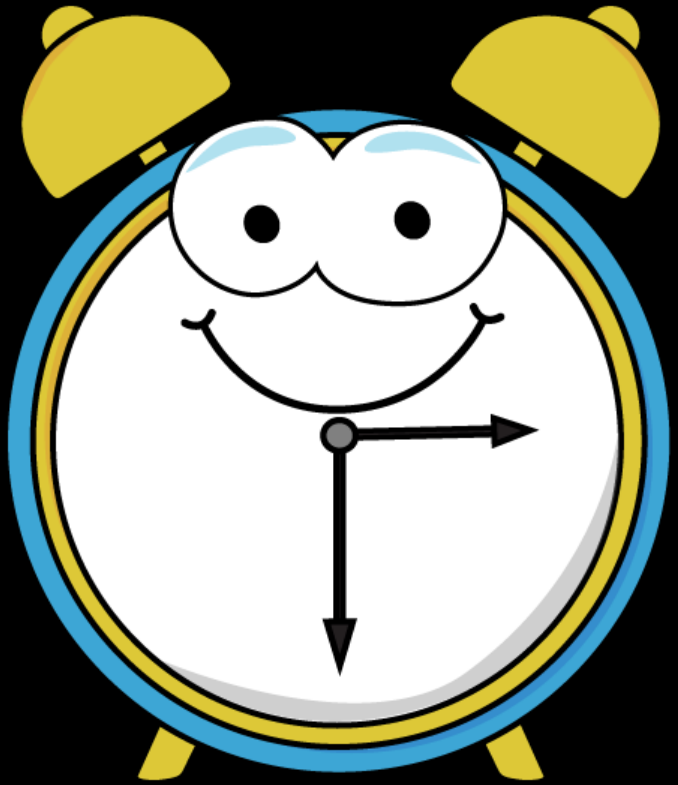

Let's Think!

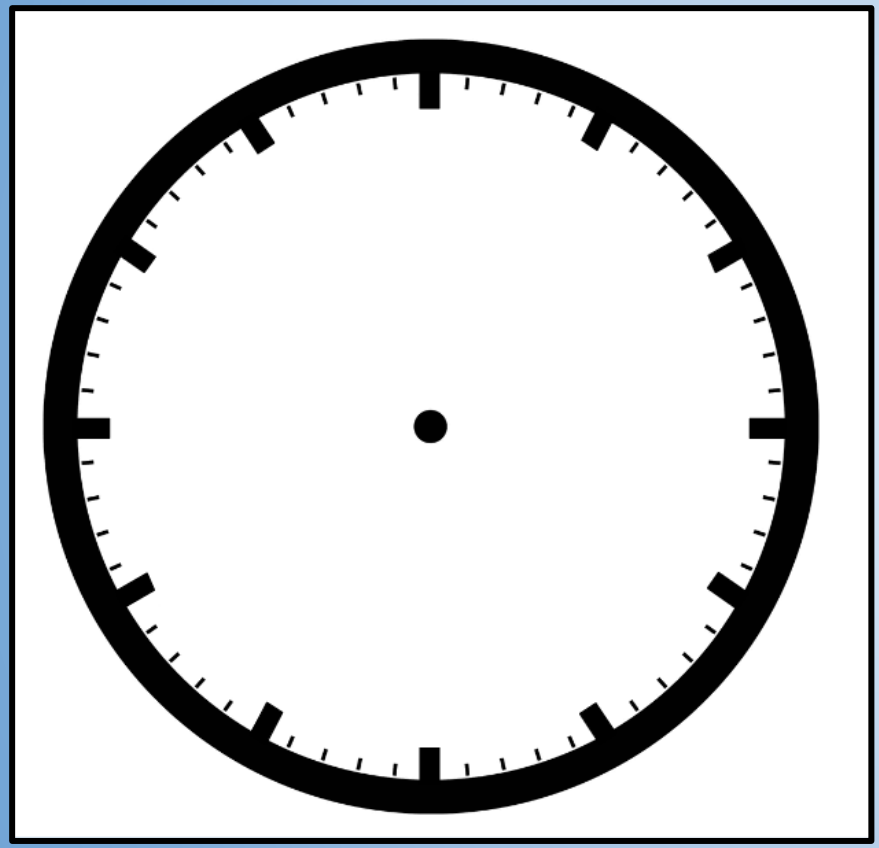

Work with your partner to fill in the hour number on your clock.

PRACTICE TOGETHER

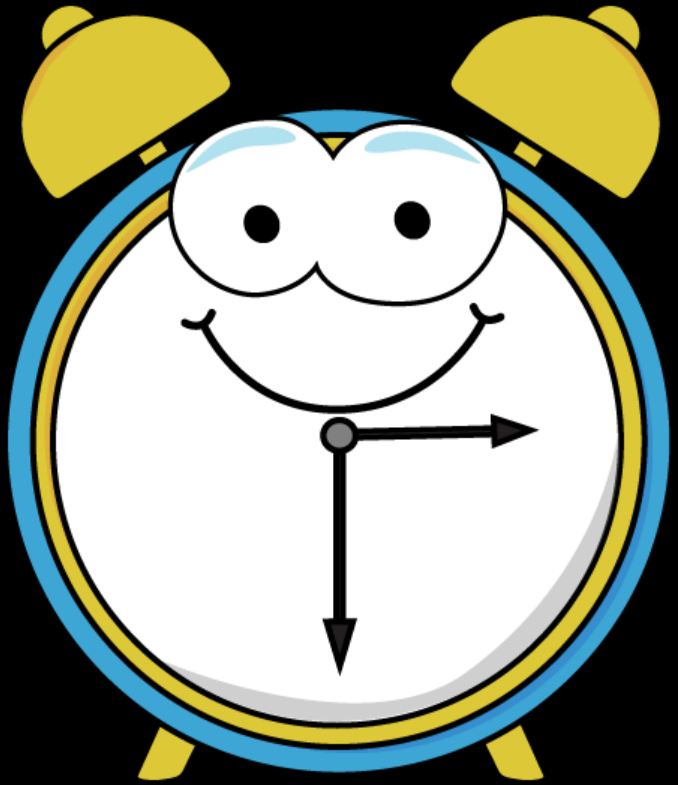

Change that clock as we read!

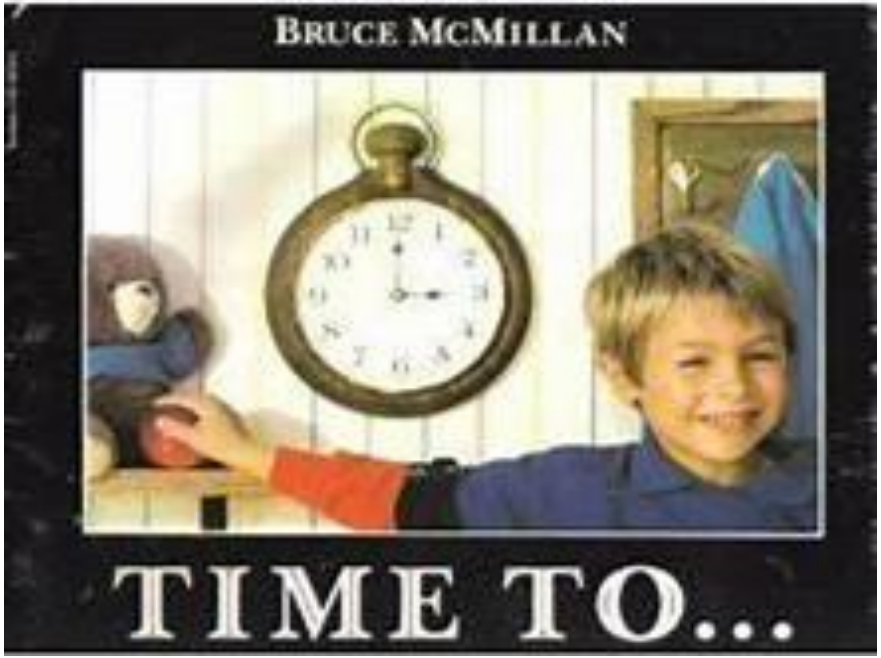

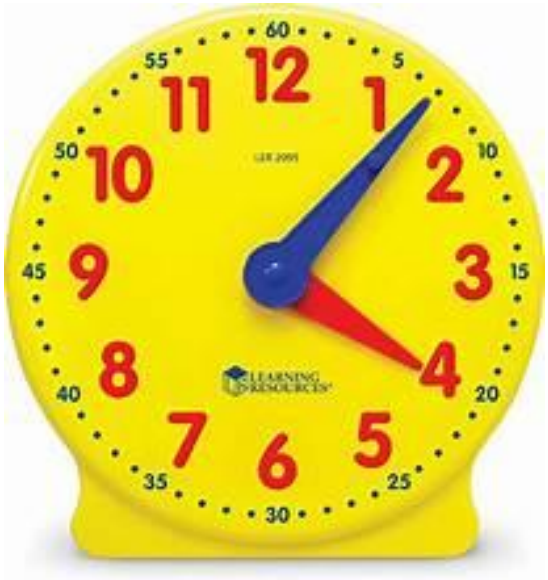

TASK

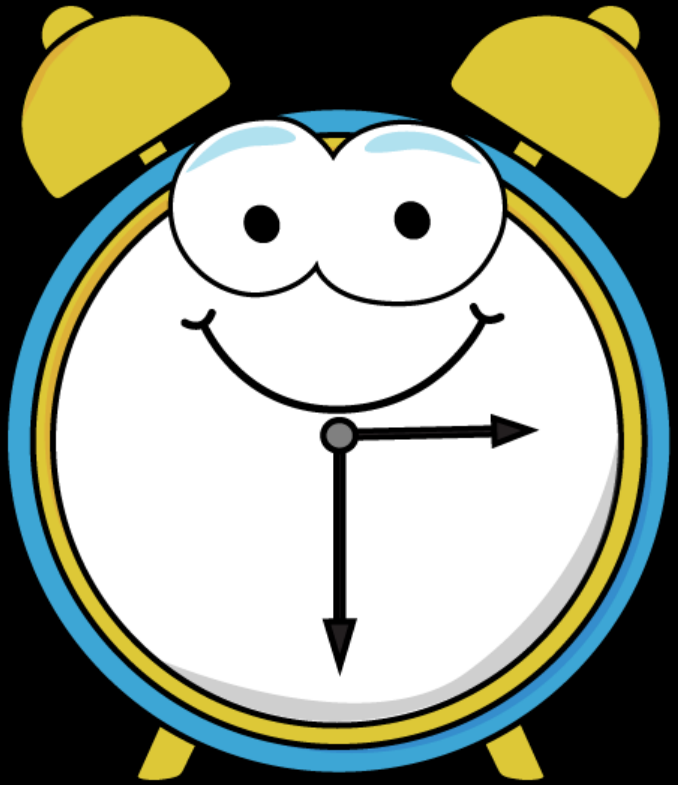

Let's Think!

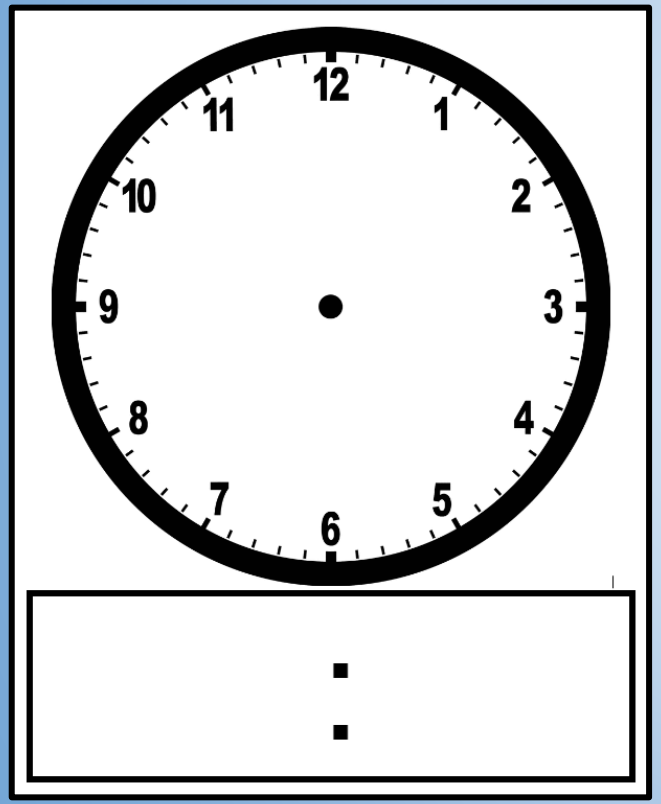

The party started some time after 1:00 PM.

It was over before 9:00 PM.

The party lasted 2 hours.

WHAT TIME WAS THE PARTY?

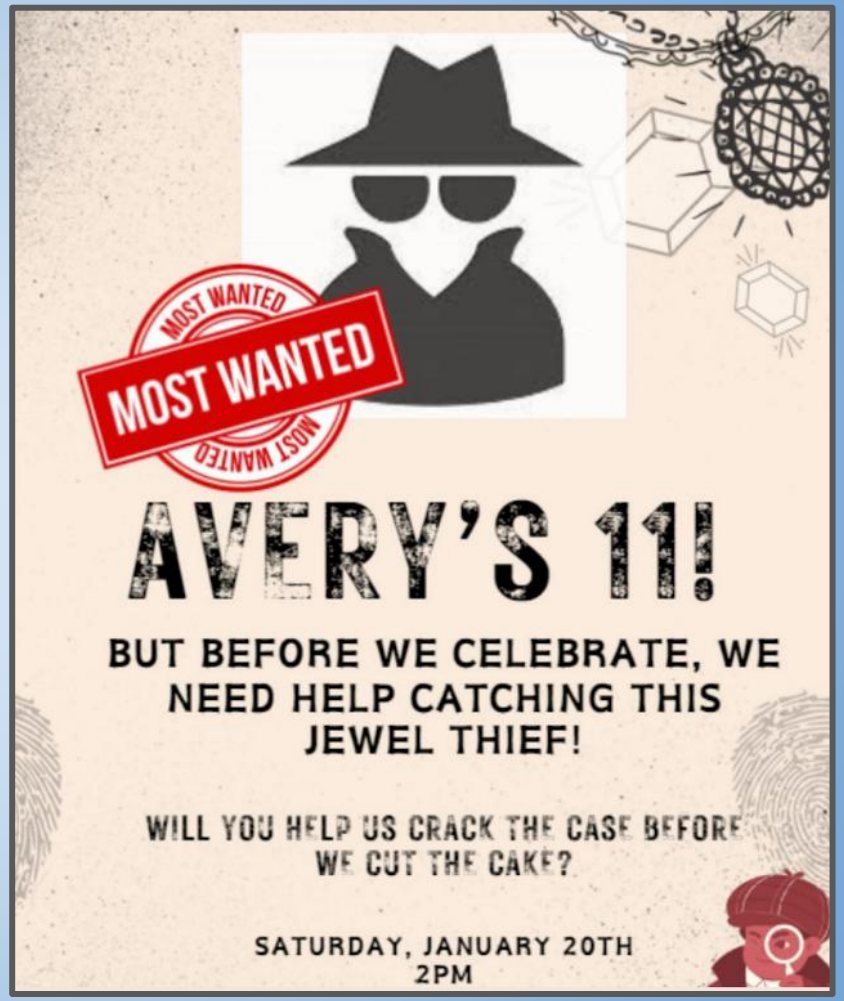

Same? Different?

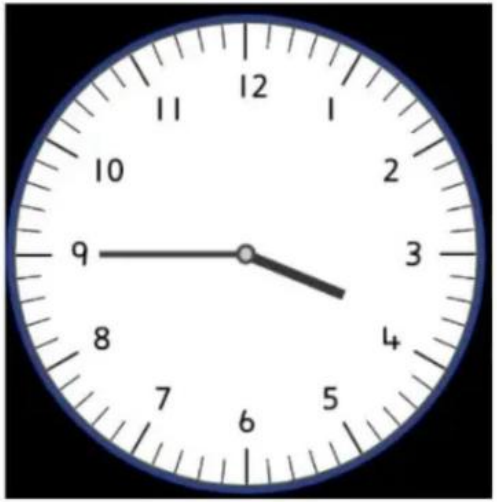

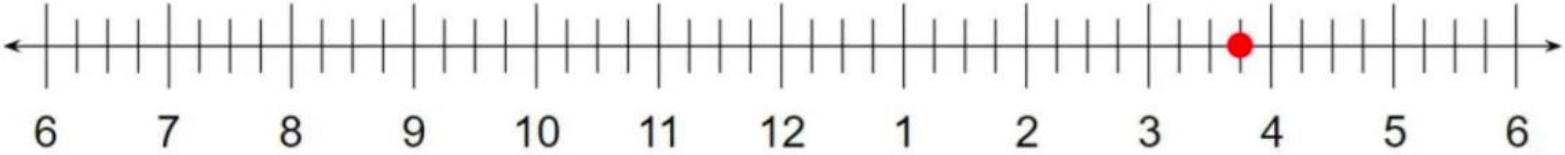

Same? Different?

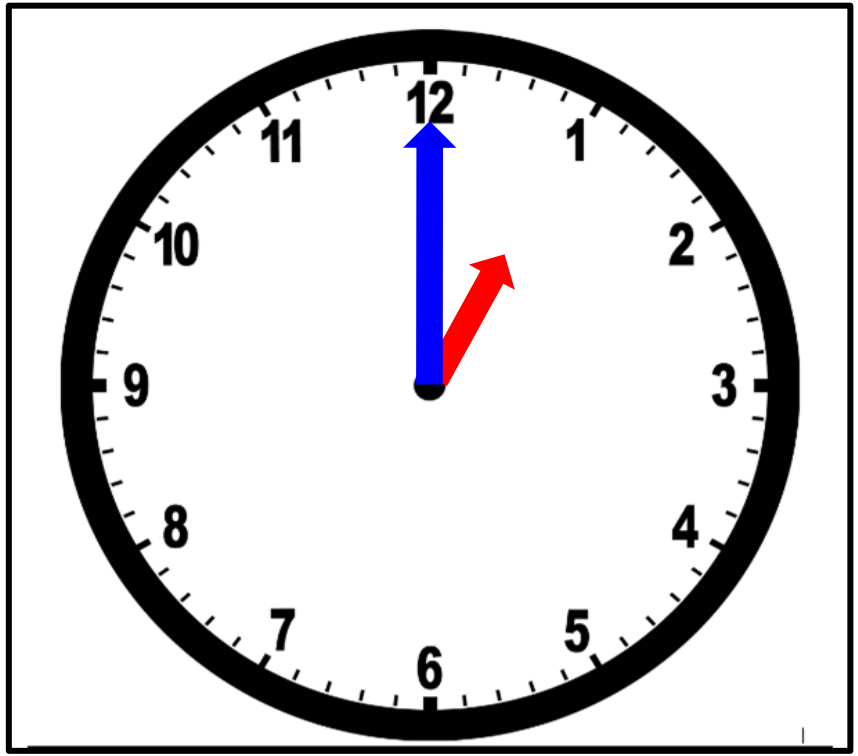

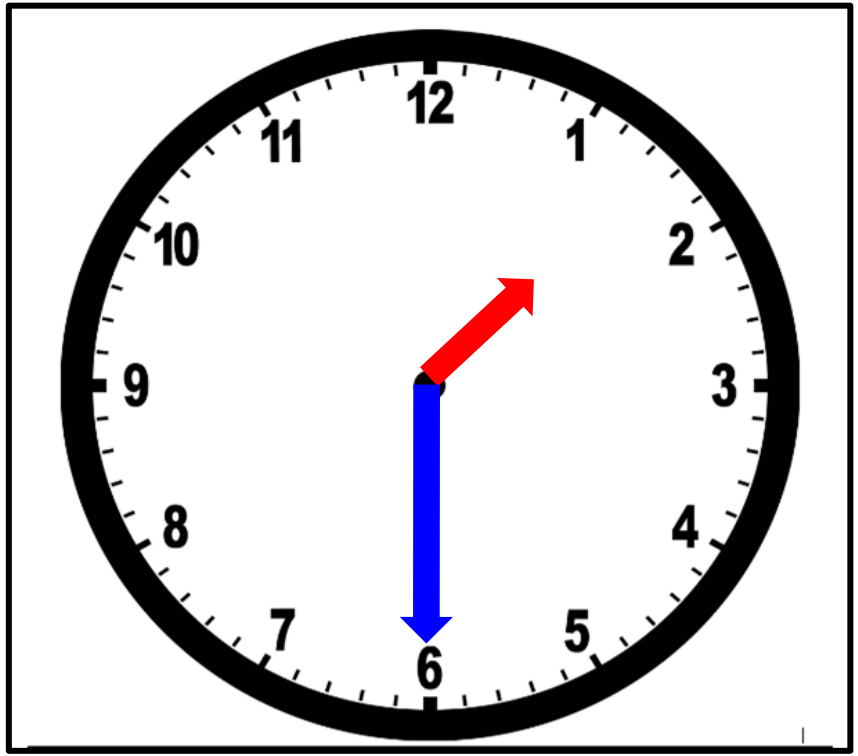

TASK

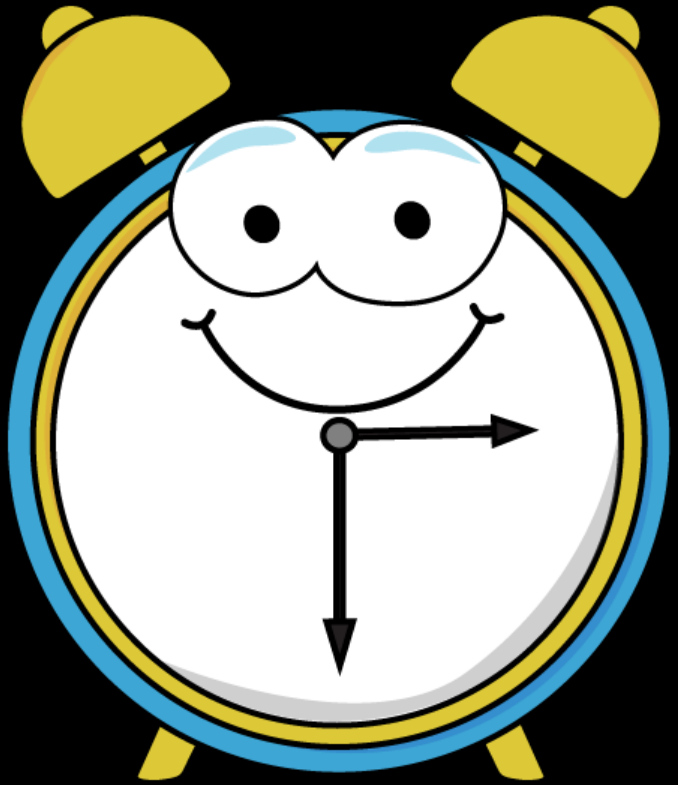

Let's Think!

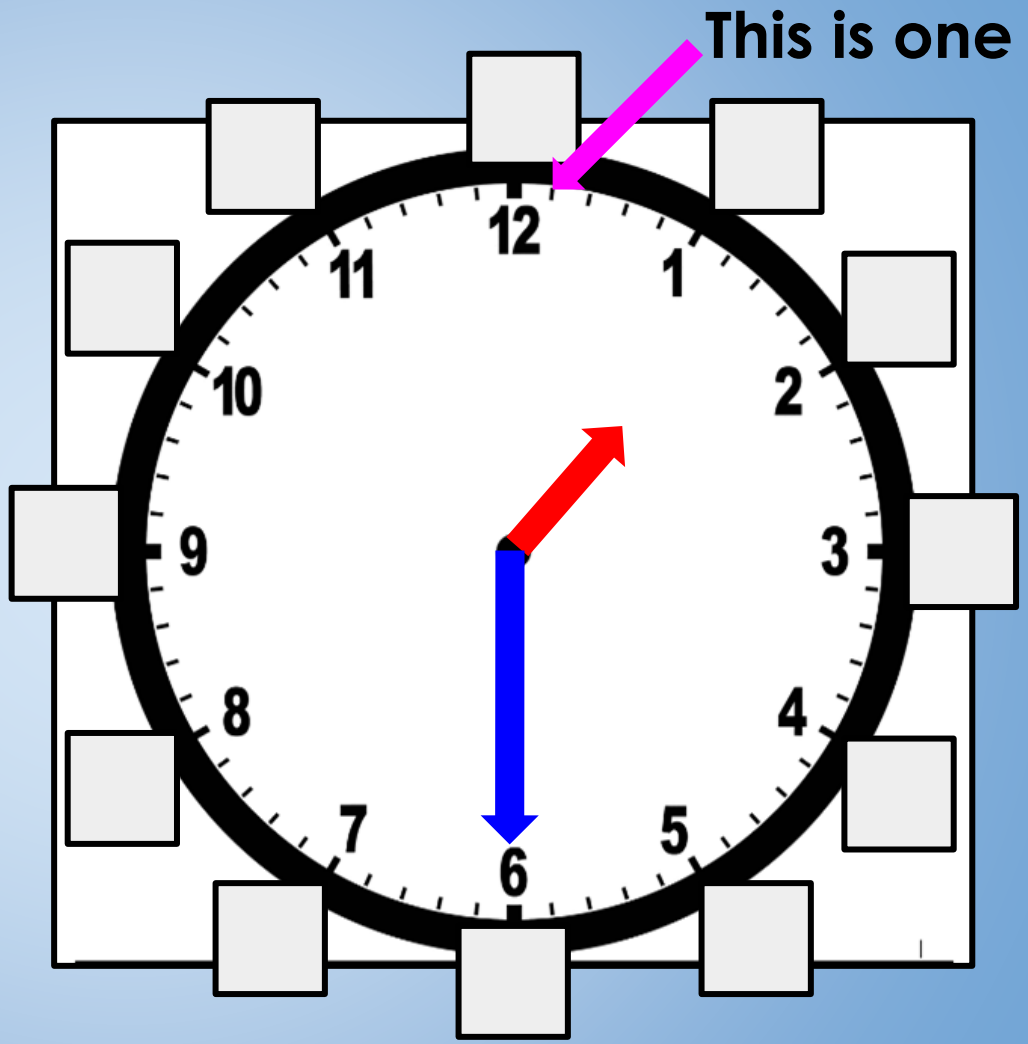

How many lines are there on this clock?

PRACTICE TOGETHER

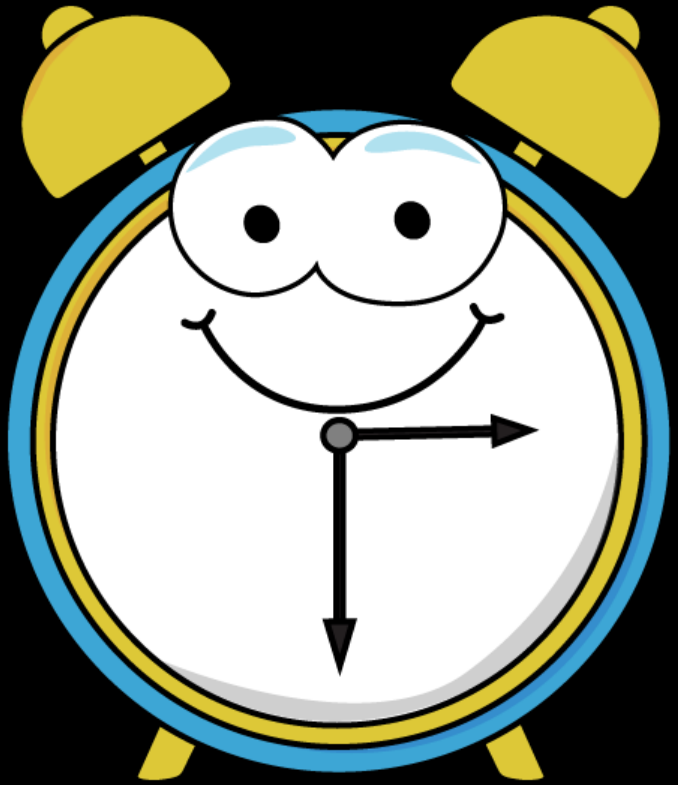

MRS. SMITH'S MORNING ROUTINE

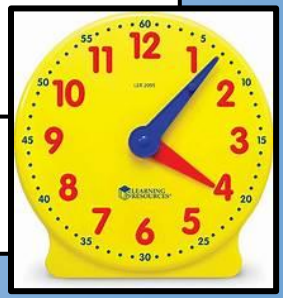

CLOCK 1	
CLOCK 2	
CLOCK 3	
CLOCK 4	
CLOCK 5	
CLOCK 6	

TASK

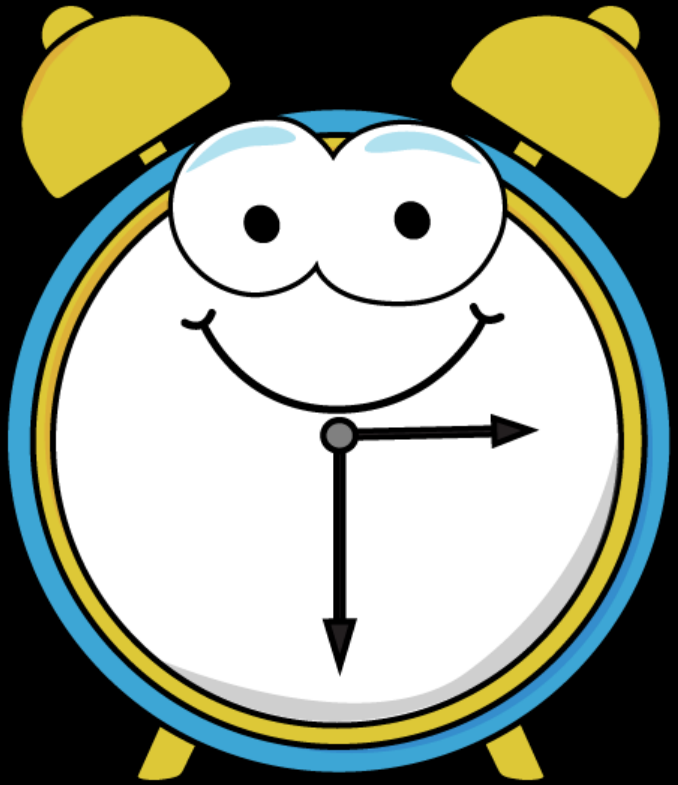

Let's Think!

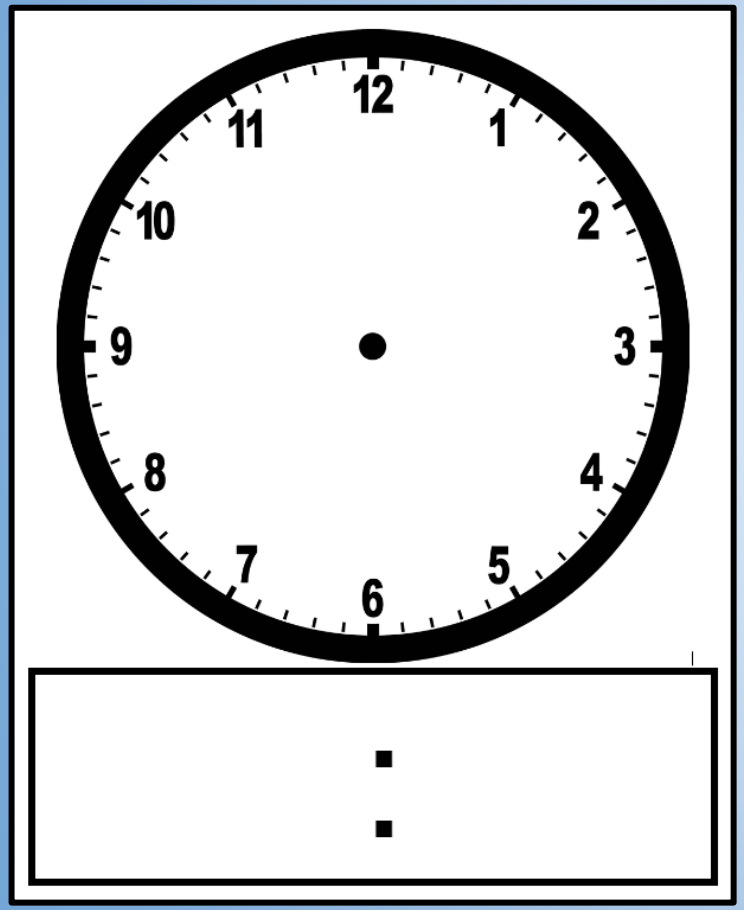

Tell your partner something you do during the day at **half past**.

TASK

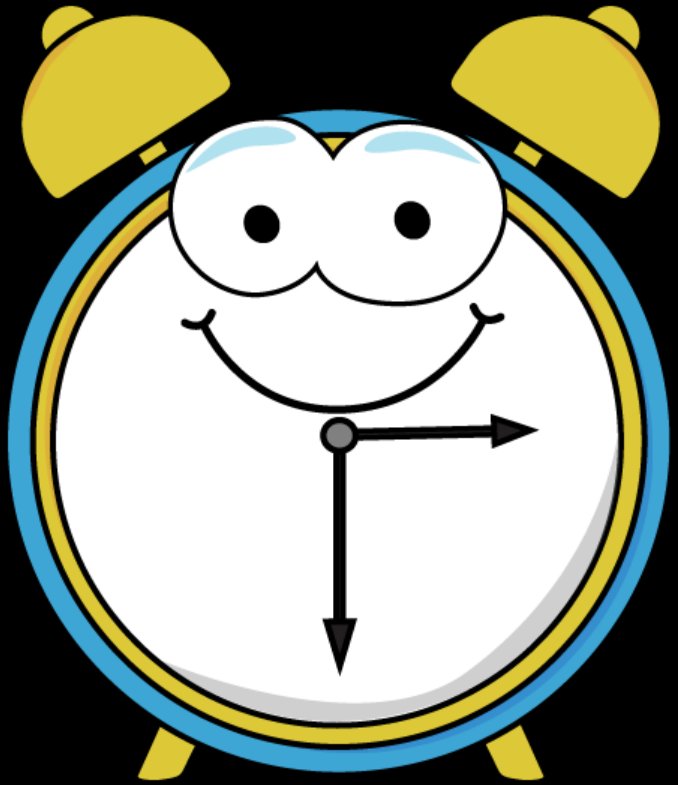

Let's Think!

Write the digital time that is on each analog clock.

a

: