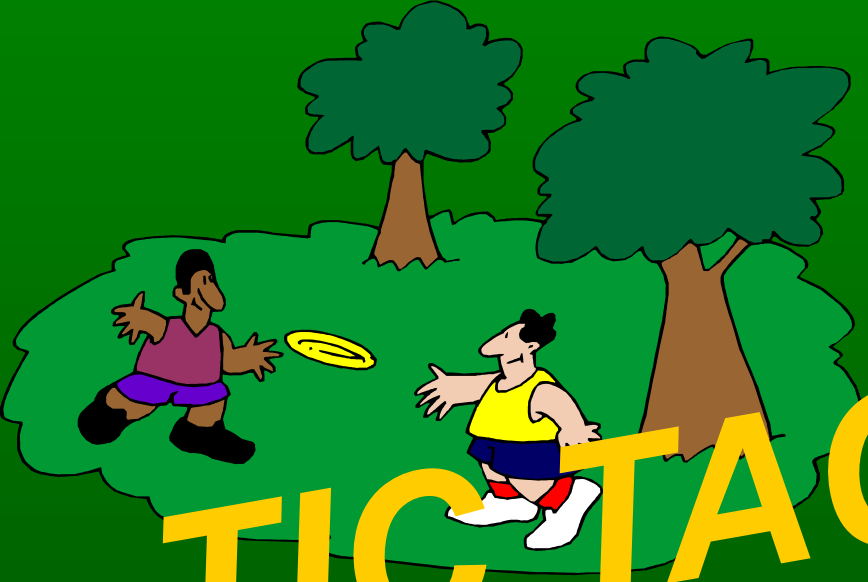

Welcome to TicTac Town

TIC TAC KNOW Elapsed Time

Grade 3

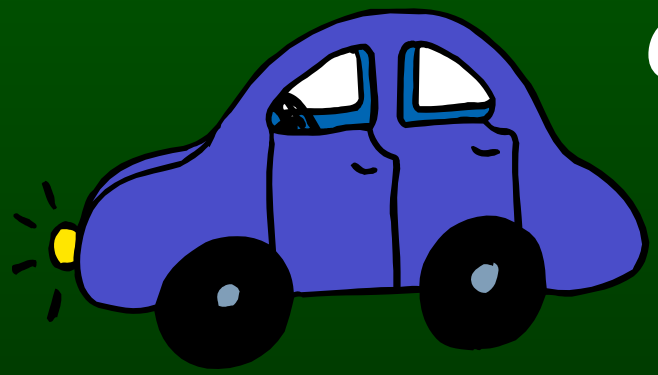

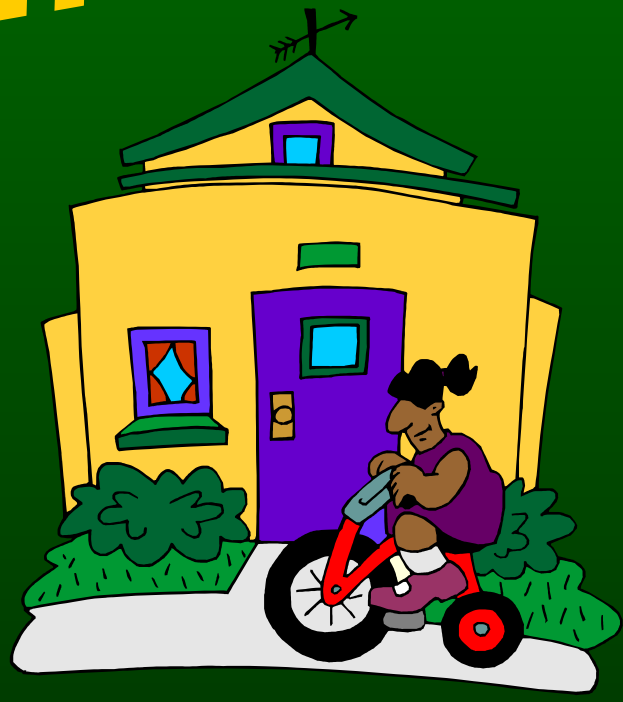

Directions

1. Tic Tac Know is completed in three rounds.
2. Divide the class into two teams – X's and O's. Each team will take turns.
3. Have the team select a location in Tic Tac Town.
4. Click on the "Q" to view the question. The team needs to come up with the answer. Click on the "A" to check the answer.
5. If the answer is correct, the team places their marker in the space for the location.
6. Play continues (Steps 3 through 5) until a team gets three in a row. The winning team places a point in their box and then click below the car to move to the next round.
7. After three rounds , the winner is determined – best of three rounds.

TIC TAC KNOW

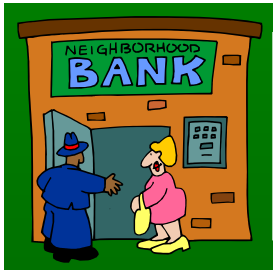

BANK

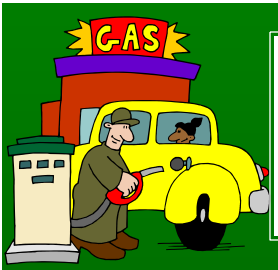

GAS STATION

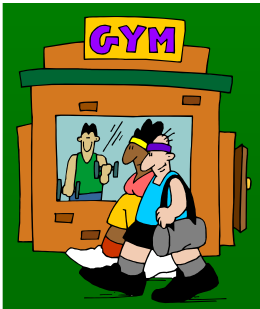

GYM

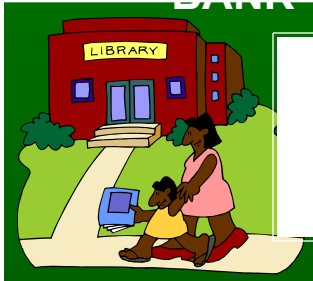

LIBRARY

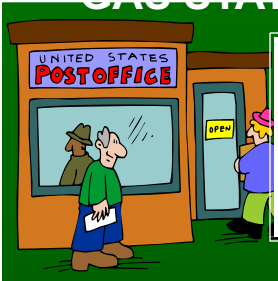

POST OFFICE

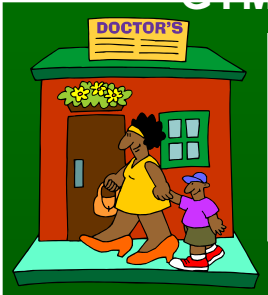

DOCTOR'S OFFICE

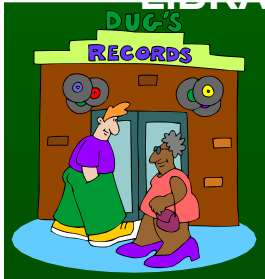

MUSIC STORE

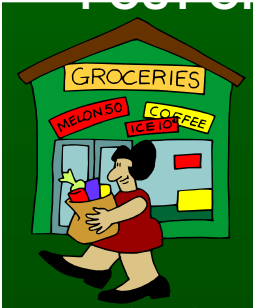

GROCERY

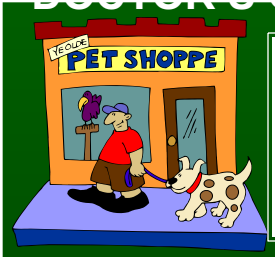

PET SHOPPE

O's

X's

Round One

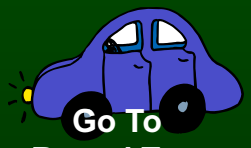

- Select a location.

Go To Round Two

TIC TAC KNOW

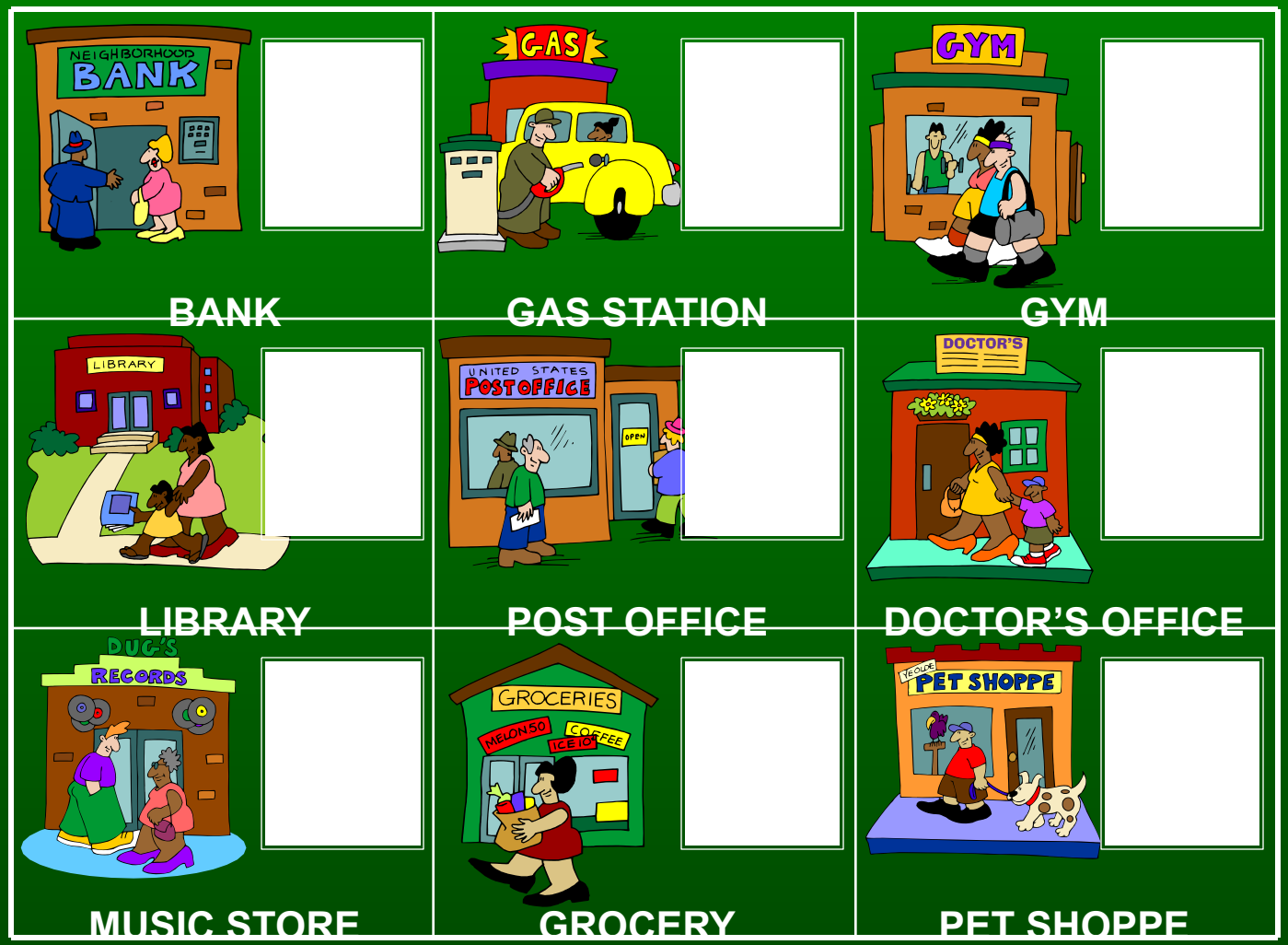

O's

X's

Round One - Bank

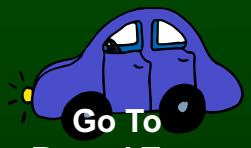

- What time is it 2 hours and 45 minutes after 2:45 p.m.?
- 5:30 p.m.

Go To Round Two

TIC TAC KNOW

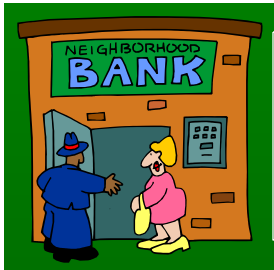

BANK

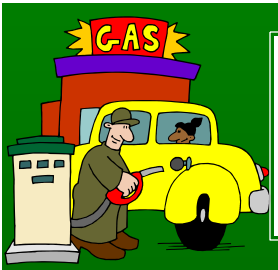

GAS STATION

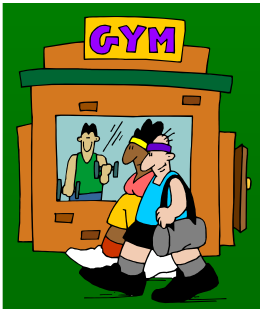

GYM

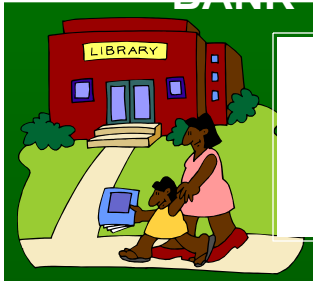

LIBRARY

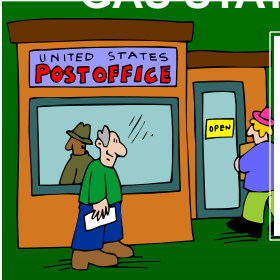

POST OFFICE

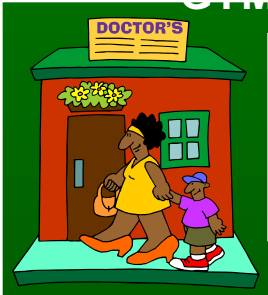

DOCTOR'S OFFICE

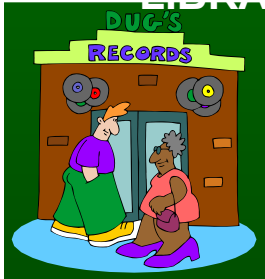

MUSIC STORE

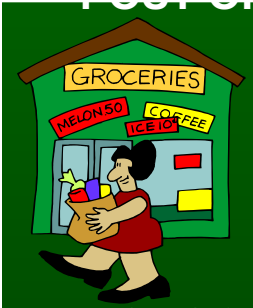

GROCERY

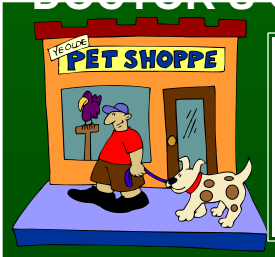

PET SHOPPE

O's

X's

Round One – Gas Station

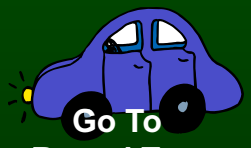

- What time is it 3 hours after 5:10 p.m.?
- 8:10 p.m.

Go To Round Two

TIC TAC KNOW

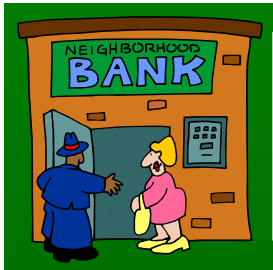

BANK

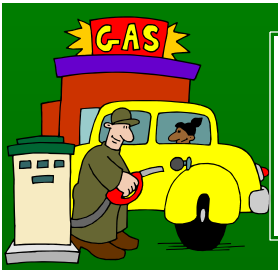

GAS STATION

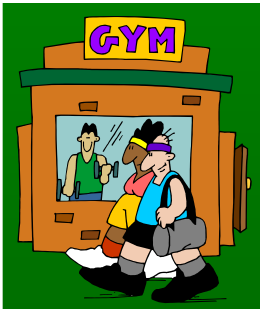

GYM

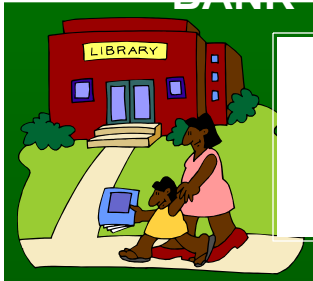

LIBRARY

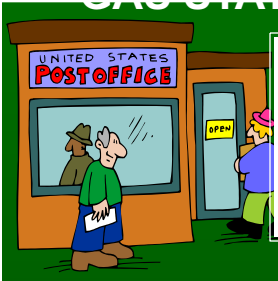

POST OFFICE

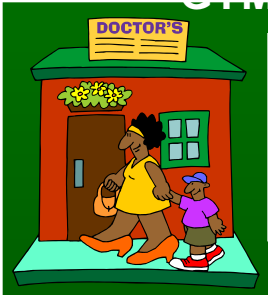

DOCTOR'S OFFICE

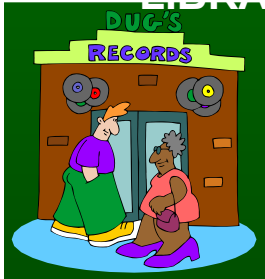

MUSIC STORE

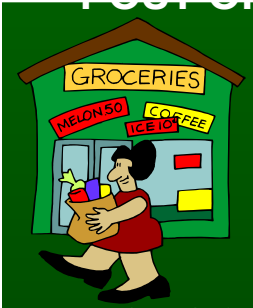

GROCERY

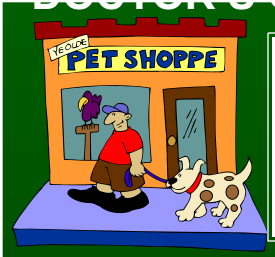

PET SHOPPE

O's

X's

Round One – Gym

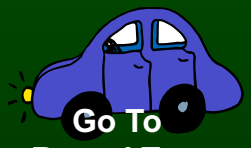

Q: Eddie's alarm sounded at 7:15 a.m. He did not get out of bed until 8:30 a.m. How long did it take Eddie to get out of bed once his alarm sounded?

A: 1 hour and 15 minutes

Go To Round Two

TIC TAC KNOW

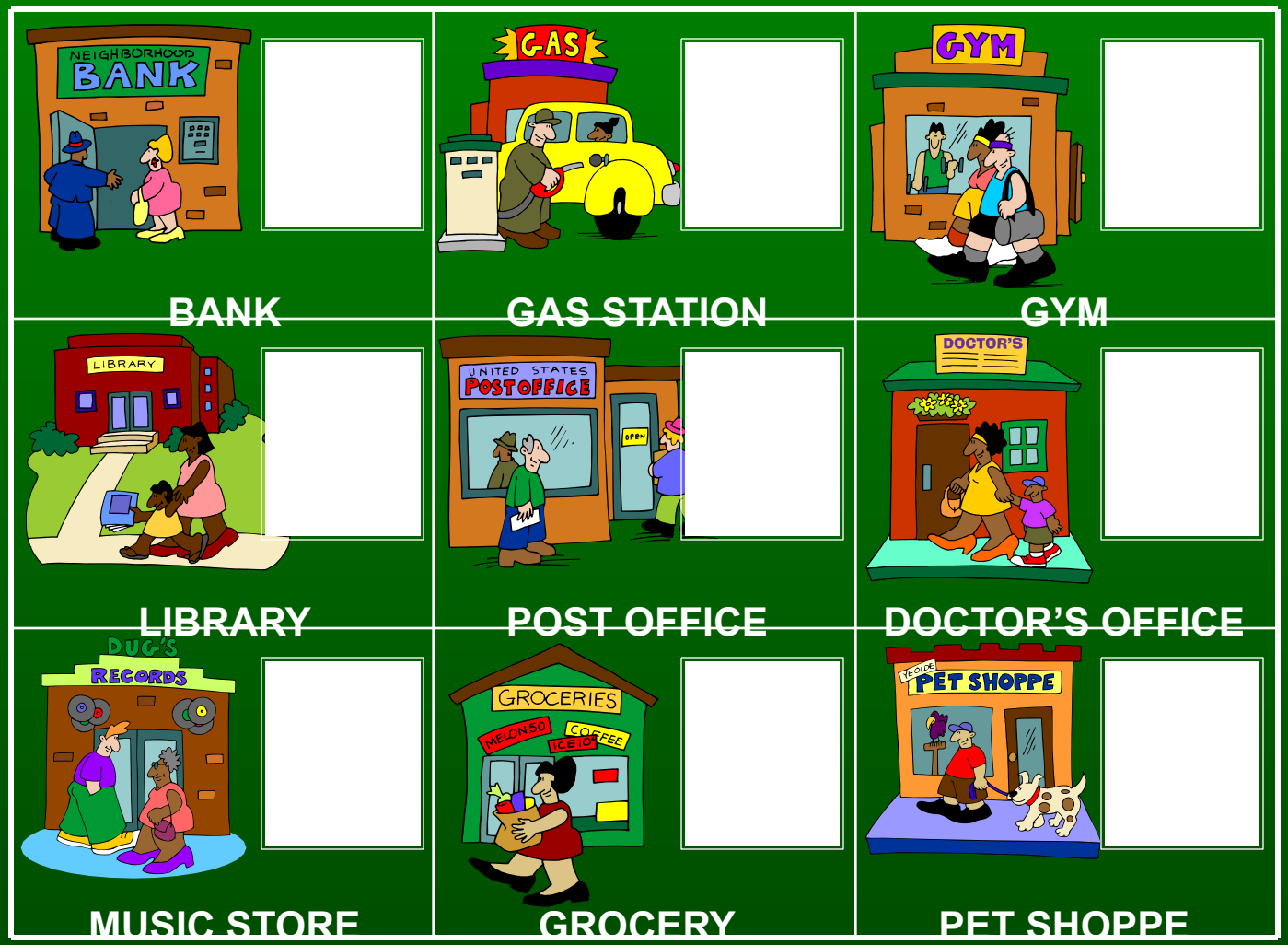

O's

X's

Round One – Library

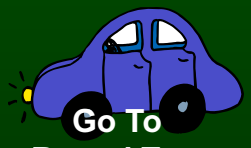

- If a plane takes off at 5:10 a.m. and lands at 7:10 a.m. the same day, how long was the flight?
- 2 hours

Go To Round Two

TIC TAC KNOW

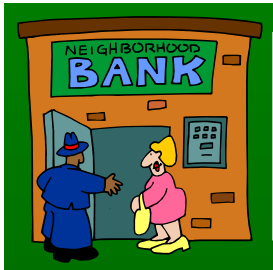

BANK

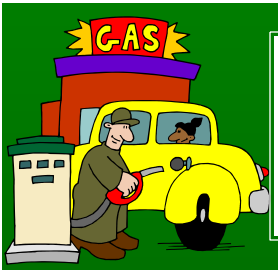

GAS STATION

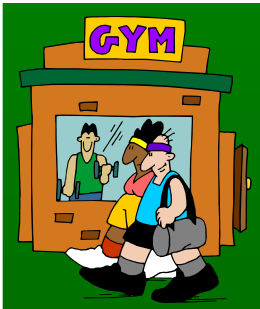

GYM

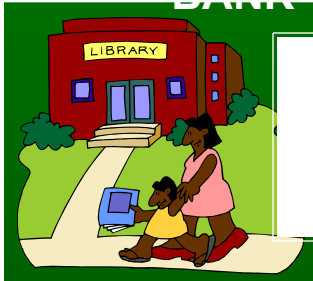

LIBRARY

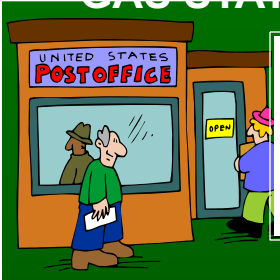

POST OFFICE

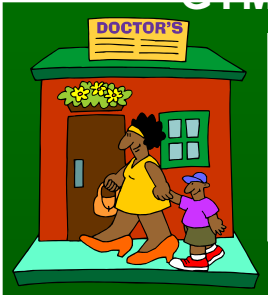

DOCTOR'S OFFICE

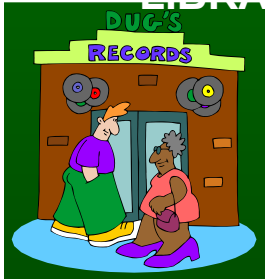

MUSIC STORE

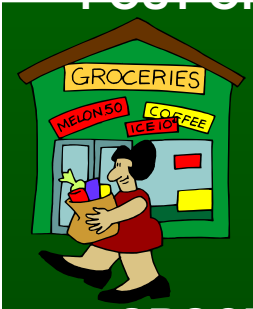

GROCERY

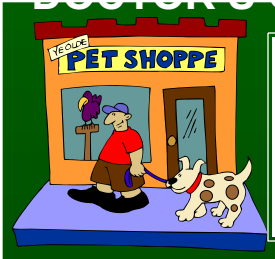

PET SHOPPE

O's

X's

Round One – Post Office

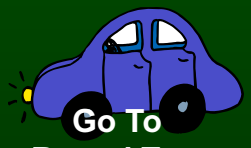

- What time is half an hour past 8:17 p.m.?
- 8:47 p.m.

Go To Round Two

TIC TAC KNOW

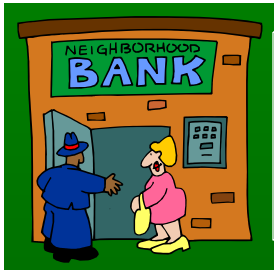

BANK

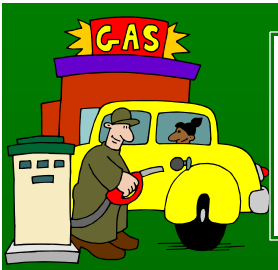

GAS STATION

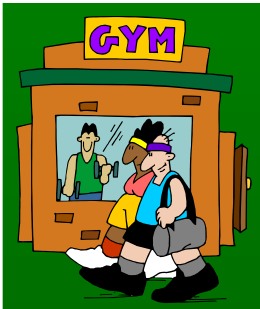

GYM

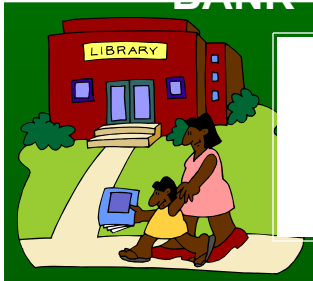

LIBRARY

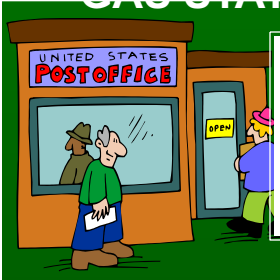

POST OFFICE

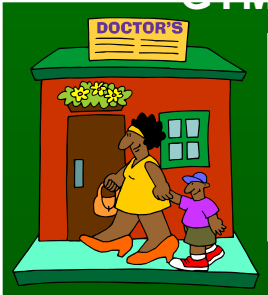

DOCTOR'S OFFICE

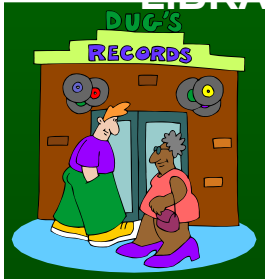

MUSIC STORE

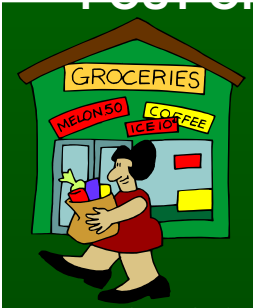

GROCERY

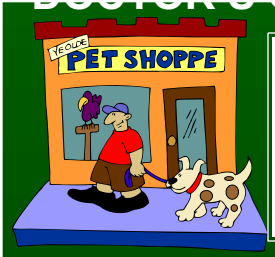

PET SHOPPE

O's

X's

Round One – Doctor's Office

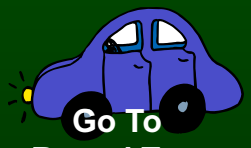

- Michael started the race at 3:10 p.m. Michael finished the race at 3:40 p.m. How long did it take him to run the race?
- 30 minutes

Go To Round Two

TIC TAC KNOW

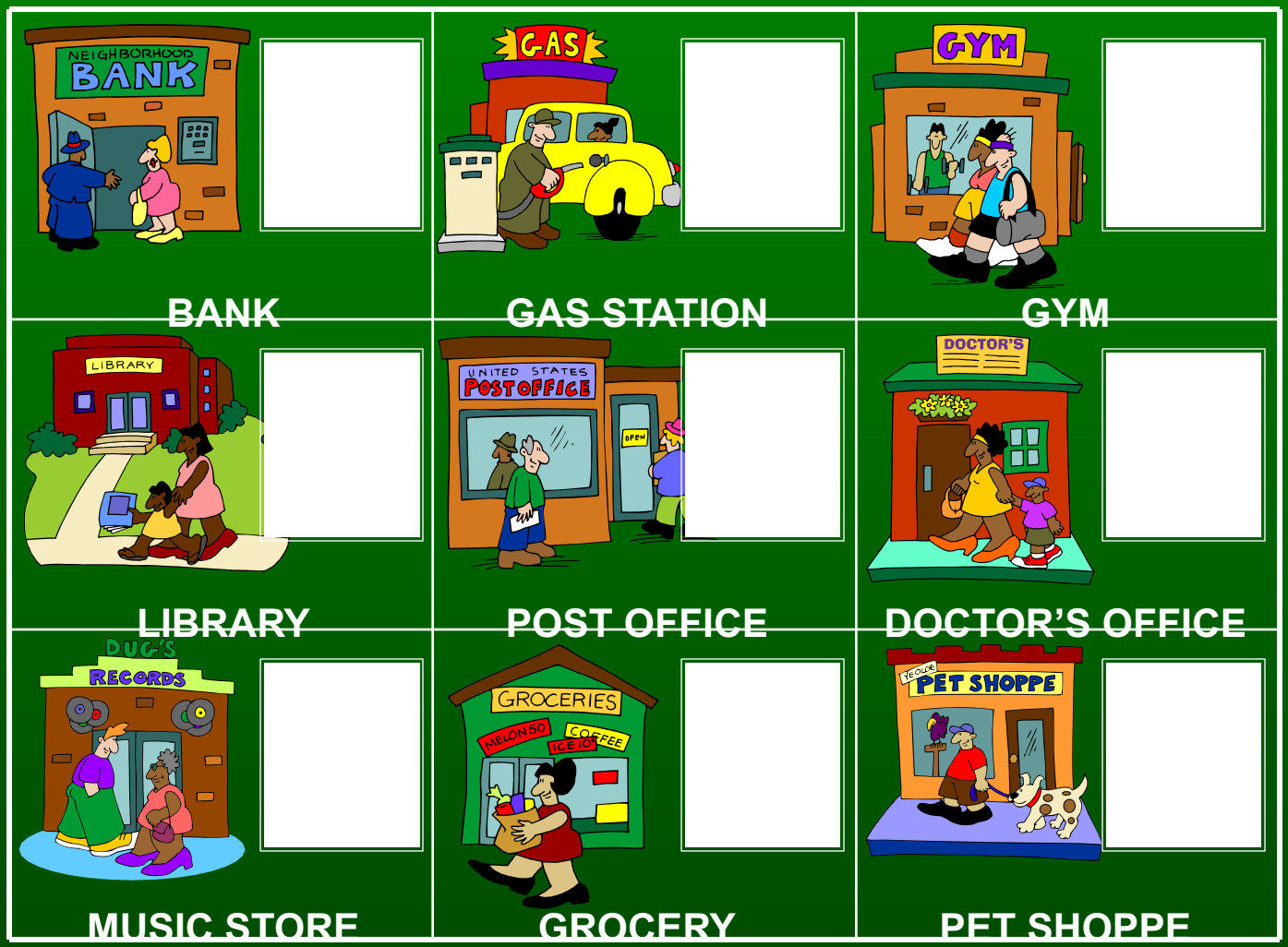

O's

X's

Round One – Music Store

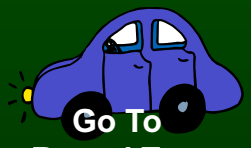

- What is the time difference between 1:15 p.m. and 11:45 p.m. on the same day?
- 10 hours and 30 minutes

Go To Round Two

TIC TAC KNOW

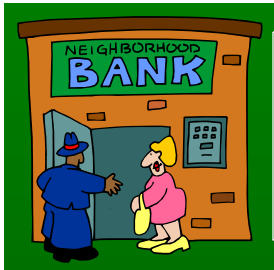

BANK

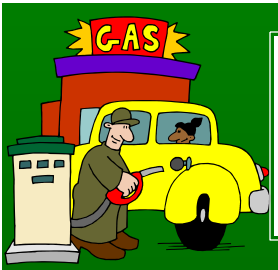

GAS STATION

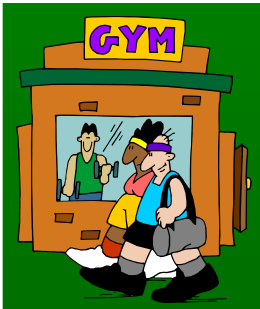

GYM

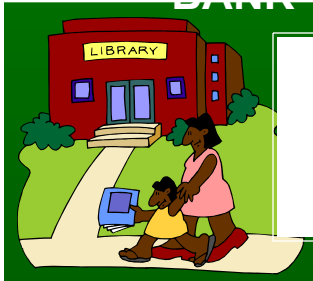

LIBRARY

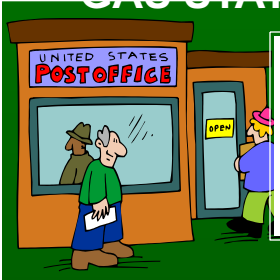

POST OFFICE

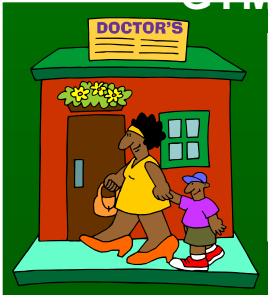

DOCTOR'S OFFICE

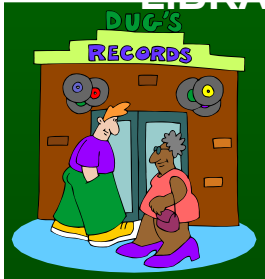

MUSIC STORE

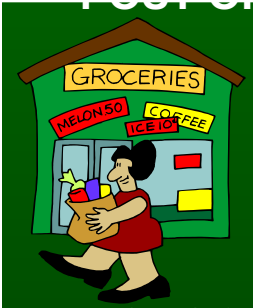

GROCERY

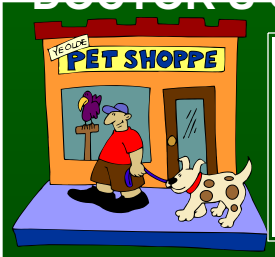

PET SHOPPE

O's

X's

Round One – Grocery

- Beth started writing an essay at 6:15 a.m. She finished writing at 11:45 a.m. How long did it take Beth to write the essay?
- 5 hours and 30 minutes

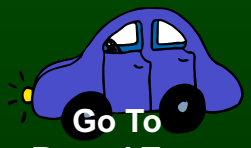

Go To Round Two

TIC TAC KNOW

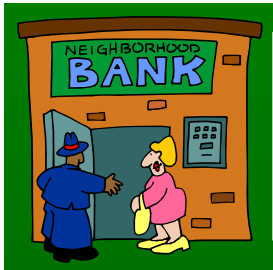

BANK

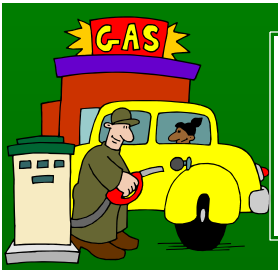

GAS STATION

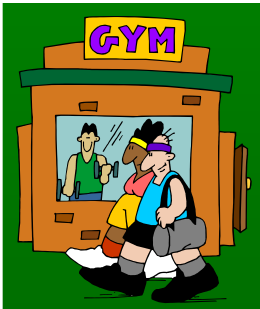

GYM

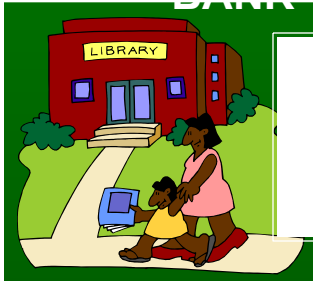

LIBRARY

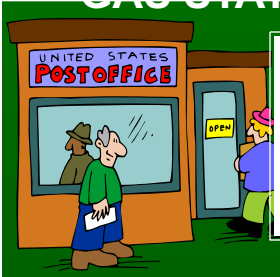

POST OFFICE

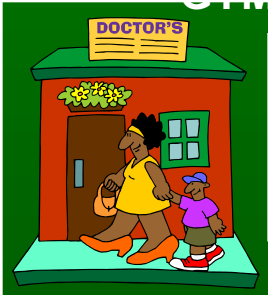

DOCTOR'S OFFICE

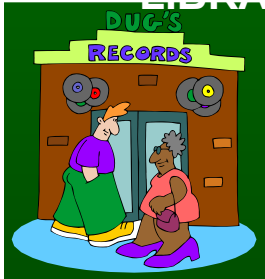

MUSIC STORE

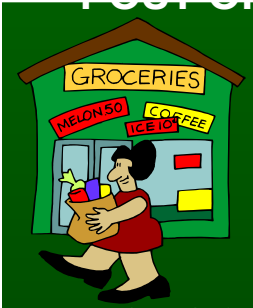

GROCERY

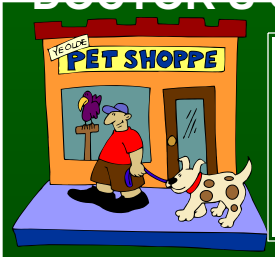

PET SHOPPE

O's

X's

Round One – Pet Shoppe

- What time is it 2 hours and 15 minutes after 1:15 p.m.?
- 3:30 p.m.

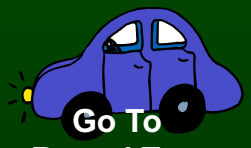

Go To Round Two

TIC TAC KNOW

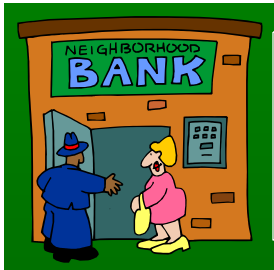

BANK

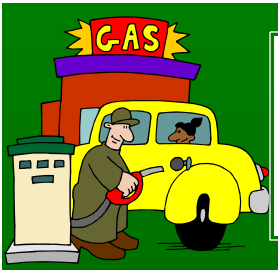

GAS STATION

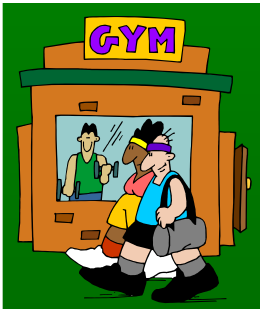

GYM

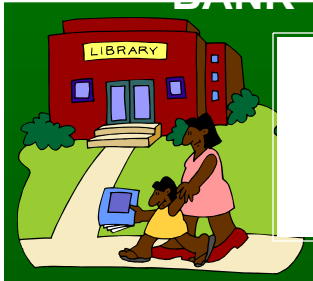

LIBRARY

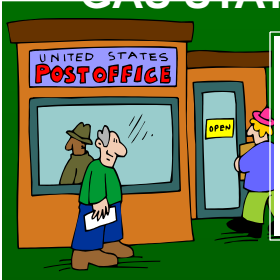

POST OFFICE

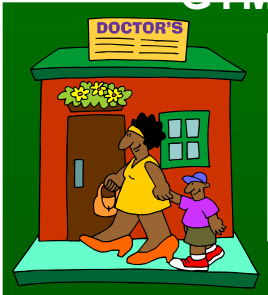

DOCTOR'S OFFICE

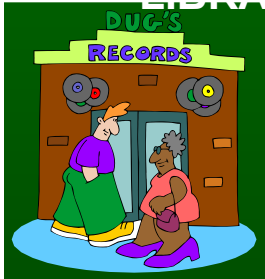

MUSIC STORE

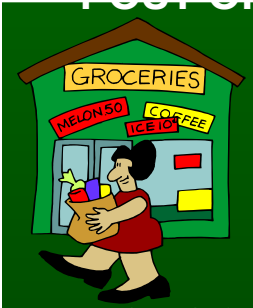

GROCERY

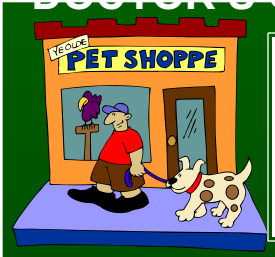

PET SHOPPE

O's

X's

Round Two

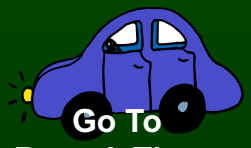

- Clear the boxes and select a location.

Go To Round Three

TIC TAC KNOW

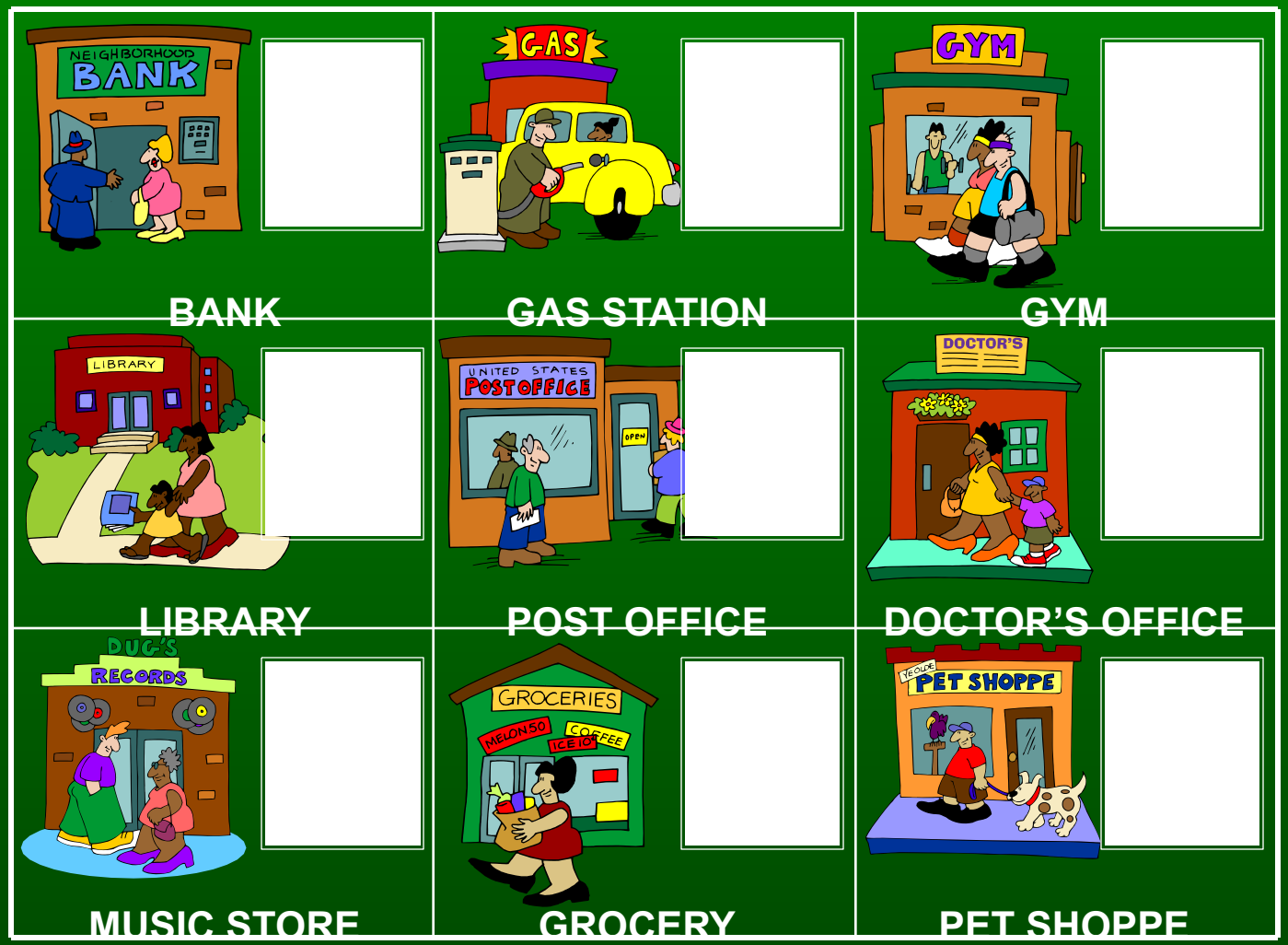

O's

X's

Round Two - Bank

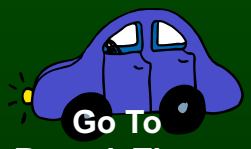

- What time is it 2 hours and 15 minutes after 6:15 p.m.?
- 8:30 p.m.

Go To Round Three

TIC TAC KNOW

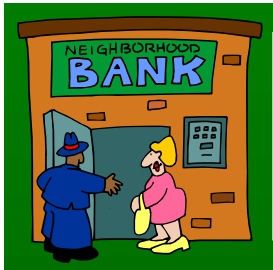

BANK

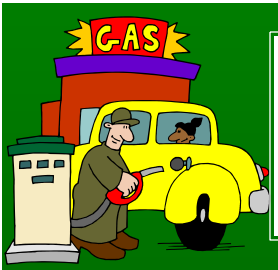

GAS STATION

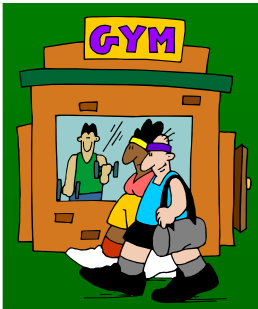

GYM

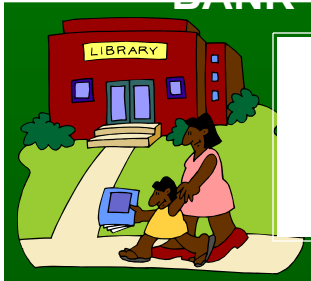

LIBRARY

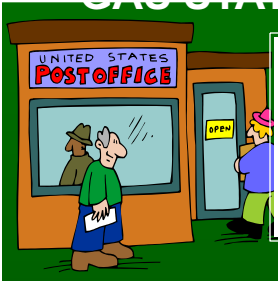

POST OFFICE

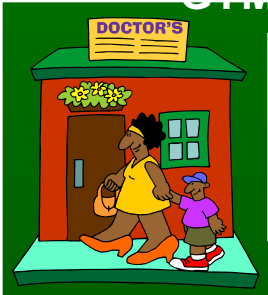

DOCTOR'S OFFICE

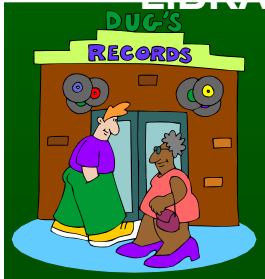

MUSIC STORE

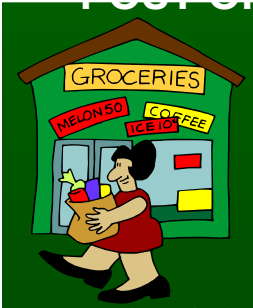

GROCERY

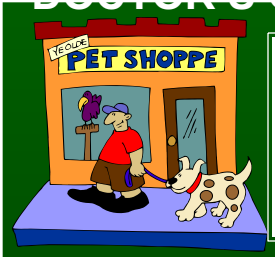

PET SHOPPE

O's

X's

Round Two – Gas Station

- What is 2 hours past the time shown on the clock?
- 12:00

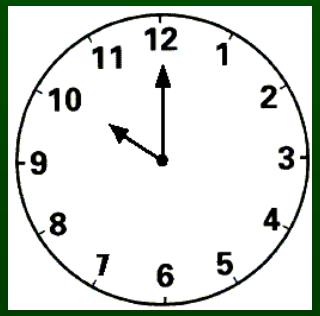

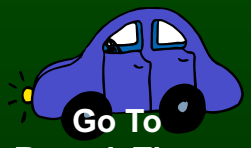

Go To Round Three

TIC TAC KNOW

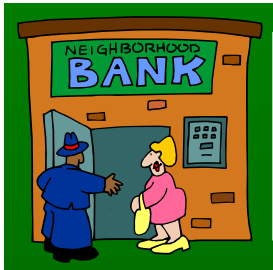

BANK

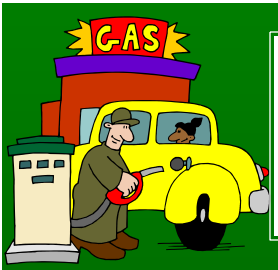

GAS STATION

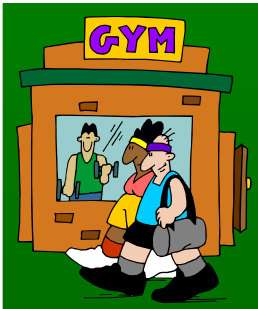

GYM

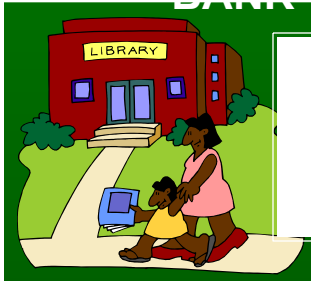

LIBRARY

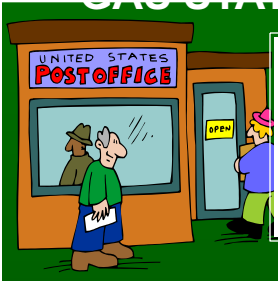

POST OFFICE

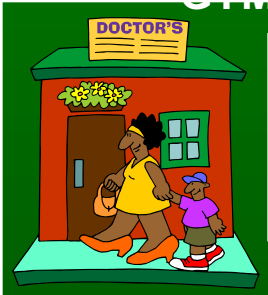

DOCTOR'S OFFICE

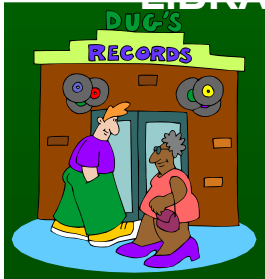

MUSIC STORE

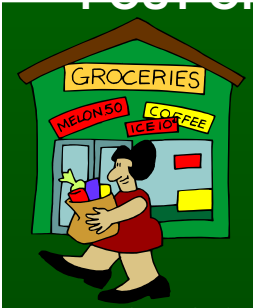

GROCERY

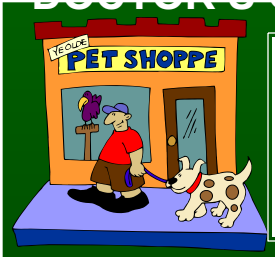

PET SHOPPE

O's

X's

Round Two – Gym

- What is 2 hours and 30 minutes past the time shown on the clock?
- 10:45

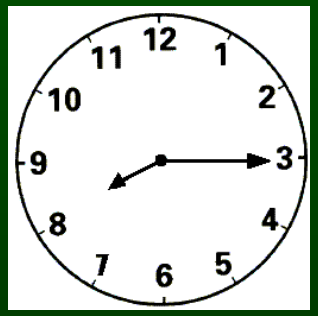

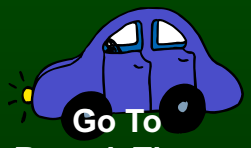

Go To Round Three

TIC TAC KNOW

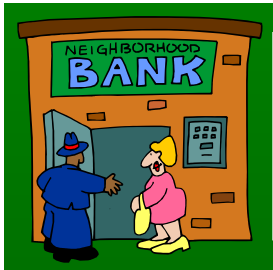

BANK

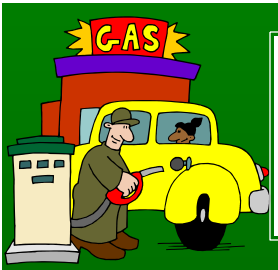

GAS STATION

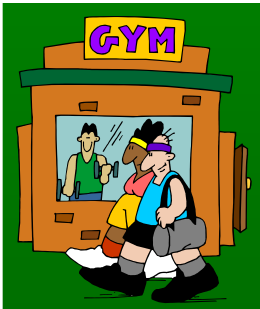

GYM

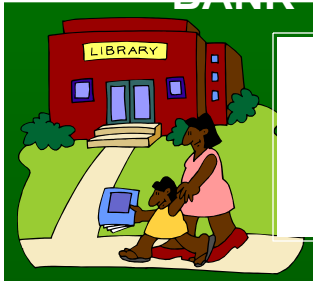

LIBRARY

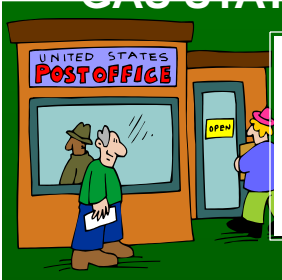

POST OFFICE

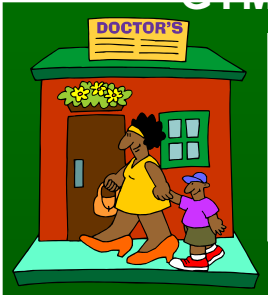

DOCTOR'S OFFICE

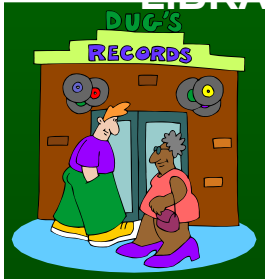

MUSIC STORE

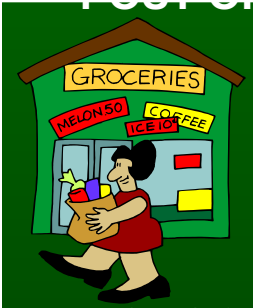

GROCERY

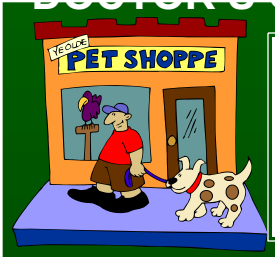

PET SHOPPE

O's

X's

Round Two – Library

- What time is 6 hours past 2:10?
- 8:10

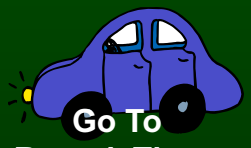

Go To Round Three

TIC TAC KNOW

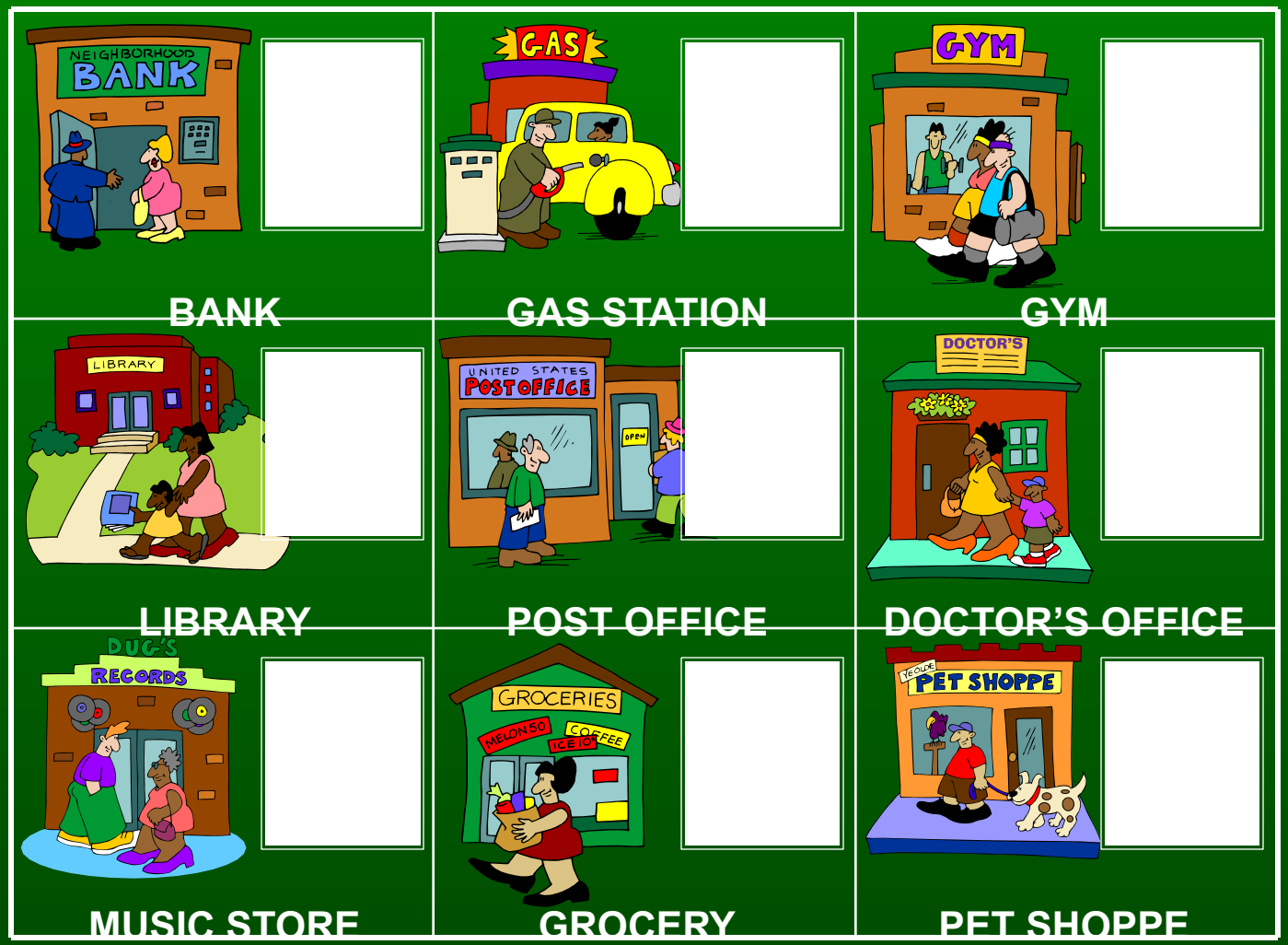

O's

X's

Round Two – Post Office

- Q What time is 2 hours and 30 minutes after 1:45?
- 4:15

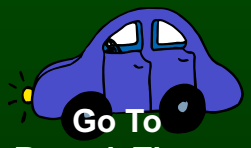

Go To Round Three

TIC TAC KNOW

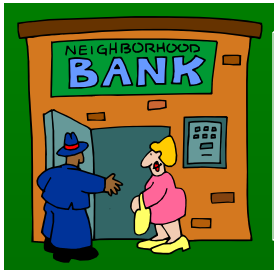

BANK

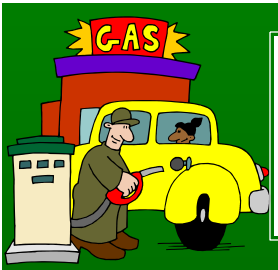

GAS STATION

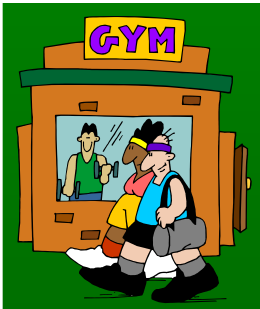

GYM

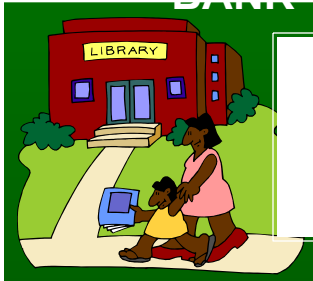

LIBRARY

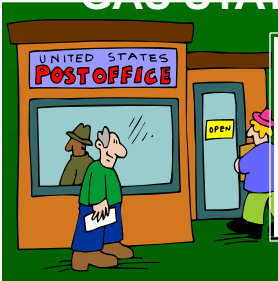

POST OFFICE

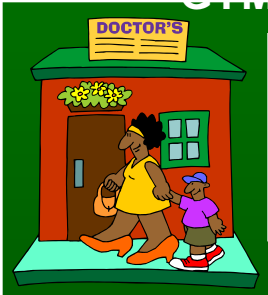

DOCTOR'S OFFICE

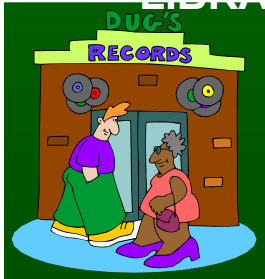

MUSIC STORE

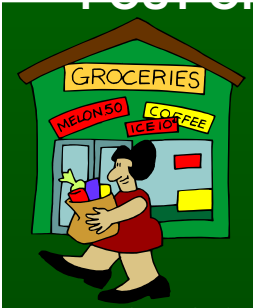

GROCERY

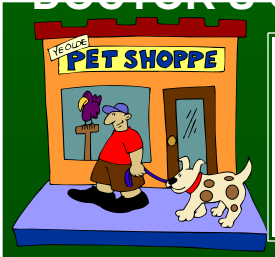

PET SHOPPE

O's

X's

Round Two – Doctor's Office

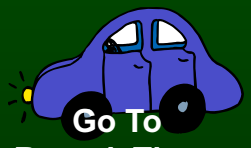

- Dorris took a spelling test at school. The test began at 11:45 a.m. and ended at 12:15 p.m. How long did the spelling test last?
- 30 minutes

Go To Round Three

TIC TAC KNOW

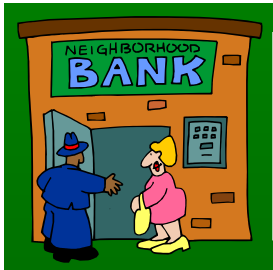

BANK

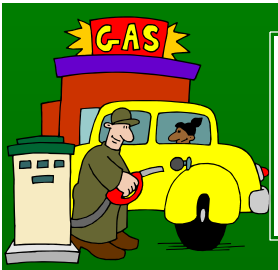

GAS STATION

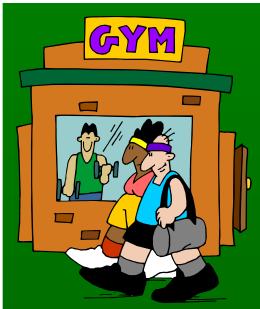

GYM

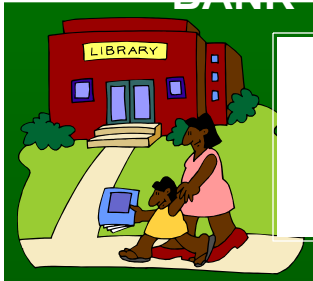

LIBRARY

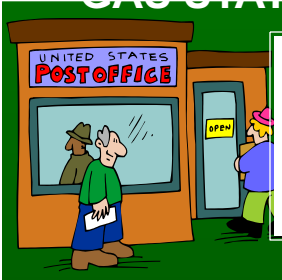

POST OFFICE

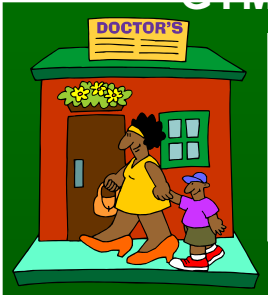

DOCTOR'S OFFICE

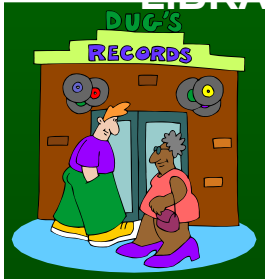

MUSIC STORE

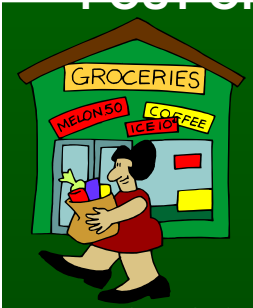

GROCERY

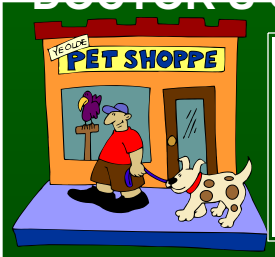

PET SHOPPE

O's

X's

Round Two – Music Store

- It is now a quarter to 12. What time will it be in 1 hour and 30 minutes?
- 1:00

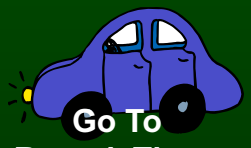

Go To Round Three

TIC TAC KNOW

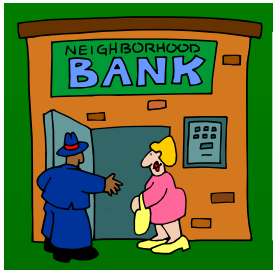

BANK

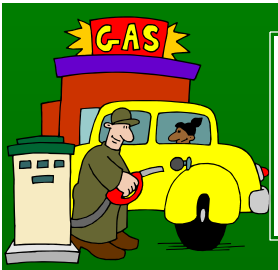

GAS STATION

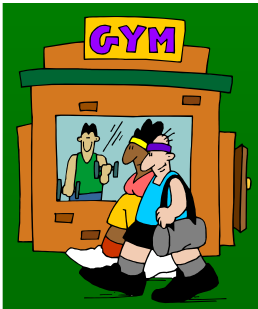

GYM

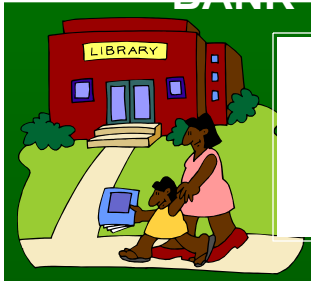

LIBRARY

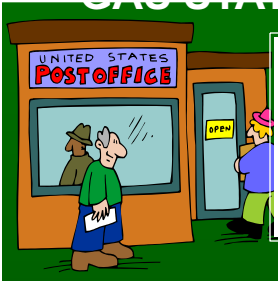

POST OFFICE

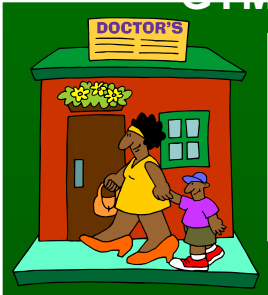

DOCTOR'S OFFICE

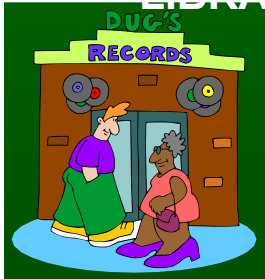

MUSIC STORE

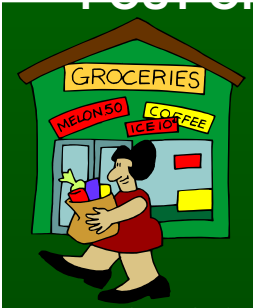

GROCERY

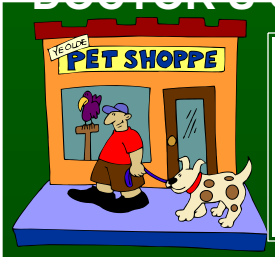

PET SHOPPE

O's

X's

Round Two – Grocery

- What time will it be in 1 hour?
- 7:45

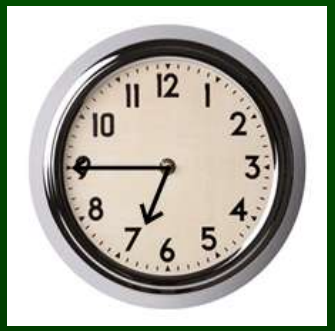

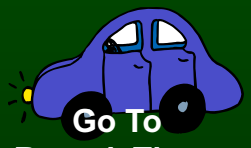

Go To Round Three

TIC TAC KNOW

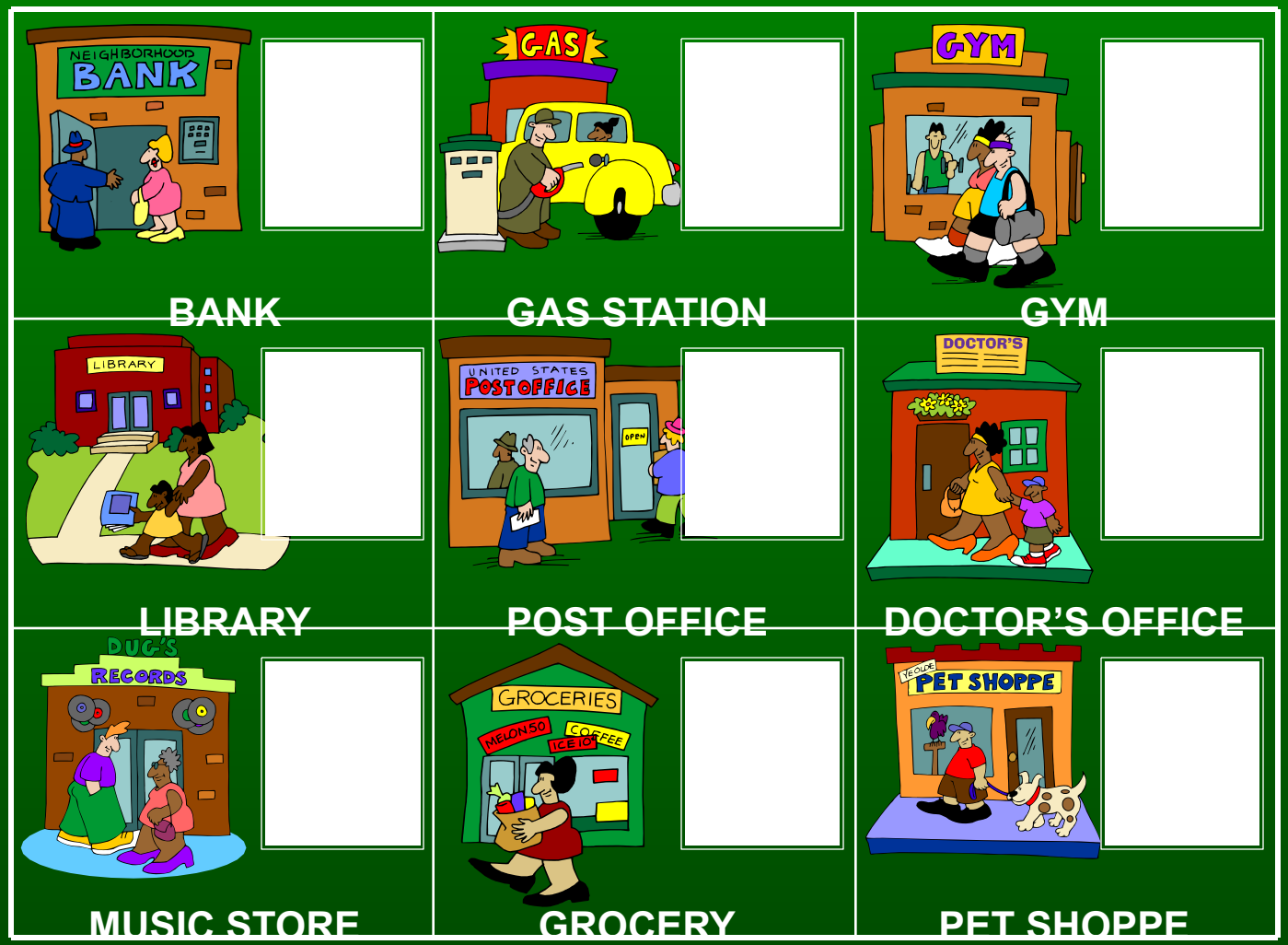

O's

X's

Round Two – Pet Shoppe

- What time will it be in 1 hour and 45 minutes?
- 5:15

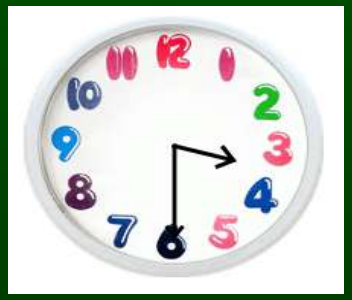

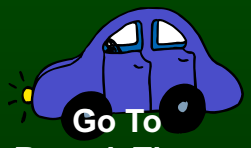

Go To Round Three

TIC TAC KNOW

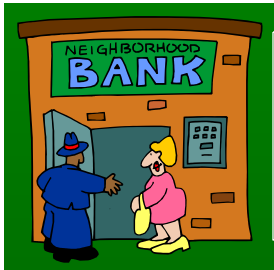

BANK

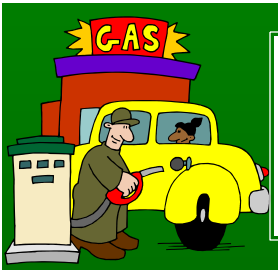

GAS STATION

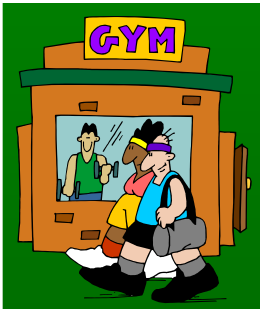

GYM

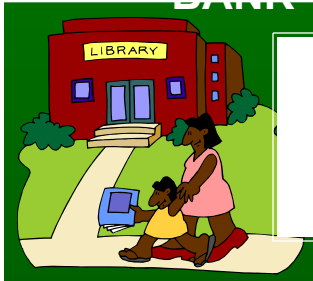

LIBRARY

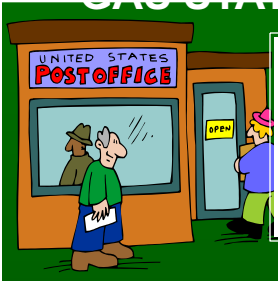

POST OFFICE

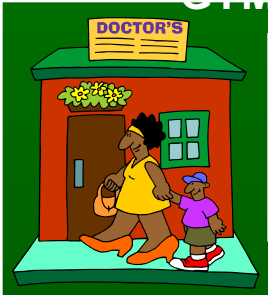

DOCTOR'S OFFICE

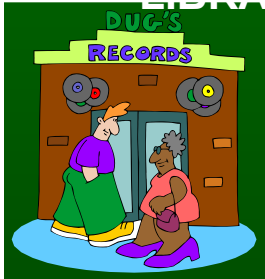

MUSIC STORE

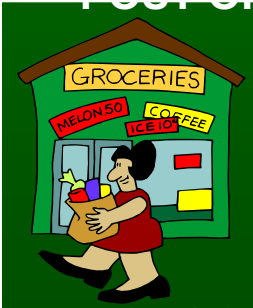

GROCERY

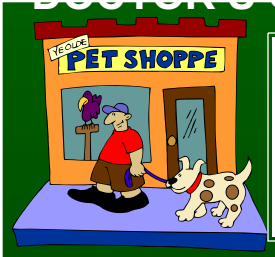

PET SHOPPE

O's

X's

Round Three

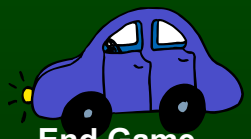

- Clear the boxes and select a location.

End Game

TIC TAC KNOW

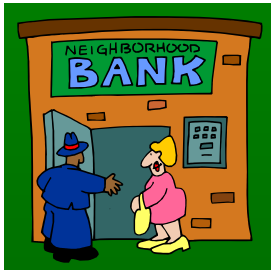

BANK

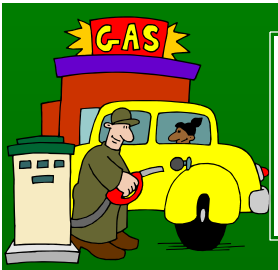

GAS STATION

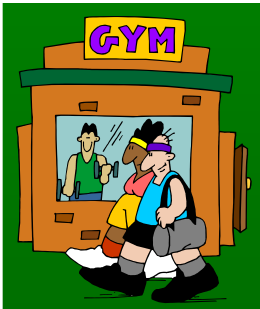

GYM

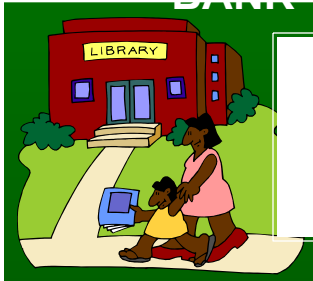

LIBRARY

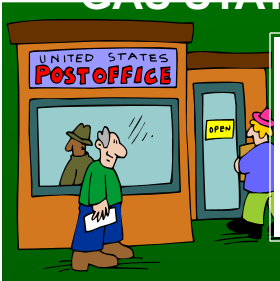

POST OFFICE

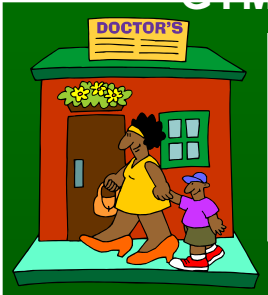

DOCTOR'S OFFICE

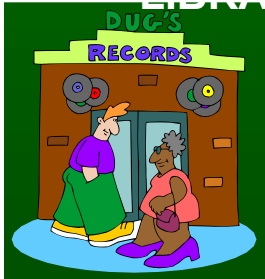

MUSIC STORE

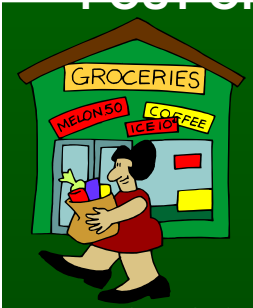

GROCERY

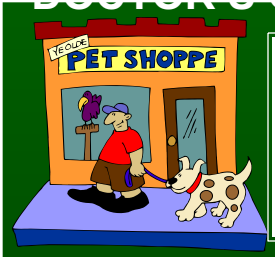

PET SHOPPE

O's

X's

Round Three - Bank

- What time will it be in 1 hour and 45 minutes?
- 1:30

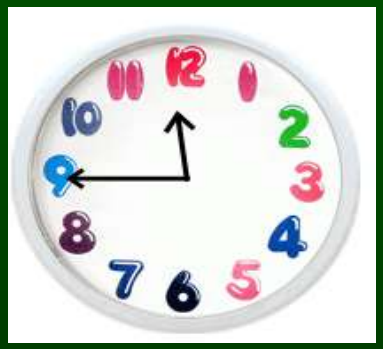

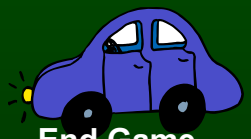

End Game

TIC TAC KNOW

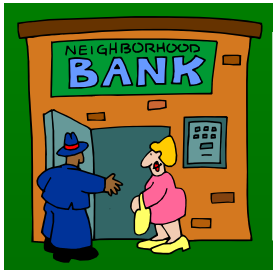

BANK

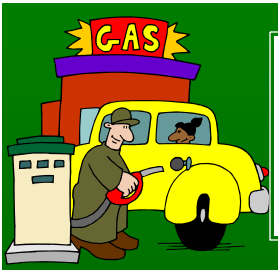

GAS STATION

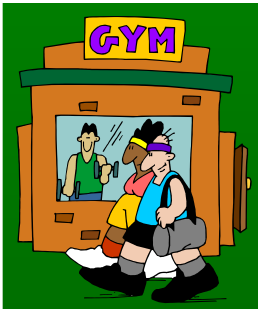

GYM

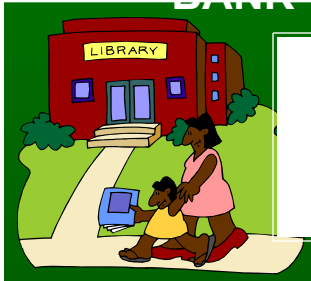

LIBRARY

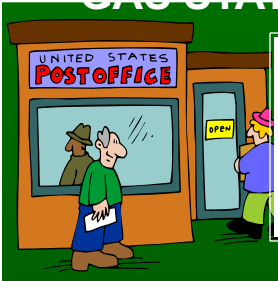

POST OFFICE

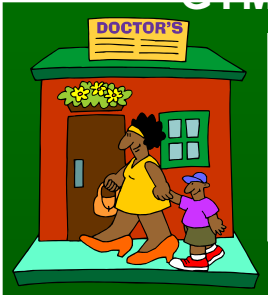

DOCTOR'S OFFICE

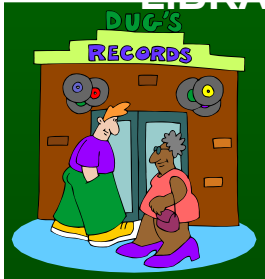

MUSIC STORE

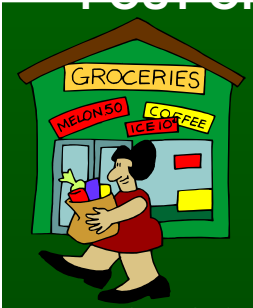

GROCERY

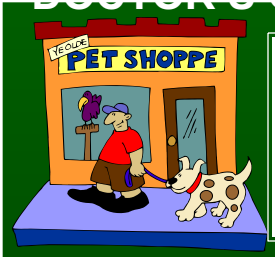

PET SHOPPE

O's

X's

Round Three – Gas Station

- What time will it be in 1 hour and 15 minutes?
- 4:15

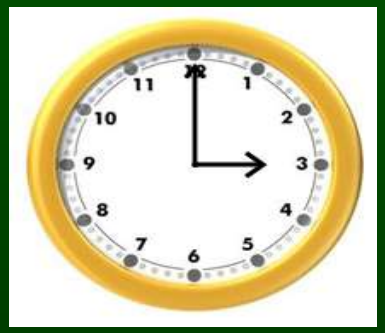

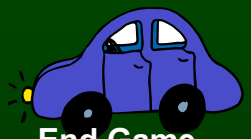

End Game

TIC TAC KNOW

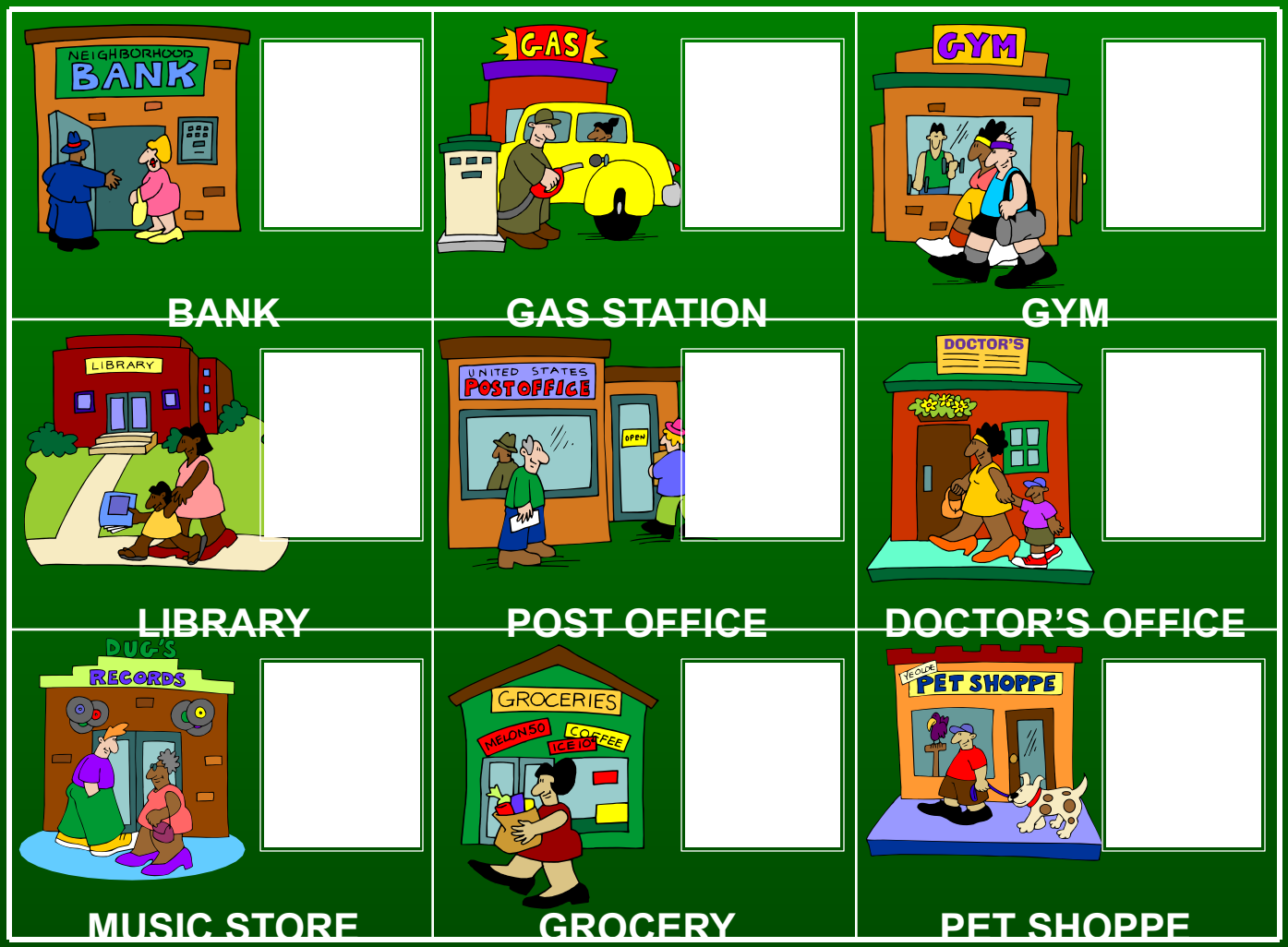

O's

X's

Round Three – Gym

- What time will it be in 1 hour and 30 minutes?
- 1:15

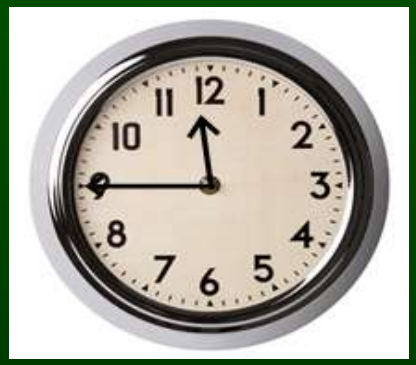

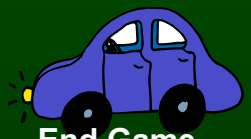

End Game

TIC TAC KNOW

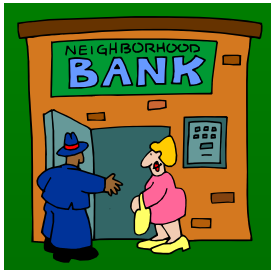

BANK

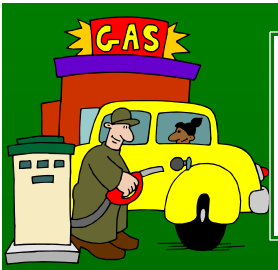

GAS STATION

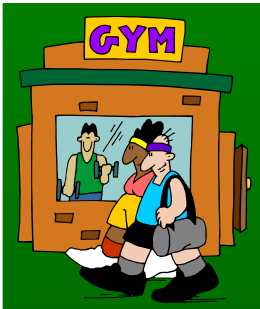

GYM

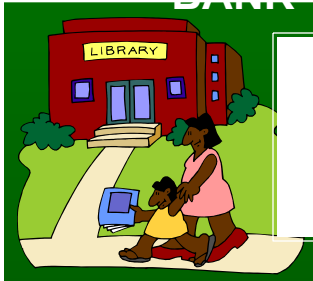

LIBRARY

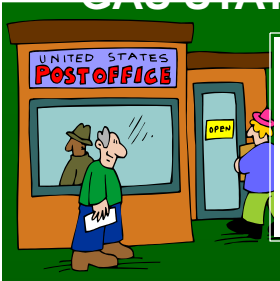

POST OFFICE

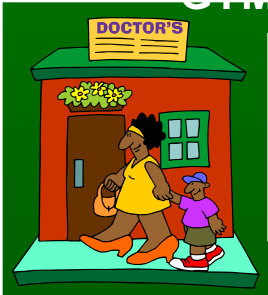

DOCTOR'S OFFICE

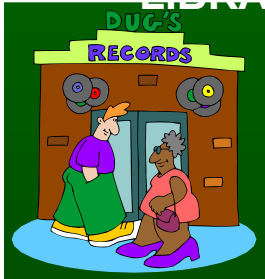

MUSIC STORE

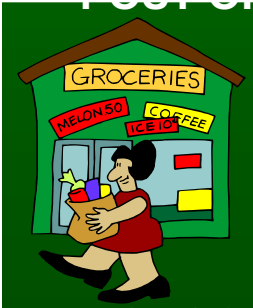

GROCERY

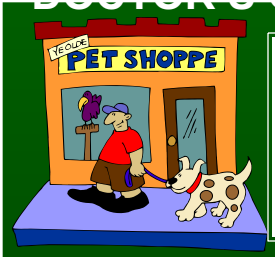

PET SHOPPE

O's

X's

Round Three – Library

- It is now a quarter past eleven. What time will it be in 1 hour and 15 minutes?
- 12:30

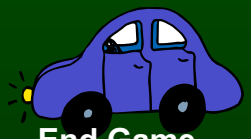

End Game

TIC TAC KNOW

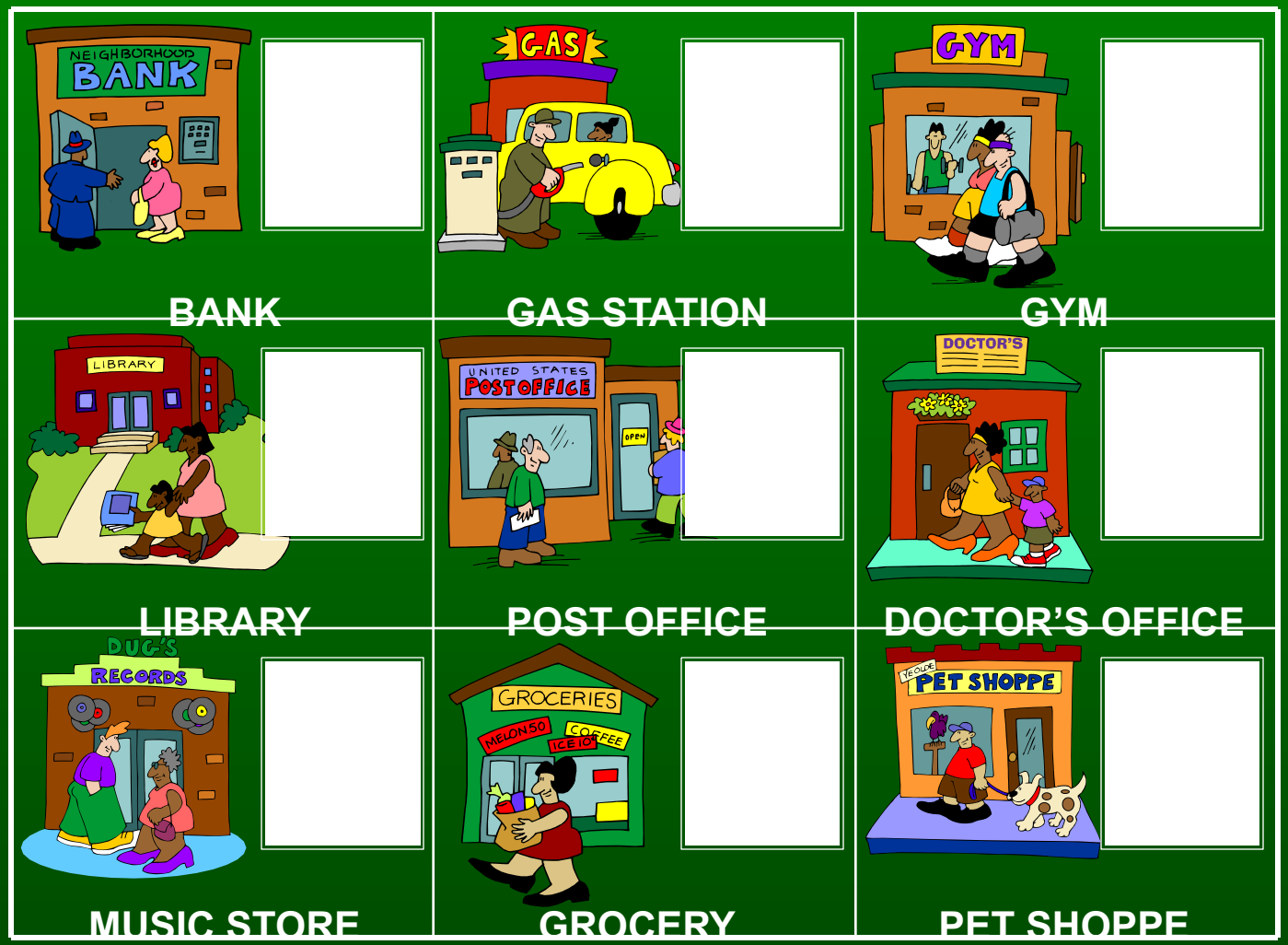

O's

X's

Round Three – Post Office

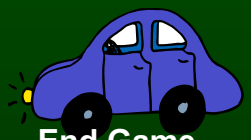

- It is now a quarter to six. What time will it be in 1 hour?
- 6:45 or a quarter to seven

End Game

TIC TAC KNOW

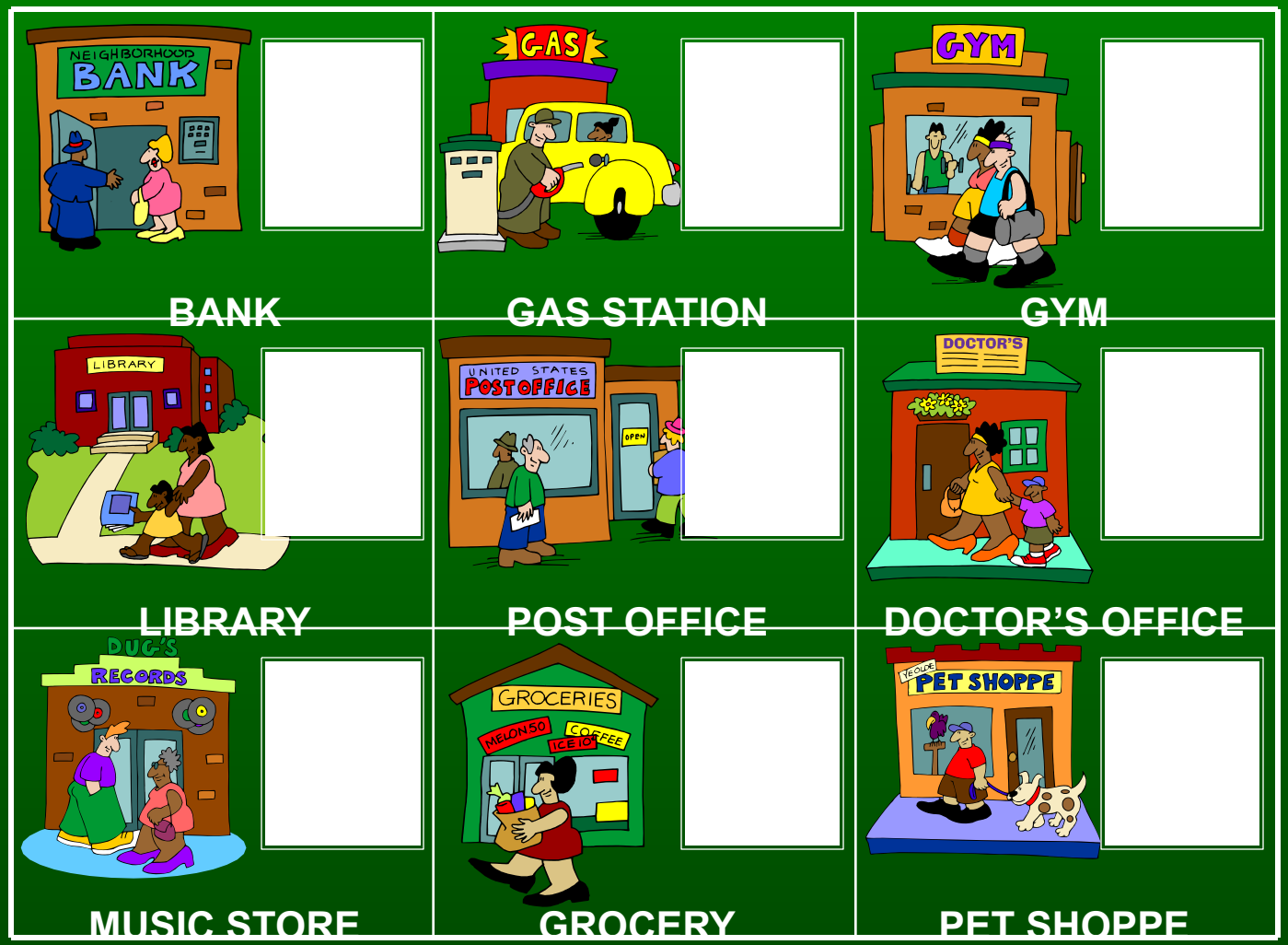

O's

X's

Round Three – Doctor's Office

- What time will it be in 1 hour and 15 minutes?
- 6:00

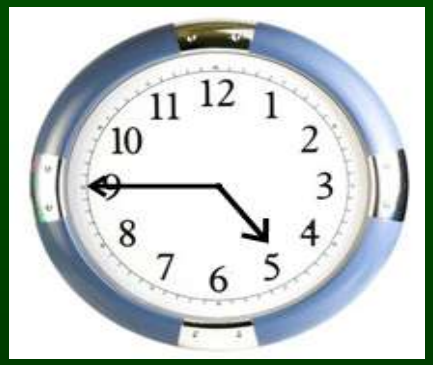

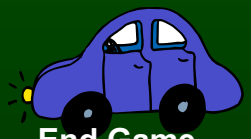

End Game

TIC TAC KNOW

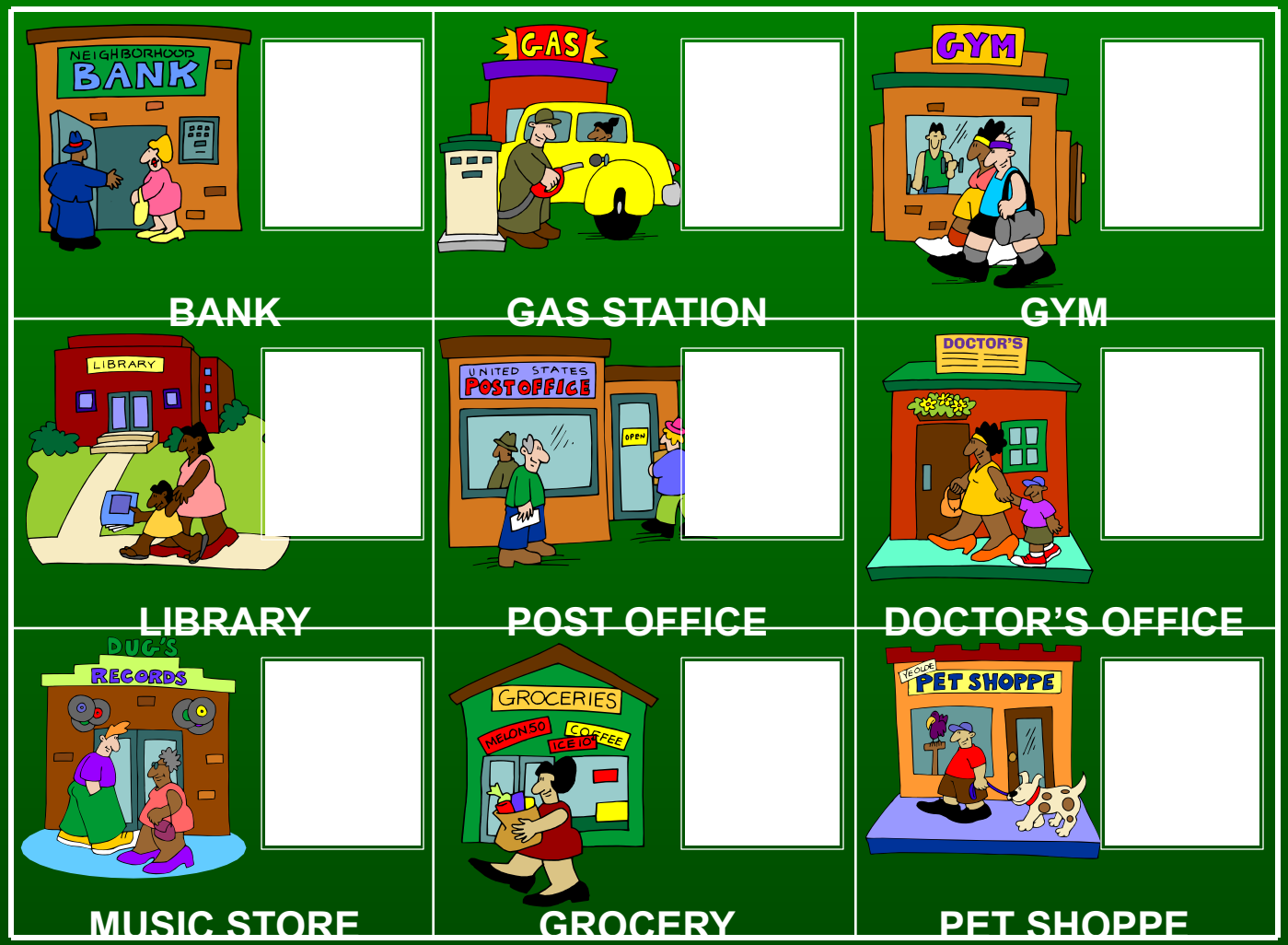

O's

X's

Round Three – Music Store

- What time will it be in 1 hour and 45 minutes?
- 7:30

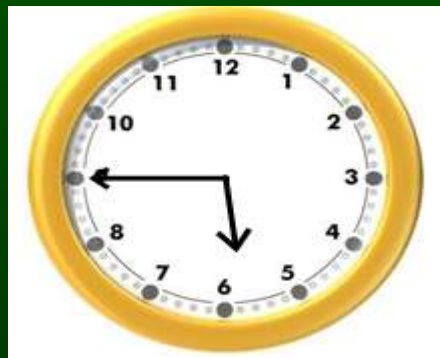

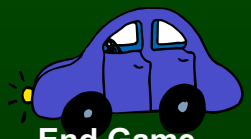

End Game

TIC TAC KNOW

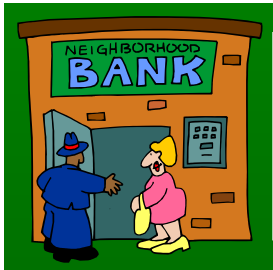

BANK

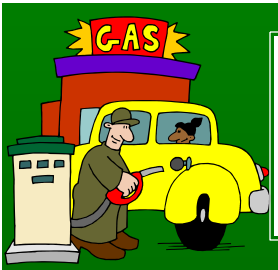

GAS STATION

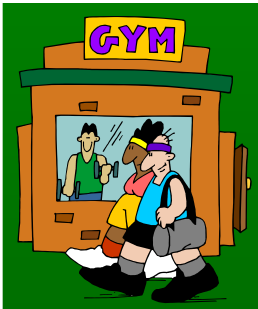

GYM

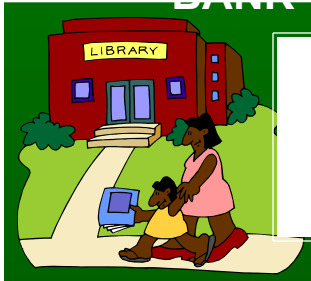

LIBRARY

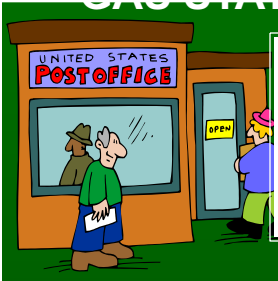

POST OFFICE

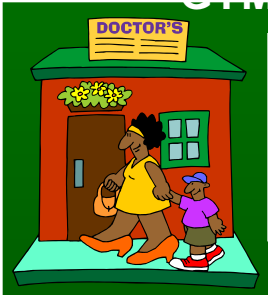

DOCTOR'S OFFICE

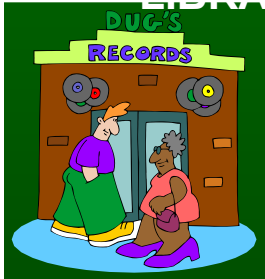

MUSIC STORE

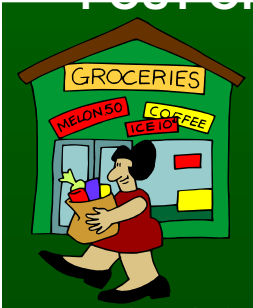

GROCERY

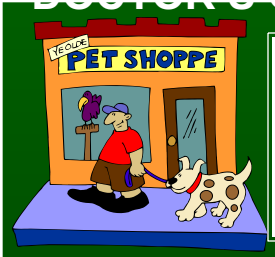

PET SHOPPE

O's

X's

Round Three – Grocery

- What time will it be in 1 hour and 30 minutes?
- 12:30

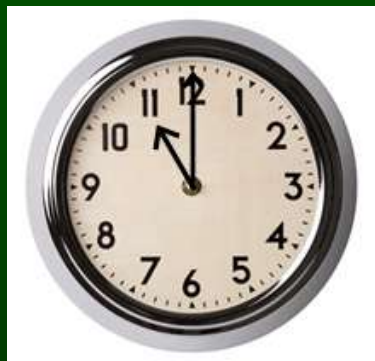

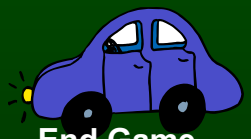

End Game

TIC TAC KNOW

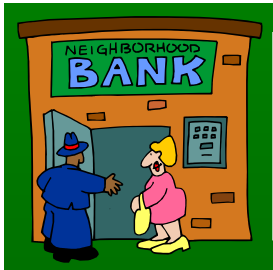

BANK

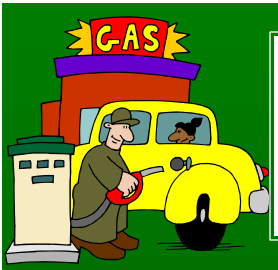

GAS STATION

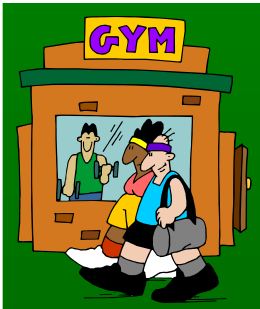

GYM

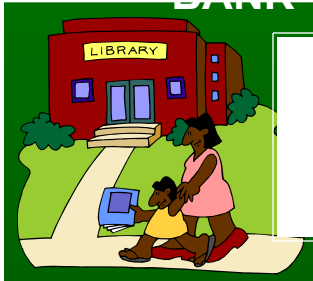

LIBRARY

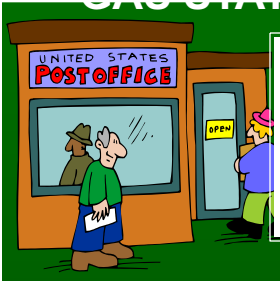

POST OFFICE

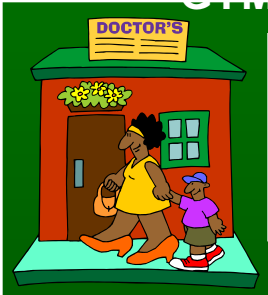

DOCTOR'S OFFICE

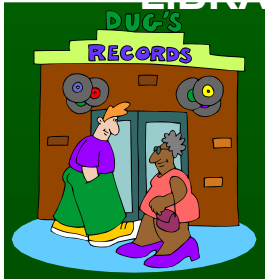

MUSIC STORE

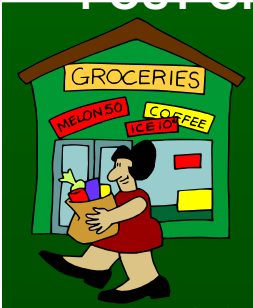

GROCERY

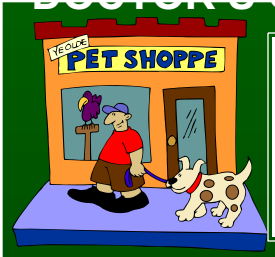

PET SHOPPE

O's

X's

Round Three – Pet Shoppe

- If it is now half past eight, what time will it be in 1 hour and 15 minutes?
- 9:45

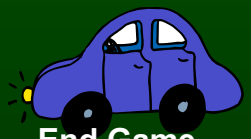

End Game

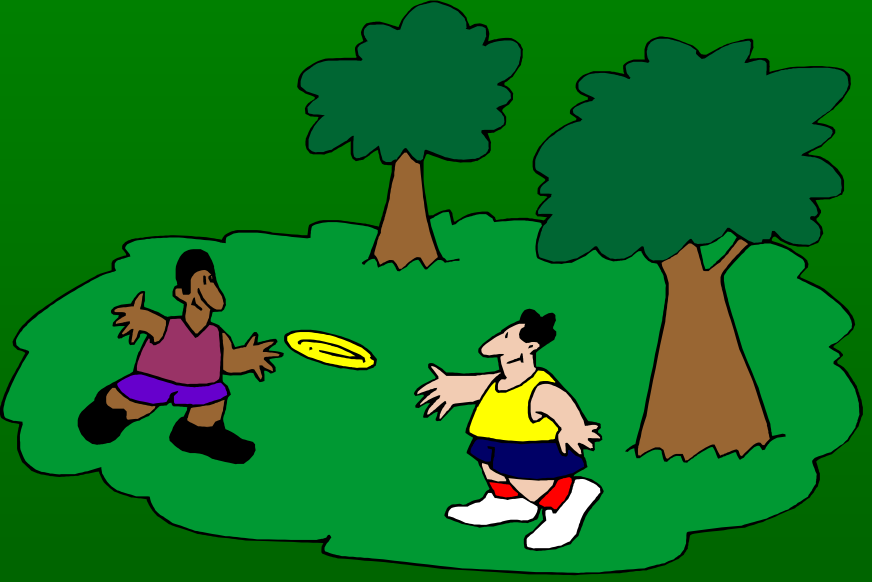

Thank You for Visiting TicTac Town. Come Again Soon!

TIC TAC KNOW

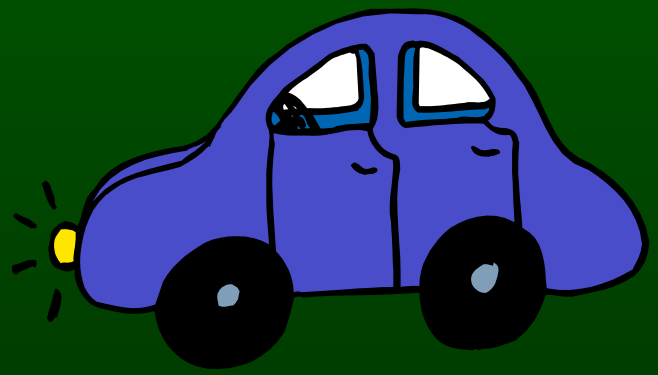

OWH

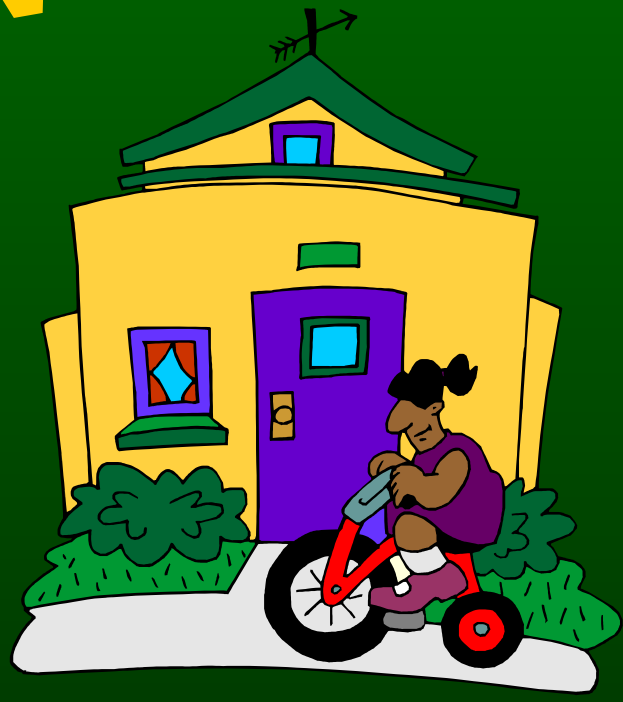