Lesson 21

Objective: Use visual models to add two fractions with related units using the denominators 2, 3, 4, 5, 6, 8, 10, and 12.

Suggested Lesson Structure

Fluency Practice	(12 minutes)
Application Problem	(5 minutes)
Concept Development	(33 minutes)
Student Debrief	(10 minutes)
Total Time	**(60 minutes)**

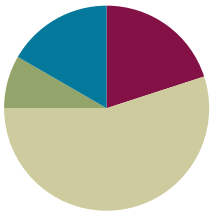

A NOTE ON STANDARDS ALIGNMENT:

In Lesson 21, students add fractions with related denominators where one denominator is a factor of the other. Students are able to generate equivalent fractions (**4.NF.1**) from their work in Topic B. It is a natural progression for students to be exposed to finding sums of fractions with unlike but related denominators where one denominator is a factor of the other. In Grade 5, students find sums and differences of fractions with unlike and unrelated denominators (**5.NF.1**). Lessons 20 and 21 prepare students to work with decimals in Module 6 where students add two fractions with like denominators of 100 (**4.NBT.5**).

Fluency Practice (12 minutes)

- Sprint: Subtract Fractions **4.NF.3** (9 minutes)
- Add Fractions **4.NF.3** (3 minutes)

Sprint: Subtract Fractions (9 minutes)

Materials: (S) Subtract Fractions Sprint

Note: This fluency activity reviews Lesson 17. In the Sprint's final quadrant, starting at Problem 31, there are a few problems which can be simplified (31, 32, 36, 37, 40, 41, and 43). Be accepting of answers in either form.

Add Fractions (3 minutes)

Materials: (S) Personal white board

Note: This fluency activity reviews Lesson 18.

T: (Write $\frac{5}{10} + \frac{3}{10} + \frac{1}{10} = \frac{\quad}{10}$.) On your personal white board, write the complete number sentence.

S: (Write $\frac{5}{10} + \frac{3}{10} + \frac{1}{10} = \frac{9}{10}$.)

T: (Write $\frac{5}{8} + \frac{2}{8} + \frac{1}{8} = \frac{\quad}{8}$.) Write the complete number sentence.

S: (Write $\frac{5}{8} + \frac{2}{8} + \frac{1}{8} = \frac{8}{8}$.)

T: (Write $\frac{5}{8} + \frac{2}{8} + \frac{1}{8} = \frac{8}{8}$.) Rename 8 eighths as a whole number.

S: (Write $\frac{5}{8} + \frac{2}{8} + \frac{1}{8} = \frac{8}{8} = 1$.)

This work is derived from Eureka Math ™ and licensed by Great Minds. ©2015-Great Minds. eureka math.org
This file derived from G4-M5-TE-1.3.0-06.2015
This work is licensed under a Creative Commons Attribution-NonCommercial-ShareAlike 3.0 Unported License.

Continue the process with $\frac{2}{6}+\frac{3}{6}+\frac{1}{6}$.

T: (Write $\frac{2}{3}+\frac{1}{3}+\frac{2}{3}=\frac{\_}{3}$.) Complete the equation.

S: (Write $\frac{2}{3}+\frac{1}{3}+\frac{2}{3}=\frac{5}{3}$.)

T: How many thirds are in 1?

S: 3 thirds.

T: Write $\frac{5}{3}$ as a mixed number.

S: (Write $\frac{2}{3}+\frac{1}{3}+\frac{2}{3}=\frac{5}{3}=1\frac{2}{3}$.)

Continue the process with $\frac{5}{8}+\frac{5}{8}+\frac{5}{8}$.

Application Problem (5 minutes)

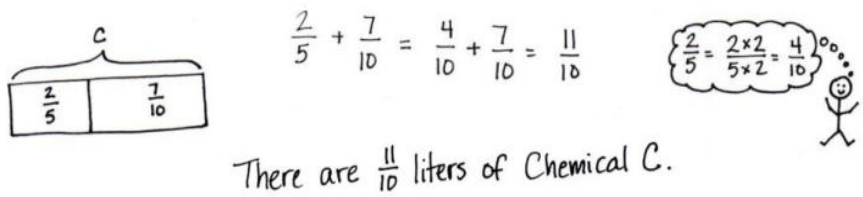

Two-fifths liter of chemical A was added to $\frac{7}{10}$ liter of chemical B to make chemical C. How many liters of chemical C are there?

Note: This Application Problem builds on the work of Lesson 20 where students learned to add two fractions with related units. This Application Problem bridges to today's lesson where students again add two fractions with related units, but this time, they use number bonds to write the sums as mixed numbers.

Concept Development (33 minutes)

Materials: (S) Personal white board

Problem 1:

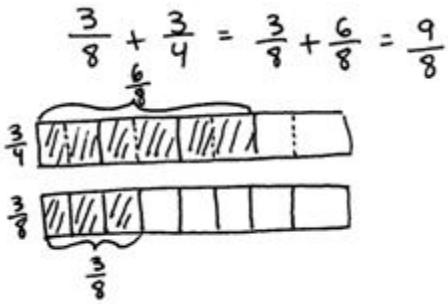

Add two fractions with related units modeled with a tape diagram. Use a number bond to rename the sum as a mixed number.

T: Solve $\frac{3}{8}+\frac{3}{4}$. Work with your partner to draw tape diagrams to represent each fraction. Decompose the larger unit into smaller units as we did in Lesson 20. Solve and write a complete number sentence to show your answer. Explain the process that you used.

This work is derived from Eureka Math ™ and licensed by Great Minds. ©2015-Great Minds. eureka math.org
This file derived from G4-M5-TE-1.3.0-06.2015
This work is licensed under a Creative Commons Attribution-NonCommercial-ShareAlike 3.0 Unported License.

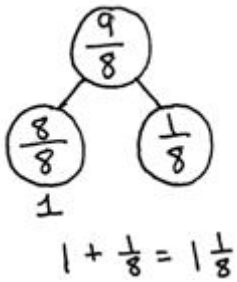

S: (Write $\frac{3}{8}+\frac{6}{8}=\frac{9}{8}$.) We drew tape diagrams to show eighths and fourths and then shaded in $\frac{3}{8}$ of one and $\frac{3}{4}$ of the other. We decomposed the larger unit of fourths into eighths and found that $\frac{3}{4}=\frac{6}{8}$.

T: Is $\frac{9}{8}$ greater than 1 or less than 1?

S: It's greater than 1. Since $\frac{8}{8}$ is equal to 1, $\frac{9}{8}$ is greater than 1.

T: Draw a number bond to show $\frac{9}{8}$ as a whole and $\frac{8}{8}$ as a part.

S: (Draw a number bond as shown to the right.)

T: In the complete number sentence, show the mixed number equal to $\frac{9}{8}$.

S: (Write $\frac{3}{8}+\frac{6}{8}=\frac{9}{8}=1\frac{1}{8}$.)

Repeat with $\frac{2}{5}+\frac{7}{10}$ from the Application Problem, drawing the number bond to name the mixed number.

Problem 2:

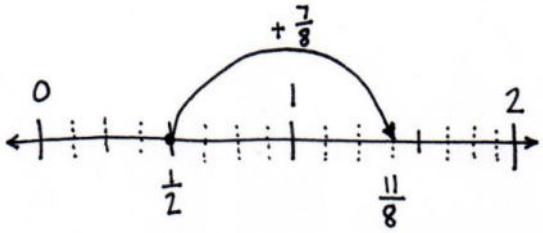

Add two fractions with related units using a number line and number bonds. Use a number bond to rename the sum as a mixed number.

T: Write $\frac{1}{2}+\frac{7}{8}$.

T: Will the sum be greater or less than 1?

S: Greater.

T: Draw a number line, labeling the whole numbers and the larger unit. Decompose the larger unit to show the smaller unit. Show the addition with arrows, and then, write a number sentence. (Allow students time to work.)

T: With your partner, review the process you used.

S: We estimated that the sum would be greater than 1, since we were adding a half to a fraction greater than 1 half. We drew a number line from 0 to 2 and then labeled the whole numbers. Halves are the larger unit, so we marked and labeled 1 half. Then, we marked the intervals for the eighths. We drew an arrow to show $\frac{1}{2}+\frac{7}{8}$. → $\frac{4}{8}+\frac{7}{8}=\frac{11}{8}$. → $\frac{1}{2}+\frac{7}{8}=\frac{11}{8}$.

NOTES ON MULTIPLE MEANS OF REPRESENTATION:

Ease the task of speaking in English to review the process of adding $\frac{1}{2}+\frac{7}{8}$ for English language learners by providing sentence frames. However, if students are otherwise unable to fully express themselves, allow discussion in their first language, or if writing is easier, have students journal.

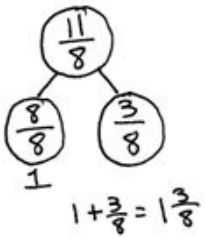

T: Draw a number bond to rename $\frac{11}{8}$ as a mixed number. Write the mixed number in the complete number sentence.

S: (Draw a number bond as shown to the right. Write $\frac{11}{8}=\frac{8}{8}+\frac{3}{8}=1\frac{3}{8}$.)

Repeat with $\frac{5}{6}+\frac{2}{3}$.

This work is derived from Eureka Math ™ and licensed by Great Minds. ©2015-Great Minds. eureka math.org
This file derived from G4-M5-TE-1.3.0-06.2015
This work is licensed under a Creative Commons Attribution-NonCommercial-ShareAlike 3.0 Unported License.

Problem 3: Add two fractions with related units without using a model. Express the answer as a mixed number.

T: Write $\frac{3}{4}+\frac{6}{8}$. With a partner, determine the sum of $\frac{3}{4}$ and $\frac{6}{8}$ by converting to equivalent fractions. Explain the process that you used.

S: (Write $\frac{3}{4}=\frac{3\times 2}{4\times 2}=\frac{6}{8}$ and $\frac{6}{8}+\frac{6}{8}=\frac{12}{8}$. Explain the process.)

T: Express $\frac{12}{8}$ as a mixed number using a number bond.

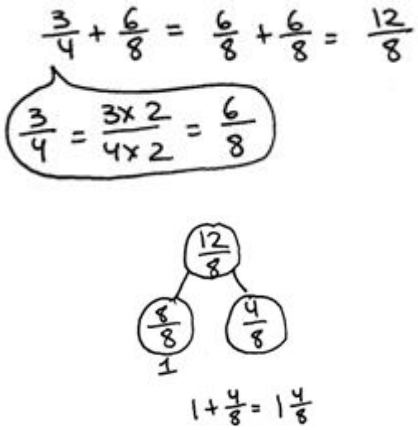

S: (Draw a number bond as shown to the right. Write $\frac{12}{8}=\frac{8}{8}+\frac{4}{8}=1\frac{4}{8}$.)

Problem Set (10 minutes)

Students should do their personal best to complete the Problem Set within the allotted 10 minutes. For some classes, it may be appropriate to modify the assignment by specifying which problems they work on first. Some problems do not specify a method for solving. Students should solve these problems using the RDW approach used for Application Problems.

Student Debrief (10 minutes)

Lesson Objective: Use visual models to add two fractions with related units using the denominators 2, 3, 4, 5, 6, 8, 10, and 12.

The Student Debrief is intended to invite reflection and active processing of the total lesson experience.

Invite students to review their solutions for the Problem Set. They should check work by comparing answers with a partner before going over answers as a class. Look for misconceptions or misunderstandings that can be addressed in the Debrief. Guide students in a conversation to debrief the Problem Set and process the lesson.

Any combination of the questions below may be used to lead the discussion.

- What was the complexity of the Problem Set for today's lesson (Lesson 21) as compared to yesterday's Problem Set (Lesson 20)?

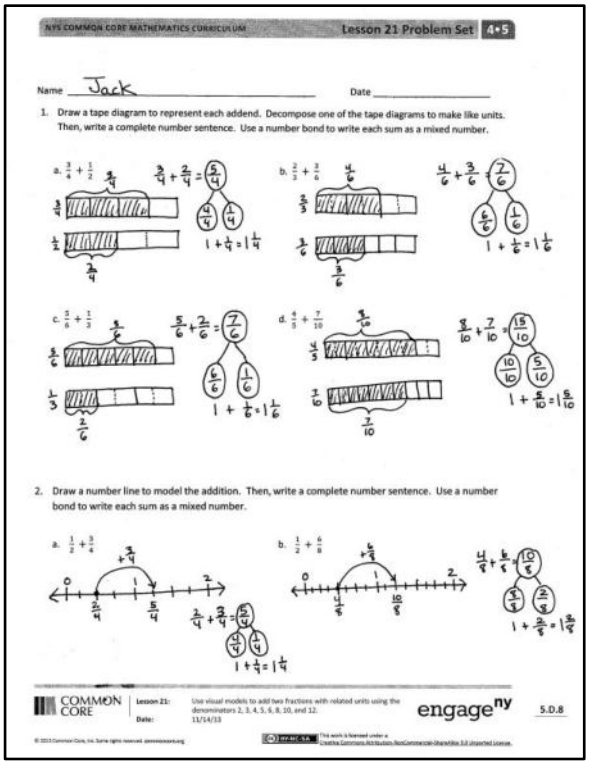

- How do number bonds help to show fractions as mixed numbers?

NYS COMMON CORE MATHEMATICS CURRICULUM Lesson 21 Problem Set 4•5

Name Jack Date

1. Draw a tape diagram to represent each addend. Decompose one of the tape diagrams to make like units. Then, write a complete number sentence. Use a number bond to write each sum as a mixed number.

2. Draw a number line to model the addition. Then, write a complete number sentence. Use a number bond to write each sum as a mixed number.

COMMON CORE Lesson 21: Use visual models to add two fractions with related units using the denominators 2, 3, 4, 5, 6, 8, 10, and 12. Date: 11/14/13 engage^ny 5.D.8

This work is derived from Eureka Math ™ and licensed by Great Minds. ©2015-Great Minds. eureka math.org
This file derived from G4-M5-TE-1.3.0-06.2015
This work is licensed under a Creative Commons Attribution-NonCommercial-ShareAlike 3.0 Unported License.

- What benefit can you see in expressing a fraction as a mixed number or a mixed number as a fraction?
- Compare Problems 1(a) and 2(a). Which strategy worked better for you? Explain.
- How did the Application Problem connect to today's lesson?

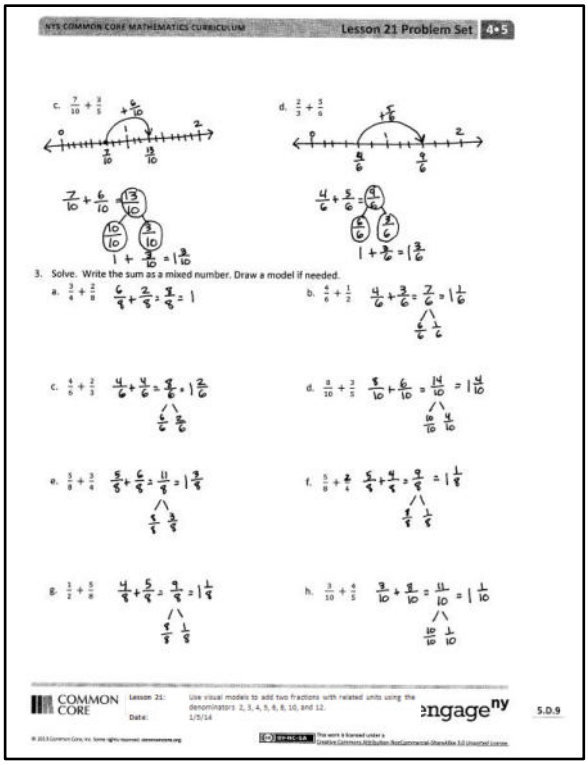
NYS COMMON CORE MATHEMATICS CURRICULUM Lesson 21 Problem Set 4•5

3. Solve. Write the sum as a mixed number. Draw a model if needed.

COMMON CORE Lesson 21: Use visual models to add two fractions with related units using the denominators 2, 3, 4, 5, 6, 8, 10, and 12. Date: 1/5/14 engage^ny 5.D.9

Exit Ticket (3 minutes)

After the Student Debrief, instruct students to complete the Exit Ticket. A review of their work will help with assessing students' understanding of the concepts that were presented in today's lesson and planning more effectively for future lessons. The questions may be read aloud to the students.

This work is derived from Eureka Math ™ and licensed by Great Minds. ©2015-Great Minds. eureka math.org
This file derived from G4-M5-TE-1.3.0-06.2015
This work is licensed under a Creative Commons Attribution-NonCommercial-ShareAlike 3.0 Unported License.

A

Number Correct: _____

Subtract Fractions

1.	$2 - 1 =$	
2.	$\frac{2}{2} - \frac{1}{2} =$	
3.	$1 - \frac{1}{2} =$	
4.	$3 - 1 =$	
5.	$\frac{3}{3} - \frac{1}{3} =$	
6.	$1 - \frac{1}{3} =$	
7.	$8 - 1 =$	
8.	$\frac{8}{8} - \frac{1}{8} =$	
9.	$1 - \frac{1}{8} =$	
10.	$5 - 1 =$	
11.	$\frac{5}{5} - \frac{1}{5} =$	
12.	$1 - \frac{1}{5} =$	
13.	$1 - \frac{2}{5} =$	
14.	$1 - \frac{4}{5} =$	
15.	$1 - \frac{3}{5} =$	
16.	$1 - \frac{1}{4} =$	
17.	$1 - \frac{3}{4} =$	
18.	$1 - \frac{1}{10} =$	
19.	$1 - \frac{9}{10} =$	
20.	$1 - \frac{3}{10} =$	
21.	$1 - \frac{7}{10} =$	
22.	$4 - 2 =$	

23.	$\frac{4}{3} - \frac{2}{3} =$	
24.	$1\frac{1}{3} - \frac{2}{3} =$	
25.	$1\frac{2}{3} - \frac{1}{3} =$	
26.	$7 - 4 =$	
27.	$\frac{7}{5} - \frac{4}{5} =$	
28.	$1\frac{2}{5} - \frac{4}{5} =$	
29.	$1\frac{4}{5} - \frac{2}{5} =$	
30.	$5 - 3 =$	
31.	$\frac{5}{4} - \frac{3}{4} =$	
32.	$1\frac{1}{4} - \frac{3}{4} =$	
33.	$1\frac{3}{4} - \frac{1}{4} =$	
34.	$1 - \frac{3}{8} =$	
35.	$1 - \frac{7}{8} =$	
36.	$1\frac{7}{8} - \frac{3}{8} =$	
37.	$1\frac{3}{8} - \frac{7}{8} =$	
38.	$1 - \frac{1}{6} =$	
39.	$1 - \frac{5}{6} =$	
40.	$1\frac{5}{6} - \frac{1}{6} =$	
41.	$1\frac{1}{6} - \frac{5}{6} =$	
42.	$1 - \frac{5}{12} =$	
43.	$1\frac{1}{12} - \frac{7}{12} =$	
44.	$1\frac{4}{15} - \frac{13}{15} =$	

This work is derived from Eureka Math ™ and licensed by Great Minds. ©2015-Great Minds. eureka math.org
This file derived from G4-M5-TE-1.3.0-06.2015
This work is licensed under a Creative Commons Attribution-NonCommercial-ShareAlike 3.0 Unported License.

B

Subtract Fractions

Number Correct: _____

Improvement: _____

1.	$3 - 1 =$	
2.	$\frac{3}{3} - \frac{1}{3} =$	
3.	$1 - \frac{1}{3} =$	
4.	$2 - 1 =$	
5.	$\frac{2}{2} - \frac{1}{2} =$	
6.	$1 - \frac{1}{2} =$	
7.	$6 - 1 =$	
8.	$\frac{6}{6} - \frac{1}{6} =$	
9.	$1 - \frac{1}{6} =$	
10.	$10 - 1 =$	
11.	$\frac{10}{10} - \frac{1}{10} =$	
12.	$1 - \frac{1}{10} =$	
13.	$1 - \frac{2}{10} =$	
14.	$1 - \frac{4}{10} =$	
15.	$1 - \frac{3}{10} =$	
16.	$1 - \frac{1}{5} =$	
17.	$1 - \frac{4}{5} =$	
18.	$1 - \frac{1}{8} =$	
19.	$1 - \frac{7}{8} =$	
20.	$1 - \frac{3}{8} =$	
21.	$1 - \frac{5}{8} =$	
22.	$5 - 3 =$	

23.	$\frac{5}{4} - \frac{3}{4} =$	
24.	$1\frac{1}{4} - \frac{3}{4} =$	
25.	$1\frac{3}{4} - \frac{1}{4} =$	
26.	$8 - 4 =$	
27.	$\frac{8}{5} - \frac{4}{5} =$	
28.	$1\frac{3}{5} - \frac{4}{5} =$	
29.	$1\frac{4}{5} - \frac{3}{5} =$	
30.	$7 - 5 =$	
31.	$\frac{7}{6} - \frac{5}{6} =$	
32.	$1\frac{1}{6} - \frac{5}{6} =$	
33.	$1\frac{5}{6} - \frac{1}{6} =$	
34.	$1 - \frac{5}{8} =$	
35.	$1 - \frac{7}{8} =$	
36.	$1\frac{7}{8} - \frac{5}{8} =$	
37.	$1\frac{5}{8} - \frac{7}{8} =$	
38.	$1 - \frac{1}{4} =$	
39.	$1 - \frac{3}{4} =$	
40.	$1\frac{3}{4} - \frac{1}{4} =$	
41.	$1\frac{1}{4} - \frac{3}{4} =$	
42.	$1 - \frac{7}{12} =$	
43.	$1\frac{1}{12} - \frac{5}{12} =$	
44.	$1\frac{7}{15} - \frac{11}{15} =$	

This work is derived from Eureka Math ™ and licensed by Great Minds. ©2015-Great Minds. eureka math.org
This file derived from G4-M5-TE-1.3.0-06.2015

This work is licensed under a Creative Commons Attribution-NonCommercial-ShareAlike 3.0 Unported License.

Name _____ Date _____

1. Draw a tape diagram to represent each addend. Decompose one of the tape diagrams to make like units. Then, write a complete number sentence. Use a number bond to write each sum as a mixed number.

a. $\frac{3}{4} + \frac{1}{2}$

b. $\frac{2}{3} + \frac{3}{6}$

c. $\frac{5}{6} + \frac{1}{3}$

d. $\frac{4}{5} + \frac{7}{10}$

2. Draw a number line to model the addition. Then, write a complete number sentence. Use a number bond to write each sum as a mixed number.

a. $\frac{1}{2} + \frac{3}{4}$

b. $\frac{1}{2} + \frac{6}{8}$

This work is derived from Eureka Math ™ and licensed by Great Minds. ©2015-Great Minds. eureka math.org
This file derived from G4-M5-TE-1.3.0-06.2015
This work is licensed under a Creative Commons Attribution-NonCommercial-ShareAlike 3.0 Unported License.

c. $\frac{7}{10} + \frac{3}{5}$

d. $\frac{2}{3} + \frac{5}{6}$

3. Solve. Write the sum as a mixed number. Draw a model if needed.

a. $\frac{3}{4} + \frac{2}{8}$

b. $\frac{4}{6} + \frac{1}{2}$

c. $\frac{4}{6} + \frac{2}{3}$

d. $\frac{8}{10} + \frac{3}{5}$

e. $\frac{5}{8} + \frac{3}{4}$

f. $\frac{5}{8} + \frac{2}{4}$

g. $\frac{1}{2} + \frac{5}{8}$

h. $\frac{3}{10} + \frac{4}{5}$

This work is derived from Eureka Math ™ and licensed by Great Minds. ©2015-Great Minds. eureka math.org
This file derived from G4-M5-TE-1.3.0-06.2015
This work is licensed under a Creative Commons Attribution-NonCommercial-ShareAlike 3.0 Unported License.

Name _____ Date _____

Solve. Write a complete number sentence. Use a number bond to write each sum as a mixed number. Use a model if needed.

1. $\frac{1}{4} + \frac{7}{8}$

2. $\frac{2}{3} + \frac{7}{12}$

This work is derived from Eureka Math ™ and licensed by Great Minds. ©2015-Great Minds. eureka math.org
This file derived from G4-M5-TE-1.3.0-06.2015
This work is licensed under a Creative Commons Attribution-NonCommercial-ShareAlike 3.0 Unported License.

Name _____ Date _____

1. Draw a tape diagram to represent each addend. Decompose one of the tape diagrams to make like units. Then, write a complete number sentence. Use a number bond to write each sum as a mixed number.

a. $\frac{7}{8} + \frac{1}{4}$

b. $\frac{4}{8} + \frac{2}{4}$

c. $\frac{4}{6} + \frac{1}{2}$

d. $\frac{3}{5} + \frac{8}{10}$

2. Draw a number line to model the addition. Then, write a complete number sentence. Use a number bond to write each sum as a mixed number.

a. $\frac{1}{2} + \frac{5}{8}$

b. $\frac{3}{4} + \frac{3}{8}$

This work is derived from Eureka Math ™ and licensed by Great Minds. ©2015-Great Minds. eureka math.org
This file derived from G4-M5-TE-1.3.0-06.2015
This work is licensed under a Creative Commons Attribution-NonCommercial-ShareAlike 3.0 Unported License.

c. $\frac{4}{10} + \frac{4}{5}$

d. $\frac{1}{3} + \frac{5}{6}$

3. Solve. Write the sum as a mixed number. Draw a model if needed.

a. $\frac{1}{2} + \frac{6}{8}$

b. $\frac{7}{8} + \frac{3}{4}$

c. $\frac{5}{6} + \frac{1}{3}$

d. $\frac{9}{10} + \frac{2}{5}$

e. $\frac{4}{12} + \frac{3}{4}$

f. $\frac{1}{2} + \frac{5}{6}$

g. $\frac{3}{12} + \frac{5}{6}$

h. $\frac{7}{10} + \frac{4}{5}$

This work is derived from Eureka Math ™ and licensed by Great Minds. ©2015-Great Minds. eureka math.org
This file derived from G4-M5-TE-1.3.0-06.2015
This work is licensed under a Creative Commons Attribution-NonCommercial-ShareAlike 3.0 Unported License.