Lesson 3

Objective: Express metric capacity measurements in terms of a smaller unit; model and solve addition and subtraction word problems involving metric capacity.

Suggested Lesson Structure

Fluency Practice	(12 minutes)
Application Problem	(8 minutes)
Concept Development	(30 minutes)
Student Debrief	(10 minutes)
Total Time	**(60 minutes)**

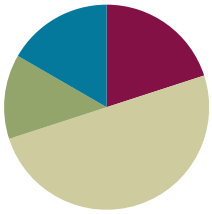

NOTES ON STANDARDS ALIGNMENT:

In Module 2, students convert metric capacity units to add and subtract mixed units. This lesson builds on the content of **2.MD.5** and **3.MD.2**.

Occasionally, students work beyond the **4.MD.1** and **4.MD.2** standards by converting from a smaller unit to a larger unit. They do this by connecting metric units to place value units.

Develop students' basic number sense to make these conversions, and always accept answers in the smaller unit.

Fluency Practice (12 minutes)

- Convert Units **4.MD.1** (3 minutes)
- Unit Counting **4.MD.1** (5 minutes)
- Add and Subtract Meters and Centimeters **4.MD.2** (4 minutes)

Convert Units (3 minutes)

Materials: (S) Personal white board

Note: Isolated review builds fluency with conversion so that students can use this skill as a tool for solving word problems.

T: (Write 1 m = ____ cm.) 1 meter is how many centimeters?

S: 100 centimeters.

Repeat the process with the following possible sequence: 2 m, 4 m, 4 m 50 cm, 8 m 50 cm, 8 m 5 cm, and 6 m 35 cm.

T: (Write 1,000 m = ____ km.) 1,000 meters is the same as how many kilometers?

S: 1 kilometer.

Repeat the process with the following possible sequence: 2,000 m, 3,000 m, 6,000 m, and 9,000 m.

T: (Project a number bond with 2 kilometers written as the whole, 1 kilometer as one of the parts, and ____ m as the other part.) Fill in the unknown part.

S: (Write a number bond with 2 kilometers as the whole, 1 kilometer as one of the parts, and 1,000 m as the other part.)

This work is derived from Eureka Math ™ and licensed by Great Minds. ©2015-Great Minds. eureka math.org
This file derived from G4-M2-TE-1.3.0-07.2015
This work is licensed under a Creative Commons Attribution-NonCommercial-ShareAlike 3.0 Unported License.

T: Write the whole as an addition sentence with mixed units.

S: (Write 1 km + 1,000 m = 2 km.)

Repeat the process with the following possible sequence: 2 km + 1,000 m = 3 km and 1,000 m + 7 km = 8 km.

Unit Counting (5 minutes)

Note: This fluency activity deepens student understanding of the composition and decomposition of units, laying a foundation for adding and subtracting grams and kilograms. The numbers in bold type indicate the point at which the direction of the counting changes.

Direct students to count by grams in the following sequence, letting them know with gestures when to change direction in counting:

- 500 g, 1,000 g, 1,500 g, 2,000 g, 2,500 g, **3,000 g**, 2,500 g, 2,000 g, 1,500 g, 1,000 g, 500 g
- 500 g, 1 kg, 1,500 g, 2 kg, 2,500 g, **3 kg**, 2,500 g, 2 kg, 1,500 g, 1 kg, 500 g
- 500 g, 1 kg, 1 kg 500 g, 2 kg, 2 kg 500 g, **3 kg**, 2 kg 500 g, 2 kg, 1 kg 500 g, 1 kg, 500 g
- 200 g, 400 g, 600 g, 800 g, 1 kg, 1 kg 200 g, 1 kg 400 g, 1 kg 600 g, 1 kg 800 g, 2 kg
- 600 g, 1,200 g, 1,800 g, 2,400 g, **3 kg**, 2,400 g, 1,800 g, 1,200 g, 600 g
- 600 g, 1 kg 200 g, 1 kg 800 g, 2 kg 400 g, **3 kg**, 2 kg 400 g, 1 kg 800 g, 1 kg 200 g, 600 g

Add and Subtract Meters and Centimeters (4 minutes)

Materials: (S) Personal white board

Note: Reviewing this concept from Lesson 1 helps students work towards mastery of adding and subtracting meters and centimeters.

T: Write 560 cm + 230 cm = ____. Below it, write ____ m ____ cm + ____ m ____ cm = _____ m ____ cm on your personal white boards. Now, complete the two addition sentences.

S: (Write 560 cm + 230 cm = 790 cm. Below it, write 5 m 60 cm + 2 m 30 cm = 7 m 90 cm.)

Repeat the process with the following possible sequence: 650 cm – 230 cm and 470 cm + 520 cm.

This work is derived from Eureka Math ™ and licensed by Great Minds. ©2015-Great Minds. eureka math.org
This file derived from G4-M2-TE-1.3.0-07.2015
This work is licensed under a Creative Commons Attribution-NonCommercial-ShareAlike 3.0 Unported License.

Application Problem (8 minutes)

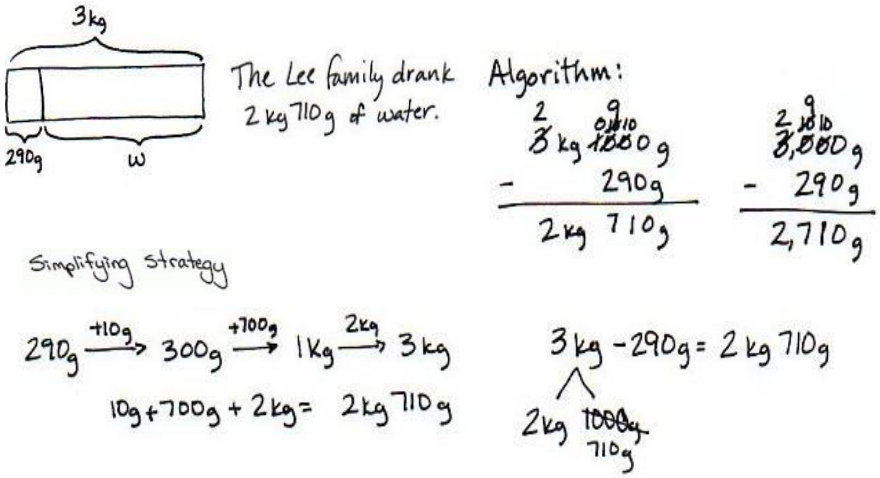

A liter of water weighs 1 kilogram. The Lee family took 3 liters of water with them on a hike. At the end of the hike, they had 290 grams of water left. How much water did they drink? Draw a tape diagram, and solve using an algorithm or a simplifying strategy.

NOTES ON MULTIPLE MEANS OF ACTION AND EXPRESSION:

Scaffold constructed responses with sentence frames, such as, "The Lee family drank ____ of water." Or, have students dictate their responses to a partner. Provide sheets with pre-formatted tape diagrams that can be slipped inside personal white boards, or use virtual manipulatives as an alternative.

Note: This Application Problem reviews working with grams and kilograms from Lesson 2 while connecting to today's work with liters. Students can express kilograms in terms of grams and subtract to solve a measurement word problem involving a tape diagram. Students may also recall that 1 milliliter of water weighs 1 gram and use this fact to report their answer in liters and milliliters.

Concept Development (30 minutes)

Materials: (T) 3-liter beaker, bucket of water (S) 3-liter graduated beaker (marked with liters and milliliters), bucket of water, personal white board

Note: For Problem 1, students should work in groups of three students each.

Problem 1: Compare the sizes and note the relationship between 1 liter and 1 milliliter.

T: Point to the mark on your beaker that says 1 liter.

T: Pour water into your beaker until you reach that amount. Now, how many **milliliters** are in your beaker?

S: 1,000 mL.

T: How do you know?

S: 1 liter is the same as 1,000 milliliters. The beaker shows both measurements on the scale.

T: (Write 1 L = 1,000 mL on the board.)

This work is derived from Eureka Math ™ and licensed by Great Minds. ©2015-Great Minds. eureka math.org
This file derived from G4-M2-TE-1.3.0-07.2015
This work is licensed under a Creative Commons Attribution-NonCommercial-ShareAlike 3.0 Unported License.

T: With your partner, locate 1,500 mL and pour in more water to measure 1,500 mL. Now, how many liters do you have?

S: Less than 2 but more than 1 liter. → 1 liter 500 milliliters.

T: Yes, just like we named mixed units of kilograms and grams in the last lesson, we can use mixed units of liters and milliliters by using both sides of the scale on the beaker.

T: (Write 1 L 500 mL = 1,500 mL on the board.)

T: Pour water to measure 2 liters. How many milliliters are equal to 2 liters?

S: 2,000 milliliters.

T: Pour more water to measure 2,200 mL. Discuss the capacity of the beaker.

S: The beaker is not at capacity. There are only 2 L 200 mL of water in the beaker. → The beaker has a capacity of 3 liters but is only filled to 2 L 200 mL. → If we pour 800 mL more water into the beaker, it will reach capacity.

Activity: Prepare several beakers with different amounts of water, for example, 1 liter, 1,400 milliliters, 1,750 milliliters, 2 liters, and 2,300 milliliters. Have students circulate to each beaker, recording the amount of water as mixed units of liters and milliliters and as milliliters. Compare answers as a class and record findings on the board to show equivalency between mixed units of liters and milliliters, and milliliters.

Problem 2: Add mixed units of capacity using the algorithm or a simplifying strategy.

T: (Display 32 L 420 mL + 13 L 585 mL horizontally.) Will you use a simplifying strategy or an algorithm?

S: A simplifying strategy, because 420 milliliters decomposes to 15 milliliters, 5 milliliters, and 400 milliliters. 585 milliliters plus 15 milliliters makes 600 milliliters. 600 milliliters and 400 milliliters make 1 liter. Then, I add 5 milliliters to 1 liter. When I add that to 45 liters, I get 46 liters 5 milliliters. → There are some renamings, so I'll use an algorithm. → I will solve it mentally, and then check my work with the algorithm.

T: Choose the way you want to do it. I will give you two minutes. If you finish before the two minutes are up, try solving a different way. Let's have two pairs of students work at the board, one pair using the algorithm, one pair recording a simplifying strategy.

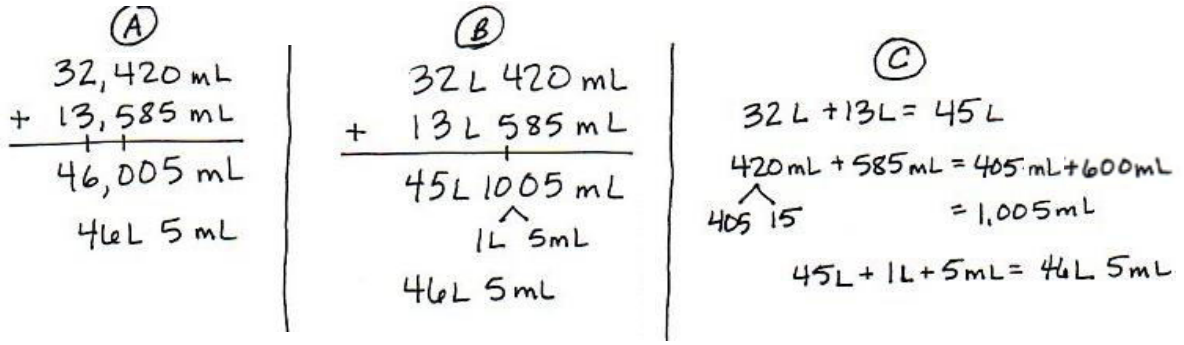

After two minutes, review the student work on the board, which hopefully includes strategies such as those below. If not, gently supplement or provide alternative solutions such as the ones shown below. Solutions A and B use the algorithms. Solution C is a simplifying strategy.

This work is derived from Eureka Math ™ and licensed by Great Minds. ©2015-Great Minds. eureka math.org
This file derived from G4-M2-TE-1.3.0-07.2015
This work is licensed under a Creative Commons Attribution-NonCommercial-ShareAlike 3.0 Unported License.

T: What strategies can we use to solve?

S: We can convert to milliliters before adding. 32 L 420 mL = 32,420 mL. 13 L 585 mL = 13,585 mL. The sum is 46,005 mL.

S: I know that 1,000 mL = 1 L, so 46,005 mL is equivalent to 46 L 5 mL.

S: We can also add the mixed units. 32 L + 13 L = 45 L. 420 mL + 585 mL = 1,005 mL. 1,005 mL is the same as 1 L 5 mL. When I add 45 L and 1 L 5 mL, I get a sum of 46 L 5 mL.

S: We can also count up. 32 L 420 mL + 580 mL = 33 L. → 33 L + 13 L = 46 L. → 46 L + 5 mL = 46 L 5 mL.

Problem 3: Subtract mixed units of capacity using the algorithm or a simplifying strategy.

T: (Display 12 L 215 mL – 8 L 600 mL horizontally.) A simplifying strategy or the algorithm? Discuss with a partner.

S: Oh, for sure, I'm using the algorithm. We have to rename a liter. → A simplifying strategy. I can count on from 8 liters 600 milliliters. → I can do mental math. I'll show you when we solve.

T: Choose the way you want to do it. I will give you two minutes. If you finish before the two minutes are up, try solving a different way. Let's have two pairs of students work at the board, one pair using the algorithm, one pair recording a simplifying strategy.

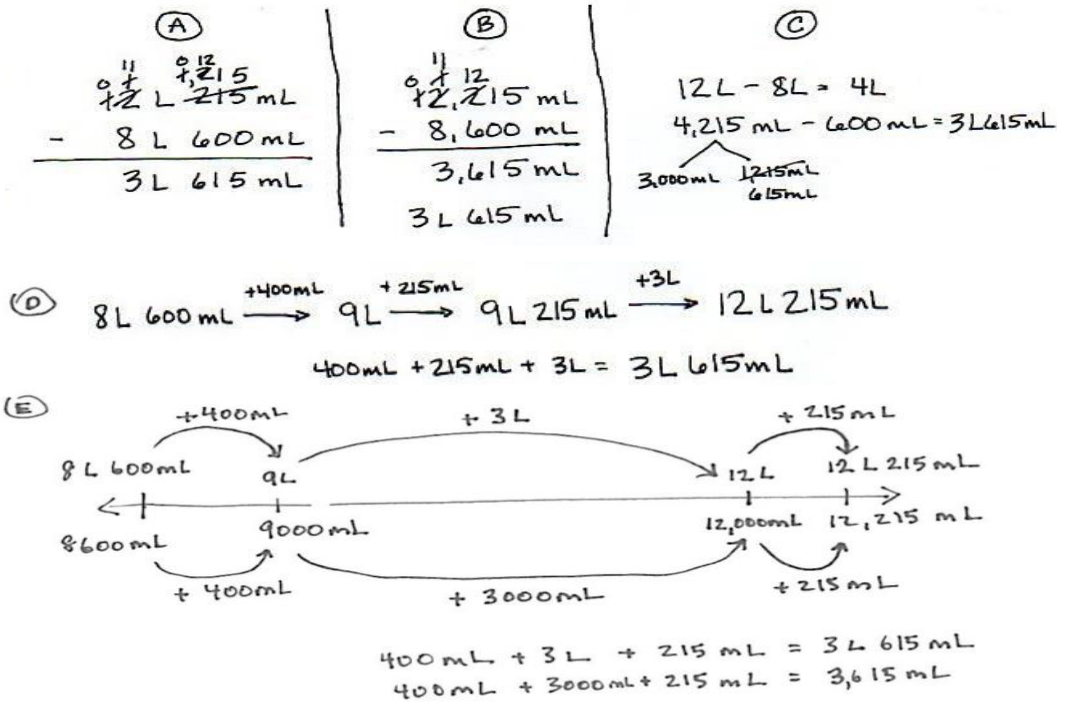

After two minutes, review the student work on the board, which hopefully includes strategies such as those above. If not, gently supplement or provide alternative solutions such as the ones shown above. Solutions A and B use the algorithms. Solutions C, D, and E are simplifying strategies.

This work is derived from Eureka Math ™ and licensed by Great Minds. ©2015-Great Minds. eureka math.org
This file derived from G4-M2-TE-1.3.0-07.2015
This work is licensed under a Creative Commons Attribution-NonCommercial-ShareAlike 3.0 Unported License.

T: Look at the first problem. How did they set it up?

S: They regrouped 12 liters 215 milliliters as 11 liters 1,215 milliliters.

T: How is the second problem set up?

S: They converted to milliliters before solving, and then wrote their answer as a mixed unit.

T: Does anyone have a question about any of the simplifying strategies?

S: Why did you convert 4 liters to 4,000 milliliters and combine that with 215 milliliters?

S: I couldn't subtract 600 from 215, so I converted to milliliters to regroup.

T: How did counting on work?

S: You could add to regroup and make a liter and then add enough liters and milliliters to reach the total.

T: Take a moment to review the solution strategies on the board. Compare the counting up strategies, the number line, and the arrow way.

Problem 4:

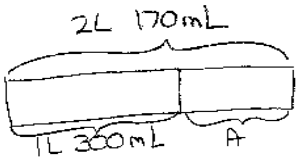

Solve a word problem involving mixed units of capacity.

Jennifer is making 2,170 milliliters of her favorite drink that combines iced tea and lemonade. If she puts in 1 liter 300 milliliters of iced tea, how much lemonade does she need?

MP.1

T: Read with me. Take two minutes to draw and label a tape diagram. (Allow time for students to work.)

T: Tell your partner the known and unknown information.

S: We know how much iced tea she puts in and how much of her favorite drink she is making. We don't know how much lemonade she needs.

T: Work with your partner to solve. Will you use a simplifying strategy or an algorithm?

S: A simplifying strategy. I know that 300 milliliters + 700 milliliters is 1,000 milliliters. That brings us to 2 liters. Then, all I need to do is add 170 milliliters more. 700 mL + 170 mL = 870 mL.

NOTES ON MULTIPLE MEANS OF ACTION AND EXPRESSION:

Help learners develop plans and strategies to solve word problems. Provide a problem-solving checklist that students can use to monitor their steps as they solve.

T: Label the unknown part on your tape diagram, and make a statement of the solution.

S: Jennifer needs 870 milliliters of lemonade.

1L 300mL $\xrightarrow{+700\text{mL}}$ 2L $\xrightarrow{+170\text{mL}}$ 2L 170mL

Jennifer needs 870mL of lemonade.

T: With your partner, check your answer by using the subtraction algorithm.

This work is derived from Eureka Math ™ and licensed by Great Minds. ©2015-Great Minds. eureka math.org
This file derived from G4-M2-TE-1.3.0-07.2015
This work is licensed under a Creative Commons Attribution-NonCommercial-ShareAlike 3.0 Unported License.

Problem Set (10 minutes)

Students should do their personal best to complete the Problem Set within the allotted 10 minutes. For some classes, it may be appropriate to modify the assignment by specifying which problems they work on first. Some problems do not specify a method for solving. Students should solve these problems using the RDW approach used for Application Problems.

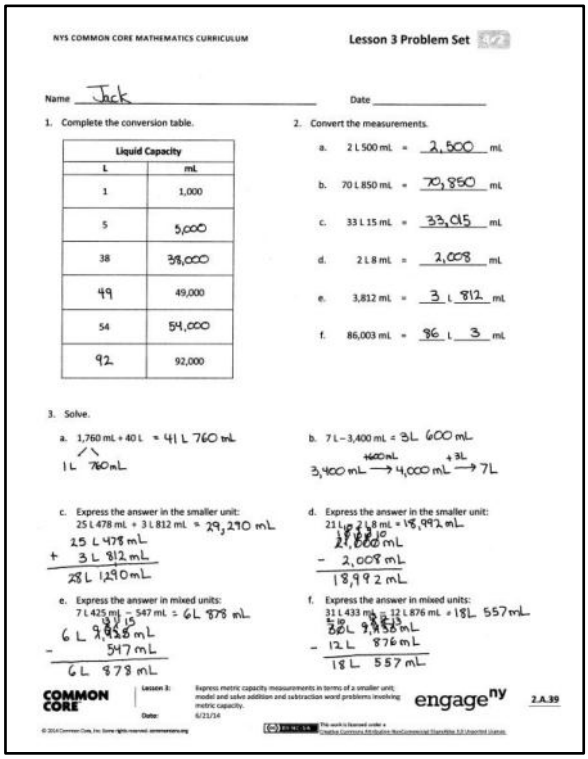

NYS COMMON CORE MATHEMATICS CURRICULUM Lesson 3 Problem Set 4•2

Name Jack Date

1. Complete the conversion table.

Liquid Capacity	
L	mL
1	1,000
5	5,000
38	38,000
49	49,000
54	54,000
92	92,000

2. Convert the measurements.

a. 2 L 500 mL = 2,500 mL
b. 70 L 850 mL = 70,850 mL
c. 33 L 15 mL = 33,015 mL
d. 2 L 8 mL = 2,008 mL
e. 3,812 mL = 3 L 812 mL
f. 86,003 mL = 86 L 3 mL

3. Solve.

a. 1,760 mL + 40 L = 41 L 760 mL
1 L 760 mL

b. 7 L − 3,400 mL = 3 L 600 mL
+600 mL +3 L
3,400 mL → 4,000 mL → 7 L

c. Express the answer in the smaller unit: 25 L 478 mL + 3 L 812 mL = 29,290 mL
25 L 478 mL
+ 3 L 812 mL
28 L 1,290 mL

d. Express the answer in the smaller unit: 21 L 2 L 8 mL = 18,992 mL
21,000 mL
− 2,008 mL
18,992 mL

e. Express the answer in mixed units: 7 L 425 mL − 547 mL = 6 L 878 mL
6 L 7,425 mL
− 547 mL
6 L 878 mL

f. Express the answer in mixed units: 31 L 433 mL − 12 L 876 mL = 18 L 557 mL
30 L 1,433 mL
30 L 9,433 mL
− 12 L 876 mL
18 L 557 mL

COMMON CORE Lesson 3: Express metric capacity measurements in terms of a smaller unit; model and solve addition and subtraction word problems involving metric capacity. Date: 6/21/14 engage^ny 2.A.39

Student Debrief (10 minutes)

Lesson Objective: Express metric capacity measurements in terms of a smaller unit; model and solve addition and subtraction word problems involving metric capacity.

The Student Debrief is intended to invite reflection and active processing of the total lesson experience.

Invite students to review their solutions for the Problem Set. They should check work by comparing answers with a partner before going over answers as a class. Look for misconceptions or misunderstandings that can be addressed in the Debrief. Guide students in a conversation to debrief the Problem Set and process the lesson. Any combination of the questions below may be used to lead the discussion.

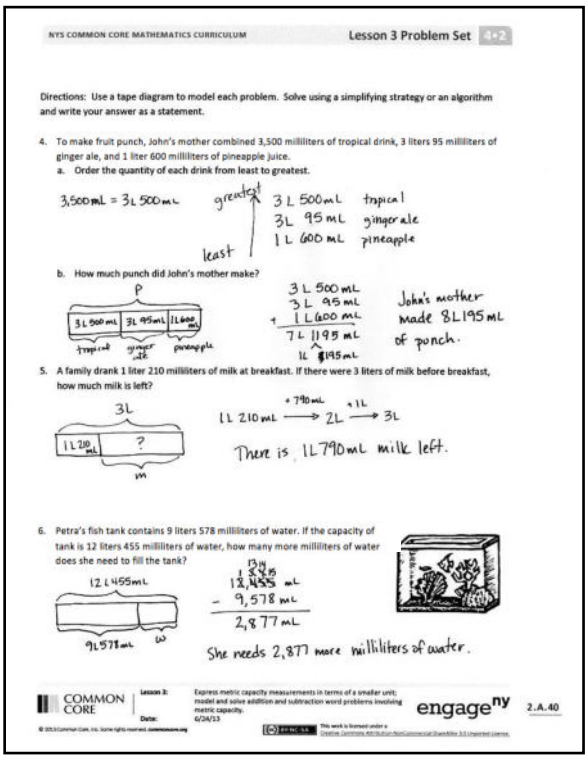

NYS COMMON CORE MATHEMATICS CURRICULUM Lesson 3 Problem Set 4•2

Directions: Use a tape diagram to model each problem. Solve using a simplifying strategy or an algorithm and write your answer as a statement.

4. To make fruit punch, John's mother combined 3,500 milliliters of tropical drink, 3 liters 95 milliliters of ginger ale, and 1 liter 600 milliliters of pineapple juice.
a. Order the quantity of each drink from least to greatest.

3,500 mL = 3 L 500 mL
greatest
3 L 500 mL tropical
3 L 95 mL gingerale
1 L 600 mL pineapple
least

b. How much punch did John's mother make?

3 L 500 mL
3 L 95 mL
+ 1 L 600 mL
7 L 1195 mL
1 L 195 mL
John's mother made 8 L 195 mL of punch.

5. A family drank 1 liter 210 milliliters of milk at breakfast. If there were 3 liters of milk before breakfast, how much milk is left?

1 L 210 mL → 2 L → 3 L
+790 mL +1 L
There is 1 L 790 mL milk left.

6. Petra's fish tank contains 9 liters 578 milliliters of water. If the capacity of tank is 12 liters 455 milliliters of water, how many more milliliters of water does she need to fill the tank?

12,455 mL
− 9,578 mL
2,877 mL
She needs 2,877 more milliliters of water.

COMMON CORE Lesson 3: Express metric capacity measurements in terms of a smaller unit; model and solve addition and subtraction word problems involving metric capacity. Date: 6/24/13 engage^ny 2.A.40

- In Problem 4(a), what was your strategy for ordering the drinks?
- Discuss why you chose to solve Problem 5 using mixed units or converting all units to milliliters.
- Which strategy do you prefer for adding and subtracting mixed units? Why is one way preferable to the other for you?
- What new terms to describe capacity did you learn today?
- What patterns have you noticed about the vocabulary used to measure length, mass, and capacity?
- How did the Application Problem connect to today's lesson?
- Describe the relationship between liters and **milliliters**.
- How did today's lesson relate to the lessons on mass and length?

This work is derived from Eureka Math ™ and licensed by Great Minds. ©2015-Great Minds. eureka math.org
This file derived from G4-M2-TE-1.3.0-07.2015
This work is licensed under a Creative Commons Attribution-NonCommercial-ShareAlike 3.0 Unported License.

Exit Ticket (3 minutes)

After the Student Debrief, instruct students to complete the Exit Ticket. A review of their work will help with assessing students' understanding of the concepts that were presented in today's lesson and planning more effectively for future lessons. The questions may be read aloud to the students.

This work is derived from Eureka Math ™ and licensed by Great Minds. ©2015-Great Minds. eureka math.org
This file derived from G4-M2-TE-1.3.0-07.2015
This work is licensed under a Creative Commons Attribution-NonCommercial-ShareAlike 3.0 Unported License.

Name _____ Date _____

1. Complete the conversion table.

Liquid Capacity	
L	**mL**
1	1,000
5	
38	
	49,000
54	
	92,000

2. Convert the measurements.

a. 2 L 500 mL = _____ mL

b. 70 L 850 mL = _____ mL

c. 33 L 15 mL = _____ mL

d. 2 L 8 mL = _____ mL

e. 3,812 mL = _____ L _____ mL

f. 86,003 mL = _____ L _____ mL

3. Solve.

a. 1,760 mL + 40 L

b. 7 L − 3,400 mL

c. Express the answer in the smaller unit:
25 L 478 mL + 3 L 812 mL

d. Express the answer in the smaller unit:
21 L − 2 L 8 mL

e. Express the answer in mixed units:
7 L 425 mL − 547 mL

f. Express the answer in mixed units:
31 L 433 mL − 12 L 876 mL

This work is derived from Eureka Math ™ and licensed by Great Minds. ©2015-Great Minds. eureka math.org
This file derived from G4-M2-TE-1.3.0-07.2015
This work is licensed under a Creative Commons Attribution-NonCommercial-ShareAlike 3.0 Unported License.

Use a tape diagram to model each problem. Solve using a simplifying strategy or an algorithm, and write your answer as a statement.

4. To make fruit punch, John's mother combined 3,500 milliliters of tropical drink, 3 liters 95 milliliters of ginger ale, and 1 liter 600 milliliters of pineapple juice.

   a. Order the quantity of each drink from least to greatest.

   b. How much punch did John's mother make?

5. A family drank 1 liter 210 milliliters of milk at breakfast. If there were 3 liters of milk before breakfast, how much milk is left?

6.

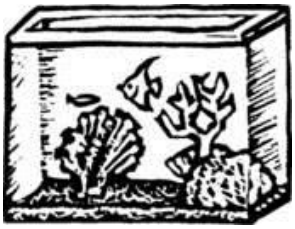

Petra's fish tank contains 9 liters 578 milliliters of water. If the capacity of the tank is 12 liters 455 milliliters of water, how many more milliliters of water does she need to fill the tank?

This work is derived from Eureka Math ™ and licensed by Great Minds. ©2015-Great Minds. eureka math.org
This file derived from G4-M2-TE-1.3.0-07.2015
This work is licensed under a Creative Commons Attribution-NonCommercial-ShareAlike 3.0 Unported License.

Name _____ Date _____

1. Convert the measurements.

   a. 6 L 127 mL = _____ mL

   b. 706 L 220 mL = _____ mL

   c. 12 L 9 mL = _____mL

   d. _____ L _____ mL = 906,010 mL

2. Solve.

   81 L 603 mL – 22 L 489 mL

Use a tape diagram to model the following problem. Solve using a simplifying strategy or an algorithm, and write your answer as a statement.

3. The Smith's hot tub has a capacity of 1,458 liters. Mrs. Smith put 487 liters 750 milliliters of water in the tub. How much water needs to be added to fill the hot tub completely?

This work is derived from Eureka Math ™ and licensed by Great Minds. ©2015-Great Minds. eureka math.org
This file derived from G4-M2-TE-1.3.0-07.2015
This work is licensed under a Creative Commons Attribution-NonCommercial-ShareAlike 3.0 Unported License.

Name _____ Date _____

1. Complete the conversion table.

Liquid Capacity	
L	**mL**
1	1,000
8	
27	
	39,000
68	
	102,000

2. Convert the measurements.

a. 5 L 850 mL = _____ mL

b. 29 L 303 mL = _____ mL

c. 37 L 37 mL = _____ mL

d. 17 L 2 mL = _____ mL

e. 13,674 mL = _____ L _____ mL

f. 275,005 mL = _____ L _____ mL

3. Solve.

a. 545 mL + 48 mL

b. 8 L − 5,740 mL

c. Express the answer in the smaller unit:
27 L 576 mL + 784 mL

d. Express the answer in the smaller unit:
27 L + 3,100 mL

e. Express the answer in mixed units:
9 L 213 mL − 638 mL

f. Express the answer in mixed units:
41 L 724 mL − 28 L 945 mL

This work is derived from Eureka Math ™ and licensed by Great Minds. ©2015-Great Minds. eureka math.org
This file derived from G4-M2-TE-1.3.0-07.2015
This work is licensed under a Creative Commons Attribution-NonCommercial-ShareAlike 3.0 Unported License.

Use a tape diagram to model each problem. Solve using a simplifying strategy or an algorithm, and write your answer as a statement.

4. Sammy's bucket holds 2,530 milliliters of water. Marie's bucket holds 2 liters 30 milliliters of water. Katie's bucket holds 2 liters 350 milliliters of water. Whose bucket holds the least amount of water?

5. At football practice, the water jug was filled with 18 liters 530 milliliters of water. At the end of practice, there were 795 milliliters left. How much water did the team drink?

6. 27,545 milliliters of gas were added to a car's empty gas tank. If the gas tank's capacity is 56 liters 202 milliliters, how much gas is needed to fill the tank?

This work is derived from Eureka Math ™ and licensed by Great Minds. ©2015-Great Minds. eureka math.org
This file derived from G4-M2-TE-1.3.0-07.2015
This work is licensed under a Creative Commons Attribution-NonCommercial-ShareAlike 3.0 Unported License.