Parts of a Map

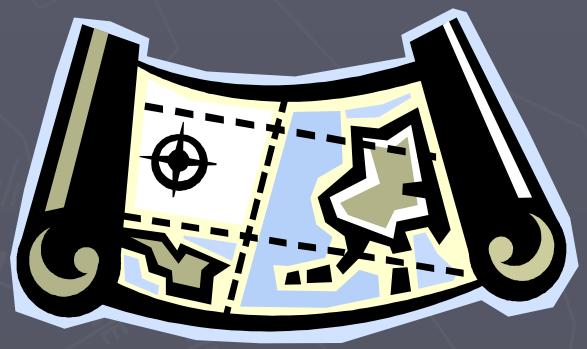

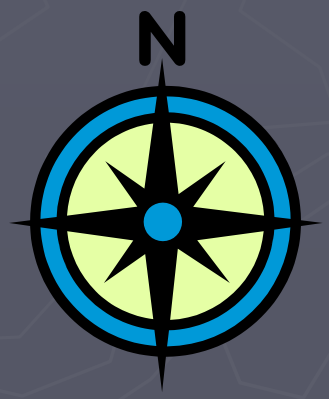

In this activity you will:

- Learn about the elements of a map: title, compass rose, boundaries, insert map, scale, latitude and longitude, hemispheres, and the key/legend.
- Write a paragraph describing the parts of a map. Tell the function of each part in reading a map.

Title

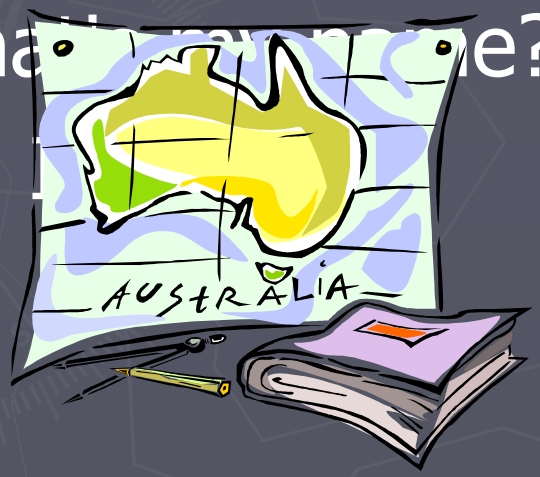

- Every map should have a title.
- Title tells what's on the map

Wha[illegible]e? Who am I

Compass

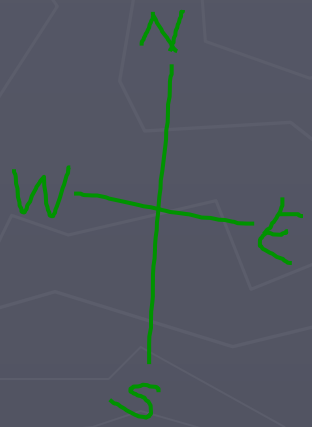

- A compass is a tool that helps the user know what direction he or she is headed.
- On a map, a compass or a compass rose helps the user locate direction.

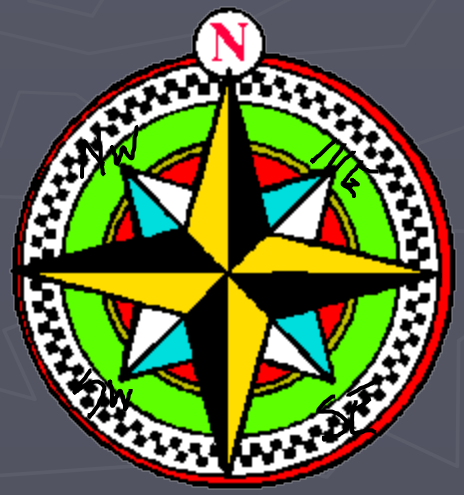

Compass Rose

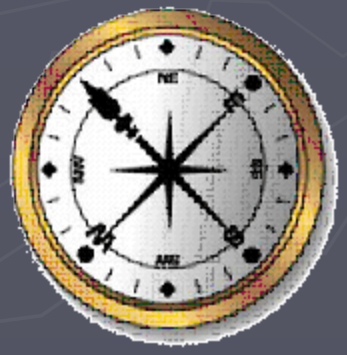

- The needle on a compass is magnetized to point to the Earth's magnetic north pole. Thus with a compass, a person can roughly tell which direction they are headed.
- There are four major or **cardinal directions** on a compass- north, south, east & west.

Directions

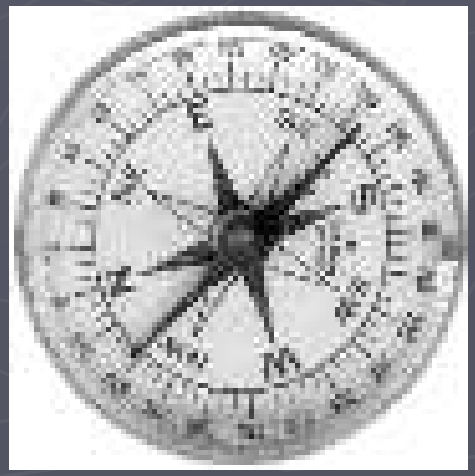

- Intermediate points are the directions northeast, northwest, southeast, southwest.
- They help describe the location of places in relation to other places.

Scale

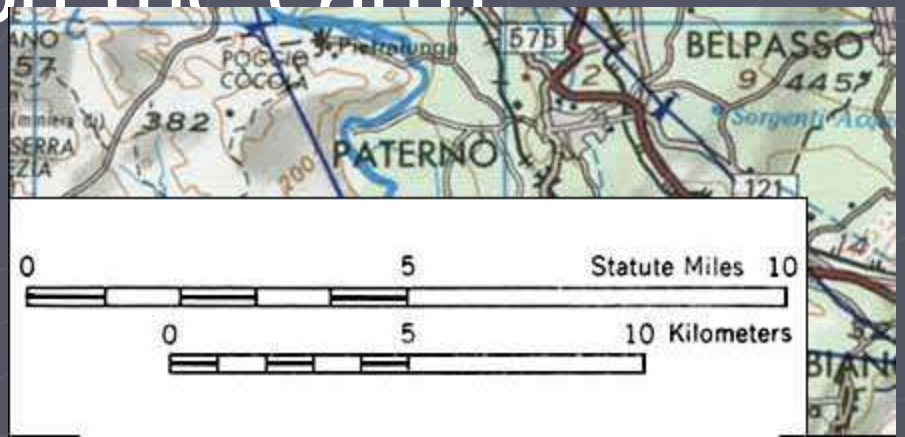

- Maps are made to scale; that is, they tell the distance between places on a map.
- Scale shows the ratio between a unit of length on the map and a unit of distance on the earth

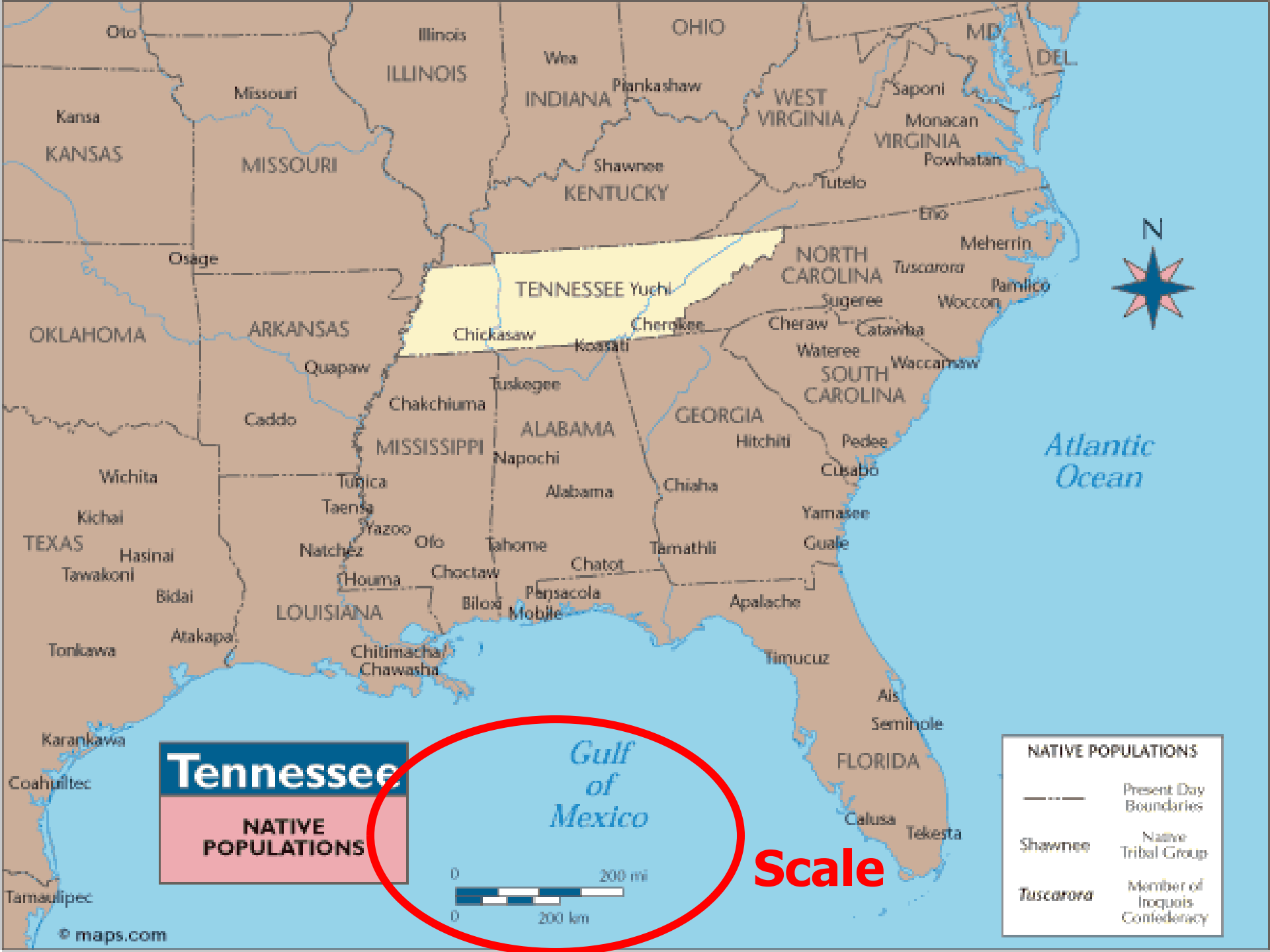
Tennessee
NATIVE POPULATIONS
Gulf of Mexico
Atlantic Ocean
Scale
0 200 mi
0 200 km
N
NATIVE POPULATIONS
Present Day Boundaries
Shawnee Native Tribal Group
Tuscarora Member of Iroquois Confederacy
© maps.com
Oto
Illinois
ILLINOIS
Wea
OHIO
MD
DEL
Missouri
INDIANA
Piankashaw
WEST VIRGINIA
Saponi
Monacan
VIRGINIA
Powhatan
Kansa
KANSAS
MISSOURI
Shawnee
KENTUCKY
Tutelo
Eno
Meherrin
Osage
NORTH CAROLINA
Tuscarora
Pamlico
Woccon
TENNESSEE Yuchi
Sugeree
Cherokee
Cheraw
Catawba
OKLAHOMA
ARKANSAS
Chickasaw
Koasati
Wateree
Waccamaw
Quapaw
SOUTH CAROLINA
Tuskegee
Chakchiuma
Caddo
GEORGIA
ALABAMA
MISSISSIPPI
Hitchiti
Pedee
Napochi
Wichita
Cusabo
Tunica
Alabama
Chiaha
Taensa
Kichai
Yazoo
Yamasee
TEXAS
Ofo
Natchez
Tahome
Tamathli
Guale
Hasinai
Tawakoni
Chatot
Choctaw
Houma
Bidai
Pensacola
Apalache
LOUISIANA
Biloxi
Mobile
Atakapa
Tonkawa
Chitimacha
Chawasha
Timucuz
Ais
Seminole
Karankawa
FLORIDA
Coahuiltec
Calusa
Tekesta
Tamaulipec

Map Legends

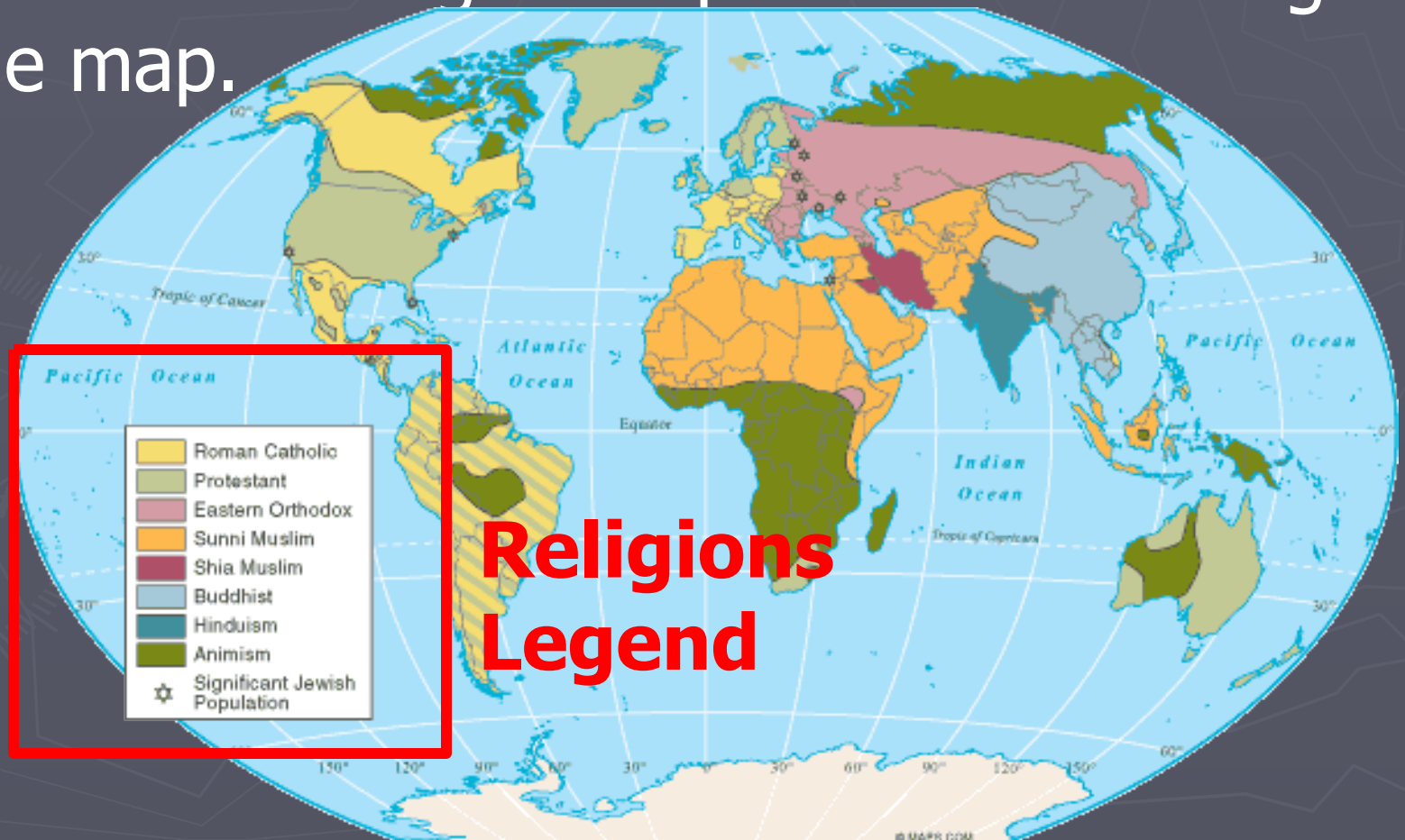

- The legend is the key to unlocking the secrets of a map. Objects, symbols or colors in the legend represent something on the map.

Can you understand this legend?

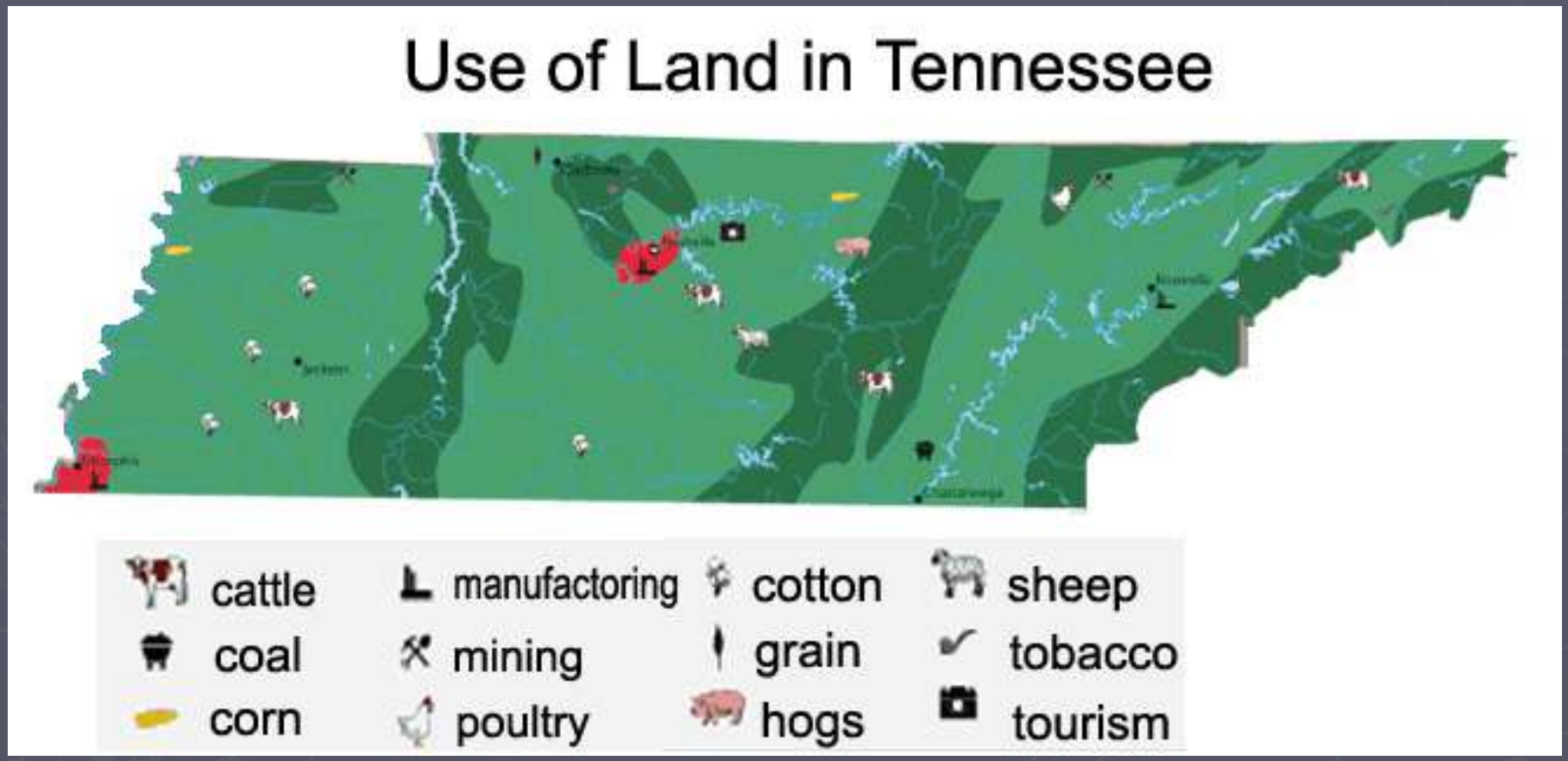

Age Expectancy Around the World

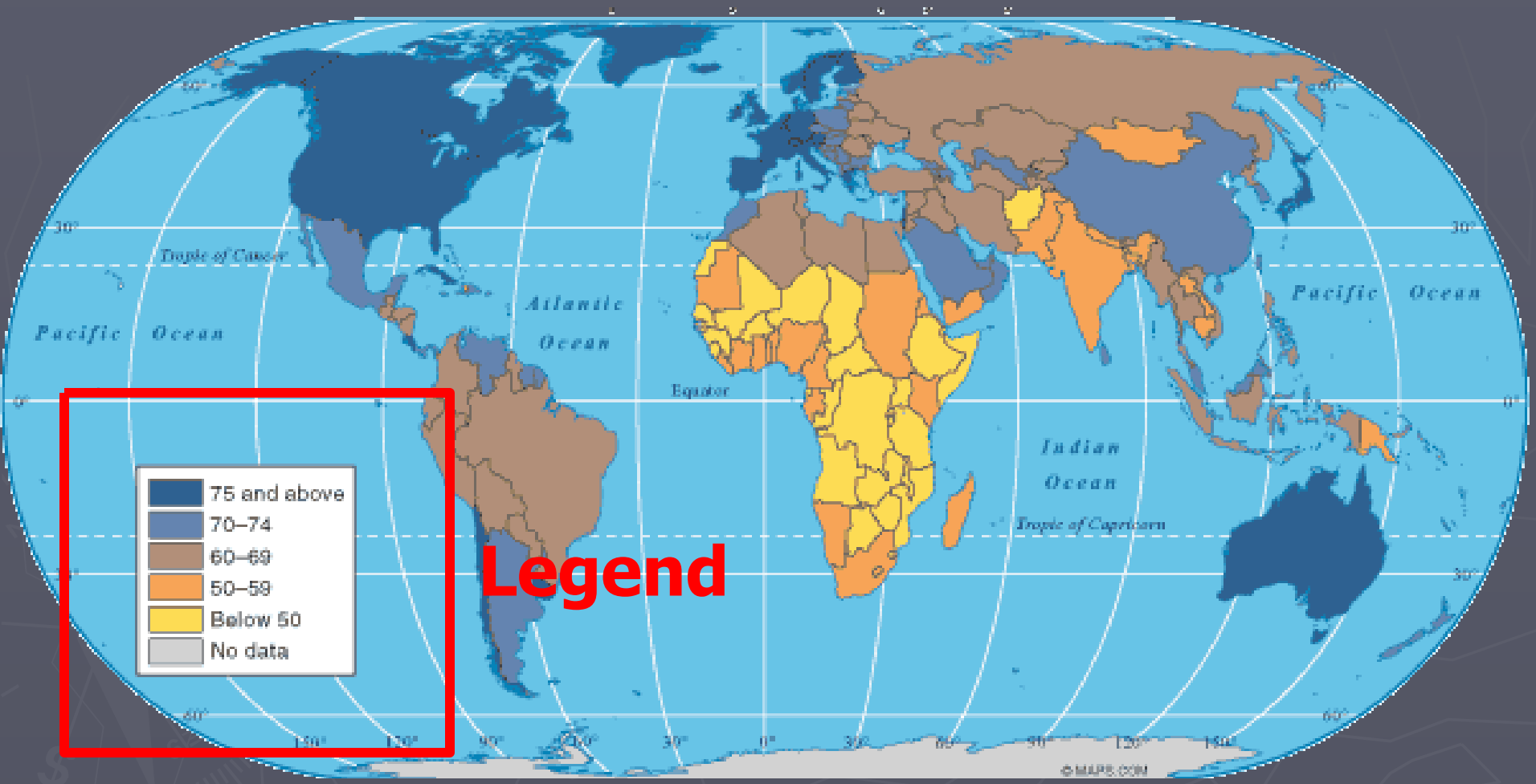

Time Zones

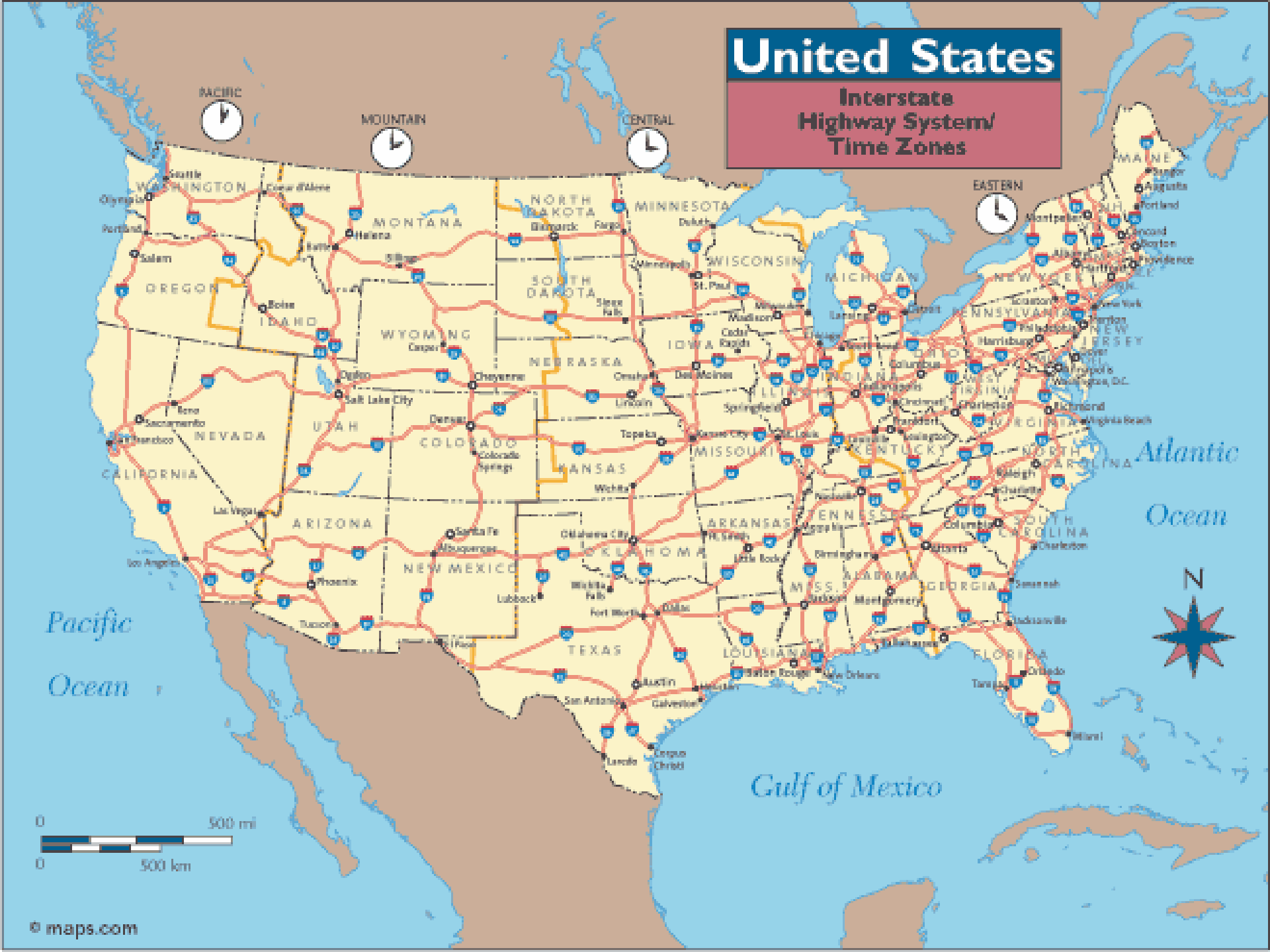

- The Earth is divided into 24 time zones, corresponding to 24 hours in a day.
- As the earth rotates, the sun shines in different areas, moving from east to west during the course of a day.
- Places that have the same longitude will be in the same time zone.

United States
Interstate Highway System/ Time Zones
PACIFIC
MOUNTAIN
CENTRAL
EASTERN
WASHINGTON
OREGON
CALIFORNIA
NEVADA
IDAHO
MONTANA
WYOMING
UTAH
ARIZONA
COLORADO
NEW MEXICO
NORTH DAKOTA
SOUTH DAKOTA
NEBRASKA
KANSAS
OKLAHOMA
TEXAS
MINNESOTA
IOWA
MISSOURI
ARKANSAS
LOUISIANA
WISCONSIN
ILLINOIS
MICHIGAN
INDIANA
OHIO
KENTUCKY
TENNESSEE
MISS.
ALABAMA
GEORGIA
FLORIDA
SOUTH CAROLINA
NORTH CAROLINA
VIRGINIA
WEST VIRGINIA
PENNSYLVANIA
NEW YORK
NEW JERSEY
MAINE
Atlantic Ocean
Pacific Ocean
Gulf of Mexico
N
0 500 mi
0 500 km
© maps.com

Boundaries

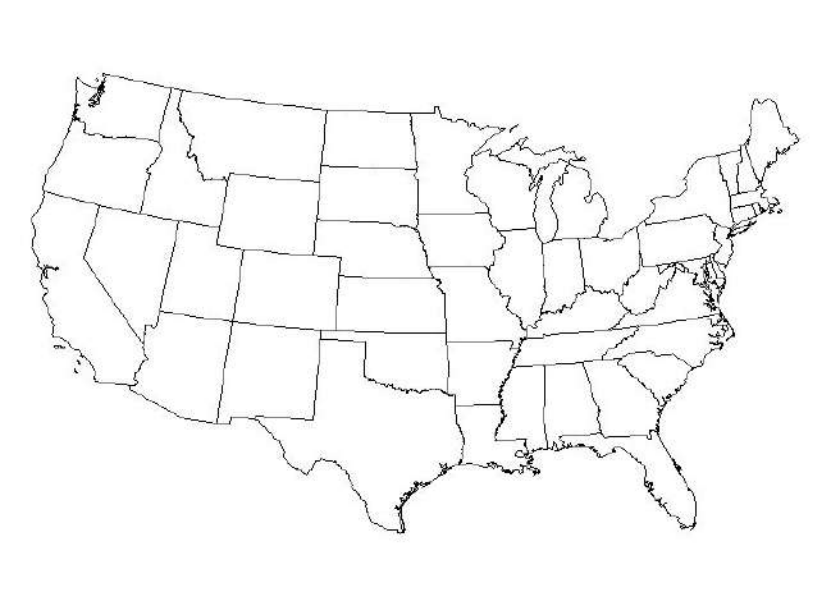

- Some maps have boundaries.
- A boundary is something that indicates a border or limit.

~~What boundaries does this map show?~~

Inset Map

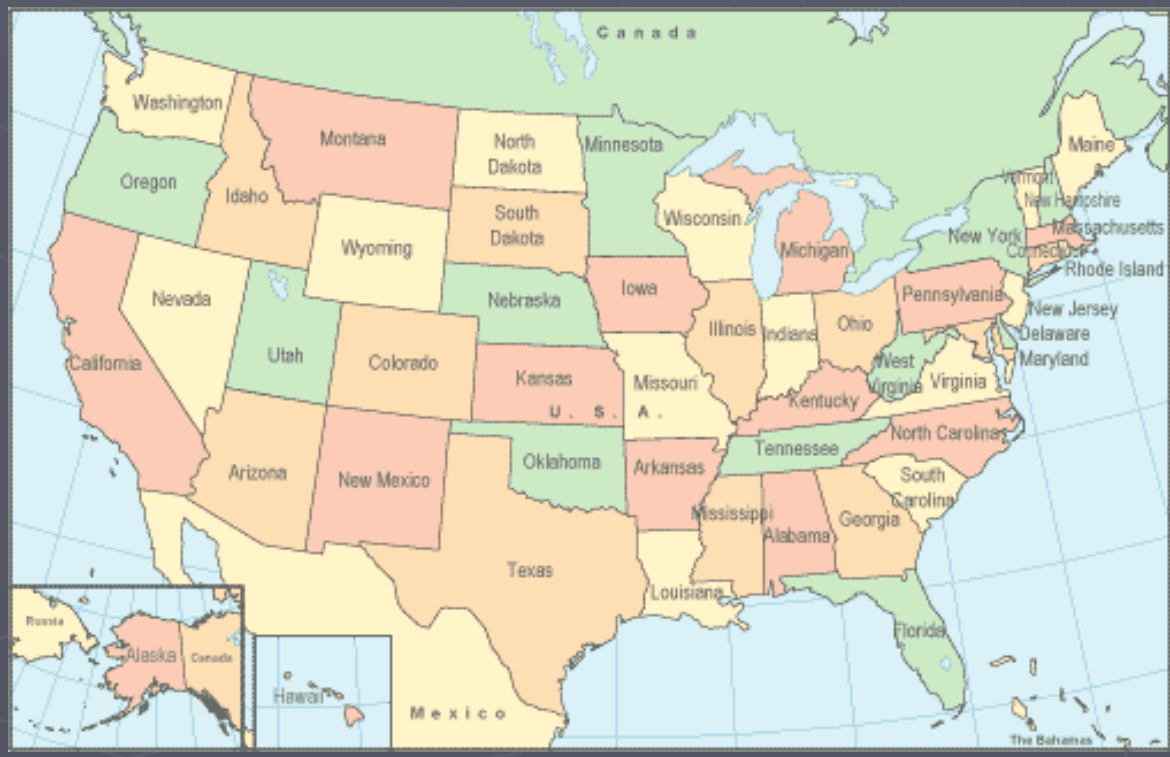

- Some maps have a small map inside the larger map called an **inset map.**

~~What is in the inset map on the map to the right?~~

Writing Activity

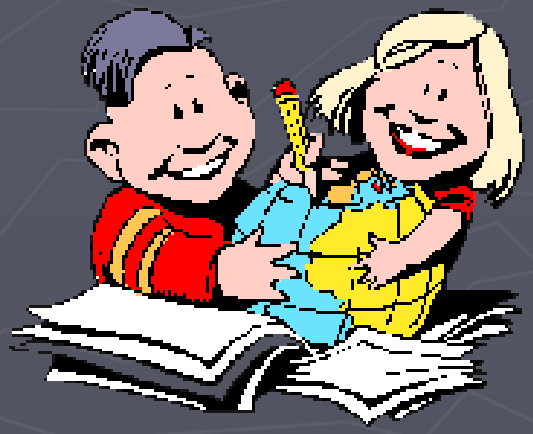

- Now that you know the different parts of a map, write a paragraph describing at least 3 major components that should always be on a good map. Name the parts and tell why the map needs it. In other words, why is that part important on the map?

http://jc-schools.net/write/socst/readingmaps.ppt