We can use tools.

counters

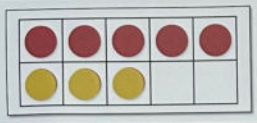

cubes

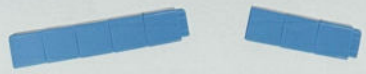

number line

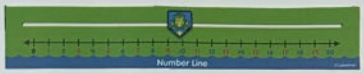

We can show our work.

draw circles

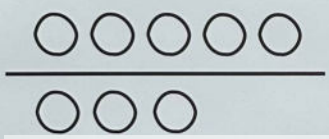

count on

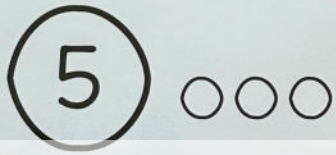

whole part part

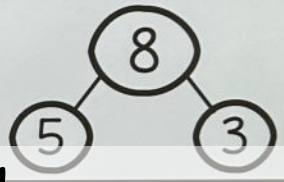

Created by Lisa Debo

We can write an equation.

$$5 + 3 = 8$$

part + part = whole

$$8 - 3 = 5$$

whole - part = part

We draw a box around the answer to the question!

number line

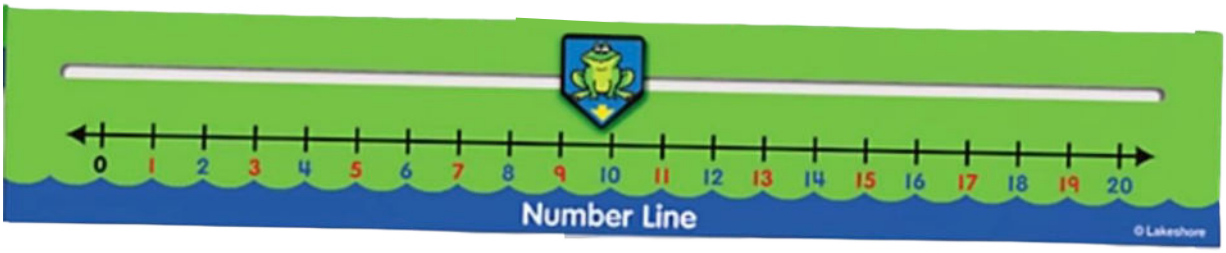

counters

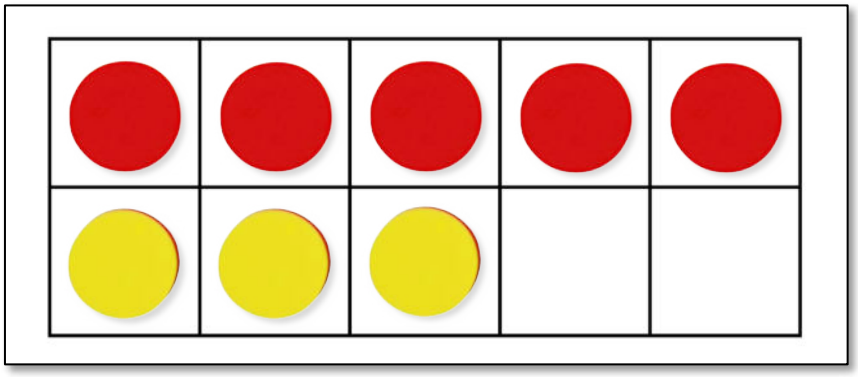

cubes

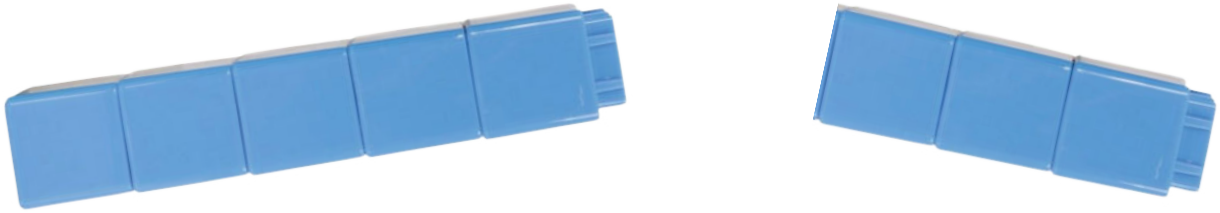

draw circles

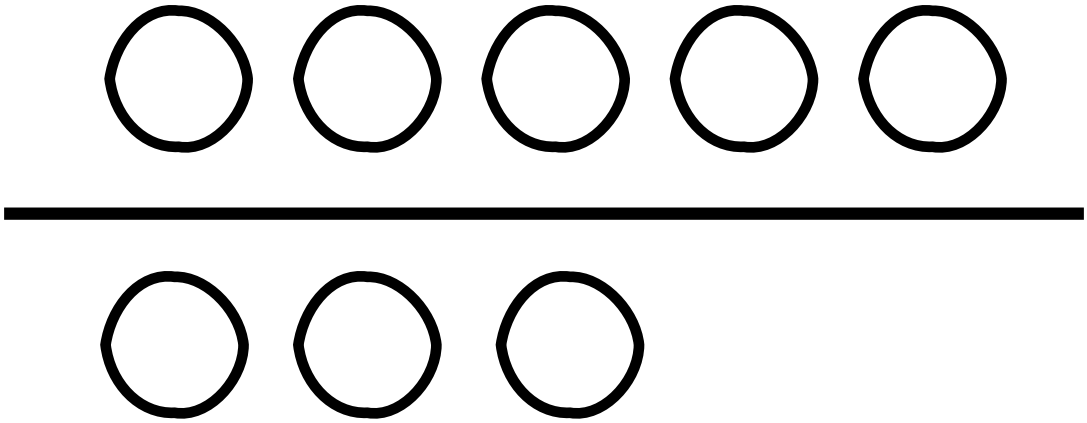

whole part part

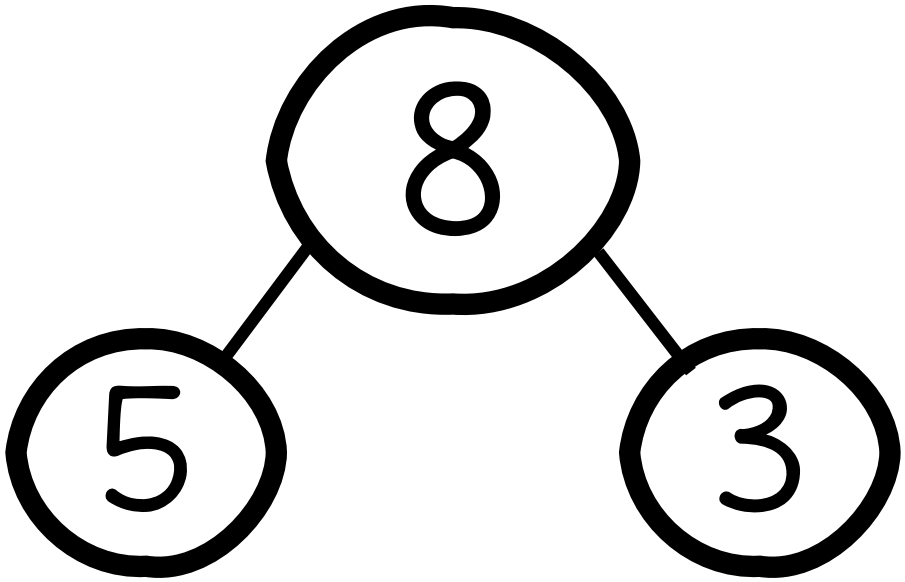

count on

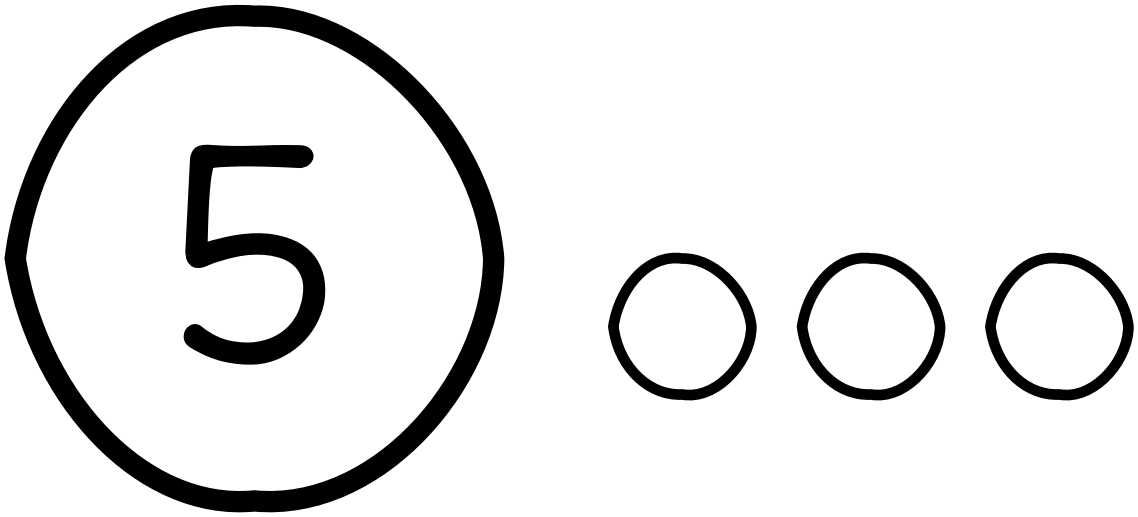

$$5 + 3 = 8$$

part + part = whole

$$8 - 3 = 5$$

whole - part = part

We draw a box around the answer to the question!