BRIDGES® IN MATHEMATICS

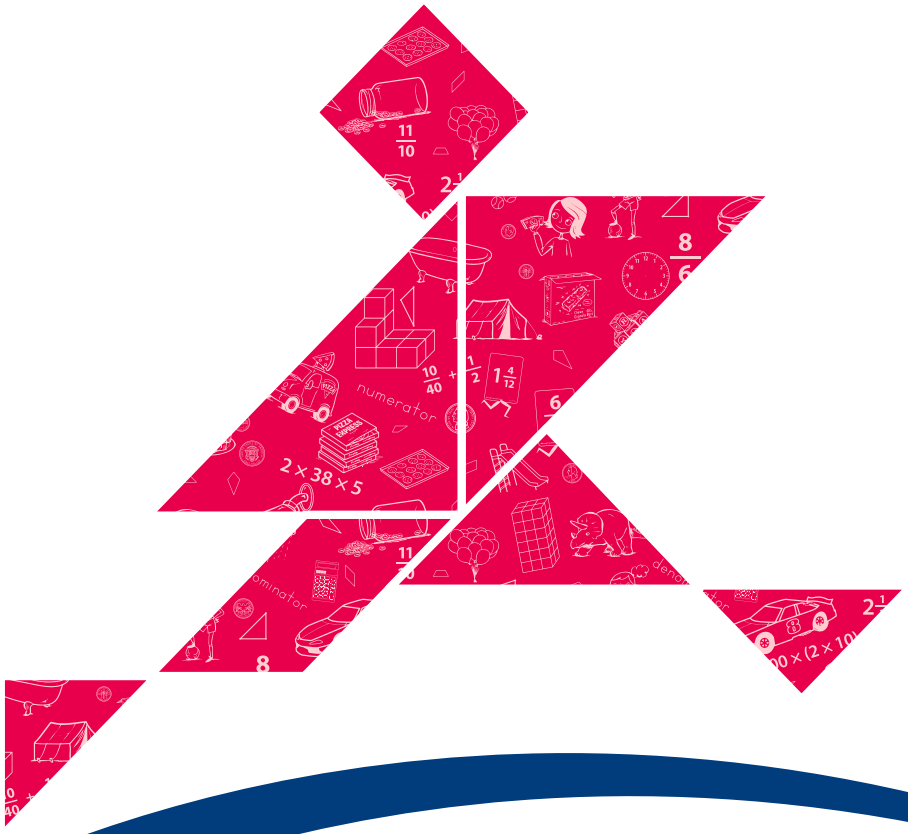

SECOND EDITION

STUDENT BOOK

GRADE 5

Published by The MATH LEARNING CENTER Salem, Oregon

Bridges in Mathematics Second Edition Grade 5 Student Book

The Bridges in Mathematics Grade 5 package consists of:

- Bridges in Mathematics Grade 5 Teachers Guide Units 1–8
- Bridges in Mathematics Grade 5 Assessment Guide
- *Bridges in Mathematics Grade 5 Teacher Masters*
- Bridges in Mathematics Grade 5 Student Book
- Bridges in Mathematics Grade 5 Home Connections
- *Bridges in Mathematics Grade 5 Teacher Masters Answer Key*
- *Bridges in Mathematics Grade 5 Student Book Answer Key*
- *Bridges in Mathematics Grade 5 Home Connections Answer Key*
- Bridges in Mathematics Grade 5 Components & Manipulatives
- *Bridges Educator Site*
- Work Place Games & Activities
- Number Corner Grade 5 Teachers Guide Volumes 1–3
- *Number Corner Grade 5 Teacher Masters*
- Number Corner Grade 5 Student Book
- *Number Corner Grade 5 Teacher Masters Answer Key*
- *Number Corner Grade 5 Student Book Answer Key*
- Number Corner Grade 5 Components & Manipulatives
- Word Resource Cards

Digital resources noted in italics.

The Math Learning Center, PO Box 12929, Salem, Oregon 97309. Tel 1 (800) 575-8130
www.mathlearningcenter.org

© 2019 by The Math Learning Center
All rights reserved.
Bridges and Number Corner are registered trademarks of The Math Learning Center.

Prepared for publication using Mac OS X and Adobe Creative Suite.
Printed in the United States of America.

To reorder this book, refer to number 2B5SB5 (package of 5).

QBB5901
Updated 2019-06-05.

The Math Learning Center grants permission to reproduce and share print copies or to share electronic copies of the materials in this publication for use in the classroom for which the publication was purchased. Licensed users may share print or electronic copies of the materials with other district staff and teachers and with students and their families in support of implementation in the classroom for which the materials were purchased. All other uses and distribution of the materials are expressly prohibited, and you may not make print or electronic copies of the materials available for public access. For usage questions, please contact The Math Learning Center.

Bridges in Mathematics is a standards-based K–5 curriculum that provides a unique blend of concept development and skills practice in the context of problem solving. It incorporates Number Corner, a collection of daily skill-building activities for students.

The Math Learning Center is a nonprofit organization serving the education community. Our mission is to inspire and enable individuals to discover and develop their mathematical confidence and ability. We offer innovative and standards-based professional development, curriculum, materials, and resources to support learning and teaching. To find out more, visit us at www.mathlearningcenter.org.

ISBN 978-1-60262-535-8

Bridges Grade 5

Student Book

Unit 1

Expressions, Equations & Volume

Work Place Instructions 1A The Product Game 1
You Choose 2
Product Game Problems 3
More Product Game Problems 4
Facts & Boxes 5
Fact Connections 6
Are They Equivalent? 7
Smaller Boxes 8
Calculating Cardboard 9
Zack's Strategies 10
How Many Boxes? 11
Work Place Instructions 1B The Multiple Game 12
Milo's Multiples 13
Thinking About The Multiple Game 14
Pricing Brad's Baseballs 15
Lily's Lacrosse Team 17
Sam's Sewing Supplies 18
Charlie's Chocolates 19
Work Place Instructions 1C Beat the Calculator 20
Expressions & Equations 21
Multiplication & Division 22
Mathematical Thinking 23
Division Story Problems 24
What Should You Do with the Remainder? 26
Race Car Problems 27
Quotients Win, Game 2 28
Work Place Instructions 1D Quotients Win 29
Multiplication & Division Problems 30
Using Basic Facts to Solve Larger Problems 31

Unit 2

Adding & Subtracting Fractions

Money & Fractions 32
Fractions & Mixed Numbers 33
Fractions on a Clock Face 34
Clock Face Fractions 35
Clock Fractions Problem String 36
Work Place Instructions 2A Clock Fractions 37
Adding Fractions 38
Equivalent Fractions on a Clock 39
Adding Fractions 40
Work Place Instructions 2B Racing Fractions 41
Fraction Story Problems 42
Double Number Line 43
Another Double Number Line 45
Add or Subtract Fractions 46
Work Place Instructions 2C Target Practice 47
Better Buys 48
Fraction Estimate & Check 49
Buying Granola 50
Buying Apples 52
Rewrite & Calculate 53
More Equivalent Fractions 55
Fraction Story Problems 56
Ratio Tables to the Rescue! 57
Adding Fractions & Mixed Numbers 58
Fraction Addition & Subtraction Review 59
More Fraction Problems 60
Fraction Equivalents 61
Which Is Bigger? 63
Using the Greatest Common Factor to Simplify Fractions 64
Simplifying Fractions 66
Problem Solving with the LCM & GCF 67
Evan's Turtle 69

© The Math Learning Center | mathlearningcenter.org

Unit 3
Place Value & Decimals

Fraction Problems....70
Work Place Instructions 3A
Beat the Calculator: Fractions....71
Fraction & Decimal Equivalents....72
Place Value Patterns....73
Adding & Subtracting Decimals....74
What's the Share?....75
Decimal Color & Order....76
More Decimal Color & Order....78
Decimal Grid....79
Thinking About Thousandths....81
Work Place Instructions 3B
Draw & Compare Decimals....82
Playing Draw & Compare Decimals....83
Work Place Instructions 3C Round & Add Tenths....84
Model, Add & Subtract Decimals....85
Work Place Instructions 3D Target One....86
Working with Decimals....87
Fractions & Decimals Chart....88
Decimal Grid....89
Fractions, Decimals & Money....91
Decimal Practice....92
Decimals on a Number Line....93
Round, Add & Subtract Decimals....94
Memory Bytes....95
Olympic Story Problems....97
Vertical Problems....98
More Memory Bytes....100
Equivalent Measures....101
Different Measures....102
Meters & Meters....103
Measurements....104
Rounding & Division Practice....105
Base Ten Grid Paper....106
Division Practice....108
Work Place Instructions 3E Division Showdown....109
Metric Conversions....111
More Rounding & Estimation Practice....112

Unit 4
Multiplying & Dividing Whole Numbers & Decimals

Fraction & Decimal Review....113
Work Place Instructions 4A
The Product Game, Version 2....114
Product Problems....115
Callie's Cake Pops....116
Multiplication Strategy....117
Box Puzzle Challenges....118
Work Place Instructions 4B Multiplication Battle....119
Find the Product....121
Callie's Soccer Cleats....122
Multiplication Battle....124
More Planning for Callie....125
With or Without....128
Over & Under....129
Making Cupcakes....130
Double-Digit Multiplication Sketches....131
Work Place Instructions 4C
Beat the Calculator: Multiplication....133
More About Quarters....134
Double-Digit Multiplication....135
Reasonable Estimates & Partial Products....137
Moving Toward the Standard Algorithm....138
Bottom to Top, Right to Left....140
Understanding the Standard Algorithm....141
Al's Practice Sheet....143
Fill in the Boxes....144
Solving Problems with the Standard Algorithm....145
Alex & the Algorithm....147
25×64....148
Story Problems....149
Leah's Problems....152
Which Estimate Makes the Most Sense?....153
Work Place Instructions 4D Estimate & Check....154
2- by 3-Digit Multiplication....155
Story Problem Paper....156
Division on a Base Ten Grid....157
Water Conservation....158
Water Conservation Challenge....160
Division with Tables & Sketches....161
Work Place Instructions 4E Lowest Remainder Wins....162
Divisibility Rules....163
Multiplication Problems & Mazes....164

© The Math Learning Center | mathlearningcenter.org

Unit 5
Multiplying & Dividing Fractions

Mike's Measurements 165
Work Place Instructions 5A Target One Fractions 166
Target One Fractions 167
A Fraction of a Whole 168
Fractions of Wholes 170
Thinking About Strategy 171
Ryan's Baseball Cards 172
More Geoboard Perimeters 173
More Geoboard Perimeters, Challenge 174
Reviewing the Standard Algorithm for Multiplication 175
Fraction Multiplication Grids 176
Simplifying Fractions 177
Area of the Addition Key 178
Multiplying Fractions with the Area Model 179
Missing Fractions 181
Brian's Boxes & Kevin's Pictures 182
Find the Product 183
Picturing Fraction Multiplication 184
Modeling Fraction Multiplication 185
Reasoning About Multiplying with Fractions 186
More Fraction Multiplication 187
Work Place Instructions 5B Tic-Frac-Toe 188
Tic-Frac-Toe Moves 189
Grouping or Sharing? 190
Skills Review 1 192
Skills Review 2 193
Do-It-Yourself Story Problems 194
Skills Review 3 197
Skills Review 4 198
More Do-It-Yourself Story Problems 199
Skills Review 5 202
Fraction Estimate & Check 203

Unit 6
Graphing, Geometry & Volume

Fraction & Decimal Story Problems 204
Zero Patterns Review 205
Graphing the Cube Sequence 206
Coordinate Dot-to-Dots 207
Graphing Another Cube Sequence 208
Short & Tall Towers 209
Exploring a New Sequence 211
Tile Pools 212
Tile Pools Challenge 214
More Coordinate Dot-to-Dots 216
Anthony's Problem 217
Graphing the Two Payment Plans 219
Miranda's Number Patterns 220
Work Place Instructions 6A Dragon's Treasure 221
Rita's Robot 222
Triangles Record Sheet 223
More Geoboard Triangles 224
Thinking About Quadrilaterals 225
Perimeters & Trapezoids 227
The Logic of Quadrilaterals Challenge 228
Quad Construction 229
Properties of Parallelograms 230
Baseball Box Labels 231
Baseballs Packed in Cube-Shaped Boxes 233
Packing Matt's Marbles 234
Graphing & Geometry Review 235
Work Place Instructions 6B Polygon Search 236
Finding Volume 238
Volumes Record Sheet 239
Tank Volume 240
Work Place Instructions 6C Volume Bingo 241
Volume Problems 242
Pet Snacks 245
More of Caleb's Flags 246
Aaron's Arrays 248
Thinking About Flags 249
Caleb's U.S. Themed Flags 250
Sophia's Work 252
Design-a-Flag Challenge 253
Boxes & Banners 255
Simplifying Fractions Review 256

© The Math Learning Center | mathlearningcenter.org

Unit 7
Division & Decimals

Rob's Review 257
Array Work 258
Work Place Instructions 7A Roll Five 259
Roll Five & Ratio Tables 260
Fruit Pizza 261
Thinking About Division 262
Food Project 263
Division with Fractions 264
Story Problems 265
Thinking About Money 267
Multiplication Round & Check 268
Fraction Division on a Clock 269
Work Place Instructions 7B
Quotients Race to One Hundred 270
Dividing Fractions & Whole Numbers 272
Dividing Marbles 273
Dealing with Remainders 274
Story Problems: Division with Remainders 277
Division Practice 278
Exponents & Powers of Ten 279
Patterns in Multiplying by Powers of Ten 280
Multiplying by Powers of Ten Practice 282
More Exponents & Powers of Ten 283
Patterns in Dividing by Powers of Ten 284
Dividing by Powers of Ten Practice 287
Multiplying & Dividing by Powers of Ten 288
Using the Area Model to Multiply Decimal Numbers 289
Multiplying Two Decimal Numbers 290
More Decks 291
Decimals, Powers of Ten & Exponents 292
Decimal Division with Money 293
Comparing & Multiplying Fractions & Decimals 295
Using Models & Strategies 296
Common Division Mistakes 297
Reviewing Decimal Addition & Subtraction 298

Unit 8
Solar Design

Temperature Conversions 299
Absorbing & Reflecting Solar Energy 300
Reading a Line Graph 303
Concentrating Solar Energy 304
Solar Concentration 307
Collecting Solar Energy 308
Solar Collection 311
Solar Boxes 312
More Solar Boxes 314
Changing Surface Area 315
Earth Materials 316
Earth Materials in Boxes 318
Earth Materials Questions 319
Earth Materials Experiment 320
Window Orientation 321
Making Windows 323
Insulation Materials 324
Amount of Insulation Materials 327
Insulating Our House 328
Buying Window Materials 329
Testing Our House 330
Insulation Experiment 332
Insulation Graph Questions 333
Using Energy 334
Solar Devices 335
Solar PV Cells 338
Solar Collector Experiment 339
Choosing Our Materials 340
Another Solar House 342
Determining House Materials 343
Testing Our Final Houses 344
Floor Plan 347
Room Volume 349
More Solar Features 350

© The Math Learning Center | mathlearningcenter.org

Work Place Instructions 1A The Product Game

Each pair of players needs:

- a 1A The Product Game Record Sheet to share
- 2 game markers
- pencils

1 Players decide who is going first. Player 1 is O and Player 2 is X.

2 Player 1 places one of the game markers on any factor.

3

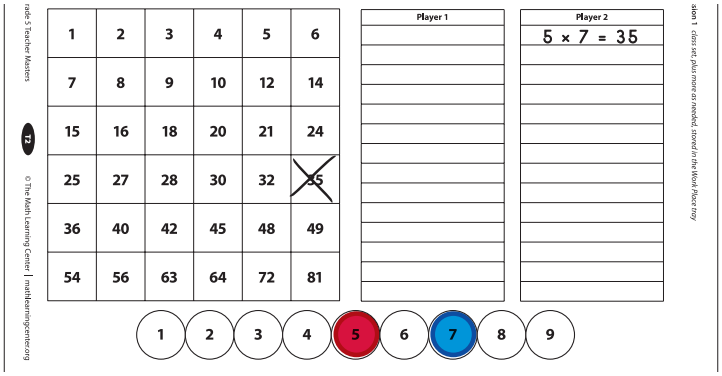

Player 2 places the other game marker on a factor. Then, he multiplies the two factors, draws an X on the product, and writes an equation to match the combination.

Player 1 *I choose 5.*

Player 2 *I choose 7. Let's see, 5 × 7 is 35, and I'm X, so I'll put my X on 35.*

4

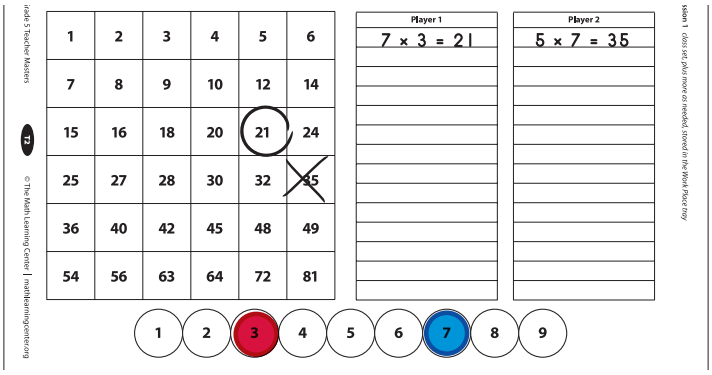

Player 1 moves one game marker to get a new product. She can move either of the markers.

Player 1 *I'll move the factor marker from the 5 to the 3. Since 7 × 3 is 21, I get to put an O on 21.*

5 Play continues until a player gets four products in a row across, up and down, or diagonally.

- Only one factor marker can be moved during a player's turn.
- Players can move a game marker so that both are on the same factor. For example, both markers can be on 3. The player would mark the product 9 because 3 × 3 = 9.
- If the product a player chooses is already covered, the player loses that turn.

Game Variation

A Players play for five in a row.

NAME | **DATE**

You Choose

1 Choose 15 of the problems below to solve.

$8 \times 5 =$	$7 \times 7 =$	$4 \times 6 =$	$3 \times 8 =$	$4 \times 7 =$
$4 \times 9 =$	$6 \times 7 =$	$6 \times 8 =$	$8 \times 4 =$	$3 \times 6 =$
$10 \times 4 =$	$8 \times 10 =$	$8 \times 9 =$	$6 \times 11 =$	$12 \times 10 =$
$15 \times 4 =$	$40 \times 6 =$	$50 \times 8 =$	$10 \times 9 =$	$14 \times 9 =$
$25 \times 4 =$	$11 \times 9 =$	$6 \times 12 =$	$12 \times 9 =$	$7 \times 60 =$
$30 \times 6 =$	$13 \times 8 =$	$11 \times 5 =$	$25 \times 8 =$	$12 \times 8 =$

2 Explain how you decided which problems to solve.

 © The Math Learning Center | mathlearningcenter.org

NAME | DATE

Product Game Problems

ex Chloe and Ava were playing The Product Game. Their factor markers were on 4 and 5. Ava decided to move the marker from 5 to 7. Write a numerical expression to represent her move.

4×7

1 Chris and Katie were playing The Product Game. Their factor markers were on 9 and 2. Chris decided to move the marker from 2 to 6. Write a numerical expression to represent his move.

2 Eric and William were playing The Product Game together. William put an X on 42. One factor marker was on 6. The other factor marker was on _____.

3 Cindy placed an X on the product 36. What are all the possible locations of the two factor markers?

4 Eli placed an O on the product 24. What are all the possible locations of the two factor markers?

5 Hannah and Sean were playing The Product Game. Hannah needed to land on the product 18 to win the game. The markers were on 4 and 6.

a Which factor marker should Hannah move?

b Where should she place it?

6 Solve the following problems.

8	8	4	8	6		
× 10	× 5	× 6	× 6	× 12	× 12	× 8
					96	32

 © The Math Learning Center | mathlearningcenter.org

NAME | DATE

More Product Game Problems

1

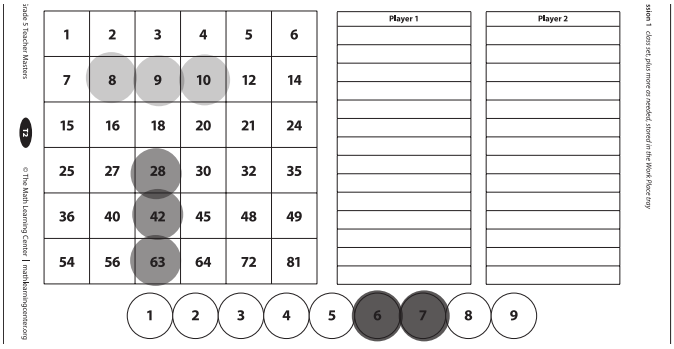

Jack and Connor are playing The Product Game. They are using light and dark markers instead of X's and O's to cover their products on the game board.

a Jack is using the light markers. What move should he make next? Tell why.

b Connor is using the dark markers. What move should he make next? Tell why.

2

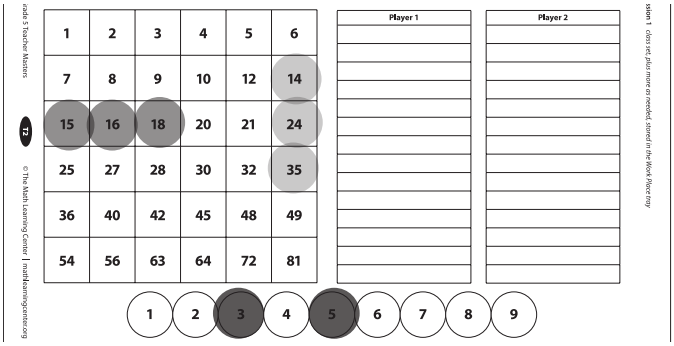

Melanie and Jasmine are also playing The Product Game.

a Melanie is using the light markers. What move should she make next? Tell why.

b Jasmine is using the dark markers. What move should she make next? Tell why.

3 Solve the following.

11	11			9	9	9
× 8	× ☐	× 3	× 6	× 4	× ☐	× 9
☐	44	21	42	☐	45	☐

NAME | DATE

Facts & Boxes

1 To multiply numbers by 5, Kaylee first multiplies by 10 and then finds half the product.

a Write an expression with parentheses to show how Kaylee would solve 9 × 5.

b What is 9 × 5?

c Marshall says he would rather use 10 × 5 to find 9 × 5.
Write an expression with parentheses that uses 10 × 5 to find 9 × 5.

Match each expression with the correct box.

2 4 layers of 3-by-5 cubes (3 × 5) × 4

3 4 layers of 3-by-2 cubes (3 × 2) × 4

4 4 layers of 3-by-4 cubes (3 × 4) × 4

a

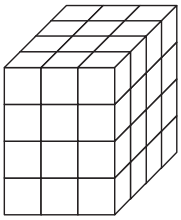

b

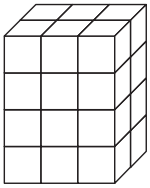

c

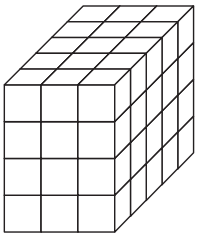

5

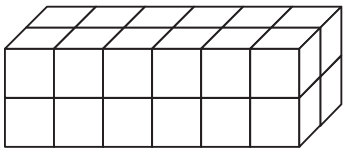

Fill in the dimensions of this box: (_____ × _____) × _____

dimensions of each layer — number of layers

6 Solve the following problems.

8	8	12	12	3	7	
× 4	× 8	× 10	× 5	× 7	× 6	× 6
						42

© The Math Learning Center | mathlearningcenter.org

NAME | DATE

Fact Connections

1 Fill in the facts. Look for relationships.

3	3	3	6	6	6
× 2	× 4	× 8	× 2	× 4	× 8

2 Use the above information to help you fill in the blanks.

a $3 \times 4 =$ _____ $\times (3 \times 2) =$ _____

b $3 \times 8 =$ _____ $\times (3 \times 4) =$ _____

c $6 \times 2 = (3 \times 2) \times$ _____ $=$ _____

d $6 \times 4 = 2 \times (6 \times$ _____$) =$ _____

e $2 \times (6 \times 4) =$ _____ $\times 8 =$ _____

3 Fill in the facts. Look for relationships.

4	4	4	8	8	8
× 2	× 4	× 8	× 2	× 4	× 8

4 Use the above information to help you write an equation that includes parentheses.

ex $8 \times 4 = 2 \times (8 \times 2)$ "To find 8×4, I can double 8×2."

a $4 \times 6 =$

b $4 \times 12 =$

c $8 \times 8 =$

5 **CHALLENGE** Complete the following equations.

a $4 \times 67 =$ _____ $\times (2 \times 67)$

b $8 \times 198 = 2 \times ($_____ $\times 198)$

c _____ $\times 3{,}794 = 2 \times (4 \times 3{,}794)$

 © The Math Learning Center | mathlearningcenter.org

NAME | DATE

Are They Equivalent?

1 Mark each of the following equations *true* or *false* and tell how you know.

a $12 \times 6 = 24 \times 3$ _____

b $7 \times 4 = 28 \times 2$ _____

c $48 \times 6 = 24 \times 3$ _____

d $16 \times 4 = 2 \times 32$ _____

e $(22 \times 7) \times 59 = 22 \times (7 \times 59)$ _____

2 Fill in the blank to make each equation true.

a $6 \times$ _____ $= 3 \times 14$

b $8 \times 5 = 4 \times$ _____

c $12 \times 16 =$ _____ $\times 8$

d _____ $\times 8 = 16 \times 2$

e $4 \times$ _____ $= 2 \times 26$

3 **CHALLENGE** Thao says she can find the answer to 8×90 by halving the 8 and doubling the 90 again and again until she gets down to 1×720. Is she correct? Prove your answer.

 © The Math Learning Center | mathlearningcenter.org

NAME | DATE

Smaller Boxes

Brad needs some boxes to hold his smaller orders of 12 baseballs.

1 List all the possible boxes that could hold 12 balls, if each ball takes up a $1 \times 1 \times 1$ space. You can use numbers, labeled sketches, or words to show, but try to use a system where you can be sure you've found all the different boxes.

2

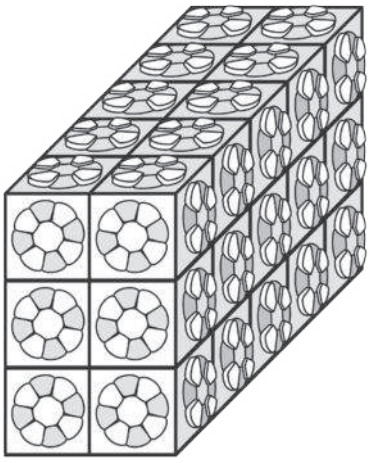

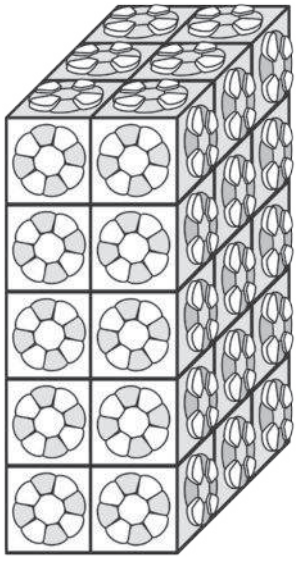

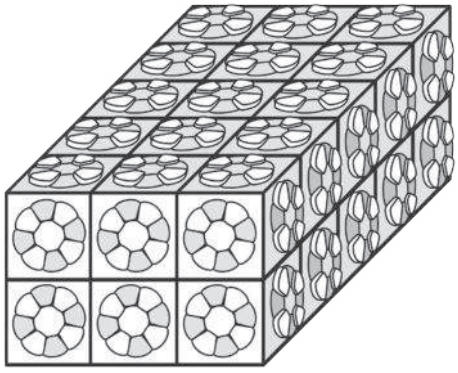

Match each expression with the correct box below.

The numbers in parentheses represent the dimensions of the base and the third number represents the height (number of layers).

a $(2 \times 3) \times 5$ **b** $(3 \times 5) \times 2$ **c** $(2 \times 5) \times 3$

 © The Math Learning Center | mathlearningcenter.org

NAME | DATE

Calculating Cardboard

Below is a list of six possible box designs for Brad's 24 baseballs. Determine how many units of cardboard are needed to construct each box.

Brad's Baseballs	
Box Design	**Square Units of Cardboard Needed**
$(1 \times 1) \times 24$	
$(1 \times 2) \times 12$	
$(1 \times 3) \times 8$	
$(1 \times 4) \times 6$	
$(2 \times 2) \times 6$	
$(2 \times 3) \times 4$	

 © The Math Learning Center | mathlearningcenter.org

NAME | DATE

Zack's Strategies

Zack has been working with a variety of multiplication strategies.

1 Write an expression to describe each of the statements Zack made.

a To solve 24 × 15, I double and halve.

b To solve 14 × 8, I find 14 × 10 and remove 2 groups of 14.

2 Evaluate the two expressions above (in other words, find the values).

a

b

3 Fill in the blanks.

a (2 × 3) × _____ = 30

b 4 × (_____ × 4) = 48

4 True or False?

a 4 × 9 = (4 × 10) – 1 _____

b 9 × 13 = (10 × 13) – (1 × 9) _____

5 Solve the following.

a 9 × 3 = _____ 9 × 30 = _____

b 15 × 4 = _____ 15 × 40 = _____

 © The Math Learning Center | mathlearningcenter.org

NAME | **DATE**

How Many Boxes?

1 Shane is making boxes to hold baseballs. He wants the dimensions to be $3 \times 5 \times 7$ units. How many balls can one of Shane's boxes hold?

2 Riley is also making boxes to hold baseballs. She wants the dimensions of her boxes to be $4 \times 6 \times 3$ units. How many balls can one of Riley's boxes hold?

3 Raquel found two boxes in her storeroom. One box has the dimensions $6 \times 2 \times 3$ and the other is $2 \times 3 \times 6$. Which box holds more balls? Explain your thinking.

 © The Math Learning Center | mathlearningcenter.org

Work Place Instructions 1B The Multiple Game

Each pair of players needs:

- 2 colored pencils of different colors
- a 1B Multiple Game Record Sheet to share

1 Player 1 circles a target multiple on the game board.

The number must be a multiple of other numbers (not only itself). In the first turn, any number except 1 can be chosen.

2 Player 2 circles all the factors of the target multiple, not including the target multiple itself.

For example, if Player 1 chooses 12 as a target multiple, Player 2 circles 1, 2, 3, 4, and 6 because 12 is a multiple of each.

1B The Multiple Game Record Sheet

Player 1 Michelle Player 2 Malia

The Multiple Game

1	2	3	4	5
6	7	8	9	10
11	12	13	14	15
16	17	18	19	20
21	22	23	24	25
26	27	28	29	30

Michelle circled 12, so Malia circles 1, 2, 3, 4, and 6.

3 Then, Player 2 chooses and circles a new target multiple, and Player 1 circles all the available (uncircled) factors of Player 2's target multiple.

Once a number on the game board has been circled, it may not be used again.

1B The Multiple Game Record Sheet

Player 1 Michelle Player 2 Malia

The Multiple Game

1	2	3	4	5
6	7	8	9	10
11	12	13	14	15
16	17	18	19	20
21	22	23	24	25
26	27	28	29	30

Malia circled 20, so Michelle circles 5 and 10. Michelle can't circle 2 or 4 because they have already been used.

4 Players take turns choosing target multiples and circling factors. When the numbers remaining are not multiples of any uncircled numbers (i.e., when no further plays can be made) the game is over.

If a player chooses a target multiple for which there are no factors that can still be circled, the chosen target multiple must be crossed out and the player loses their turn.

5 Each player finds the sum of the numbers that are circled with their color. The greatest total wins.

Game Variations

A A pair of players may play against another pair.

B Players may create a game board that contains numbers greater than 30.

 © The Math Learning Center | mathlearningcenter.org

NAME | DATE

Milo's Multiples

1 Help Milo find at least three multiples for each number below.

a 12: _____ , _____, _____

b 16: _____ , _____, _____

c 23: _____ , _____, _____

2 Help Milo find the factors of each of the numbers below.

a 12: _____, _____, _____, _____, _____, _____

b 16: _____, _____, _____, _____, _____

c 23: _____, _____

d 36: _____, _____, _____, _____, _____, _____, _____, _____, _____

3 What factors do 16 and 24 have in common?

4 What are two multiples that 8 and 16 have in common?

5 **CHALLENGE** Farah's mom told her she's thinking of a number that is a multiple of 12. What else can Farah say with certainty about the number her mom is thinking of?

 © The Math Learning Center | mathlearningcenter.org

NAME | DATE

Thinking About The Multiple Game

1 List the factors for each number below. Write P next to numbers that are prime and C next to numbers that are composite.

a 29:

b 25:

c 24:

d 23:

2 Which of the above numbers would you choose if you were going first in The Multiple Game? Why?

3 In The Multiple Game, when would be a good time to choose the number 30?

4 Write an expression for each of the calculations below.

a Multiply 3 by 6, and divide by 9.

b Subtract 10 from 30, and then multiply by 20.

c Add 13 and 17 and 21, and multiply the sum by 25.

d Divide 36 by 4, then add 45.

 © The Math Learning Center | mathlearningcenter.org

NAME | DATE

Pricing Brad's Baseballs page 1 of 2

Brad is taking inventory of the balls in the storeroom and deciding how to price them to sell. Solve each problem and write an expression or equation to represent it.

1 There is a box of 100 miscellaneous balls that Brad wants to sell.

a What are one or two possible sets of dimensions for the box?

b What is the total price for the box of balls if Brad charges $20 per ball?

c What if he charges $19 per ball?

d What if he charges $21 per ball?

2 Brad noticed there are actually only 99 balls in the box.

a What is the total price if Brad charges $20 per ball?

b What if he charges $19 per ball?

c What if he charges $21 per ball?

(continued on next page)

 © The Math Learning Center | mathlearningcenter.org

NAME | DATE

Pricing Brad's Baseballs page 2 of 2

3 Brad keeps championship balls on a rack, as shown in the picture of Brad's Baseball Storeroom.

a How many balls are on the championship rack?

b Write an expression to represent how you could quickly find the number of balls on the championship rack without counting every one.

c What is the total price if Brad charges $25 per championship ball?

4 Brad has a box of 72 bargain baseballs.

a What is the total price for all the bargain baseballs if each ball is $10?

b What is the total price for the bargain baseballs if each ball is $9?

c If Brad charges $792 for the whole box, how much is each ball?

d If Brad charges $648 for the whole box, how much is that for each ball?

5 **CHALLENGE** There is a box of Blue Bombers that contains 72 baseballs. What are the dimensions of all of the possible boxes that contain 72 baseballs? Which one do you think is pictured in the storeroom?

 © The Math Learning Center | mathlearningcenter.org

NAME | DATE

Lily's Lacrosse Team

Lily is the manager of her school's lacrosse team. Help Lily keep track of the team's equipment. Show your work using numbers, sketches, or words.

1

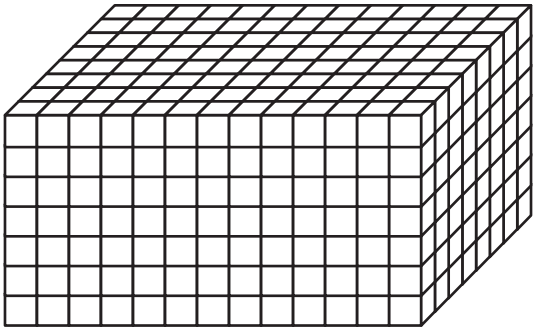

Lily brought this box of lacrosse balls to practice on Monday.

a How many lacrosse balls does the box hold if one lacrosse ball fits in a 1 unit × 1 unit × 1 unit space?

b How much cardboard does it take to make the box?

2 Lily needs to buy 110 new lacrosse balls for the team. The balls come in sets of 22.

a How many sets of lacrosse balls should Lily buy?

b If one set of 22 lacrosse balls costs $20, how much will 110 lacrosse balls cost?

3 Is each equation true or false?

a $98 \times 34 = (100 \times 34) - (1 \times 34)$ _____

b $46 \times 28 = 23 \times 56$ _____

 © The Math Learning Center | mathlearningcenter.org

NAME | DATE

Sam's Sewing Supplies

1 Sam needs more thread for a sewing project. One spool of thread costs 72 cents. Fill out the ratio table below to find out how much 12 spools of thread cost.

Spools of thread	1	2	10	12	
Cost	72				

a How much do 12 spools of thread cost?

b How would you figure out how much 24 spools of thread cost?

c Write an expression with parentheses to show how you would figure out how much 24 spools of thread cost.

2 Sam saw a sign advertising thread on sale. The sign said, "Thread Sale! 12 spools for 840 cents, 15 spools for 900 cents, and 18 spools for 990 cents."

Which is the best deal? Why? Show your thinking.

3 Write an expression for the calculation.

ex To find 18 times 35, I double 35 and halve 18:
$(35 \times 2) \times \frac{1}{2} \times (18)$ or $(35 \times 2) \times (18 \div 2)$

a To find 38 times 14, I multiply 30 times 14 and 8 times 14 and add the two products together.

 © The Math Learning Center | mathlearningcenter.org

NAME | **DATE**

Charlie's Chocolates

Charlie is filling boxes with handmade chocolates. She starts with the following boxes.

1 Charlie fills a box with 5 layers. Each layer has 3 rows of 5 chocolates.

a Write an expression that shows how many chocolates are in the box.

b Write an equation shows how many chocolates are in the box.

c Charlie's brother dropped his baseball on the box and broke 6 chocolates, which had to be removed. Write an expression that shows how many chocolates are in the box now.

d Write an equation that shows how many chocolates are in the box now.

2 Charlie fills 2 more boxes with chocolates. These boxes have 7 layers of chocolates with 12 chocolates in each layer. Then, Charlie puts both boxes together in a larger box.

a Write an expression that shows how many chocolates are in the larger box.

b Write an equation that shows how many chocolates are in the larger box.

 © The Math Learning Center | mathlearningcenter.org

Work Place Instructions 1C Beat the Calculator

Each pair of players needs:

- a set of Beat the Calculator Cards to share
- scratch paper and pencil (optional)
- 1 calculator to share

If your calculator can use parentheses, make sure to enter parentheses when they're shown on the cards. To play using other calculators, make sure to press = after any expression in parentheses. For example, to calculate (100 + 1) × 73, press the = button after the number 1 and then again after the number 73.

1 One player shuffles the cards and places the deck face-down. Players decide which of them will start with the calculator, and they decide on the number of rounds they will play.

2 The player with the calculator turns over a card so both players can see it.

3 The player with the calculator enters the problem exactly as it is written on the card.

If the calculator doesn't have parentheses, the player should enter the parts in parentheses first, then = to get a result. They must then clear the calculator and enter the rest of the problem using the result in place of the part in parentheses.

4 At the same time, the other player evaluates the expression using an efficient strategy, either mentally or with paper and pencil.

5 The player who gets the correct answer first keeps the card.

6 Players compare answers and share strategies for evaluating the expression.

7 Players switch roles and draw again. (The player who didn't have the calculator has it now.)

8 The game continues for an agreed-upon number of rounds. The player with the most cards at the end wins.

Game Variations

A Players write their own problems on cards, mix them up, and then choose from those problems.

B Instead of racing the calculator, students race each other to find the answer mentally, and check the answer to be sure it's correct using a calculator if necessary.

C Players play cooperatively by drawing a card and discussing their preferred mental strategy.

D Players spread the cards face-down on the table. Each student chooses a different card at the same time and then races to see who gets the correct answer first.

 © The Math Learning Center | mathlearningcenter.org

NAME | DATE

Expressions & Equations

1 Write a numerical expression that includes grouping symbols for each:

a To find 8 × 17, I double and halve.

b To find 36 × 19, I find 36 times 20 and remove 1 group of 36.

c To find the volume of a box that has a 19 by 22 base and 27 layers, I multiply the area of the base times the height.

2 Write an equation for each:

a To find 7 times 32, I double and halve.

b To find 26 times 13, I multiply 20 times 13 and add it to 6 times 13.

c To find 98 times 54, I multiply 100 times 54 and subtract 2 times 54.

3 Show your work for each problem.

a Xavier counted 38 balls in one layer of a box. The box has 17 layers. How many balls can the box hold?

b A box holds 448 balls. Each layer has 28 balls. How many layers does the box have?

 © The Math Learning Center | mathlearningcenter.org

NAME | **DATE**

Multiplication & Division

 © The Math Learning Center | mathlearningcenter.org

NAME | DATE

Mathematical Thinking

1 Katie says she can multiply 5 × 68 by multiplying 10 × 68 and dividing the answer in half.

a Do you agree or disagree? Explain your thinking.

b Write an expression that shows Katie's thinking. Use parentheses.

2 Henry says he can multiply 99 × 57 by multiplying 100 × 57 and then adding one more 57.

a Do you agree or disagree? Explain your thinking.

b Write an expression that shows Henry's thinking. Use parentheses.

3 Paris is packing a crate of flower pots. She puts 2 rows of 6 flowerpots in each layer of a box. There are 2 layers in the box.

a Write an expression that shows how many flowerpots are in the box.

b Write an equation to show how many flowerpots are in the box.

 © The Math Learning Center | mathlearningcenter.org

NAME | DATE

Division Story Problems page 1 of 2

For each problem on this page and the next,

- Write an equation, including parentheses if needed, to match the situation.
- Find the answer. You can use base ten pieces to model and solve the part of the problem that requires division.
- Label your answer with the correct units.
- Explain what you did with the remainder and why.

1

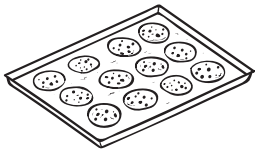

Josh and his three friends baked cookies last Saturday. When they were finished, they had 65 cookies. Each of the 4 friends ate 2 cookies right away and divided the rest equally to take home. How many cookies did each of the friends get to take home?

2

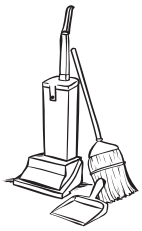

Sara and 5 of her friends did chores all Saturday and earned $75.00. Sara's dad was so pleased with their work that he gave each of the 6 children a $2.00 tip in addition to the $75.00. They shared the work equally, so they want to share all the money equally. How much money will each person get?

3

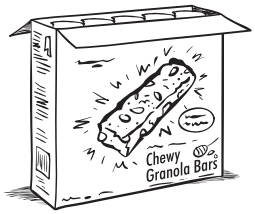

Mrs. O'Donnell is taking 36 fifth graders and 7 parent helpers on a field trip. She wants to give each person, including herself, 2 granola bars for snacks. If there are 5 granola bars in a box, how many boxes will she need to buy?

(continued on next page)

 © The Math Learning Center | mathlearningcenter.org

NAME | **DATE**

Division Story Problems page 2 of 2

4

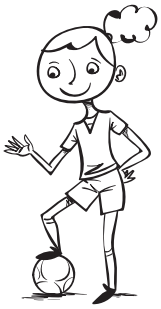

Eighty-nine kids showed up for the first soccer practice. The coaches organized them into groups of 4 for warm-up exercises. How many groups were there?

5

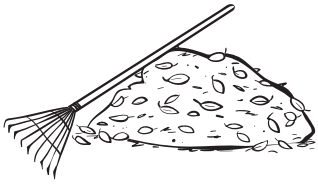

Jamal and three of his friends raked leaves every weekend for a month. By the end of the month, they earned $91.00. They paid $4.00 to Jamal's little brother for helping out a little on the last day. Then the four friends divided the rest of the money equally. How much did each friend get?

6

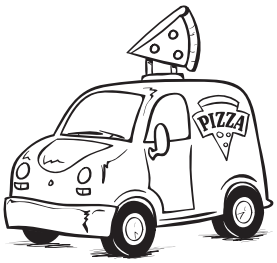

The drivers at Pizza Palace were loading up their 3 delivery vans for the evening. There were 65 pizzas. The boss told them to put an equal number of pizzas in each van and said they could split any leftovers equally. How much of a leftover pizza did each of the 3 drivers get?

 © The Math Learning Center | mathlearningcenter.org

NAME | DATE

What Should You Do with the Remainder?

1 For each problem below:

- Use numbers, words, or labeled sketches to solve the problem
- Figure out the best way to handle the remainder for that situation
- Write an equation to show each problem and the answer

	Story Problem
a 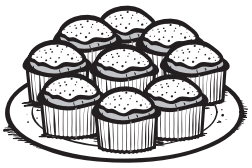 Your Work:	Four friends made 55 cupcakes and shared them equally. How many cupcakes did each friend get?
b 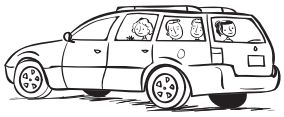 Your Work:	There are 55 kids in the After-School Club. Tomorrow they are going to the zoo. If each car can carry 4 kids, how many cars will they need to get to the zoo?
c 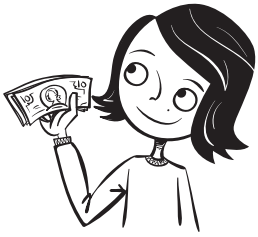 Your Work:	Emma and her 3 friends did chores for Emma's dad on Saturday. They earned $55.00 and split it evenly. How much money did each of the 4 children get?

 © The Math Learning Center | mathlearningcenter.org

NAME | DATE

Race Car Problems

1 Race cars can drive about 5 miles on 1 gallon of gasoline. If a race car goes 265 miles in one race, about how many gallons of gasoline will it use? Show all your work. Note: You can use the base ten area and linear pieces to help solve this problem.

2

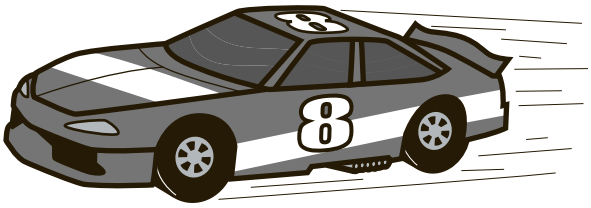

There were 43 cars in the race. They all finished the 265 miles of the race and they each used about 1 gallon of gas to go 5 miles. About how many gallons of gas did the cars use altogether to finish the race? Show all your work.

 © The Math Learning Center | mathlearningcenter.org

NAME | **DATE**

Quotients Win, Game 2

Red Team _____ Blue Team _____

1

140 ÷ 10 = _____

2

300 ÷ 20 = _____

3

100 ÷ 20 = _____

4

150 ÷ 15 = _____

5

100 ÷ 10 = _____

6

260 ÷ 10 = _____

Red Score _____ Blue Score _____

© The Math Learning Center | mathlearningcenter.org

Work Place Instructions 1D Quotients Win

Each pair of players needs:

- 2 copies of one of the 1D Quotients Win Record Sheets (there are 6 different sheets; make sure you each get a copy of the same one)
- 2 dice numbered 1–6
- 1 set of base ten area pieces
- 1 set of base ten linear pieces
- 1 red and 1 blue colored pencil or fine-tip felt marker

1 Each player gets 1 die and rolls it at the same time. If they both get the same number, they roll again until they have different numbers.

2 Each player solves the problem that has the same number as the number they rolled. Players solve their problems at the same time.

3 Each player makes a labeled sketch of the problem on the record sheet and fills in the answer, using their colored pencil or marker to sketch the dimensions and a regular pencil for the rest of the work. Players can build a model with base ten pieces first, but they don't have to.

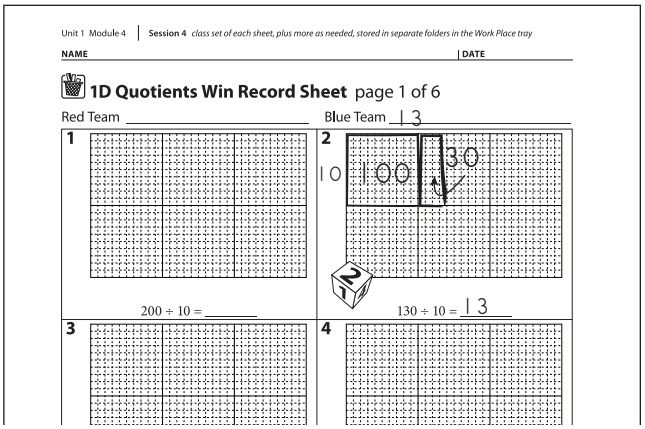

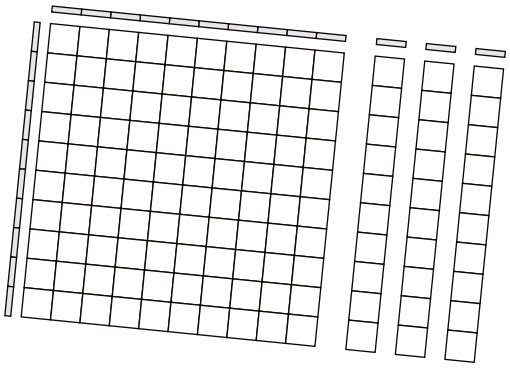

> ***Alisha*** *I rolled a 2, so I have to do problem 2 on the game sheet. That's 130 ÷ 10. First I'll lay out a linear strip to show 10 and then start fitting in base ten pieces until I get to 130. My rectangle turned out to be 13 along the other side, so that's the answer. Now I have to make a sketch.*

4 Players roll and solve the problems until they have each solved 3. If they roll the number of a problem that has already been solved, they roll again until they get the number of a problem that has not been solved yet. (Players must use the first number that has not been solved). When they are done, they check each other's work.

5 At the end of the game, players add their quotients and record their score at the bottom of the sheet. The player with the higher score wins.

Game Variations

A Players take turns instead of both going at once. They sketch and solve their partner's problems as well as their own on their record sheet. They work together to make sure their answers are correct.

B Players use Record Sheets 5 and 6, which are much more challenging.

 © The Math Learning Center | mathlearningcenter.org

NAME | DATE

Multiplication & Division Problems

1 Fill in the missing numbers.

6 × ☐ = 48	8 × ☐ = 16	☐ × 5 = 40	☐ × 6 = 54	4 × ☐ = 28
5 × ☐ = 45	6 × ☐ = 30	☐ × 7 = 49	☐ × 4 = 16	8 × ☐ = 56

2 Write an equation to answer each question below.

	Question	Equation	Answer
ex	How many quarters are in 75¢?	75 ÷ 25 = 3	3 quarters
a	How many cartons of 12 eggs make 36 eggs in all?		
b	There are 6 cans of soda in a pack. How many packs make 42 cans?		
c	There are 24 cans of soda in a case. How many cases make 72 cans?		
d	There are 3 tennis balls in a can. How many cans make 27 balls?		
e	Jim rides his bike at 10 miles per hour. How many hours will it take him to ride 30 miles?		

 © The Math Learning Center | mathlearningcenter.org

NAME | DATE

Using Basic Facts to Solve Larger Problems

Knowing the basic multiplication and division facts can help you multiply larger numbers too. Start with the basic facts below and then complete the related fact family of larger numbers. Then make up your own fact family based on other related numbers.

	Basic Fact Family	Related Fact Family	Your Own Related Fact Family
ex	4 × 3 = 12	40 × 3 = 120	40 × 30 = 1,200
	3 × 4 = 12	3 × 40 = 120	30 × 40 = 1,200
	12 ÷ 4 = 3	120 ÷ 40 = 3	1,200 ÷ 40 = 30
	12 ÷ 3 = 4	120 ÷ 3 = 40	1,200 ÷ 30 = 40
1	____ × ____ = ____	80 × 6 = 480	____ × ____ = ____
	6 × 8 = 48	____ × ____ = ____	____ × ____ = ____
	____ ÷ ____ = ____	480 ÷ 80 = 6	____ ÷ ____ = ____
	48 ÷ 6 = 8	____ ÷ ____ = ____	____ ÷ ____ = ____
2	____ × ____ = ____	40 × 9 = 360	____ × ____ = ____
	9 × 4 = 36	____ × ____ = ____	____ × ____ = ____
	____ ÷ ____ = ____	360 ÷ 40 = 9	____ ÷ ____ = ____
	36 ÷ 9 = 4	____ ÷ ____ = ____	____ ÷ ____ = ____
3	____ × ____ = ____	30 × 7 = 210	____ × ____ = ____
	7 × 3 = 21	____ × ____ = ____	____ × ____ = ____
	____ ÷ ____ = ____	210 ÷ 30 = 7	____ ÷ ____ = ____
	21 ÷ 7 = 3	____ ÷ ____ = ____	____ ÷ ____ = ____

 © The Math Learning Center | mathlearningcenter.org

NAME | DATE

Money & Fractions

Note: You can use the money value pieces to help solve these problems if you like.

1 Write each amount as a decimal.

a 2 quarters = _____

b 3 dimes and 5 pennies = _____

2 Write each amount as a fraction of a dollar.

a 3 quarters = _____

b 7 dimes = _____

3 Use numbers, labeled sketches, or words to show your work.

a Mila has $\frac{1}{2}$ of a dollar. Claire has $\frac{1}{4}$ of a dollar. How much money do the girls have together? Record your answer as a fraction and as a decimal.

b Henry has $1\frac{1}{4}$ dollars. Angel has $1\frac{1}{2}$ dollars. How much money do the boys have together? Record your answer as a fraction and as a decimal.

c **CHALLENGE** Iris has $1\frac{3}{5}$ dollars. Violet has $2\frac{5}{10}$ dollars. How much money do the girls have together? Record your answer as a fraction and as a decimal.

 © The Math Learning Center | mathlearningcenter.org

NAME | DATE

Fractions & Mixed Numbers

1 Color in the strips to show the fractions named below. Each strip represents 1 whole.

ex $\frac{1}{4}$

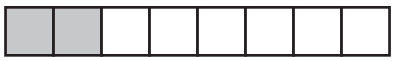

a $\frac{3}{8}$

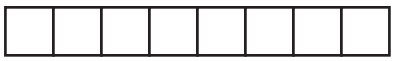

b $\frac{1}{2}$

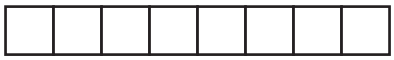

c $\frac{3}{4}$

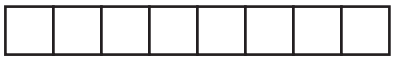

2 Color in the strips to show the improper fractions named below. The write the fraction as a mixed number. Each strip represents 1 whole.

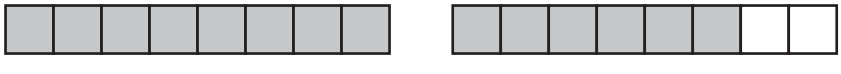

ex $\frac{7}{4}$

$1\frac{3}{4}$

a $\frac{12}{8}$

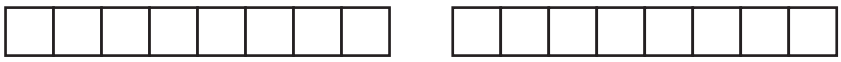

b $\frac{3}{2}$

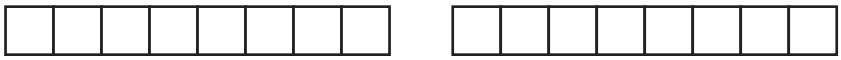

c $\frac{9}{8}$

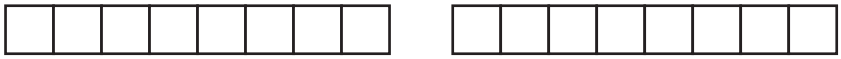

3 Fill in the blanks to show the unit fraction as a fraction of a dollar and as decimal (money) notation.

ex $\frac{1}{10} = \frac{10}{100} = 0.10$

a $\frac{1}{2}$ = _____ = _____

b $\frac{1}{4}$ = _____ = _____

c $\frac{3}{4}$ = _____ = _____

d $\frac{7}{10}$ = _____ = _____

Write in your math journal using numbers, labeled sketches, or words to explain your answer to the two problems below. (Hint: Use money value pieces to help.)

4 Esther had to solve $\frac{1}{2} + \frac{1}{4}$. She wrote: \$0.05 + \$0.75 = \$0.80, which is the same as $\frac{80}{100}$ of a dollar. So $\frac{1}{2} + \frac{1}{4} = \frac{80}{100}$. Do you agree or disagree with her work?

5 Thanh had to solve $\frac{1}{10} + \frac{1}{5}$. He wrote: \$0.10 + \$0.20 = \$0.30, which is the same as $\frac{3}{10}$ of a dollar, so $\frac{1}{10} + \frac{1}{5} = \frac{3}{10}$. Do you agree or disagree with his work?

 © The Math Learning Center | mathlearningcenter.org

NAME | **DATE**

Fractions on a Clock Face

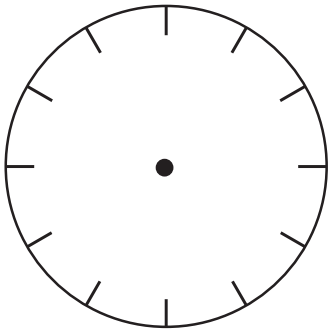

$\frac{1}{2}$

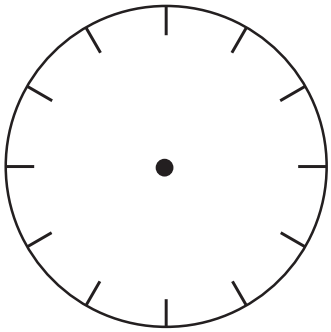

$\frac{1}{2}$ =

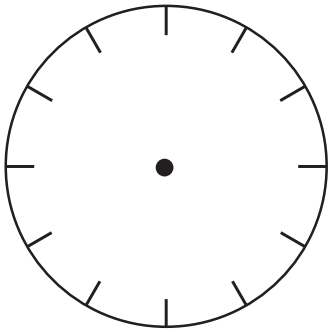

$\frac{1}{4}$

$\frac{1}{4}$ =

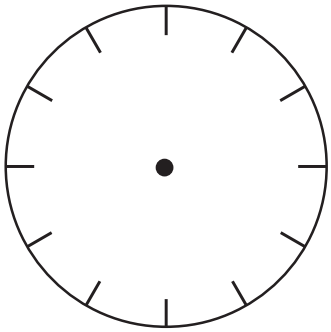

$\frac{1}{3}$

$\frac{1}{3}$ =

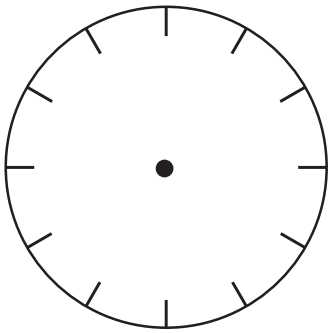

$\frac{1}{6}$

$\frac{1}{6}$ =

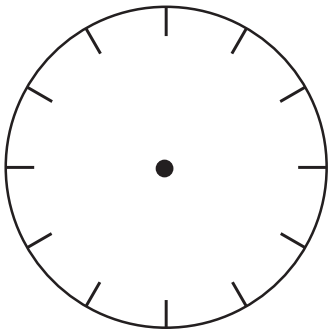

$\frac{1}{12}$

$\frac{1}{12}$ =

 © The Math Learning Center | mathlearningcenter.org

NAME | DATE

Clock Face Fractions

1 Color in the clock to show the fractions below. Each clock represents 1 whole.

a $\frac{1}{2}$

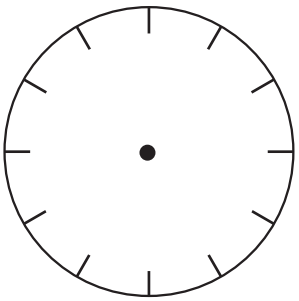

b $\frac{1}{4}$

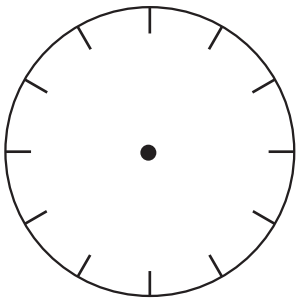

c $\frac{2}{6}$

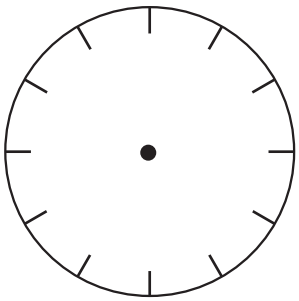

d $\frac{10}{6}$

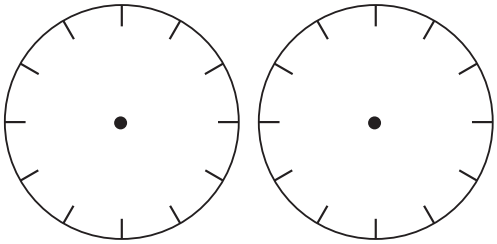

e $\frac{5}{3}$

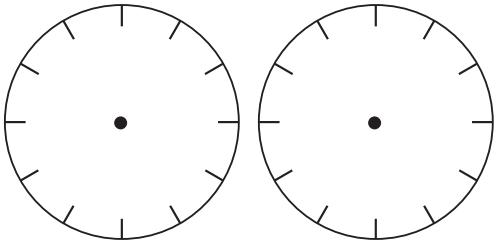

2 Use the pictures above to help complete each comparison below using <, >, or =.

ex $\frac{1}{2} > \frac{5}{12}$

a $\frac{6}{4}$ $1\frac{1}{2}$

b $\frac{5}{6}$ $\frac{5}{12}$

c $\frac{10}{6}$ $1\frac{1}{2}$

d $\frac{6}{2}$ $\frac{6}{4}$

e $\frac{3}{6}$ $\frac{2}{3}$

3 Subtract these fractions. (Hint: Think about money or clocks to help.)

a $\frac{1}{2} - \frac{1}{4} =$ _____

b $\frac{3}{4} - \frac{1}{10} =$ _____

c $1 - \frac{1}{6} =$ _____

d $2 - 1\frac{1}{4} =$ _____

4 A certain fraction is greater than 2. The denominator is 8. What must be true about the numerator? Explain your answer.

$\frac{?}{8}$ The numerator must be greater than _____ because:

 © The Math Learning Center | mathlearningcenter.org

NAME | **DATE**

Clock Fractions Problem String

Problem 1: _____

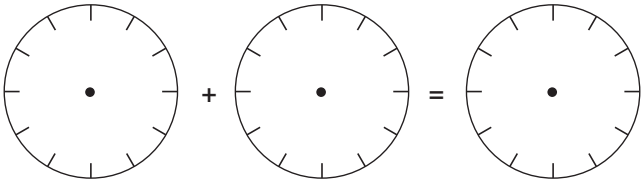

Problem 2: _____

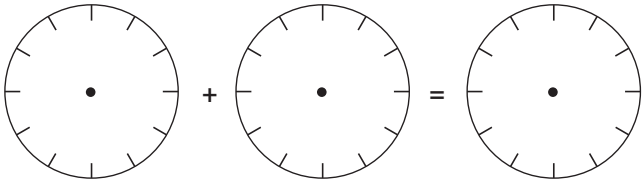

Problem 3: _____

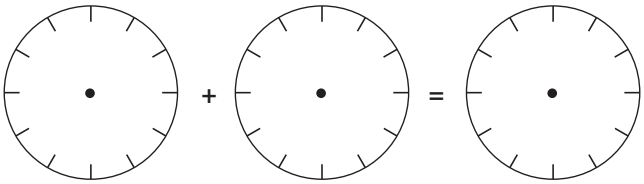

Problem 4: _____

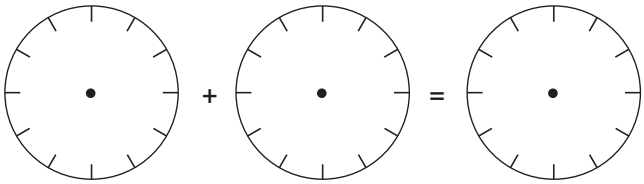

Problem 5: _____

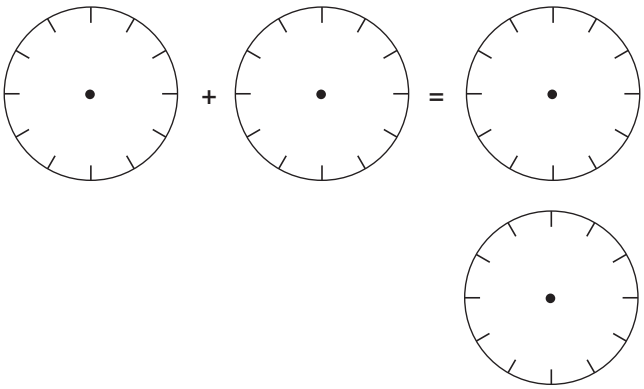

Problem 6: _____

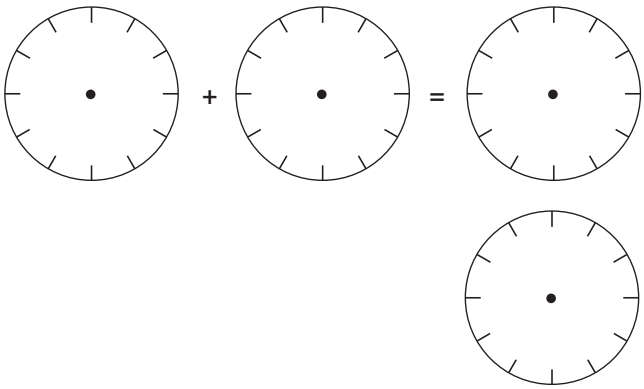

 © The Math Learning Center | mathlearningcenter.org

Work Place Instructions 2A Clock Fractions

Each pair of players needs:

- Two 2A Clock Fractions Record Sheets
- 1 spinner overlay
- colored pencils in several colors
- regular pencils

1 Player 1 spins both spinners and writes the two fractions as an addition expression under the words "Equations for Each Turn."

2 Then Player 1

- shades in both fractions on his first clock, using a different color for each fraction.
- labels each fraction
- records the sum of the two fractions to finish the equation for that turn.

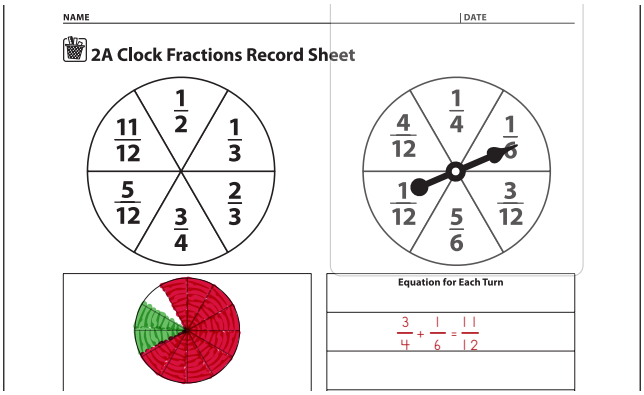

Three fourths is the same as nine twelfths, so I'm shading in nine twelfths red. One sixth is the same as two twelfths, so I'm shading in two twelfths green. These two shaded parts add up to eleven twelfths, so ¾ + ⅙ = ¹¹⁄₁₂.

3 Both players check the work to make sure that Player 1 shaded and labeled the fractions and wrote the equation correctly.

4 Player 2 takes her turn and both players check her work.

5 Players do not move on to the next clock until a clock is completely filled. However, if a clock is nearly filled and a player spins a fraction that is too big for it, the player can split the fraction to complete the first clock and put the rest of the fraction in the next clock.

6 When a clock is completely filled, players write an equation that shows the fractions in the clock on the line underneath the clock.

7 The first player to completely fill all three clocks wins the game.

If a player spins a fraction that is too big for the third clock, she loses that turn. Players must fill the last clock with the exact fraction needed. For example, if a player's third clock has ¹⁄₁₂ to fill in, the player has to spin ¹⁄₁₂ to complete the clock.

Game Variations

A Players can shorten the game by filling only two clocks or lengthen the game by drawing another clock.

B Players can work together to complete one record sheet, discussing each move and representation.

 © The Math Learning Center | mathlearningcenter.org

NAME | DATE

Adding Fractions

1 Show the fractions on the strips. Then add them and report the sum.

	First	Second	Add Them	Sum
a	$\frac{3}{4}$	$\frac{3}{4}$		
b	$\frac{3}{8}$	$\frac{1}{2}$		
c	$\frac{5}{8}$	$\frac{3}{4}$		
d	$\frac{1}{2}$	$\frac{7}{8}$		

2 Model each problem on a clock to add the fractions. Remember to label your work.

a $\frac{1}{2} + \frac{1}{6} =$

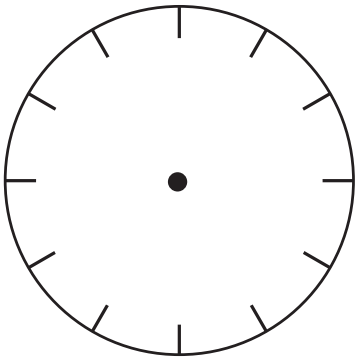

b $\frac{2}{3} + \frac{1}{6} =$

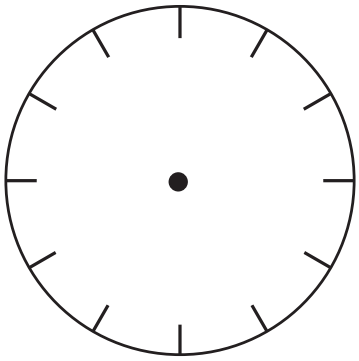

c $\frac{1}{3} + \frac{2}{6} =$

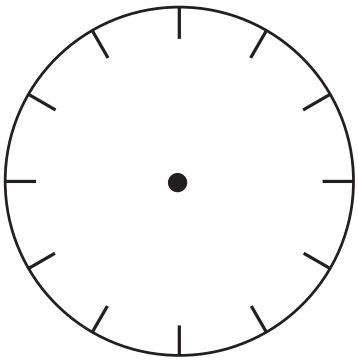

d $\frac{2}{3} + \frac{5}{6} =$

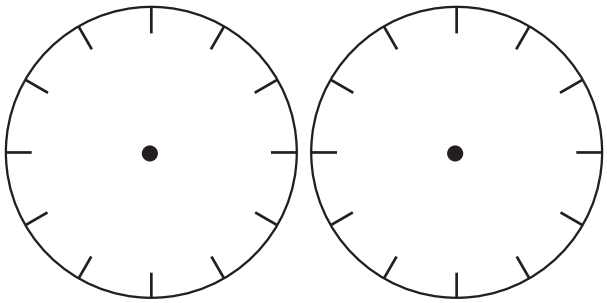

 © The Math Learning Center | mathlearningcenter.org

NAME | DATE

Equivalent Fractions on a Clock

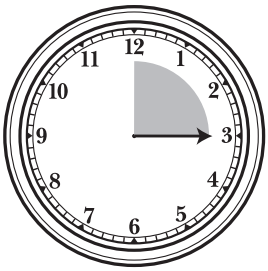

This clock is broken! The hour hand is stuck at the 12, but the minute hand can still move.

1 Marcus looked at the clock shown above and said, "$\frac{1}{4}$ of an hour has passed." Sierra said, "$\frac{3}{12}$ of an hour has passed." Ali said, "$\frac{15}{60}$ of an hour has passed." Their teacher said they were all correct. Explain how this could be possible.

2 Label each clock with at least 3 equivalent fractions to show what part of an hour has passed.

a

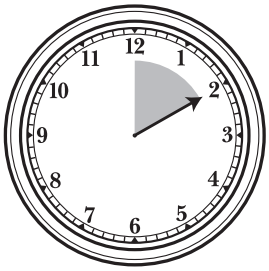

____ ____ ____

b

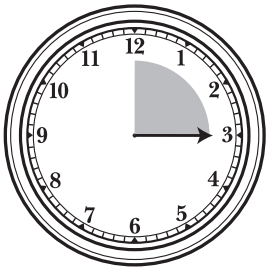

____ ____ ____

c

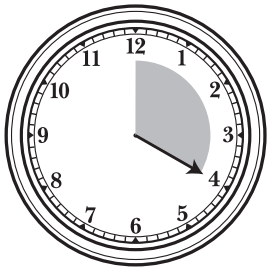

____ ____ ____

d

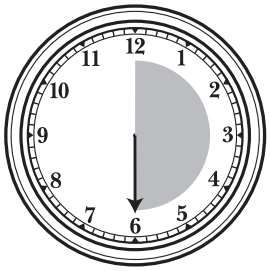

____ ____ ____

e

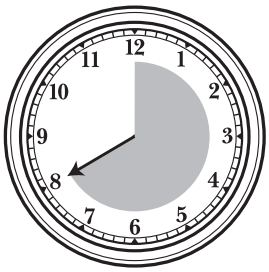

____ ____ ____

f

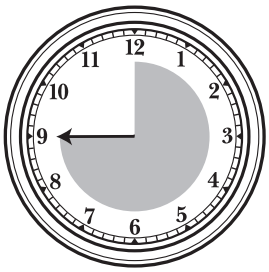

____ ____ ____

g

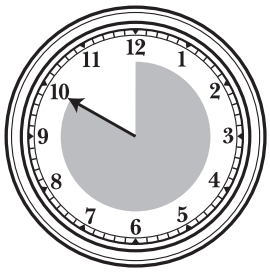

____ ____ ____

h

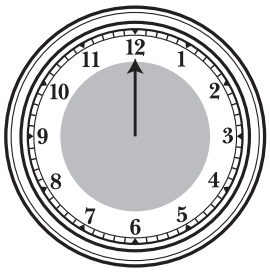

____ ____ ____

 © The Math Learning Center | mathlearningcenter.org

NAME | DATE

Adding Fractions

1 Each bar below is divided into 12 equal pieces. Show each fraction on a fraction bar.

ex $\frac{1}{3}$ 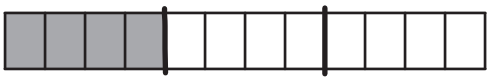

a $\frac{2}{3}$ 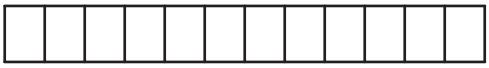

b $\frac{1}{4}$ 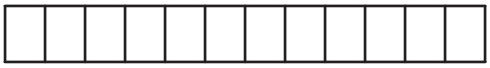

c $\frac{3}{4}$ 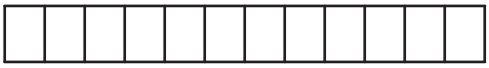

d $\frac{1}{2}$ 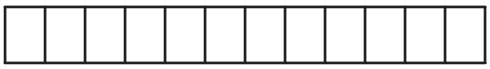

e $\frac{5}{6}$ 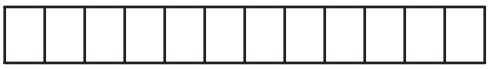

2 Rewrite each pair of fractions so that they have the same denominator. Then use the fraction bar pictures to show their sum. Write an equation to show both fractions and their sum.

Fractions to Add	Rewrite with Common Denominator	Picture and Equation
ex $\frac{2}{3} + \frac{1}{2}$	$\frac{2}{3} + \frac{1}{2} = \frac{4}{6} + \frac{3}{6}$	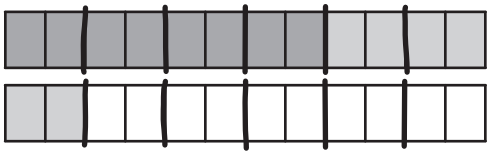 $\frac{4}{6} + \frac{3}{6} = \frac{7}{6}$ or $1\frac{1}{6}$
a $\frac{2}{3} + \frac{3}{4}$	$\frac{2}{3} + \frac{3}{4} =$ +	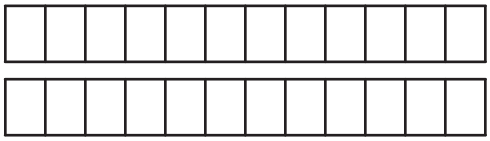
b $\frac{1}{3} + \frac{5}{6}$	$\frac{1}{3} + \frac{5}{6} =$ +	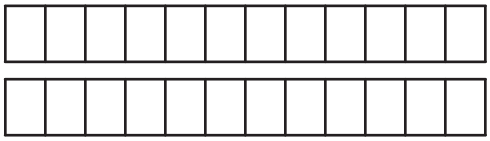
c $\frac{7}{12} + \frac{3}{4}$	$\frac{7}{12} + \frac{3}{4} =$ +	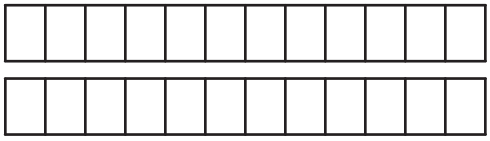

 © The Math Learning Center | mathlearningcenter.org

Work Place Instructions 2B Racing Fractions

Each pair of players needs:

- 1 Racing Fractions Game Board
- 1 Racing Fractions Record Sheet
- 1 deck of Racing Fractions Cards
- 8 red and 8 blue game markers

1 Each player places 1 game marker at 0 on each of the eight fraction number lines on the game board.

2 Each player chooses a fraction card. The player with the larger fraction goes first.

3 Player 1 takes a new fraction card and then moves one or more game markers the total distance shown on the card.

> ***Student*** *I got $\frac{4}{5}$, so I could move $\frac{4}{5}$ on the fifths track. But I'm really close to 2 on the tenths track, and $\frac{4}{5}$ is like $\frac{8}{10}$ I can use $\frac{2}{10}$ to get to the 2. Then I still have $\frac{3}{5}$ left to move my marker on the fifths track!*

4 The player writes the fraction from the fraction card in the left-hand column of her table and writes the fraction or equation that describes how the game pieces were moved in the right-hand column.

- If the player selected $\frac{4}{5}$ and moved $\frac{4}{5}$, she would write $\frac{4}{5}$. If the player selected $\frac{4}{5}$ and moved one marker $\frac{2}{10}$ and another marker $\frac{3}{5}$, she would write $\frac{2}{10} + \frac{3}{5} = \frac{4}{5}$.

5 Player 2 checks Player 1's work. If Player 2 disagrees, he has to convince Player 1 of his reasoning and Player 1 gets to try again.

6 Then, Player 2 takes a turn and Player 1 checks his work.

7 Players continue to take turns, record moves, and check each other's work until all of one player's game markers are on the 2s.

- If there is no possible move, the player loses the turn.

Game Variation

A Players play cooperatively and work together to help each other finish the track in a certain time period.

 © The Math Learning Center | mathlearningcenter.org

NAME | DATE

Fraction Story Problems

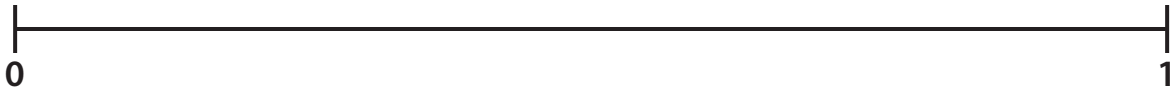

1a Measure the line below and make a mark along the line to show exactly where each of these fractions belongs. Be sure to label each mark with the name of the fraction.

$\frac{1}{6}, \frac{1}{4}, \frac{1}{3}, \frac{1}{2}, \frac{2}{3}, \frac{3}{4}$

b Explain how you figured out where to place each fraction along the line.

2 Yesterday Carson recycled $1\frac{1}{3}$ pounds of paper packaging. He also recycled $\frac{3}{4}$ of a pound of plastic packaging. Combined, how many pounds of packaging did Carson recycle yesterday? Show all your work.

3 Carmen ran $1\frac{3}{8}$ miles yesterday. Her sister Lola ran $2\frac{1}{4}$ miles. How much farther did Lola run than Carmen? Show all your work.

 © The Math Learning Center | mathlearningcenter.org

NAME | DATE

Double Number Line page 1 of 2

1 For each of the following:

- Draw a line from each equation to the matching double number line.
- Fill in the blanks on the last three double number lines.
- Record the answer to each equation.

$\frac{2}{9} + \frac{1}{5} =$ ____

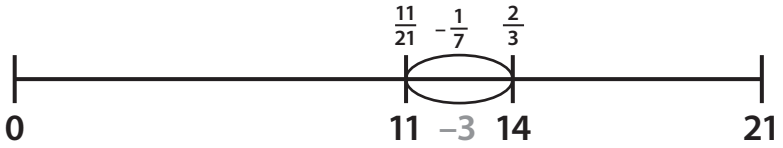

$\frac{3}{8} + \frac{2}{6} =$ ____

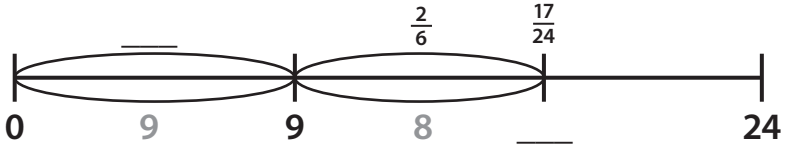

$\frac{2}{3} - \frac{1}{7} =$ ____

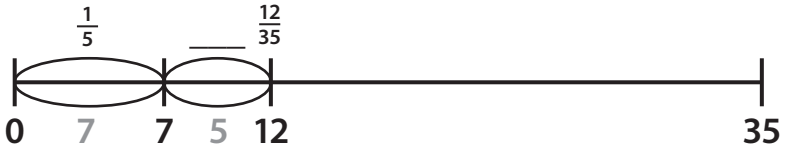

$\frac{1}{5} + \frac{1}{7} =$ ____

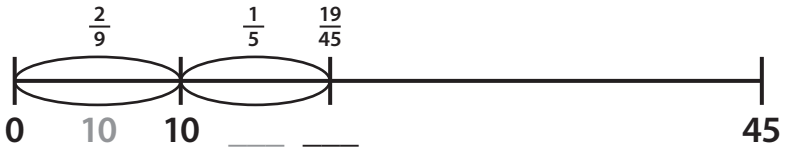

2 Use a double number line to solve these problems.

a On Monday, Mr. Miles walked $\frac{1}{9}$ of the trail to warm up and then he ran $\frac{7}{8}$ of the trail. What fraction of the trail did Mr. Miles cover on Monday?

(continued on next page)

 © The Math Learning Center | mathlearningcenter.org

NAME | DATE

Double Number Line page 2 of 2

b On Tuesday, Mr. Miles walked $\frac{2}{9}$ of the trail to warm up and then he ran $\frac{4}{6}$ of the trail. What fraction of the trail did Mr. Miles cover on Tuesday?

c On Wednesday, Mr. Miles walked and ran $\frac{9}{10}$ of the trail. Then he walked $\frac{1}{8}$ of the trail back and stopped to rest. What fraction of the course was Mr. Miles from the beginning of the trail when he stopped?

d On Thursday, Mr. Miles walked and ran $\frac{19}{20}$ of the trail. Then he walked $\frac{1}{3}$ of the trail back before he stopped to rest. What fraction of the trail was Mr. Miles from the beginning of the trail when he stopped?

 © The Math Learning Center | mathlearningcenter.org

NAME | DATE

Another Double Number Line

1 Solve the following.

a $\frac{1}{4}$ of 24

b $\frac{3}{4}$ of 24

2 Solve the following.

a $\frac{1}{8} \times 56$

b $\frac{3}{8} \times 56$

3

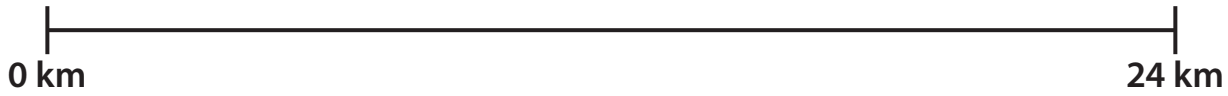

Mark both the fraction and the distance traveled on the number line below.

a $\frac{1}{4}$ of 24 km

b $\frac{3}{4} \times 24$ km

4

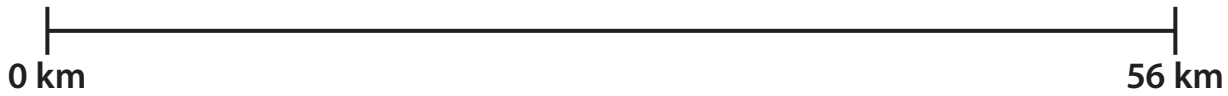

Mark the fraction and the distance traveled on the number line below.

a $\frac{1}{8} \times 56$ km

b $\frac{3}{8}$ of 56 km

5 Becky canoed $\frac{7}{8}$ of the way down a 56 kilometer river. How many kilometers did she canoe?

 © The Math Learning Center | mathlearningcenter.org

NAME | DATE

Add or Subtract Fractions

1 Solve the problems on this page. If your answer is an improper fraction, find its equivalent mixed number.

$$\frac{2}{3} + \frac{2}{3} = \frac{4}{3} = 1\frac{1}{3}$$

$\frac{4}{3}$ is an improper fraction because 4 is greater than 3. $\frac{3}{3}$ is equal to 1, so $\frac{4}{3}$ is equal to $1\frac{1}{3}$.

$1\frac{8}{10} - \frac{4}{10} =$	$\frac{3}{4} - \frac{2}{4} =$	$\frac{6}{10} + \frac{4}{10} =$
$\frac{1}{2} + \frac{3}{4} =$	$\frac{3}{6} - \frac{1}{2} =$	$\frac{2}{4} + 2\frac{2}{10} =$
$\frac{2}{3} - \frac{2}{6} =$	$1\frac{1}{4} + \frac{2}{6} =$	$3\frac{3}{4} + 2\frac{1}{8} =$

2 Find two different ways to show that $\frac{1}{2} + \frac{1}{4}$ is *not* equal to $\frac{2}{6}$. You can use numbers, words, or labeled sketches.

 © The Math Learning Center | mathlearningcenter.org

Work Place Instructions 2C Target Practice

Each pair of players needs:

- 1 spinner overlay
- 2 Target Practice Record Sheets
- pencils

1 Players decide who will be Player 1 and who will be Player 2.

2 Player 1 spins Spinner 1 twice and Spinner 2 twice and records all four numbers spun on the Record Sheet.

3 Player 1 chooses two of the numbers spun to create two unit fractions (fractions with 1 as the numerator) that have a sum as close to 1 as possible, and records the fractions created on the Record Sheet.

4 Player 1 finds the sum of the fractions.

5 Then, Player 1 finds her score by figuring out how far from one whole the sum is. Player 2 checks Player 1's work.

6 Then it is Player 2's turn.

7 After both players have finished Round 1, they compare scores and determine which is the smaller fraction. The player with the smaller score wins the round and circles his score. If the scores are the same, that round is a tie.

8 For rounds 2–5, players spin each spinner only one time to get two new numbers. They record the newly spun numbers and the two unused numbers from the previous round on their Record Sheet.

9 After five rounds, players compare how many rounds each won to determine the winner of the game.

Game Variations

A Players spin for four new numbers in each round.

B Player work together to find the smallest score on one record sheet rather than playing competitively.

C Players do not determine a winner in each round, instead they add the five scores for each round to determine the winner of the game.

 © The Math Learning Center | mathlearningcenter.org

NAME | DATE

Better Buys

1 Michael was working on finding the better buy for granola bars: 8 bars for $10 or 20 bars for $23. Fill in each ratio table to find equivalents.

a

8 bars	16 bars	____ bars	32 bars	40 bars
$10	$ ____	$30	$ ____	$50

20 bars	____ bars
$23	$46

b

20 bars	10 bars	____ bars	1 bar
$23	$ ____	$5.75	$1.15

8 bars	4 bars	1 bar
$10	$5	$1.25

2 Now Michael wants to buy bags of mixed nuts. He can buy 12 bags for 15 dollars or 16 bags for $19.20. Fill in the ratio tables.

a

12 bags	____ bags	3 bags	1 bag
$15	$7.50	$ ____	$ ____

16 bags	8 bags	4 bags	1 bag
$19.20	$ ____	$ ____	$ ____

b Explain how you can use the information in the tables to find the better buy of bags of mixed nuts.

 © The Math Learning Center | mathlearningcenter.org

NAME | DATE

Fraction Estimate & Check

Before you solve each problem, look carefully at the fractions and write what you know about the sum or difference. Then find the exact sum or difference. Show all your work. If your answer is greater than 1, write it as a mixed number, not an improper fraction.

Problem	What You Know Before You Start	Show your work	Exact Sum or Difference
1 $\frac{8}{3} + \frac{9}{12}$	The sum s more than 3.	$\frac{32}{12} + \frac{9}{12} = \frac{41}{12}$ nd $\frac{41}{12} = 3\frac{5}{12}$	$3\frac{5}{12}$
2 $\frac{1}{2} - \frac{5}{12}$			
3 $\frac{3}{10} + \frac{4}{5}$			
4 $\frac{3}{4} - \frac{1}{5}$			
5 $\frac{12}{6} - \frac{8}{12}$			
6 $\frac{12}{8} + \frac{3}{4}$			

 © The Math Learning Center | mathlearningcenter.org

NAME | DATE

Buying Granola page 1 of 2

Granola costs $6 for 5 pounds.

Use the ratio tables to find the prices for different amounts of granola: $\frac{1}{4}$, $\frac{1}{2}$, $\frac{3}{4}$, 1, 2, 3, 8, 13, 15, 28, 31, 50, 60, and 80 pounds. You can find the prices in any order.

ex

Price	$6	$12	$1.20	$13.20			
Pounds	5	10	1	11			

11 pounds cost $13.20.

Price	$6						
Pounds	5						

_____ pounds cost _____.

Price	$6						
Pounds	5						

_____ pounds cost _____.

Price	$6						
Pounds	5						

_____ pounds cost _____.

Price	$6						
Pounds	5						

_____ pounds cost _____.

Price	$6						
Pounds	5						

_____ pounds cost _____.

(continued on next page)

 © The Math Learning Center | mathlearningcenter.org

NAME | DATE

Buying Granola page 2 of 2

Price	$6						
Pounds	5						

_____ pounds cost _____.

Price	$6						
Pounds	5						

_____ pounds cost _____.

Price	$6						
Pounds	5						

_____ pounds cost _____.

Price	$6						
Pounds	5						

_____ pounds cost _____.

Price	$6						
Pounds	5						

_____ pounds cost _____.

Price	$6						
Pounds	5						

_____ pounds cost _____.

Price	$6						
Pounds	5						

_____ pounds cost _____.

 © The Math Learning Center | mathlearningcenter.org

NAME | DATE

Buying Apples

1 Color in the geoboards to show the fractions below. Each geoboard represents 1 whole.

a $\frac{1}{2}$

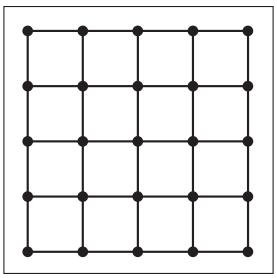

b $\frac{1}{4}$

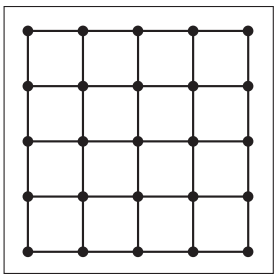

c $\frac{3}{4}$

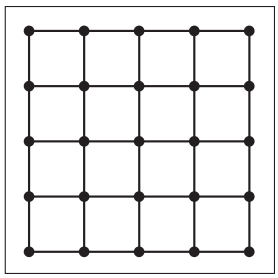

d $\frac{1}{8}$

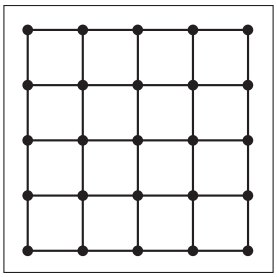

e $\frac{2}{8}$

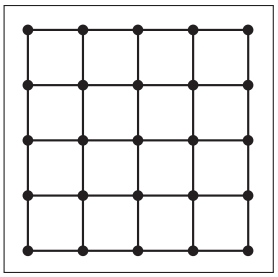

f $\frac{5}{8}$

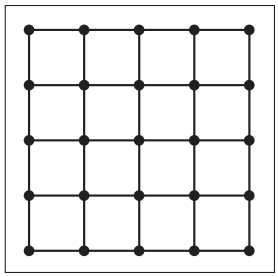

Add the following fractions. If the sum is greater than 1, write the answer as both an improper fraction and a mixed number.

2 Find equivalent fractions and then add or subtract.

ex $\frac{1}{2} + \frac{5}{8} = \frac{4}{8} + \frac{5}{8} = \frac{9}{8} = 1\frac{1}{8}$

a $1\frac{1}{2} + \frac{3}{8}$ = _____ + _____ = _____ = _____

b $2\frac{1}{4} + \frac{2}{8}$ = _____ + _____ = _____ = _____

c $\frac{3}{4} - \frac{2}{8}$ = _____ − _____ = _____

3 Five pounds of apples cost $8. Use the ratio table to find the cost for 9 pounds and 11 pounds. You do not need to use all of the table cells.

Price	$8						
Pounds	5						

a Cost of 9 pounds of apples: _____

b Cost of 11 pounds of apples: _____

 © The Math Learning Center | mathlearningcenter.org

NAME | DATE

Rewrite & Calculate page 1 of 2

1 Complete the tables to show equivalent fractions of an hour. Use the clocks to show each equivalent fraction.

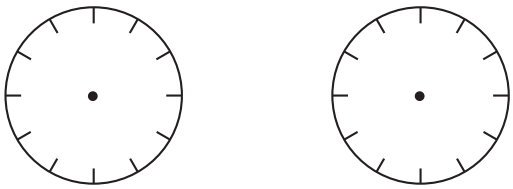

a Equivalent Fractions for $\frac{1}{6}$

numerator	1	
denominator	6	

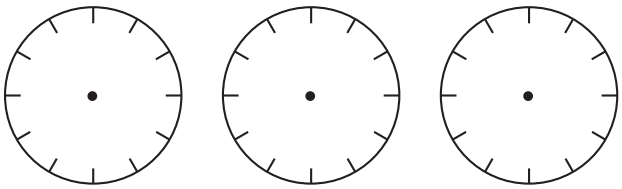

b Equivalent Fractions for $\frac{1}{3}$

numerator	1		
denominator	3		

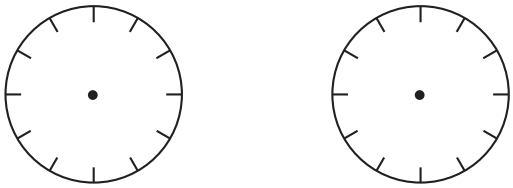

c Equivalent Fractions for $\frac{3}{4}$

numerator	3	
denominator	4	

2 Use the tables of equivalent fractions above to help you solve these problems.

a Dylan spent $\frac{1}{6}$ of an hour sweeping the floor and $\frac{1}{3}$ of an hour picking weeds to help his parents. What fraction of an hour did Dylan spend helping his parents?

(continued on next page)

 © The Math Learning Center | mathlearningcenter.org

NAME | DATE

Rewrite & Calculate page 2 of 2

b Lisa spent $\frac{3}{4}$ of an hour reading her book and $\frac{1}{3}$ of an hour drawing. What fraction of an hour did Lisa spend reading and drawing?

c Rory spent $1\frac{1}{6}$ of an hour swimming and then $\frac{3}{4}$ of an hour playing basketball. What fraction of an hour did Rory spend swimming and playing basketball?

d Lisa spent $\frac{3}{4}$ of an hour doing chores on Friday, and her sister Eva spent $\frac{1}{3}$ of an hour doing chores. How much more time (as a fraction of an hour) did Lisa spend on chores than Eva?

3 Rewrite each problem using equivalent fractions with a common denominator. Then find the sum.

ex $\frac{1}{3} + \frac{1}{6}$

$\frac{2}{6} + \frac{1}{6} = \frac{3}{6}$

a $\frac{1}{3} + \frac{1}{2}$

b $\frac{3}{4} + \frac{1}{6}$

 © The Math Learning Center | mathlearningcenter.org

NAME | DATE

More Equivalent Fractions

1 Fill in the tables to show equivalent fractions. You can use the clocks to help if you want to.

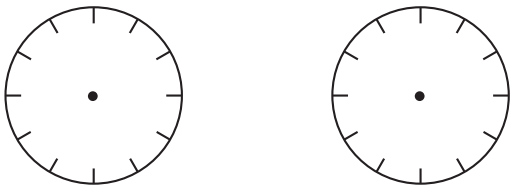

a Equivalent Fractions for $\frac{5}{6}$

numerator	5	
denominator	6	

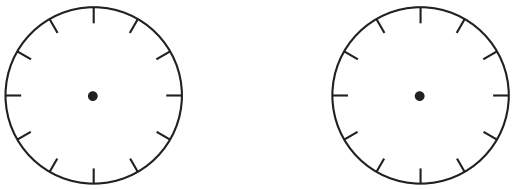

b Equivalent Fractions for $\frac{3}{4}$

numerator	3	
denominator	4	

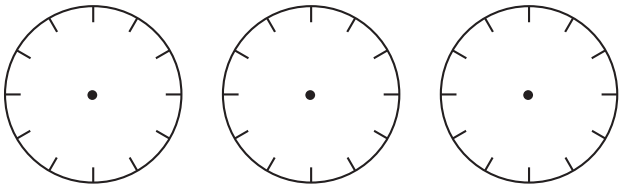

c Equivalent Fractions for $\frac{1}{3}$

numerator	1		
denominator	3		

2 Rewrite each problem using equivalent fractions with a common denominator. Then find the sum.

ex $\frac{1}{3} + \frac{1}{6}$

$\frac{2}{6} + \frac{1}{6} = \frac{3}{6}$

a $\frac{1}{3} + \frac{1}{4}$

b $\frac{3}{4} + \frac{5}{6}$

 © The Math Learning Center | mathlearningcenter.org

NAME | DATE

Fraction Story Problems

1 Zack and Noah jogged $\frac{2}{5}$ of a mile and walked another $\frac{1}{4}$ of a mile. How far did they go in all?

2 Mrs. Brown bought a dozen eggs at the store, but when she got home she discovered that $\frac{1}{3}$ of the eggs were broken so she threw them away. She used $\frac{1}{6}$ of the dozen in a recipe. How many eggs were left? What fraction of the dozen was left?

3 Erin had $3\frac{1}{9}$ boxes of granola bars. She gave $1\frac{3}{4}$ of the boxes of granola bars to her friends. How much did Erin have left for herself?

4 Jada had $1\frac{1}{2}$ pieces of red licorice. Her cousin gave her $2\frac{1}{4}$ more pieces of red licorice. Then Jada gave $1\frac{1}{8}$ of the pieces to her dad. How many pieces did Jada have left?

5 Last Saturday, Michael spent $\frac{2}{6}$ of an hour cleaning the hamster cage, $\frac{3}{12}$ of an hour walking the dog around the block, and $\frac{5}{60}$ of an hour feeding the bird. What part of an hour did Michael spend taking care of his pets?

6 Leah was planning to spend $2\frac{1}{3}$ hours with a friend on Saturday, but her mom said she had to finish her chores first. If it took her $\frac{3}{4}$ of an hour to do her chores, how much time did Leah have left to spend with her friend?

7 Josie walked $\frac{3}{10}$ of a mile to the park. Then she walked $\frac{2}{5}$ of a mile to Angie's house. Then she walked $\frac{1}{20}$ of a mile home. How far did Josie walk in all?

8 The class was celebrating reading week with cupcakes. The red and blue table groups ate $\frac{2}{5}$ of the cupcakes, and the green and purple table groups ate $\frac{3}{7}$ of the cupcakes. What fraction of the cupcakes was left? How many cupcakes might there have been?

9 **CHALLENGE** Pablo found part of a carton of eggs in the refrigerator. He used $\frac{1}{3}$ of a dozen for baking a cake and $\frac{1}{6}$ of a dozen to make brownies. Then he had 2 eggs left over. How many eggs were in the carton when Pablo started?

10 **CHALLENGE** Morgan had $\frac{1}{2}$ a box of candy left after the movie. She ate $\frac{1}{2}$ of that on the way home and still had 8 pieces left to give to her little brother. How many pieces of candy were in the box when Morgan bought it?

 © The Math Learning Center | mathlearningcenter.org

NAME | DATE

Ratio Tables to the Rescue!

1 Use the ratio table to multiply 22 × 45.

1	2	20	22
45			

2 Use the ratio tables to find equivalent fractions so that you can add $\frac{2}{5} + \frac{1}{8}$.

part	2	
whole	5	40

part	1	
whole	8	40

$\frac{2}{5} + \frac{1}{8}$ = _____ + _____ = _____

3 Use a ratio table to simplify a fraction. You might not need all of the columns.

ex Use the ratio table to simplify $\frac{35}{100}$.

÷ 5

35	7	
100	20	

÷ 5

a Use the ratio table to simplify $\frac{6}{24}$.

6		
24		

4 Use the ratio tables to find the better buy. You might not need all of the columns.

price in dollars	$30				
number of cans	24				

price in dollars	$36				
number of cans	30				

Which is the better buy? Explain.

5 Regina used a ratio table incorrectly to add $\frac{1}{6} + \frac{1}{3}$. Explain her error.

1	1	2
6	3	9

So $\frac{1}{6} + \frac{1}{3} = \frac{2}{9}$.

 © The Math Learning Center | mathlearningcenter.org

NAME | DATE

Adding Fractions & Mixed Numbers

1 Rewrite each pair of fractions so they have the same denominator. Then find their sum. Simplify the sum if you can.

ex $\frac{5}{8} + \frac{7}{12} =$

$\frac{15}{24} + \frac{14}{24} = \frac{29}{24}$ and $\frac{29}{24} = 1\frac{5}{24}$

ex $\frac{2}{6} + \frac{8}{12} =$

$\frac{1}{3} + \frac{2}{3} = \frac{3}{3}$ and $\frac{3}{3} = 1$

a $\frac{3}{4} + \frac{2}{8} =$

b $\frac{6}{8} + \frac{9}{12} =$

c $3\frac{6}{12} + 4\frac{1}{2} =$

d $1\frac{5}{8} + 2\frac{3}{4} =$

2 Randy solved the following problem: $\frac{7}{8} + \frac{9}{15}$. He said, "I can add 7 and 9 to get 16 and add 8 and 15 to get 23. The answer is $\frac{16}{23}$." Is Randy correct? Explain your answer.

3 Bobby used a ratio table to find an equivalent fraction to add $\frac{4}{6} + \frac{3}{5}$. He thought he would simplify $\frac{4}{6}$ first, and wrote down $\frac{8}{3}$. Kelly said she didn't think $\frac{4}{6}$ was equivalent to $\frac{8}{3}$. Who is correct? Explain your answer.

 © The Math Learning Center | mathlearningcenter.org

NAME | DATE

Fraction Addition & Subtraction Review

1 Find the sum or the difference for each pair of fractions.

a $\frac{5}{6} - \frac{2}{5} =$

b $\frac{1}{3} + \frac{6}{7} =$

2 Annie ran $\frac{5}{8}$ of a mile. Lexi ran $\frac{7}{10}$ of a mile. Who ran farther and by exactly how much? Show all your work.

3 Juan and his mother hiked $\frac{3}{8}$ of a mile this morning and $\frac{4}{5}$ of a mile this afternoon. How far did they hike today? Show all your work.

 © The Math Learning Center | mathlearningcenter.org

NAME | DATE

More Fraction Problems

1 Fill in the missing fraction or mixed number in each equation.

ex $1\frac{5}{6} + \underline{\frac{1}{6}} = 2$

a $1 = \frac{6}{10} + \_\_\_\_\_$

b $2 = 1\frac{4}{12} + \_\_\_\_\_$

c $3 = \_\_\_\_\_ + 1\frac{7}{8}$

d $2 = \frac{10}{12} + \_\_\_\_\_$

e $2\frac{6}{8} + \_\_\_\_\_ = 4$

2

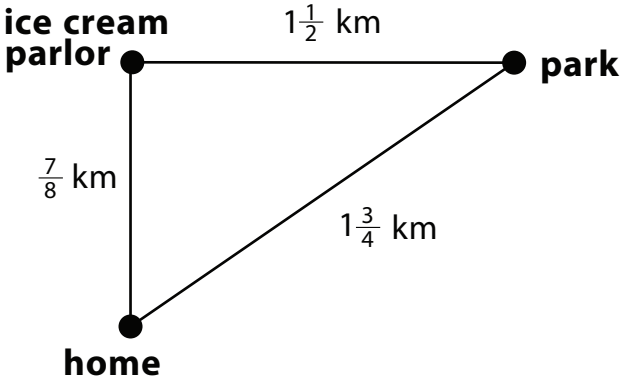

Calvin and his family were going on a walk. They wanted to walk to the park, then go to the ice cream parlor, and finally walk home. The map below shows their path and the distances between each stop. How many kilometers will they walk in all? Show all your work.

3 Add or subtract to solve each equation. Show all your work.

a $3\frac{7}{8} + 2\frac{9}{10} =$

b $\frac{7}{16} + \frac{3}{4} =$

c $1\frac{4}{5} - \frac{6}{7} =$

 © The Math Learning Center | mathlearningcenter.org

NAME | DATE

Fraction Equivalents page 1 of 2

1 For each of the following pairs of fractions, draw in lines so they have the same number of pieces. Then write the equivalent fraction name beside both and write an equation under each to match the sketch.

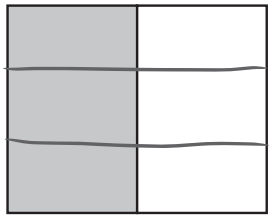

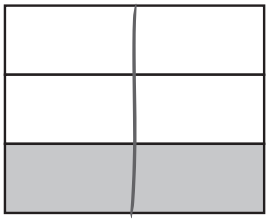

ex

$\frac{1}{2}$

$\frac{3}{6}$

$\frac{1}{3}$

$\frac{2}{6}$

$\frac{1 \times 3}{2 \times 3} = \frac{3}{6}$

$\frac{1 \times 2}{3 \times 2} = \frac{2}{6}$

a

$\frac{1}{6}$

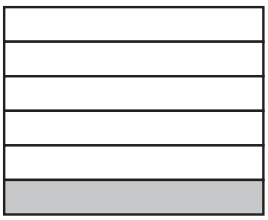

$\frac{1}{2}$

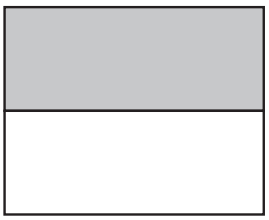

b

$\frac{3}{4}$

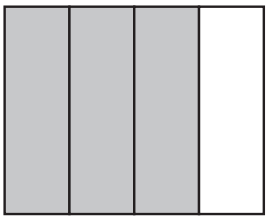

$\frac{2}{5}$

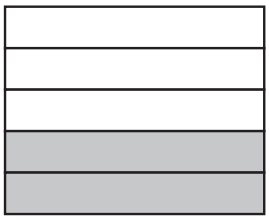

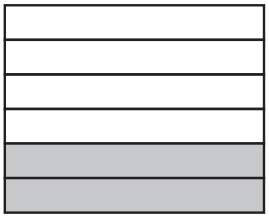

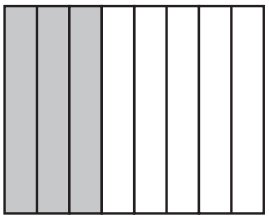

c

$\frac{2}{6}$

$\frac{3}{8}$

(continued on next page)

 © The Math Learning Center | mathlearningcenter.org

NAME | DATE

Fraction Equivalents page 2 of 2

2

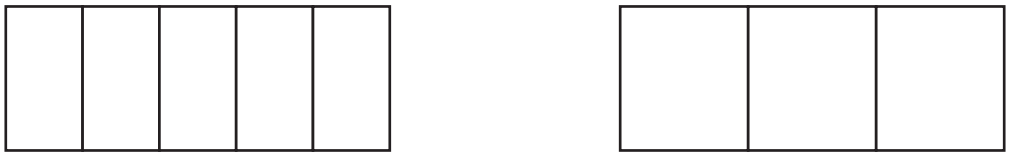

Teri and Jon each got a granola bar from their dad. Teri ate $\frac{3}{5}$ of hers. Jon ate $\frac{2}{3}$ of his. Who ate more? Exactly how much more? Use the rectangles below to help solve the problem. Show all of your work.

_____ ate exactly _____ more than _____

3

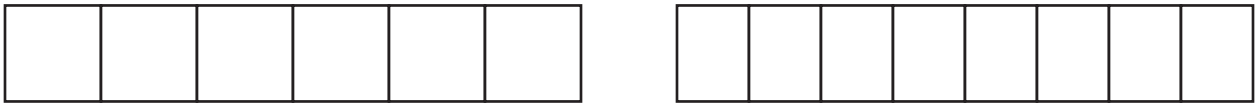

Ryan rode his bike $\frac{5}{6}$ of a mile. James rode his bike $\frac{7}{8}$ of a mile. Who rode farther? Exactly how much farther? Use the rectangles below to help solve the problem. Show all of your work.

_____ rode exactly _____ more of a mile than _____

4 Find the least common multiple (LCM) of each pair of numbers.

ex 6 and 8 **a** 3 and 5 **b** 4 and 5

6, 12, 18, 24
8, 16, 24
24 s the LCM of 6 nd 8

5 Circle the fraction you think is greater in each pair. Then find out for sure by rewriting the fractions so they have common denominators. (Hint: Use the information from problem 4 to help.) Finally, use the < or > sign to compare the two fractions.

ex $\frac{3}{8} > \frac{2}{6}$ **a** $\frac{2}{3}$ $\frac{4}{5}$ **b** $\frac{1}{4}$ $\frac{2}{5}$

$\frac{3 \times 3}{8 \times 3} = \frac{9}{24}$

$\frac{2 \times 4}{6 \times 4} = \frac{8}{24}$

 © The Math Learning Center | mathlearningcenter.org

NAME | DATE

Which Is Bigger?

1 Compare the fractions using the comparison symbols <, >, and =. Show your work to prove how you know which fraction is greater.

a $\frac{1}{3}$ _____ $\frac{2}{5}$

b $\frac{3}{8}$ _____ $\frac{1}{3}$

c $\frac{3}{5}$ _____ $\frac{5}{9}$

d $\frac{5}{12}$ _____ $\frac{2}{5}$

2 Jeff and Eric were painting 2 walls in Jeff's bedroom. The walls were exactly the same size. Jeff painted $\frac{2}{3}$ of the first wall. Eric painted $\frac{4}{7}$ of the other wall. Who painted more? How much more? Use numbers, labeled sketches, or words to solve the problem.

 © The Math Learning Center | mathlearningcenter.org

NAME | DATE

Using the Greatest Common Factor to Simplify Fractions page 1 of 2

1 Simplify each of the fractions. Then fill in the rest of the table.

Fraction	Factors of the Numerator *(Top Number)*	Factors of the Denominator *(Bottom Number)*	Greatest Common Factor	Divide to get the Simplest Form	Picture and Equation
ex $\frac{4}{12}$	1, 2, 4	1, 2, 3, 4, 6, 12	4	$\frac{4 \div 4}{12 \div 4} = \frac{1}{3}$	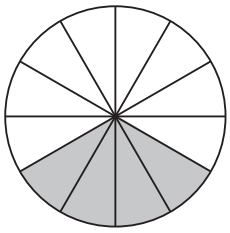 $\frac{4}{12} = \frac{1}{3}$
a $\frac{8}{12}$				$\frac{8 \div \_\_}{12 \div \_\_} = \frac{\_\_}{\_\_}$	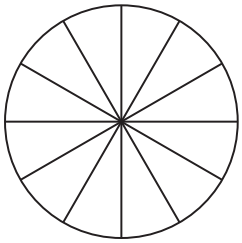 $\frac{8}{12} = \frac{\_\_}{\_\_}$
b $\frac{4}{6}$				$\frac{4 \div \_\_}{6 \div \_\_} = \frac{\_\_}{\_\_}$	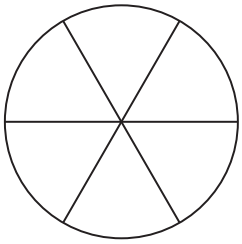 $\frac{4}{6} = \frac{\_\_}{\_\_}$

2 Find the greatest common factor of each pair of numbers below.

ex	6 and 16	**a**	6 and 21
	Factors of 6: 1, 2, 3, 6,		**Factors of 6:**
	Factors of 16: 1, 2, 4, 8, 16		**Factors of 21:**
	Greatest Common Factor: 2		**Greatest Common Factor:**
b	8 and 24	**c**	18 and 24
	Factors of 8:		**Factors of 18:**
	Factors of 24:		**Factors of 24:**
	Greatest Common Factor:		**Greatest Common Factor:**

 © The Math Learning Center | mathlearningcenter.org

NAME | DATE

Using the Greatest Common Factor to Simplify Fractions page 2 of 2

3 Use your answers from problem 2 to simplify these fractions.

ex $\frac{6}{16}$ $\frac{6 \div 2}{16 \div 2} = \frac{3}{8}$ $\frac{6}{16} = \frac{3}{8}$

a $\frac{6}{21}$

b $\frac{8}{24}$

c $\frac{18}{24}$

4 A fraction is in its simplest form when its numerator and denominator have no common factor other than 1. Look at the fractions below.

- Circle the fractions that can be simplified.
- Put a line under the fractions that are already in simplest form.

$\frac{3}{6}$ $\frac{5}{8}$ $\frac{4}{10}$ $\frac{12}{15}$ $\frac{2}{7}$ $\frac{8}{14}$ $\frac{3}{13}$

For each problem, show all your work using numbers, words, or labeled sketches. Convert an improper fraction to a mixed number if needed and be sure to write your answer in simplest form.

5 Carlos and Jade are eating mini pizzas for lunch. Jade eats $\frac{3}{4}$ of her mini pizza. Carlos eats $\frac{8}{12}$ of his mini pizza. How much pizza do they eat together?

6 Adam and Sophie are also eating mini pizzas for lunch. Adam ate $\frac{5}{8}$ of his pizza. Sophie ate $\frac{2}{3}$ of her pizza.

a Who ate more?

b How much more?

 © The Math Learning Center | mathlearningcenter.org

NAME | DATE

Simplifying Fractions

1 List the factors of each number below.

a 12: _____

b 15: _____

c 18: _____

2 Find the simplest form of each fraction below. The factors from item 1 might help.

a $\frac{12}{15} =$

b $\frac{4}{18} =$

c $\frac{15}{18} =$

d $\frac{18}{12} =$

3 Find the simplest form of each fraction. Show your work.

a $\frac{21}{28} =$

b $\frac{36}{45} =$

c $\frac{27}{18} =$

4 Suzie says that $\frac{7}{35}$ is a fraction in simplest form. Do you agree or disagree? Explain.

5 Alex says that all unit fractions are in simplest form. Do you agree or disagree? Explain. (A unit fraction has 1 as its numerator, like $\frac{1}{3}$ or $\frac{1}{12}$.)

6 Find $\frac{12}{15} + \frac{2}{3}$. Show your work.

 © The Math Learning Center | mathlearningcenter.org

NAME | DATE

Problem Solving with the LCM & GCF page 1 of 2

Show your work as you solve each problem. Make sure your answer is in simplest form.

1 Julia bought $\frac{3}{5}$ of a yard of red ribbon and $\frac{10}{15}$ of a yard of purple ribbon.

a Which piece of ribbon was longer?

b Exactly what fraction of a yard longer was it?

2 Anthony goes running three times a week. This week, he ran $\frac{3}{5}$ of a mile on Monday, $\frac{2}{3}$ of a mile on Wednesday, and $\frac{3}{4}$ of a mile on Friday. How far did Anthony run this week?

3 On Monday, Leah spent $\frac{5}{6}$ of an hour working on her homework, on Tuesday, she spent $\frac{3}{4}$ of an hour on her homework, and on Wednesday she finished her homework in $\frac{5}{8}$ of an hour.

a On which day did Leah spent the least amount of time on her homework? Prove it.

b How much time did Leah spend doing homework on Monday, Tuesday, and Wednesday in all?

 © The Math Learning Center | mathlearningcenter.org

NAME | DATE

Problem Solving with the LCM & GCF page 2 of 2

4 On Monday, Kevin spent $\frac{4}{5}$ of an hour working on his homework, on Tuesday he spent $\frac{2}{3}$ of an hour on his homework, and on Wednesday he finished his homework in $\frac{7}{10}$ of an hour. How long did Kevin spend doing homework on Monday, Tuesday, and Wednesday in all?

5 **CHALLENGE** Who spent more time doing homework over Monday, Tuesday, and Wednesday, Leah or Kevin? How much more? How much time did the two of them combined spend doing homework? Express your answers as fractions or mixed numbers, and in hours and minutes as well.

 © The Math Learning Center | mathlearningcenter.org

NAME | DATE

Evan's Turtle

Show your work as you solve each problem. Be sure your answer is in simplest form.

1 One side of the aquarium's base is $\frac{3}{4}$ of a yard long. The other side is $\frac{5}{7}$ of a yard long. What is the perimeter of the base of the aquarium?

2 Evan found two sticks for his turtle's aquarium. One stick was $\frac{3}{4}$ of a foot long and the other was $\frac{10}{12}$ of a foot long. Which stick was longer? What fraction of a foot longer?

3 On Friday, Evan's turtle swam for $\frac{4}{10}$ of an hour. Then, he slept for $\frac{3}{8}$ of an hour.

a Did Evan's turtle swim or sleep longer? How much longer?

b How long did Evan's turtle swim and sleep?

 © The Math Learning Center | mathlearningcenter.org

NAME | DATE

Fraction Problems

1 Solve the following.

a $\frac{2}{5}$ of 60 =

b $\frac{2}{3}$ of 60 =

c $\frac{3}{4}$ of 60 =

2 Find the sum.

a $\frac{3}{4} + \frac{2}{3} =$

b $\frac{5}{6} + \frac{7}{9} =$

c $\frac{2}{7} + \frac{1}{4} =$

3 Find the difference.

a $\frac{1}{2} - \frac{2}{6} =$

b $\frac{5}{9} - \frac{1}{7} =$

c $\frac{8}{14} - \frac{2}{5} =$

4 Randy jogged in a park by his neighborhood every day after work. On Monday, he jogged $3\frac{2}{9}$ miles, and on Tuesday he jogged $3\frac{3}{8}$ miles.

a On which day did Randy jog farther? _____

b How much farther? Show your work.

c How far did Randy jog on the days combined? Show your work.

5 Carrie bought 3 watermelons for a school picnic. She used $\frac{7}{8}$ of a watermelon for one class and $1\frac{1}{5}$ watermelons for another class. How much watermelon does Carrie have left for the last class? Show your work.

 © The Math Learning Center | mathlearningcenter.org

Work Place Instructions 3A Beat the Calculator: Fractions

Each pair of players needs:

- 1 set of Beat the Calculator: Fractions Cards
- 2 pencils
- scratch paper
- 1 calculator

1 Shuffle the cards, lay them face down, and decide who will use the calculator first.

2 The player with the calculator turns over a card so both players can see it.

3 The player with the calculator enters the problem shown on the card.

- Fractions are entered as division expressions.
- Mixed numbers must be entered with a + between the whole number and the fraction part of the expression.

(Example: $2\frac{1}{2} - \frac{3}{4}$ will be entered as $2 + 1 \div 2 - 3 \div 4$.)

4 At the same time, the other player uses the most efficient strategy she can think of for the numbers in the expression. (It's OK to work mentally or use a piece of scratch paper to do the figuring.)

5 The player who gets the correct answer first keeps the card.

6 Players compare answers and share strategies for evaluating the expression.

The calculator will give a decimal answer. To see if that decimal is equivalent to the fraction answer, clear the calculator and enter the fraction as a division problem. The calculator will show the decimal equivalent to that fraction.

7 Players switch roles and draw another card to solve.

8 The player with the most cards at the end wins.

Game Variations

A Players make up their own problems and write them on cards, mix the cards up, and then choose from those problems.

B Instead of racing the calculator, players race each other.

C Players play cooperatively by drawing a card and discussing their preferred mental strategy.

D Players spread the cards face down on the table. Each player chooses a different card at the same time and then players race to see who gets the correct answer first.

 © The Math Learning Center | mathlearningcenter.org

NAME | DATE

Fraction & Decimal Equivalents

1 Match each fraction on the left with its decimal equivalent on the right. (Hint: Think about money. Remember that a penny is $\frac{1}{100}$ of a dollar and a dime is $\frac{1}{10}$ of a dollar.)

Fractions
$\frac{4}{10}$
$\frac{33}{100}$
$\frac{1}{2}$
$\frac{9}{10}$
$\frac{1}{4}$
$\frac{65}{100}$
$\frac{1}{1}$
$\frac{12}{100}$
$\frac{3}{4}$
$\frac{4}{100}$

Decimals
0.04
0.25
1.00
0.75
0.5
0.12
0.4
0.9
0.65
0.33

2 Susan said, "I multiplied 100 by 47, and then I removed one group of 47." Write an expression to represent how Susan solved 99 × 47. Then evaluate the expression.

3 Match each expression with the correct rectangular prism below. The numbers in parentheses represent the dimensions of the prism's base.

a (4 × 6) × 5

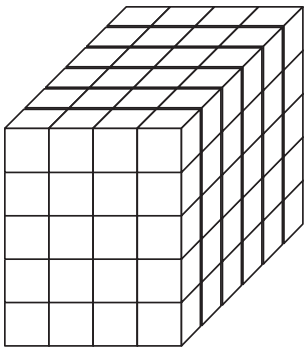

b (4 × 5) × 6

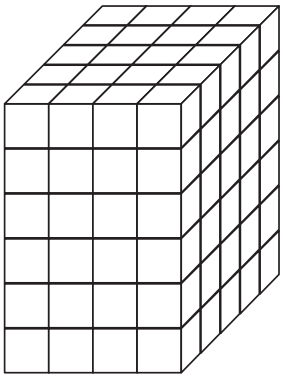

c (6 × 5) × 4

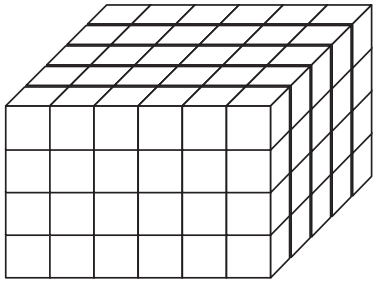

 © The Math Learning Center | mathlearningcenter.org

NAME | DATE

Place Value Patterns

Predict the product and record your prediction. Then enter the problem in a calculator and write the results.

Problem	Prediction	Calculator Result
184 × 10		
1.84 × 10		
1.84 ÷ 10		
15.9 × 10		
6.38 ÷ 10		
0.86 × 10		
0.2 ÷ 10		
398.3 × 10		
282.5 ÷ 10		
87.34 ÷ 10		
9.61 × 10		
9.61 × 100		
87.34 ÷ 100		

1 Take a moment to study the chart above. What patterns or interesting results do you notice? Record your observations.

2 Circle the correct word in each sentence below.

a When a number is multiplied by 10, the result is (larger, smaller) than the number.

b When a number is divided by 10, the result is (larger, smaller) than the number.

 © The Math Learning Center | mathlearningcenter.org

NAME | DATE

Adding & Subtracting Decimals

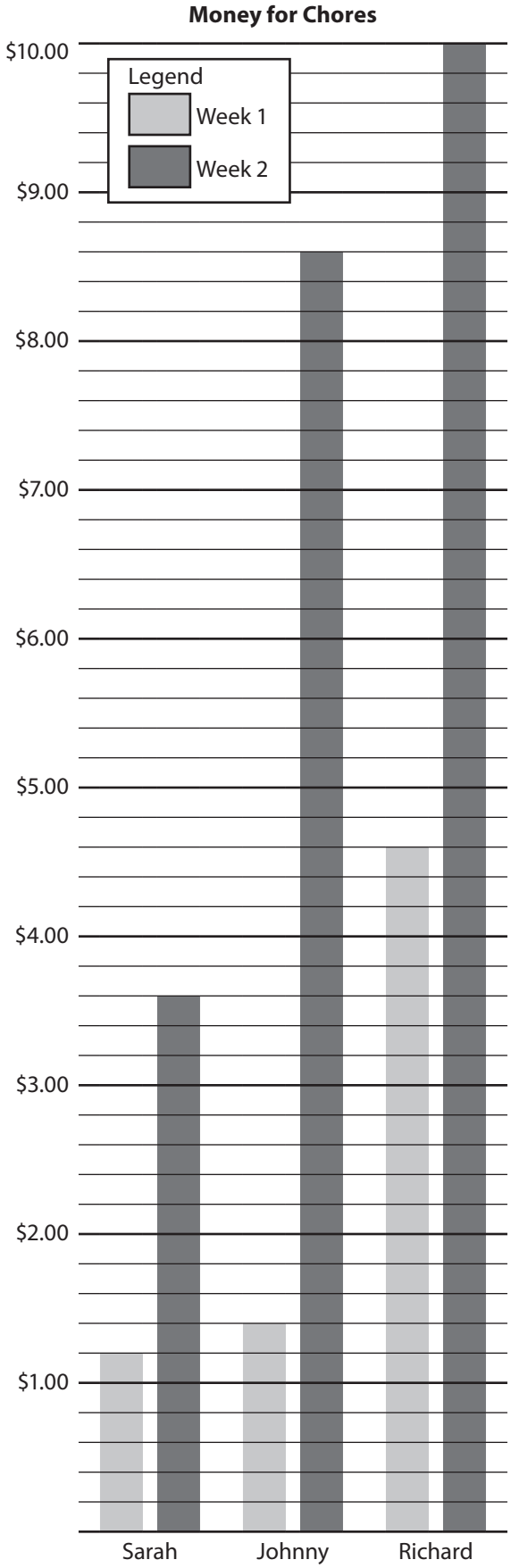

The Ramirez kids earn money each week for the chores they complete around the house. They made a bar graph showing how much they each earned in the first two weeks of the year. Use the graph to answer the questions below. Show all your work.

1 Look at the information for Sarah's earnings.

a How much did Sarah earn in Week 1?

b How much did Sarah earn in Week 2?

c How much more did Sarah earn in Week 2 than in Week 1?

2 How much more did Johnny earn in Week 2 than in Week 1?

3 How much more did Richard earn in Week 2 than in Week 1?

4 How much more did Mr. and Mrs. Ramirez pay their children in Week 2 than in Week 1?

© The Math Learning Center | mathlearningcenter.org

NAME | DATE

What's the Share?

Write and solve an equation to represent each of the problems below.

1 Ten friends went out for a special dinner. If each person paid $24, what was the total cost of the dinner?

2 After dinner, the friends went out for ice cream. If each of the 10 friends paid $2.40, what was the total cost of the ice cream?

3 Another group of 10 friends bought tickets to a concert, but it was canceled before they could attend. If each of the 10 friends received a refund of $26 for the cost of the tickets, what was the total refund amount?

4 The group also received a refund for parking. If each of the ten friends received a $2.60 refund for parking, what was the total parking refund?

5 Jenny had a box with the dimensions $(5 \times 7) \times 2$ and it was filled with baseballs. Each ball took up a $1 \times 1 \times 1$ space. How many baseballs were in Jenny's box?

6 Richard also had a box full of baseballs. The dimensions of his box were $4 \times (4 \times 5)$. Each ball took up a $1 \times 1 \times 1$ space. How many baseballs were in Richard's box?

 © The Math Learning Center | mathlearningcenter.org

NAME | DATE

Decimal Color & Order page 1 of 2

1 In each box below, color in the grids to show the number. Then write the number the way you'd read it over the phone to someone. The first one is done for you.

ex 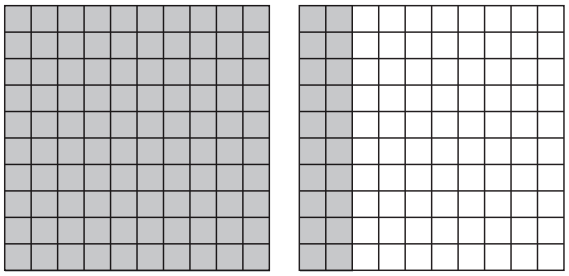 1.2 one and two tenths	**a** 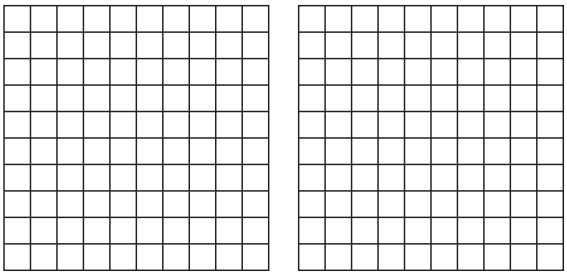 1.02
b 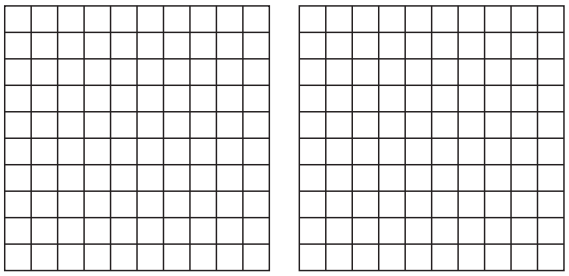 1.12	**c** 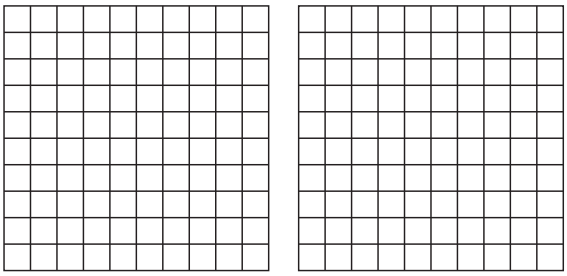 0.12
d 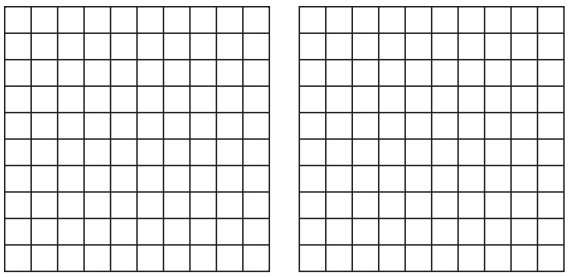 0.21	**e** 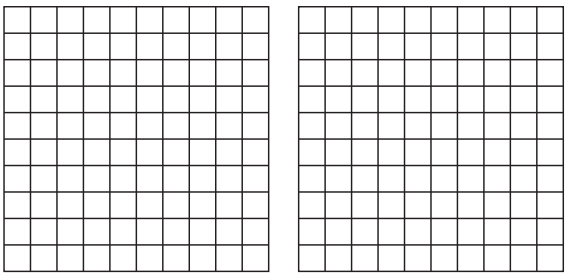 2

2 List the numbers from the boxes above, including the example, on these lines. Write them in order from least to greatest.

_____ < _____ < _____ < _____ < _____ < _____

(continued on next page)

 © The Math Learning Center | mathlearningcenter.org

NAME | DATE

Decimal Color & Order page 2 of 2

3 Jana says that 0.16 is greater than 0.4 because 16 is greater than 4. Do you agree with her? Use numbers, words, or labeled sketches to explain your answer.

4 **CHALLENGE** Use the digits 2, 4, and 6 to create six different decimal numbers and write them in the boxes below. When you're finished, write the numbers in order from least to greatest.

	.		
	.		
	.		
	.		
	.		
	.		

_____ < _____ < _____ < _____ < _____ < _____

 © The Math Learning Center | mathlearningcenter.org

NAME | DATE

More Decimal Color & Order

1 In each box below, color in the grids to show the number. Then write the number the way you'd read it over the phone to someone. The first one is done for you.

ex

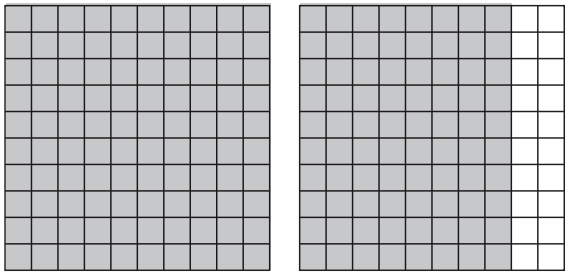

1.8 one and ight tenths

a

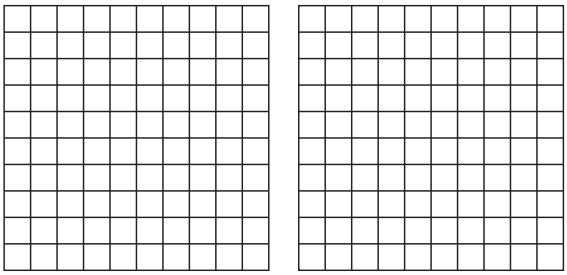

1.08

b

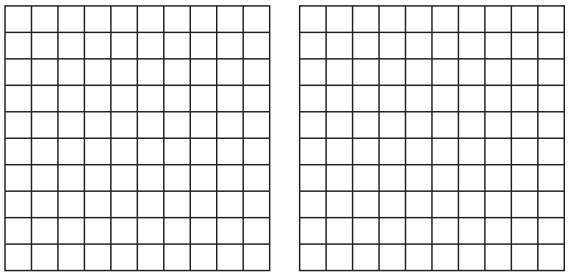

1.81

c

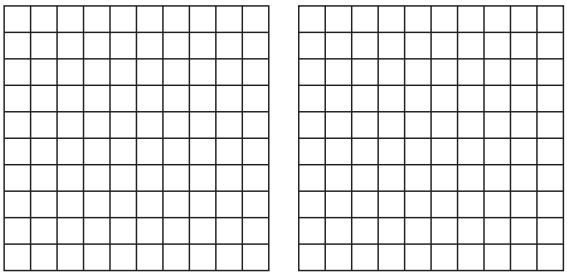

0.18

d

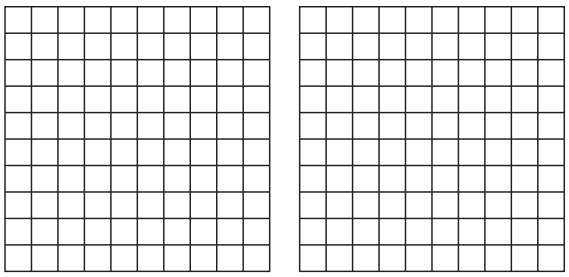

0.81

e

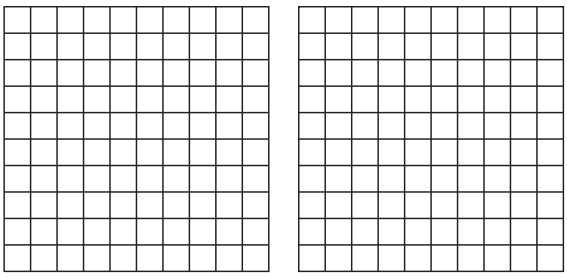

1.18

2 List the numbers from the boxes above, including the example, on these lines. Write them in order from least to greatest.

_____ < _____ < _____ < _____ < _____ < _____

 © The Math Learning Center | mathlearningcenter.org

NAME | **DATE**

Decimal Grid page 1 of 2

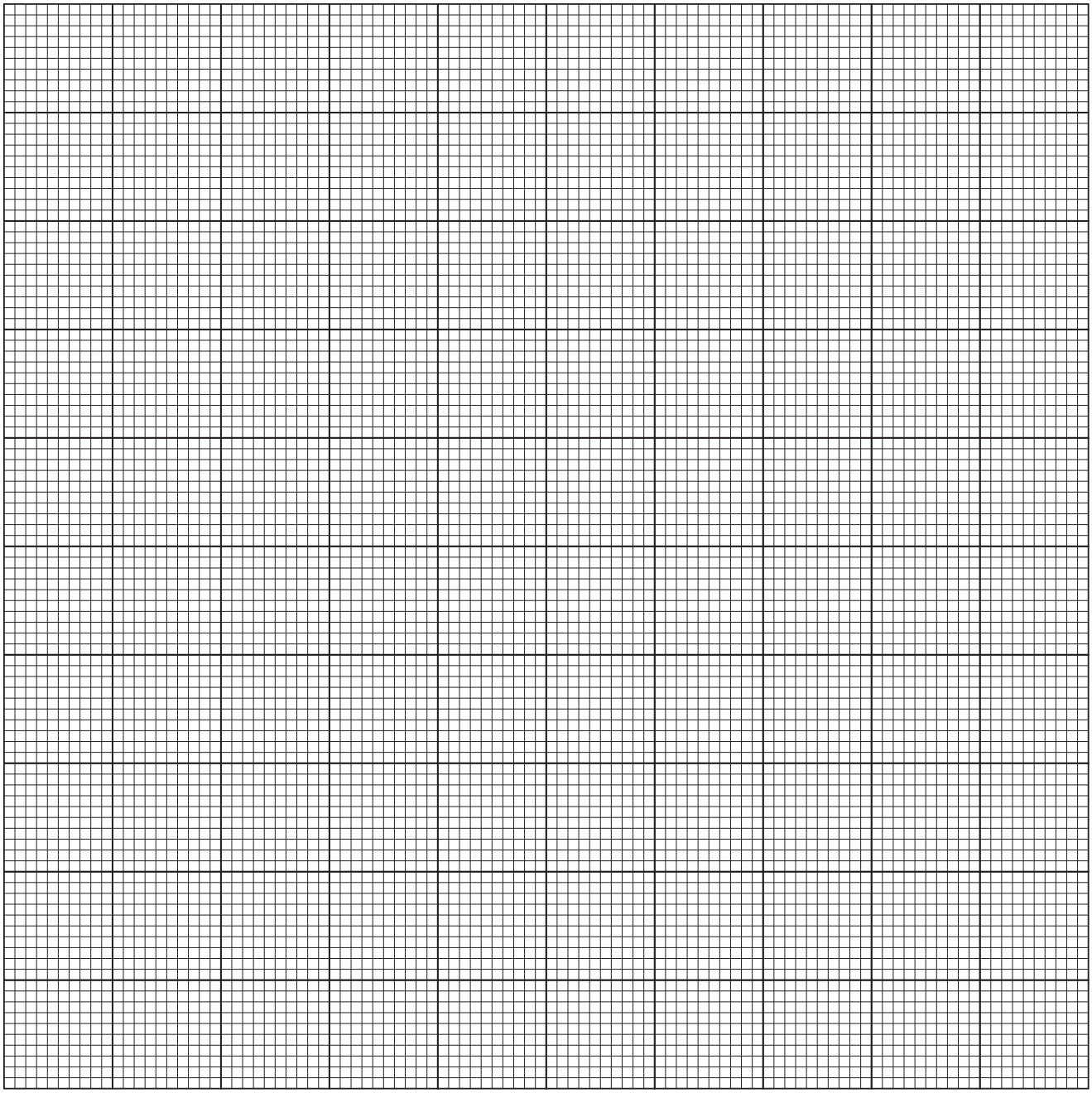

(continued on next page)

 © The Math Learning Center | mathlearningcenter.org

NAME | **DATE**

Decimal Grid page 2 of 2

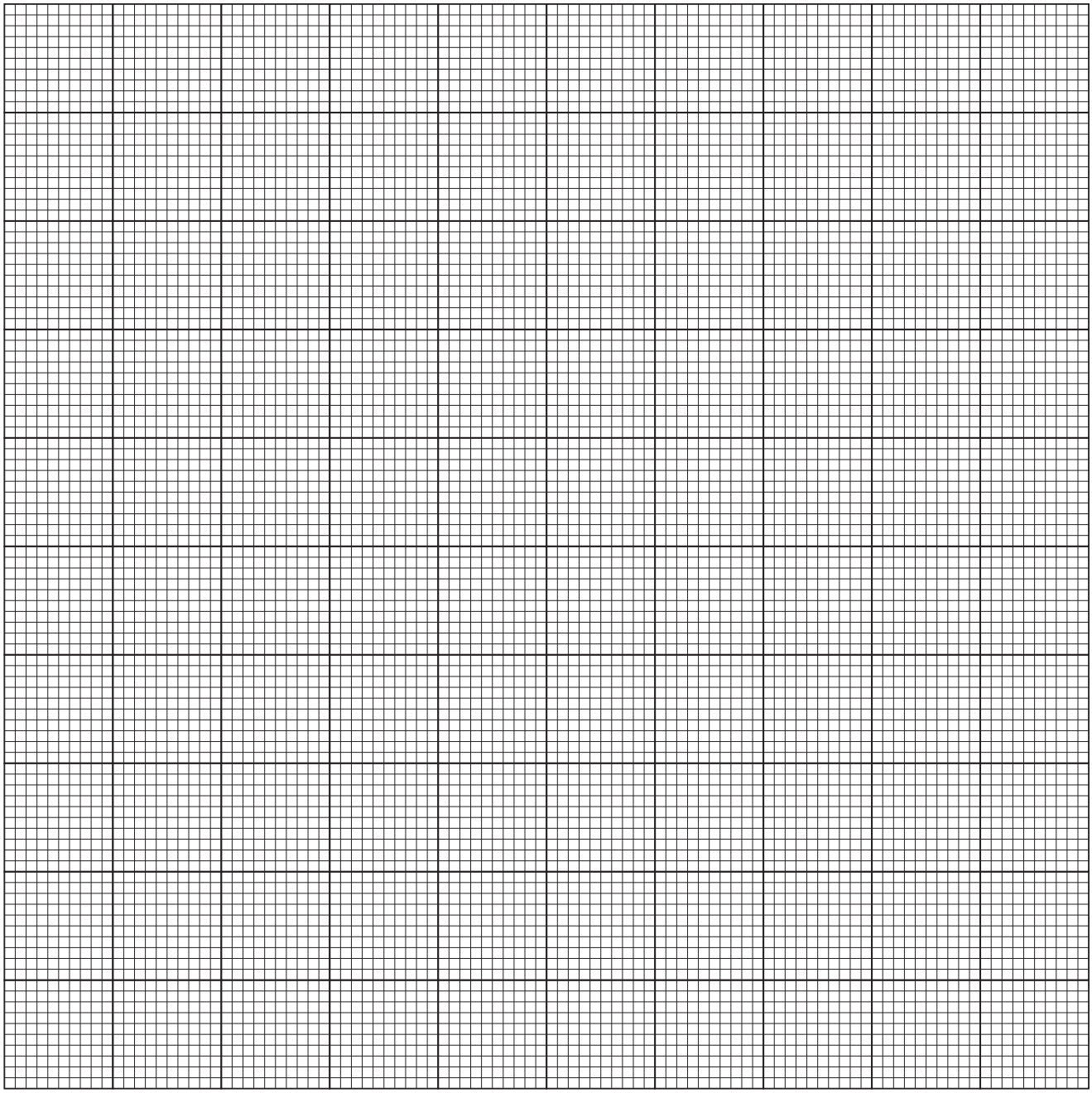

 © The Math Learning Center | mathlearningcenter.org

NAME | DATE

Thinking About Thousandths

1 Label each digit in the numbers below with its place value name. The first one is done for you as an example.

3	2	.	0	3	7	1	.	0	6	1	3	4	.	7	5	3	1	4	2	.	0	0	5
3 tns	2 ones		0 tnths	3 undredts	7 thousandths																		

2 Complete the chart below.

	Number	Number Name Written Out in Words
a	0.540	
b	1.503	one and five hundred three thousandths
c	11.07	
d		one and four hundred twenty-nine thousandths
e	7.005	
f		zero and four thousandths

3 Mr. Mugwump is confused. He doesn't know which is more, 5.200 or 5.002. Draw or write something that will help him understand which number is greater and why.

 © The Math Learning Center | mathlearningcenter.org

Work Place Instructions 3B Draw & Compare Decimals

Each pair of players needs:

- 1 deck of Number Cards, 10s and wild cards removed
- 1 spinner overlay
- a 3B Draw & Compare Decimals Record Sheet to share
- 2 pencils

1 Decide who will be Player 1 and who will be Player 2.

2 Remove the 10s and wild cards from the deck of Number Cards, if necessary.

3 One player spins the more or less spinner and circles either *more* or *less* for Round 1 on the record sheet.

4 Player 1 draws five Number Cards and records the digits on the "Number Cards I drew" line of the record sheet. A wild card may represent any digit, 0–9.

5 Player 1 uses three of the digits to make either the largest or smallest decimal possible, as determined by the more or less spinner.

- Then Player 1 reads the decimal aloud to his partner.
- Player 1 records his decimal on the record sheet and returns the three used cards to the bottom of the deck. The two unused cards will be needed by Player 2.

6 Player 2 draws three new digit cards and records them, along with the two cards remaining after Player 1's turn, on the "Number Cards I drew" line of the record sheet.

7 Player 2 uses three of the digits to make either the largest or smallest decimal possible, as determined by the more or less spinner.

- Then Player 2 reads the decimal aloud to her partner.
- Player 2 records her decimal on the record sheet and returns the three used cards to the bottom of the deck. The two unused cards will be needed by Player 1.

8 The player with the greatest or least 3-digit decimal, as determined at the beginning of the game, wins the round and circles her decimal on the record sheet.

9 Play continues for five rounds. The winner of the game is the player who wins the most rounds.

Game Variations

A Players each draw three Number Cards instead of five, and use those three to build the largest or smallest decimal possible.

B Players determine how much larger or smaller their decimal is compared to their partner's.

 © The Math Learning Center | mathlearningcenter.org

NAME | DATE

Playing Draw & Compare Decimals

1 Carmen is playing Draw & Compare Decimals with her partner. Carmen drew 4, 7, 6, 0, and 2 and has to use three of the cards to make a decimal number less than 1.

0 . _____ _____ _____

a If they are playing for "more," what decimal should Carmen make?

b If they are playing for "less," what decimal should Carmen make?

2 James and Ryan are also playing Draw & Compare Decimals. They are playing for less, and James made the decimal 0.149 with his digit cards.

a Ryan drew the following cards: 5, wild card, 0, 7, and 2. Does Ryan need to use his wild card to win the round?

b List two decimals that Ryan could create to win the round.

3 Shawn and Jane are playing Draw & Compare Decimals and are playing for more. Shawn made 0.879 and Jane made 0.987. Both students say they won the round.

a Who is correct?

b Explain how you know.

4 Find the sums. Show your thinking.

a \$57.99 + \$14.25

b \$23.45 + \$19.99

c \$1,689 + \$145

 © The Math Learning Center | mathlearningcenter.org

Work Place Instructions 3C Round & Add Tenths

Each pair of players needs:

- a 3C Round & Add Tenths Record Sheet to share
- colored pencils, 1 red and 1 blue
- 2 regular pencils
- 1 die numbered 0–5
- 1 die numbered 4–9

1 Players take turns rolling one of the dice. The player with the higher number is the Red Player.

- The Red Player goes first and will record his numbers in red.
- The other player is the Blue Player and will record her numbers in blue.

2

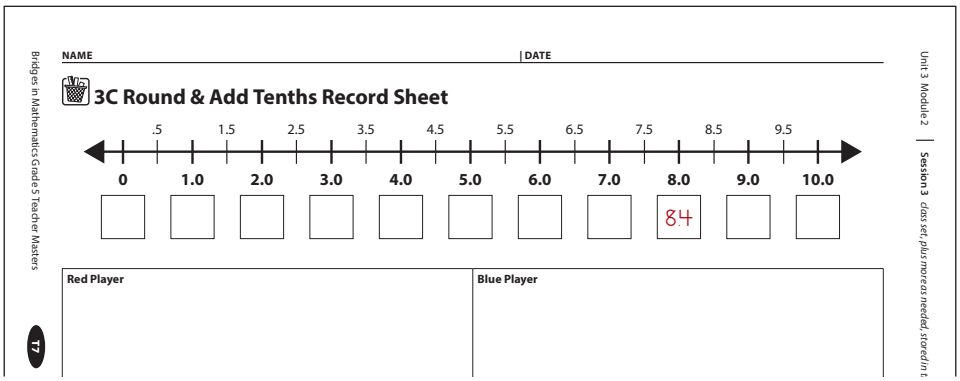

The Red Player rolls both dice and decides which number to put in the ones place and which to put in the tenths place.

- The Red Player records the decimal number he made in red under the whole number to which it rounds.

3 The Blue Player rolls both dice and then decides which number to put in the ones place and which to put in the tenths place.

- The Blue Player records the decimal number she made in blue under the whole number to which it rounds.

4 Players continue taking turns.

- Each whole number box can only be used once.
- If a player cannot make a number that rounds to an unclaimed whole number, that turn is lost.

5 Once all the whole numbers are claimed, players predict who will have the largest score.

6 Players add and compare their scores. They circle the highest score on the record sheet to indicate the winner.

Game Variations

A Each player rolls the dice for herself, but her partner chooses which digit goes in the ones place and which goes in the tenths place.

B Players roll three dice and make numbers in the hundredths place to play "Roll & Add Hundredths."

 © The Math Learning Center | mathlearningcenter.org

NAME | DATE

Model, Add & Subtract Decimals

1 Write an expression to match each model.

Model	Expression
a 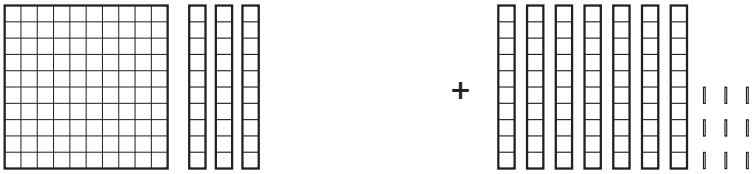	
b 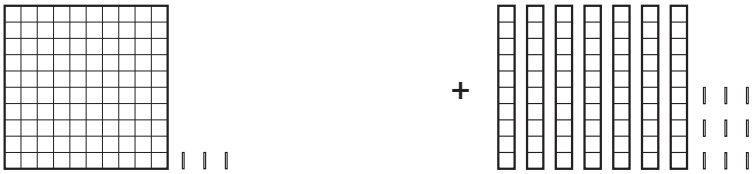	
c 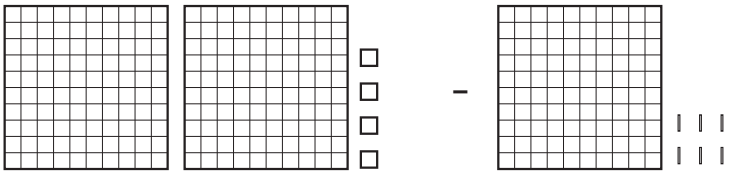	
d 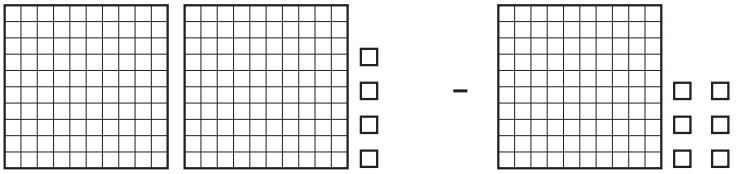	

2 Carl has two dogs. They are black Labrador retrievers. The male weighs 31.75 kg and the female weighs 29.48 kg.

a How much heavier is the male than the female? Show your work.

b How much do they weigh together? Show your work.

 © The Math Learning Center | mathlearningcenter.org

Work Place Instructions 3D Target One

Each pair of players needs:

- a 3D Target One Record Sheet for each player
- 1 deck of Number Cards
- math journals
- 2 pencils

1 Player 1 goes first and Player 2 is the dealer. Player 2 passes out six cards to each player.

2 Player 1 chooses four cards to make two decimal numbers to hundredths.

3 Player 1 adds the two numbers in her math journal, trying to get as close as possible to the target of 1. Each card can only be used once.

4 Player 1 explains how she added the two numbers and then writes an equation with the numbers and their sum on the record sheet.

Player 2 checks the sum.

5 Player 1 figures her score by finding the difference between the sum and 1. Both players record Player 1's score on their own record sheets.

A sum of 0.96 has a score of 0.04. A sum of 1.07 has a score of 0.07. A sum of 1.00 has a score of 0.

6 Then Player 2 takes a turn and Player 1 checks his work.

7 At the end of each turn, players put all the used cards face up in a discard stack and deal out four new cards to each player so that both have six cards again.

8 Players continue to take turns.

9 After five rounds, players add their scores to determine the winner. The lower score wins the game.

Game Variations

A Players add wild cards to their deck of Number Cards. A wild card can be any numeral 0–9. If a wild card is used, players put a star above the number made from the wild card in the equation on the record sheet.

B Sums below 1 get a negative score. Sums above 1 get a positive score. Players add those scores together and the final score closest to 0 wins.

C Play Target One with numbers in the thousandths place instead of the tenths place, using all 6 cards.

 © The Math Learning Center | mathlearningcenter.org

NAME | DATE

Working with Decimals

1 Label each digit in the numbers below with a multiplication expression that shows its place value. The first one is done for you as an example.

3	2	.	5	3	7		2	.	1	7	5		6	1	.	3	9	4		2	3	6	.	9	2	4
3×10	2×1		$5 \times (\frac{1}{10})$	$3 \times (\frac{1}{100})$	$7 \times (\frac{1}{1000})$																					

2 Round each of the numbers in problem 1 to the nearest tenth and nearest hundredth. The first one is done for you as an example.

Number	Rounded to the Nearest Tenth	Rounded to the Nearest Hundredth
32.537	32.5	32.54
2.175		
61.394		
236.924		

3 Complete the chart.

Number	Number Name Written in Words	Fraction Equivalent
0.639		$\frac{639}{1000}$
1.613	one and six hundred thirteen thousandths	
12.067		
	two and three hundred sixty-five thousandths	
9.004		$9\frac{4}{1000}$
	zero and five thousandths	

4 Compare the pairs of decimals. Fill in each blank with < , >, or =.

a 25.04 ____ 25.4 **b** 67.250 ____ 67.205 **c** 11.110 ____ 11.011

 © The Math Learning Center | mathlearningcenter.org

NAME | DATE

Fractions & Decimals Chart

		$\frac{1}{4}$	$\frac{1}{2}$	$\frac{1}{5}$	$\frac{2}{5}$	$\frac{3}{5}$	$\frac{4}{5}$	$\frac{3}{4}$	$\frac{1}{8}$	$\frac{1}{3}$
Tenths	**Fraction**									
	Decimal									
Hundredths	**Fraction**									
	Decimal									
Thousandths	**Fraction**									
	Decimal									

© The Math Learning Center | mathlearningcenter.org

NAME | **DATE**

Decimal Grid page 1 of 2

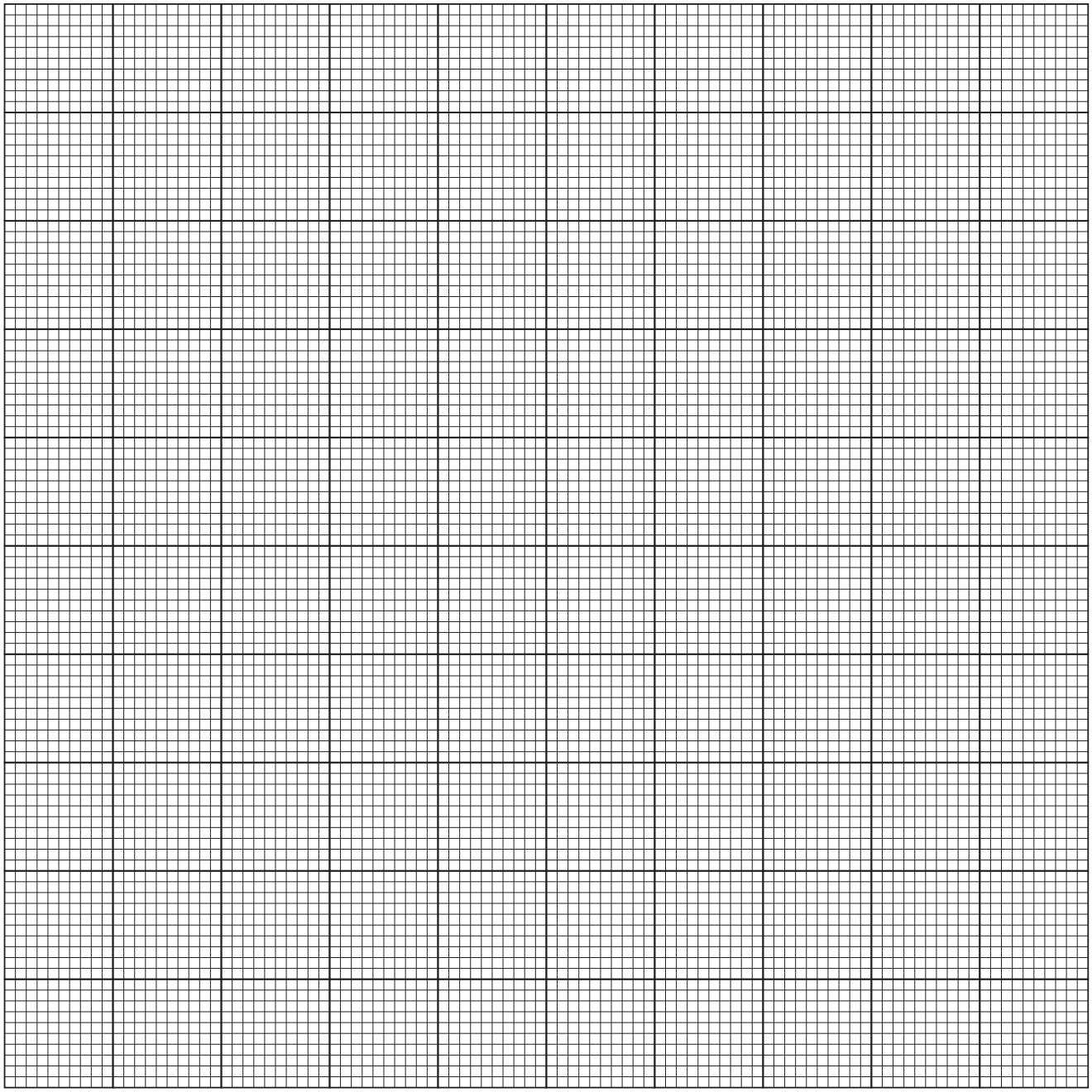

(continued on next page)

 © The Math Learning Center | mathlearningcenter.org

NAME | **DATE**

Decimal Grid page 2 of 2

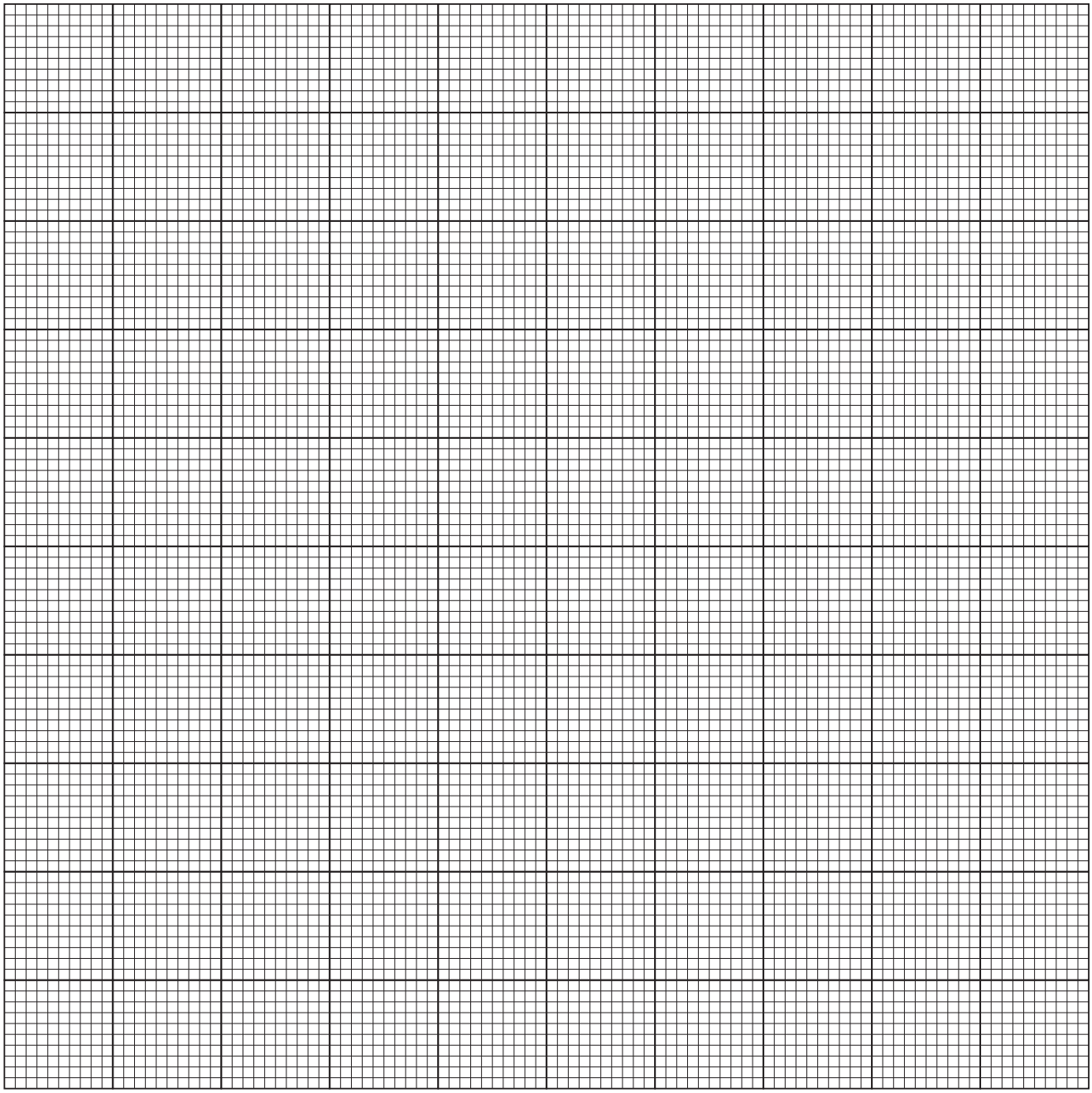

 © The Math Learning Center | mathlearningcenter.org

NAME | DATE

Fractions, Decimals & Money

1 Fill in the chart. Use any tools to help except a calculator. The first row has been completed as an example.

Fraction of a Dollar	Coin Name	Dollars & Cents Notation	Decimal
$\frac{1}{2}$	half dollar	$0.50	0.50
$\frac{1}{4}$			
$\frac{1}{10}$			
$\frac{1}{5}$			
$\frac{1}{20}$			
$\frac{1}{100}$			

2 How would you write 0.35 as:

a a fraction?

b in dollars and cents notation?

3 How would you write $0.60:

a as a fraction?

b as a decimal?

 © The Math Learning Center | mathlearningcenter.org

NAME | DATE

Decimal Practice

1 Practice adding decimals by playing this game. Please don't use a calculator. If you can get the answers in your head, that's fine. If you need to do some paper and pencil work, show your work next to the game board.

a Choose 2 numbers from the box at the right and add them.

b Circle the sum of the numbers on the game board.

c Try to find four sums in a row, column, or diagonal.

d There is one number on the board that is a mistake. As you play, see if you can tell which number is the mistake and circle it. The sooner you find it, the easier it will be to get four in a row!

3.26	5.16	7.12	8.05
6.4	4.55	3.62	4.5
6.81	1.27	2.9	6.45
5.88	7.17	5.52	6.76

0.5
2.76
3.12
2.4
4.05
4

2 Write four decimal numbers that have an even digit in the tenths place, an odd digit in the hundredths place, and an even number in the thousandths place.

3 Put the decimals you wrote for problem 2 in order from least to greatest.

_____ < _____ < _____ < _____

4 Write the four decimals using number names (words).

 © The Math Learning Center | mathlearningcenter.org

NAME | DATE

Decimals on a Number Line

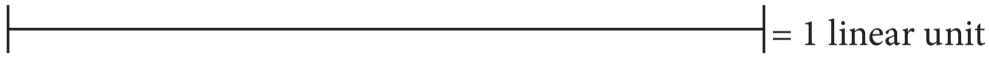

1 Use a base ten linear piece to locate and mark these decimals on the number line. Write the numbers above the line.

0.1 0.4 0.8 1.2 1.5 1.8

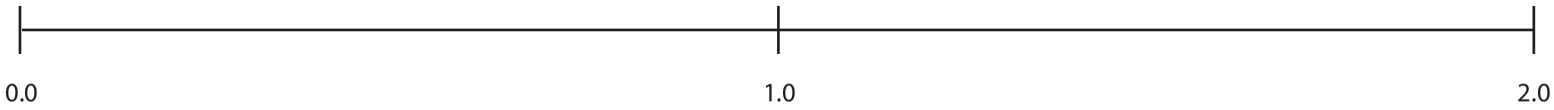

2 Mark and label the approximate locations of these decimals on the number line. Write the numbers below the line.

0.25 0.75 0.62 1.55 0.04 1.91 1.08 1.69

3 Continue to use a base ten linear piece to help you determine which numbers on the number line are:

a between $\frac{1}{2}$ and $\frac{9}{10}$: _____, _____, _____

b closest to but not equal to 0.7: _____

c between 0.9 and 1.2: _____

d less than $\frac{1}{2}$: _____, _____, _____, _____

e less than $1\frac{3}{4}$ but greater than $1\frac{1}{5}$: _____, _____, _____

© The Math Learning Center | mathlearningcenter.org

NAME | DATE

Round, Add & Subtract Decimals

1 Round each decimal number to the nearest whole number.

a 2.6

b 3.35

c 17.8

2 Round each decimal number to the nearest tenth.

a 0.15

b 0.72

c 2.03

3 **CHALLENGE** Round each decimal number to the nearest hundredth.

a 0.678

b 3.196

c 0.997

4 Solve.

1.43	5.99	3.09
+ 2.58	– 3.26	+ 2.67

5 Solve.

16.03 – 12.42 = 10.18 + 15.07 = 99.99 – 3.79 =

 © The Math Learning Center | mathlearningcenter.org

NAME | DATE

Memory Bytes page 1 of 2

Use the information below to help you with the problems that follow.

- 1 gigabyte (GB) is equal to 1,000 megabytes (MB).
- 1 megabyte (MB) is equal to 1,000 kilobytes (KB).
- 1 kilobyte (KB) is equal to 1,000 bytes.

Paula downloaded some music to her new MP3 player.

1 She downloaded one song that was 3.82 MB and another song that was 2.69 MB.

a How many **megabytes** of memory do the two songs use?

b How many **kilobytes** of memory do Paula's two songs use?

c How many **bytes** do Paula's two songs use?

2 The next day, Paula downloaded more songs. Once she was finished, her MP3 player said it had 23.15 MB of memory used.

a How many **megabytes** did the new songs use?

b How many **kilobytes** did the new songs use?

3 A few days later, Paula deleted 6.51 MB of songs from her MP3 player.

a Now how much memory is being used?

b How many **bytes** did Paula delete?

(continued on next page)

 © The Math Learning Center | mathlearningcenter.org

NAME | DATE

Memory Bytes page 2 of 2

Tyler's media player plays both music and video (such as television shows and movies). It holds 7.92 GB of songs and videos.

4 The memory display on Tyler's media player says "7.59 GB used."

a How many gigabytes of memory are still available in the media player?

b How many megabytes is that?

c How many kilobytes is that?

d How many bytes is that?

5 Tyler deleted 2.75 GB of TV shows from his media player. Now how much memory is being used?

6 After deleting the TV shows, Tyler added two movies to his media player. The memory display now says "7.61 GB used." How many gigabytes of memory do his new movies use?

7 **CHALLENGE** Tyler added some songs to his media player, and now 7.69 GB of the player's storage is full. He wants to download some episodes of a TV show that together take up 2,250 MB. Does he have enough room?

 © The Math Learning Center | mathlearningcenter.org

NAME | DATE

Olympic Story Problems

1 In the 2012 London Summer Olympics, Jamaican sprinter Usain Bolt ran the 200-meter sprint in 19.32 seconds, coming in first place. The sprinter who came in second, Yohan Blake, finished the race in 19.44 seconds. By how much did Bolt win the race? Show all your work.

a The sprinter who came in third, Warren Weir, finished in 19.84 seconds. Did Bolt run the race more or less than a half-second faster than the third place finisher? Show all your work and explain how you can tell.

2 In the 2012 London Summer Olympics, Usain Bolt set a new Olympic record when he ran the 100-meter sprint in 9.63 seconds. Is that less than half, exactly half, or more than half as long as it took him to run the 200-meter sprint? Show all your work.

 © The Math Learning Center | mathlearningcenter.org

NAME | DATE

Vertical Problems page 1 of 2

Give and Take Strategy for Addition

1

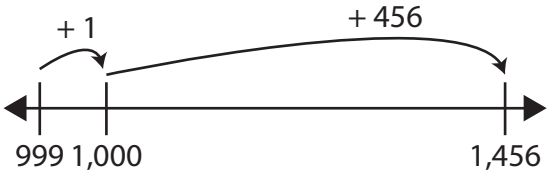

Fill in the answer.

999	+ 1	1,000
+ 457	– 1	+ 456

2 Fill in the answers. As you work, think about how the give and take strategy is used.

4.78	– 0.01	4.77	4.78	+ 0.02	4.80
+ 2.39	+ 0.01	+ 2.40	+ 2.39	– 0.02	+ 2.37

4.78	+ 0.22	5.00	4.78	– 0.61	4.17
+ 2.39	– 0.22	+ 2.17	+ 2.39	+ 0.61	+ 3.00

Constant Difference Strategy for Subtraction

3

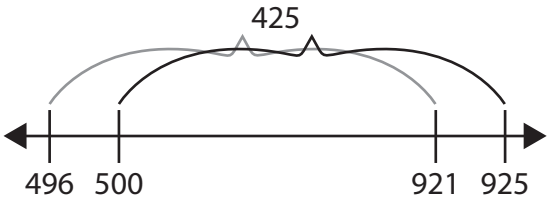

Fill in the answer.

921	+ 4	925
– 496	+ 4	– 500

4 Fill in the answers. As you work, think about the two different ways in which the problem has been changed, and compare them. Which seems easier? Why?

7.78	+ 0.11	7.89	7.78	+ 0.22	8.00
– 2.89	+ 0.11	– 3.00	– 2.89	+ 0.22	– 3.11

(continued on next page)

 © The Math Learning Center | mathlearningcenter.org

NAME | **DATE**

Vertical Problems page 2 of 2

Adding & Subtracting Decimals

5 Use the give and take strategy for addition to solve these problems. What can you take from one addend and give to the other to make each problem easier?

75.6 + 29.9	4.76 + 4.38
1.93 + 7.38	0.68 + 0.97
57.80 + 7.38	0.88 + 20.37

6 Use the constant difference strategy for subtraction to solve these problems. What can you add or subtract to or from both numbers to make each problem easier?

7.78 – 2.89	13.02 – 1.99
5.30 – 2.89	14.32 – 3.95
6.10 – 0.93	25.35 – 2.80

 © The Math Learning Center | mathlearningcenter.org

NAME | DATE

More Memory Bytes

Use the information below to help you solve the following problems:

- 1 gigabyte (GB) is equal to 1,000 megabytes (MB).
- 1 megabyte (MB) is equal to 1,000 kilobytes (KB).
- 1 kilobyte (KB) is equal to 1,000 bytes.

1 Write and solve an equation for each problem.

a How many bytes are in 6 KB? _____

b How many bytes are in 84 KB? _____

c How many kilobytes are in 4 MB? _____

d How many kilobytes are in 39 MB? _____

e How many megabytes are in 8 GB? _____

f How many megabytes are in 92 GB? _____

g How many bytes are in 7 MB? _____

h How many bytes are in 15 MB? _____

i How many kilobytes are in 2 GB? _____

j How many bytes are in 3 GB? _____

3 Madeline has a song that uses 2.35 MB of memory.

a How many kilobytes is that?

b How many bytes is that?

4 Madeline buys three songs. One uses 1.73 MB of memory, another uses 2.08 MB, and the third uses 3.99 MB. How many megabytes does Madeline need to store her new songs? Show your work.

 © The Math Learning Center | mathlearningcenter.org

NAME | **DATE**

Equivalent Measures

1 kilometer (km) = 1,000 meters (m)
1 meter (m) = 100 centimeters (cm)
1 centimeter (1 cm) = 10 millimeters (mm)

1 kilogram (kg) = 1,000 grams (g)
1 gram (g) = 1, 000 milligrams (mg)

1 liter (l) = 1, 000 milliliters (ml)

 © The Math Learning Center | mathlearningcenter.org

NAME | DATE

Different Measures

1 Solve each of the following.

a 64 cm = _____ mm **b** 125 km = _____ m **c** 3,500 mg = ____ g

d 4.3 l = _____ ml **e** 300 mg = _____ g

2 Carlton ran 1.3 kilometers on Monday and 2.4 kilometers on Tuesday. How many meters did he run on both days? Show your work.

3 Maria Jose weighed both of her pets. Her parakeet weighs 30 grams, and her turtle weighs 600 grams. How many kilograms do her pets weigh together? Show your work.

4 Walt drinks an average of 10.5 liters of water every Monday through Friday, and only 3 liters of water on the weekend. How many more milliliters of water does Walt usually drink during the weekdays than during the weekends? Show your work.

5 **CHALLENGE** Lindy was making an obstacle course for her friends to follow. She marked a 0.8 kilometer run, a 100 meter jump rope path, and a 50 meter belly crawl path. After her friends complete the course, how many kilometers will they have gone? How many meters? Centimeters? Show your work.

 © The Math Learning Center | mathlearningcenter.org

NAME | DATE

Meters & Meters

1 Use the information below to help you with the following problems:

- 1 kilometer (km) = 1,000 meters (m)
- 1 meter (m) = 100 centimeters (cm)
- 1 centimeter (cm) = 10 millimeters (mm)

a How many millimeters are in 5 cm?

b How many millimeters are in 48 cm?

c How many centimeters are in 9 m?

d How many centimeters are in 37 m?

e How many meters are in 6 km?

f How many meters are in 79 km?

g How many meters are in 7 km?

h How many millimeters are in 8 km?

2 Tyler is training for a running race. On Monday, he ran 8.67 km. On Tuesday, he ran 9.54 km. On Wednesday, he ran 7.99 km.

a How far did Tyler run on Monday, Tuesday, and Wednesday? Show your work.

b How much farther did Tyler run on Tuesday than on Wednesday? Show your work.

 © The Math Learning Center | mathlearningcenter.org

NAME | DATE

Measurements

1 Round the following measurements to the nearest whole number.

a 4.32 cm _____

b 10.09 ml _____

c 287.5 km _____

2 Round the following measurements to the nearest tenth.

a 3.01 g _____

b 67.54 m _____

c 599.93 l _____

3 Round the following measurements to the nearest hundredth.

a 15.175 kg _____

b 25.105 mm _____

c 1.006 MB _____

4 There are 1000 meters in a kilometer. How many meters are in 8.59 kilometers?

5 There are 100 grams in a hectogram. How many grams are in 17.84 hectograms?

6 Fill in the blanks.

a 0.68 + _____ = 0.7 + 0.37

b 1.26 – 0.74 = 1.25 – _____

 © The Math Learning Center | mathlearningcenter.org

NAME | DATE

Rounding & Division Practice

1 Complete each sentence below.

a If you want to round a number to the nearest ten, you need to look at the number in the _____ place.

b If you want to round a number to the nearest hundred, you need to look at the number in the _____ place.

2 Round each number first to the nearest ten and then to the nearest hundred.

Number	Nearest Ten	Nearest Hundred
ex 382	380	400
b 264		
d 843		

Number	Nearest Ten	Nearest Hundred
a 437		
c 578		
e 235		

3 Complete the division problems.

12 ÷ 2 = _____ 24 ÷ 6 = _____ 18 ÷ 3 = _____ 45 ÷ 5 = _____

120 ÷ 2 = _____ 240 ÷ 6 = _____ 180 ÷ 3 = _____ 450 ÷ 5 = _____

4 Round to the nearest 10 and then divide to estimate each quotient.

Problem	Rounded	Estimated Quotient
ex 123 ÷ 2	120 ÷ 2 = 60	123 ÷ 2 is about equal to _____.
a 177 ÷ 3		177 ÷ 3 is about equal to _____.
b 237 ÷ 6		237 ÷ 6 is about equal to _____.
c 452 ÷ 5		452 ÷ 5 is about equal to _____.

 © The Math Learning Center | mathlearningcenter.org

NAME | **DATE**

Base Ten Grid Paper page 1 of 2

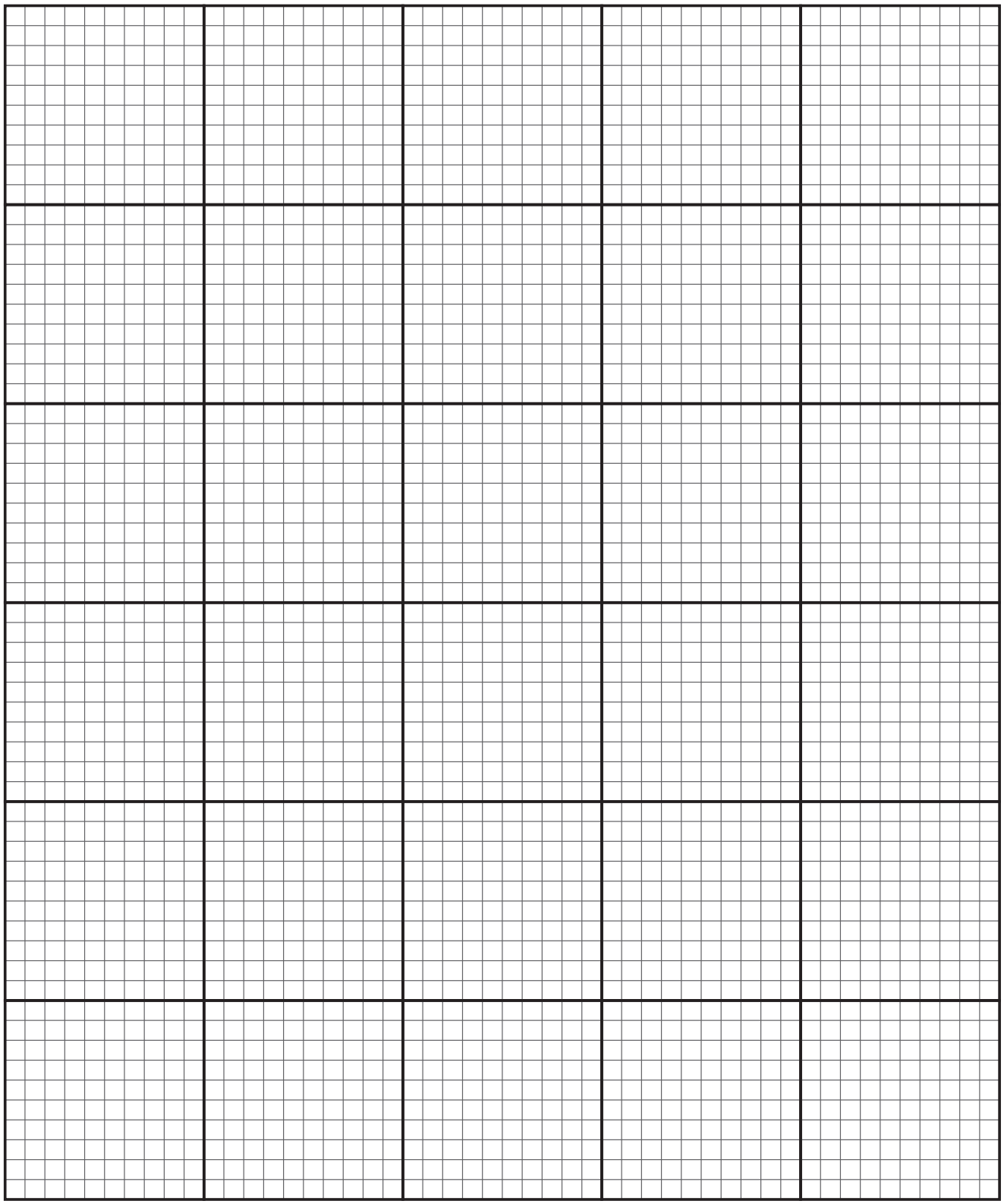

 © The Math Learning Center | mathlearningcenter.org

NAME | **DATE**

Base Ten Grid Paper page 2 of 2

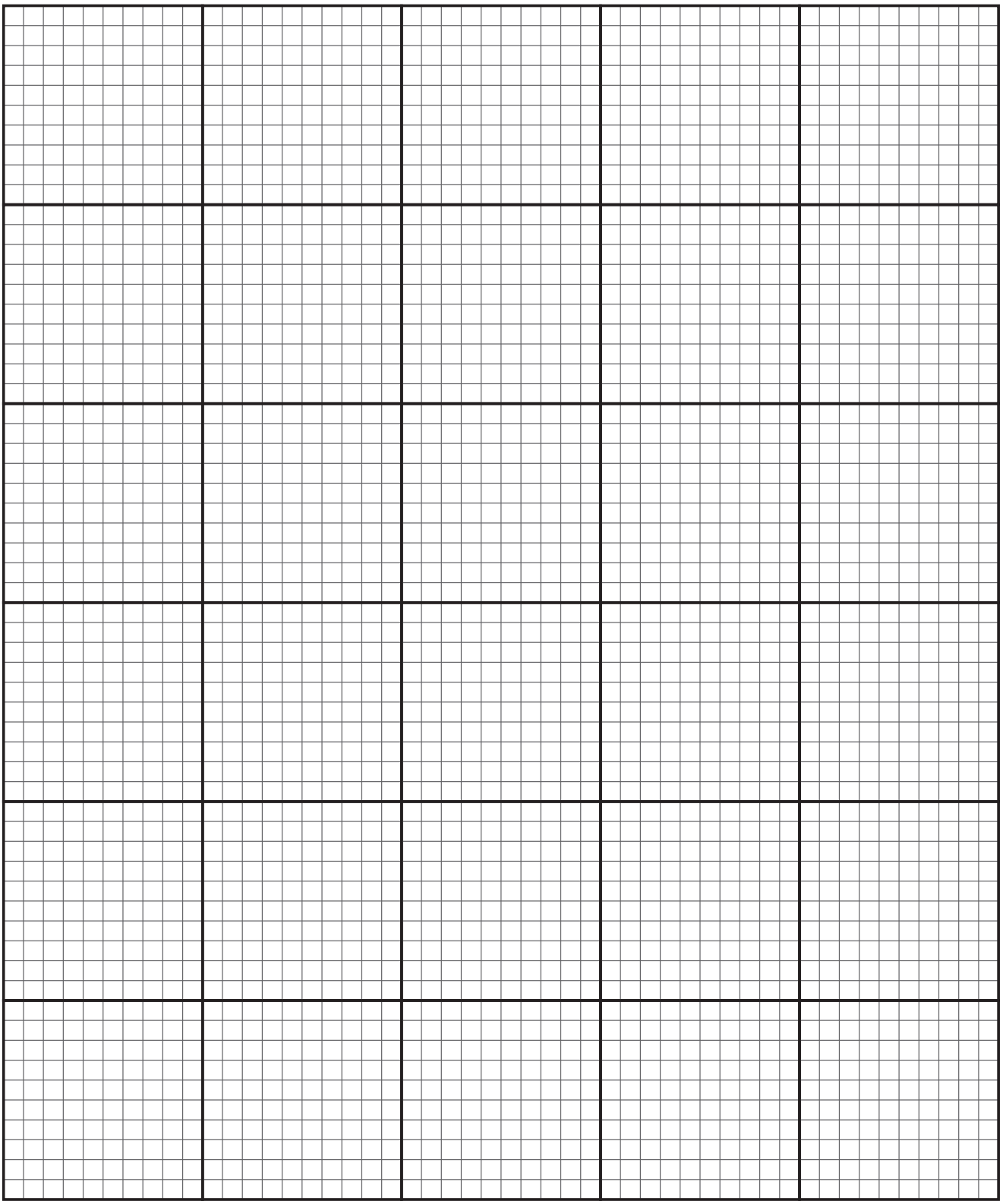

 © The Math Learning Center | mathlearningcenter.org

NAME | DATE

Division Practice

1 Choose *one* division problem below and circle it. Pick the one that seems best for you—not too hard and not too easy.

180 ÷ 12 220 ÷ 20 440 ÷ 22 520 ÷ 26

a Write a story problem to match the division problem you just circled.

b Make a labeled sketch on the grid below to show the problem you chose.

c Find the answer to the problem you chose using your sketch. Show all your work.

 © The Math Learning Center | mathlearningcenter.org

Work Place Instructions 3E Division Showdown page 1 of 2

Each pair of players needs

- a 3E Division Showdown Starter Sheet (Regular or Challenge Version) to share
- a 3E Division Showdown Continuation Sheet A to share
- a 3E Division Showdown Continuation Sheet B to share
- 1 spinner overlay
- 1 red and 1 blue colored pencil or markers

1 Players record their names at the top of the starter sheet, then decide which player will go first and what color each player will use.

2 Player 1 spins the spinners and records a division problem using the two numbers. Then he marks and labels the known dimension (the divisor) on the grid with his or her color.

3 Next, Player 1 loops and labels 10 times the divisor, and records the results in the figuring box to the right of the grid, working in his or her own color.

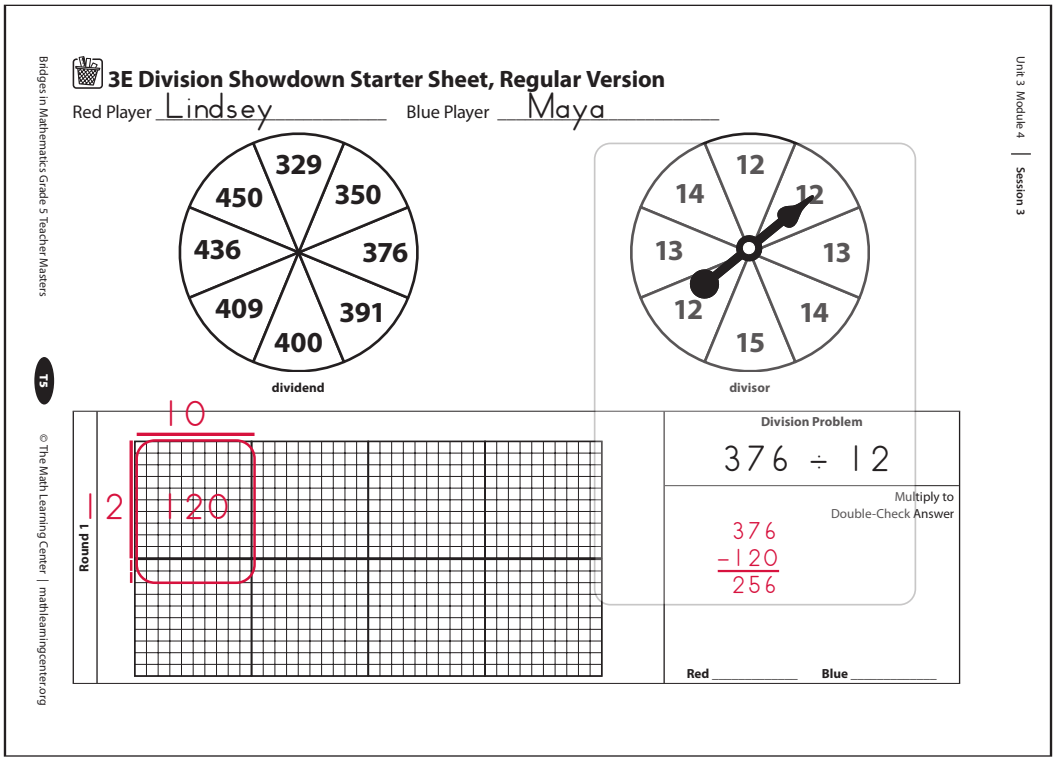

For example, if the divisor spun was 12, loop and label 12 × 10 on the grid, then mark it by drawing the dimension across the top. Work in the figuring box to subtract 120 from the dividend to see how much is still left.

> ***Lindsey*** *OK, I'm first. I spun 376 and 12, so now I have to write 376 ÷ 12 in the division problem box. Then I have to mark 12 on the side of the grid, and loop and label 10 × 12, which is 120. The last thing I have to do is subtract 120 from 376 so we can see how much we still have. It's 256, and it's your turn now, Maya.*

4 Player 2 takes a turn to loop and label 10 times the divisor using his or her own color, and record the results in the figuring box.

(continued on next page)

Work Place Instructions 3E Division Showdown page 2 of 2

5 Players take turns looping and labeling 10 times the divisor and recording the results in the figuring box until there isn't enough left of the dividend to subtract 10 times the divisor again.

6 When there isn't enough left to subtract 10 times the divisor anymore, the player whose turn it is gets to subtract as many groups of the divisor as he or she wants.

The player should try to remove as many groups as possible, since the player who makes the last removal wins the round.

7 The player who makes the last move must do the following:

- Loop and label the final groups on the grid.
- Subtract the final amount in the figuring box.
- Show the remainder, if there is one, with Xs on the grid.
- Write the answer to the division problem.
- Multiply the quotient times the divisor, and add the remainder if there is one, to double-check the answer.

8 The player who makes the last move scores points equal to the remainder, if there is one. If there is no remainder he scores 1 point for being the last to make a move.

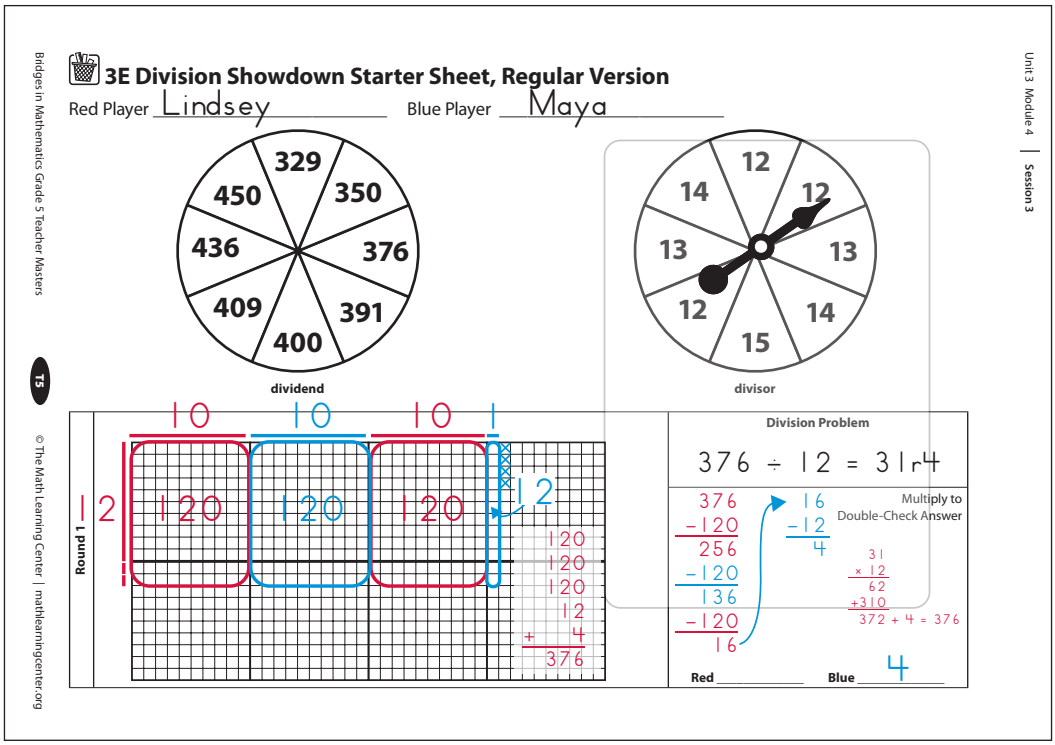

Before the winner of the round can take the points, the other player gets to add up the pieces, including the remainder, on the grid to be sure they total the dividend. If they don't, both players have to find the mistake and fix it.

9 Players play four more rounds (using 3E Division Showdown Continuation Sheets A & B to record the results), then find the sum of their points from all 5 rounds to see who wins the game. (High score wins.)

Players should take turns starting first. If the red player started Round 1, the blue player should start Round 2, and they should continue to alternate starting each new round.

Game Variations

A Use the Challenge Version of the Starter Sheet, which has higher dividends and divisors.

NAME | DATE

Metric Conversions

Knowing how to multiply and divide by 10, 100, and 1,000 can help you make conversions between units in the metric system.

1 Metric Units of Length/Distance

a Complete the following sentences.

There are _____ millimeters in 1 meter.

There are _____ centimeters in 1 meter.

There are _____ meters in 1 kilometer.

b Use the information in part a to complete the equivalencies below.

_____ millimeters = 1 centimeter

_____ centimeters = 1 kilometer

_____ millimeters = 1 kilometer

2 Metric Units of Volume/Capacity

a Complete the following sentences.

There are _____ milliliters in 1 liter.

There are _____ centiliters in 1 liter.

There are _____ liters in 1 kiloliter.

b Use the information in part a to complete the equivalencies below.

_____ milliliters = 3 liters

_____ centiliters = 4 liters

_____ liters = 7 kiloliters

3 Metric Units of Mass

a Complete the following sentences.

There are _____ milligrams in 1 gram.

There are _____ centigrams in 1 gram.

There are _____ grams in 1 kilogram.

b Use the information in part a to complete the equivalencies below.

_____ milligrams = 2.5 grams

_____ centigrams = 4.5 grams

_____ grams = 3.5 kilograms

4 **CHALLENGE** Complete the following conversions.

a _____ millimeters = 10 kilometer

b _____ millimeters = 4.5 kilometers

 © The Math Learning Center | mathlearningcenter.org

NAME | DATE

More Rounding & Estimation Practice

1 Complete the following multiplication and division fact families.

ex $40 \times 3 = 120$ 3 × 40 = 120 120 ÷ 40 = 3 120 ÷ 3 = 40	**a** $30 \times 5 = 150$	**b** $20 \times 6 = 120$	**c** $40 \times 7 = 280$

2 Use rounding and estimation to answer each question yes or no without doing all of the calculations.

a Mrs. Jackson has 3 grandchildren who go to Park Heights Elementary School. At Back to School Night, she wanted to buy each of them 2 T-shirts with the school mascot on them. The T-shirts cost $18 each, and she has $150 to spend. Can she buy 2 T-shirts for each grandchild?

◯ Yes ◯ No

b It costs $27 per person to go to an amusement park. Mr. Lee is taking his two children to the amusement park, and he has $120 to spend. Can he afford for each of his children to bring a friend?

◯ Yes ◯ No

c Rachel is reading a book that is 293 pages long. If she reads 38 pages per night, will she be able to finish the book in a week?

◯ Yes ◯ No

d Dante's cousin Carl was bragging that he biked 82 miles last week. If Dante bikes 18 miles a day for 5 days, will he ride more miles than Carl did?

◯ Yes ◯ No

3 **CHALLENGE** Bakery A sells boxes of 6 muffins for $5.85. Bakery B sells boxes of 8 muffins for $8.25. Which bakery offers the better deal on muffins? How can you tell?

 © The Math Learning Center | mathlearningcenter.org

NAME | DATE

Fraction & Decimal Review

1 Find the sum or difference. Show your work.

a $\frac{1}{3} + \frac{3}{8} =$

b $\frac{6}{7} + \frac{2}{5} =$

c $\frac{6}{9} - \frac{1}{4} =$

d $\frac{5}{12} - \frac{1}{8} =$

2 Isabel and Jared each made a pan of brownies. Their pans of brownies were exactly the same size. After the first day, there was $\frac{1}{4}$ of one pan and $\frac{2}{12}$ of the other pan left. What fraction of the brownies were eaten? Show your work.

3 Which of the following describes the value of the number 6.21? (Mark all that are true.)

- ◯ six hundred twenty-one hundredths
- ◯ six and twenty-one hundredths
- ◯ sixty-two tenths and one hundredth
- ◯ six hundred twenty-one tenths

4 Round 156.789 to the nearest:

one tenth hundredth

 © The Math Learning Center | mathlearningcenter.org

Work Place Instructions 4A The Product Game, Version 2

Each pair of players needs:

- 1 Product Game, Version 2 Record Sheet
- 2 game markers
- pencils

1

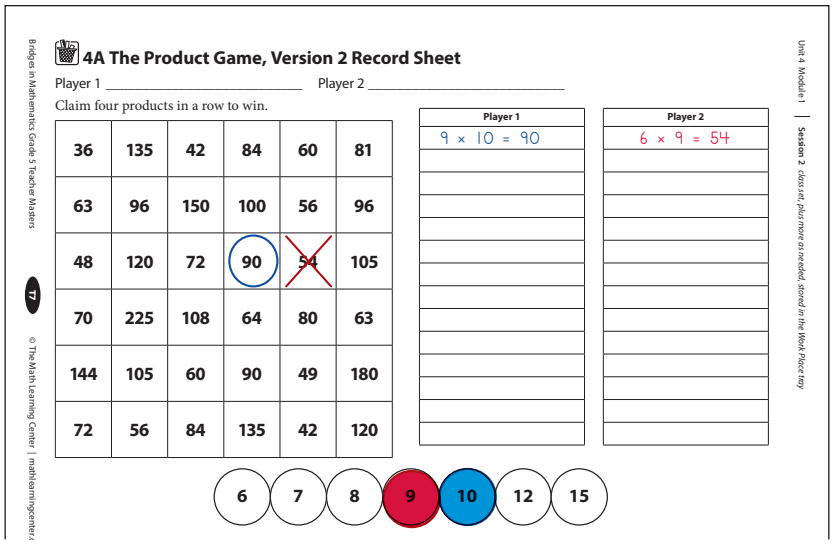

Players decide who is going first. Player 1 is O and Player 2 is X (or players can use two different colors).

2 Player 1 places one of the game markers on any factor.

3 Player 2 places the other game marker on a factor. Then she multiplies the two factors, draws an X on the product, and writes an equation to match the combination.

> ***Tabitha*** *I choose 6.*
>
> ***Ambrose*** *I choose 9. I am drawing my X on 54 because 6 × 9 is 54.*

4 Player 1 moves one game marker to get a new product. He can move either of the markers.

> ***Tabitha*** *I moved the factor marker from the 6 to the 10. Since 9 × 10 is 90, I'll put my O on 90.*

4A The Product Game, Version 2 Record Sheet

Player 1 _____ Player 2 _____

Claim four products in a row to win.

36	135	42	84	60	81
63	96	150	100	56	96
48	120	72	90	~~54~~	105
70	225	108	64	80	63
144	105	60	90	49	180
72	56	84	135	42	120

Player 1	Player 2
9 × 10 = 90	6 × 9 = 54

6 7 8 9 10 12 15

Bridges in Mathematics Grade 5 Teacher Masters 47 © The Math Learning Center | mathlearningcenter.org

Unit 4 Module 1 | Session 2 *class set, plus more as needed, stored in the Work Place tray*

5 Play continues until a player gets four products in a row across, up and down, or diagonally.

- Only one factor marker can be moved during a player's turn.
- Players can move a marker so that both are on the same factor. For example, both markers can be on 9. The player would mark the product 81 because 9 × 9 = 81.
- If the product a player chooses is already covered, the player loses that turn.

Game Variations

A Players can try for three in a row (easier) or five in a row (harder).

B Players can introduce wild numbers by adding a blank circle to the list of factors. Players can also cover some of the products to make them blank. Then players can make the blank spaces any factor or product they want or need as they play.

C Players can make their own game board in which they rearrange the numbers. They can also make a game board with different factors and products, but they need to make sure they include all of the products of the factors they choose.

NAME | DATE

Product Problems

1 Find the product.

a $(18 \times 4) \times 5 =$

b $22 \times (6 \times 10) =$

c $15 \times (4 \times 20) =$

2 Find the quotient.

a $1{,}300 \div 100 =$

b $1{,}300 \div 10 =$

c $1{,}300 \div 5 =$

3 Solve the problems in this string. Use the answers from the first few combinations to help solve the rest.

a $48 \times 10 =$

b $48 \times 5 =$

c $48 \times 15 =$

d $48 \times 100 =$

e $48 \times 50 =$

f $2{,}448 \div 48 =$

 © The Math Learning Center | mathlearningcenter.org

NAME | DATE

Callie's Cake Pops

Callie is trying to earn money to purchase a new pair of soccer cleats. She has decided to make her famous cake pops and sell them to her friends.

1 Callie's mom is willing to loan her the money to get the fundraiser started. Callie knows that her cake pops cost $1.25 to make, and she'd like to make 36 of them. How much money does Callie need to borrow from her mom?

2 Callie priced her cake pops at $1.75 each and sold 32 of them.

a How much money did Callie collect for her 32 cake pops?

b How much did Callie earn to put toward her soccer cleats? (What was her profit?)

 © The Math Learning Center | mathlearningcenter.org

NAME | DATE

Multiplication Strategy

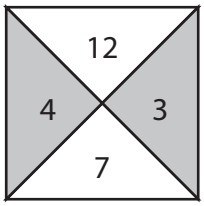

Here is a completed box challenge puzzle. If you look at it closely, you'll see that the number at the top is the product of the two numbers in the middle, and the number at the bottom is the sum of the two numbers in the middle.

$4 \times 3 = 12$
$4 + 3 = 7$

1

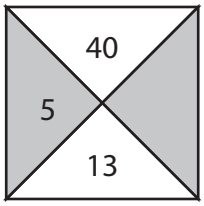

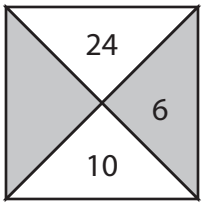

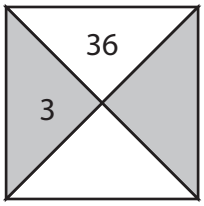

Fill in the blanks to complete each of the box challenge puzzles below. Remember that the number at the top is the *product* of the two numbers in the middle, and the number at the bottom is the *sum* of the two numbers in the middle.

2 The craft store sells boxes of modeling clay. Each box holds 14 sticks of clay. Complete the ratio table to find out how many sticks there are in different numbers of boxes.

Boxes	1	2	3	6	10	9
Sticks of Clay	14					

3 You can also buy individual sticks of modeling clay for $0.35 each. Find out how much it would cost to buy different numbers of individual sticks of clay.

Clay Sticks	1	2	4	8	20	19
Cost	$0.35					

4 Miranda was asked to solve the problem 1,300 ÷ 26. How can she use multiplication to solve this problem? Find the answer and describe the strategy you used.

 © The Math Learning Center | mathlearningcenter.org

NAME | DATE

Box Puzzle Challenges

Complete the box puzzle challenges. Remember that the top box shows the *product* of the two middle numbers, and the bottom box shows *the* sum of the two middle numbers.

1

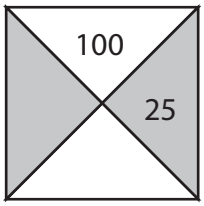

2

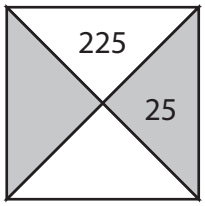

3

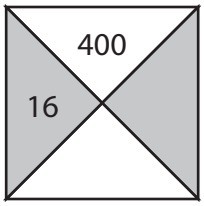

4

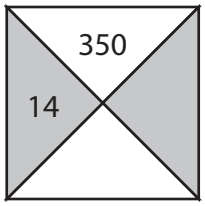

5

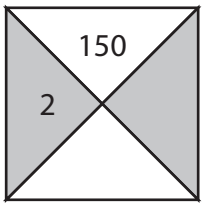

6

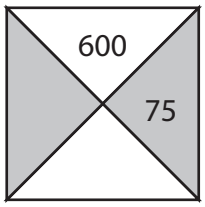

Challenge

7

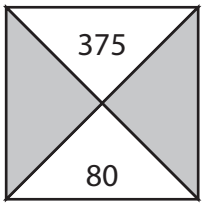

8

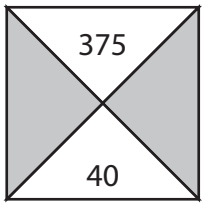

 © The Math Learning Center | mathlearningcenter.org

Work Place Instructions 4B Multiplication Battle page 1 of 2

Each pair of players needs:

- 1 4B Multiplication Battle Record Sheet
- 1 deck of Number Cards (remove the 0s, 1s, and wild cards)
- 1 more/less die
- pencils

1 Players work together to remove the 0s, 1s, and wild cards from the deck and set them aside. Then they shuffle the remaining cards and place them in a stack, face-down, between them.

2 Each player draws a card from the stack. The player with the higher number goes first.

3 Players should place the cards they just drew at the bottom of the stack for use during the game.

4 Player 1 rolls the more/less die to see whether more or less is the goal, and then circles the word on the record sheet.

5 Player 1 draws three cards from the top of the stack, records the numbers on the record sheet, and thinks about the best order for multiplying these three numbers.

It may help to move the cards around.

6 Player 1 writes an expression to show the order to multiply the numbers.

The two numbers that will be multiplied first are written in parentheses, with the third number outside the parentheses.

7 Player 1 multiplies the first two numbers inside the parentheses and write the product, along with the third number, on the next line.

8 Player 1 finds and records the product, using the work space to do any figuring if necessary.

If Player 2 does not agree with the answer, Player 1 must record his thinking in the work space to prove that he is correct (or make corrections if he is not).

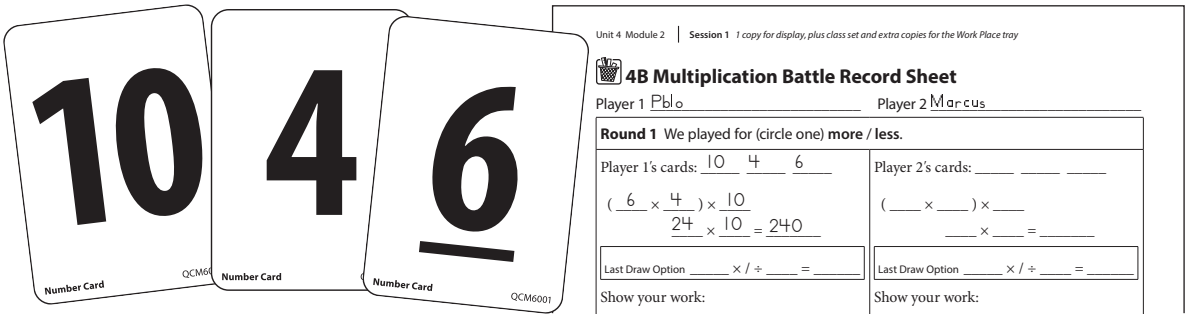

Pablo *I can just do this one in my head. That's why I multiplied the 6 × 4 first, because any number times 10 is really easy.*

9 The Last Draw Option: If a player is not happy with his total, he can choose to draw one more card from the top of the stack and then multiply or divide the total by that number.

He can do the work in his head if he likes, but if Player 2 does not agree with the answer, Player 1 must record his thinking in the work space to prove that he is correct (or make corrections if he is not).

(continued on next page)

 © The Math Learning Center | mathlearningcenter.org

Work Place Instructions 4B Multiplication Battle page 2 of 2

10 Player 2 takes a turn drawing three cards, finding the product, and exercising the Last Draw Option if she chooses to do so.

11 Players compare their totals and circle the winner.

The lower total wins if players rolled "less" at the start of the round. The higher total wins if they rolled "more" at the start of the round.

12 Players begin a new round. Best out of three rounds wins the game.

Game Variations

A Start with a whole deck. Remove the 0s, 7s, 8s, 9s, and wild cards so you're playing the game with 1s, 2s, 3s, 4s, 5s, 6s, and 10s.

B Eliminate the Last Draw Option for fewer steps and less computation.

C Leave the deck set up as instructed in the first step on the previous page, but put the wild cards back in and shuffle the deck thoroughly. If a player draws a wild card, she can assign it any value between 11 and 20, even if she draws it for the Last Draw Option. She must write the assigned value on one of the lines, just as if she had drawn that number from the stack of cards.

 © The Math Learning Center | mathlearningcenter.org

NAME | DATE

Find the Product

1 Complete the box challenges.

a

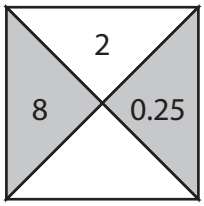

b

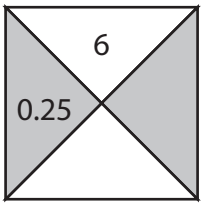

c

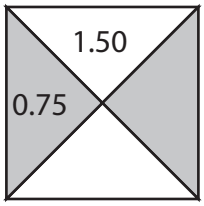

d

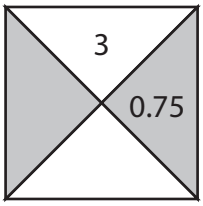

2 Find the product.

a $\frac{1}{5}$ of 20 =

b $\frac{1}{3}$ of 18 =

c $\frac{4}{5}$ of 20 =

d $\frac{2}{3}$ of 18 =

e $\frac{1}{6}$ of 30 =

f $\frac{1}{15}$ of 60 =

g $\frac{5}{6}$ of 30 =

h $\frac{2}{15}$ of 60 =

3 Brooke and Kaden each sold 15 boxes of cookies for $2.25 per box. How much money did they collect together? Show your work.

 © The Math Learning Center | mathlearningcenter.org

NAME | DATE

Callie's Soccer Cleats page 1 of 2

Callie is still trying to make money to buy some soccer cleats. She decided to make some charts to help her choose what to do.

1 She could make beaded bracelets. They cost $2.25 each to make. Fill in the table to show how much it would cost to make different numbers of beaded bracelets.

Number of Beaded Bracelets	1	2	4	5	8	9	10	19	20
Cost	$2.25								

2 Callie can sell the beaded bracelets for $3.50 each. Fill in the table to show how much money Callie could make by selling different numbers of beaded bracelets.

Number of Beaded Bracelets	1	2	4	5	8	9	10	19	20
Revenue (money from sale)	$3.50								

3 She could also make woven bracelets. They cost $1.20 each to make. Fill in the table to show how much it would cost to make different numbers of woven bracelets.

Number of Woven Bracelets	1	5	9	10	15	49	50	99	100
Cost	$1.20								

(continued on next page)

 © The Math Learning Center | mathlearningcenter.org

NAME | **DATE**

Callie's Soccer Cleats page 2 of 2

4 The woven bracelets sell for $1.50. Fill in the table to show how much money Callie could make by selling different numbers of woven bracelets.

Number of Woven Bracelets	1	5	9	10	15	49	50	99	100
Revenue (money from sale)	$1.50								

5 Which kind of bracelet do you think Callie should make? Why?

 © The Math Learning Center | mathlearningcenter.org

NAME | DATE

Multiplication Battle

When you play Multiplication Battle, you get to draw 3 cards and multiply the numbers on those cards in any order you want. Part of the idea is to put them in an order that makes it easy to get the answer. For example, if you got the cards 7, 8, and 5, you might decide to multiply them in this order: $(7 \times 8) \times 5$ because 7×8 is 56, and you can multiply 56 by 10 and then cut the product in half because 5 is half of 10.

1 Dana and Tyler were playing Multiplication Battle. Dana went first, and got the cards 5, 8, and 6.

a Dana said she solved the problem by finding the product of 8 and 5, and then multiplying that by 6. Write an expression to show her thinking.

b What is the product of 6, 8, and 5? Show your work. (You can put the numbers in a different order if you want; you don't have to use Dana's idea.)

2 Tyler went next and got 4, 7, and 5.

a Tyler said he solved the problem by finding the product of 7 and 5, and then doubling it twice. Write an expression to show his thinking.

b What is the product of 4, 7, and 5? (You can put the numbers in a different order if you want; you don't have to use Tyler's idea.)

3 If you were playing Multiplication Battle and got the cards 6, 7, and 9, what order would you use to make the problem easy to solve? Write an expression to show, and then solve the problem.

4 Round 13,674.947 to the nearest:

ten	one
tenth	hundredth

 © The Math Learning Center | mathlearningcenter.org

NAME | DATE

More Planning for Callie page 1 of 3

As Callie was planning how to raise money, she wondered about making other numbers of bracelets and cake pops.

1 Beaded bracelets cost $2.25 each to make. How much would it cost to make 61 beaded bracelets? Use the ratio table below to record your strategy.

Note You don't need to use all the boxes on this table or any of the others below; just use what you need and leave the rest.

Number of Beaded Bracelets	1								
Cost	$2.25								

It would cost _____ to make 61 beaded bracelets.

2 Beaded bracelets sell for $3.50 each. How much money would Callie bring in if she sold 42 beaded bracelets? Use the ratio table below to record your strategy.

Number of Beaded Bracelets									
Revenue (money from sale)									

42 beaded bracelets would sell for a total of _____.

3 Woven bracelets cost $1.20 each to make. How much would it cost to make 22 woven bracelets? Use the ratio table below to record your strategy.

Number of Woven Bracelets									
Cost									

It would cost _____ to make 22 woven bracelets.

(continued on next page)

 © The Math Learning Center | mathlearningcenter.org

NAME | DATE

More Planning for Callie page 2 of 3

4 Woven bracelets sell for $1.50 each. How much money would Callie bring in if she sold 55 woven bracelets? Use the information on the ratio table below, and write in your own to solve the problem.

Number of Woven Bracelets	1			10	5				
Revenue (money from sale)	$1.50	$3.00	$6.00			$67.50			

55 woven bracelets would sell for a total of _____.

5 Callie spilled frosting on several of her tables. Fill in all the spots that are covered. Use the information to answer the questions.

a Callie was figuring the cost to make cake pops at $1.25 each and found how many cake pops she could make if she had $67.50.

Number of Cake Pops	1	2		40	10				
Cost	$1.25		$5.00			$67.50			

How many cake pops can she make for $67.50? _____

b Callie made a different table to figure out how many cake pops she could make if she had $95.00.

Number of Cake Pops	1	2	20		5	50	25	75	
Cost	$1.25	$2.50		$12.50					$95.00

How many cake pops can she make for $95.00? _____

(continued on next page)

 © The Math Learning Center | mathlearningcenter.org

NAME | DATE

More Planning for Callie page 3 of 3

c One of Callie's tables was for beaded bracelets.

Number of Beaded Bracelets	1		4	40		5		
Cost	$2.25	$4.50			$22.50		$101.25	

How many beaded bracelets can she make for $101.25? _____

d The last table showed woven bracelets.

Number of Woven Bracelets	1			10	5		
Revenue (money from sale)	$1.50	$3.00	$6.00			$67.50	

How many woven bracelets can she make for $67.50? _____

6 **CHALLENGE** If Callie wants to make a ***profit*** of $100 or more selling bracelets, how many of each type do you think she should make? Explain your thinking.

 © The Math Learning Center | mathlearningcenter.org

NAME | DATE

With or Without

Callie's friend Vanessa also wants to raise money and decided to sell homemade frozen yogurt to her friends and neighbors.

1 Vanessa will sell vanilla yogurt for $2.50 a cup. Fill in the table to show how much money Vanessa will make if she sells 19 cups of vanilla yogurt.

Note You don't need to use all the boxes in this table or those below. Just use as many as you need and leave the rest.

Number of vanilla yogurt cups sold	1								
Revenue (money from sale)	$2.50								

Vanessa will make _____ if she sells 19 cups of vanilla yogurt.

2 Vanessa will sell vanilla yogurt in waffle cones for $2.75 each. Fill in the table to show how much money Vanessa will make if she sells 21 cones of vanilla yogurt.

Number of vanilla yogurt cones sold	1								
Revenue (money from sale)	$2.75								

Vanessa will make _____ if she sells 21 cones of vanilla yogurt.

3 Vanessa will also offer a variety of toppings for her yogurt for $0.35 a scoop. Fill in the table to show how much money Vanessa will make if she sells 49 scoops of toppings.

Number of scoops of toppings	1								
Revenue (money from sale)	$0.35								

Vanessa will make _____ if she sells 49 scoops of toppings.

 © The Math Learning Center | mathlearningcenter.org

NAME | DATE

Over & Under

1 Use relationships among the problems to help you solve them.

$\frac{1}{4}$ of 44 is _____ 0.25 × 44 = _____ 25 × 44 = _____

26 × 44 = _____ 24 × 44 = _____ 0.24 × 44 = _____

$\frac{1}{4}$ of 45 is _____ 0.25 × 45 = _____ 25 × 45 = _____

26 × 45 = _____ 24 × 45 = _____ 0.24 × 45 = _____

2 Use relationships among the problems to help you solve them.

$\frac{3}{4}$ of 32 is _____ 0.75 × 32 = _____ 75 × 32 = _____

74 × 32 = _____ 76 × 32 = _____ 0.76 × 32 = _____

$\frac{1}{4}$ of 33 is _____ 0.75 × 33 = _____ 75 × 33 = _____

74 × 33 = _____ 76 × 33 = _____ 0.76 × 33 = _____

3 **CHALLENGE** Use the answers to the problems above to help solve some of those below.

76 × 48 = _____ 24 × 96 = _____ 0.74 × 32 = _____

25 × 9 = _____ 75 × 37 = _____ 76 × 112 = _____

 © The Math Learning Center | mathlearningcenter.org

NAME | DATE

Making Cupcakes

1 A fancy cupcake costs $0.85 to make. Fill in the table to show how much it would cost to make 21 fancy cupcakes.

Note You don't need to use all the boxes in this table or the other one below. Just use as many as you need and leave the rest.

Number of Fancy Cupcakes	1								
Cost	$0.85								

It would cost _____ to make 21 fancy cupcakes.

2 How many fancy cupcakes could you make for $85.85?
Fill in the table to solve the problem.

Number of Fancy Cupcakes	1								
Cost	$0.85								

You could make _____ fancy cupcakes for $85.85.

3 Find 47 × 98, using the most efficient strategy you can. Show your work.

4 Find 987 ÷ 47, using the most efficient strategy you can. Show your work.

 © The Math Learning Center | mathlearningcenter.org

NAME | DATE

Double-Digit Multiplication Sketches page 1 of 2

1

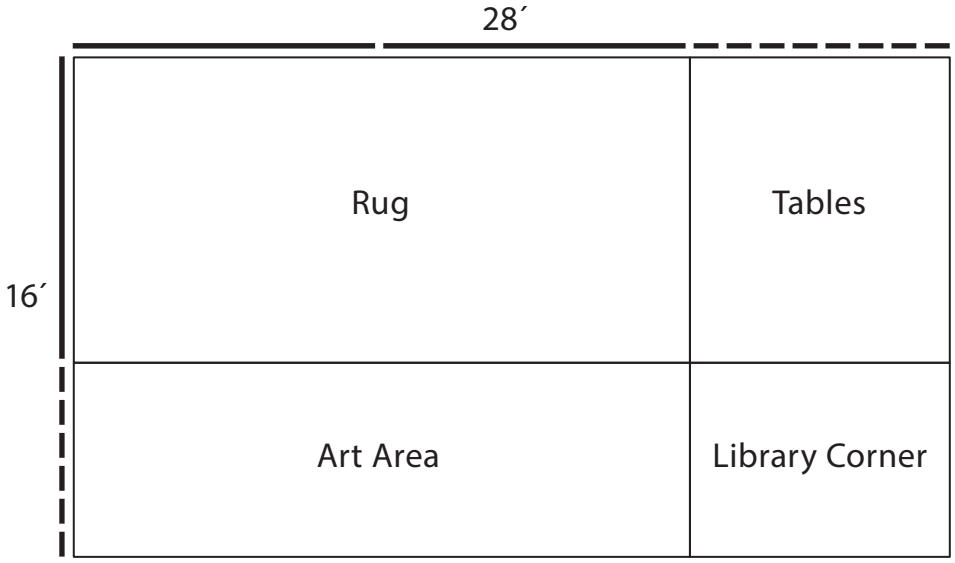

Mrs. Hill's preschool classroom is 16 feet wide and 28 feet long. She is planning to divide it into 4 sections. Here is her plan. Use a multiplication equation to label the area of each section (in square feet).

a What is the total area of the 16-by-28-foot classroom? Show your work.

2 Write the answers.

20	30	50	40	10	60	30
× 30	× 40	× 30	× 20	× 90	× 30	× 30

(continued on next page)

 © The Math Learning Center | mathlearningcenter.org

NAME | DATE

Double-Digit Multiplication Sketches page 2 of 2

3 Sketch an array for each of the frames below. Label each part with a multiplication equation to show its area. Then find the total area of the array.

a

26

13

total area = _____

b

15

14

total area = _____

c

23

17

total area = _____

4 Write the answers.

20	40	50	70	30	60	80
× 9	× 8	× 7	× 4	× 8	× 5	× 8

 © The Math Learning Center | mathlearningcenter.org

Work Place Instructions 4C Beat the Calculator: Multiplication

Each pair of players needs:

- 1 set of Beat the Calculator: Multiplication Cards
- scratch paper and pencils (optional)
- 1 calculator that follows order of operations

Some calculators will not work for this game. You can check a calculator by entering $1 + 3 \times 2 =$. If the answer shown is 7, the calculator will work for this game.

1 Shuffle the cards, lay them face-down, and decide who will use the calculator first.

2 Player 1 turns over a card so both players can see it.

3 Player 1 enters the problem exactly as it is written on the card.
Remember, $\frac{1}{4}$ of 60 means $\frac{1}{4} \times 60$ and can be entered on a calculator as $1 \div 4 \times 60$.
$\frac{3}{5}$ of 50 means $\frac{3}{5} \times 50$ and can be entered on a calculator as $3 \div 5 \times 50$.

4 At the same time, Player 2 evaluates the expression using the most efficient strategy she can think of, either mentally or on paper.

5 The player who gets the correct answer first keeps the card.

6 Players compare answers and share strategies for evaluating the expression.

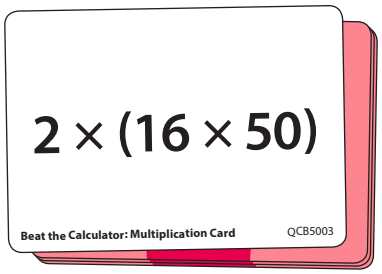

Maria *If you switch the 16 and the 50 inside the parentheses and then move the parentheses, it's $(2 \times 50) \times 16$. That's 1,600.*

Tyrell *You gave the answer of 1,600 faster than I could type it into the calculator!*

7 Players switch roles and draw again.

- This time, Player 2 has the calculator.

8 The player with the most cards at the end wins.

Game Variations

A Players make up their own problems, mix them up, and then choose from those problems.

B Instead of racing the calculator, players race each other.

C Players play cooperatively by drawing a card and discussing their preferred mental strategy.

D Players spread the cards face-down on the table. Each player chooses a different card at the same time and then they race to see who gets the correct answer to their problem first.

 © The Math Learning Center | mathlearningcenter.org

NAME | DATE

More About Quarters

1

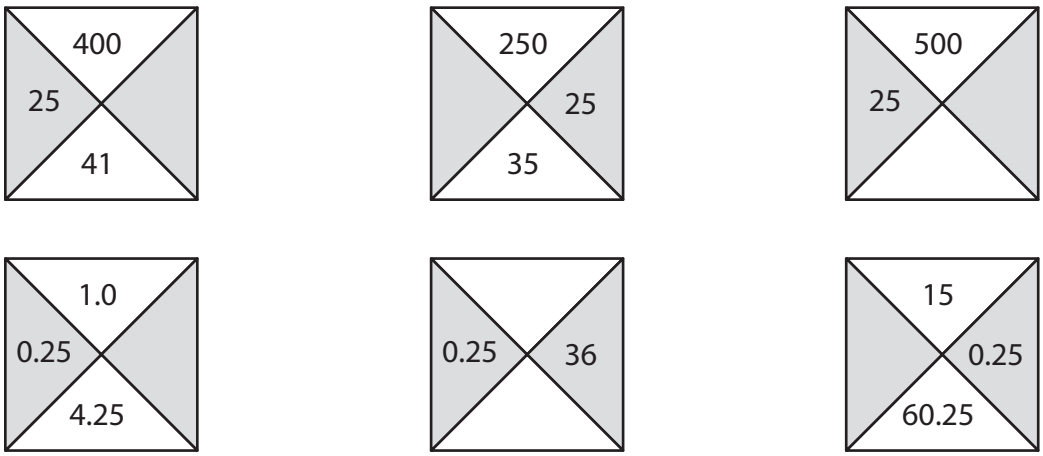

Fill in the blanks to complete each of the box challenge puzzles below. Remember that the number at the top is the *product* of the two numbers in the middle, and the number at the bottom is the *sum* of the two numbers in the middle.

2

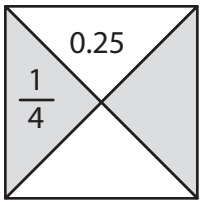

Jami is completing the following box challenge and says that the missing number on the right is 100 and the missing number on the bottom is $100\frac{1}{4}$. Do you agree or disagree? Explain why.

3 Find the product or quotient.

a $30 \times 25 =$

b $750 \div 25 =$

c $7500 \div 25 =$

d $7550 \div 25 =$

4 Tell how you used one of the combinations in problem 3 to help solve another one of the combinations in that problem.

 © The Math Learning Center | mathlearningcenter.org

NAME | DATE

Double-Digit Multiplication page 1 of 2

1 Find the product of each pair of numbers below. Make a labeled sketch to help, or just use numbers. Show all of your work.

ex
$$\begin{array}{r} 35 \\ \times\ 23 \\ \hline \end{array}$$

a
$$\begin{array}{r} 43 \\ \times\ 27 \\ \hline \end{array}$$

b
$$\begin{array}{r} 38 \\ \times\ 28 \\ \hline \end{array}$$

c
$$\begin{array}{r} 36 \\ \times\ 18 \\ \hline \end{array}$$

d
$$\begin{array}{r} 46 \\ \times\ 36 \\ \hline \end{array}$$

 © The Math Learning Center | mathlearningcenter.org

NAME | **DATE**

Double-Digit Multiplication page 2 of 2

2 Solve the story problems below. Make a labeled sketch to help, or just use numbers. Show all of your work.

a Jon works at T-Shirts R Us. Yesterday, he unpacked 36 boxes of new shirts. Each box had 24 shirts in it. How many shirts did he unpack?

b Jon made 27 stacks of long-sleeved T-shirts. He put 18 shirts in each stack. How many shirts did he stack in all?

c **CHALLENGE** Then Jon made 28 stacks of short-sleeved T-shirts. He put 25 shirts in each stack. The store he works for had to pay $3.99 for each shirt. How much did they have to pay for all the shirts Jon stacked?

 © The Math Learning Center | mathlearningcenter.org

NAME | DATE

Reasonable Estimates & Partial Products

1 Circle the most reasonable estimate for each multiplication problem.

a	23 × 21	400	600	4,000	6,000
b	31 × 19	600	700	6,000	7,000
c	312 × 18	600	800	6,000	10,000
d	96 × 33	270	1,000	3,000	27,000

2 Use partial products to solve each problem below. Draw lines between the digits to show which numbers you multiplied.

ex

63
× 21

20 × 60 = 1,200
20 × 3 = 60
1 × 60 = 60
1 × 3 = 3
1,323

a

27
× 46

b

36
× 43

c

29
× 67

d

37
× 59

e

47
× 56

 © The Math Learning Center | mathlearningcenter.org

NAME | DATE

Moving Toward the Standard Algorithm page 1 of 2

How does the standard multiplication algorithm work?

- It goes from bottom to top.
- It goes from right to left.
- It starts with the 1s.

ex

Estimate:	Fill in the area model, but start in the bottom right corner.	List the partial products, and add.
36 × 24	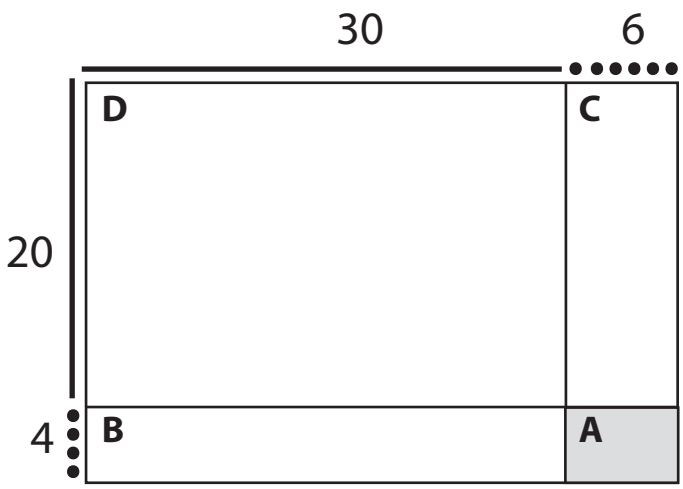	36 × 24 4 × 6 = _____ 4 × 30 = _____ 20 × 6 = _____ 20 × 30 = _____ Total = _____

1 Practice working from bottom to top, right to left.

Estimate:	Fill in the area model, but start in the bottom right corner.	List the partial products, and add.
28 × 26	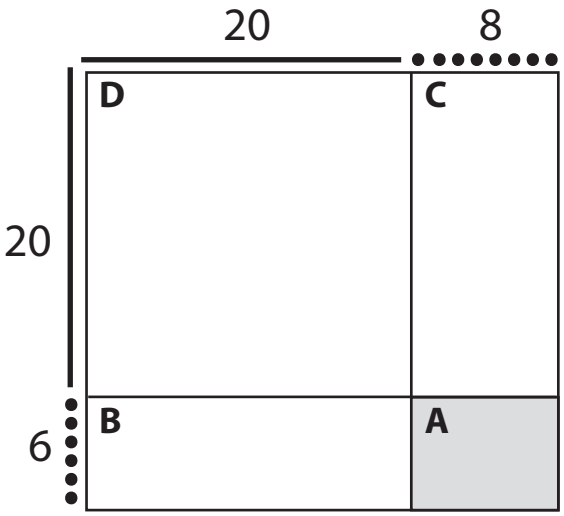	28 × 26 6 × 8 = _____ 6 × 20 = _____ 20 × 8 = _____ 20 × 20 = _____ Total = _____

 © The Math Learning Center | mathlearningcenter.org

NAME | DATE

Moving Toward the Standard Algorithm page 2 of 2

2 Practice again. This time, list the partial products in the third column. Remember to go in order from region A to region D.

Estimate:	Fill in the area model, but start in the bottom right corner.	List the partial products, and add.
29 × 18	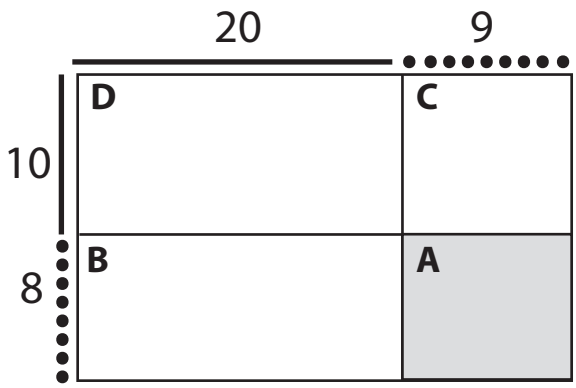	29 × 18 **A** _____ = _____ **B** _____ = _____ **C** _____ = _____ **D** _____ = _____ Total = _____

3 Practice again. This time, you use the frame to help draw in the area model. Then label it, list the partial products, and add. Go in order from region A to region D.

Estimate:	Use the frame to help draw the area model. Then fill it in to find the partial products.	List the partial products, and add.
35 × 27	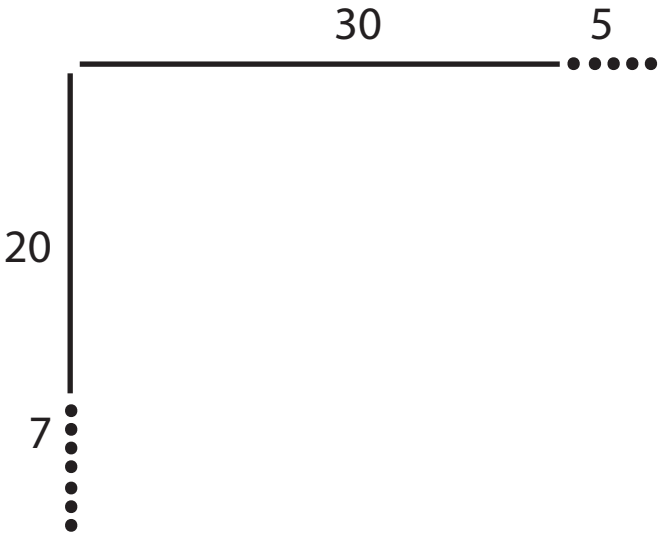	35 × 27 **A** _____ = _____ **B** _____ = _____ **C** _____ = _____ **D** _____ = _____ Total = _____

4 Multiply.

30	40	20	50	80	60
× 40	× 50	× 70	× 50	× 30	× 70

 © The Math Learning Center | mathlearningcenter.org

NAME | DATE

Bottom to Top, Right to Left

1 For each problem below, sketch and label a 4-part area model. Then list the partial products in order from bottom right corner to top left corner, and add them to get the total.

ex 23 × 27 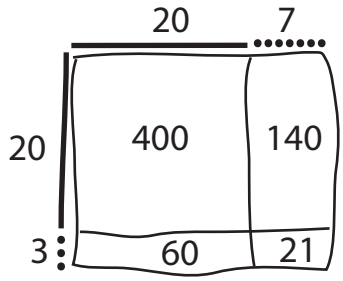	27 × 23 3 × 7 = 21 3 × 20 = 60 20 × 7 = 140 20 × 20 = 400 Total = 621
a 24 × 35	35 × 24 _____ = _____ _____ = _____ _____ = _____ _____ = _____ Total = _____
b 26 × 43	43 × 26 _____ = _____ _____ = _____ _____ = _____ _____ = _____ Total = _____

2 Practice listing and adding the partial products in the same order as you did above, without the labeled sketches.

38	29	65	48
× 43	× 29	× 54	× 37
3 × 8 = 24			
3 × 30 = 90			
40 × 8 = 320			
40 × 30 = 1200			
Total = 1634			

 © The Math Learning Center | mathlearningcenter.org

NAME | **DATE**

Understanding the Standard Algorithm page 1 of 2

Example

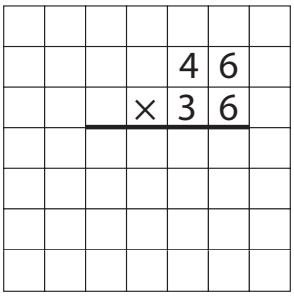

Let's use the standard algorithm first.

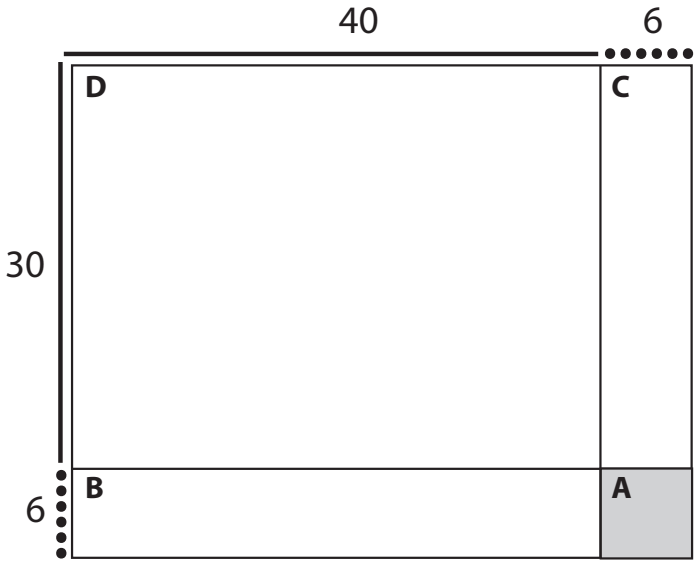

Now let's use a labeled area model and the 4 partial products method to check our work. Remember to work from bottom to top, right to left, starting with region A.

46
× 36

A _____ = _____

B _____ = _____

C _____ = _____

D _____ = _____

Total = _____

1 Can you find the numbers we got by using the sketch and the four partial products method in the standard algorithm? Where are they?

2 What are some things you need to pay attention to when you use the standard multiplication algorithm?

 © The Math Learning Center | mathlearningcenter.org

NAME | DATE

Understanding the Standard Algorithm page 2 of 2

3 Practice on your own. For each problem below:

- Use the standard algorithm to get the answer.
- Then complete the area model for the problem by labeling each region.
- Finally, write out the four partial products and add them to double-check your work with the standard algorithm.

Standard Algorithm	Area Model	Four Partial Products
43 × 38	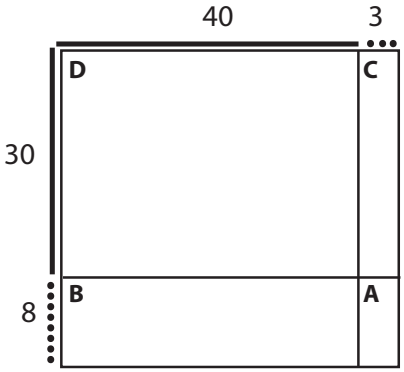	43 × 38 **A** 8 × 3 = _____ **B** 8 × 40 = _____ **C** 30 × 3 = _____ **D** 30 × 40 = _____ Total = _____
35 × 29	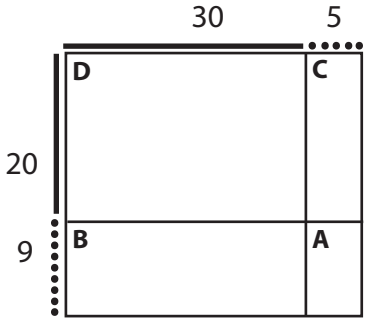	35 × 29 **A** _____ = _____ **B** _____ = _____ **C** _____ = _____ **D** _____ = _____ Total = _____
42 × 37	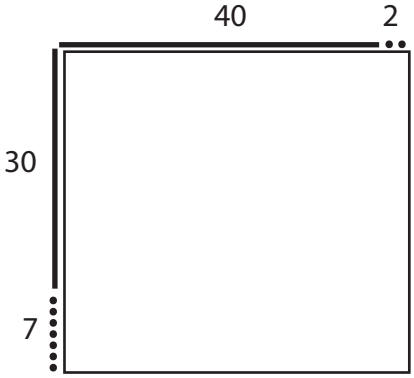	42 × 37 **A** _____ = _____ **B** _____ = _____ **C** _____ = _____ **D** _____ = _____ Total = _____

 © The Math Learning Center | mathlearningcenter.org

NAME | DATE

Al's Practice Sheet

1 For each problem below:

- Use the standard algorithm to get the answer.
- Then complete the area model for the problem by labeling each region.
- Finally, write out the four partial products and add them to double-check your work with the standard algorithm.

Standard Algorithm	Area Model	Four Partial Products
39 × 39	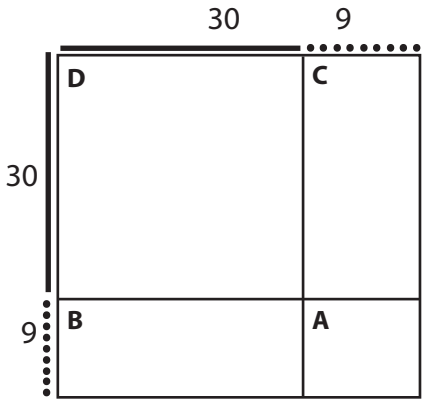	39 × 39 **A** _____ = _____ **B** _____ = _____ **C** _____ = _____ **D** _____ = _____ Total = _____
28 × 28	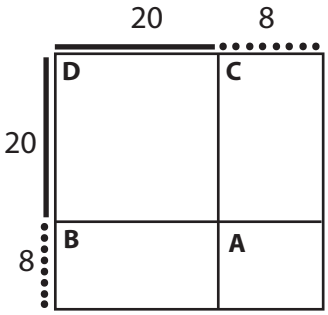	28 × 28 **A** _____ = _____ **B** _____ = _____ **C** _____ = _____ **D** _____ = _____ Total = _____

2 Al is using the standard multiplication algorithm, but he hasn't filled in all the numbers. Help him complete each problem by filling in the gray boxes correctly.

				2		
				3	4	
			×	2	6	
			2	0		
		+	6		0	
				8	4	

				7		
				1	9	
			×	1	8	
					2	
		+	1	9		
			3		2	

				1 ~~4~~		
				5	6	
			×	2	7	
			3	9		
	+	1		2	0	
		1	5	1		

 © The Math Learning Center | mathlearningcenter.org

NAME | DATE

Fill in the Boxes

For each problem below, fill in the boxes using the standard multiplication algorithm. Then double-check your work by listing and adding the partial products.

a 4 56 × 2 1 392 + 1,1 0 1,512	List and add the four partial products for problem a to double-check your work. _____ = _____ _____ = _____ _____ _____ = _____ _____ = _____ _____ Total = _____
b 308 × 7 2, 56	List and add the three partial products for problem b to double-check your work. 7 × 8 = _____ 7 × 0 = _____ _____ 7 × 300 = _____ Total = _____
c 1 445 × 34 , 80 + 13, 5 ,130	List and add all six partial products for problem c to double-check your work. 4 × 5 = _____ 4 × 40 = _____ _____ 4 × 400 = _____ 30 × 5 = _____ 30 × 40 = _____ _____ 30 × 400 = _____ Total = _____

 © The Math Learning Center | mathlearningcenter.org

NAME | DATE

Solving Problems with the Standard Algorithm page 1 of 2

1 For each problem below:

- Use the standard algorithm to solve the problem or fill in the boxes that have been left blank.
- List and add the partial products to double-check your answer.

Note If you want, you can use the partial product method first, and then use the standard algorithm to solve the problem again.

				3	7	
			×	8	6	

37
× 86

6 × 7 = _____
6 × 30 = _____ _____

80 × 7 = _____
80 × 30 = _____ _____

Total = _____

				2		
				5	4	
			×	2	5	
			2		0	
	+	1		8		
		1	3	5	0	

54
× 25

_____ = _____
_____ = _____ _____

_____ = _____
_____ = _____ _____

Total = _____

 © The Math Learning Center | mathlearningcenter.org

NAME | DATE

Solving Problems with the Standard Algorithm page 2 of 2

				4	0	2	
				×	6	3	

402
× 63

3 × 2 = _____
3 × 0 = _____
3 × 400 = _____
_____

60 × 2 = _____
60 × 0 = _____
60 × 400 = _____
_____

Total = _____

					2		
				3	0	6	
				×	4	8	
			2		4	8	
	+		2		4	0	
		1	4	6	8	8	

306
× 48

_____ = _____
_____ = _____
_____ = _____
_____

_____ = _____
_____ = _____
_____ = _____
_____

Total = _____

				6 ~~5~~		
				9	9	
			×	7	6	
			1	9	4	
	+	6		3	0	
		7	5	2	4	

99
× 76

_____ = _____
_____ = _____
_____

_____ = _____
_____ = _____
_____

Total = _____

2 **CHALLENGE** Choose one combination from problem 1 that you could solve more efficiently with a strategy other than the standard algorithm or listing and adding the partial products. How would you solve it? Show your work on a separate sheet.

 © The Math Learning Center | mathlearningcenter.org

NAME | DATE

Alex & the Algorithm

1 Alex is practicing solving problems using the standard algorithm for multiplication. He knows the first step, but then he gets stuck. Finish these problems Alex started.

$$\begin{array}{r} {\scriptstyle 5} \\ 28 \\ \times\ 67 \\ \hline 6 \end{array} \qquad \begin{array}{r} {\scriptstyle 2} \\ 93 \\ \times\ 87 \\ \hline 1 \end{array} \qquad \begin{array}{r} {\scriptstyle 4} \\ 56 \\ \times\ 48 \\ \hline 448 \end{array}$$

2 When using the algorithm, Alex doesn't understand why he needs to write a zero in the ones place of the second partial product.

a Explain to Alex why he needs to do this.

b What would happen if Alex did not place a zero there?

$$\begin{array}{r} {\scriptstyle 1} \\ \cancel{4} \\ 37 \\ \times\ 26 \\ \hline 222 \\ +\ 740 \\ \hline 962 \end{array} \longleftarrow$$

3 Fill in the boxes to complete the problems.

$$\begin{array}{r} 123 \\ \times\quad 56 \\ \hline 7\square 8 \\ +\ \square,1\square 0 \\ \hline \square\square\square\square\square \end{array} \qquad \begin{array}{r} 789 \\ \times\quad 12 \\ \hline 1,5\square 8 \\ +\ 7,\square 9\square \\ \hline \square,468 \end{array}$$

 © The Math Learning Center | mathlearningcenter.org

NAME | DATE

25 × 64

Use each of the strategies below to solve 25 × 64.

$$\begin{array}{r} 25 \\ \times\ 64 \\ \hline \end{array}$$

1 Area Model & Four Partial Products

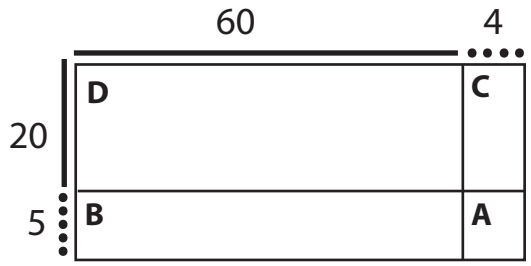

A _____ = _____

B _____ = _____

C _____ = _____

D _____ = _____

Total = _____

2 Doubling & Halving

25 × 64 = _____ × _____ = _____ × _____ = _____

3 Ratio Table

64							
1							

4 Using Quarters

a $64 \times \frac{1}{4}$ = _____

b 64 × 0.25 = _____

c How can you use these results to find 25 × 64?

5 The Standard Multiplication Algorithm

a **Solve the problem.**

				6	4	
			×	2	5	

b Which strategy do you think is best for this combination? Why?

 © The Math Learning Center | mathlearningcenter.org

NAME | DATE

Story Problems page 1 of 3

Solve each problem. Use the standard multiplication algorithm for two problems and any strategy you choose for the rest. Show your work. Explain your choice of strategy.

1 Connor is trying to drive his car less frequently. He started by figuring out how much he drives in a typical year. If Connor drives about 98 miles each week, how much does he drive in one year (52 weeks)?

Solve the problem:

What strategy did you use? Why?

2 Taylor has a cupcake business. She packages cupcakes in cartons that hold 25 cupcakes. The Wildwood School ordered 184 cartons of Taylor's cupcakes. How many cupcakes did the Wildwood School order?

Solve the problem:

What strategy did you use? Why?

(continued on next page)

 © The Math Learning Center | mathlearningcenter.org

NAME | DATE

Story Problems page 2 of 3

3 Victoria signed up for a two-year cell phone plan. She will pay $37.50 a month for 24 months. How much will Victoria have paid at the end of her two-year plan?

Solve the problem:

What strategy did you use? Why?

4 Aaron wants to visit Australia. He found a plane ticket for $2,150. If Aaron saves $86 a week, how many weeks will it take him to save enough money to go to Australia?

Solve the problem:

What strategy did you use? Why?

5 Tina's family drinks about 128 ounces of milk in one week. How many ounces of milk do they drink in 36 weeks?

Solve the problem:

What strategy did you use? Why?

(continued on next page)

 © The Math Learning Center | mathlearningcenter.org

NAME | DATE

Story Problems page 3 of 3

6 Max is building a cage for his ducks. The base of the cage is 208 square feet. If one side is 13 feet, how long is the other side? The cage is a rectangular prism.

Solve the problem:

What strategy did you use? Why?

7 Zoe is saving money to go on a trip to Mexico. She earns $16.75 for mowing the lawn. If Zoe mows the lawn 28 times, how much money will she earn?

Solve the problem:

What strategy did you use? Why?

8 Briana is making a box for her art supplies. The box has a base of 176 square inches. The height of the box is 26 inches. What is the volume of the box?

Solve the problem:

What strategy did you use? Why?

 © The Math Learning Center | mathlearningcenter.org

NAME | DATE

Leah's Problems

1 Leah needs to solve the three problems below. She has to use the standard algorithm for multiplication at least once. For each problem, decide which strategy Leah should use and then solve the problem.

541	58	199
× 32	× 25	× 65

Strategy	Strategy	Strategy

2 Leah solved 302 × 67 by multiplying 300 by 60 and 2 by 7 and adding those products together. Did she get the right answer? Why or why not?

Review

3 What is $\frac{3}{4}$ of 96?

4 What is $\frac{4}{5}$ of 80?

5 What is $\frac{2}{3}$ of 45?

 © The Math Learning Center | mathlearningcenter.org

NAME | DATE

Which Estimate Makes the Most Sense?

1 For problems a–d, circle the estimate that makes the most sense. Explain why you chose the estimate you did.

a 29 ÷ 4

5	6	7	8

Why?

b 57 ÷ 9

6	7	8	9

Why?

c 108 ÷ 10

9	10	11	12

Why?

d 147 ÷ 12

9	10	11	12

Why?

2 **CHALLENGE** In the two boxes below, make up your own division estimation problems to share with a classmate.

a

Division Problem

Why?

○ _____
○ _____
○ _____
○ _____

b

Division Problem

Why?

○ _____
○ _____
○ _____
○ _____

 © The Math Learning Center | mathlearningcenter.org

Work Place Instructions 4D Estimate & Check

Each pair of players needs:

- a 4D Estimate & Check Record Sheet to share
- 1 deck of Estimate & Check Cards
- 1 die marked 1–6
- pencils

1 Players shuffle the deck of cards and place them in a stack, face-down, between them. Then they roll the die to determine which of them gets to start.

2

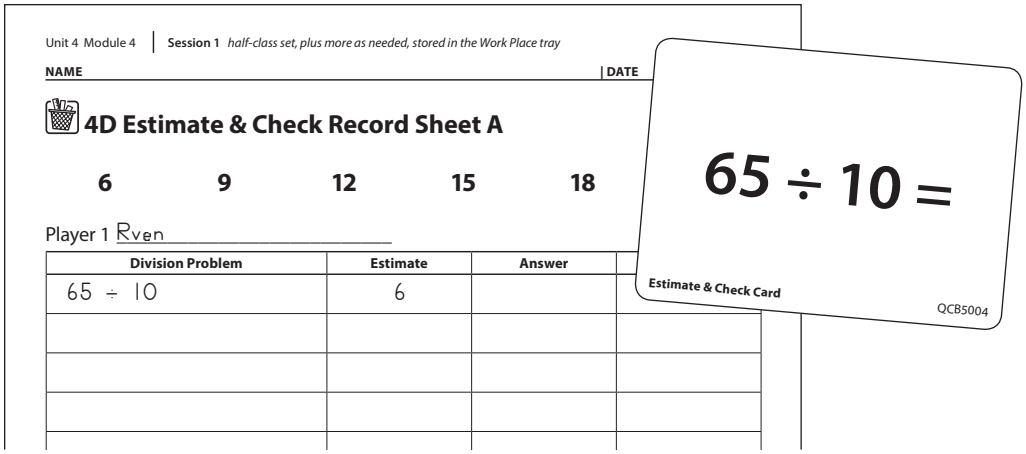

Player 1 takes the first card from the top of the stack and writes the division problem in the first box on his part of the record sheet. The player chooses the best estimate from the six numbers at the top of the sheet and explains his thinking to the other player.

Raven *I got 65 ÷ 10. I think the best estimate is 6 because 10 × 6 is 60, and the next number on the estimate list is 9, which is way too big because 9 × 10 is 90.*

3 Player 2 takes the next card from the top of the stack and follows the instructions in step 2.

4 Both players use a calculator to find the exact answers to their problems and record those answers on their part of the record sheet. Then they record the differences between their estimates and the answers. They put their cards they just used at the bottom of the stack.

5 Players repeat steps 2–4 until each has taken 5 turns. Then they each add up all the differences between their estimates and the actual answers. The player with the lower score wins.

Game Variations

A Develop a new set of cards that can be used with the two record sheets.

 © The Math Learning Center | mathlearningcenter.org

NAME | DATE

2- by 3-Digit Multiplication

1 Solve each problem below using the traditional (standard) multiplication algorithm.

785	804	653
× 39	× 26	× 98

2 Choose one problem above that you could solve easily with a different strategy. Explain which strategy you would use and why.

3 Fill in the boxes.

67	49
× 76	× 27
4 2	4 3
+ 4, 9	+ 8
	,3 3

Review

4 Claudia says that 17 × 80 is the same as 17 × 8 × 10. Do you agree or disagree? Explain.

5 Andre says that 4 × 27 is the same as 4 × 3 × 9. Do you agree or disagree? Explain.

 © The Math Learning Center | mathlearningcenter.org

NAME | DATE

Story Problem Paper

Division Combination: _____ Story Problem to Match: Answer: _____	**Ratio Table**

Figuring Box

 © The Math Learning Center | mathlearningcenter.org

NAME | DATE

Division on a Base Ten Grid

1 Complete the following multiplication problems.

14	14	14	14	14	14
× 2	× 3	× 10	× 5	× 20	× 30

2 Solve the following division problems. Use the multiplication problems above and the grids to help.

a 322 ÷ 14 = _____

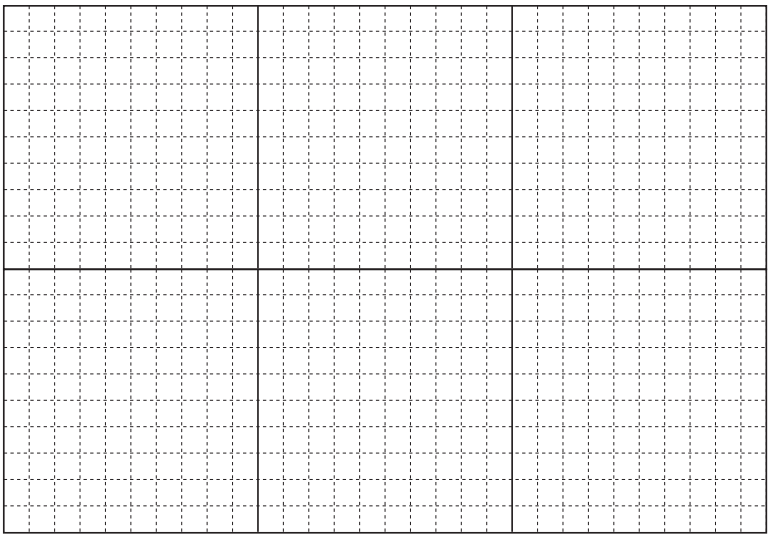

b 238 ÷ 14 = _____

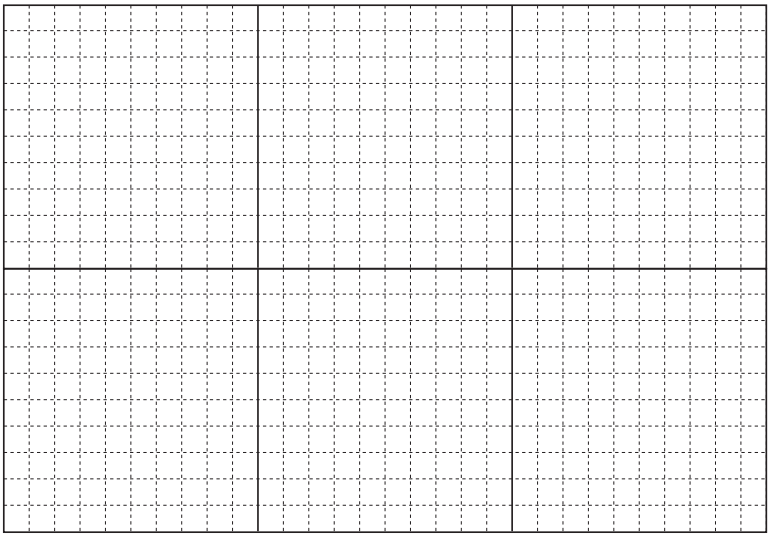

 © The Math Learning Center | mathlearningcenter.org

NAME | DATE

Water Conservation page 1 of 2

Do you want to help conserve water? Here are some water-saving tips. Be sure to show all of your work for each of these problems.

1

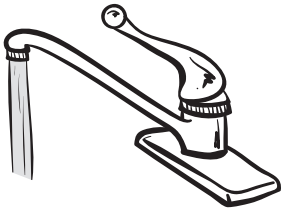

If you leave the faucet running while you take a 5-minute shower, you use about 400 cups of water. How many gallons is that?

Ratio Table

Gallons							
Cups							

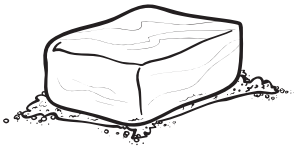

a If you get wet, turn off the water to soap up, and turn the water back on to rinse off, you only use about about 64 cups of water. How many gallons is that?

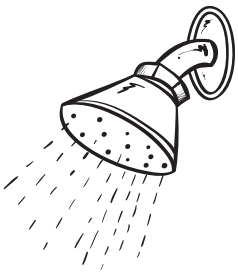

b If you take a shower every day and use the method described in part a above, how many gallons of water can you save in a day? How many gallons of water can you save in a week?

 © The Math Learning Center | mathlearningcenter.org

NAME | DATE

Water Conservation page 2 of 2

2

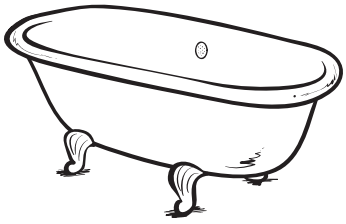

If you fill the bathtub all the way, it takes about 576 cups of water. How many gallons is that?

a If you fill the bathtub just enough to wash yourself, it takes about 144 cups of water. How many gallons is that?

b If you take a bath 3 times a week and use the second method described above, how many gallons of water can you save in a week? How many gallons of water can you save in a month?

 © The Math Learning Center | mathlearningcenter.org

NAME | DATE

Water Conservation Challenge

1

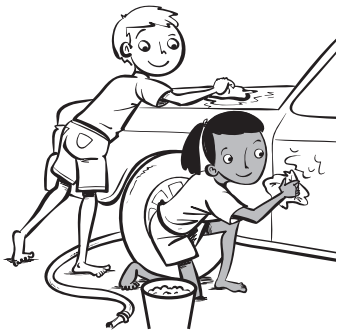

If you leave the hose running the whole time you wash a car, it takes about 4,800 cups of water. If you fill a bucket, wash the car, and then rinse it with the hose, it takes about 240 cups of water. How many gallons of water can you save by using a bucket and hose instead of leaving the water running?

2

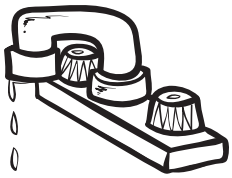

Mr. Mugwamp has a leaky faucet. It leaks 2 drops of water every second. If there are 3,840 drops of water in a cup, how many gallons of water will be wasted in a single day (24 hours)?

 © The Math Learning Center | mathlearningcenter.org

NAME | DATE

Division with Tables & Sketches

1 Fill in the ratio table for 19.

Number of Groups	1	2	10	5	20	15		
Total	19							

2 Solve the two division problems using the ratio table above and sketches to help. You can add to the ratio table if you want to.

ex 304 ÷ 19 = 16 **a** 608 ÷ 19 = _____ **b** 456 ÷ 19 = _____

Computation	**Computation**	**Computation**
1 5 10] 16 19 ⟌ 304 − 190 114 − 95 19 − 19 0		
Sketch	**Sketch**	**Sketch**
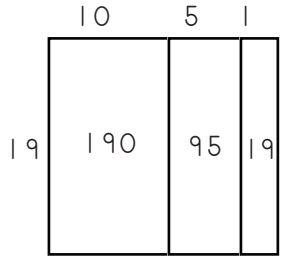		

3 Use the standard multiplication algorithm to solve the problems below. Show your work.

84	79	86	92
× 36	× 26	× 32	× 37

 © The Math Learning Center | mathlearningcenter.org

Work Place Instructions 4E Lowest Remainder Wins

Each pair of players needs:

- a 4E Lowest Remainder Wins Record Sheet for each player
- a clear spinner overlay
- 1 die marked 0–5
- 2 dice marked 1–6

1 Players roll one of the dice to decide who goes first. Player 1 then spins the spinner to get the first divisor for both players.

2 Both players start a ratio table for that divisor in the Round 1 box on their record sheet and fill in the table for 1 and 10 groups of the divisor.

Players can add more entries to their ratio tables if they need them while they are playing.

3

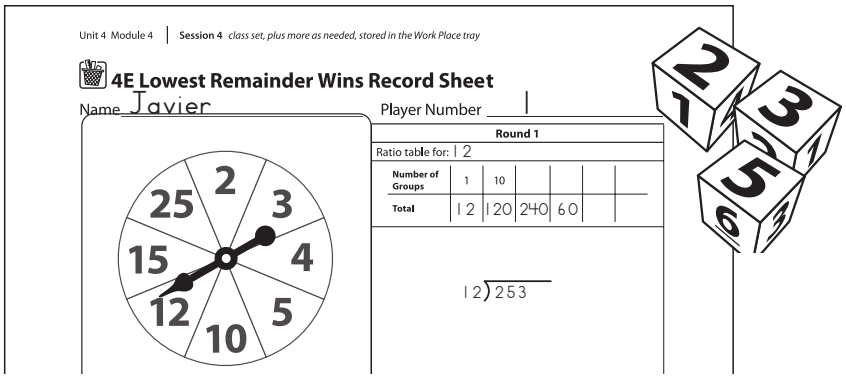

Each player takes a turn to roll the 3 dice one time and then arranges the digits any way he or she likes to make a dividend.

Players each try to make a 3-digit number that won't leave a remainder when it's divided by the divisor. If they can't do that, they try to make a number that will leave a very small remainder. Players can add entries to their ratio tables to help them decide how to arrange the digits if they like.

4 Both players record their division problem on their own record sheet and do the division.

Players can continue to add any useful entries to their ratio tables to help as they go along.

5 When both players have finished their division problems, they explain their work to each other. When they both agree that the other's work is correct, they enter their score and that of the other player's at the bottom of their record sheet.

A player gets 0 points if she had no remainder. Otherwise, the player gets the number of points that matches her remainder.

6 Players play two more rounds of the game and then add up their scores at the bottom of the sheet to find their total. The player with the lower score wins.

Game Variations

A Use 2 dice numbered 4–9 instead of the 3 dice on the materials list.

B Use the challenge record sheets instead of the regular record sheets for this game. The challenge sheets have a spinner with higher divisors.

C Use 2 dice marked 4–9 and one die marked 1–6 to get higher dividends.

D Use 2 dice marked 4–9 and 2 dice marked 1–6 to get 4-digit dividends.

 © The Math Learning Center | mathlearningcenter.org

NAME | DATE

Divisibility Rules

It's easy to tell if a small number like 12 is divisible by another number. With bigger numbers, like 435, it can be harder to tell. You already know how to tell if a number is divisible by 2, 5, or 10. There are also rules that can help you tell if any number is divisible by 3, 6, or 9.

Rule	Example
A number is divisible by 3 if the sum of its digits is divisible by 3.	957 is divisible by 3 because 9 + 5 + 7 = 21, and 21 is divisible by 3. (21 ÷ 3 = 7)
A number is divisible by 6 if it is divisible by 3 (see above) and it is divisible by 2 (has a 0, 2, 4, 6, or 8 in the ones place).	786 is divisible by 6 because 7 + 8 + 6 = 21, and 21 is divisible by 3. (21 ÷ 3 = 7) 786 also ends in 6, which means it is even (divisible by 2).
A number is divisible by 9 if the sum of its digits is divisible by 9.	837 is divisible by 9 because 8 + 3 + 7 = 18, and 18 is divisible by 9.

1 Use the chart below to help you figure out if the numbers are divisible by 3, 6, or 9. In the last column, you don't have to list all the factors of the number. Just list any other numbers you know for sure that the number is divisible by.

Number	Sum of the Digits	Divisible by 3?	Divisible by 6?	Divisible by 9?	Also Divisible by:
ex 495	4 + 9 + 5 = 18	ys	no	ys	5
a 987					
b 540					
c 762					
d 747					
e 570					
f 645					
g 792					

 © The Math Learning Center | mathlearningcenter.org

NAME | DATE

Multiplication Problems & Mazes

1 Complete the multiplication problems below. Use problems you have already solved to help solve other ones.

a
18 × 2 = _____
18 × 3 = _____
18 × 10 = _____
18 × 5 = _____

b
23 × 2 = _____
23 × 3 = _____
23 × 10 = _____
23 × 5 = _____

c
34 × 2 = _____
34 × 3 = _____
34 × 10 = _____
34 × 5 = _____

2 Use the problems above to write three more combinations for each number. Show as much work as you need to find each product.

a
18 × _____ = _____
18 × _____ = _____
18 × _____ = _____

b
23 × _____ = _____
23 × _____ = _____
23 × _____ = _____

c
34 × _____ = _____
34 × _____ = _____
34 × _____ = _____

3 Use multiplication and division to find the secret path through each maze. The starting and ending points are marked for you. You can only move one space up, down, over, or diagonally each time. Write four equations to explain the path through the maze.

ex

	20	60	3
end	3	9	180
start	36	4	20

36 ÷ 4 = 9
9 × 20 = 180
180 ÷ 3 = 60
60 ÷ 20 = 3

a

			start
	4	60	240
end	5	30	120
	4	20	6

b

end	start	
5	420	6
6	70	40
30	8	240

 © The Math Learning Center | mathlearningcenter.org

NAME | DATE

Mike's Measurements

Mike is moving to a new house. He is measuring his furniture to see which items will fit in his new room. Help Mike determine the measurements of his furniture.

1 Mike's bed has a base of 192 cm by 96 cm. What is the perimeter of the base of Mike's bed in meters? Show your work.

2 Mike's wooden storage box is 25 inches by 36 inches by 39 inches. What is the volume of Mike's box? Show your work.

3 Mike's room is rectangular. One wall of Mike's new room is 3.96 meters long.

a How long is this wall in centimeters?

b How long is this wall in millimeters?

4 Another wall in Mike's room is 2.51 meters long.

a How long is this wall in centimeters?

b How long is this wall in millimeters?

5 What is the area of Mike's room in square centimeters? Show your work.

 © The Math Learning Center | mathlearningcenter.org

NAME | DATE

Work Place Instructions 5A Target One Fractions

Each pair of partners needs:

- 2 Target One Fractions Record Sheets
- 1 deck of Number Cards, with the 0s, 7s, 9s, and wild cards removed
- math journals

1 Players shuffle the deck of cards and decide who will be the dealer. The dealer gives 5 cards to each player.

2

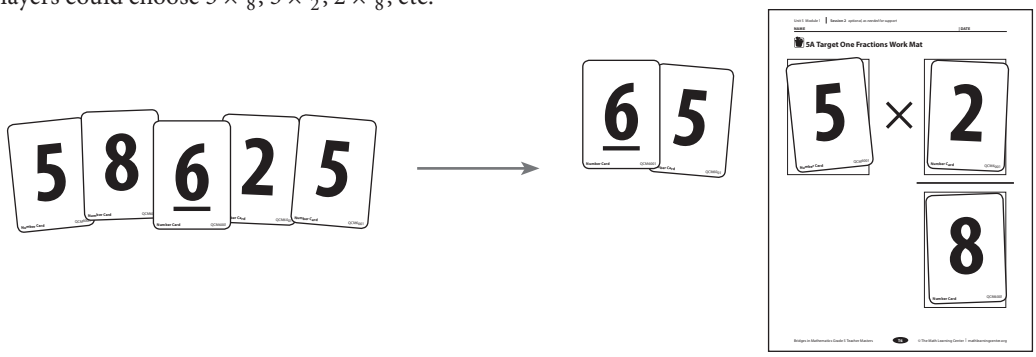

Player 1 chooses three cards to make a whole number and a fraction that will result in a product that is as close to 1 as possible. Each card is only used once.

For the fraction, one card is the numerator and the other is the denominator. For example, if the cards 2, 5, and 8 are used, players could choose $5 \times \frac{2}{8}$, $5 \times \frac{8}{2}$, $2 \times \frac{5}{8}$, etc.

Player 1 *OK, I got two 5s, a 2, a 6, and an 8. Hmm… I think I'm going to use one of the 5s as my whole number, and the 2 and the 8 for the fraction, like this.*

3 Player 1 multiplies the two numbers and shows her work in her math journal. Then players discuss how to multiply the two numbers.

Player 1 *I think that $5 \times \frac{2}{8}$ is $\frac{10}{8}$ which is $1\frac{2}{8}$, and that's the same as $1\frac{1}{4}$.*

Player 2 *I thought of it as $5 \times \frac{2}{8} = 5 \times \frac{1}{4}$, so it's $\frac{5}{4}$. That's also $1\frac{1}{4}$.*

4 Player 1 writes an equation to represent her work on her record sheet.

5 Player 1 figures her score by finding the difference between the product and 1. Both Player 1 and Player 2 both record Player 1's score on their record sheets.

A product of $1\frac{1}{4}$ has a score of $\frac{1}{4}$. A product of $\frac{7}{8}$ has a score of $\frac{1}{8}$. A product of 1 has a score of 0.

At the end of each turn, players keep the 2 cards they did not use. The dealer passes out 3 new cards to each player, so each player has a total of 5 cards to begin the next round.

6 Player 2 takes a turn. Players continue to take turns until they have played 5 rounds of the game.

7 Players add the scores of all 5 rounds. The lower total score wins.

Game Variations

A Include the wild cards in the deck. A wild card can be any numeral 1–6. Players put a star above the number made from a wild card in the equation on their record sheets.

B Products below 1 get a positive score. Products above 1 get a negative score. Players add those scores together and the final score closest to 0 wins.

For example, a product of $\frac{7}{8}$ would be scored as $+\frac{1}{8}$, and a product of $1\frac{1}{4}$ would be scored as $-\frac{1}{4}$.

C Players play Target Two Fractions, trying to get as close as possible to 2 instead of 1.

 © The Math Learning Center | mathlearningcenter.org

NAME | DATE

Target One Fractions

In Target One Fractions, players choose 3 numbers to create a whole number and a fraction that have a product close to 1. Their score is the difference between their product and 1.

1 Claudia is playing Target One Fractions. She has these cards: 2, 3, 5, 5, 8. Help Claudia by choosing 3 cards and writing an equation she will solve.

2 Ernesto is playing Target One Fractions. He chose these cards: 2, 3, 8. He made the problem $8 \times \frac{2}{3}$.

a What is $8 \times \frac{2}{3}$? Show your work.

b What is Ernesto's score? _____

c How else could you arrange the numbers?

d What would your product be? Show your work.

e What is your score? _____

f What is the difference between your score and Ernesto's? Show your work.

 © The Math Learning Center | mathlearningcenter.org

NAME | DATE

A Fraction of a Whole page 1 of 2

Use numbers and labeled sketches to solve the problems on this page. Show your work.

1 Nathan participated in a 5K (5 kilometer) race. He walked $\frac{1}{4}$ of the way, jogged $\frac{3}{5}$ of the way, and ran $\frac{3}{20}$ of the way.

a How many kilometers did Nathan walk?

b How many meters did Nathan walk?

c How many kilometers did Nathan jog?

d How many meters did Nathan jog?

e How far in kilometers did Nathan run?

f How many meters did Nathan run?

2 Deja's bedroom is 9 square meters. She just got a new rug that covers $\frac{3}{5}$ of her bedroom floor. How big is Deja's new rug?

(continued on next page)

 © The Math Learning Center | mathlearningcenter.org

NAME | DATE

A Fraction of a Whole page 2 of 2

3 Write a story problem for $\frac{2}{3} \times 4$. Then solve your own problem.

4 Solve the following combinations. Show your work for each.
Hint: Use one or more of the strategies on the chart you made with your classmates.

$3 \times \frac{3}{4} =$ _____ $6 \times \frac{2}{5} =$ _____ $8 \times \frac{2}{3} =$ _____

5 Fill in the blanks.

$\frac{1}{4} \times$ _____ $= 9$ $\frac{2}{4} \times$ _____ $= 9$ $\frac{3}{4} \times$ _____ $= 9$ $\frac{4}{4} \times$ _____ $= 9$

Find and describe at least one pattern in the 4 combinations above.

6 Fill in the blanks.

$\frac{1}{5} \times$ _____ $= 15$ $\frac{1}{5} \times$ _____ $= 30$ $\frac{1}{5} \times$ _____ $= 60$ $\frac{1}{5} \times$ _____ $= 120$

Find and describe at least one pattern in the 4 combinations above.

7 **CHALLENGE** Fill in the blanks.

$\frac{5}{4} \times$ _____ $= 10$ $\frac{8}{4} \times$ _____ $= 9$ $\frac{3}{5} \times$ _____ $= 30$ $\frac{4}{5} \times$ _____ $= 60$

 © The Math Learning Center | mathlearningcenter.org

NAME | DATE

Fractions of Wholes

1 Find the product.

a $\frac{1}{4}$ of 7 = _____

b $\frac{1}{5} \times 25$ = _____

c $\frac{1}{3}$ of 36 _____

d $\frac{3}{4}$ of 7 = _____

e $\frac{4}{5} \times 25$ = _____

f $\frac{2}{3} \times 36$ _____

2 True or False?

a $\frac{3}{4} \times 11 = 8\frac{1}{4}$ **T F**

b $\frac{3}{5}$ of 20 = 15 **T F**

c $\frac{2}{5}$ of 30 = 18 **T F**

d $16 \times \frac{1}{5} = \frac{16}{5}$ **T F**

e $\frac{2}{6} \times 21 = 7$ **T F**

f $24 \times \frac{2}{3} = \frac{48}{3}$ **T F**

3 Madeline read $\frac{2}{3}$ of her favorite book on the car ride to her grandparents' house. If the book had 225 pages, how many pages of the book has she read?

4 Theo entered a race that required him to ride his bike 54 kilometers and run $\frac{1}{6}$ as far as he bikes.

a How many kilometers will Theo run?

b How many meters will he run?

 © The Math Learning Center | mathlearningcenter.org

NAME | DATE

Thinking About Strategy

1 Anna is playing Target One Fractions. She has these cards: 4, 3, 6, 4, 2.

a What three cards should she choose to make a whole number and fraction whose product is close to 1?

b Write an equation for the problem Anna will solve.

c Solve the problem.

d What is Anna's score for this round?

2 Multiply.
Hint: Use one of the strategies on the class poster from today's session.

$\frac{3}{5} \times 4 =$ _____ $\frac{4}{5} \times 3 =$ _____ $\frac{4}{5} \times 16 =$ _____

3 **CHALLENGE** Morgan thought she would be able to sell 75 plants for the school fundraiser. So far, she has sold $\frac{2}{3}$ of her goal. Morgan's friend Billy has sold $\frac{4}{5}$ of his goal of 60 plants.

a Make a prediction: which of the two students has sold more plants?

b How many plants has each student sold? Show your work.

 © The Math Learning Center | mathlearningcenter.org

NAME | DATE

Ryan's Baseball Cards

1 Ryan has 48 baseball cards. He gives some of them away to his friends. Help Ryan figure out how many cards each of his friends will get. Show your work.

a If Ryan gives $\frac{1}{4}$ of his 48 cards to Anna, how many cards does he give Anna?

b If Ryan gives $\frac{3}{8}$ of his 48 cards to Josiah, how many cards does he give Josiah?

c If Ryan gives $\frac{2}{6}$ of his 48 cards to Max, how many cards does he give Max?

d How many cards does Ryan have left? What fraction of his original 48 cards is this?

2 Solve the problems below.

$\frac{2}{3} + \frac{5}{6} =$ _____

$1\frac{1}{3} - \frac{7}{8} =$ _____

$1\frac{4}{5} + 1\frac{3}{10} =$ _____

$16 \times \frac{7}{8} =$ _____

$\frac{4}{5} \times 24 =$ _____

$27 \times \frac{4}{9} =$ _____

$16\frac{1}{8} - 15\frac{3}{5} =$ _____

$208\frac{4}{7} + 201\frac{3}{4} =$ _____

$20\frac{1}{6} - 15\frac{3}{5} =$ _____

 © The Math Learning Center | mathlearningcenter.org

NAME | DATE

More Geoboard Perimeters

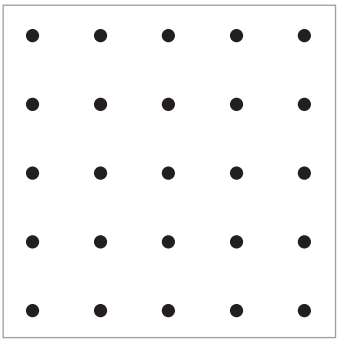

P = _____ linear units

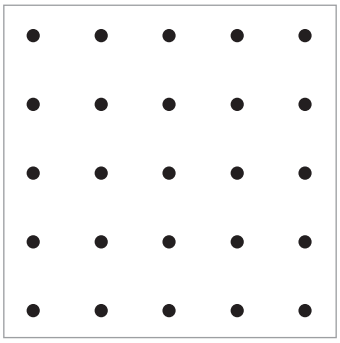

P = _____ linear units

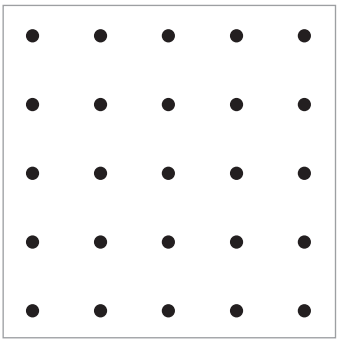

P = _____ linear units

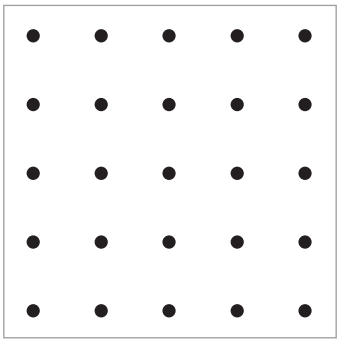

P = _____ linear units

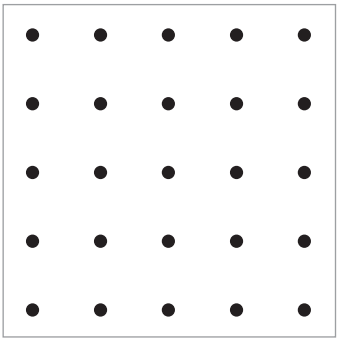

P = _____ linear units

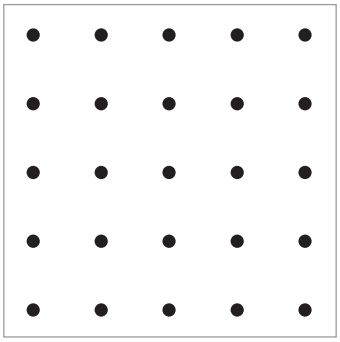

P = _____ linear units

 © The Math Learning Center | mathlearningcenter.org

NAME | DATE

More Geoboard Perimeters, Challenge

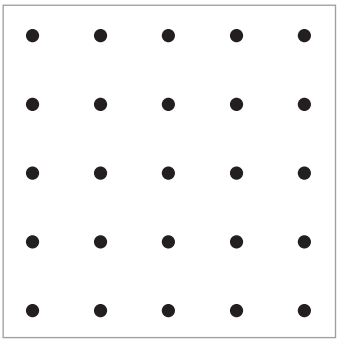

P = _____ linear units

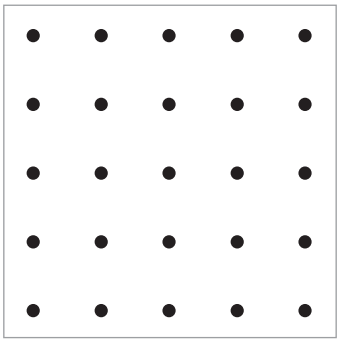

P = _____ linear units

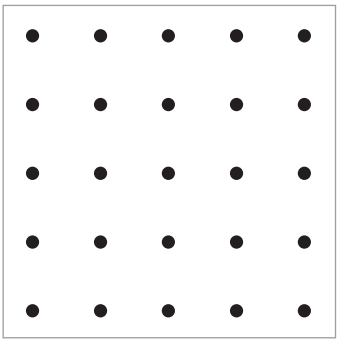

P = _____ linear units

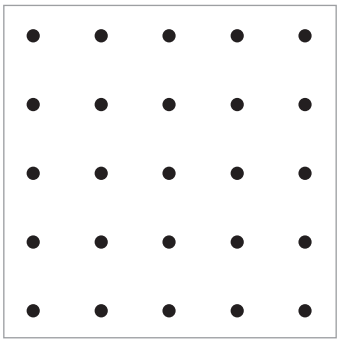

P = _____ linear units

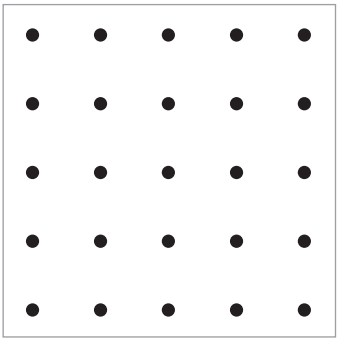

P = _____ linear units

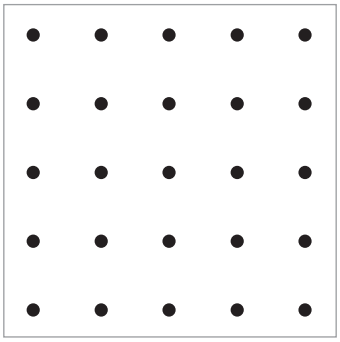

P = _____ linear units

 © The Math Learning Center | mathlearningcenter.org

NAME | DATE

Reviewing the Standard Algorithm for Multiplication

1 Solve these multiplication problems.

80	80	80	600	600	600
× 60	× 70	× 80	× 10	× 20	× 30

2 Solve these multiplication problems using the ***standard algorithm***. Use the answers above to make sure your answers are reasonable.

ex

21
~~52~~
~~77~~
184
× 36
1,104
+ 5,520
6,624

a

78
× 76

b

80
× 72

c

78
× 59

d

587
× 13

e

602
× 26

 © The Math Learning Center | mathlearningcenter.org

NAME | **DATE**

Fraction Multiplication Grids

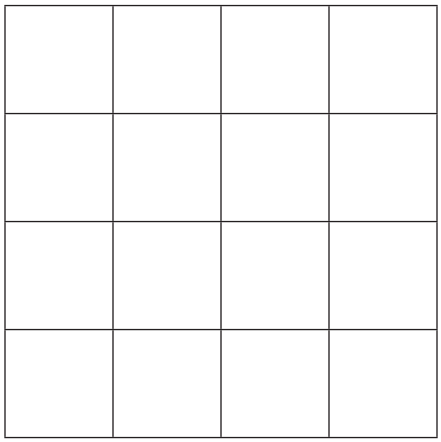

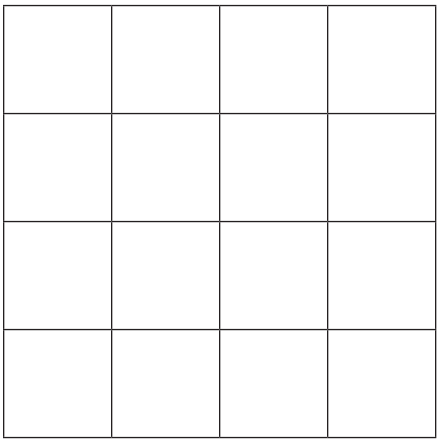

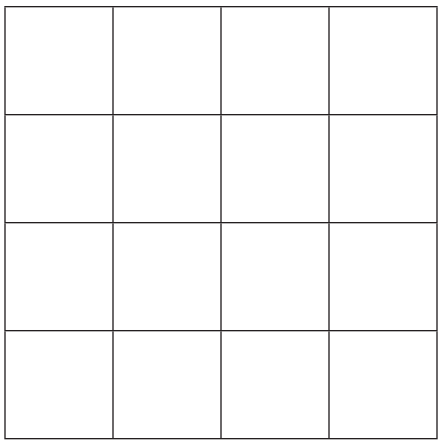

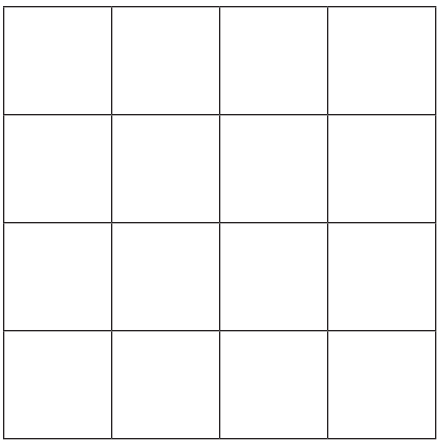

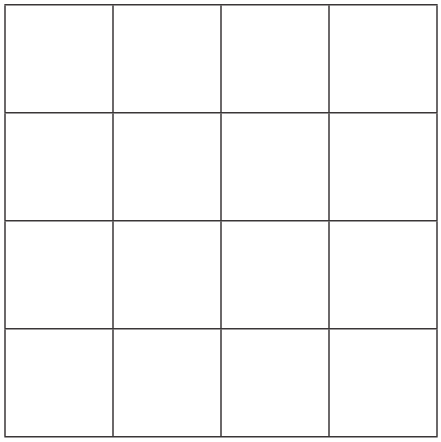

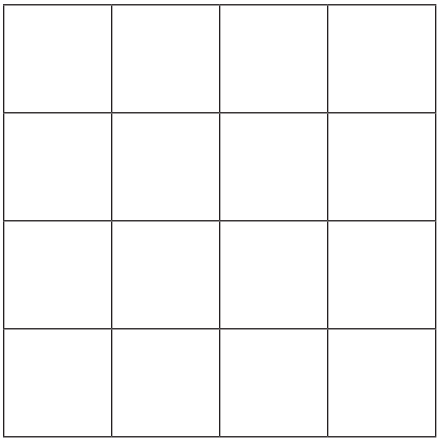

 © The Math Learning Center | mathlearningcenter.org

NAME | DATE

Simplifying Fractions

1 Write all the factors of each number below. Try to think of the factors in pairs.

2 1, 2	4	8
3	6	12

2 You can simplify a fraction by dividing the numerator and the denominator by the same number. If you divide the numerator and denominator by the largest factor they have in common (the greatest common factor), you can show the fraction in its simplest form. Look carefully at the example below. Then fill in the rest of the table.

Fraction	Factors of the Numerator (top number)	Factors of the Denominator (bottom number)	Greatest Common Factor	Divide to get the simplest form.	Picture and Equation
ex $\frac{4}{12}$	1, 2, 4	1, 2, 3, 4, 6, 12	4	$\frac{4 \div 4}{12 \div 4} = \frac{1}{3}$	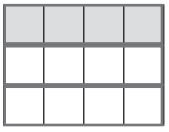 $\frac{4}{12} = \frac{1}{3}$
a $\frac{4}{6}$					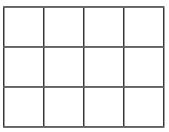 $\frac{4}{6} =$
b $\frac{3}{12}$					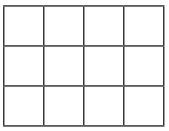 $\frac{3}{12} =$

 © The Math Learning Center | mathlearningcenter.org

NAME | DATE

Area of the Addition Key

1

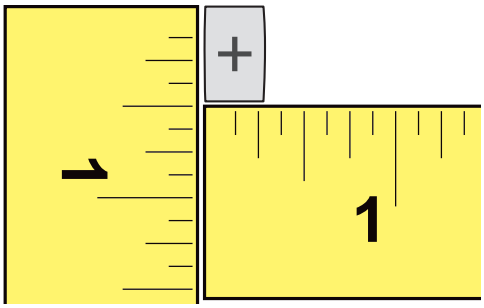

Julissa measured the + key on her calculator. It was $\frac{1}{2}$ inch tall and $\frac{1}{4}$ inch wide. What is the area of the + key?

a Use your geoboard to make a model of the key. In the model, the total area of the geoboard represents 1 square inch, so each side would be exactly 1 inch long.

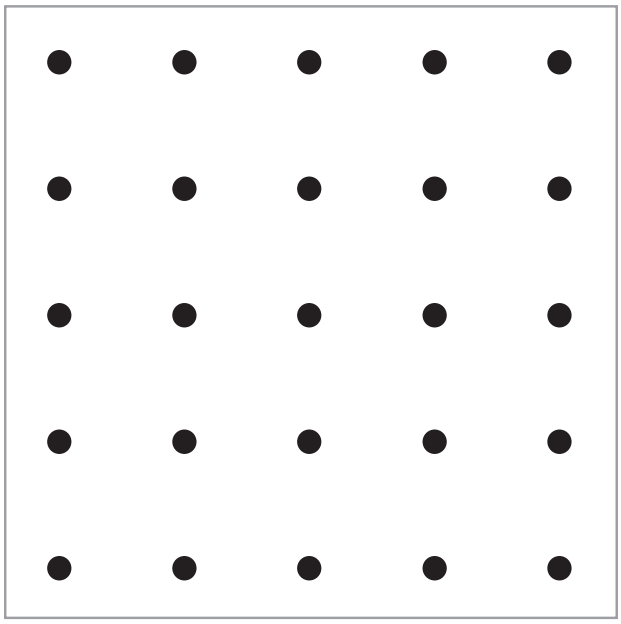

b Draw a sketch of the geoboard model of the key here. Label the dimensions and area of the key.

c Write an equation to show the dimensions and area of the + key on Julissa's calculator.

 © The Math Learning Center | mathlearningcenter.org

NAME | DATE

Multiplying Fractions with the Area Model page 1 of 2

1 For each problem, make a sketch, label the dimensions and area, and write an equation.

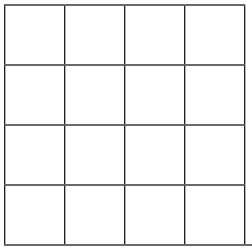

a There was a price tag on Isabel's new book that was $\frac{1}{4}$ inch wide and $\frac{3}{4}$ inch long. What was the area of the price tag?

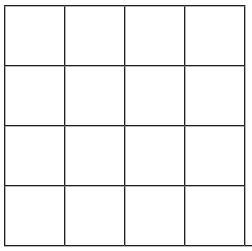

b Tomas's teacher has little stickers she likes to give out when her students have had a good day. Each sticker is $\frac{1}{2}$ inch wide and $\frac{1}{2}$ inch tall. What is the area of each sticker?

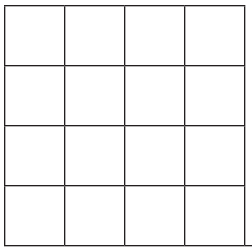

c There is a special holiday stamp that measures $\frac{3}{4}$ inch by $\frac{1}{2}$ inch. What is the area of the stamp?

(continued on next page)

 © The Math Learning Center | mathlearningcenter.org

NAME | **DATE**

Multiplying Fractions with the Area Model page 2 of 2

2 For each multiplication problem, draw an array, label the dimensions and area, and write an equation.

a $\frac{1}{2} \times \frac{1}{8}$

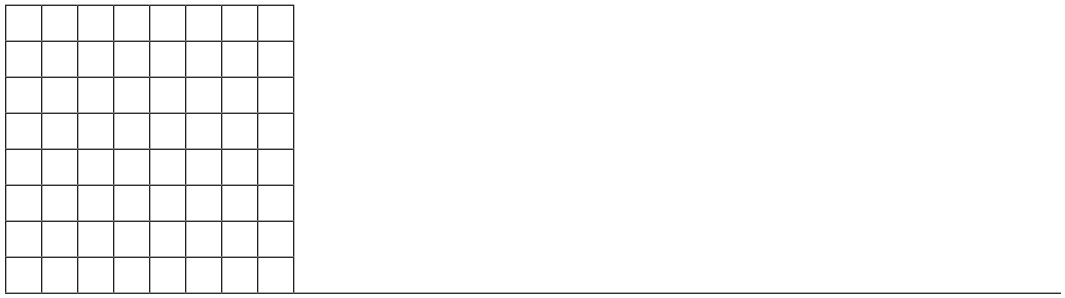

b $\frac{5}{8} \times \frac{1}{4}$

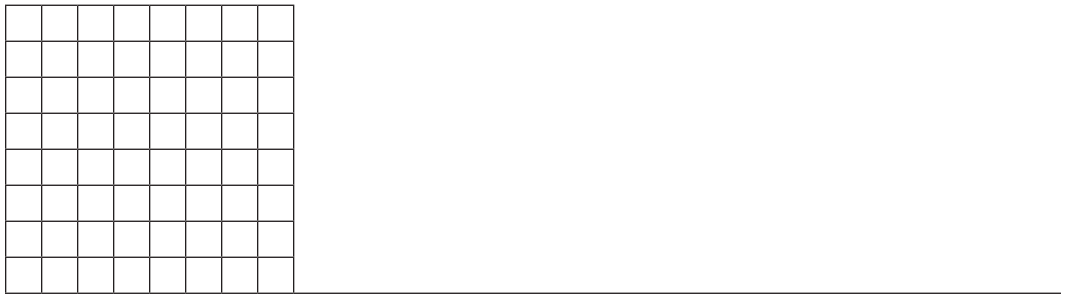

3

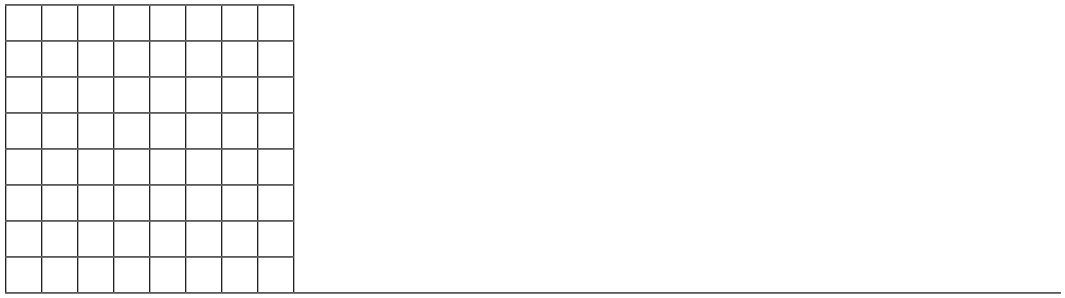

Choose two fractions and show how you could multiply them on this grid. Label the dimensions and area, and write an equation to show the fractions and their product.

 © The Math Learning Center | mathlearningcenter.org

NAME | DATE

Missing Fractions

1 Fill in the missing fraction or mixed number in each equation.

$1\frac{3}{4} + \square = 2$

$1 = \frac{2}{5} + \square$

$2 = \frac{7}{8} + \square$

$3 = \square + 1\frac{4}{5}$

$4 = 1\frac{2}{6} + \square$

$2\frac{3}{5} + \square = 4\frac{2}{10}$

2

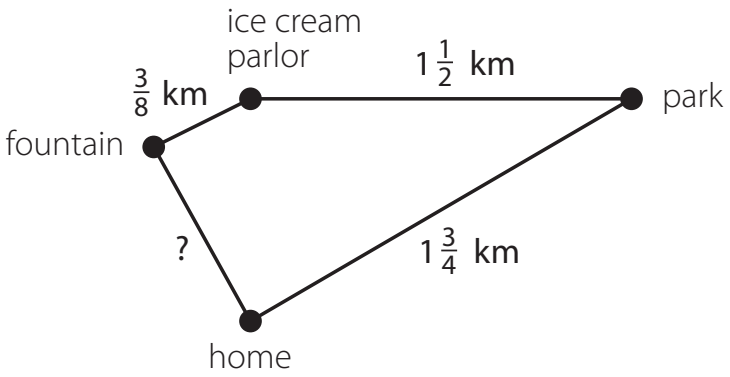

Calvin and his family went on another walk. This time, they went to the park, and then to the ice cream parlor. They stopped at the new fountain on their way home. In all, they walked $4\frac{3}{8}$ kilometers. How far was it from the fountain to their home? Use the map to help solve the problem. Show all your work.

 © The Math Learning Center | mathlearningcenter.org

NAME | DATE

Brian's Boxes & Kevin's Pictures

1 Brian is filling in puzzle boxes like those below. He's done the first one already. Look at how he filled it in, then complete the others.

ex

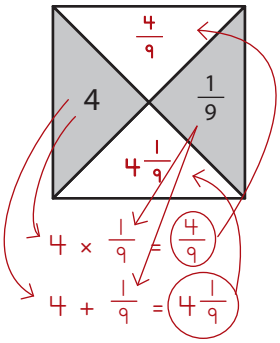

a

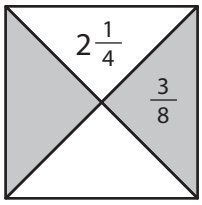

b

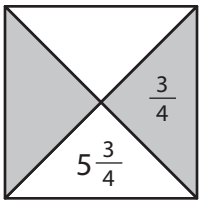

2

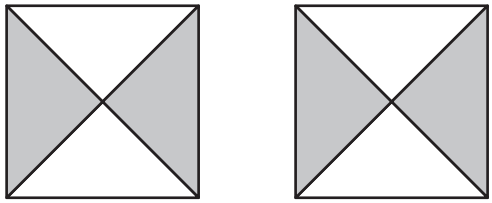

Make up a box challenge for Brian to solve. Fill in the entire first box to show the completed box. Then, fill in just two parts of the second box so it is ready for Brian to solve. Think carefully about which parts of the box you will leave blank.

3 Kevin has 140 pictures. He wants to sell them for $4.50 each. If Kevin sells all of his pictures, how much money will be he make? Think about the fastest way to solve this problem. Show your work.

4 Kevin has sold pictures twice before. He made $172.95 at his first sale and $398.26 at his second sale. Show your work for the following problems.

a How much did Kevin make from his first two sales?

b How much more did Kevin make at his second sale than his first sale?

 © The Math Learning Center | mathlearningcenter.org

NAME | DATE

Find the Product

1 Compete the puzzle boxes.

ex

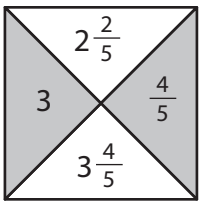

a

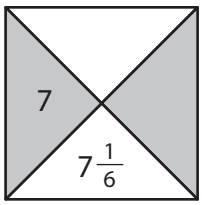

b

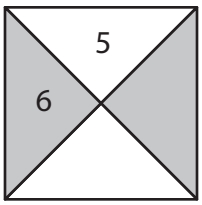

2 Fill in the blanks.

a $13 \times \frac{7}{7} = \_\_\_$

b $\frac{4}{4} \times \_\_\_ = 12$

c $5 \times \frac{2}{3} = \_\_\_$

3 Thanh ate $\frac{7}{12}$ of his candy bar on Monday and another $\frac{1}{3}$ of his candy bar on Tuesday. What fraction of the candy bar does Thanh have left? Show your work.

4 Charlotte and Riley walked $\frac{6}{10}$ of a mile to school one day, and then after school they walked $\frac{3}{8}$ of a mile to the store. From the store back home was another $\frac{2}{5}$ of a mile. How far did the girls walk in all? Show your work.

 © The Math Learning Center | mathlearningcenter.org

NAME | DATE

Picturing Fraction Multiplication

1 Each of the pictures below shows the results of multiplying one fraction by another. Label each of the shaded regions with its dimensions and area. Then write a multiplication equation to match.

ex

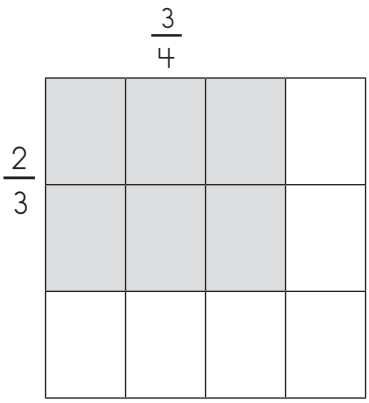

$\frac{2}{3} \times \frac{3}{4} = \frac{6}{12} = \frac{1}{2}$

a

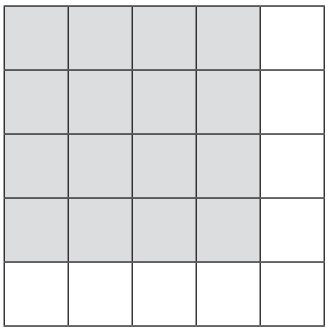

b

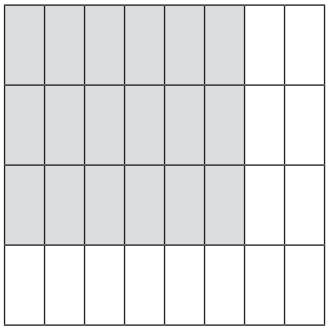

c

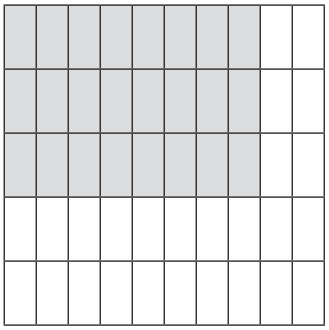

2 Pedro is using paper rectangles that are all the same size to make a collage. Each piece is $\frac{3}{4}$ inch by $\frac{1}{2}$ inch. What is the area of each piece? Use numbers, words, or pictures to solve the problem. Show your work.

Each piece had an area of _____ square inch.

 © The Math Learning Center | mathlearningcenter.org

NAME | DATE

Modeling Fraction Multiplication

1 Circle the picture that best represents each problem.

a $\frac{4}{7} \times \frac{3}{4} =$

A

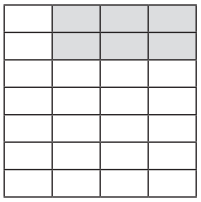

B

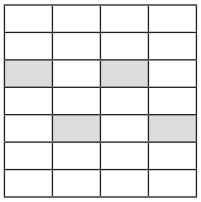

C

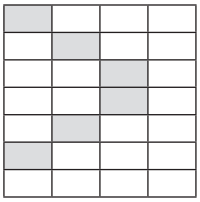

D

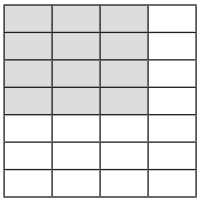

b $\frac{2}{3} \times \frac{1}{4} =$

A

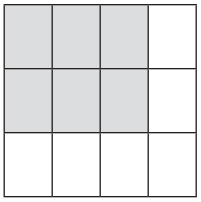

B

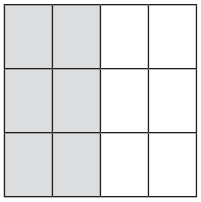

C

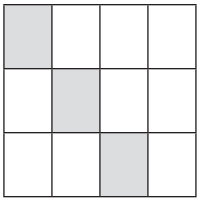

D

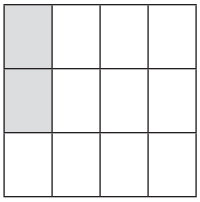

2 Use the squares to model each combination and find the products. You will need to divide the sides of each square in order to represent each fraction as a dimension.

a $\frac{4}{5} \times \frac{5}{6} =$

b $\frac{7}{8} \times \frac{2}{5} =$

c $\frac{1}{4} \times \frac{2}{6} =$

 © The Math Learning Center | mathlearningcenter.org

NAME | DATE

Reasoning About Multiplying with Fractions

Write =, >, or < to make each statement true.

1 $3 \times 45 = B$ **a** B ☐ 3 **b** B ☐ 45	**2** $3 \times 1 = C$ **a** C ☐ 3 **b** C ☐ 1	**3** $\frac{3}{4} \times 1 = A$ **a** A ☐ 1 **b** A ☐ $\frac{3}{4}$
4 $\frac{3}{7} \times \frac{4}{15} = P$ **a** P ☐ $\frac{3}{7}$ **b** P ☐ $\frac{4}{15}$ **c** P ☐ 1	**5** $1\frac{7}{9} \times \frac{5}{6} = Q$ **a** Q ☐ $1\frac{7}{9}$ **b** Q ☐ $\frac{5}{6}$ **c** Q ☐ 1	**6** $\frac{6}{17} \times 7 = S$ **a** S ☐ $\frac{6}{17}$ **b** S ☐ 7 **c** S ☐ 2

7 Choose the pair of fractions that must have a product less than 1. Then compute the exact product.

$2 \times \frac{7}{8}$ $\frac{5}{8} \times \frac{2}{3}$ $1\frac{1}{2} \times 1\frac{1}{2}$ $3 \times 2\frac{2}{3}$

 © The Math Learning Center | mathlearningcenter.org

NAME | DATE

More Fraction Multiplication

1 Fill in the chart to solve each of the problems below.

	Multiplication Equation	Labeled Sketch
ex	$\frac{2}{3} \times \frac{2}{3} = \frac{4}{9}$	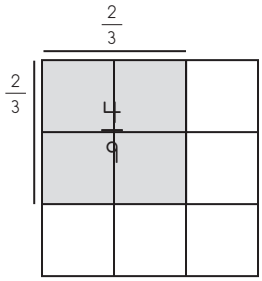
a	$\frac{2}{3} \times \frac{6}{7} =$	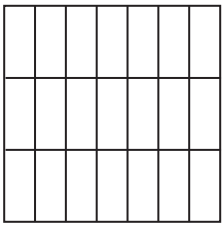
b	$\frac{1}{2} \times \frac{4}{6} =$	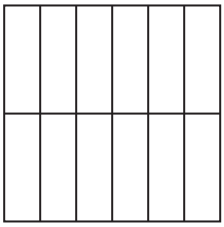
c	$\frac{3}{4} \times \frac{4}{8} =$	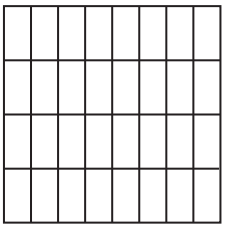

2 Solve each problem.

$\frac{3}{4} \times \frac{2}{4} =$ ____ $\frac{1}{4} \times \frac{3}{6} =$ ____ $\frac{5}{6} \times \frac{1}{2} =$ ____ $\frac{6}{7} \times \frac{3}{5} =$ ____

$\frac{2}{3} \times \frac{4}{5} =$ ____ $\frac{6}{8} \times \frac{1}{2} =$ ____ $\frac{3}{4} \times \frac{1}{3} =$ ____ $\frac{2}{7} \times \frac{2}{4} =$ ____

 © The Math Learning Center | mathlearningcenter.org

Work Place Instructions 5B Tic-Frac-Toe

Each pair of partners needs:

- 1 Tic-Frac-Toe Record Sheet
- 1 deck of Number Cards, with the 0s and wild cards removed
- 2 colored pencils, in different colors

1 Decide who will be the dealer. The dealer deals out four cards to each player.

2 Player 1 decides which space he wants to claim on the Tic-Frac-Toe Record Sheet. He arranges his four cards to make a fraction-times-a-fraction multiplication problem with a product that fits the description in the desired space.

Two cards are numerators and the other two cards are denominators. For example, with the cards 2, 5, 5, and 8, a player could make $\frac{2}{5} \times \frac{5}{8}$. Since $\frac{2}{5} \times \frac{5}{8} = \frac{1}{4}$, Player 1 can fill any space where the product is less than 1, $p < 1$. By rearranging the cards to make $\frac{8}{2} \times \frac{5}{5} = 4$ instead, Player 1 can fill in any space where the product is greater than 1, $p > 1$.

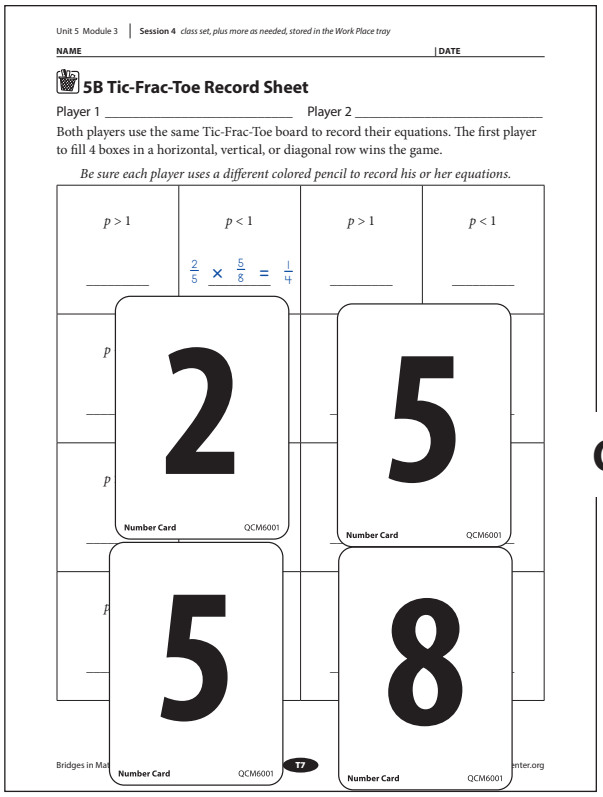

OR

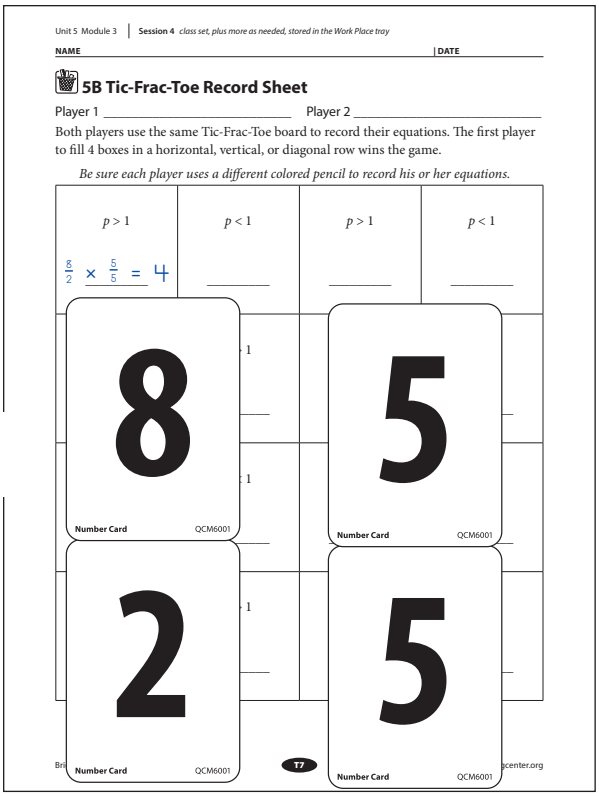

3 Player 1 writes the equation in the blank in the desired space with a colored pencil.

4 Player 2 arranges her four cards and uses the other colored pencil to write her equation in a space that describes her product.

5 Players continue, using four new cards on each turn and filling spaces until one player has claimed four spaces in a horizontal, vertical, or diagonal row, and wins the game.

Game Variations

A Change some of the spaces to read $p > 2$ for products greater than 2 but less than 3, and $p > 3$ for products greater than 3.

B Include the wild cards in the deck. A wild card can be any numeral 1–9.

 © The Math Learning Center | mathlearningcenter.org

NAME | DATE

Tic-Frac-Toe Moves

In Tic-Frac-Toe, you draw four number cards and arrange them to make two fractions, then multiply them to get a product greater than 1 or a product less than 1.

1 Bill has the cards 6, 4, 2, and 5.

a How could he arrange his cards to make two fractions with a product greater than 1?

b What would his product be? Write and solve an equation to show.

c How could he arrange his cards to make a product less than 1?

d What would his product be? Write and solve an equation to show.

2 Jeremiah has the cards 3, 9, 4, and 1.

a How could he arrange his cards to make two fractions with a product greater than 1?

b What would his product be? Write and solve an equation to show.

c How could he arrange his cards to make a product less than 1?

d What would his product be? Write and solve an equation to show.

3 Find the products.

$\frac{4}{7} \times \frac{1}{3} =$ ____ $\frac{5}{6} \times \frac{3}{5} =$ ____ $\frac{4}{3} \times \frac{3}{4} =$ ____ $\frac{3}{7} \times \frac{7}{5} =$ ____

 © The Math Learning Center | mathlearningcenter.org

NAME | DATE

Grouping or Sharing? page 1 of 2

1 Decide whether each of the story problems below involves the sharing or the grouping interpretation of division. Circle your choice. You don't need to solve the problems, but it may help to think about whether the answer will mean how many items are in each group or how many groups can be made.

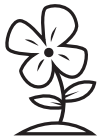

a Frank picked 12 flowers. He divided the flowers evenly between 3 vases. How many flowers did he put in each vase?

Sharing Grouping

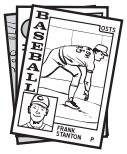

b Erica had 20 baseball cards. She put them up on her bulletin board in rows containing 5 cards. How many rows was she able to make?

Sharing Grouping

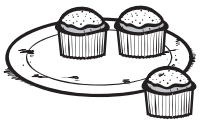

c Darius and his dad made 28 cupcakes for the bake sale. They put 7 cupcakes on each plate. How many plates of cupcakes were they able to make?

Sharing Grouping

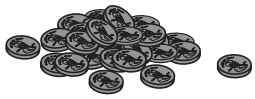

d Kiara and her sister are collecting pennies. They have 120 pennies so far. They put their pennies into stacks of 10. How many stacks were they able to make?

Sharing Grouping

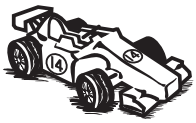

e Carlos has 15 toy cars. He wants to share them with 2 of his friends so all three boys have the same number. How many cars will each kid get?

Sharing Grouping

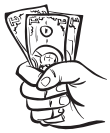

f Jade and her sister made $5.00 doing chores for their mom. They split the money evenly between themselves. How much money did each girl get?

Sharing Grouping

(continued on next page)

 © The Math Learning Center | mathlearningcenter.org

NAME | DATE

Grouping or Sharing? page 2 of 2

2 Read each story problem. Then:

- Write an equation (including the answer) for the problem.
- Fill in the bubble to show whether the answer means the size of each group or the number of groups.

a Mai and her mother made 24 invitations to Mai's birthday party. They put the invitations into stacks of 4. How many stacks did they make?

Equation: _____

The answer means:

○ the size of each group (for example, the number of items each person got)

○ the number of groups

b Troy and his mom got a case of bottled water for the soccer game. They divided the 24 bottles evenly among the 12 boys on the team. How many bottles of water did each boy get?

Equation: _____

The answer means:

○ the size of each group (for example, the number of items each person got)

○ the number of groups

3 Choose one of the expressions below and circle your choice. Write a sharing story problem and a grouping story problem about the same expression.

18 ÷ 6 60 ÷ 12 108 ÷ 4 400 ÷ 25

Sharing Story Problem	Grouping Story Problem

 © The Math Learning Center | mathlearningcenter.org

NAME | DATE

Skills Review 1

1 Use the standard algorithm to solve the two multiplication problems below.

$$\begin{array}{r} 87 \\ \times\ 28 \\ \hline \end{array} \qquad\qquad \begin{array}{r} 147 \\ \times\ 38 \\ \hline \end{array}$$

2 Fill in the ratio table for 32. Then use the information to solve the long division problem. You can add more information to the ratio table if you like.

Number of Groups	1	10	5	20		
Total	32					

$32\overline{)769}$

3 Add. Show your work.

3.80 + 17.46 = _____

4 Add. Show your work.

$\frac{2}{5} + 3\frac{3}{4}$ = _____

5 Multiply. Show your work. Simplify your answer to lowest terms.

$\frac{3}{4} \times \frac{4}{6}$ = _____

6 Multiply. Show your work. Express your answer as a mixed number.

$4 \times \frac{3}{5}$ = _____

 © The Math Learning Center | mathlearningcenter.org

NAME | DATE

Skills Review 2

1 Subtract. Show your work.

18.03 – 4.59 = _____

2 Add. Show your work.

$4\frac{2}{3} + 5\frac{3}{4}$ = _____

3 Use the array to model and solve this multiplication problem.

$\frac{3}{4} \times \frac{5}{6}$ = _____

4 Fill in the ratio table for 27. Then use the information to solve the division problem.

Number of Groups	1	10	5	20		
Total	27					

$27\overline{)891}$

5 The fifth graders are painting the bookshelves in their classroom. It takes $\frac{3}{4}$ of a quart of paint to paint each bookshelf. There are 8 bookshelves in the room. How many quarts of paint will the kids need to paint all 8 bookshelves?

- Write an expression to represent this problem.
- Solve the problem. Show your work with labeled visual models, numbers, or words.

Expression: _____

 © The Math Learning Center | mathlearningcenter.org

NAME | **DATE**

Do-It-Yourself Story Problems page 1 of 3

1 Solve each of the story problems below. For each problem:

- Choose and circle one of the numbers in parentheses, depending on how challenging you want the problem to be.
- Write an expression to represent your problem.
- Use numbers, labeled visual models, or words to solve the problem and explain your strategy.
- Complete the sentence below with your solution to the problem

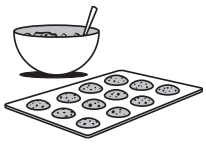

a It takes ($\frac{1}{2}$, $\frac{1}{4}$, $\frac{3}{4}$, $\frac{3}{8}$) of a cup of sugar to make a batch of cookies. I have 5 cups of sugar. How many batches of cookies can I make?

Expression: _____

I can make _____ batches of cookies.

(continued on next page)

 © The Math Learning Center | mathlearningcenter.org

NAME | DATE

Do-It-Yourself Story Problems page 2 of 3

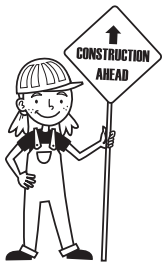

b The road-repair crew can fix $\frac{1}{2}$ a mile of road per day. How many days will it take them to fix a stretch of road that is (4 miles, 5 miles, $6\frac{1}{2}$ miles, $8\frac{3}{4}$ miles)?

Expression: _____

It will take _____ days to fix the road.

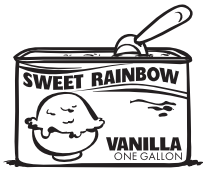

c How many ($\frac{1}{2}$ cup, $\frac{1}{3}$ cup, $\frac{1}{4}$ cup, $\frac{2}{3}$ cup) servings are there in a quart of ice cream? There are 4 cups in a quart.

Expression _____

There are _____ servings in a quart of ice cream.

(continued on next page)

 © The Math Learning Center | mathlearningcenter.org

NAME | DATE

Do-It-Yourself Story Problems page 3 of 3

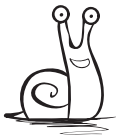

d Little Snail is going to visit his friend over at the next pond, 3 miles away. He can crawl ($\frac{1}{2}$, $\frac{1}{3}$, $\frac{1}{4}$, $\frac{3}{4}$, $\frac{2}{3}$) of a mile per day. How many days will it take him to get there?

Expression: _____

It will take _____ days to get there.

2 Choose one of the expressions below and circle your choice. Write a story problem about the expression you circled. Then solve your own problem using a fractional visual model.

$10 \div \frac{1}{2} =$ $12 \div \frac{1}{3} =$ $20 \div \frac{1}{4} =$ $24 \div \frac{2}{3} =$

My story problem:

My work:

The answer to my problem is _____.

 © The Math Learning Center | mathlearningcenter.org

NAME | DATE

Skills Review 3

1 Multiply. Show your work.

$23.69 \times 14 =$ _____

2 Subtract. Show your work.

$\frac{7}{8} - \frac{5}{6} =$ _____

3 Use the standard algorithm to multiply these numbers.

$$\begin{array}{r} 634 \\ \times\ \ 56 \\ \hline \end{array}$$

4 Round 129.392 to the nearest:

a ten	**b** one	**c** tenth	**d** hundredth

5

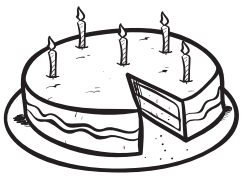

There was $\frac{1}{2}$ of a cake left over from Hannah's birthday party. When she and her sister came home from school the next day, they ate $\frac{2}{3}$ of the leftover cake for a snack. How much of the whole cake did the girls have for their snack?

- Write an expression to represent this problem.
- Solve the problem. Show your work with labeled visual models, numbers, or words.

Expression: _____

 © The Math Learning Center | mathlearningcenter.org

NAME | DATE

Skills Review 4

1 Divide. Show your work.

$\$225.40 \div 5 =$ _____

2 Subtract. Show your work.

$\frac{8}{5} - \frac{2}{3} =$ _____

3 Fill in the ratio table for 38. Then use the information to solve the long division problem.

Number of Groups	1	10	5	20		
Total	38					

$38\overline{)585}$

4 Choose the best estimate for this combination.

$\frac{2}{3} + \frac{1}{4} =$ _____

- ◯ less than $\frac{1}{2}$
- ◯ between $\frac{1}{2}$ and $\frac{3}{4}$
- ◯ between $\frac{5}{6}$ and 1
- ◯ more than 1

Why is this the best estimate?

5 Write a story problem to represent the expression below. Then solve your problem. Show your work with labeled models, numbers, or words, and write the answer on the line provided.

$6 \div \frac{1}{3} =$ _____

My Story Problem: _____

_____

_____

My work:

Answer: _____

 © The Math Learning Center | mathlearningcenter.org

NAME | DATE

More Do-It-Yourself Story Problems page 1 of 3

1 Solve each of the story problems below. For each problem:

- Choose and circle one of the numbers in parentheses.
- Write an expression to represent your problem.
- Use numbers, labeled visual model, or words to solve the problem.
- Complete the sentence below with your solution to the problem

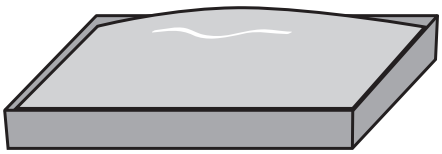

a (Two, three, four) dinner guests shared ($\frac{1}{2}$, $\frac{1}{3}$, $\frac{2}{3}$, $\frac{3}{4}$) of a pan of cornbread. What fraction of the pan of cornbread did each guest get?

Each guest got _____ pan of cornbread.

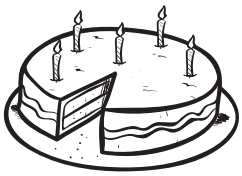

b Five cousins shared ($\frac{1}{2}$, $\frac{1}{3}$, $\frac{1}{4}$, $\frac{3}{4}$) of a birthday cake. What fraction of the cake did each cousin get?

Expression: _____

Each cousin got _____ of the birthday cake.

(continued on next page)

 © The Math Learning Center | mathlearningcenter.org

NAME | **DATE**

More Do-It-Yourself Story Problems page 2 of 3

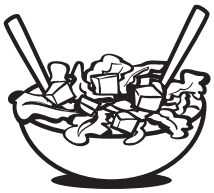

c Sara had ($\frac{1}{2}$, $\frac{1}{3}$, $\frac{2}{3}$) of a cup of grated cheese. She divided it equally between 4 salads. What fraction of a cup of cheese did each salad get?

Expression: _____

There was _____ a cup on each salad.

d Mr. Brown had $\frac{1}{8}$ of a pack of paper. He divided the pack equally among equally among 3 students. What fraction of the pack of paper did each student get?

Expression: _____

Each student got _____ a pack of paper.

(continued on next page)

NAME | DATE

More Do-It-Yourself Story Problems page 3 of 3

e There were 504 sheets of paper in the whole pack. How many sheets of paper did each of the 3 students get?

Expression: _____

Each student got _____ sheets of paper.

2 Choose one of the expressions below and circle your choice. Write a story problem about the expression you circled. Then solve your own problem.

$\frac{1}{2} \div 2 =$ $\frac{1}{2} \div 6 =$ $\frac{1}{3} \div 4 =$ $\frac{1}{8} \div 4 =$

My story problem is:

My work:

The answer to my problem is:_____

 © The Math Learning Center | mathlearningcenter.org

NAME | DATE

Skills Review 5

1 Subtract. Show your work.

234.02 – 87.46 = _____

2 Subtract. Show your work.

$7\frac{2}{3} - 5\frac{3}{4}$ = _____

3

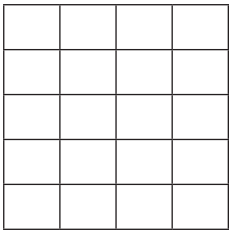

Using the grid below, create an array to model and solve this problem.

$\frac{2}{5} \times \frac{3}{4}$ = _____

4 Add. Show your work.

$$\begin{array}{r} 8\frac{5}{6} \\ +\ 3\frac{2}{3} \\ \hline \end{array}$$

5 Write a story problem to represent the expression below. Then solve your problem. Show your work with labeled models, numbers, or words, and write the answer on the line provided.

$\frac{1}{2} \div 3$ = _____

My Story Problem: _____

_____

_____

My work:

Answer: _____

 © The Math Learning Center | mathlearningcenter.org

NAME | DATE

Fraction Estimate & Check

Before you solve each problem, look carefully at the fractions and write what you know about the sum or difference. Then find the exact sum or difference. Show all your work. If your answer is greater than 1, write it as a mixed number, not an improper fraction.

Problem	What You Know Before You Start	Show your work	Exact Sum or Difference
ex $\frac{8}{3} + \frac{9}{12}$	The sum s more than 3.	$\frac{32}{12} + \frac{9}{12} = \frac{41}{12}$ nd $\frac{41}{12} = 3\frac{5}{12}$	$3\frac{5}{12}$
1 $\frac{4}{6} + \frac{8}{12}$			
2 $\frac{12}{8} + \frac{3}{4}$			
3 $\frac{3}{8} + \frac{8}{12}$			
4 $\frac{10}{8} - \frac{9}{12}$			
5 $\frac{5}{6} - \frac{3}{4}$			

 © The Math Learning Center | mathlearningcenter.org

NAME | DATE

Fraction & Decimal Story Problems

Solve each problem. Show your work using numbers, labeled sketches, or words.

1 Josie is picking apples. She has 3 identical baskets that she is trying to fill. One basket is $\frac{3}{5}$ full, another is $\frac{7}{10}$ full, and the last is $\frac{2}{3}$ full. What portion of the 3 baskets has Josie filled? Give your answer as a mixed number and as an improper fraction.

2 Tommy picked 2 baskets full of apples. One basket weighed 18.63 kilograms. The other basket weighed 9.97 kilograms. How much more did the first basket weigh?

3 Kaya filled $3\frac{1}{4}$ baskets with apples. On her way home, the baskets spilled and she lost $2\frac{1}{3}$ baskets of apples. What portion of the apples did not spill?

 © The Math Learning Center | mathlearningcenter.org

NAME | DATE

Zero Patterns Review

1 Fill in the blanks.

a $57 \times 10 =$ _____

b $57 \times 100 =$ _____

c $57 \times 1000 =$ _____

d $57 \times 10{,}000 =$ _____

e $57 \times$ _____ $= 5{,}700{,}000$

2 What do you notice about the problems above? Explain any patterns you see.

3 Fill in the blanks.

a $570 \div 10 =$ _____

b $570 \div 100 =$ _____

c $570 \div 1{,}000 =$ _____

d $570 \div 10{,}000 =$ _____

e $570 \div$ _____ $= 0.0057$

4 What do you notice about the problems above? Explain any patterns you see.

5 Evaluate the following expressions.

a $25 \times (6 \times 5) =$

b $67 \times (28 - 9) =$

 © The Math Learning Center | mathlearningcenter.org

NAME | DATE

Graphing the Cube Sequence

1

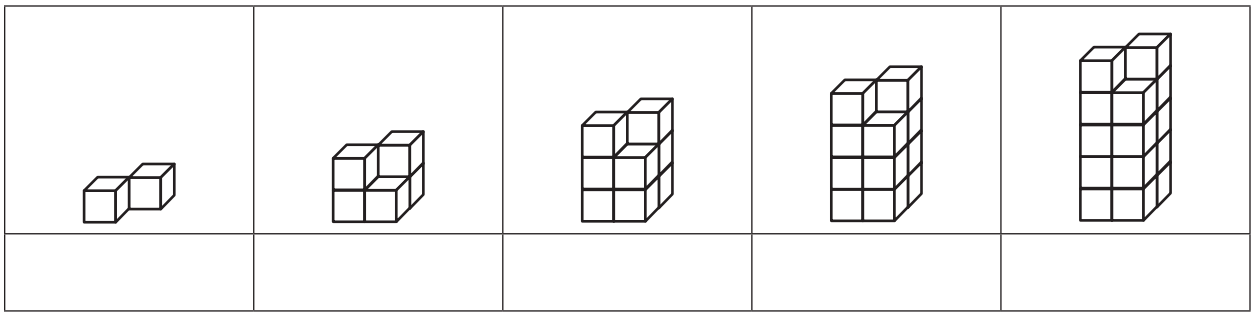

The picture below shows the first five arrangements in the cube sequence we've been working with this session. Record the number of cubes it takes to build each arrangement.

2 Write an ordered pair to represent each cube arrangement. Use the arrangement number for the first number in the pair, and the number of cubes it takes to make the arrangement for the second number in the pair. So, for example, arrangement 1 would be written as (1,2), and arrangement 2 would be written as (2,6).

Arrangement 1	Arrangement 2	Arrangement 3	Arrangement 4	Arrangement 5
(_____, _____)	(_____, _____)	(_____, _____)	(_____, _____)	(_____, _____)

3

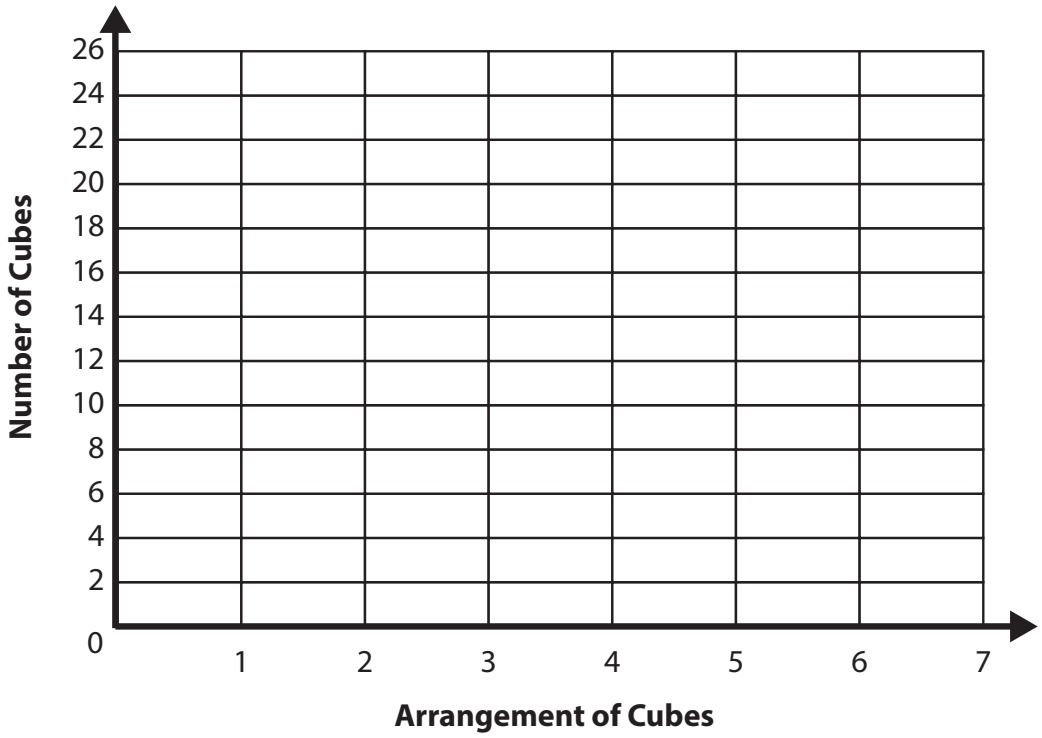

Graph and label each of the ordered pairs.

 © The Math Learning Center | mathlearningcenter.org

NAME | DATE

Coordinate Dot-to-Dots

1 On each of the grids below, draw and number a dot at each of the ordered pairs on the list. Connect the dots in order to make a picture. The first dot is drawn for you.

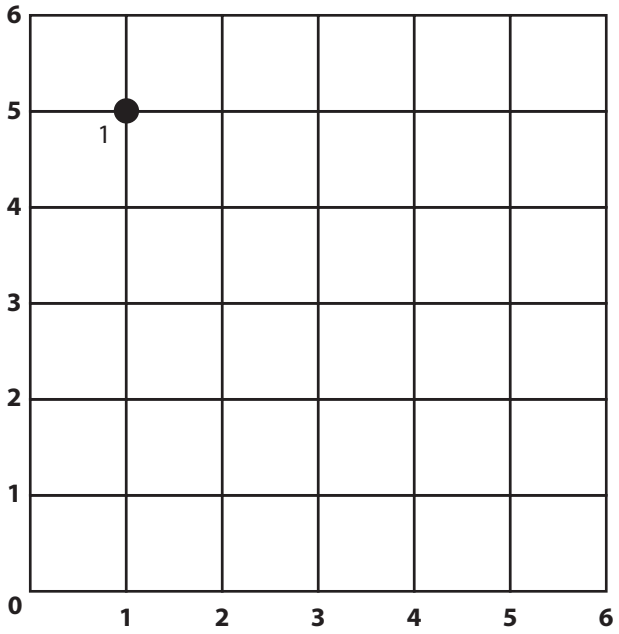

a

(1,5)	1
(1,1)	2
(5,1)	3
(5,2)	4
(4,2)	5
(4,3)	6
(3,3)	7
(3,4)	8
(2,4)	9
(2,5)	10
(1,5)	11

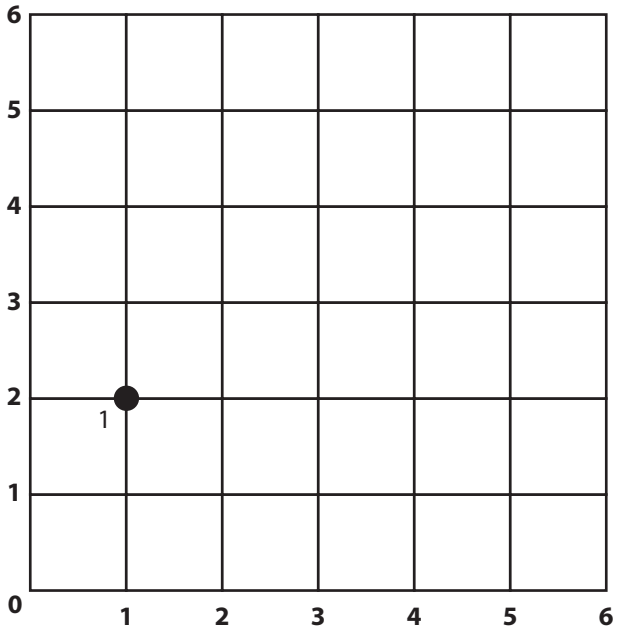

b

(1,2)	1
(2,1)	2
(3,1)	3
(4,2)	4
(3,2)	5
(3,5)	6
(4,3)	7
(2,3)	8
(3,5)	9
(3,2)	10
(1,2)	11

 © The Math Learning Center | mathlearningcenter.org

NAME | DATE

Graphing Another Cube Sequence

1

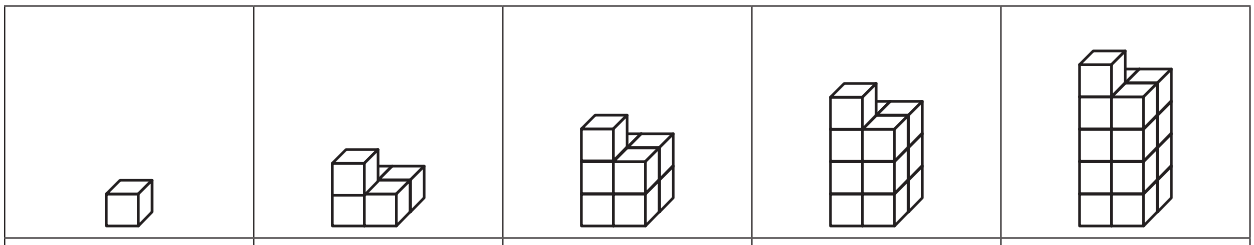

The picture below shows the first five arrangements in the new cube sequence we've been working with this session. Record the number of cubes it takes to build each arrangement.

2 Write an ordered pair to represent each cube arrangement. Use the arrangement number for the first number in the pair, and use the number of cubes it takes to make the arrangement for the second number in the pair.

Arrangement 1	Arrangement 2	Arrangement 3	Arrangement 4	Arrangement 5
(_____, _____)	(_____, _____)	(_____, _____)	(_____, _____)	(_____, _____)

3

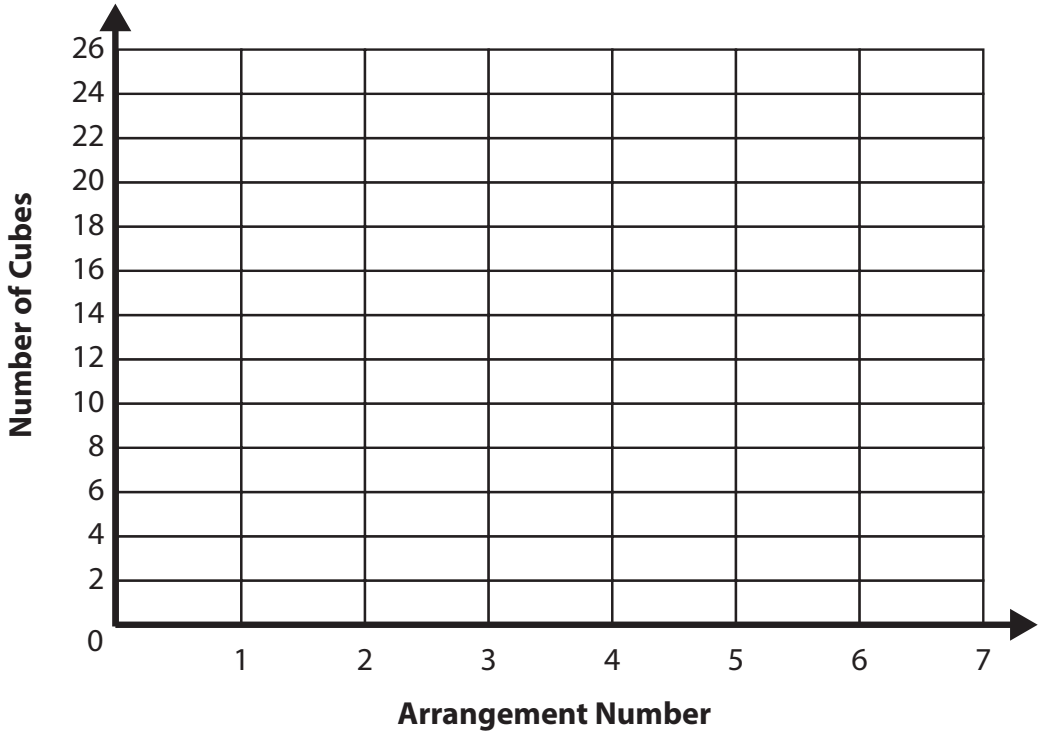

Graph and label each of the ordered pairs.

 © The Math Learning Center | mathlearningcenter.org

NAME | DATE

Short & Tall Towers page 1 of 2

1 Here are the first three arrangements in the Short Tower sequence.

- Use your cubes to build the 4th and 5th arrangements in this sequence.
- In the table below, sketch and label the 4th and 5th arrangements you built. You don't have to make your drawings look three-dimensional.
- Record the number of cubes it took to build each of the 5 arrangements.

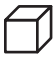	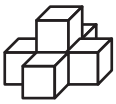	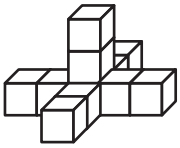		
Arrangement 1	**Arrangement 2**	**Arrangement 3**	**Arrangement 4**	**Arrangement 5**

2 Write an ordered pair to represent each cube arrangement in the Short Tower Sequence. Use the arrangement number for the first number in the pair, and use the number of cubes it takes to make the arrangement for the second number in the pair.

Arrangement 1	**Arrangement 2**	**Arrangement 3**	**Arrangement 4**	**Arrangement 5**
(_____, _____)	(_____, _____)	(_____, _____)	(_____, _____)	(_____, _____)

3 Here are the first three arrangements in the Tall Tower Sequence. Build, sketch, and label the 4th and 5th arrangements in this sequence. Then record the number of cubes it took to build each of the 5 arrangements.

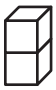	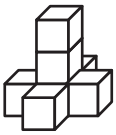	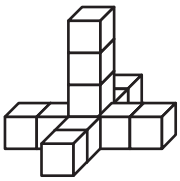		
Arrangement 1	**Arrangement 2**	**Arrangement 3**	**Arrangement 4**	**Arrangement 5**

4 Write an ordered pair to represent each cube arrangement in the Tall Tower Sequence.

Arrangement 1	**Arrangement 2**	**Arrangement 3**	**Arrangement 4**	**Arrangement 5**
(_____, _____)	(_____, _____)	(_____, _____)	(_____, _____)	(_____, _____)

 © The Math Learning Center | mathlearningcenter.org

NAME | **DATE**

Short & Tall Towers page 2 of 2

5

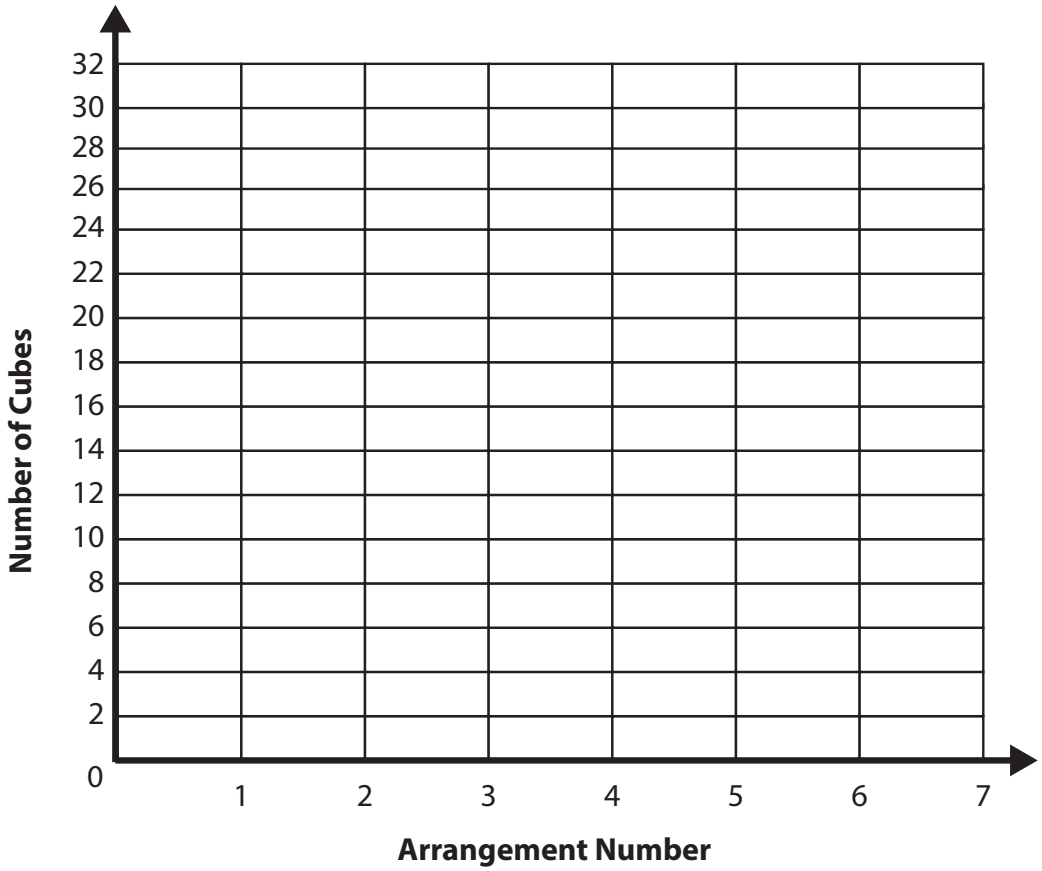

Graph and label the ordered pairs for both cube sequences—the Short Towers and the Tall Towers. Use a different color for each sequence, and fill in the key to show which is which.

KEY ☐ Short Towers ☐ Tall Towers

6 Compare the graphs for the two cube sequences. How are they similar? How are they different? Describe any relationships you see between the patterns in the short tower sequence and the tall tower sequence.

 © The Math Learning Center | mathlearningcenter.org

NAME | DATE

Exploring a New Sequence

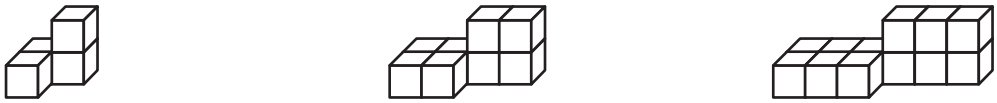

Arrangement 1 Arrangement 2 Arrangement 3

1 What do you notice about the first three arrangements in the sequence above?

2 Sketch the 4th and 5th arrangements in this sequence.

3 How many cubes would it take to build the 149th arrangement? Explain your answer using words, numbers, or a labeled sketch.

4 A certain arrangement takes 124 cubes to build. Which arrangement is it? Explain your answer using words, numbers, or a labeled sketch.

 © The Math Learning Center | mathlearningcenter.org

NAME | DATE

Tile Pools page 1 of 2

1 Here are the first five arrangements in the tile pool sequence. In the box below each arrangement, write the number of gray tiles it took to build the border for each.

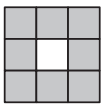	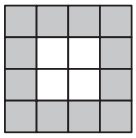	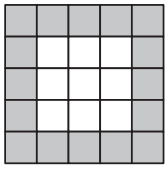	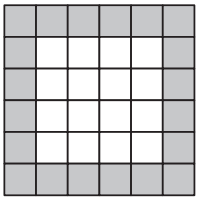	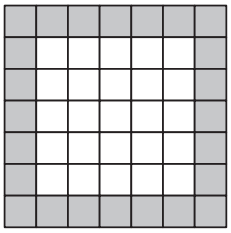
Arrangement 1	**Arrangement 2**	**Arrangement 3**	**Arrangement 4**	**Arrangement 5**

2 Write an ordered pair to represent each of the pool borders in the sequence. Use the arrangement number for the first number in the pair, and the number of gray tiles it took to make the border around the pool for the second number in the pair.

Arrangement 1	**Arrangement 2**	**Arrangement 3**	**Arrangement 4**	**Arrangement 5**
(_____, _____)	(_____, _____)	(_____, _____)	(_____, _____)	(_____, _____)

3 Here is another picture of the first five arrangements in the tile pool sequence. In the box below each arrangement, write the number of white tiles it took to build the water.

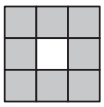	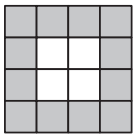	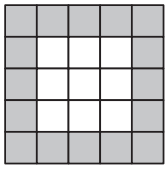	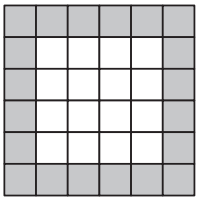	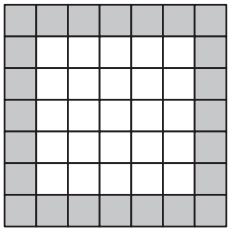
Arrangement 1	**Arrangement 2**	**Arrangement 3**	**Arrangement 4**	**Arrangement 5**

4 Write an ordered pair to represent each of the water areas in the sequence. Use the arrangement number for the first number in the pair, and the number of white tiles it took to make the water in the pool for the second number in the pair.

Arrangement 1	**Arrangement 2**	**Arrangement 3**	**Arrangement 4**	**Arrangement 5**
(_____, _____)	(_____, _____)	(_____, _____)	(_____, _____)	(_____, _____)

(continued on next page)

 © The Math Learning Center | mathlearningcenter.org

NAME | DATE

Tile Pools page2 of 2

5

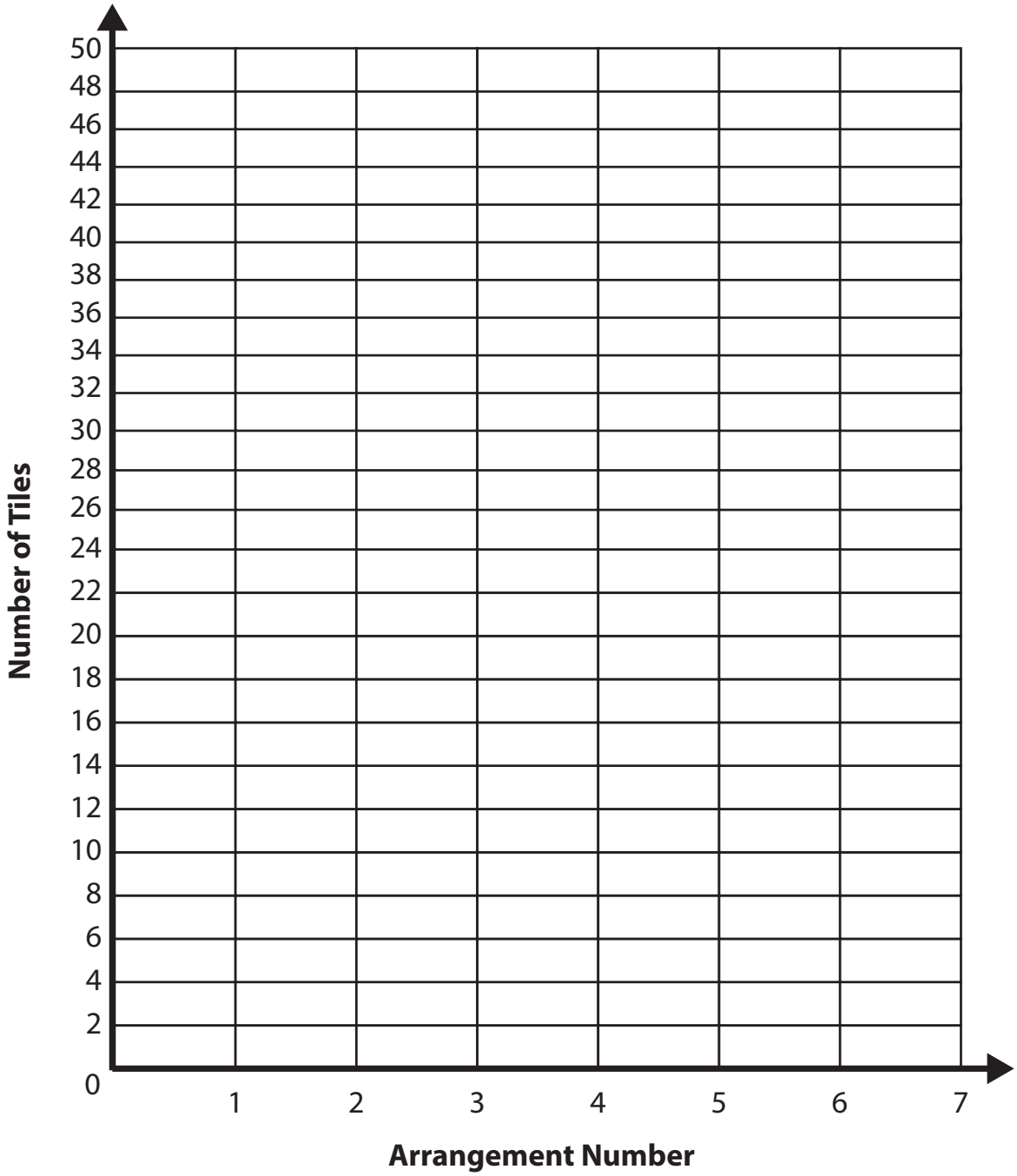

Graph and label the ordered pairs for both parts of each pool—the borders, and the water. Use a different color for each sequence, and fill in the key to show which is which.

KEY ☐ Pool Borders ☐ Pool Water

6 In your journal, describe the shape of each graph, and tell why you think the two are so different.

 © The Math Learning Center | mathlearningcenter.org

NAME | DATE

Tile Pools Challenge page 1 of 2

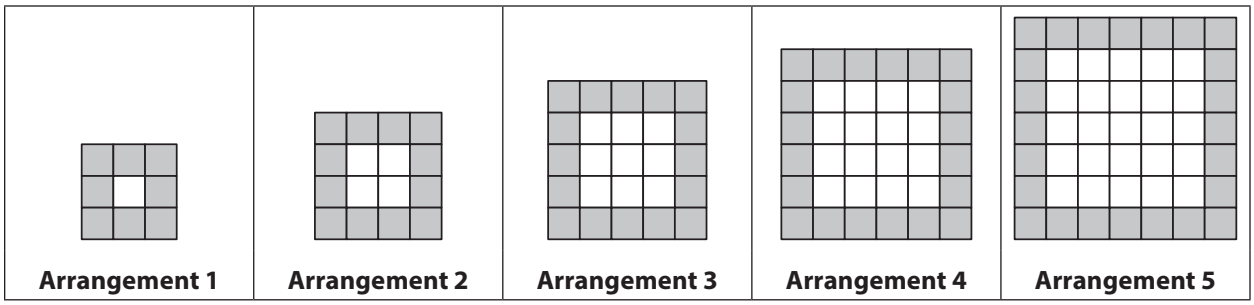

Here are the first five arrangements in the tile pool sequence.

1 How many tiles would it take to build the water for the 10th arrangement in this sequence? Use numbers, words, or labeled sketches to explain how you got your answer.

2 How many tiles would it take to build the border for the 10th arrangement in this sequence? Use numbers, words, or labeled sketches to explain how you got your answer.

3 What do you have to do to figure out how many tiles it takes to build the water for *any* arrangement in this sequence? Include a labeled sketch in your explanation.

(continued on next page)

 © The Math Learning Center | mathlearningcenter.org

NAME | **DATE**

Tile Pools Challenge page 2 of 2

4 What do you have to do to figure out how many tiles it takes to build the border for *any* arrangement in this sequence? Include a labeled sketch in your explanation.

5 It takes exactly 196 tiles to build both the water and the border for a certain arrangement in this sequence. Which arrangement is it? Use numbers, words, or labeled sketches to explain how you got your answer.

 © The Math Learning Center | mathlearningcenter.org

NAME | DATE

More Coordinate Dot-to-Dots

1

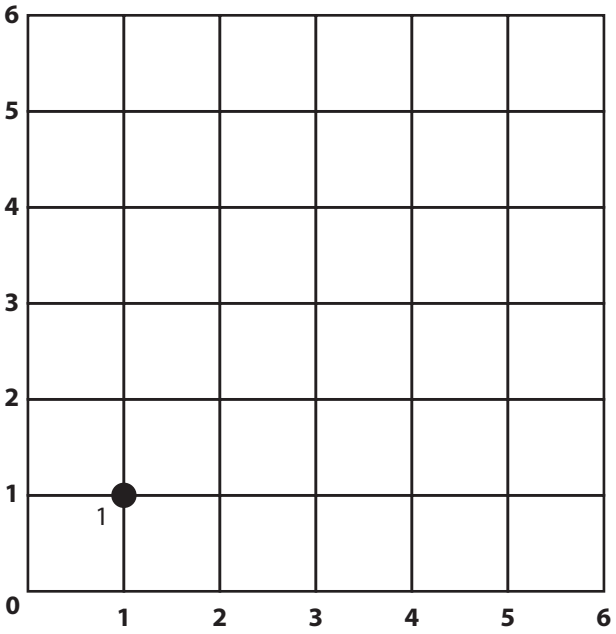

On the grid below, draw and number a dot at each of the ordered pairs on the list. Connect the dots in order to make a picture. The first dot is drawn for you.

(1, 1) ①

(3, 4) ②

(5, 1) ③

(1, 3) ④

(5, 3) ⑤

(1, 1) ⑥

2

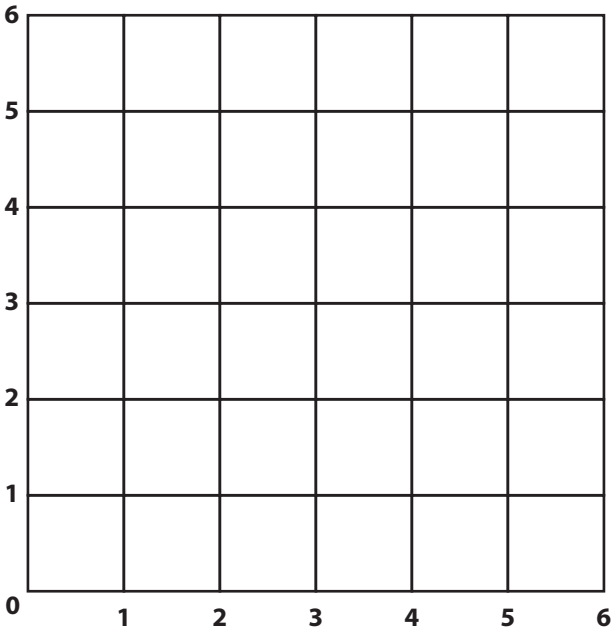

Make up your own dot-to-dot picture on the grid below. Use at least 12 points for your picture. List the coordinates for your picture in order.

(_____, _____) ①
(_____, _____) ②
(_____, _____) ③
(_____, _____) ④
(_____, _____) ⑤
(_____, _____) ⑥
(_____, _____) ⑦
(_____, _____) ⑧
(_____, _____) ⑨
(_____, _____) ⑩
(_____, _____) ⑪
(_____, _____) ⑫
(_____, _____) ⑬
(_____, _____) ⑭
(_____, _____) ⑮
(_____, _____) ⑯
(_____, _____) ⑰

 © The Math Learning Center | mathlearningcenter.org

NAME | DATE

Anthony's Problem page 1 of 2

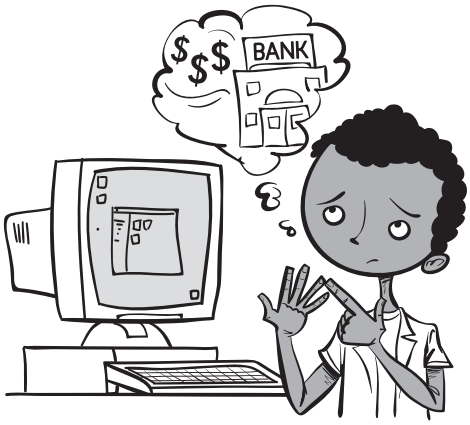

Anthony is a junior in high school. He decided to get a job this summer so he could put some money in his college savings account. His goal was to put $1,000 into his account, but still have time to rest up before school started again. He is a very good math student who loves computers, and he was lucky to be offered a summer job with two different software companies.

Company 1 offered to pay Anthony $1 on the first day and double the amount each day ($1 the first day, $2 the next day, $4 the third day, $8 the fourth day, and so on).

Company 2 offered to pay Anthony $75 every day.

Which job should Anthony accept if he wants to reach his goal of earning $1,000 as quickly as possible?

1 On the next page, fill in the table for each company's payment plan. You can stop as soon as the total amount of money reaches or goes over $1,000 for a plan, and then do the other one.

2 On the next page, graph the running totals for each day. Graph each plan in a different color, and mark the key at the bottom of the sheet to show which is which.

3 Which company's plan turned out to be best? Why?

 © The Math Learning Center | mathlearningcenter.org

NAME | **DATE**

Anthony's Problem page 2 of 2

Company 1 Payment Plan			**Company 2 Payment Plan**		
Day	Daily Amount (Dollars)	Running Total (Dollars)	Day	Daily Amount (Dollars)	Running Total (Dollars)
1	$1		1	$75	
2	$2		2	$75	
3	$4		3	$75	
4	$8		4	$75	
5			5		
6			6		
7			7		
8			8		
9			9		
10			10		
11			11		
12			12		
13			13		
14			14		
15			15		
16			16		
17			17		
18			18		
19			19		
20			20		

 © The Math Learning Center | mathlearningcenter.org

NAME | DATE

Graphing the Two Payment Plans

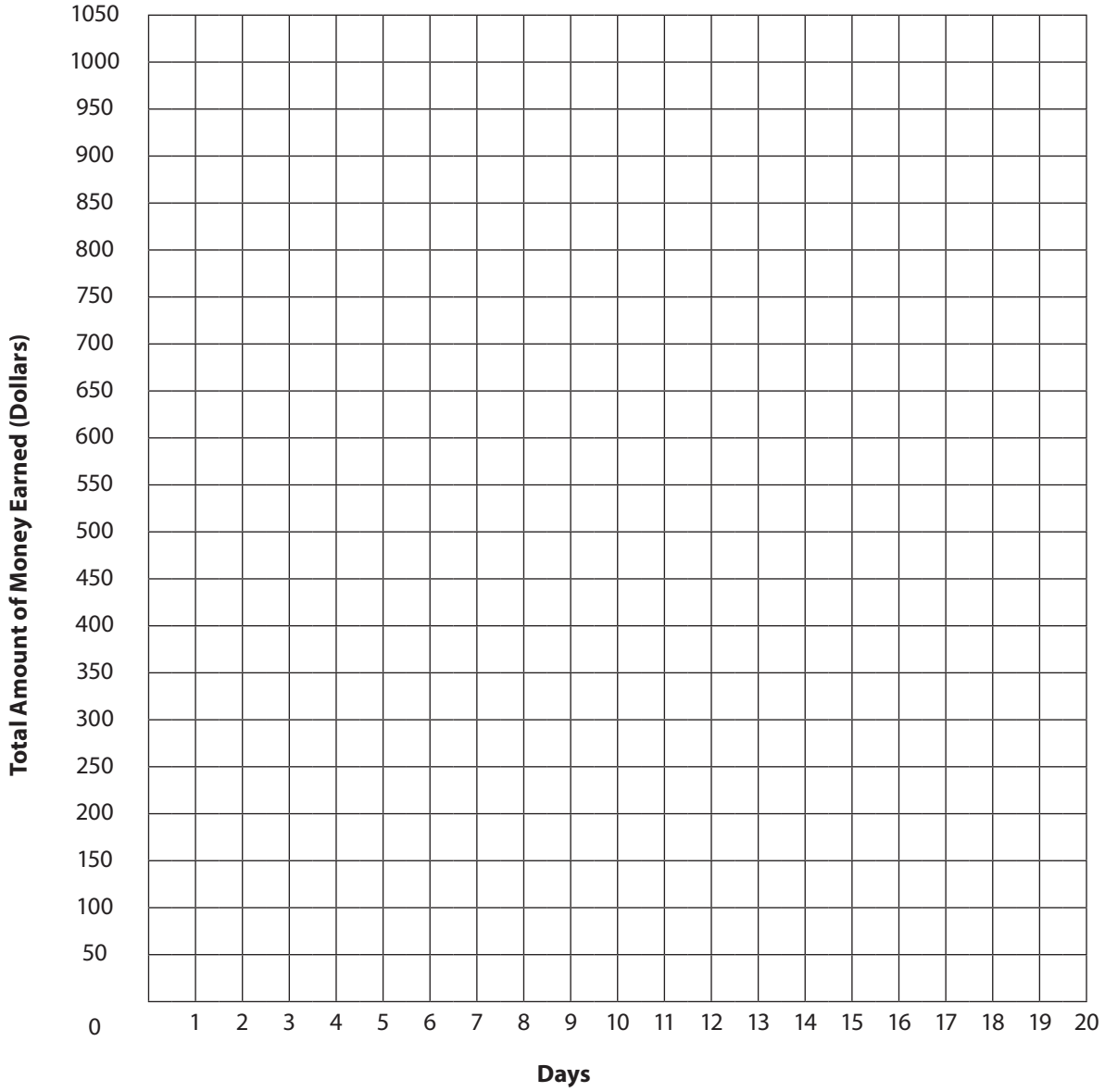

Key	
Plan 1	**Plan 2**

 © The Math Learning Center | mathlearningcenter.org

NAME | DATE

Miranda's Number Patterns

1 Miranda made a number pattern. She started with 4 and added 3 several times. Continue Miranda's pattern: 4, 7, 10, _____, _____, _____, _____.

2 Miranda made another number pattern. She started at 30 and subtracted 3 each time. Continue Miranda's new pattern: 30, 27, 24, _____, _____, _____, _____.

3 Compare Miranda's patterns. Write two observations about how her number patterns are alike, and two observations about how her number patterns are different.

4

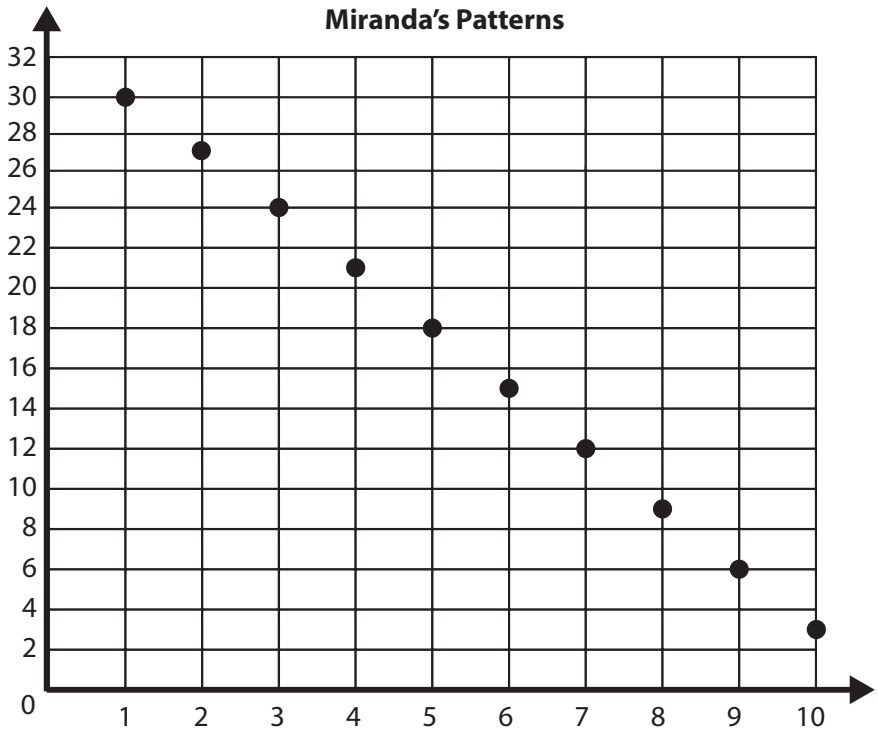

Miranda graphed one of her patterns on the coordinate grid below.

- Did Miranda graph her first or her second pattern? _____
- Label the ordered pairs that Miranda graphed.
- Graph and label the ordered pairs in Miranda's other pattern.

 © The Math Learning Center | mathlearningcenter.org

Work Place Instructions 6A Dragon's Treasure

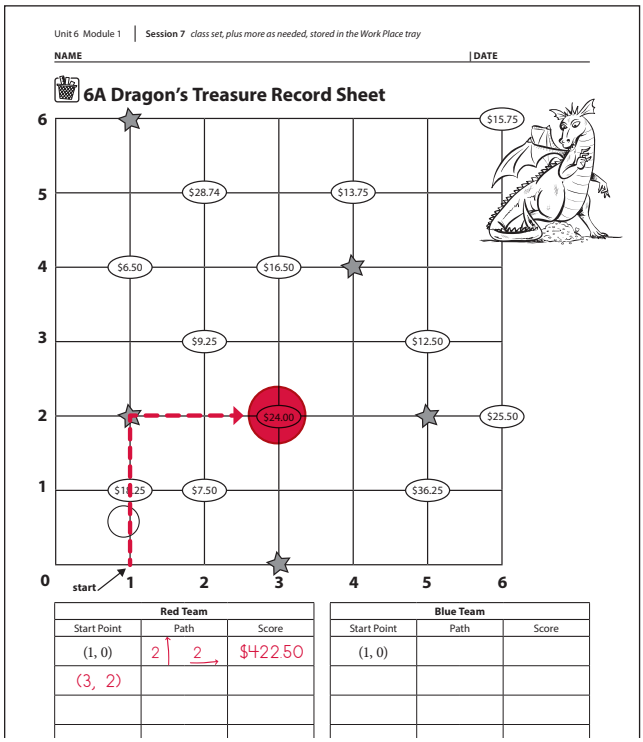
Unit 6 Module 1 | Session 7 *class set, plus more as needed, stored in the Work Place tray*

NAME | DATE

6A Dragon's Treasure Record Sheet

Red Team		
Start Point	Path	Score
(1, 0)	2 ↑ 2 →	$422.50
(3, 2)		

Blue Team		
Start Point	Path	Score
(1, 0)		

Each pair of players needs:

- 1 Dragon's Treasure Record Sheet to share
- 1 red and 1 blue game marker
- 1 die numbered 1–6
- scratch paper

1 Each player rolls the die once to determine who gets to start. Player 1 chooses whether to play for red or for blue.

2 Player 1 places his game marker on the coordinate grid at point (1, 0) and rolls the die. He chooses the best move, and then records his path, his score, and the coordinates of the point on which he landed.

- A player moves his marker the number of spaces he rolled, forward, backward, or sideways, but not diagonally.
- A player collects the value of any gold pieces he lands on along the way.
- If there is one star along the path the player takes, he gets to multiply his total for that turn by 10.
- If there are two stars along the path the player takes, he gets to multiply his total for that turn by 100.
- Once the player has decided on the path he will take, he must record it, using numbers and arrows. He must also record the coordinates for the point on which he lands at the end of his path as the Start Point for his next turn.

> ***Player 1*** *OK, I rolled a 4. I tried some different paths, and I decided to go 2 up and 2 over to the right. On that path, I landed on a gold piece worth $18.25, a star, and another gold piece worth $24.00. I added $18.25 and $24.00 on my scratch paper. I got $42.25, and if you multiply that by 10, you get $422.50.*

3 Player 2 places her game marker on the coordinate grid at point (1, 0) and takes her turn.

4 Players take turns until they've each had five turns.

- Each time a player takes her next turn, she must start at the coordinate point she landed on at the end of her previous turn.

5 Players add their scores for all five turns. The player with the higher score wins the game.

Game Variations

A Use a calculator to check your addition and multiplication.

B Use a copy of the Challenge Record Sheet, and before the game begins, work with your partner to fill in your own values on the dragon's gold pieces.

C Multiply by numbers that are more interesting than 10 and 100. If you decide to use this variation, you and your partner have to agree on the numbers. The second number must be 10 times the first number.

D Use a die numbered 4–9 instead of a die numbered 1–6.

 © The Math Learning Center | mathlearningcenter.org

NAME | DATE

Rita's Robot

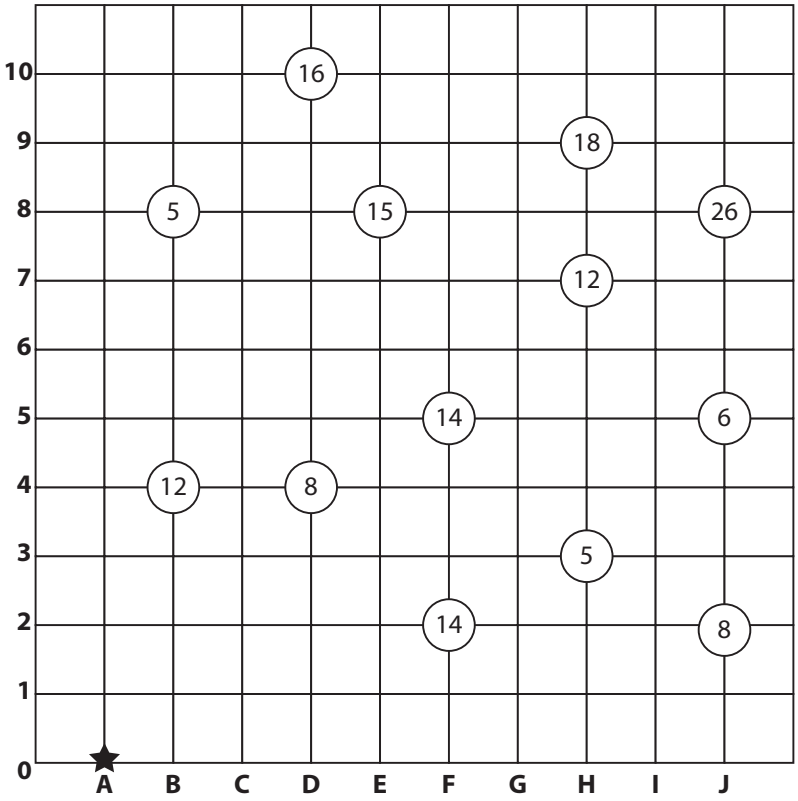

Pirate Rita built a robot to go out and collect treasure for her. She needs to program the robot so it knows where to go on the map.

The robot can collect only 90 gold coins before it has to come back, and it can travel only along the grid lines (not on the diagonals). It can travel only 30 spaces before it runs out of fuel.

Help Pirate Rita program the robot to collect as much treasure as it can carry and return to the starting point before it runs out of fuel. Draw on the map at right, and keep track of the robot's moves on the table below.

Start (A, 0)

Destination Coordinates	Spaces Moved	Running Total of Spaces Moved	Coins Collected	Running Total of Coins Collected

 © The Math Learning Center | mathlearningcenter.org

NAME | **DATE**

Triangles Record Sheet

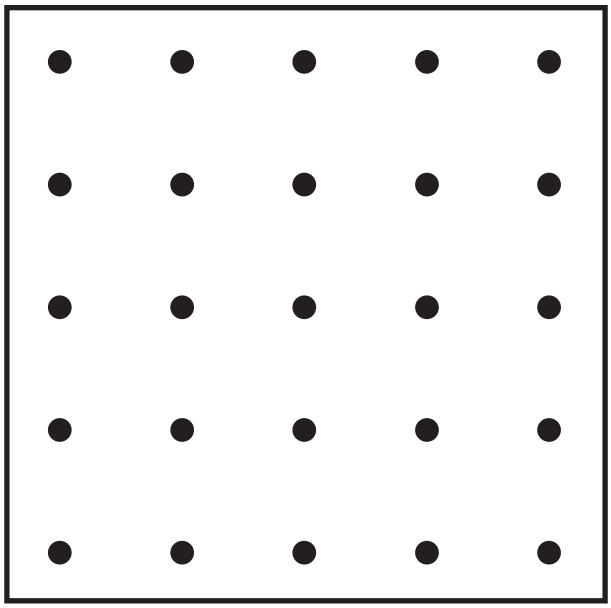

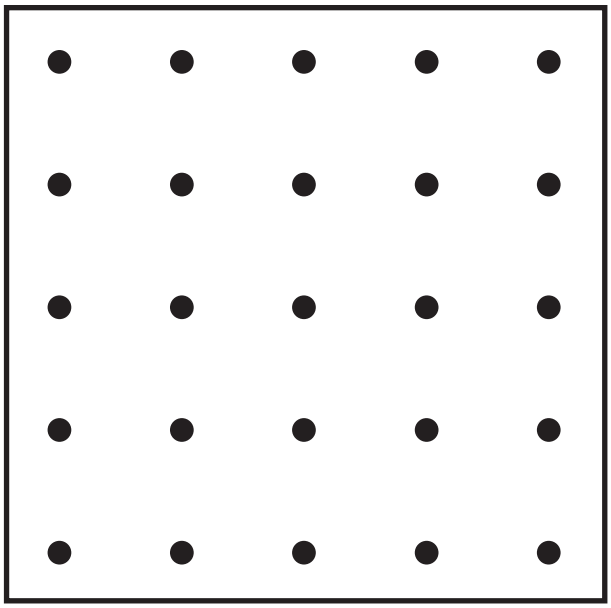

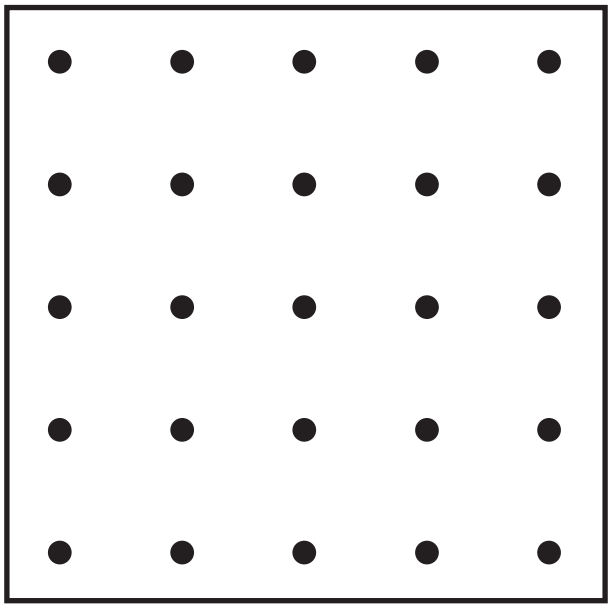

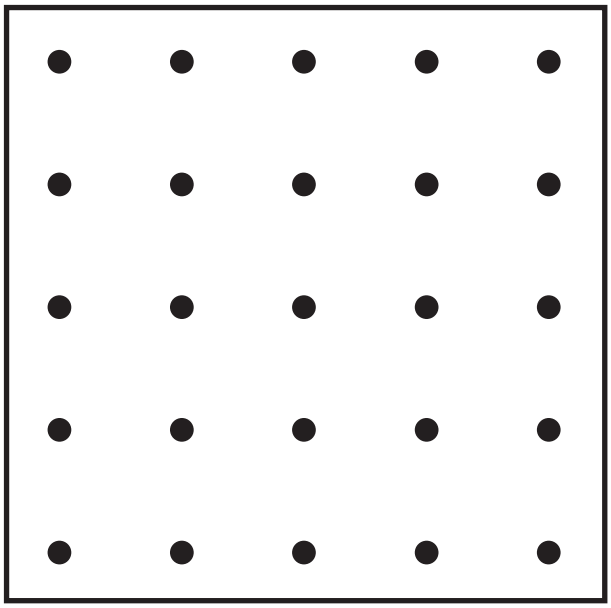

 © The Math Learning Center | mathlearningcenter.org

NAME | DATE

More Geoboard Triangles

Remember that you can classify and describe triangles in two different ways:

by the size of their angles		
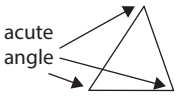	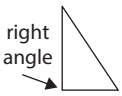	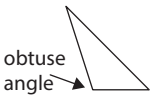
Acute Triangle All 3 angles are acute.	**Right Triangle** One of the angles is a right angle.	**Obtuse Triangle** One of the angles is obtuse.

by the length of their sides		
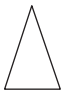	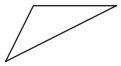	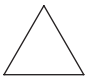
Isosceles Triangle Two sides are the same length.	**Scalene Triangle** Each side is a different length.	**Equilateral Triangle** All 3 sides are the same length.

1 Follow the instructions below each geoboard to draw some different triangles.
Hint Build your triangles on a geoboard first. Then copy them onto the paper.

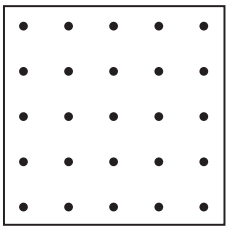 an acute triangle	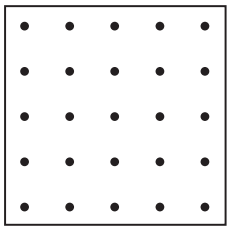 an obtuse triangle	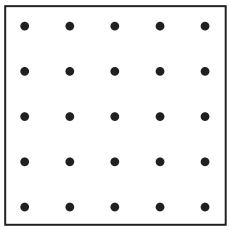 a right triangle that is also isosceles
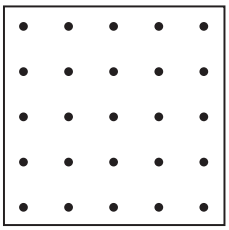 a right triangle that is also scalene	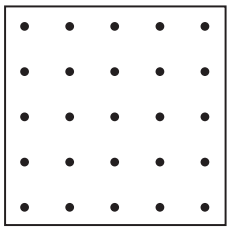 an obtuse triangle that is also isosceles	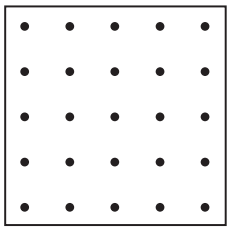 a scalene triangle that is not obtuse

2

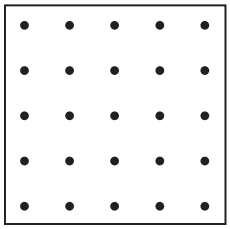

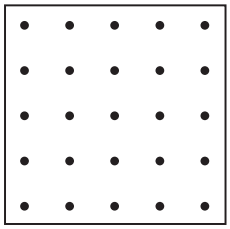

CHALLENGE Dana says it is impossible to draw a right triangle that is also acute. Do you agree with her? Why or why not? Use the geoboards below to test your ideas. Explain your ideas in writing.

 © The Math Learning Center | mathlearningcenter.org

NAME | **DATE**

Thinking About Quadrilaterals page 1 of 2

1

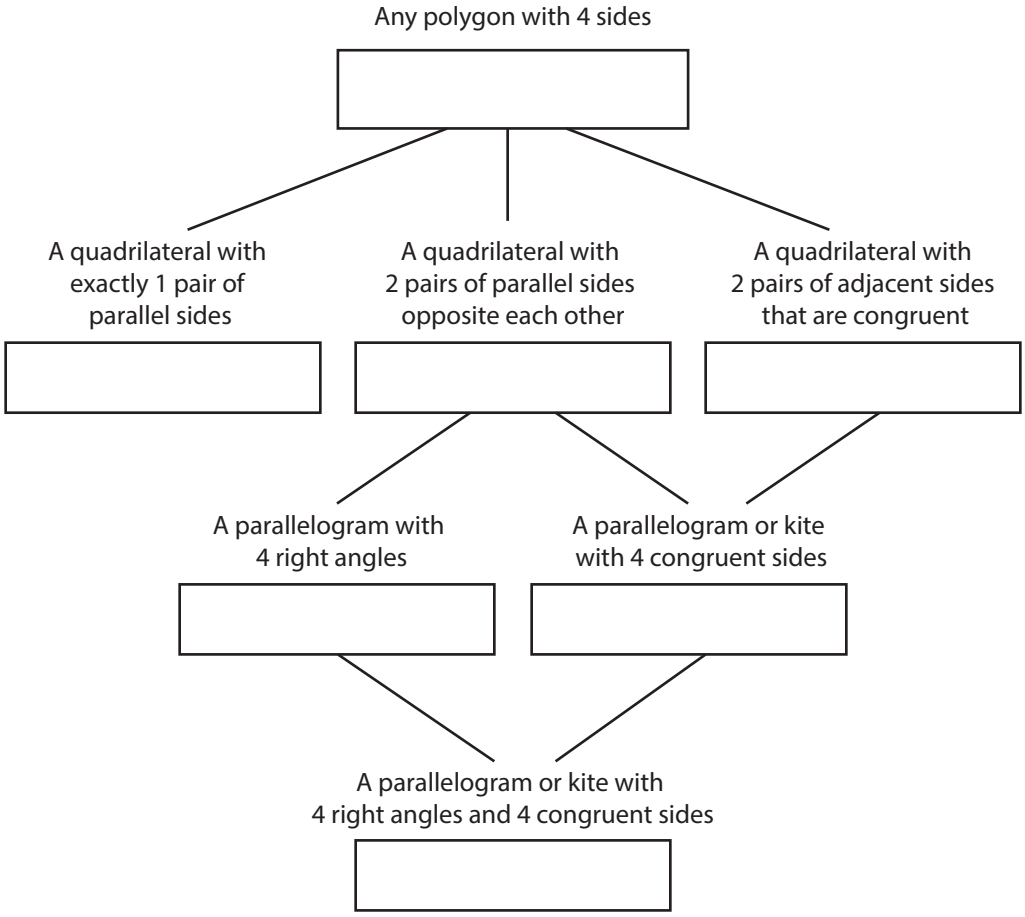

Fill in the hierarchy of quadrilaterals below.

a Sketch an example of each shape beside or below its box on the chart.

b Then use the information to help answer the questions on this page and the next.

2 Compare a rhombus and a square. List two ways in which they are alike, and two ways in which they are different.

 © The Math Learning Center | mathlearningcenter.org

NAME | **DATE**

Thinking About Quadrilaterals page 2 of 2

3 Why do people say that a square is a special kind of rectangle?

4 Lily says that a square is a special kind of rhombus. Do you agree with her? Explain your answer.

5 Jared says that a trapezoid has 2 sides parallel so it must be a parallelogram. Do you agree with him? Explain your answer.

6 Square is the most specific name for a quadrilateral with 4 right angles and 4 congruent sides. List all the other names for a square (there are at least 4 of them).

7 **CHALLENGE** Is a rhombus also a kite? Why or why not?

 © The Math Learning Center | mathlearningcenter.org

NAME | DATE

Perimeters & Trapezoids

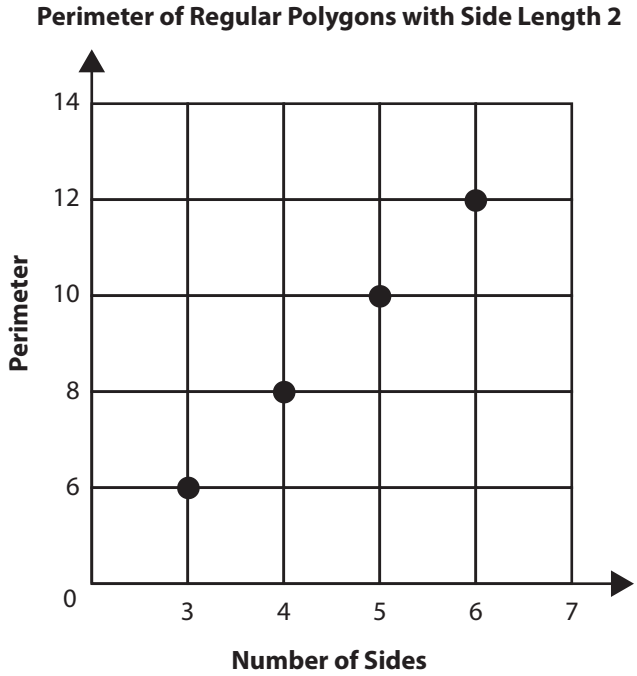

This graph represents the perimeters of regular polygons (triangles, squares, pentagons, and hexagons) that have the same side lengths.

1 What does the 4 in the point (4, 8) represent?

2 What does the 8 in the point (4, 8) represent?

3 What does the point (6, 12) represent?

4 Kevin says, "A trapezoid is a special quadrilateral, so a quadrilateral has all of the properties of a trapezoid." Do you agree with Kevin? Explain your answer.

 © The Math Learning Center | mathlearningcenter.org

NAME | DATE

The Logic of Quadrilaterals Challenge

1

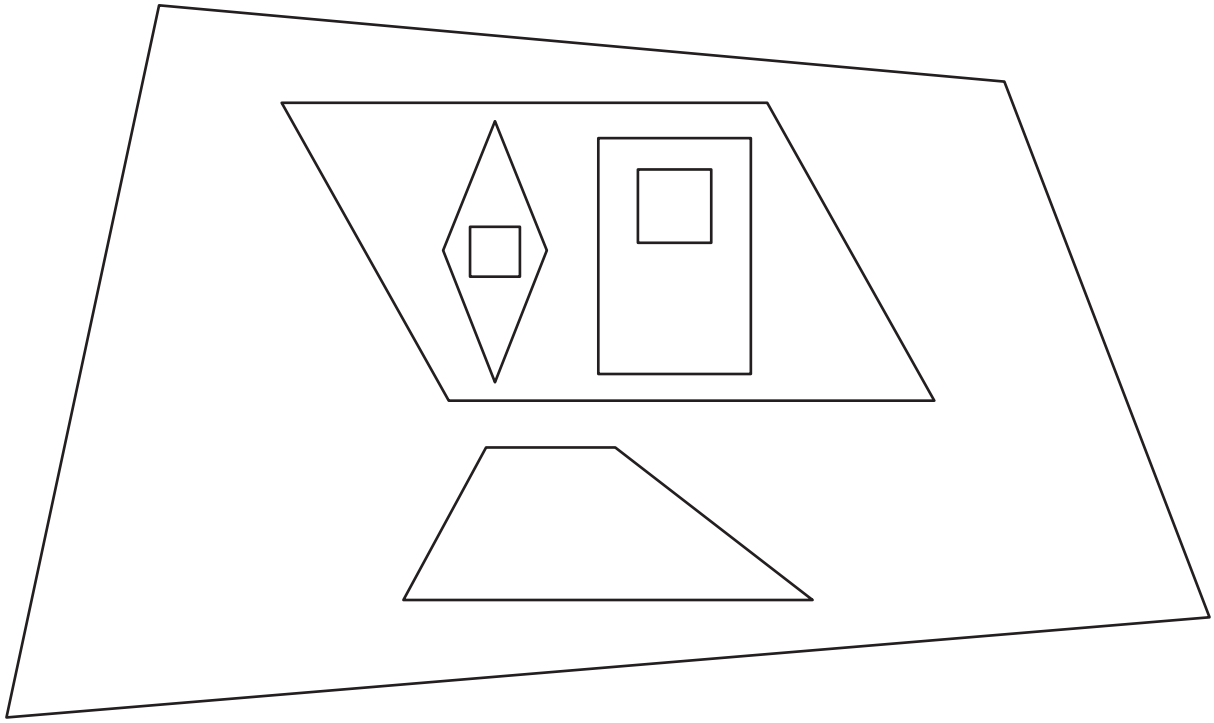

Label each shape in this diagram with the name that describes it most exactly.

2 Why is the trapezoid inside the quadrilateral but outside the parallelogram?

3 Why are there a rhombus and a rectangle inside the parallelogram?

4 Why are there two squares, one inside the rhombus and one inside the rectangle?

5 Write at least two other observations to explain why the shapes in this diagram have been placed where they are in relation to each other.

 © The Math Learning Center | mathlearningcenter.org

NAME | DATE

Quad Construction

Use a ruler marked in inches and the grid lines below to draw the following figures.

1 A trapezoid with at least one right angle, one side length of $1\frac{7}{8}$ inches and one side length of $2\frac{5}{8}$ inches.

2 A parallelogram that is not a rectangle, with an area of 18 square units. (The smallest square on the grid has an area of 1 square unit.) Label your drawing to prove that the area is 18 square units.

3 A parallelogram with 4 right angles and an area of 32 square units. Label your drawing to prove that the area is 32 square units.

4 A parallelogram that is not a rectangle, with an area of 32 square units. Label your drawing to prove that the area is 32 square units.

 © The Math Learning Center | mathlearningcenter.org

NAME | DATE

Properties of Parallelograms

Use the diagrams below to answer the following questions.

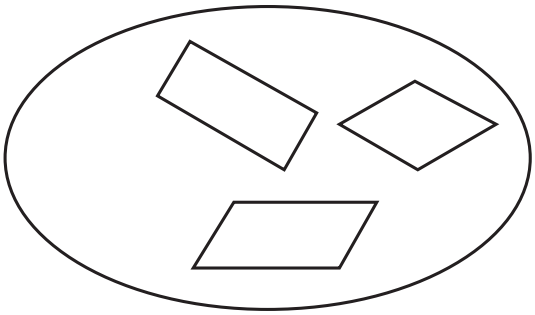

Parallelograms

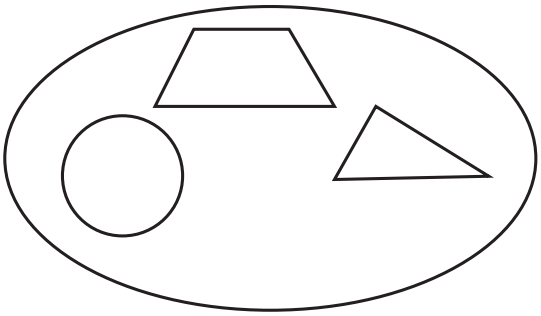

Not Parallelograms

1 List three properties of a parallelogram.

2 Fill in the bubbles beside the other names that fit *all* parallelograms.

○ rectangles ○ quadrilaterals ○ polygons ○ rhombuses

3 Add one shape to each of the diagrams at the top of the page.

4 Why can't trapezoids be classified as parallelograms?

5 Circle the word to tell if each statement below is true or false.

a If the opposite sides on a parallelogram are parallel and congruent, then rectangles are parallelograms. True False

b If rectangles have 4 right angles, then all parallelograms must be rectangles. True False

c If parallelograms have 4 sides, then all quadrilaterals must be parallelograms. True False

 © The Math Learning Center | mathlearningcenter.org

NAME | DATE

Baseball Box Labels page 1 of 2

Brad's brother, Matt, wants to ship some marbles. He is going to use some of Brad's baseball boxes. Brad tells him that he can take some partially labeled boxes, if Matt will finish filling in the labels and then give them to Brad so he'll know which boxes Matt took. None of the boxes have a dimension that is just one ball.

1 Matt found a box with this label. He could see that one side of the box was 2 balls wide. Complete the label.

12	×	6	=	_____
# of balls in layer		# of layers		total number of balls
(____ × ____)	×	_____	=	_____

2 Brad found a blank label for a box that was twice as tall as the box in problem 1, and had the same size base. Complete the label.

_____	×	_____	=	_____
# of balls in layer		# of layers		total number of balls
(____ × ____)	×	_____	=	_____

3 Complete the labels for these boxes.

a

_____	×	_____	=	_____
# of balls in layer		# of layers		total number of balls
(4 × 5)	×	3	=	_____

(continued on next page)

 © The Math Learning Center | mathlearningcenter.org

NAME | DATE

Baseball Box Labels page 2 of 2

b

_____	×	_____	=	48
# of balls in layer		# of layers		total number of balls
(2 × 8)	×	_____	=	_____

c

_____	×	_____	=	52
# of balls in layer		# of layers		total number of balls
(____ × ____)	×	13	=	_____

4 **CHALLENGE** Matt found a label on the floor that had only the total number of balls, 72. What are three completely different boxes that the label could belong to?

_____	×	_____	=	72
# of balls in layer		# of layers		total number of balls
(____ × ____)	×	_____	=	_____

_____	×	_____	=	72
# of balls in layer		# of layers		total number of balls
(____ × ____)	×	_____	=	_____

_____	×	_____	=	72
# of balls in layer		# of layers		total number of balls
(____ × ____)	×	_____	=	_____

 © The Math Learning Center | mathlearningcenter.org

NAME | DATE

Baseballs Packed in Cube-Shaped Boxes

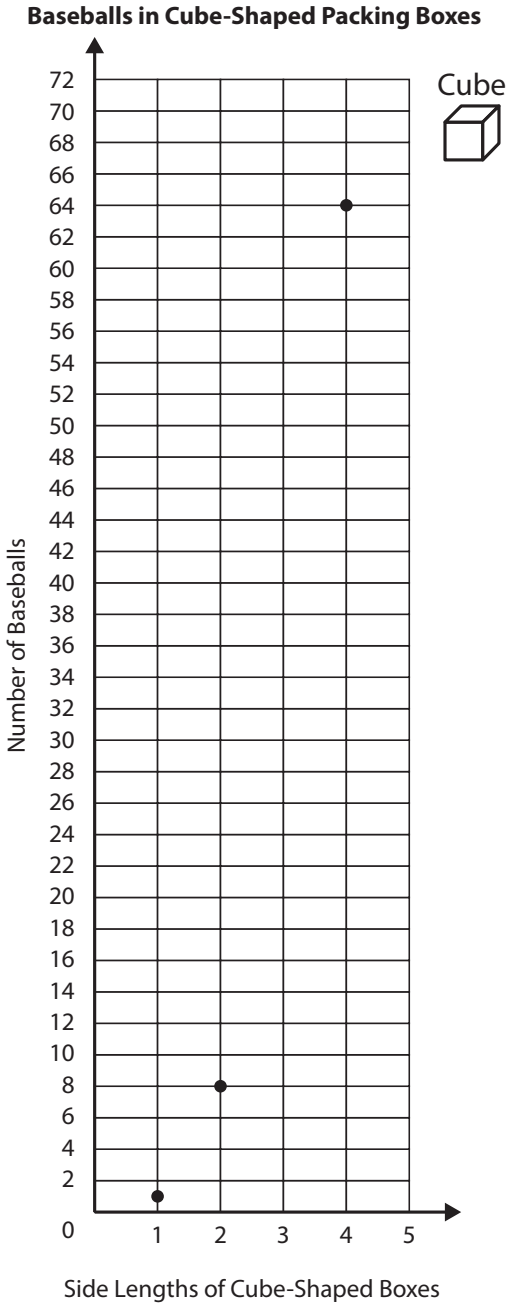

Brad likes to package his baseballs in cube-shaped boxes when he can because they're easy to pack and ship. The graph to the right shows how many baseballs fit into different sizes of cube-shaped boxes. For example, the point at (1,1) shows that a cube-shaped box that is 1 unit long, 1 unit wide, and 1 unit high holds 1 baseball.

Use the information on the graph to answer these questions.

1 What does the point (2,8) represent?

2 What does the point (4,64) represent?

3 How many balls does a $3 \times 3 \times 3$ box hold?

4 Plot the point on the graph that represents how many balls a $3 \times 3 \times 3$ box holds.

5 Steven says that the point (2,8) is incorrect because 2×2 is 4, not 8. Do you agree with Steven? Explain your answer.

 © The Math Learning Center | mathlearningcenter.org

NAME | DATE

Packing Matt's Marbles

Matt is ready to pack his marbles into packing cartons (large boxes) he got from Brad yesterday. The illustrations show the size of an individually boxed baseball and an individually boxed marble, along with one example of a packing carton. How many marbles will fit into each large carton with the dimensions (in units of baseball boxes) below? Show your work.

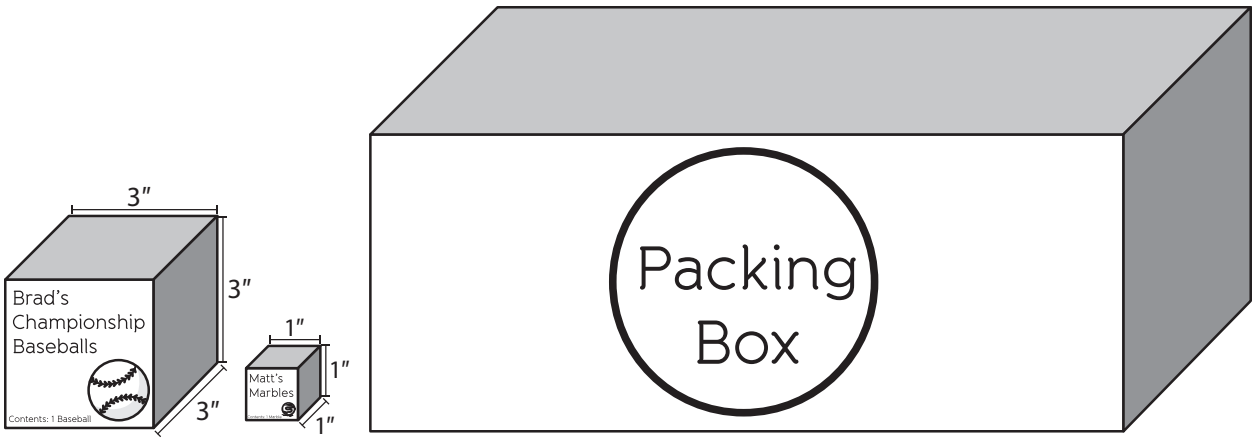

1 2 × 6 × 6

2 2 × 6 × 12

3 4 × 5 × 3

4 2 × 8 × 3

5 4 baseballs in one layer, with 13 layers

 © The Math Learning Center | mathlearningcenter.org

NAME | DATE

Graphing & Geometry Review

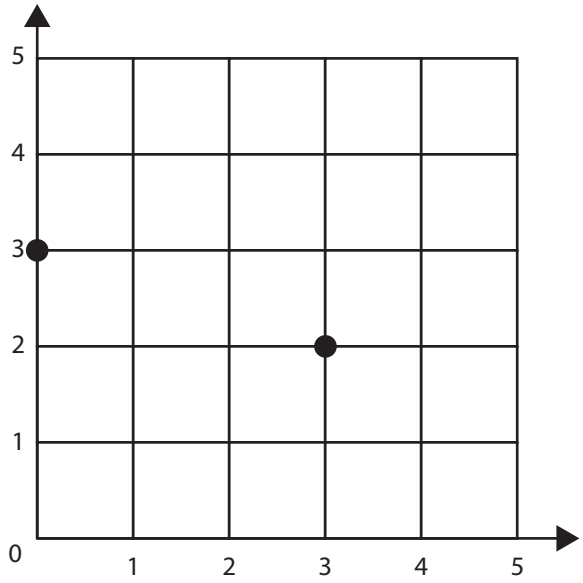

1 Write the coordinates of the points in the graph. (___, ___) (___, ___)

2 Graph and label these points on the graph: (2,1), (2,5), and (1,4).

3 Connect four of the points on the graph to form one of these figures: rectangle, square, rhombus, or kite. Write the name of the figure you formed, and list 3 of its properties.

4 Does a square have all of the properties of a rhombus, or does a rhombus have all of the properties of a square? Use words and labeled sketches to explain.

5 How many balls can Brad put in a box that has 6 × 6 balls in the bottom layer and 5 layers? Show your work.

 © The Math Learning Center | mathlearningcenter.org

Work Place Instructions 6B Polygon Search page 1 of 2

Each pair of players needs:

- 2 Polygon Search Record Sheets
- 2 spinner overlays
- 2 regular pencils, 2 red pencils, and 2 blue pencils
- 2 rulers
- 2 privacy screens (such as folders or books)

1 Working behind privacy screens, both players spin three times to determine which polygons they will draw on the left coordinate grid, titled "My Board," on their record sheets.

- Players may draw their polygons anywhere on the board.
- Each shape must have an area of at least 4 square units.
- Each vertex must be placed where the x- and y-coordinates cross.
- Polygons must not touch each other or share any vertices.

2 After both players have drawn their shapes without letting their partner see, players decide who will be Player 1 and who will be Player 2.

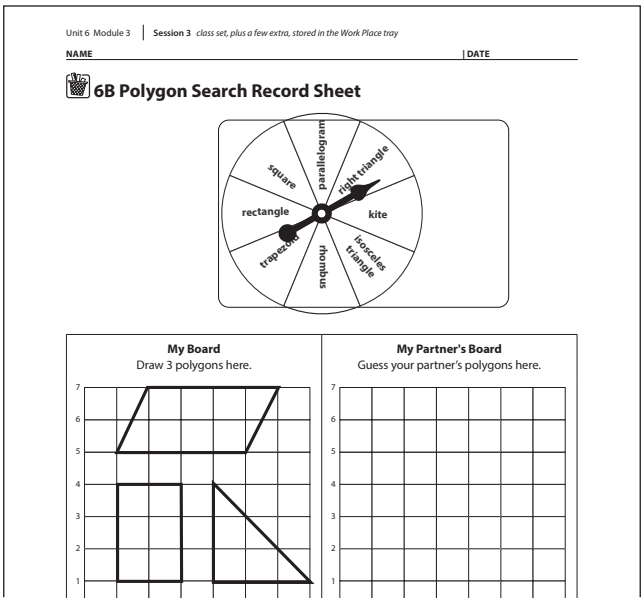

Player 1 *OK, I'm ready! Are you finished spinning and drawing your three shapes yet?*

3 Player 1 calls out an ordered pair. Player 2 marks the ordered pair on his board to see if it falls on any part of one of his polygons, and gives Player 1 one of four responses:

- Hit—if the ordered pair is on a side of a polygon.
- Vertex—if the ordered pair is on a vertex of a polygon.
- Interior—if the ordered pair is inside a polygon.
- Miss—if the ordered pair does not land on or inside a polygon.

4 Player 1 marks the ordered pair on the right coordinate grid, titled "My Partner's Board," with:

- A red dot for a hit
- A red "V" for a vertex
- A red "I" for interior
- A blue dot for a miss

 © The Math Learning Center | mathlearningcenter.org

Work Place Instructions 6B Polygon Search page 2 of 2

5 Players take turns repeating steps 4 and 5, calling and marking ordered pairs in an attempt to locate and correctly identify all three polygons on the partner's coordinate grid.

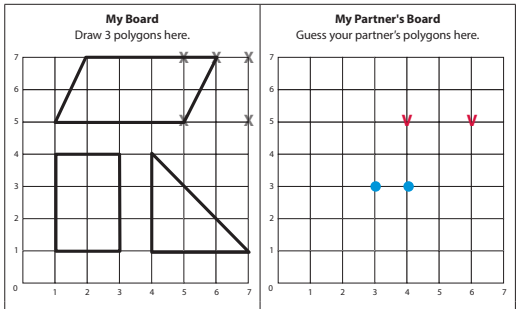

Player 1

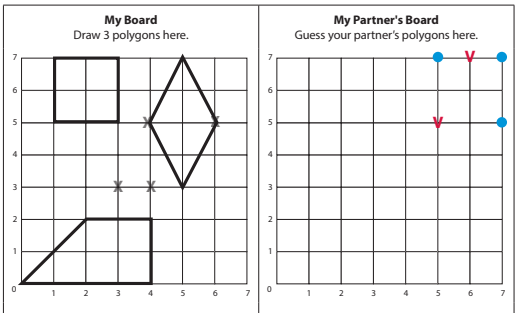

Player 2

Player 2 *I want coordinate (6,7).*

Player 1 (Marks his board at (6,7).) *Vertex!*

Player 2 *Score! I got two of your vertices so far!*

6 When a player believes he can identify one of his partner's polygons, he must give the most specific name for the polygon and report two of its properties. His partner must tell him whether or not he is correct.

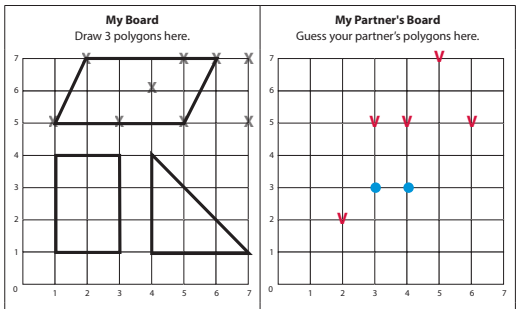

Student A

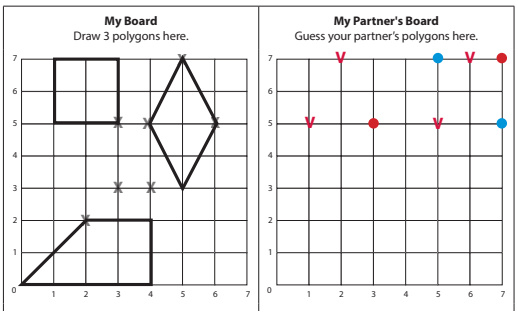

Student B

Player 2 *I think I know one of your shapes. It's a parallelogram—see, I've got all the vertices marked for one.*

Player 1 *You're right, but you have to tell two properties.*

Player 2 *A parallelogram has 2 pairs of parallel sides, and it's a quadrilateral.*

7 The game ends when one player has located and correctly identified the names and at least two properties for all three polygons her partner constructed on his game board.

Game Variations

A Players may play for a set time. The player with the most hits wins.

B Two players may play as a team against another pair.

 © The Math Learning Center | mathlearningcenter.org

NAME | DATE

Finding Volume

1

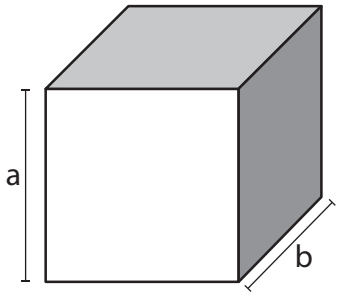

Measure the dimensions of the rectangular prisms below in inches. Then find the volume of each prism in cubic inches. Remember to label your answers.

Volume = _____

note: a = b

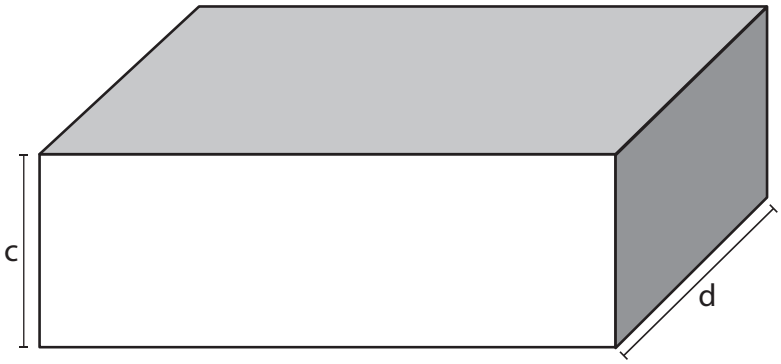

Volume = _____

note: 2 × c = d

2 Matt measured the dimensions of a box and found that the area of the base is 16 in^2 and the height is 64 in. What is the volume of the box? Show your work.

3 Matt's friend, Franny, found that the volume of a rectangular prism was 96 in^3. She remembered that the area of the base was 16 in^2. What was the height of the box? Show your work.

 © The Math Learning Center | mathlearningcenter.org

NAME | DATE

Volumes Record Sheet

1 Follow the instructions to find and record the volume of 9 *different* rectangular prisms.

- Choose a prism.
- Measure its dimensions (length, width, and height) in centimeters, and record them on this sheet.
- Use the formula (length × width × height) to find its volume in cubic centimeters (cm).
- Label all your measurements correctly.

	Letter of Prism	Dimensions of Prism in cm			Volume of Prism in cm^3
		Length	Width	Height	
ex	Z	6	3	4	$6 \times 3 \times 4 = 72\ m^3$

2 Did any of the prisms you measured have the same volume? If so, which ones? How do the length, width, and height of those prisms compare?

3 Can you find one prism you measured that has twice the volume of another prism you measured? How do the length, width, and height of those prisms compare?

 © The Math Learning Center | mathlearningcenter.org

NAME | DATE

Tank Volume

1 At a pet store, the volume of a tank or kennel depends on the size of the pet. Use the information in the pictures to write and solve an equation for the volume of each tank, cage, or kennel. Label your answers with the correct units.

ex

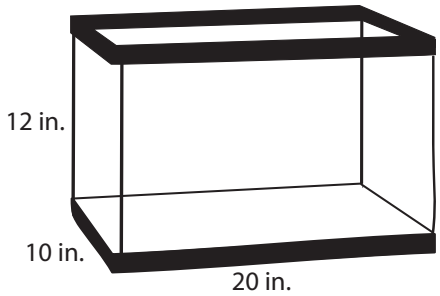

Equation 20 × 10 × 12 = 2,400

Fish Tank Volume 2,400 n^3

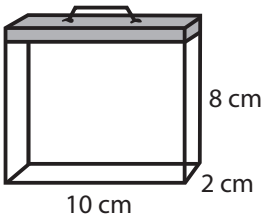	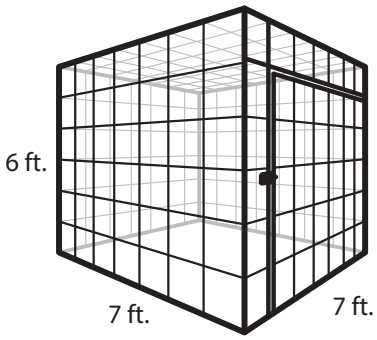
Equation	Equation
Ant Farm Volume	Dog Kennel Volume

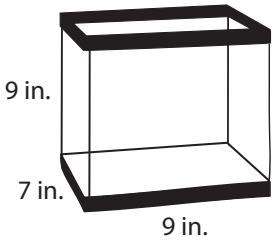	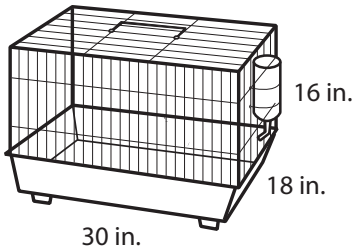
Equation	Equation
Scorpion Tank Volume	Guinea Pig Cage Volume

 © The Math Learning Center | mathlearningcenter.org

Work Place Instructions 6C Volume Bingo

Each pair of players needs:

- 2 Volume Bingo Game Boards
- 2 Volume Bingo Record Sheets
- 1 spinner overlay
- game markers (about 20 in each of two different colors)

1

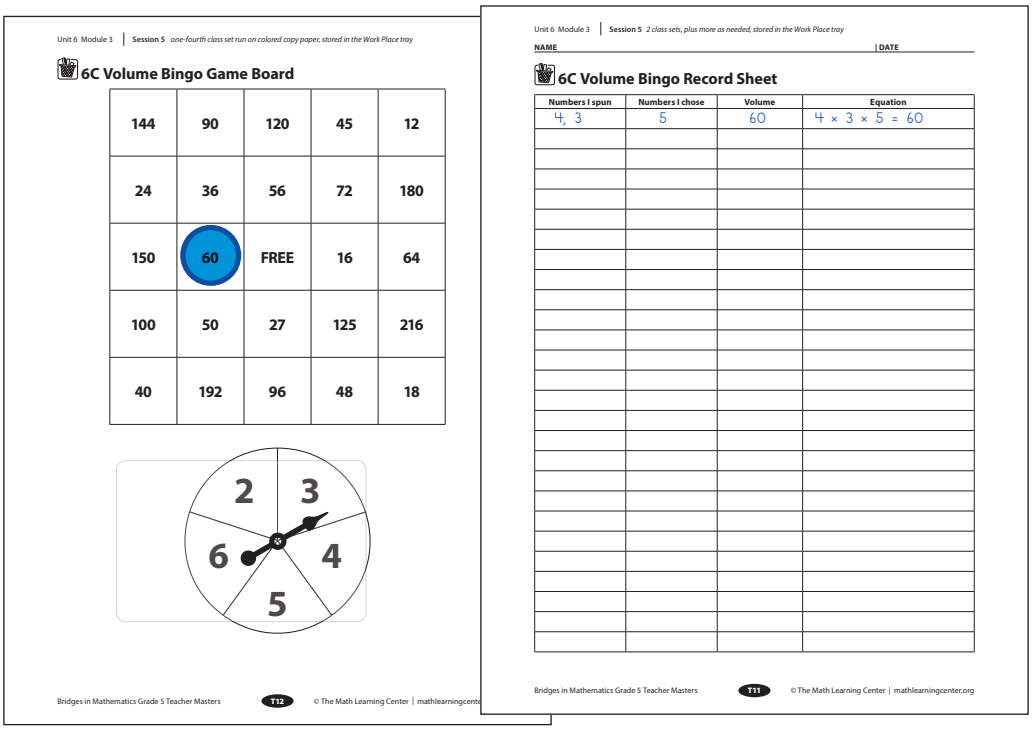

Players decide who will be Player 1 and who will be Player 2.

2 Player 1 spins twice and records the digits on her record sheet under "Numbers I spun."

3 Then, Player 1 thinks of a third factor that will result in a volume listed on her game board when multiplied by the two numbers that she spun.

4 Player 1 marks the volume chosen on her game board with a game marker, then records the following information on her record sheet: number chosen, volume covered on the game board, and the equation created.

Unit 6 Module 3 | **Session 5** *one-fourth class set run on colored copy paper, stored in the Work Place tray*

6C Volume Bingo Game Board

144	90	120	45	12
24	36	56	72	180
150	60	FREE	16	64
100	50	27	125	216
40	192	96	48	18

Bridges in Mathematics Grade 5 Teacher Masters T12 © The Math Learning Center | mathlearningcenter

Unit 6 Module 3 | **Session 5** *2 class sets, plus more as needed, stored in the Work Place tray*

NAME | DATE

6C Volume Bingo Record Sheet

Numbers I spun	Numbers I chose	Volume	Equation
4, 3	5	60	4 × 3 × 5 = 60

Bridges in Mathematics Grade 5 Teacher Masters T11 © The Math Learning Center | mathlearningcenter.org

5 Player 2 checks Player 1's work and then takes a turn.

6 If a player cannot think of a third factor that makes an uncovered volume on her game board, the turn is lost.

7 Players take turns until one player covers five spaces in a row vertically, horizontally, or diagonally.

Game Variations

A Partners team up to play against another pair.

B Players play a shorter game where they cover three or four spaces in a row.

C Players use the Challenge Game Board and spinner for a more difficult game.

NAME | DATE

Volume Problems page 1 of 3

1

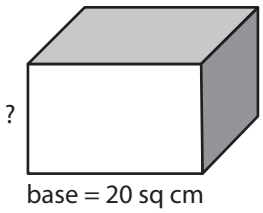

The volume of a rectangular prism is 140 cubic centimeters. The area of the base of the prism is 20 square centimeters.

- Do you have enough information to find the height of the prism?
- If not, what information do you need? If so, what is the height?

2

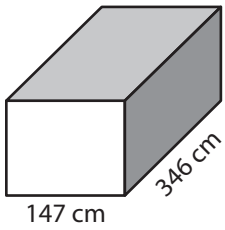

The base of a rectangular prism is 147 centimeters by 346 centimeters.

- Do you have enough information to find the volume of the prism?
- If not, what information do you need? If so, what is the volume?

3

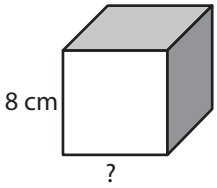

The volume of a rectangular prism with a square base is 200 cubic centimeters and the height is 8 centimeters.

- Do you have enough information to find the length of the rectangular prism?
- If not, what information do you need? If so, what is the length of the rectangular prism?

4

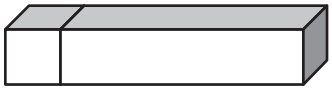

Rectangular prism A has a volume of 38 cm^3 and rectangular prism B has a volume of 168 cm^3. What is the volume of the figure formed by putting A and B together? Show your work.

(continued on next page)

 © The Math Learning Center | mathlearningcenter.org

NAME | DATE

Volume Problems page 2 of 3

5 Miguel says you only need to measure one edge of a cube to find its volume. Do you agree with him? Why or why not? Use numbers, labeled sketches, and words to explain your answer.

6

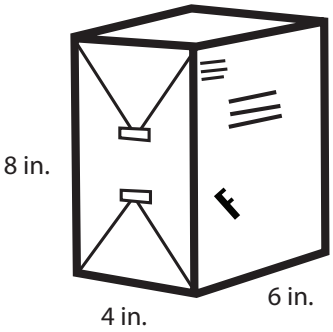

Mia has already measured the dimensions of this packing box. Help her find the volume. Show your work.

7

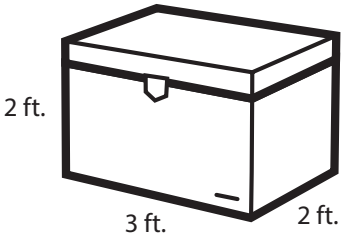

Brandon is going on a fishing trip with his family. He wants to find the volume of the family's ice chest. Which expression should he use?

○ 2×3 ○ $3 \times 2 \times 2$ ○ $3 + 2 + 2$ ○ $(3 \times 2) - 2$

8

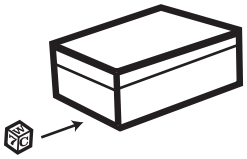

Jeff's little brother is trying to find out how many alphabet blocks will fit into a shoebox. He is measuring:

○ the volume of the shoebox ○ the area of the shoebox ○ the length of the shoebox

(continued on next page)

 © The Math Learning Center | mathlearningcenter.org

NAME | DATE

Volume Problems page 3 of 3

9 Which of these situations is about volume?

- ◯ determining the amount of fencing it takes to go around a square garden
- ◯ determining how many tiles it will take to cover the kitchen floor
- ◯ determining how many rectangular containers of food will fit into a freezer

10 Vanesa wants to find the volume of her lunchbox. Which of these units should she use?

◯ cubic feet ◯ cubic inches ◯ cubic yards

11

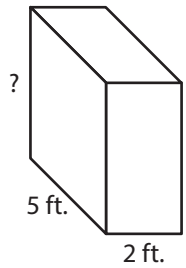

The volume of this rectangular solid is 40 cubic feet. What is its height? Show your work.

12

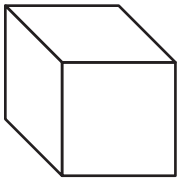

CHALLENGE The volume of this cube is 216 cubic inches. What is the length of each edge? Show your work.

 © The Math Learning Center | mathlearningcenter.org

NAME | DATE

Pet Snacks

1 The pet store sells boxes of pet food and snacks in four sizes. Write and solve an equation to find the volume of each box. Label your answers with the correct units.

a

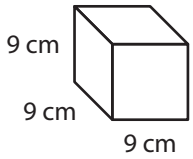

Equation

Volume

b

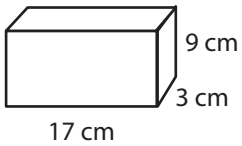

Equation

Volume

c

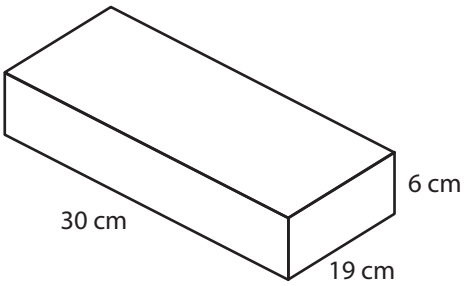

Equation

Volume

d

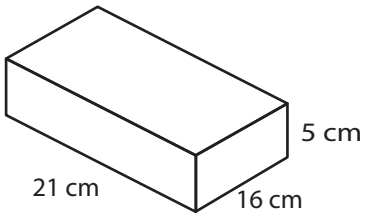

Equation

Volume

2 Use the information above to solve these problems.

a How much more is the volume of box c than the volume of box a? Show your work.

b What is the combined volume of boxes b and d? Show your work.

c Jenny bought 3 boxes of Yummy Dog Snacks, the same size as shown in d above. What is the total volume of the 3 boxes put together? Show your work.

 © The Math Learning Center | mathlearningcenter.org

NAME | DATE

More of Caleb's Flags page 1 of 2

Caleb just got an order for 2 more flags. Use his sketch plans to figure out how many square feet of cloth it will take to make each flag.

1 The first order is for a flag that is $2\frac{1}{2}$ feet wide and $4\frac{1}{2}$ feet long.

a Write an expression to represent the area of this flag.

b Here are three different estimates for the answer. Choose the one that is most reasonable, and explain why it is most reasonable.

○ 9 square feet ○ 10 square feet ○ 11 square feet

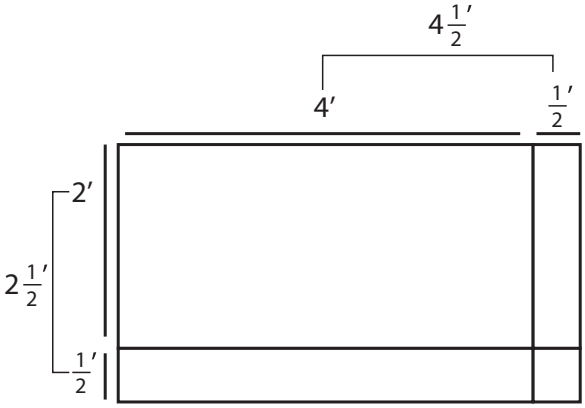

c Here is the plan Caleb has sketched out for this flag. Use his sketch to solve the problem. Show all of your work.

It will take _____ square feet of cloth to make this flag.

(continued on next page)

 © The Math Learning Center | mathlearningcenter.org

NAME | DATE

More of Caleb's Flags page 2 of 2

2 The second order is for a flag that is $3\frac{1}{2}$ feet wide and $4\frac{3}{4}$ feet long.

a Write an expression to represent the area of this flag.

b Here are three different estimates for the answer. Choose the one that is most reasonable, and explain why it is most reasonable.

○ 12 square feet ○ 14 square feet ○ 16 square feet

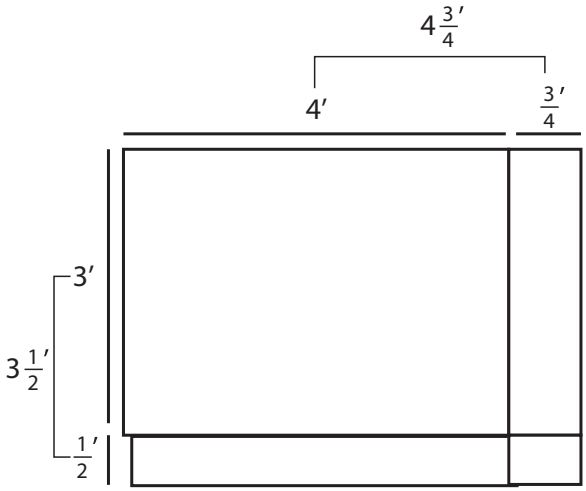

c Here is the plan Caleb has sketched out for this flag. Use his sketch to solve the problem. Show all of your work.

It will take _____ square feet of cloth to make this flag.

3 **CHALLENGE** Find at least two different pairs of dimensions for a flag that has an area of $8\frac{1}{2}$ square feet. Show your work.

 © The Math Learning Center | mathlearningcenter.org

NAME | DATE

Aaron's Arrays

1 Aaron is setting up an array to solve $2\frac{1}{3} \times 4\frac{1}{4}$.

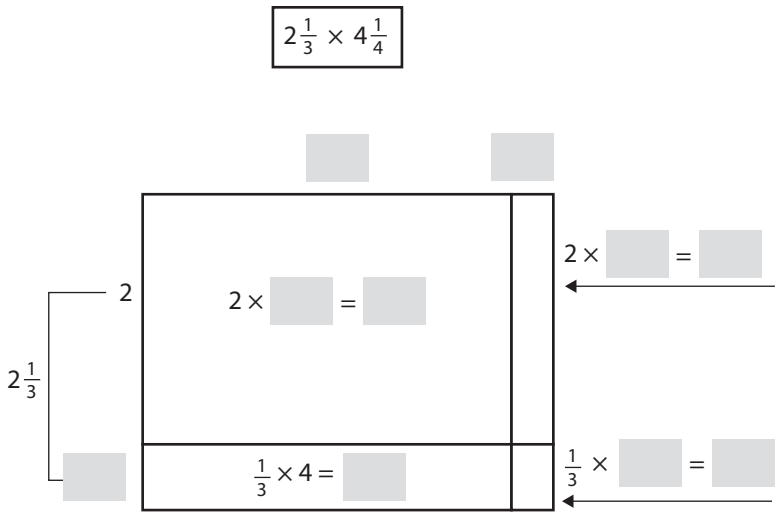

a Fill in the blanks on the array.

b $2\frac{1}{3} \times 4\frac{1}{4}$ = _____ + _____ + _____ + _____ = _____

2 Aaron needs to solve $1\frac{4}{5} \times 2\frac{1}{2}$.

a Sketch and label an array that shows $1\frac{4}{5} \times 2\frac{1}{2}$.

b $1\frac{4}{5} \times 2\frac{1}{2}$ = _____ + _____ + _____ + _____ = _____

3 Fill in the blanks:

a $3\frac{1}{2} \times 14$ = _____ × 7 = _____

b $32 \times 2\frac{1}{4} = 16 \times$ _____ = _____

c 24 × _____ = 12 × 15 = _____

Review

4 Solve. Use the strategy that makes the most sense to you.

49.5	27.25	30.01	62.50
+ 53.6	× 16	− 26.49	× 24

 © The Math Learning Center | mathlearningcenter.org

NAME | DATE

Thinking About Flags

Every country in the world has its own flag. Every state in the United States also has its own flag. Cities, sports teams, colleges, and high schools often have their own flags as well. Flags are designed to tell a story about a group of people or an organization. A country's flag often tells something about the history of that country. For example, the American flag still has 13 red and white stripes, which stand for the original 13 colonies. There are also 50 stars on the American flag, one for each state.

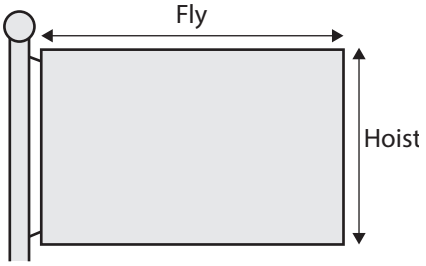

Flag makers use special words to describe the dimensions of a flag. The side of the flag nearest the flag pole—its width—is called the *hoist*. The side of the flag that extends from the hoist to the free end—its length—is called the *fly*.

Flags come in all different sizes, from the tiny flags children wave at parades to the huge flags people march out onto football fields at halftime. You may have noticed that the flag for a particular country is usually the same shape, no matter how large or small it is. That is because flag makers use the same ratio for the hoist to the fly, no matter what the size of the flag. The ratio of the hoist to the fly for the American flag is 10:19. If the hoist is 10 inches, the fly is 19 inches. If the hoist is doubled to 20 inches, the fly must also be doubled. Fill in the ratio table below to see some different sizes for the U.S. flag.

Ratio Table for U.S. Flag

Hoist	10″	20″	100″	50″	1″	2″	5″	6″	36″ = 1 yard
Fly	19″	38″							

 © The Math Learning Center | mathlearningcenter.org

NAME | DATE

Caleb's U.S. Themed Flags page 1 of 2

Caleb has decided to design and make a new set of flags. Each of these flags will feature a theme that is uniquely American. Naturally, Caleb wants to use the hoist-to-fly ratio of the American flag, 10:19.

He wants to make the largest of the flags in this new set 10 feet by 19 feet. Then he plans to cut the dimensions in half, and then in half again, and then in half again to make smaller and smaller flags.

1 Fill in the ratio table below to help Caleb plan the different sizes. Use fractions, rather than decimals, when the answers are not whole numbers.

Ratio Table for Caleb's New Line of American-Themed Flags
(Measurements are given in feet)

÷ 2 ÷ 2 ÷ 2 ÷ 2

Hoist	**a**	10′	**b**	**c**	**d**	**e**
Fly		19′				

÷ 2 ÷ 2 ÷ 2 ÷ 2

2 Caleb uses the area of a flag to help figure out how much to charge for it. The area of the largest flag on the ratio table is $10' \times 19' = 190$ ft^2. Help him find the area of each of the other flags on the ratio table in square feet. Label each sketch with the dimensions of the flag. Then use the sketch to find the area of that flag.

Flag **b** is _____ × _____.

Area = _____ ft^2

 © The Math Learning Center | mathlearningcenter.org

NAME | DATE

Caleb's U.S. Themed Flags page 2 of 2

Flag **c** is _____ × _____.

Area = _____ ft^2

Flag **d** is _____ × _____.

Area = _____ ft^2

CHALLENGE Flag **e** is _____ × _____.

Area = _____ ft^2

 © The Math Learning Center | mathlearningcenter.org

NAME | DATE

Sophia's Work

1 Sophia solved $2\frac{1}{6} - 1\frac{2}{3}$ like this:

$$2\frac{1}{6} - 1\frac{2}{3} =$$

$$2 - 1 = 1$$

$$\frac{2}{3} - \frac{1}{6} = \frac{4}{6} - \frac{1}{6} = \frac{3}{6}$$

$$2\frac{1}{6} - 1\frac{2}{3} = 1\frac{3}{6}$$

a Sophia did not get the correct answer. Can you explain why?

b How would you solve $2\frac{1}{6} - 1\frac{2}{3}$?

2 Sophia has to read 5 books each month. By the middle of April, she had read $1\frac{5}{8}$ books. How many more books does Sophia need to read before the end of April?

3 Write a story problem for this expression: $2\frac{1}{4} \times 1\frac{3}{8}$. Then solve the problem.

4 Fill in the blanks.

$\frac{8}{8} \times$ _____ $= 12$ $\frac{18}{9} \times$ _____ $= 10$ $\frac{5}{5} \times 5 =$ _____

 © The Math Learning Center | mathlearningcenter.org

NAME | DATE

Design-a-Flag Challenge page 1 of 2

Most countries have flags with ratios that are easier to work with than 10:19. Here are some of the more common ratios, and some of the countries that use those ratios.

1:2		2:3		3:4	3:5
Australia	Ethiopia	Aruba	Greece	Gabon	El Salvador
Canada	Fiji	Belize	Namibia	Papua New Guinea	Germany
Cuba	Philippines	Cambodia	Spain	San Marino	Haiti
Ecuador	Zimbabwe	Botswana	Viet Nam		Trinidad & Tobago

You are going to design your own flag today. Here are your instructions:

1 Choose one of the ratios above for your flag.

2 No matter which ratio you choose, the hoist of your flag will be 9 inches. What fraction of a foot is 9 inches? Show your work.

3 Fill in the ratio table to figure out how long your flag's fly will be if the hoist is 9″.

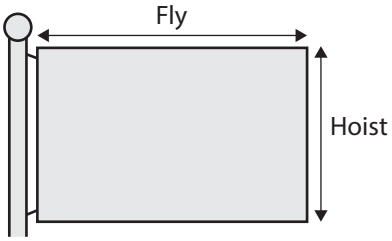

ex My ratio is 4:7 (This is a real ratio, used in the flags of Mexico.)

		$\times 2\frac{1}{4}$	
Hoist	4	9″	
Fly	7	$15\frac{3}{4}$″	
		$\times 2\frac{1}{4}$	

a My ratio is _____.

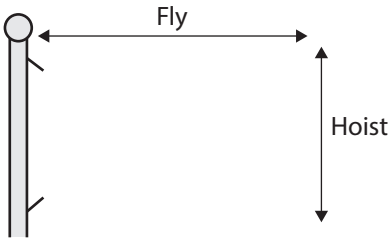

Think: *What do I have to multiply the first number in my ratio by to make 9?* When you figure that out, multiply the second number in your ratio by the same number. Use the example above to help you. Draw a flag and label the ratios or dimensions if you like.

Hoist		9″
Fly		

(continued on next page)

 © The Math Learning Center | mathlearningcenter.org

NAME | DATE

Design-a-Flag Challenge page 2 of 2

4 The hoist of my flag will be 9 inches. The fly of my flag will be ____ inches.

a What is the fly of your flag in feet? Show your work.

b In the space below, draw an outline of your flag. Use a scale of 1 centimeter per inch. For example, if your flag is going to be 9 inches by $15\frac{3}{4}$ inches, measure and draw a rectangle that is 9 cm by $15\frac{3}{4}$ cm.

c Label your sketch with its dimensions given in feet.

d Find the area of your flag in square feet. Show all your work.

The area of my flag is _____ ft^2.

 © The Math Learning Center | mathlearningcenter.org

NAME | DATE

Boxes & Banners

1

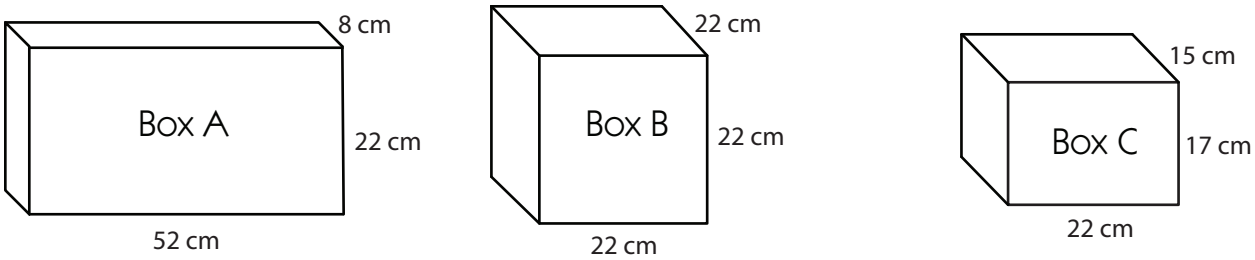

Ebony's cousin Jada is away at college this year. Ebony wants to send her a package with some candy in it. She has the three boxes shown below. Which box should she use if she wants to send Jada as much candy as possible?

a What do you need to know about the boxes in order to answer the question above?

b Solve the problem. Show all your work.

2 Ebony also made a banner for Jada to hang on the door of her dormitory room. The banner is $1\frac{1}{4}$ feet wide and $2\frac{1}{2}$ feet long.

a Mark the bubble to show which flag-making ratio Ebony used.

○ 2:3 ○ 3:5 ○ 1:2 ○ 3:4

b What is the area of the banner? Make a labeled sketch to model and solve this problem. Show all of your work.

 © The Math Learning Center | mathlearningcenter.org

NAME | DATE

Simplifying Fractions Review

1 Divide the numerator and denominator of each fraction by the largest factor they have in common (the greatest common factor) to show each fraction in its simplest form. A fraction is in its simplest form when its numerator and denominator have no common factor other than 1. Some of the fractions below may already be in simplest form.

Fraction	Factors of the Numerator (top number)	Factors of the Denominator (bottom number)	Greatest Common Factor	Divide	Simplest Form
ex $\frac{21}{24}$	1, 3, 7, 21	1, 2, 3, 4, 6, 8, 12, 24	3	$\frac{21 \div 3}{24 \div 3} = \frac{7}{8}$	$\frac{7}{8}$
a $\frac{14}{16}$				$\frac{14 \div \_\_}{16 \div \_\_} = \frac{\_\_}{\_\_}$	$\frac{\_\_}{\_\_}$
b $\frac{16}{21}$				$\frac{16 \div \_\_}{21 \div \_\_} = \frac{\_\_}{\_\_}$	$\frac{\_\_}{\_\_}$
c $\frac{27}{36}$				$\frac{27 \div \_\_}{36 \div \_\_} = \frac{\_\_}{\_\_}$	$\frac{\_\_}{\_\_}$
d $\frac{15}{36}$				$\frac{15 \div \_\_}{36 \div \_\_} = \frac{\_\_}{\_\_}$	$\frac{\_\_}{\_\_}$

2 Write two fractions that are equal to the fraction shown.

ex $\frac{3}{4} = \frac{6}{8}$ and $\frac{3}{4} = \frac{9}{12}$	**a** $\frac{6}{21} = \frac{\_\_}{\_\_}$ and $\frac{6}{21} = \frac{\_\_}{\_\_}$
b $\frac{3}{15} = \frac{\_\_}{\_\_}$ and $\frac{3}{15} = \frac{\_\_}{\_\_}$	**c** $\frac{7}{12} = \frac{\_\_}{\_\_}$ and $\frac{7}{12} = \frac{\_\_}{\_\_}$

 © The Math Learning Center | mathlearningcenter.org

NAME | DATE

Rob's Review

1 Rob was solving multiplication problems. Write an expression with parentheses to record his thinking for each of the two problems below.

a Rob solved 97×50 by multiplying 100 by 50 and then removing 3 groups of 50.

b Rob solved 25×44 by finding $\frac{1}{4}$ of 44 and then multiplying by 100.

2 Evaluate Rob's two expressions.

a

b

3 Rob saw a friend use the standard algorithm to solve the problem 290×14.

a Solve the problem using the standard algorithm.

b Rob said he thought there was a more efficient way to solve this problem, and suggested his friend use the ratio table below. Fill in Rob's ratio table.

1	2	3	300	10	290
14					

 © The Math Learning Center | mathlearningcenter.org

NAME | **DATE**

Array Work

Fill in the blanks on each array. Then write two equations—one multiplication, and one division—equation, to match the array.

1

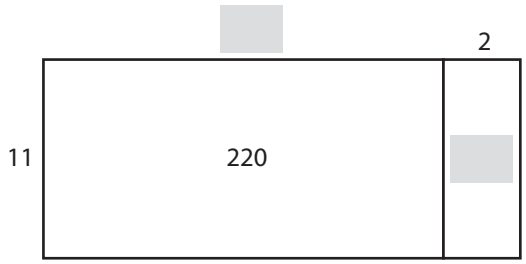

_____ × _____ = _____

_____ ÷ _____ = _____

2

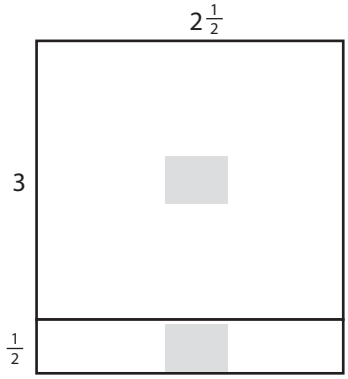

_____ × _____ = _____

_____ ÷ _____ = _____

3

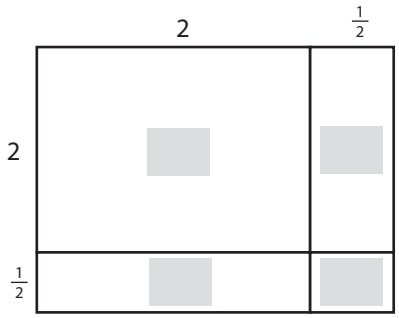

_____ × _____ = _____

_____ ÷ _____ = _____

4

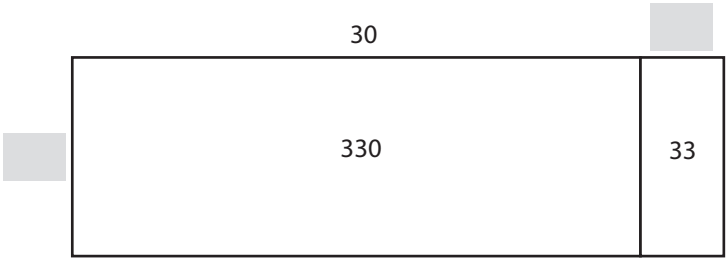

_____ × _____ = _____

_____ ÷ _____ = _____

 © The Math Learning Center | mathlearningcenter.org

Work Place Instructions 7A Roll Five

Each pair of players needs:

- math journals
- 2 dice numbered 1–6
- 2 dice numbered 4–9
- 1 die numbered 0–5
- 1 Roll Five Record Sheet to share

1 Each player rolls a die numbered either 1–6 or 4–9.

2 The product of the two dice rolled becomes the target number, and both players write the target number on their sides of the record sheet.

3 All five dice are rolled, and players write the digits rolled on their sides of the record sheet.

Note: Both players write the same five digits.

4 Working separately in their math journals, players use any combination of operations (addition, subtraction, multiplication, and/or division) to make an equation that results in the target number.

- Players do not have to use all five digits rolled, but they must make an equation that results in the target number.
- Each digit may be used only once.
- Players keep track of their thinking in their math journals.

5 Players write their equations on the record sheet, using parentheses as necessary. Players check each other's equations and work for accuracy.

- Players can have different equations; they just need to reach the same target number.

6 Players determine their scores and write them on the record sheet.

- 1 point for each digit used
- 1 additional point for using multi-digit division where the divisor is two or more digits
- 1 additional point for using fractions or decimals
  - For example, given 5, 7, 3, 2, 5, and the target number 15, a player could earn an extra point for $375 \div 25 = 15$.
  - Given 5, 6, 5, 5, 1, and the target number 10, a player could earn an extra point for $(6 \times 5) \times 5 \div 15 = 10$.
  - Given 8, 3, 5, 1, 2, and the target number 25, a player could earn an extra point for $((8 \times 3) \times .5) \times 2 + 1 = 25$.
- A player who is unable to create an equation for the target number earns zero points for that round.

7 The player with the higher total score after four rounds wins the game.

Game Variations

A Players work together to create one equation for each round.

B Players must use all five digits in order for the equation to earn any points.

C Players use a calculator to help create equations that result in their target number.

Note: Check that the calculator uses the standard order of operations. Enter $1 + 3 \times 2$. If the answer is 7, that calculator will work for this game.

 © The Math Learning Center | mathlearningcenter.org

NAME | DATE

Roll Five & Ratio Tables

Destiny and Jesse are playing Roll Five. They want to add, subtract, multiply and/or divide any of the digits on their five dice to reach their target number.

1 Destiny's target number was 24. She rolled the digits 2, 5, 6, 9, and 1.

a Destiny thinks she can use 6, 2 and 9 to reach her target number. Record an expression she could use with these three digits, and then evaluate the expression.

b What is her score?

c Jesse encourages Destiny to try for a higher score. Record an equation Destiny could make with 2, 5, 6, 9, and 1 to reach the target number of 24.

d What is her new score?

2 Jesse's target number was 16. He rolled the digits 3, 4, 4, 6, and 8.

a Jesse says that 6 times 8 is 48, divided by 3 is 16. Write an expression to record Jesse's thinking, and then evaluate the expression.

b Jesse thinks he can get a higher score if he multiplies 6 and 8, divides the product by 4, and then adds 4. Write an expression to record Jesse's thinking, and then evaluate the expression.

3 Mariah was solving the problem 342 ÷ 19. She started the ratio table below. Complete the ratio table to find the quotient. Add to Mariah's ratio table as needed.

1	2		
19			342

342 ÷ 19 = _____

 © The Math Learning Center | mathlearningcenter.org

NAME | DATE

Fruit Pizza

Lisa's parents own a bakery. They sell fruit pizzas made of granola crust with yogurt filling and one fruit topping. Many fruit topping choices are available.

Lisa wants to make a few fruit pizzas to eat with her friends, and she needs to figure out how much fruit to buy for each kind of pizza she makes. She found a chart that her parents made for their latest pizza order that shows how much of each kind of fruit was used on different numbers of pizzas.

Use the information on the chart below to help Lisa figure out how many cups of fruit she would need for each different kind of pizza, so she can decide if she wants to make a blueberry pizza, a strawberry pizza, a peach pizza, or some of the other kinds on the list.

Note: The cups of fruit are divided evenly among the number of pizzas for that kind of fruit.

1 Solve each problem in your math journal, and show all of your work. Write your answers on the chart below.

Fruit Used for Pizzas			
Type of Fruit	**Cups of Fruit**	**Number of Pizzas**	**Cups of Fruit per Pizza**
blueberries	237	79	
strawberries	352	88	
peaches	91	182	
blackberries	176	44	
kiwi	42	28	
raspberries	88	22	
mandarin oranges	120	48	
grapes	1	$\frac{1}{4}$	
pineapple	2	$\frac{1}{2}$	
mango	1	$\frac{1}{3}$	

 © The Math Learning Center | mathlearningcenter.org

NAME | DATE

Thinking About Division

1 Show your strategy and answer in three ways:

- with a model such as an array or ratio table
- in words
- with an equation

a How can you use 1100 ÷ 11 to help you find 1089 ÷ 11?

b How can you use 900 ÷ 9 to help you find 936 ÷ 9?

2 Look at the five division problems below. Before you solve them, decide if any of the problems have the same quotient. Explain how you know, and then solve each one.

a 42 ÷ 7 =

b 420 ÷ 7 =

c 420 ÷ 70 =

d 4,200 ÷ 70 =

e 4,620 ÷ 70 =

3 Mariana needs to solve the problem 588 ÷ 42. She prefers to think about division as multiplication. She begins by thinking, "I know 10 groups of 42…" Create a ratio table to model Mariana's thinking and solve the problem.

 © The Math Learning Center | mathlearningcenter.org

NAME | DATE

Food Project

The Sellwood Community Center wants to donate hot dogs to the Southeast Portland Food Project, and they want to find the best deal.

1 At Food Mart, hot dogs can be purchased in packages of 8 for $2.40 or packages of 12 for $3.00. Which is a better buy? Explain how you know.

2 At Food World, hot dogs are sold in packages of 24 for $5.76 or packages of 50 for $12.00. Which is a better buy? Explain how you know.

3 The community center organizers want to buy 600 hot dogs. What will the cost be if they purchase the packages with the best buy? Show your thinking.

4 Six blocks of neighbors in Sellwood and Westmoreland donate food to the Southeast Portland Food Project. The table below shows how many pounds of food each block donated during the last 12 months. Fill in the table to show how many pounds of food each block donated per month.

Donations to the Southeast Portland Food Project		
Block	**Pounds of Food Donated in 12 Months**	**Pounds of Food Donated per Month**
1	192	
2	216	
3	144	
4	138	
5	174	
6	210	

 © The Math Learning Center | mathlearningcenter.org

NAME | DATE

Division with Fractions

1 Alice is filling candy molds with chocolate for her brother's birthday party. It takes her 6 minutes to fill $\frac{1}{5}$ of the molds. How long will it take her to fill all of the molds? Complete the ratio table to show the answer.

minutes	6	
molds filled	$\frac{1}{5}$ of the molds	all the molds

2 Alice is filling cupcake molds with old, melted crayons to make new crayons for her brother's party. If it takes her 9 minutes fill $\frac{1}{4}$ of the molds, how long will it take her to fill all the molds? Show your thinking on a ratio table.

3 Write a story problem for the expression $14 \div \frac{1}{2}$. Then solve the problem.

NOTE Remember that $14 \div \frac{1}{2}$ means, *"How many halves are there in 14?"*

 © The Math Learning Center | mathlearningcenter.org

NAME | DATE

Story Problems page 1 of 2

Solve each problem. Show your work. Write an equation to represent the problem and the solution.

1 Trading cards come in packs of 12 cards. Chris bought 300 cards. How many packs did he buy?

2 Chris dealt out all the trading cards to himself and 11 friends so they could play a game. How many cards did each person get?

3 Anna earned $270 over the summer by mowing lawns. If she mowed 18 lawns and earned the same amount each time, how much did Anna earn per lawn?

4 Mr. Foley is setting up chairs for a meeting. Each row has 18 chairs. 270 people are expected to come to the meeting. How many rows of chairs should he set up?

(continued on next page)

 © The Math Learning Center | mathlearningcenter.org

NAME | DATE

Story Problems page 2 of 2

5 There is $\frac{1}{2}$ of a pan of lasagna to feed Marta and her three cousins. How much of the whole pan of lasagna do they each get?

6 Marta has 4 cups of grated cheese. She needs $\frac{1}{2}$ a cup of cheese for each mini-pizza. How many mini-pizzas can she make?

7 **CHALLENGE** Craig is organizing a neighborhood party for his scout troop. He needs to deliver fliers to all of the houses in the neighborhood. There are 13 streets with 12 houses, 14 streets with 11 houses, and 8 streets with 13 houses. If there are 18 boys in his scout troop helping Craig deliver the fliers, how many fliers should each pair of boys get?

NOTE The group of 18 boys who will be working in pairs to deliver the fliers does not include Craig, because he will be busy keeping everyone organized.

 © The Math Learning Center | mathlearningcenter.org

NAME | DATE

Thinking About Money

Ebony was putting her loose change into rolls to take to the bank.

1 Ebony discovered she had $8 in quarters.

a How many quarters are there in $8?

b Choose the division expression you would use to find the number of quarters in $8.

○ $8 ÷ 4 ○ $8 ÷ $\frac{1}{4}$ ○ $8 ÷ $\frac{1}{2}$

2 Ebony had $6 in dimes.

a How many dimes are in $6?

b Write the division expression you would use to find the number of dimes in $6.

3 Ebony also had $6 in nickels.

a How many nickels are in $6?

b Write the division expression you would use to find the number of nickels in $6.

4 Ebony deposited $64.32 when she went to the bank. If she already had $487.99 in her account, what it her new balance (total)? Show your work.

5 How much more does Ebony need to reach her goal of $1,000.00 in her account? Show your work.

 © The Math Learning Center | mathlearningcenter.org

NAME | DATE

Multiplication Round & Check

1 Multiply the numbers.

20	30	30	40	50	100	100	200
× 10	× 10	× 20	× 10	× 10	× 20	× 30	× 30

2 Think about rounding to estimate the answers to the problems below. Then rewrite each problem vertically and solve it using the standard algorithm.

Hint: Use the answers above to help with your estimates.

Problem	9 × 39	9 × 41	9 × 32	12 × 18
Estimate	400			
Solution	8 39 × 9 351			
Problem	18 × 28	22 × 33	18 × 103	32 × 123
Estimate				
Solution				

 © The Math Learning Center | mathlearningcenter.org

NAME | DATE

Fraction Division on a Clock

Problem	Model
	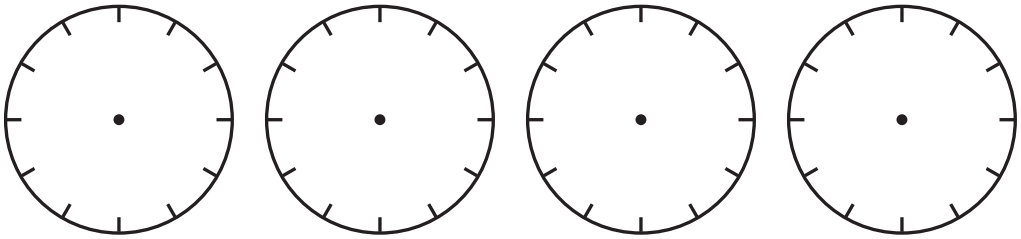
	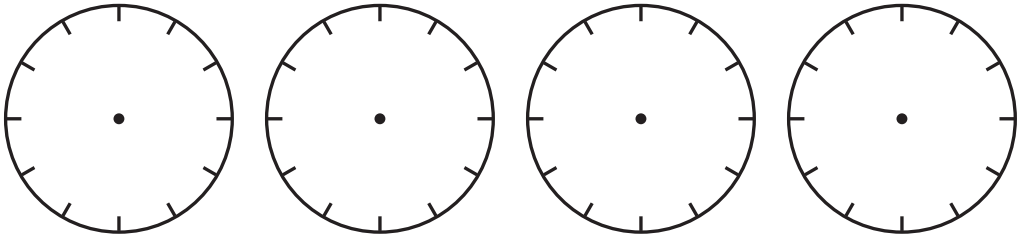
	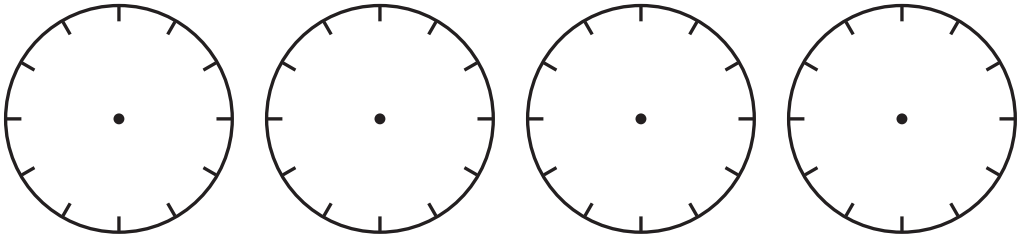
	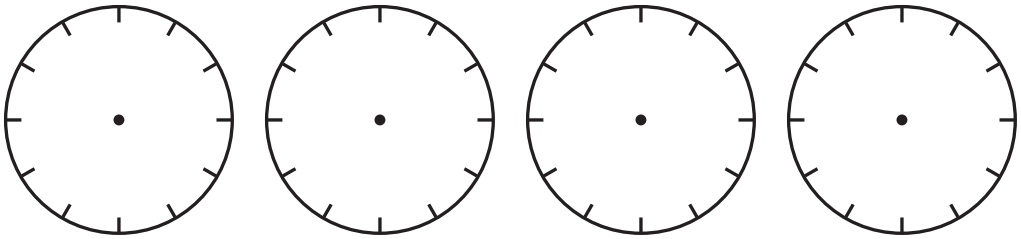
	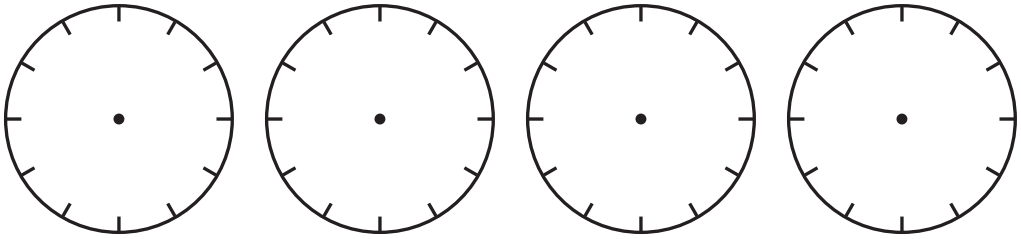
	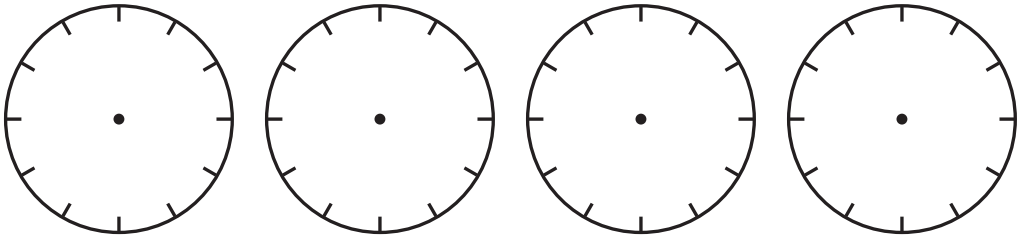

 © The Math Learning Center | mathlearningcenter.org

Work Place Instructions 7B Quotients Race to One Hundred

Each pair of players needs:

- math journals
- 1 deck of Number Cards, wild cards removed
- 1 Quotients Race to One Hundred Record Sheet to share

1 Players decide who will be the dealer and who will go first. The dealer gives 5 cards to each player.

2

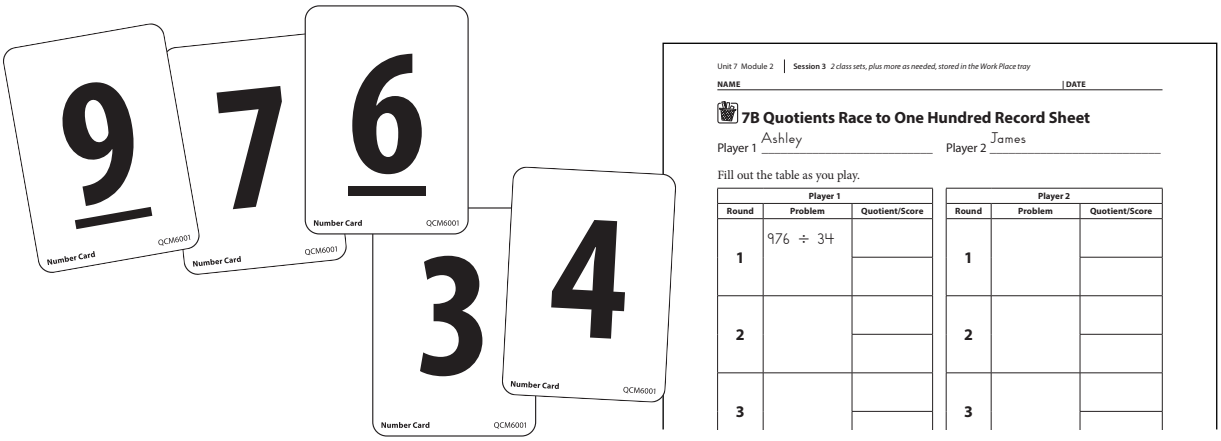

Player 1 arranges her 5 cards so that 2 cards form a divisor and 3 cards form a dividend. Then, Player 1 writes the division problem in the Problem column on her side of the record sheet.

Players need to think strategically about how to arrange the cards to produce the greatest quotient possible.

Player 1 *I drew 9, 6, 4, 3, and 7. Hmm...I think I'll try 976 and 34, so my problem is 976 ÷ 34.*

3 Player 1 works in her math journal to solve the division problem formed by the cards. She can disregard any remainder.

4 Player 1 shows her work to Player 2 and Player 2 says whether he agrees with the quotient.

- If Player 2 agrees with the quotient, Player 1 records the whole number portion of the quotient in the Quotient/Score column on the record sheet.
- If Player 2 disagrees with the quotient, the two players rework the problem together. Then, Player 1 records the whole number part of the quotient in the Quotient/Score column on the record sheet.

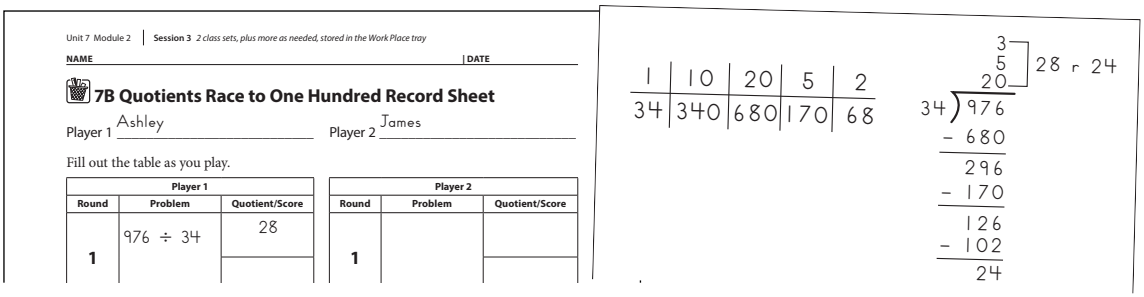

Player 1 *I made a ratio table for 34, and subtracted off the amounts, like this.*

Player 2 *I agree with your work, so you can put 28 for your first quotient.*

5 Player 2 takes a turn.

6 Players continue to take turns. After each turn, a player records her newest quotient, adds that quotient to her previous quotients to get her new score, and records her new score. The player whose quotients total 100 or more first is the winner.

 © The Math Learning Center | mathlearningcenter.org

Work Place Instructions 7B Quotients Race to One Hundred

Game Variations

A Players can play individually and see how many turns it takes them to get to 100, or they can play together, supporting each other as they see how many turn it takes them to get to 100.

B Players can deal out 6 cards and make 4-digit dividends.

C Players can play Remainders Race to 3. In this version, players find the remainder in each division problem and record the remainder as a fraction. As they play, they add the remainders instead of the whole number quotients. The first player who gets a total of 3 wins the game.

D If players need more practice with 1-digit divisors, they can deal 3 or 4 cards and arrange the problem so there is a 1-digit divisor and a 2- or 3-digit dividend.

E Players can add the wild cards to the deck of Number Cards and, upon receiving a wild card, choose a number for that card to represent.

 © The Math Learning Center | mathlearningcenter.org

NAME | DATE

Dividing Fractions & Whole Numbers

1 Fill in the bubble to show what each expression below means. Then use labeled sketches and numbers to model and solve each problem. Show your work and remember to write the answer at the bottom of each box.

$4 \div \frac{1}{5}$ ○ How many groups of 4 are there in $\frac{1}{5}$? ○ How many groups of $\frac{1}{5}$ are there in 4? ○ What is $\frac{1}{5}$ of 4? Answer: _____	$\frac{1}{2} \div 4$ ○ How many groups of $\frac{1}{2}$ are there in 4? ○ What is $\frac{1}{2}$ of 4? ○ If you split $\frac{1}{2}$ into 4 equal shares, how big is each share? Answer: _____

2 Mr. Ortega had $\frac{1}{2}$ of a box of felt markers. He divided the box equally among 3 small groups of students. What fraction of the box of felt markers did each group get?

a Choose the expression that best represents this problem.

○ $\frac{1}{2} \div 3$ ○ $3 \div \frac{1}{2}$ ○ $\frac{1}{2} \times 3$

b Solve the problem. Show your work.

Each group of students got ____ of a box of felt markers.

 © The Math Learning Center | mathlearningcenter.org

NAME | DATE

Dividing Marbles

1 Peter has 320 marbles. He is going to divide them into 32 bags. How many marbles will be in each bag?

a Write an equation for the problem.

b Solve the problem. Show your work.

2 Sophia has 352 marbles. She is also going to divide them into 32 bags. How many marbles will be in each bag?

a Write an equation for the problem.

b Solve the problem. Show your work.

3 Cole has 288 marbles. He is also going to divide them into 32 bags. How many marbles will be in each bag?

a Write an equation for the problem.

b Solve the problem. Show your work.

 © The Math Learning Center | mathlearningcenter.org

NAME | DATE

Dealing with Remainders page 1 of 3

1 A bakery donated 273 cookies for the end of the year fifth grade school party. How many cookies does each of the 84 students get if they share the cookies fairly?

a Solve the problem. Show your work.

b Write an equation to represent the problem and the answer.

c Explain what you did with the remainder, if any, and why.

2 There are 814 students going on a field trip, and they have 31 buses. How many students should go on each bus if they split up evenly on the buses?

a Solve the problem. Show your work.

b Write an equation to represent the problem and the answer.

c Explain what you did with the remainder, if any, and why.

(continued on next page)

 © The Math Learning Center | mathlearningcenter.org

NAME | DATE

Dealing with Remainders page 2 of 3

3 Green Lake School is serving cake to their 840 students on the last day of school. Each large cake serves 48 students. How many cakes does the school need?

a Solve the problem. Show your work.

b Write an equation to represent the problem and the answer.

c Explain what you did with the remainder, if any, and why.

4 Green Lake school wants to improve the landscaping around the school. The principal collected $476 from 56 parents to plant new trees. If all of the parents donated the same amount, how much did they each give?

a Solve the problem. Show your work.

b Write an equation to represent the problem and the answer.

c Explain what you did with the remainder, if any, and why.

(continued on next page)

 © The Math Learning Center | mathlearningcenter.org

NAME | DATE

Dealing with Remainders page 3 of 3

5 During a play, 744 students will sit in rows in the auditorium. If each row can seat 32 students, how many rows do they need?

a Solve the problem. Show your work.

b Write an equation to represent the problem and the answer.

c Explain what you did with the remainder, if any, and why.

6 **CHALLENGE** The Friends and Family Committee sold tickets for a school dance. They used the money to pay for music, decorations, and snacks. Tickets cost $4.50, and 259 students bought tickets. The committee spent $\frac{1}{3}$ of the money they made on food. They bought 15 platters of food. How much did each platter cost?

a Solve the problem. Show your work.

b Write an equation to represent the problem and the answer.

c Explain what you did with the remainder, if any, and why.

 © The Math Learning Center | mathlearningcenter.org

NAME | DATE

Story Problems: Division with Remainders

Solve each problem below. Show your work. Use the context of each story to help you decide what to do with the remainder.

1 The entire Harrisville Middle School is taking a field trip to the symphony. All 282 people will ride the subway to the theater. Each subway has 8 subway cars. If an equal number of people ride in each subway car, how many people will ride in each?

2 Mrs. Smith's class has 24 students. The tickets for her class cost $162. How much did each student's ticket cost? (Teachers get free tickets.)

3 Olivia made brownies for Mrs. Smith's class. She made 30 brownies and divided the brownies evenly. How many brownies will each student get? (Mrs. Smith says she doesn't want any.)

4 Olivia wants Mrs. Smith to have an equal portion of brownies as well (to take home to her niece). Now how many brownies will each person get?

 © The Math Learning Center | mathlearningcenter.org

NAME | DATE

Division Practice

1 Mr. Lee's classroom has 966 markers. His 28 students need to share the markers equally so everyone can work on an art project. How many markers should each student get?

a Solve the problem. Show your work.

b Between which two whole numbers does your answer lie? ____ and ____

c Write an equation to represent the problem and the answer.

d Explain what you did with the remainder, if any, and why.

2 Mr. Lee brought 70 granola bars for his students to share. Three students were absent. How many granola bars can each of his 25 students have?

a Solve the problem. Show your work.

b Between which two whole numbers does your answer lie? ____ and ____

c Write an equation to represent the problem and the answer.

d Explain what you did with the remainder, if any, and why.

 © The Math Learning Center | mathlearningcenter.org

NAME | DATE

Exponents & Powers of Ten

When you multiply 10s together, like $10 \times 10 \times 10$, the product is called a power of 10. You can use an exponent to show a power of 10. The exponent tells how many times to multiply 10 by itself.

1 Complete the chart below to show different powers of 10.

Standard Form	Factor Form	Exponential Form
10	10	10^1
100	10×10	10^2
	$10 \times 10 \times 10$	
10,000		10^4
100,000	$10 \times 10 \times 10 \times 10 \times 10$	
		10^6

2 Multiply each whole number by powers of 10, using the steps shown in the example.

ex $43 \times 10^2 = 43 \times (10 \times 10) = 43 \times 100 = 4{,}300$

a $79 \times 10^3 =$

b $105 \times 10^2 =$

c $4568 \times 10^4 =$

d $17 \times 10^5 =$

3 Multiply each decimal by powers of 10, using the steps shown in the example.

ex $5.8 \times 10^3 = 5.8 \times (10 \times 10 \times 10) = 5.8 \times 1{,}000 = 5{,}800$

a $4.7 \times 10^3 =$

b $0.68 \times 10^2 =$

c $5.16 \times 10^4 =$

d $12.63 \times 10^5 =$

 © The Math Learning Center | mathlearningcenter.org

NAME | DATE

Patterns in Multiplying by Powers of Ten page 1 of 2

1 The post office sells 1¢ stamps. Fill out the table below to show how much it would cost to buy different quantities of 1¢ stamps.

Number of Stamps	Decimal Equation	Fraction Equation	Total Cost
1 stamp	$1 \times 0.01 = 0.01$	$1 \times \frac{1}{100} = \frac{1}{100}$	\$0.01
2 stamps	$2 \times 0.01 = 0.02$	$2 \times \frac{1}{100} = \frac{2}{100}$	\$0.02
10 stamps			
20 stamps			
45 stamps			
321 stamps			
404 stamps			

a What do you notice about multiplying by 0.01?

2 Amelia feeds her pet lizard crickets. The pet store sells crickets for 10¢ each. Fill out the table below to show how much it would cost to buy different quantities of crickets.

Number of Crickets	Decimal Equation	Fraction Equation	Total Cost
1 cricket	$1 \times 0.10 = 0.10$	$1 \times \frac{1}{10} = \frac{1}{10}$	\$0.10
2 crickets	$2 \times 0.10 = 0.20$	$2 \times \frac{1}{10} = \frac{2}{10}$	\$0.20
10 crickets			
20 crickets			
45 crickets			
321 crickets			
404 crickets			

a What do you notice about multiplying by 0.10?

(continued on next page)

 © The Math Learning Center | mathlearningcenter.org

NAME | DATE

Patterns in Multiplying by Powers of Ten page 2 of 2

3 Alfonso's company sells T-shirts to soccer teams. Each T-shirt costs $10. Fill out the table below to show how much it would cost to buy different quantities of T-shirts.

Number of Shirts	Equation	Total Cost
1 shirt	$1 \times 10 = 10$	$10
2 shirts	$2 \times 10 = 20$	$20
10 shirts		
20 shirts		
45 shirts		
321 shirts		
404 shirts		

a What do you notice about multiplying by 10?

 © The Math Learning Center | mathlearningcenter.org

NAME | DATE

Multiplying by Powers of Ten Practice

$106 \times 0.01 =$ _____ $47 \times 0.01 =$ _____ $3 \times 0.01 =$ _____

$0.6 \times 0.01 =$ _____ $0.32 \times 0.01 =$ _____ $0.1 \times 0.01 =$ _____

$10 \times 0.01 =$ _____

$452 \times 0.1 =$ _____ $302 \times 0.1 =$ _____ $64 \times 0.1 =$ _____

$0.9 \times 0.1 =$ _____ $0.57 \times 0.1 =$ _____ $0.04 \times 0.1 =$ _____

$0.1 \times 0.1 =$ _____

$360 \times 10 =$ _____ $23 \times 10 =$ _____ $4 \times 10 =$ _____

$0.7 \times 10 =$ _____ $0.54 \times 10 =$ _____ $0.01 \times 10 =$ _____

$0.32 \times 100 =$ _____ $4.3 \times 100 =$ _____ $4 \times 100 =$ _____

$45 \times 100 =$ _____ $309 \times 100 =$ _____ $0.1 \times 100 =$ _____

$0.17 \times 1{,}000 =$ _____ $0.34 \times 1{,}000 =$ _____ $9.6 \times 1{,}000 =$ _____

$603 \times 1{,}000 =$ _____ $0.01 \times 1{,}000 =$ _____

 © The Math Learning Center | mathlearningcenter.org

NAME | DATE

More Exponents & Powers of Ten

1 Multiply each number by powers of 10, using the steps shown in the example.

ex $29 \times 10^3 = 29 \times (10 \times 10 \times 10) = 29 \times 1{,}000 = 29{,}000$

ex $7.2 \times 10^3 = 7.2 \times (10 \times 10 \times 10) = 7.2 \times 1{,}000 = 7{,}200$

a $62 \times 10^3 =$

b $2{,}078 \times 10^2 =$

c $47 \times 10^4 =$

d $6.8 \times 10^3 =$

e $0.098 \times 10^2 =$

f $26.75 \times 10^4 =$

2 Sara solved the problems below, and got all the answers correct.

$76 \times 10^1 = 760$ $76 \times 10^2 = 7{,}600$ $76 \times 10^3 = 76{,}000$ $76 \times 10^4 = 760{,}000$

a Describe what is happening to the number of zeros in these problems.

b Explain why it works that way.

In 2012, the estimated population of Chicago, Illinois, was 2,714,856. The chart below shows four different ways to write this number.

Standard Form	2,714,856
Word Form	two million, seven hundred fourteen thousand, eight hundred fifty–six
Expanded Form	$(2 \times 1{,}000{,}000) + (7 \times 100{,}000) + (1 \times 10{,}000) + (4 \times 1{,}000) + (8 \times 100) + (5 \times 10) + (6 \times 1)$
Exponential Form	$(2 \times 10^6) + (7 \times 10^5) + (1 \times 10^4) + (4 \times 10^3) + (8 \times 10^2) + (5 \times 10^1) + (6 \times 10^0)$

3 Use the information shown above to help write the 2012 estimated population of Los Angeles, California, in word, expanded, and exponential form. (The standard form is written in for you.)

Standard Form	3,857,799
Word Form	
Expanded Form	
Exponential Form	

 © The Math Learning Center | mathlearningcenter.org

NAME | DATE

Patterns in Dividing by Powers of Ten page 1 of 3

1 Alfonso's company sells T-shirts to soccer teams. Each T-shirt costs $10.

a If you spent $1,030, how many shirts could you buy?

b Fill out the table below to show how many T-shirts you could buy with different amounts of money.

Total Cost	Equation	Number of Shirts
$10	10 ÷ 10 = 1	1
$20	20 ÷ 10 = 2	2
$100		
$200		
$450		
$3,210		
$1,020		

c What do you notice about dividing by 10?

(continued on next page)

 © The Math Learning Center | mathlearningcenter.org

NAME | DATE

Patterns in Dividing by Powers of Ten page 2 of 3

2 Amelia feeds her pet lizard crickets. The pet store sells crickets for 10¢ each.

a If Amelia spent $1.30 on crickets last week, how many crickets did she buy?

b Fill out the table below to show how much it would cost to buy different quantities of crickets.

Total Cost	Decimal Equation	Fraction Equation	Number of Crickets
$0.10	$0.10 \div 0.10 = 1$	$\frac{1}{10} \div \frac{1}{10} = 1$	1 cricket
$0.20	$0.20 \div 0.10 = 2$	$\frac{2}{10} \div \frac{1}{10} = 2$	2 crickets
$1.00			
$2.00			
$3.30			
$5.20			

c What do you notice about dividing by 0.10?

(continued on next page)

 © The Math Learning Center | mathlearningcenter.org

NAME | DATE

Patterns in Dividing by Powers of Ten page 3 of 3

3 The post office sells 1¢ stamps.

a If you spent $2.08, how many 1¢ stamps could you buy?

b Fill out the table below to show how many stamps you could buy with different amounts of money.

Total Cost	Decimal Equation	Fraction Equation	Number of Stamps
$0.01	$0.01 \div 0.01 = 1$	$\frac{1}{100} \div \frac{1}{100} = 1$	1 stamp
$0.02	$0.02 \div 0.01 = 2$	$\frac{2}{100} \div \frac{1}{100} = 2$	2 stamps
$0.10			
$0.40			
$0.86			
$2.47			
$3.05			

c What do you notice about dividing by 0.01?

 © The Math Learning Center | mathlearningcenter.org

NAME | DATE

Dividing by Powers of Ten Practice

Complete the following equations.

3000 ÷ 1000 = _____

2504 ÷ 1000 = _____

372 ÷ 1000 = _____

0.6 ÷ 1000 = _____

0.03 ÷ 1000 = _____

900 ÷ 100 = _____

406 ÷ 100 = _____

7 ÷ 100 = _____

3.2 ÷ 100 = _____

0.08 ÷ 100 = _____

405 ÷ 10 = _____

0.63 ÷ 10 = _____

87 ÷ 0.1 = _____

6 ÷ 0.1 = _____

0.5 ÷ 0.1 = _____

0.48 ÷ 0.1 = _____

3 ÷ 0.01 = _____

6.9 ÷ 0.01 = _____

0.8 ÷ 0.01 = _____

409 ÷ 0.01 = _____

 © The Math Learning Center | mathlearningcenter.org

NAME | DATE

Multiplying & Dividing by Powers of Ten

1 Solve the multiplication problems below.

$34 \times 0.01 =$ _____ $34 \times 0.10 =$ _____ $34 \times 1 =$ _____

$34 \times 10 =$ _____ $34 \times 100 =$ _____ $34 \times 1{,}000 =$ _____

2 Solve the division problems below.

$34 \div 0.01 =$ _____ $34 \div 0.10 =$ _____ $34 \div 1 =$ _____

$34 \div 10 =$ _____ $34 \div 100 =$ _____ $34 \div 1{,}000 =$ _____

3 What patterns do you notice in the equations you completed above?

4 Solve the multiplication and division problems below.

$62 \div 100 =$ _____ $3.4 \times 1000 =$ _____ $7.89 \div 0.10 =$ _____

$0.43 \times 100 =$ _____ $0.08 \times 0.01 =$ _____ $123.05 \div 100 =$ _____

5 Ramon bought erasers shaped like animals to give away at Family Night at his school. Each eraser costs \$0.10. If he spent \$25.60, how many erasers did he buy?

a Write a division equation to represent this situation.

b Solve the problem using a strategy that makes sense to you. Show all your work.

 © The Math Learning Center | mathlearningcenter.org

NAME | DATE

Using the Area Model to Multiply Decimal Numbers

1 A piece of paper measures 0.3 m by 0.65 m.

a Estimate the total area of the piece of paper.

b Make a labeled sketch of the piece of paper and use it to calculate an exact answer.

2 The city park measures 1.2 km by 0.63 km.

a Estimate the total area of the park.

b Make a labeled sketch of the park and use it to calculate an exact answer.

3 Use an algorithm or sketch arrays to find the products below.

$\begin{array}{r} 1.6 \\ \times\ 0.7 \\ \hline \end{array}$	$\begin{array}{r} 4.5 \\ \times\ 2.3 \\ \hline \end{array}$

 © The Math Learning Center | mathlearningcenter.org

NAME | DATE

Multiplying Two Decimal Numbers

1 The memory card for Steve's camera measures 0.82 inches by 1.25 inches.

a What do you estimate the total area of the memory card is?

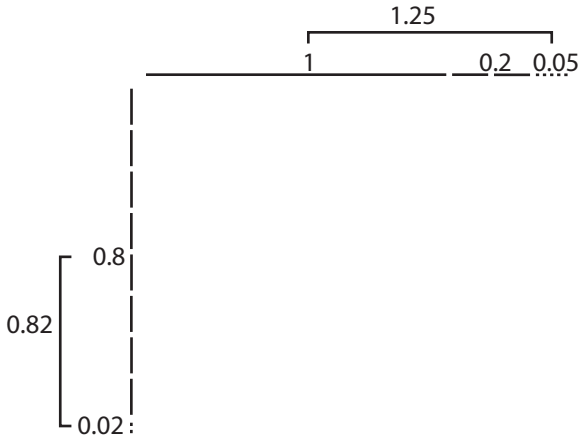

b Find the exact area of the memory card. Show all your work. Fill in the array below if it helps you.

c What is the place value of the smallest unit of area in the array above?

2 Fill in an estimate and the exact answer for the problems below. Show your work.

Estimate:	Estimate:	Estimate:
0.40 × 0.56	2.06 × 1.42	3.7 × 0.28
Exact Answer:	Exact Answer:	Exact Answer:

 © The Math Learning Center | mathlearningcenter.org

NAME | DATE

More Decks

1

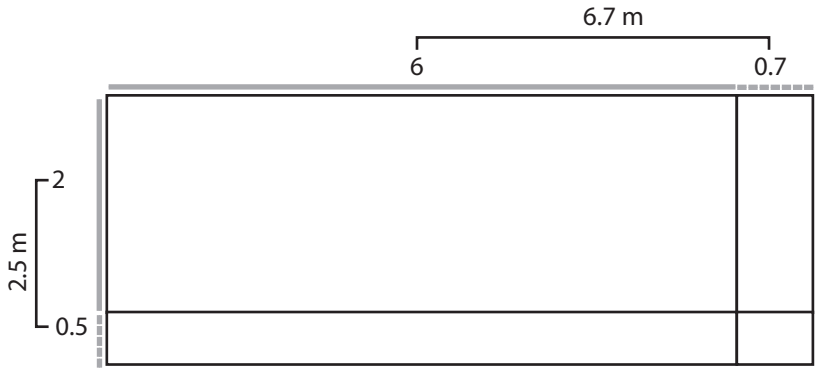

Andre, Raven, and their mom are building a deck in the backyard. Here is a sketch of their deck.

Deck Area = _____ sq. m

a Estimate the area of this deck in square meters. Then explain your estimate.

b Label the area of each region on the sketch above. Then add the areas of all 4 regions to find the total area of the deck. Show your work beside the sketch.

c Use the partial products method and the standard multiplication algorithm to find the area of the deck.

Partial Products	Standard Algorithm
6.7 × 2.5 2 × 6 = ____ 2 × 0.7 = ____ 0.5 × 6 = ____ 0.5 × 0.7 = ____	6.7 × 2.5

 © The Math Learning Center | mathlearningcenter.org

NAME | DATE

Decimals, Powers of Ten & Exponents

In our number system, the value of every place is a different *power of 10*. Powers of 10 can be represented using *exponents*, as shown in the chart here.

Ten-Thousands	Thousands	Hundreds	Tens
$10{,}000 = 10 \times 10 \times 10 \times 10$	$1{,}000 = 10 \times 10 \times 10$	$100 = 10 \times 10$	10
$10{,}000 = 10^4$	$1{,}000 = 10^3$	$1{,}000 = 10^2$	$10 = 10^1$

Places less than 1, such as tenths, hundredths, and thousandths are also powers of 10. These are represented using negative exponents, as shown here.

Ones	Tenths	Hundredths	Thousandths
1	0.1	0.01	0.001
$1 = 10^0$	$0.1 = 10^{-1}$	$0.01 = 10^{-2}$	$0.001 = 10^{-3}$

Most people know that it takes 1 year, or 365 days, for the earth to make one entire trip, or orbit, around the sun. Scientists tell us that the amount of time it actually takes is 365.25 days. Here are four different ways to write the number 365.25.

Standard Form	365.25
Word Form	three hundred sixty-five and twenty-five hundredths
Expanded Form	$(3 \times 100) + (6 \times 10) + (5 \times 1) + (2 \times 0.1) + (5 \times 0.01)$
Exponential Form	$(3 \times 10^2) + (6 \times 10^1) + (5 \times 10^0) + (2 \times 10^{-1}) + (5 \times 10^{-2})$

1 It takes Mars 686.971 days to orbit the sun one time. Write this number in word, expanded, and exponential form. (The standard form is written in already.)

Standard Form	686.971
Word Form	
Expanded Form	
Exponential Form	

2 It takes the moon 27.322 days—a little less than a month—to orbit the earth one time. Write this number in word, expanded, and exponential form. (The standard form is written in already.)

Standard Form	27.322
Word Form	
Expanded Form	
Exponential Form	

 © The Math Learning Center | mathlearningcenter.org

NAME | DATE

Decimal Division with Money page 1 of 2

1 Kait spent $9.12 on 6 granola bars. How much did she pay for each one?

)

Ratio Table for _____

Number of Groups	Total

2 The cash register recorded $3.44 for 4 packages of markers. Kale was going to pay for one of the packages. How much does he owe?

)

Ratio Table for _____

Number of Groups	Total

(continued on next page)

 © The Math Learning Center | mathlearningcenter.org

NAME | DATE

Decimal Division with Money page 2 of 2

3 A group of 12 girls went to see a new movie on its opening night. Altogether their entrance fees were $88.20. How much did each girl pay?

)

Ratio Table for _____

Number of Groups	Total

4 Eight families decided to chip in to buy their team's practice soccer balls. The bill was $103.92, which was half the regular price. How much should each family pay, if everyone pays a fair share?

)

Ratio Table for _____

Number of Groups	Total

 © The Math Learning Center | mathlearningcenter.org

NAME | DATE

Comparing & Multiplying Fractions & Decimals

1 Use one of the following symbols to make each expression below true.

> (greater than) < (less than) = (equal to)

$\frac{2}{4}$ ☐ $\frac{3}{5}$	$\frac{11}{16}$ ☐ $\frac{3}{4}$	$\frac{3}{4}$ ☐ $\frac{3}{5}$
0.34 ☐ $\frac{1}{2}$	0.58 ☐ $\frac{3}{4}$	0.50 ☐ $\frac{1}{2}$
0.25 ☐ 0.256	0.103 ☐ 0.099	5.618 ☐ 5.621

2 Solve these combinations using the strategies that make the most sense to you right now. Show your work.

$.025 \times 12 =$ ☐	$56 \times 0.50 =$ ☐	$24 \times 0.25 =$ ☐
$0.25 \times 7 =$ ☐	$48 \times 0.25 =$ ☐	$36 \times 0.75 =$ ☐
$3 \times 0.25 =$ ☐	$0.25 \times 9 =$ ☐	$8 \times 0.50 =$ ☐

 © The Math Learning Center | mathlearningcenter.org

NAME | DATE

Using Models & Strategies

1 If school lunches cost $112.50 per quarter (9 weeks), about how much would each week of lunches cost?

Ratio Table for _____

Number of Groups	Total

2 A fifth grader earned $94.00 gardening this month for a neighbor. If she worked 8 hours this month, then how much did she earn per hour?

3 Marcy joined the school track team and ran a total of 231.80 miles in practice over 61 days. How many miles did she average per day?

4 A store owner had 7.11 lbs. of nuts left in the bin. If he divided the nuts evenly into 9 jars, how much did the nuts in each jar weigh?

5 There are 2.54 centimeters in one inch. How many centimeters are in 38.10 inches?

 © The Math Learning Center | mathlearningcenter.org

NAME | DATE

Common Division Mistakes

Help the following students sort out their misunderstandings about division.

1 Su has to solve $8 \div \frac{1}{7}$. She says the answer is $\frac{8}{7}$. What would you tell Su about her thinking? What is $8 \div \frac{1}{7}$?

2 Zane has to solve $\frac{1}{2} \div 4$. He says the answer is 2, because that's half of 4. What would you tell Zane about his thinking? What is $\frac{1}{2} \div 4$?

3 Irene wants to use equivalent ratios to solve $3{,}712 \div 64$, but she can't remember how. Show Irene what to do.

 © The Math Learning Center | mathlearningcenter.org

NAME | DATE

Reviewing Decimal Addition & Subtraction

1 Complete the following addition problems.

1 1 3.034 + 1.886 4.920	4.067 + 3.290	1.437 + 1.042	7.63 + 4.592	4.803 +1.420

2.45 + 1.469 = _____ 3.043 + 1.588 = _____

2 Complete the following subtraction problems.

9 2 1 1 ~~3~~.046 – 1.273 1.773	2.405 – 0.512	3.437 – 2.106	5.26 –3.40	4.513 –1.382

5.604 – 3.025 = _____ 6.045 – 2.039 = _____

3 Circle the pairs of numbers whose sums are greater than 2.

1.26 + 0.773 1.255 + 0.094 1.53 + 0.458 1.502 + 0.6

 © The Math Learning Center | mathlearningcenter.org

NAME | DATE

Temperature Conversions

The formulas for converting between Fahrenheit and Celsius are as follows:

$$F = (C \times \tfrac{9}{5}) + 32$$

$$C = (F - 32) \times \tfrac{5}{9}$$

1 Use the formulas to answer the following questions.

a A cold wintery day is about 35°F. What is that temperature in degrees Celsius?

b The temperature of a dog is about 101°F. What is the dog's temperature in degrees Celsius?

2 The temperature in the Sahara Desert can reach 78°C. What is that temperature in degrees Fahrenheit?

3 Write two of your own temperature conversion questions and share them with another student. Make sure you find the answers before you share.

 © The Math Learning Center | mathlearningcenter.org

NAME | DATE

Absorbing & Reflecting Solar Energy page 1 of 3

When solar energy strikes objects, some of the energy is absorbed and converted into heat and some is reflected. Some objects absorb more radiant energy than others.

1

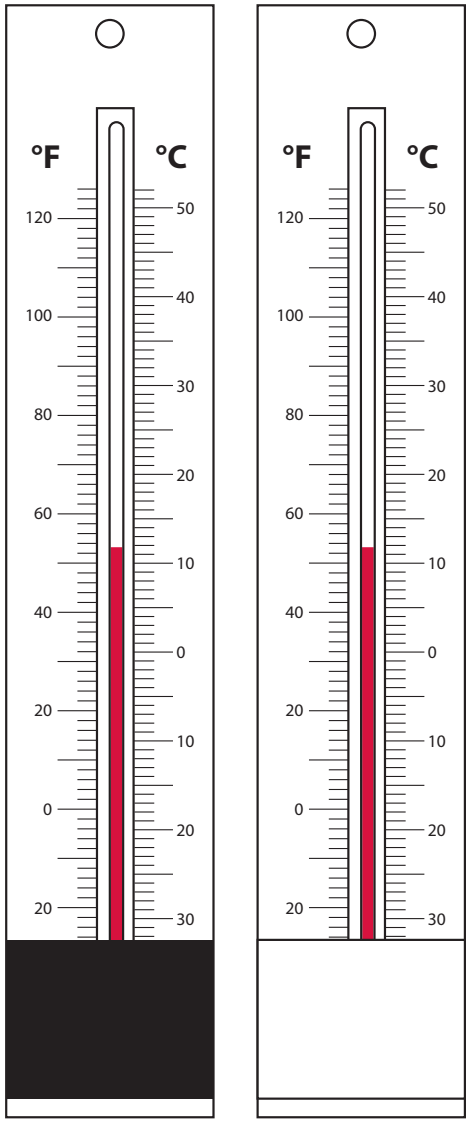

Predict what will happen when you place one thermometer on black paper and another thermometer on white paper and leave them in the sun for 5 minutes.

Prepare to test your prediction.

- Cut a 1″ × 3″ strip from black paper.
- Cut a 1″ × 3″ strip from white paper.
- Wrap the black strip of paper around the bottom of a thermometer and tape it together on the back.
- Repeat with the white strip of paper on another thermometer.
- Save the remaining pieces of paper.
  They will also be used in the experiment.

(continued on next page)

 © The Math Learning Center | mathlearningcenter.org

NAME | DATE

Absorbing & Reflecting Solar Energy page 2 of 3

Now you'll test your prediction.

- Go outside and place the white-wrapped thermometer in the center of the white paper and the black-wrapped thermometer in the center of the black paper.
- On the table below, record the starting temperature. Then, read the temperature on each thermometer every minute for five minutes and record your readings on the table.
- Give your data table a title.

_____

	Thermometer on Black	Thermometer on White
Start Temperature		
1 minute		
2 minutes		
3 minutes		
4 minutes		
5 minutes		
Change in Temperature from Start to Finish		

2 What do you notice about the data? Write at least three observations. Use your math journal if you need more room.

(continued on next page)

 © The Math Learning Center | mathlearningcenter.org

NAME | DATE

Absorbing & Reflecting Solar Energy page 3 of 3

Plot the data you collected on the line graph (see your teacher if you do not yet have a sheet for the line graph).

- Give the graph a title and label each axis.
- Then use your graph to help answer the questions below.

3 Explain how to find the change in temperature by reading the graph.

4 During which 1-minute period did the temperature rise the most for each thermometer? How can you tell by looking at your graph?

5 Describe at least two things you learned about the reflection and absorption of solar energy by conducting today's experiment.

6 **CHALLENGE** Predict the temperature of the thermometer on the black paper after 15 minutes and explain your reasoning.

 © The Math Learning Center | mathlearningcenter.org

NAME | DATE

Reading a Line Graph

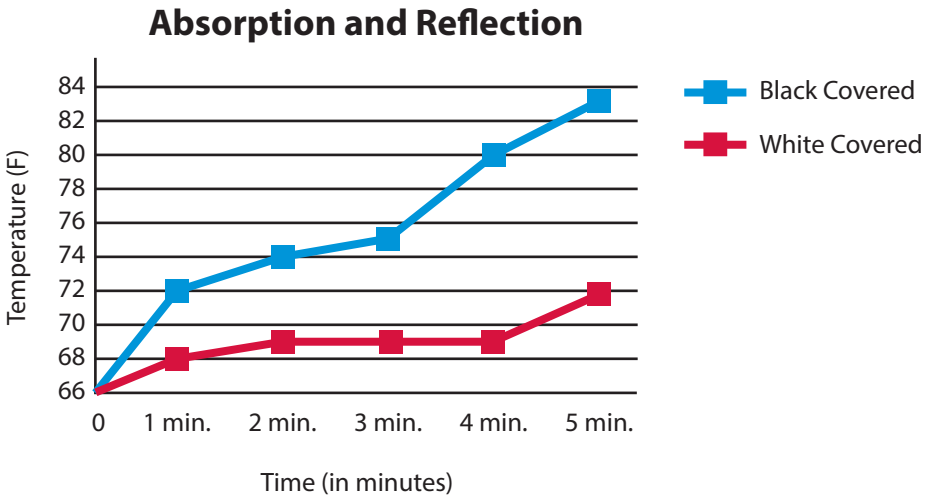

One pair of students in Mr. Ivy's class collected the data in the graph below.

1 What was the change in temperature for the black-covered thermometer after 5 minutes?

2 What was the difference between the black and the white-covered thermometers' ending temperatures?

3 During which 1-minute period did the temperature rise the most for the black-covered thermometer?

4 Mr. Ivy's class covered a thermometer in foil. They collected the change in temperature at the same time they collected data for the white and black-covered thermometers.

a Predict what the change in temperature for the foil-covered thermometer would look like. Show your prediction on the graph at the top of the page.

b Explain the reasoning for your prediction.

 © The Math Learning Center | mathlearningcenter.org

NAME | DATE

Concentrating Solar Energy page 1 of 3

Today teams will set up thermometers just like in the last session, except you will concentrate solar energy on two of the thermometers, one wrapped in black and one wrapped in white. The other thermometers will not have concentrators.

1

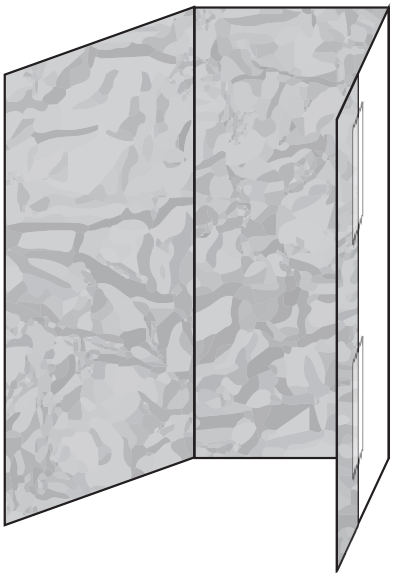

Predict what will happen to each of the four thermometers when they are placed in the sun.

2 Follow these directions with your partner to make a solar concentrator.

- Get 1 piece of card stock and 1 piece of aluminum foil from your teacher.
- Fold the card stock into thirds, and then open it again.
- Wrap the edges of the foil around the card stock and tape it to the back.
- You now have a solar concentrator!

3 Go outside and work with another pair to conduct the experiment.

- Place your two white-wrapped thermometers in the center of the white pieces of paper and your two black-wrapped thermometers in the center of the black pieces of paper.
- Position a concentrator behind one of the black thermometers and the other concentrator behind one of the white thermometers, so each reflects and concentrates the sun directly onto each thermometer.

(continued on next page)

 © The Math Learning Center | mathlearningcenter.org

NAME | DATE

Concentrating Solar Energy page 2 of 3

4 Measure and record the starting temperature of each thermometer. Continue to measure and record the temperature every minute for 5 minutes.

	Black with Concentrator	White with Concentrator	Black No Concentrator	White No Concentrator
Start Temperature				
1 minute				
2 minutes				
3 minutes				
4 minutes				
5 minutes				
Change in Temperature from Start to Finish				

5

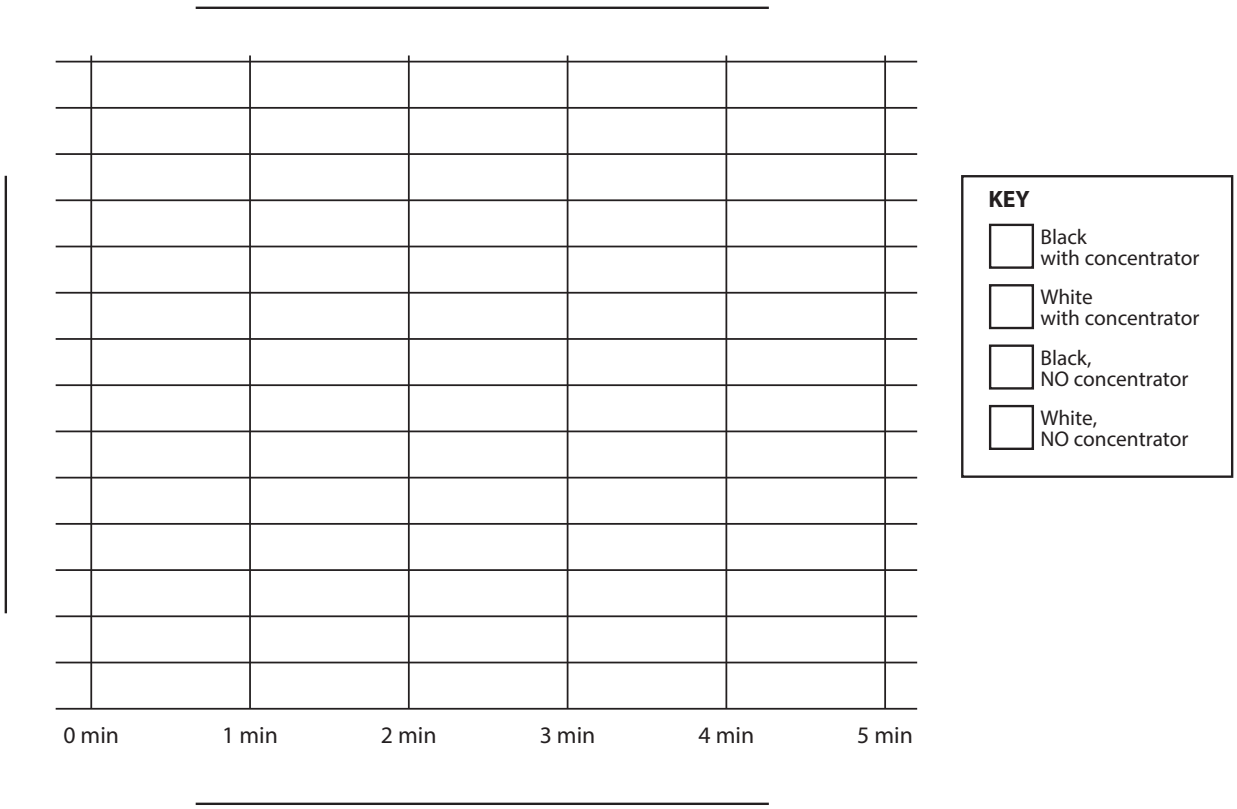

Plot the data you collected on the graph below. Give the graph a title and label each axis.

(continued on next page)

 © The Math Learning Center | mathlearningcenter.org

NAME | DATE

Concentrating Solar Energy page 3 of 3

6 What do you notice about the data? Write at least two observations.

7 What is the difference in temperature after 5 minutes between the thermometer that absorbed the most solar energy and the one that absorbed the least?

8 Look at your graph. During which 1-minute period did the temperature rise the most for each thermometer?

9 Describe at least two things you learned about concentrating solar energy by conducting today's experiment.

10 **CHALLENGE** Pose some of your own questions for your classmates to answer.

 © The Math Learning Center | mathlearningcenter.org

NAME | DATE

Solar Concentration

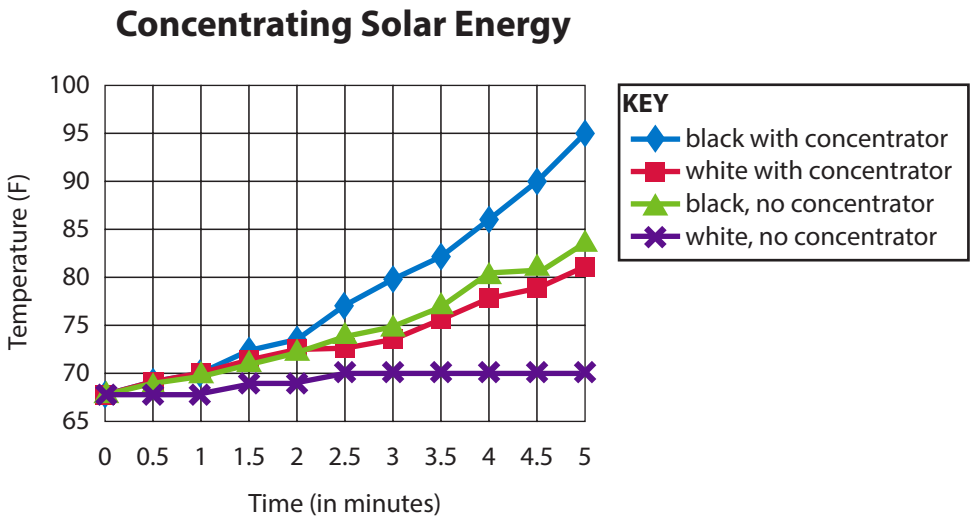

A team of students in Mr. Ivy's class concentrated solar energy on thermometers and collected data. The graph below shows the data the students collected.

1 What was the change in temperature from start to finish for the white thermometer with the concentrator?

2 What is the difference in temperature after 5 minutes between the thermometer that absorbed the most solar energy and the one that absorbed the least?

3 How long did the white thermometer without the concentrator remain at a constant temperature?

4 During which half-minute period did the temperature rise the most for each thermometer?

5 Did the concentrator make a difference in the amount of solar energy that was absorbed by the thermometers? Explain your reasoning.

 © The Math Learning Center | mathlearningcenter.org

NAME | DATE

Collecting Solar Energy page 1 of 3

Solar collectors absorb solar energy, convert it into heat and then hold the heat, rather than letting it escape rapidly back into the atmosphere. During today's experiment, you will explore some conditions that best hold the heat.

1

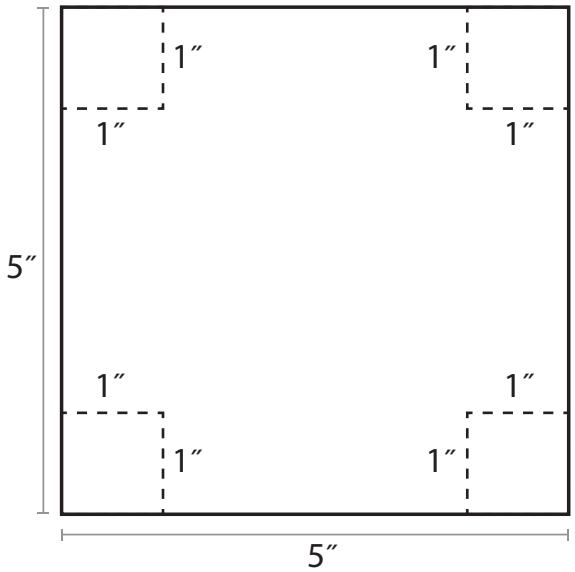

Follow these directions to set up the experiment.

- Cut out four trays, two from white paper and two from black paper, that each have a base of 3″ by 3″ and height of 1″. Use clear tape to tape the edges.

- Get four plastic cups.
- Add $\frac{1}{3}$ cup of water to each cup.
- Place a thermometer in each cup.
- Cover two cups with plastic wrap held in place with rubber bands.
- Place one covered cup in a white tray and one uncovered cup in a white tray. Place one covered cup in a black tray and one uncovered cup in a black tray.
- When your teachers directs you to, record the temperature of the water in each cup. Then go outside and place the cups and trays in a sunny place so that the sun is directly over them and there are no shadows covering them.
- Leave the cups in the sun for 30 minutes and then find and record the temperature of each cup of water.

(continued on next page)

 © The Math Learning Center | mathlearningcenter.org

NAME | DATE

Collecting Solar Energy page 2 of 3

2 Predict what will happen. Explain your reasoning.

3 In the following table, record the starting temperature of the water in each cup before you go outside. Then record the water temperature after the cups have been in the sun for 30 minutes. Calculate the change in temperature for each cup of water. When you are finished, give your table a title.

_____

	Black, with Cover	White, with Cover	Black, No Cover	White, No Cover
Start Temperature				
Temperature after 30 minutes				
Change in Temperature from Start to Finish				

(continued on next page)

 © The Math Learning Center | mathlearningcenter.org

NAME | DATE

Collecting Solar Energy page 2 of 3

4 Look at your graph. What do you notice about the data?

5 What is the difference in temperature between the collector that absorbed the most solar energy and the one that absorbed the least?

6 Describe at least two things you learned about collecting and storing solar energy by conducting today's experiment.

7 **CHALLENGE** What could you change in these solar collectors to make them absorb more solar energy? Explain your reasoning.

 © The Math Learning Center | mathlearningcenter.org

NAME | DATE

Solar Collection

A pair of students in Mr. Ivy's class collected the data in the table below.

Solar Collection Data

	Black, with Cover	White, with Cover	Black, No Cover	White, No Cover
0 min.	58° F	58° F	58° F	58° F
15 min.	64° F	62° F	60° F	59° F
30 min.	71° F	68° F	65° F	60° F
45 min.	78° F	73° F	69° F	60° F
60 min.	86° F	78° F	74° F	60° F

1

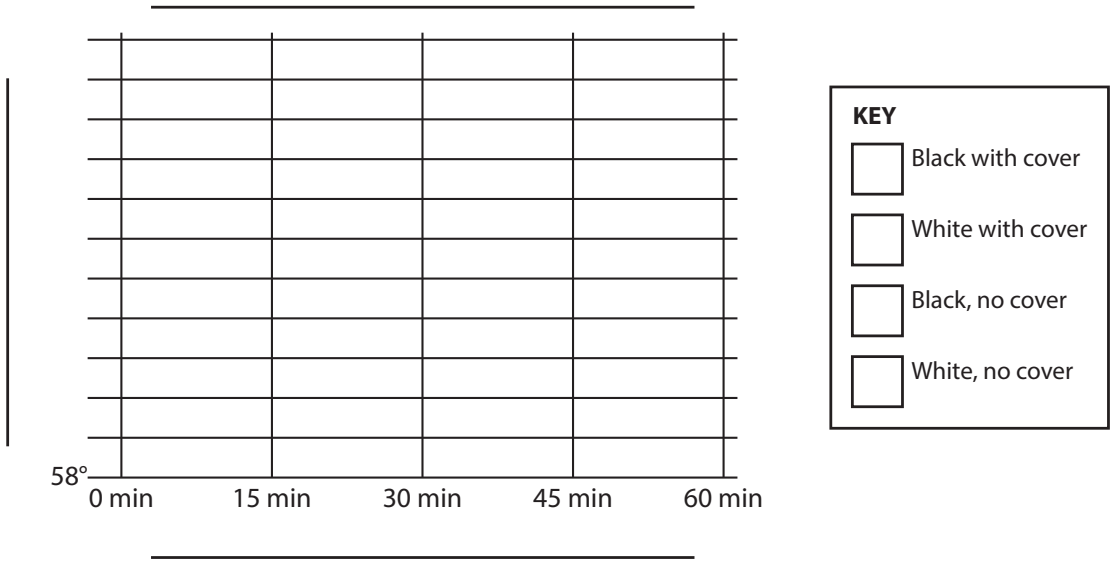

Create a graph to show their data. Be careful to set up a scale along the vertical axis that goes from the lowest to the highest temperature they recorded. Remember to title and label the graph.

Do the work and show your answers to questions 2-5 in your math journal.

2 What do you notice about the data these students collected? Write at least two observations.

3 What is the difference in temperature between the collector that absorbed the most solar energy after 60 minutes and the one that absorbed the least?

4 During which 15-minute period did the temperature rise the most for each cup of water?

5 **CHALLENGE** Convert the starting temperature and the temperature of each cup after 60 minutes to degrees Celsius. Use the formula $C = (F - 32) \times \frac{5}{9}$.

 © The Math Learning Center | mathlearningcenter.org

NAME | DATE

Solar Boxes page 1 of 2

1 Write your prediction for which of the boxes with a volume of 24 cubic inches will collect the most solar energy in 20 minutes. Explain your reasoning.

2 In the following table, record the starting temperature of each box and then its temperature after 20 minutes of being in the sun. Calculate the change in temperature for each box. Remember to give your table a title.

_____

Box Dimensions	Start Temperature	Temperature after 20 minutes	Change in Temperature from Start to Finish

(continued on next page)

 © The Math Learning Center | mathlearningcenter.org

NAME | DATE

Solar Boxes page 2 of 2

3 Find the average (mean) temperature change for each box placed in the sun. Use the data from the chart your class created. Show your work.

Box Dimensions (in inches)	Average (Mean) Temperature Change
$1 \times 6 \times 4$	
$1 \times 2 \times 12$	
$1 \times 3 \times 8$	
$2 \times 4 \times 3$	
$2 \times 2 \times 6$	
$1 \times 1 \times 24$	

4 Which box had the greatest average change in temperature? Why do you think it worked out that way?

5 **CHALLENGE** If we had a collector with a volume of 48 cubic inches, which box dimensions should we expose to the sun? Explain your reasoning.

 © The Math Learning Center | mathlearningcenter.org

NAME | DATE

More Solar Boxes

Mr. Ivy's class made solar collector boxes with a volume of 40 cubic inches, then gathered solar collection data for 10 minutes. Their data is in the table below.

Box Dimensions	Team Data (Change in Temperature, in Degrees F)					Average (Mean) Change
	Team 1	Team 2	Team 3	Team 4	Team 5	
$1 \times 1 \times 40$	22	20	19	17	15	
$1 \times 2 \times 20$	19	18	22	24	18	
$1 \times 4 \times 10$	21	19	20	20	18	
$1 \times 5 \times 8$	18	17	19	18	16	
$2 \times 2 \times 10$	13	14	16	15	13	
$2 \times 4 \times 5$	12	15	13	15	11	

1 Calculate the mean temperature change for each collector, and record it in last column. *Reminder: To find the mean temperature change for each box, add the 5 data entries in the row, and divide the total by 5. Do the work in your math journal.*

2

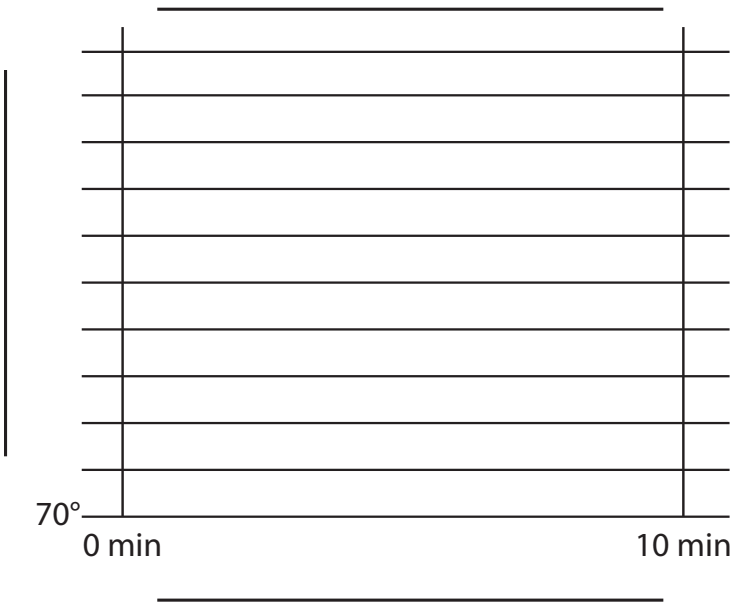

The temperature of the collectors at the start of the experiment was 70° F. Create a graph to show the mean temperature change for each box. Give the graph a title and label the axes. Use different colored pencils to represent each collector.

KEY

- ☐ $1 \times 1 \times 40$
- ☐ $1 \times 2 \times 20$
- ☐ $1 \times 4 \times 10$
- ☐ $1 \times 5 \times 8$
- ☐ $2 \times 2 \times 10$
- ☐ $2 \times 4 \times 5$

3 What is the difference in mean average temperature change between the collector that absorbed the most solar energy and the one that absorbed the least?

 © The Math Learning Center | mathlearningcenter.org

NAME | DATE

Changing Surface Area

1

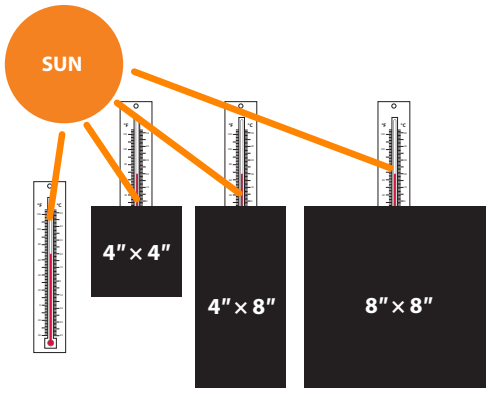

Mr. Ivy's class conducted an experiment to see whether changing the surface area of black paper exposed to the sun would make a difference in the amount of solar energy the paper absorbed. They set up the experiment like this:

They placed the pieces of black paper and thermometers in the sun and read their temperatures after 5, 10, and 15 minutes. The data they collected is in the table below.

Surface Area Data

Surface Area (in square inches)	Start Temp.	5 min.	10 min.	15 min.
0	68	70	74	78
4 × 4 = 16	68	72	78	84
4 × 8 = 32	68	75	82	90
8 × 8 = 64	68	79	91	100

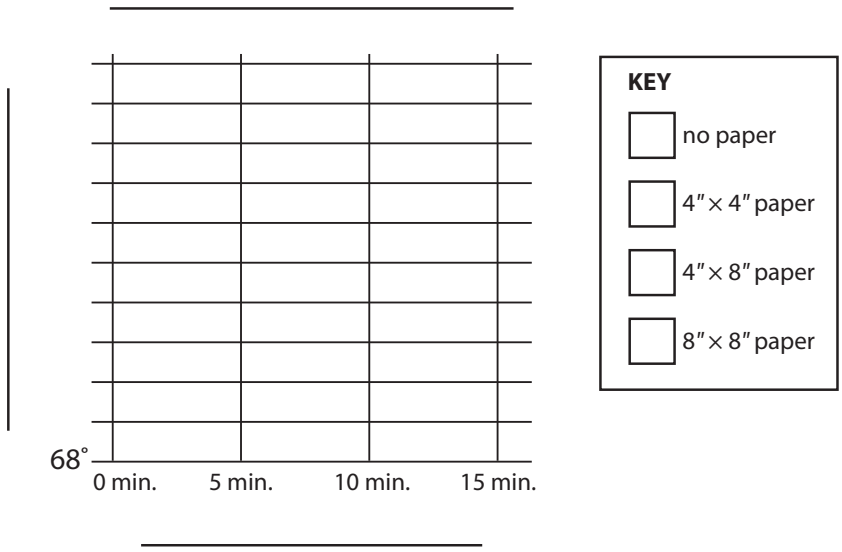

a Make a graph of their data. Give the graph a title and label the axes.

b Maya says that when they made the surface area four times bigger, the paper absorbed twice as much solar energy. Look at the data. Is she correct? Explain your reasoning in your math journal.

2 What do you predict the temperature of a thermometer placed under a 6″ × 8″ piece of black paper exposed to the sun would read after 15 minutes? Explain your reasoning.

 © The Math Learning Center | mathlearningcenter.org

NAME | DATE

Earth Materials page 1 of 2

1 What do you predict will happen to the temperature of earth materials when you place cups of four different earth materials in the sun and then move them to the shade? Explain your reasoning.

2 Follow these directions to test your prediction.

- Each team member choose a different earth material to test—dry soil, wet soil, water, or rocks.
- Get a plastic cup and mark a line on the cup 2 inches from the bottom with a marking pen.
- Place a thermometer in the cup and then carefully fill your cup to the line with the material you chose. If you are testing wet soil, pour $\frac{1}{4}$ cup water into the cup, add the dry soil to the line, and stir before adding the thermometer.

3

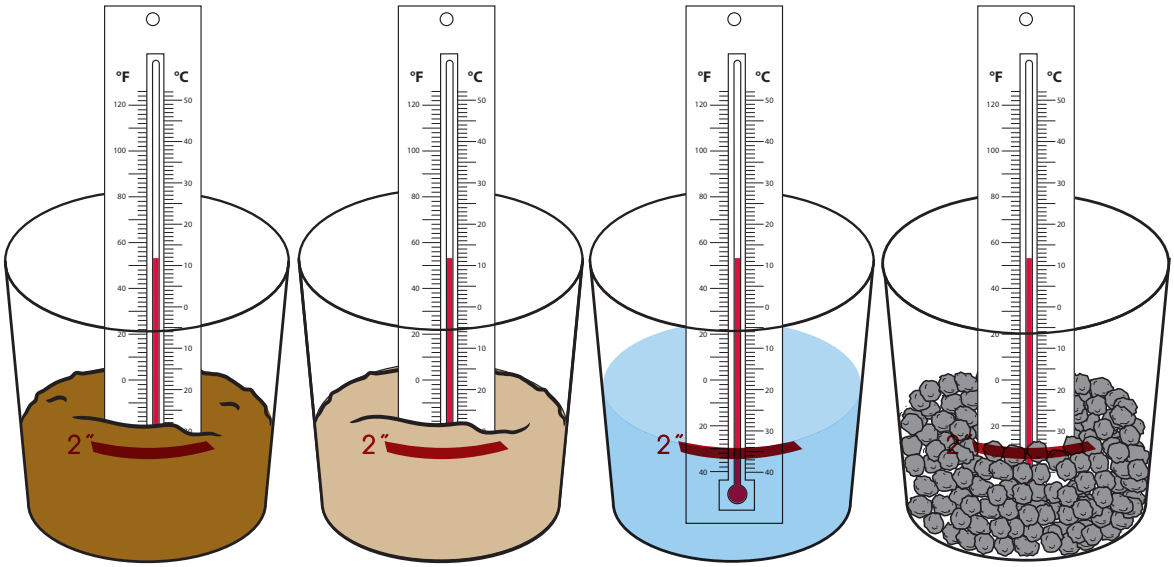

When you go outside, place the cups close together, but do not let them cast a shadow on each other. In the table on the next page, record the starting time and temperature of all of your team's cups. Then return inside to start creating a temperature/time graph.

(continued on next page)

 © The Math Learning Center | mathlearningcenter.org

NAME | DATE

Earth Materials page 2 of 2

4 Return outside in 20 minutes and record the temperature of your earth material. Then transfer the cup to the shade, take another temperature reading, and record it in the table.

5 Take a temperature reading every three minutes in the shade and record it in the table. While you are waiting, record the temperatures of all of your team's earth materials.

_____

	Time				
Temperature in the Sun					
Temperature in the Shade					

6 What do you notice about the temperature of the earth materials as they sit in the shade?

 © The Math Learning Center | mathlearningcenter.org

NAME | DATE

Earth Materials in Boxes

The students in Ms. Vega's class wanted to use boxes without lids instead of cups to test how earth materials collect and store solar energy. They decided to build all the different boxes with a volume of 96 cubic centimeters.

1 What are the dimensions of all the boxes the students made? List all of the dimensions on the left side of the table below.

Note For this task, list each set of dimensions only one time, regardless of order. For example, $2 \times 4 \times 12$ would be considered the same as $12 \times 2 \times 4$ or $4 \times 12 \times 2$.

2 The students filled each box with an earth material. They placed each box in the sun so that the side with the greatest surface area was most exposed to the sun. For each box, list the surface area of the side that the students chose to expose in the table below.

Dimensions of the boxes	Surface area of the exposed side

3 Predict what happened to the temperature when the students placed dry soil in each box. Explain your reasoning.

4 Predict what happened when they placed water in each box. Explain your reasoning.

 © The Math Learning Center | mathlearningcenter.org

NAME | **DATE**

Earth Materials Questions

Use your Earth Materials Graph to help answer these questions.

1 Look at the graph. What do you notice about the data? Write at least two observations.

2 Which material collected the most solar energy? How do you know?

3 Which material collected the least solar energy? How do you know?

4 Which material lost the most heat? How do you know?

5 Which material stored the heat the longest? How do you know?

6 Describe at least two things you learned about collecting and storing solar energy in earth materials by conducting this experiment.

 © The Math Learning Center | mathlearningcenter.org

NAME | DATE

Earth Materials Experiment

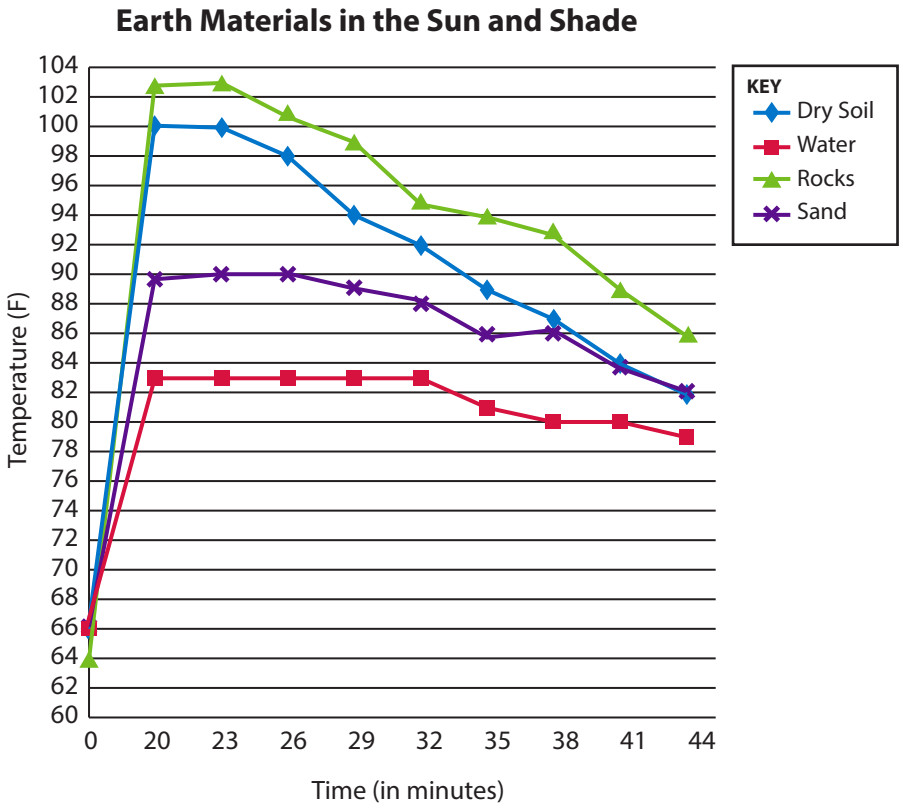

Mr. Ivy's class conducted an experiment to test the collection and storage of solar energy in earth materials. They left the materials in the sun for 20 minutes, then moved them to the shade and took temperature readings every 3 minutes. The graph below shows their results.

1 What was the temperature change in the shade for dry soil?

2 Which material collected the least solar energy? How do you know?

3 Which material lost the most heat? How do you know?

4 How does sand compare to the other earth materials the class tested?

 © The Math Learning Center | mathlearningcenter.org

NAME | DATE

Window Orientation page 1 of 2

Students in Mr. Ivy's class wanted to conduct an experiment about the effect of the size and placement of windows on the amount of heat a house collected. They remembered reading that passive solar houses have large windows facing south to allow sunlight to enter in the winter and that awnings can protect the south facing windows from the sun when it is high in the sky in the summer. The class made model houses with different-size windows. They placed the large window on one house toward the sun. On another house, they placed the small window toward the sun. On a third house, they placed an awning over the large window and faced it toward the sun. On a fourth house, they added a solar water heater on the floor of the house, faced the large window toward the sun, and let the sun shine directly onto the solar water heater.

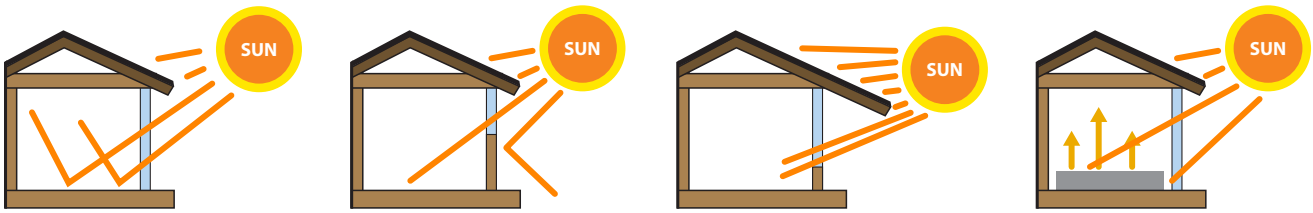

House A **House B** **House C** **House D**

They left the houses in the sun for two hours and took temperature readings every half-hour. Then they removed all of the houses from the sun and continued to take temperature readings. The class then created a graph of their data:

Window Orientation Graph

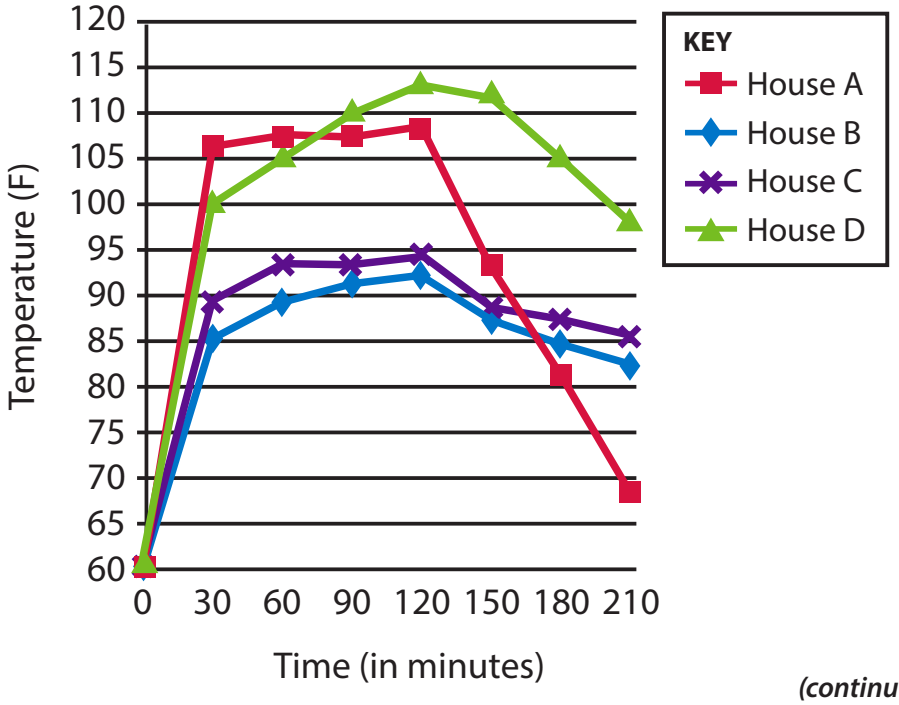

(continued on next page)

 © The Math Learning Center | mathlearningcenter.org

NAME | **DATE**

Window Orientation page 2 of 2

1 What do you notice about the data? List at least three observations.

2 Which house is best for the summer? Explain your reasoning.

3 Which house is best for the winter? Explain your reasoning.

 © The Math Learning Center | mathlearningcenter.org

NAME | DATE

Making Windows

Solve each problem. Show your work using words, numbers, or labeled sketches.

1 Mr. Ivy's class made model houses with the dimensions of 11″ wide by 10″ long by 8″ tall. What is the volume of one of their model houses?

2 What is the combined surface area of the four walls?

3 The students need to cut out windows that will take up $\frac{1}{6}$ of the surface area of the four walls. How many square inches of windows do they need to cut out?

4 Draw a sketch of each of the four walls with the windows cut out. Label the dimensions of each of the windows.

 © The Math Learning Center | mathlearningcenter.org

NAME | DATE

Insulation Materials page 1 of 3

1 Which insulator do you think will keep a cup of warm water warmest the longest? Explain your reasoning.

2

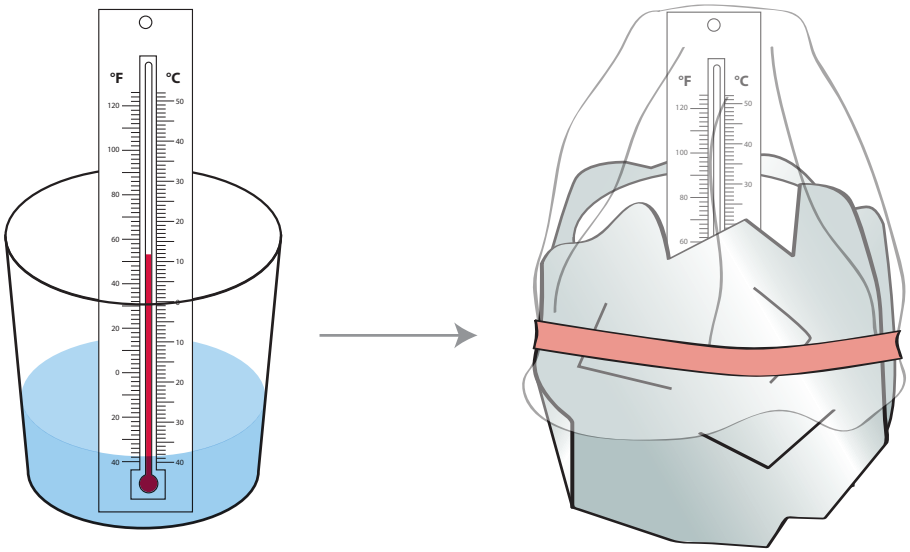

Follow these directions to test your prediction.

- Each team member choose a different insulation material to test.
  One person will be in charge of the control cup and will not use insulation material.
- Surround your cup with your insulation material.
- Fill your cup with $\frac{1}{3}$ cup hot water.
- Place a thermometer in the cup and record the temperature.
- Seal the cup with plastic wrap and a rubber band.
- Place a thermometer in one uninsulated, uncovered cup to act as the control.
- Record the temperature of your cup every four minutes in the table that follows.
- Get the data from your other team members after each temperature reading and record it in the table, too.
- Stop recording temperatures after 16 minutes.

 © The Math Learning Center | mathlearningcenter.org

NAME | **DATE**

Insulation Materials page 2 of 3

3 Record your data in the table below. Enter the data for the other insulation materials next to your data.

Materials						
Starting Temperature						
Temperature at 4 minutes						
Temperature at 8 minutes						
Temperature at 12 minutes						
Temperature at 16 minutes						
Change in Temperature						

4

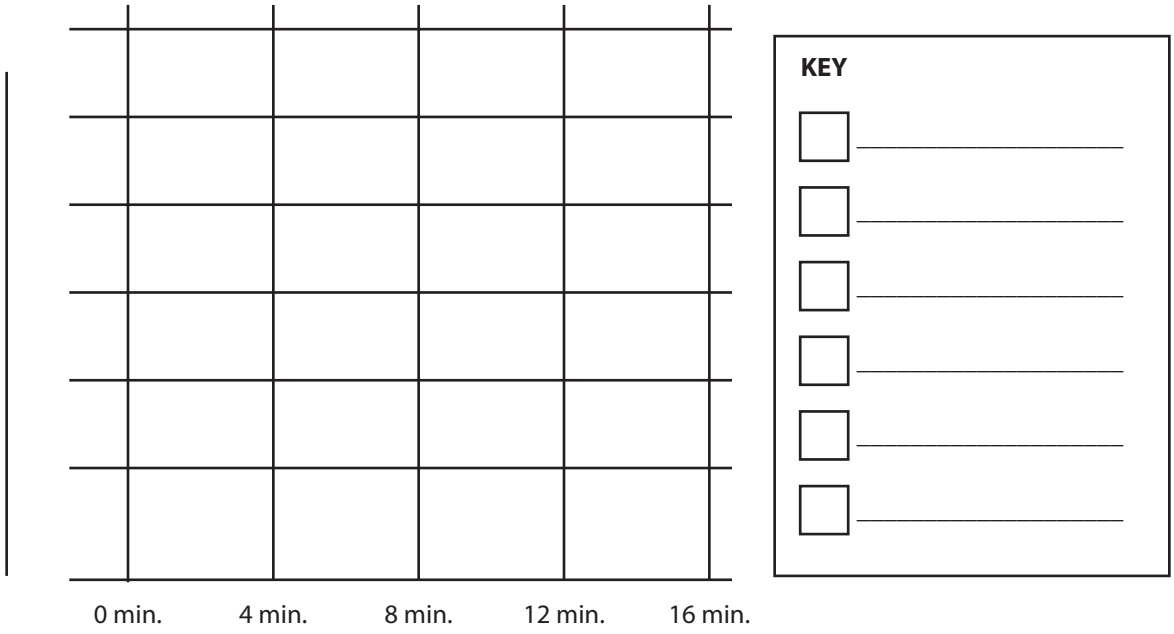

Plot the data your team collected on a graph. Give the graph a title and label each axis.

 © The Math Learning Center | mathlearningcenter.org

NAME | **DATE**

Insulation Materials page 3 of 3

5 What do you notice about the data? Record at least two observations.

6 How does the temperature change over time?

7 Which was the best insulator and which was the worst? How do you know?

8 **CHALLENGE** Using the same materials, how could you make an even better insulator?

 © The Math Learning Center | mathlearningcenter.org

NAME | DATE

Amount of Insulation Materials

1

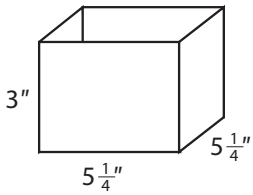

The students in Ms. Vega's class wanted to test the insulating qualities of different materials using boxes instead of cups. They built boxes, open at the top, with walls that were 3″ tall by $5\frac{1}{4}$″ wide.

a What is the surface area of one of the four walls? Show your work.

b What is the surface area of the bottom of the box? Show your work.

c The floor and all four walls need to be insulated. What is the total surface area the class needs to cover with insulation materials? Show your work.

2 The class has styrofoam that comes in sheets with the dimensions of 9.5″ × 9.5″. Is one sheet enough to cover one box? If it is, draw a sketch showing how. If it isn't, explain why.

 © The Math Learning Center | mathlearningcenter.org

NAME | DATE

Insulating Our House

1 Follow these requirements to insulate your house.

- You can insulate your door, but it must open and close.
- You may not cover your windows with anything but curtains or storm windows.
- Insulation on the floor and walls cannot exceed $\frac{1}{2}$ inch in thickness. The ceiling cannot exceed 1 inch.

2 Examine the insulation materials available and their cost.

- You may not buy more than $4.00 of insulation materials.
- As a team, determine the type and amount of the materials you want to use.
- Use scratch paper to draw sketches to help you determine the amount of each material you need.
- Record the amount and cost of each insulation material on the cost sheet below.
- Calculate the total cost for all the materials and write it below the table.
- Check your calculations to make sure you have enough of every material you need.
- When you have completed the cost sheet, send a team member to buy the materials from your teacher.

Insulation Costs

Insulation Material	Cost per Unit (piece, sheet, etc.)	Amount Needed	Total Cost
		Total Cost of All Materials	

 © The Math Learning Center | mathlearningcenter.org

NAME | DATE

Buying Window Materials

The students in Mr. Ivy's class plan to buy some insulation materials for their model houses. The costs are listed in the table below.

Insulation Material	Cost
weatherstripping (electrician's tape)	$\frac{1}{2}$ yard @ $0.25
storm windows (transparency film)	8.5″ × 11″ @ $0.50 each
newspaper	1 sheet @ $0.20
felt	8.5″ × 5.5″ @ $0.35 each
polyester-blend fabric (curtains)	$0.40 per 42 square inches
masking tape	1 roll @ $0.40
caulking (tacky glue)	2 feet @ $0.25

1 Ramon's team wants to use weatherstripping. How many inches of weatherstripping will one window of their house get if two windows share $\frac{1}{2}$ yard equally? Show your work.

2 Suki's team's house has 12 windows, each with a perimeter of 9 inches. How many yards of weatherstripping do they need to buy? Show your work.

3 Sarah's team needs $\frac{1}{3}$ foot of caulking per small window. Sarah says that 2 feet is enough for their 4 small windows. Is she correct? Why or why not?

4 **CHALLENGE** Sarah's team wants to make curtains for their windows. Their windows have 56 square inches of total surface area. How much do they need to spend on curtain material? How much material will be left? Use pictures, numbers, and words to show your answer.

 © The Math Learning Center | mathlearningcenter.org

Testing Our House page 1 of 2

In this experiment, your team will fill the container with hot water and place it inside your insulated house. The container of hot water will act as a furnace to heat the house.

1 What do you think will happen to the temperature of your house when you add the hot water furnace and let it sit for two hours?

2

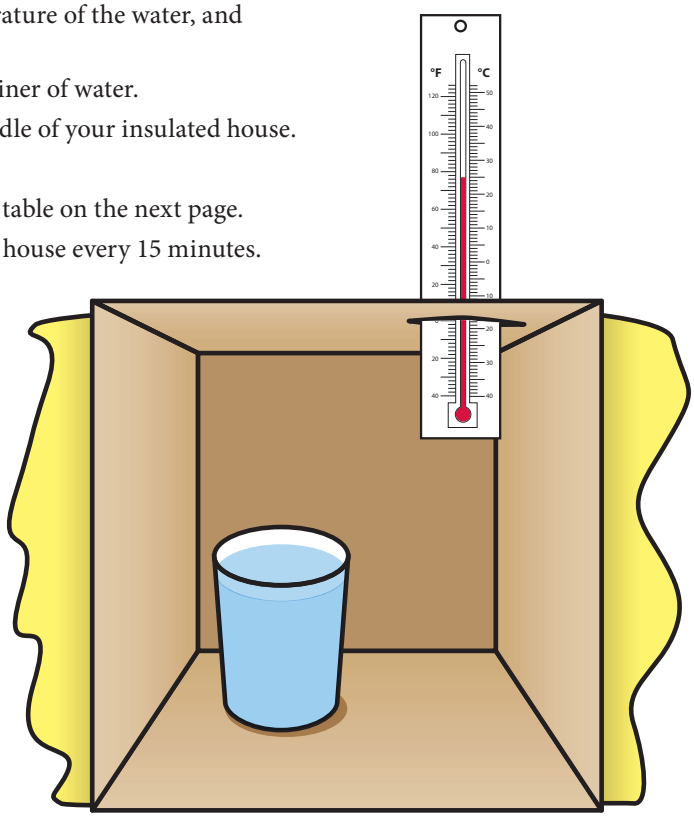

Follow these directions to test your prediction.

- Cut a small hole in your roof just large enough to slide one of your thermometers through.
- Align the thermometer at the 0° F mark.
- Fill a container with two cups of hot water.
- Use your second thermometer to find the temperature of the water, and record it in the table on the next page.
- Remove the second thermometer from the container of water.
- Carefully place the container of water in the middle of your insulated house.
- Place the roof on top of your house.
- Record the temperature inside your house in the table on the next page.
- Measure and record the temperature inside your house every 15 minutes.

(continued on next page)

 © The Math Learning Center | mathlearningcenter.org

NAME | DATE

Testing Our House page 2 of 2

3 Record your data in the table below.

_____

Water temperature:

Minutes Passed	Actual Clock Time	House Temperature (in Degrees Fahrenheit)
0 Minutes		
15 Minutes		
30 Minute		
45 Minutes		
60 Minutes		
75 Minutes		
90 Minutes		
105 Minutes		
120 Minutes		

4 Based on the data you've collected in the first 30 minutes, do you want to change your prediction? Explain your reasoning.

 © The Math Learning Center | mathlearningcenter.org

NAME | DATE

Insulation Experiment

1

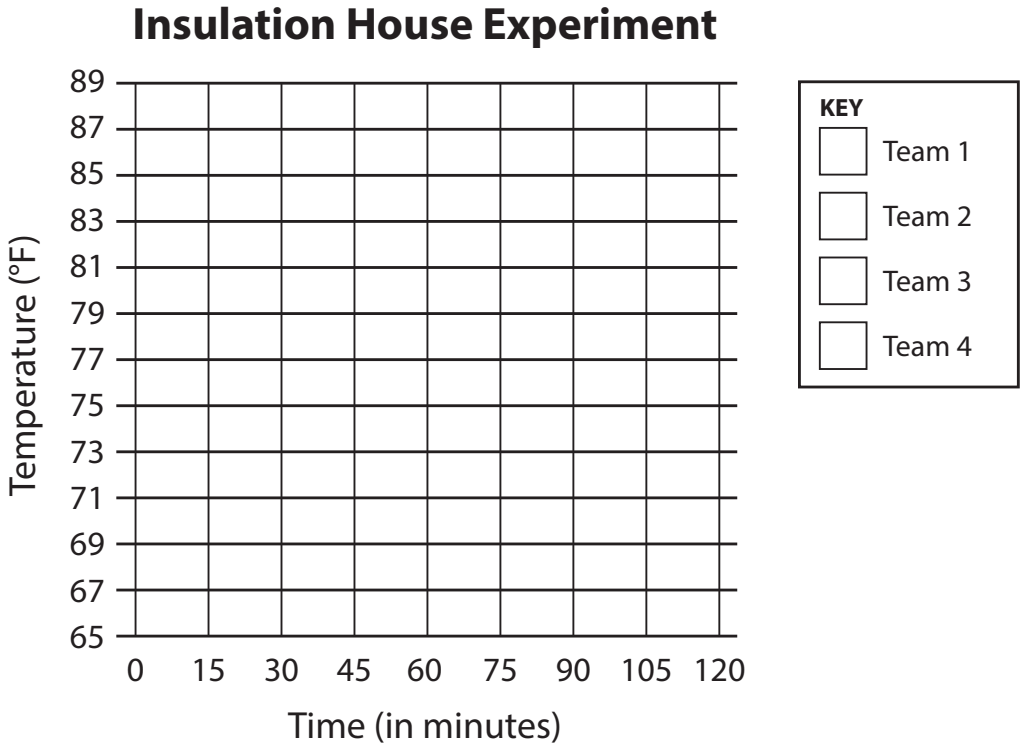

Mr. Ivy's class tested the insulation efficiency of their model houses. The class data is in the table below.

Time	Temperature			
	Team 1	**Team 2**	**Team 3**	**Team 4**
0	66	66	67	66
15	82	81	83	82
30	82	81	84	81
45	81	81	84	79
60	80	81	84	78
75	79	81	83	77
90	77	80	82	75
105	75	80	80	74
120	72	79	78	73

Plot the data on the graph below. Give the graph a title and label the axes.

For the next three questions, explain your reasoning in your math journal.

2 Which team had the most efficient house?

3 Which team had the least efficient house?

4 Predict what the temperature in each house was after 3 hours.

 © The Math Learning Center | mathlearningcenter.org

NAME | DATE

Insulation Graph Questions

After you create your graph, answer the following questions.

1 Once your house heated up, how efficient was it at maintaining its temperature? What was the temperature change from the highest temperature until your team stopped taking readings?

2 What would you do differently if you could insulate your house again? Record at least two changes you would make.

Look at another team's graph and your own together.

3 What was the other team's temperature change, from the highest temperature until they stopped taking readings? How does that compare with yours?

4 Look at your line's slope and the other team's line's slope as the temperature decreases. Which one is steeper? What does this mean?

5 Examine the other team's house. Look at the insulation they used, and compare it with yours. Write at least three reasons why there might be a difference in the insulation efficiency of the two houses.

 © The Math Learning Center | mathlearningcenter.org

NAME | DATE

Using Energy

1 Cole's neighbors are interested in incorporating several solar energy features into their home. They gathered information and found that they can save approximately $\frac{1}{5}$ on basic electricity costs and an additional $\frac{1}{4}$ on heating costs.

a What fraction of their utility bill will Cole's neighbors save by using solar energy? Show your work.

b If Cole's neighbors' monthly utility bill is approximately $200, how much money can they save on their bill each month? Show your work.

2

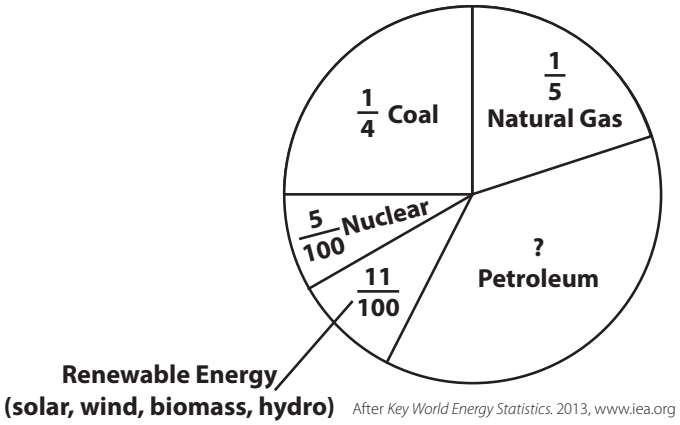

The graph below shows the sources of energy used throughout the world.

After *Key World Energy Statistics*. 2013, www.iea.org

a What fraction of the energy used is petroleum? Show your work.

b How much more petroleum is used than renewable energy sources? Show your work.

 © The Math Learning Center | mathlearningcenter.org

NAME | DATE

Solar Devices page 1 of 3

1 Set up your house to test the efficiency of your solar collector.

- Place the thermometer in the slot and line it up with the 0° F line.
- Read the temperature, and record the temperature and time in the table below.

	Temperature	Time
Start		
End		

- Figure out the time 20 minutes from now, and record the end time in the table.

2 After 20 minutes, remove the thermometer and record the temperature. What is the change in temperature?

3

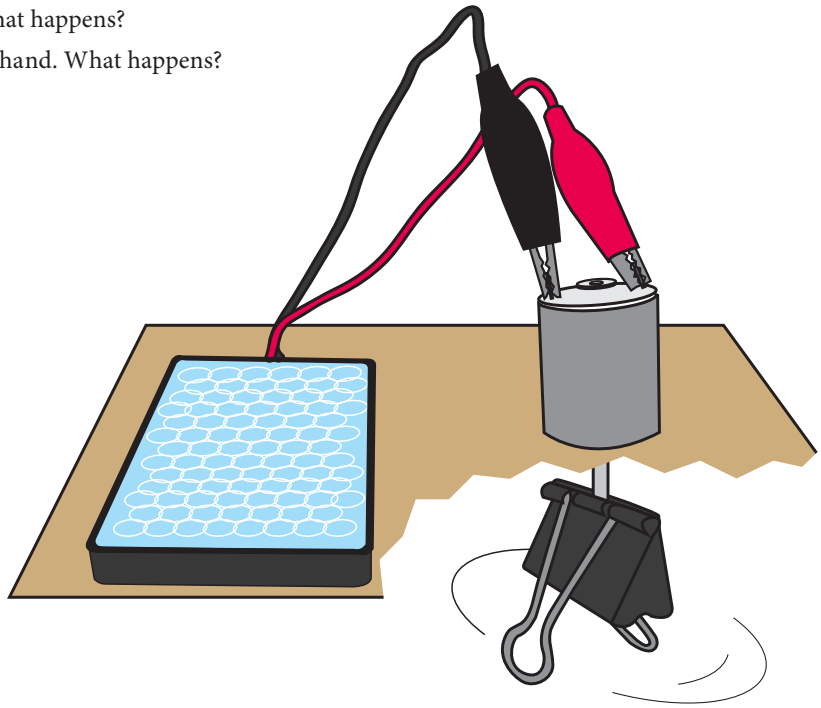

Photovoltaic (PV) cells absorb solar energy and convert it to electricity. A motor converts electricity into motion. Follow these directions to see how a PV cell can run a fan for your model house.

- Place the motor stem in the slot you made on the roof (where the thermometer usually goes).
- Open up your house and carefully attach the binder clip to the stem of the motor inside your house. This will serve as a fan. Make sure the clip is not touching the top of your ceiling.
- Close the house and place the PV panel on top.
- Carefully connect the PV panel to the motor by attaching the black and red clips to each metal piece on the motor.
- Look through a window. What happens?
- Cover the PV cell with your hand. What happens?

(continued on next page)

 © The Math Learning Center | mathlearningcenter.org

NAME | DATE

Solar Devices page 2 of 3

4 Now that your house is set up for testing, follow these directions to conduct experiments with your PV cells and record your observations.

a Place the PV cell in bright sunlight. Write at least two observations about the rate of spin of the fan.

b Have a team member cover half of the PV cell with a piece of paper. Write at least two observations about the rate of spin of the fan.

c Now try covering $\frac{3}{4}$ of the PV cell with the paper. Write at least two observations about the rate of spin of the fan.

d How much of the PV cell can you cover before the motor stops?

e Hold the PV cell at different angles to the sun. Write at least two observations about the rate of spin of the fan.

f What do you think is the best angle to point the PV cell? Explain your reasoning.

(continued on next page)

 © The Math Learning Center | mathlearningcenter.org

NAME | DATE

Solar Devices page 3 of 3

5 When the sunlight hits the PV cell, it produces watts of electricity. The more surface area exposed, the more watts the PV cell generates. One PV cell can generate 0.18 watts per square inch of surface area. How many watts can your PV cell generate? (Hint: the dimensions are $1\frac{1}{2}$ inches by 3 inches.)

6 If you connect PV cells together, they can generate more electricity than one alone. If 1 PV cell can generate 0.18 watts per square inch, how many watts could 5 PV cells like yours generate?

7 **CHALLENGE** When you covered $\frac{3}{4}$ of your PV cell with paper, how many watts was it generating?

 © The Math Learning Center | mathlearningcenter.org

NAME | DATE

Solar PV Cells

1 Sage's team added 8 photovoltaic (PV) cells to the roof of their model house. Each PV cell has dimensions of $2 \times 3\frac{1}{2}$ inches. If each PV cell can provide 0.18 watts per square inch, how many total watts can these 8 PV cells produce? Show your work.

2 Satellites use PV cells to run their instruments. The cells are attached to the outer surface of the satellite.

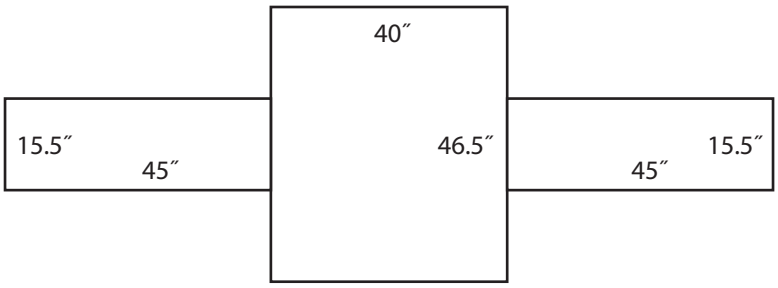

a Look at the picture of the satellite below. The PV cells on the surface of the satellite can provide 0.18 watts per square inch, and the satellite needs 580 watts. Is there enough surface area to meet this satellite's electrical needs? Show your work.

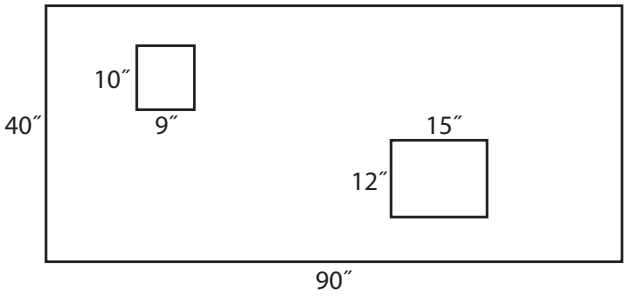

b This satellite has two holes that do not have PV cells. The remaining PV cells on the surface of the satellite can provide 0.18 watts per square inch, and the satellite needs 600 watts. Is there enough surface area to meet this satellite's electrical needs? Show your work.

 © The Math Learning Center | mathlearningcenter.org

NAME | DATE

Solar Collector Experiment

Mr. Ivy's class tested their model houses with the added solar collectors. The class data is in the table shown here.

Time	Temperature (°F)			
	Team 1	Team 2	Team 3	Team 4
0	66	66	67	66
15	87	86	88	92
30	89	88	92	88
45	90	89	93	87
60	88	89	92	85
75	87	88	92	82
90	86	88	92	80
105	84	88	91	79
120	82	88	91	78

1

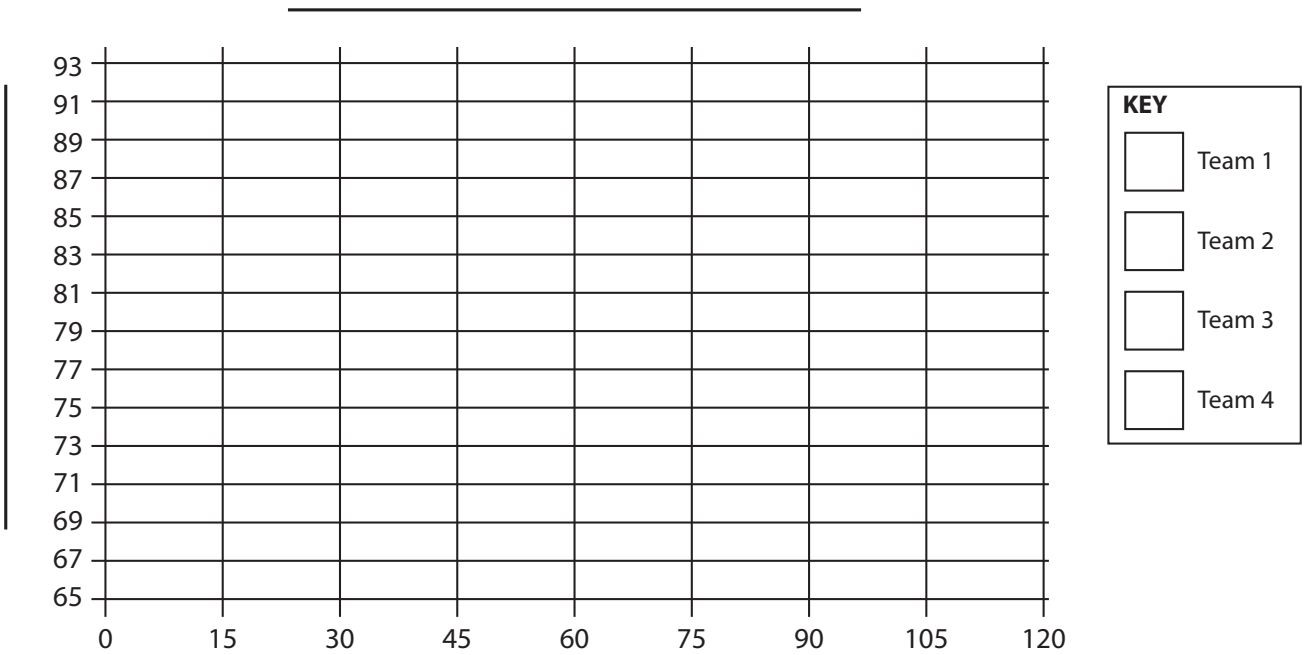

Plot the data on a graph, then answer the questions. Title and label the graph.

2 Which team had the most efficient solar collector? Explain your reasoning.

3 Based on the data and your own experiments, what type of solar collector did Team 3 build? Explain your reasoning.

 © The Math Learning Center | mathlearningcenter.org

NAME | DATE

Choosing Our Materials page 1 of 2

1 Determine the minimum amount of cardboard you need for the house, and list the size of each piece you'll need to cut.

2 Determine the minimum size of the piece of window material you need for the windows, and list the size of each piece you'll need to cut. Remember that you need to make each piece $\frac{1}{8}''$ larger than the window opening, all the way around.

3 Determine the materials you need for any solar collection devices you are incorporating and list them below.

(continued on next page)

 © The Math Learning Center | mathlearningcenter.org

NAME | DATE

Choosing Our Materials page 2 of 2

4 Determine the insulation you need.

- As a team, determine the type and amount of the materials you want to use.
- Record the amount and cost of each insulation material on the cost sheet below.
- Calculate the total cost for all the materials and write it below the table.
- Check your calculations to make sure you have enough of every material you need.
- When you have completed the cost sheet, send a team member to buy the materials from your teacher.

Insulation Costs

Insulation Material	Cost per Unit (piece, sheet, etc.)	Amount Needed	Total Cost
		Total Cost of All Materials	

 © The Math Learning Center | mathlearningcenter.org

NAME | **DATE**

Another Solar House

1 One team in Mr. Ivy's class made a model house with dimensions 12″ wide by $13\frac{1}{2}$″ long by 8″ tall. What is the volume of their model house? Show your work.

2 What is the total surface area of the model house's four walls? Show your work.

3 The team needs to cut out windows that take up $\frac{1}{6}$ of the surface area of the four walls. How many square inches of windows do they need to cut out? Show your work.

4 Find and list at least three more sets of dimensions a team could use to make a model house with the same volume as the team in problem 1 above. Show your work.

5 Which house dimensions would you choose to make? Explain your reasoning.

 © The Math Learning Center | mathlearningcenter.org

NAME | DATE

Determining House Materials

One team in Mr. Ivy's class made a model house with dimensions 12″ wide by 18″ long by 6″ tall. They want to buy some insulation materials. The costs are in the table below.

Insulation Material	Cost
Weatherstripping (electrician's or duct tape)	$\frac{1}{2}$ yard @ $0.25
Storm windows (transparency film)	8.5″ × 11″ @ $0.50 ea.
Foam sheeting	8.5″ × 5.5″ @ $0.20 ea.
Newspaper	1 sheet @ $0.20
Paper towels	1 towel @ $0.20
Felt	8.5″ × 5.5″ @ $0.35 ea.
Polyester/blend fabric (insulation or curtains)	$0.50 per 72 sq. in.
Masking tape	1 roll @ $0.40
Caulking (glue)	1 bottle @ $0.50

1 The team decided to buy foam sheeting for the floor, ceiling, and one of the small walls without windows. How much foam sheeting do they need to buy? Show your work.

2 The house has 8 windows that each have an area of $4\frac{1}{2}$ square inches, and 1 more window with an area of 24 square inches. Ava says they only need half of one transparency film for storm windows. Is she correct? Explain your reasoning.

3 The team decided to use weatherstripping. How many inches of weatherstripping will each of their small windows get if 2 windows share $\frac{1}{2}$ yard equally? Show your work. If you need more room, write in your math journal.

 © The Math Learning Center | mathlearningcenter.org

NAME | DATE

Testing Our Final Houses page 1 of 3

1 With your team, set up your house to test its efficiency. Then record and analyze data on this page individually.

- Place the thermometer in the slot, and line it up with the 0° F line.
- Read the Start (in sun) temperature and record it and the start time in the table below. Remember to label the time a.m. or p.m.

	Total Minutes	**Time**	**Temperature** in degrees Fahrenheit
Start (in sun)	0		
End (in sun)	20		
After 20 minutes inside	40		
After 40 minutes inside	60		

- Figure out the time it will be 20 minutes from now, and record the End (in sun) time in the table. Remember to come back and check the temperature at this time.
- After 20 minutes in the sun, take the temperature reading of your house and record it in the table.

2 Carefully take your house inside the classroom.

- Figure out the times you need to check the temperatures again and record these times in the table. Remember to check the temperatures at these times.
- After 20 minutes inside, take the temperature reading and record it in the table.

3 What was the temperature change of your house in the sun?

4 What was the temperature change from the time you brought your house inside until it was inside for 20 minutes?

5 What was the total temperature change of your house at that time?

(continued on next page)

 © The Math Learning Center | mathlearningcenter.org

NAME | **DATE**

Testing Our Final Houses page 2 of 3

6

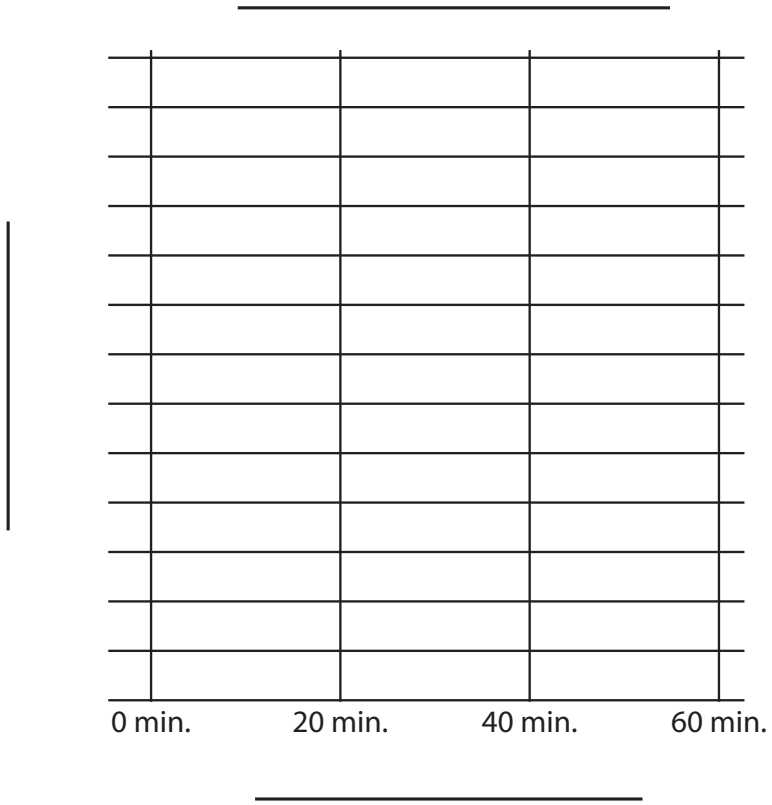

Plot the data your team collected on a graph. Give the graph a title and label each axis.

7 What do you notice about the data? Record at least three observations.

(continued on next page)

NAME | DATE

Testing Our Final Houses page 3 of 3

8 After 40 minutes inside, take one last temperature reading and add the data to your graph. Then answer the following questions:

a Did your house continue to lose its heat at the same rate? Explain how you know and why you think this happened.

b What temperature do you think your house will be after 2 hours? Explain your reasoning.

c Are you happy with your results? What could you change to keep your house warmer for a longer period of time?

 © The Math Learning Center | mathlearningcenter.org

NAME | DATE

Floor Plan page 1 of 2

1 One team in Mr. Ivy's class made a model house 9″ long by 12″ wide by 4″ tall. Draw a bird's-eye view of their model to scale. Label the scale you choose.

Scale _____

2 Now draw and label a floor plan for the model, using your scaled drawing above. Remember to scale the dimensions of each room as you add it.

- The bedroom is $\frac{1}{4}$ the area of the whole model.
- The bathroom is $\frac{1}{8}$ the area of the whole model.
- The kitchen is $4\frac{1}{2}$ inches by 6 inches.
- The living room is the space left over.

(continued on next page)

 © The Math Learning Center | mathlearningcenter.org

NAME | DATE

Floor Plan page 2 of 2

3 If the dimensions of the entire floor of the model house are 9″ × 12″, what is the area of each room? Use numbers, sketches, or words to show your work.

Bedroom	Bathroom
Kitchen	**Living Room**

 © The Math Learning Center | mathlearningcenter.org

NAME | DATE

Room Volume

1

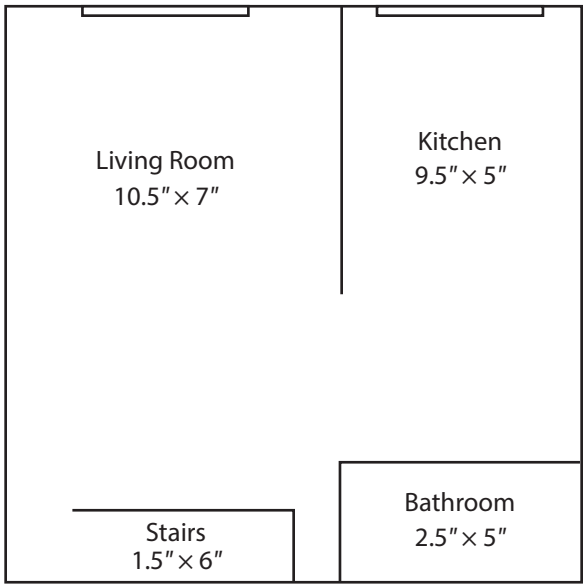

One team in Mr. Ivy's class made a model house with dimensions 12″ wide by 12″ long by 8″ tall. They want to make a two-story house, but they aren't sure they have enough room. What is the height of each floor in the real house if they use a scale factor of 30 inches to 1 inch? Do they have enough room to make two stories? Why or why not?

2 The team decides to make a kitchen, living room, and bathroom on the main floor. They made a drawing like the one here. What is the volume of each room in their model? Show your work.

3 **CHALLENGE** What is the volume of each room in the actual house if the scale factor is 30″ to 1″? Show your work.

 © The Math Learning Center | mathlearningcenter.org

NAME | DATE

More Solar Features

1 A team in Mr. Ivy's class wanted to add more solar energy features to their house. The house is 9″ long by 12″ wide by 5″ tall. One large window takes up $\frac{2}{3}$ of the large wall.

a What is the area of their large window? Show your work.

b List two pairs of possible dimensions for the large window. Tell which pair you would choose, and explain why.

c The team wants to add an awning to provide shade in the summer. The material sells for $1.50 for every 2″ by $2\frac{1}{2}$″ piece. How much do they need to spend on an awning to cover their window? Show your work using numbers, words, or labeled sketches. Use your math journal if you need more room.

2 The team wants to cover $\frac{1}{2}$ of the area of their house's roof with photovoltaic (PV) cells. Each PV cell has dimensions of 2×3 inches.

a How many PV cells will it take to cover $\frac{1}{2}$ of the area of the roof on this house? Show your work.

b If PV cells can provide 0.18 watts of electricity per square inch, how many total watts can the cells on this house produce? Show your work.

 © The Math Learning Center | mathlearningcenter.org