Name _____ Date _____

1.

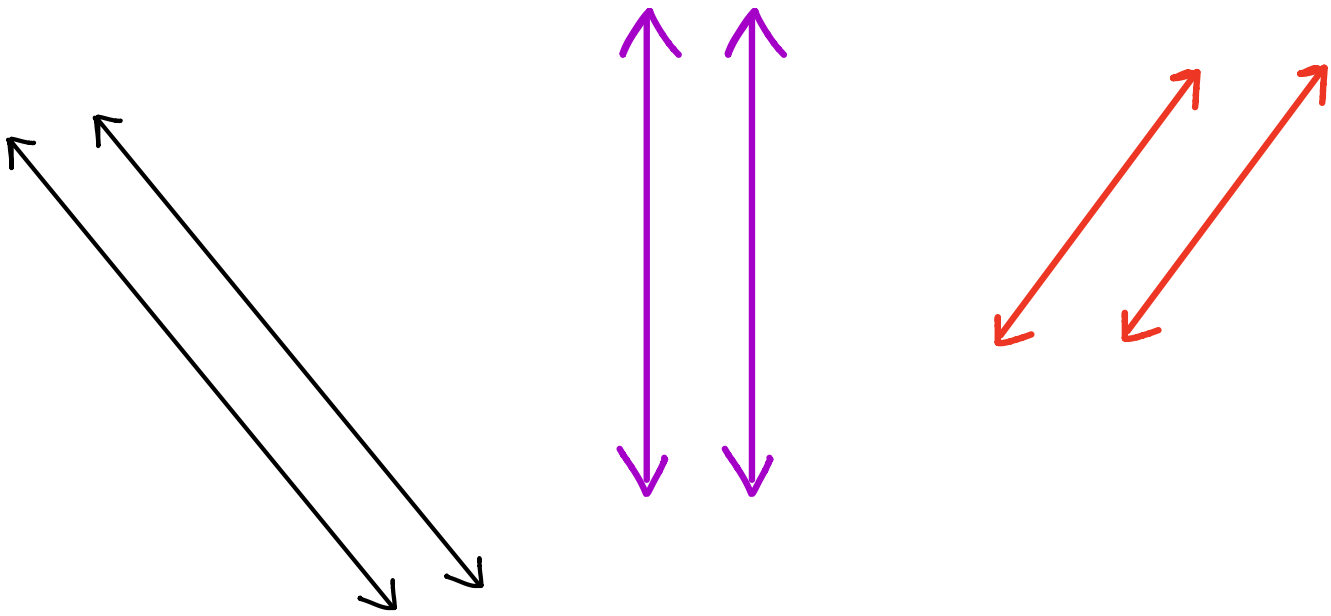

Use your right angle template and straightedge to draw at least three sets of parallel lines in the space below.

(Answers will vary.)

NOTE: Since there is no grid, we will use estimation

2.

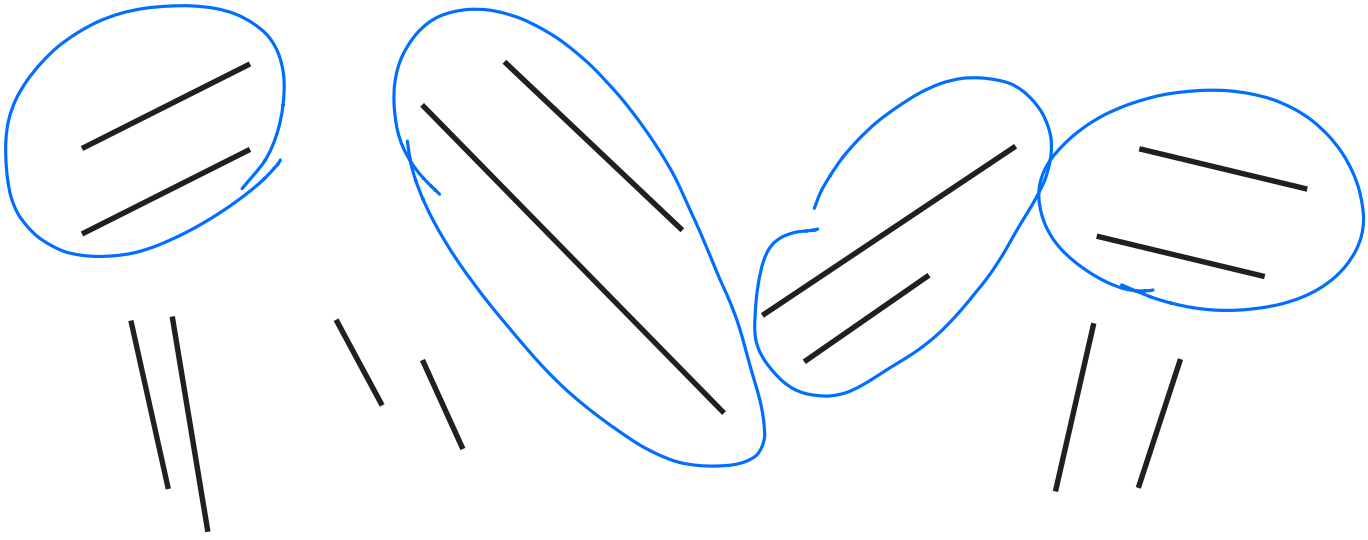

Circle the segments that are parallel.

©2015 Great Minds eureka-math.org
G5-M6-TE-1.3.0-10.2015

3.

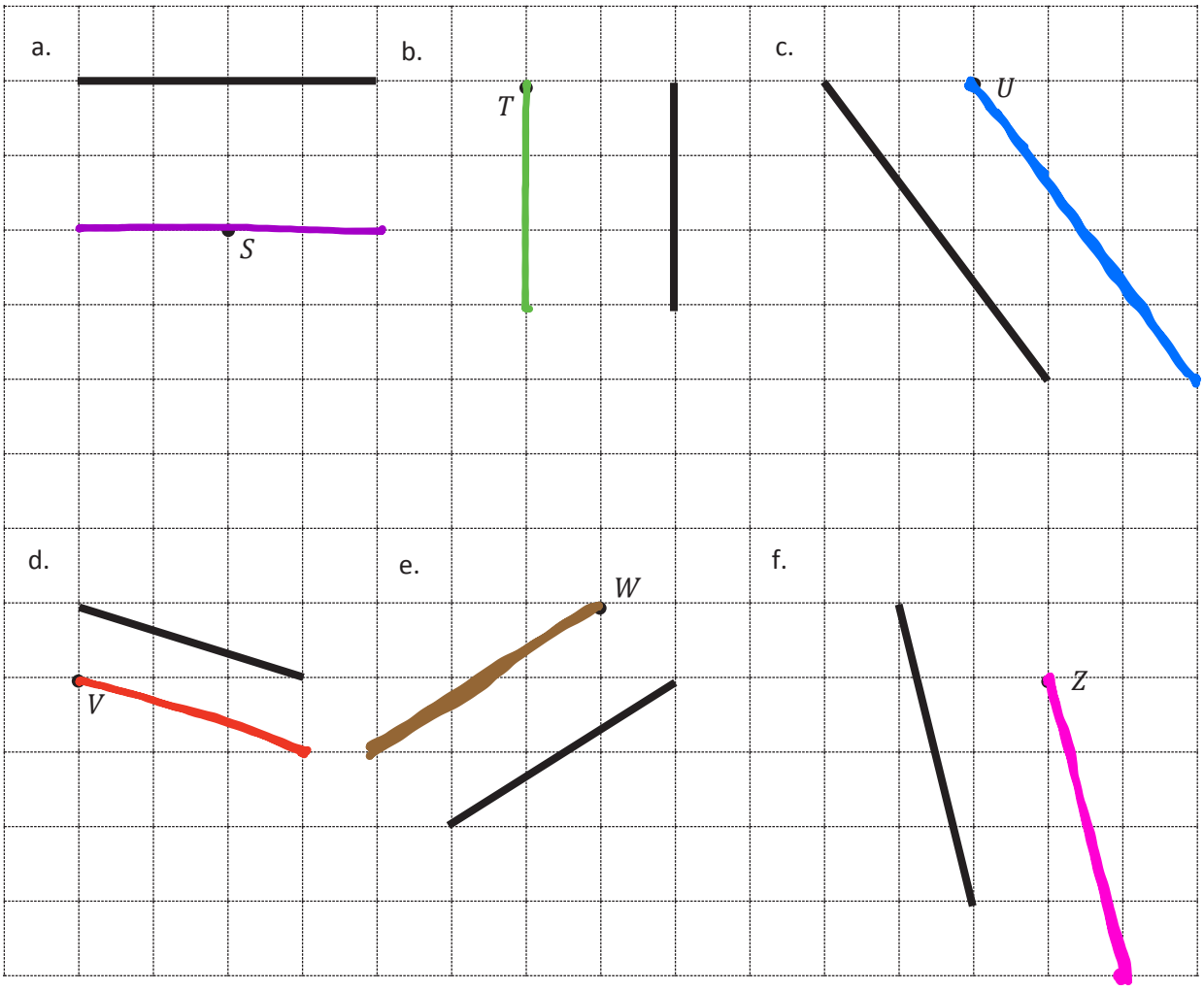

Use your straightedge to draw a segment parallel to each segment through the given point.

4.

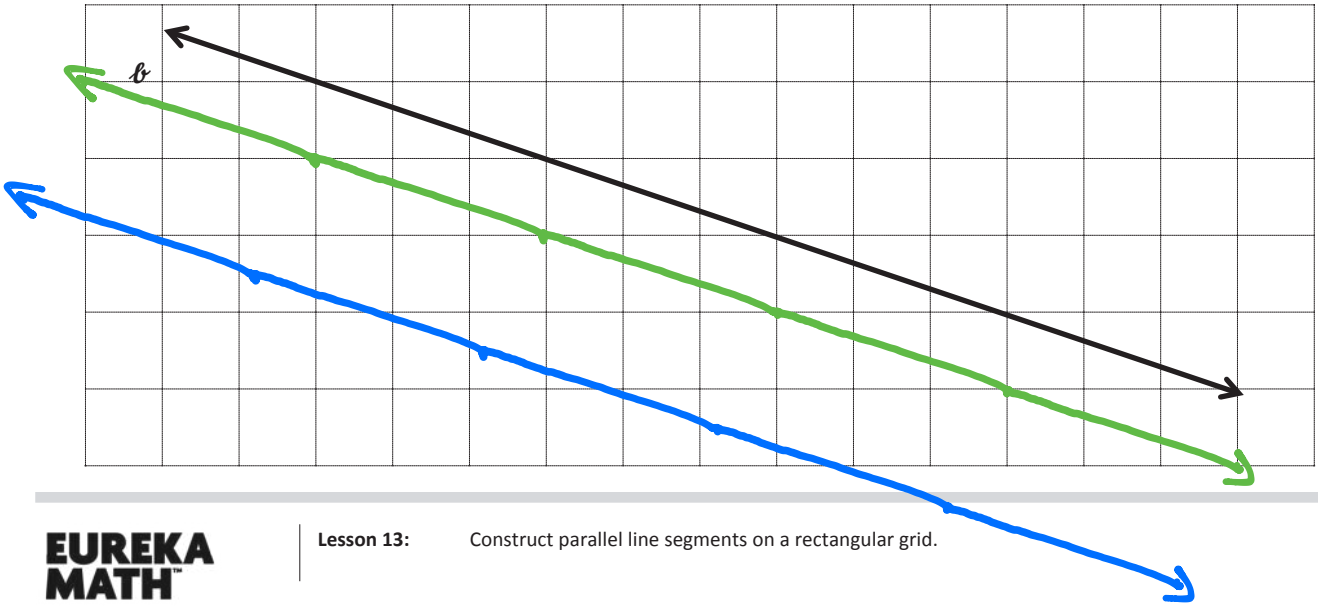

Draw 2 different lines parallel to line $\mathscr{b}$.

© 2014 Common Core, Inc. All rights reserved. commoncore.org