Name _____ Date _____

1. Carl draws a square that has side lengths of 7 centimeters.

   a.

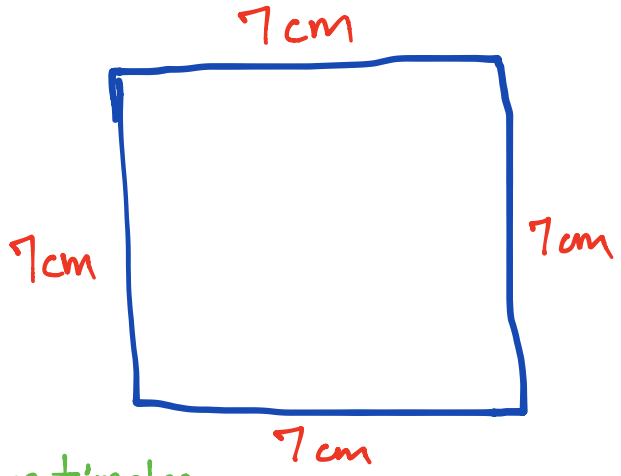

Estimate to draw Carl's square, and label the side lengths.

NOTE: The square has not been drawn to scale.

   b. What is the area of Carl's square?

7 cm × 7 cm = 49 sq. cm.

The area of the square is 49 square centimeters.

   c. What is the perimeter of Carl's square?

7 cm + 7 cm + 7 cm + 7 cm = 28 cm

The square's perimeter is 28 centimeters.

   d.

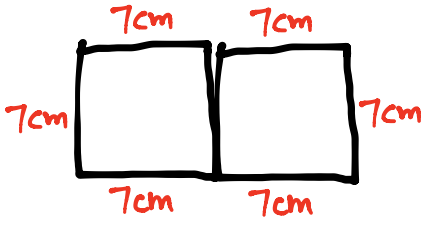

Carl draws two of these squares to make one long rectangle. What is the perimeter of this rectangle?

7 cm + 7 cm + 7 cm + 7 cm + 7 cm + 7 cm

6 × 7 cm = 42 cm

The perimeter of the rectangle is 42 cm.

© 2014 Common Core, Inc. All rights reserved. commoncore.org

2. Mr. Briggs puts food for the class party on a rectangular table. The table has a perimeter of 18 feet and a width of 3 feet.

   a.

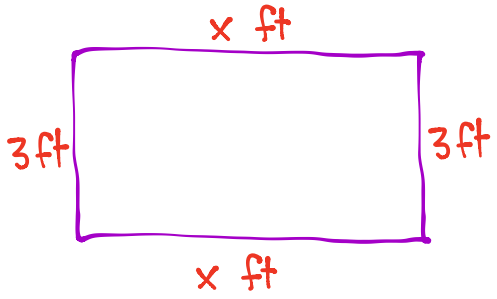

Estimate to draw the table, and label the side lengths.

   b.

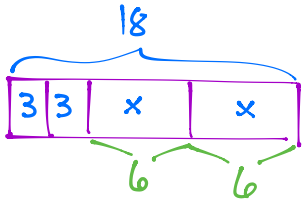

What is the length of the table?

$3\text{ ft} + 3\text{ ft} + x\text{ ft} + x\text{ ft} = 18\text{ ft}$

The length of the table is 6 feet.

   c.

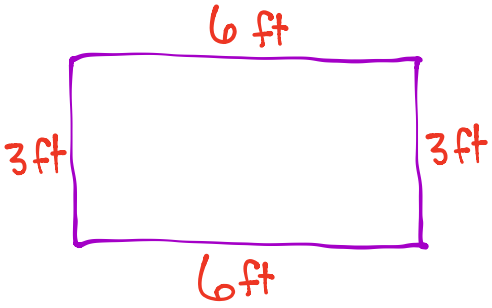

What is the area of the table?

$3\text{ ft} \times 6\text{ ft} = 18\text{ sq ft}$

The area of the table is 18 square feet.

   d.

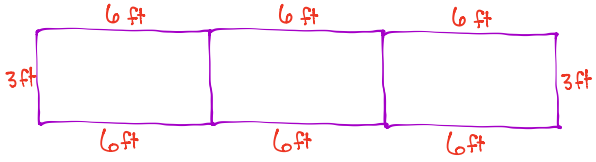

Mr. Briggs puts three of these tables together side by side to make 1 long table. What is the area of the long table?

$3 \times 18\text{ sq ft} = 54\text{ sq ft}$

The area of the long table is 54 square feet.

© 2014 Common Core, Inc. All rights reserved. commoncore.org