Name _____ Date _____

1.

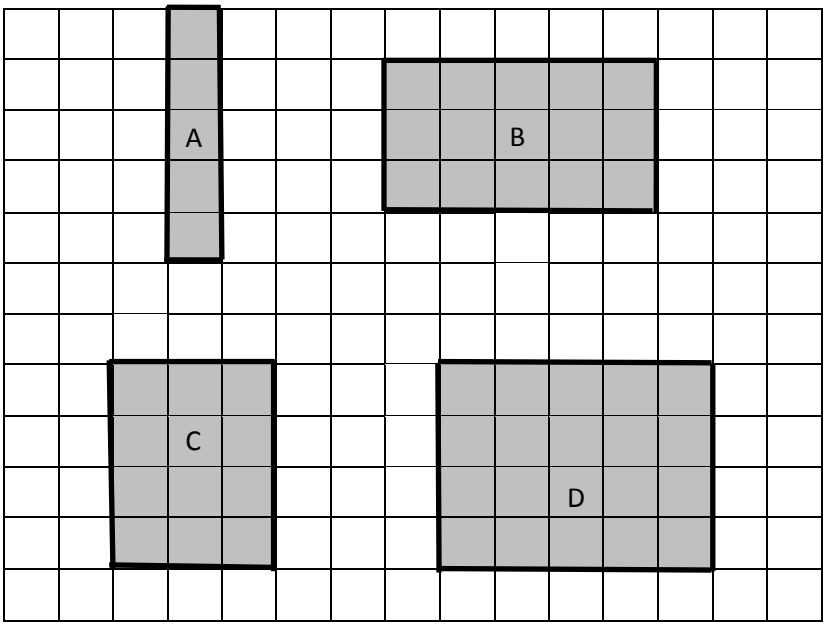

Each ☐ is 1 square unit. What is the area of each of the following rectangles?

A: 5 square units

B: 15 square units

C: 12 square units

D: 20 square units

2. Each ■ is 1 square unit. What is the area of each of the following rectangles?

a.

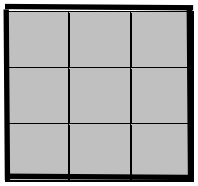

9 square units

b.

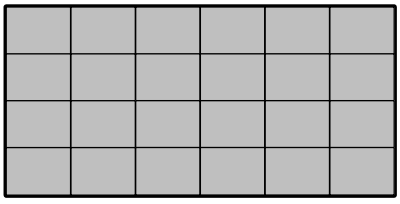

24 square units

c.

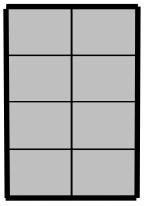

8 square units

d.

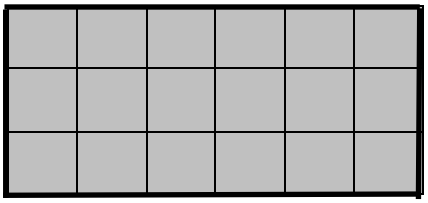

18 square units

© 2013 Common Core, Inc. Some rights reserved. commoncore.org
This work is licensed under a Creative Commons Attribution-NonCommercial-ShareAlike 3.0 Unported License.

3.

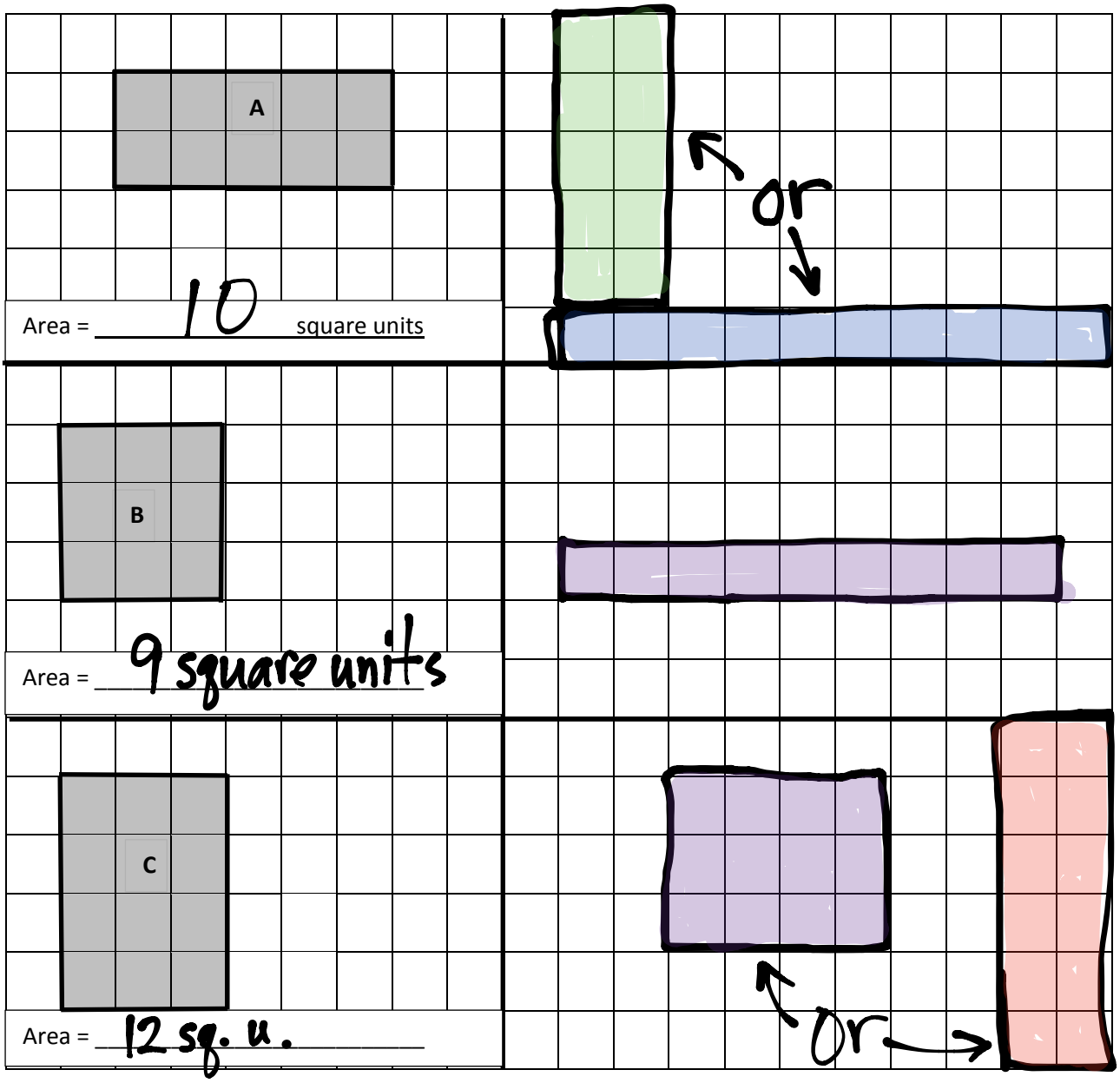

Each ☐ is 1 square unit. Write the area of each rectangle. Then draw another rectangle with the same area in the space provided.

Area = 10 square units

Area = 9 square units

Area = 12 sq. u.

© 2013 Common Core, Inc. Some rights reserved. commoncore.org
This work is licensed under a Creative Commons Attribution-NonCommercial-ShareAlike 3.0 Unported License.