Name _____ Date _____

1. Label the array. Then fill in the blanks below to make the statements true.

a.

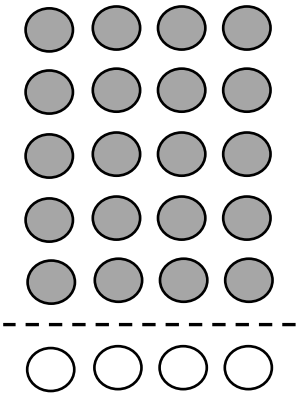

6 × 4 = 24

(5 × 4) = 20

(1 × 4) = 4

(6 × 4) = (5 × 4) + (1 × 4)

= 20 + 4

= 24

b.

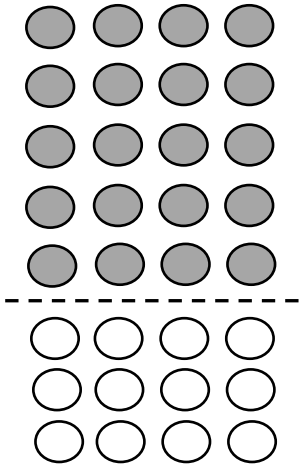

8 × 4 = 32

(5 × 4) = 20

(3 × 4) = 12

(8 × 4) = (5 × 4) + (3 × 4)

= 20 + 12

= 32

© 2013 Common Core, Inc. Some rights reserved. commoncore.org
This work is licensed under a Creative Commons Attribution-NonCommercial-ShareAlike 3.0 Unported License.

2.

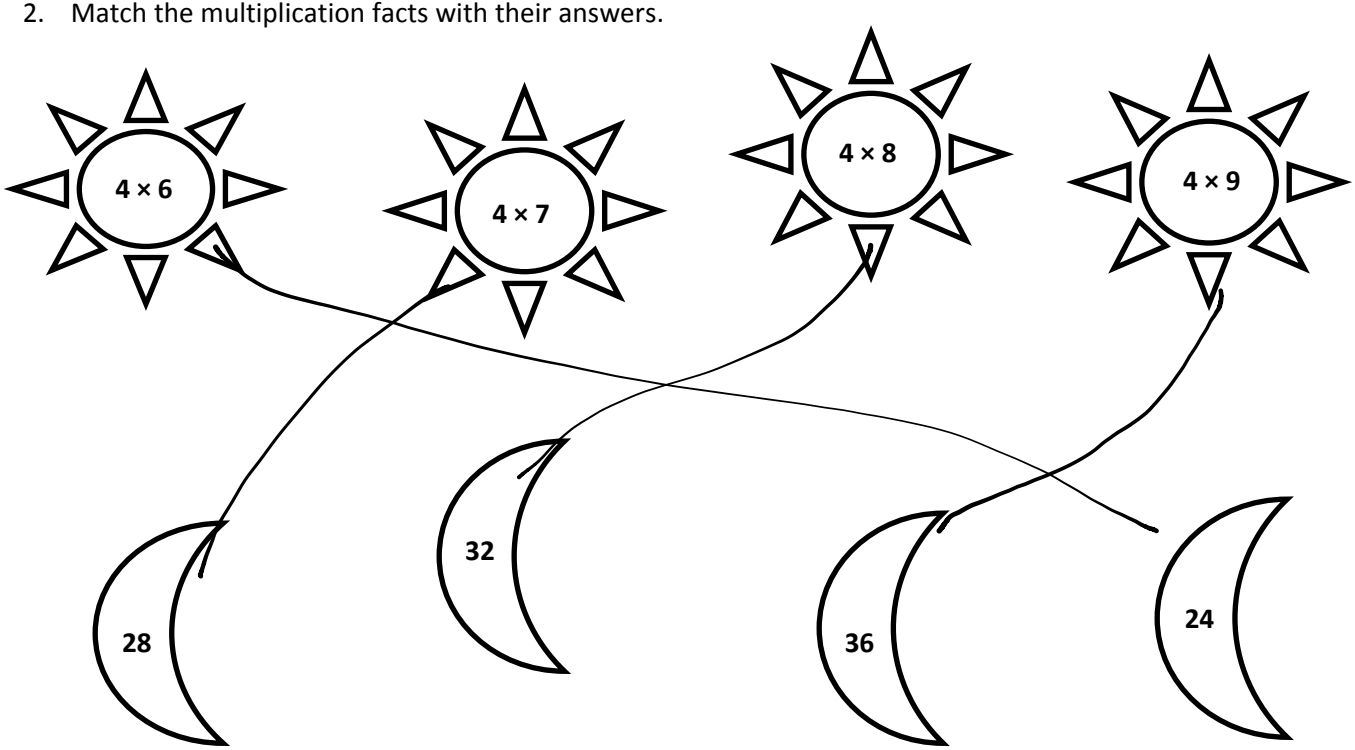

Match the multiplication facts with their answers.

3.

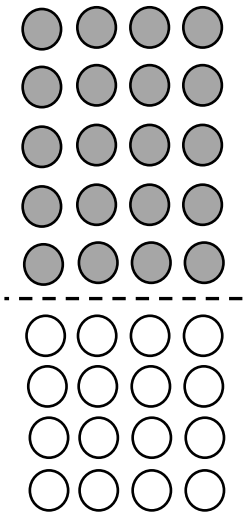

The array below shows one strategy for solving 4 x 9. Explain the strategy using your own words.

(5 × 4) = 20

(4 × 4) = 16

9 fours

5 fours → 20

4 fours → 16

20 + 16 = 36

© 2013 Common Core, Inc. Some rights reserved. commoncore.org
This work is licensed under a Creative Commons Attribution-NonCommercial-ShareAlike 3.0 Unported License.