Name _____ Date _____

1.

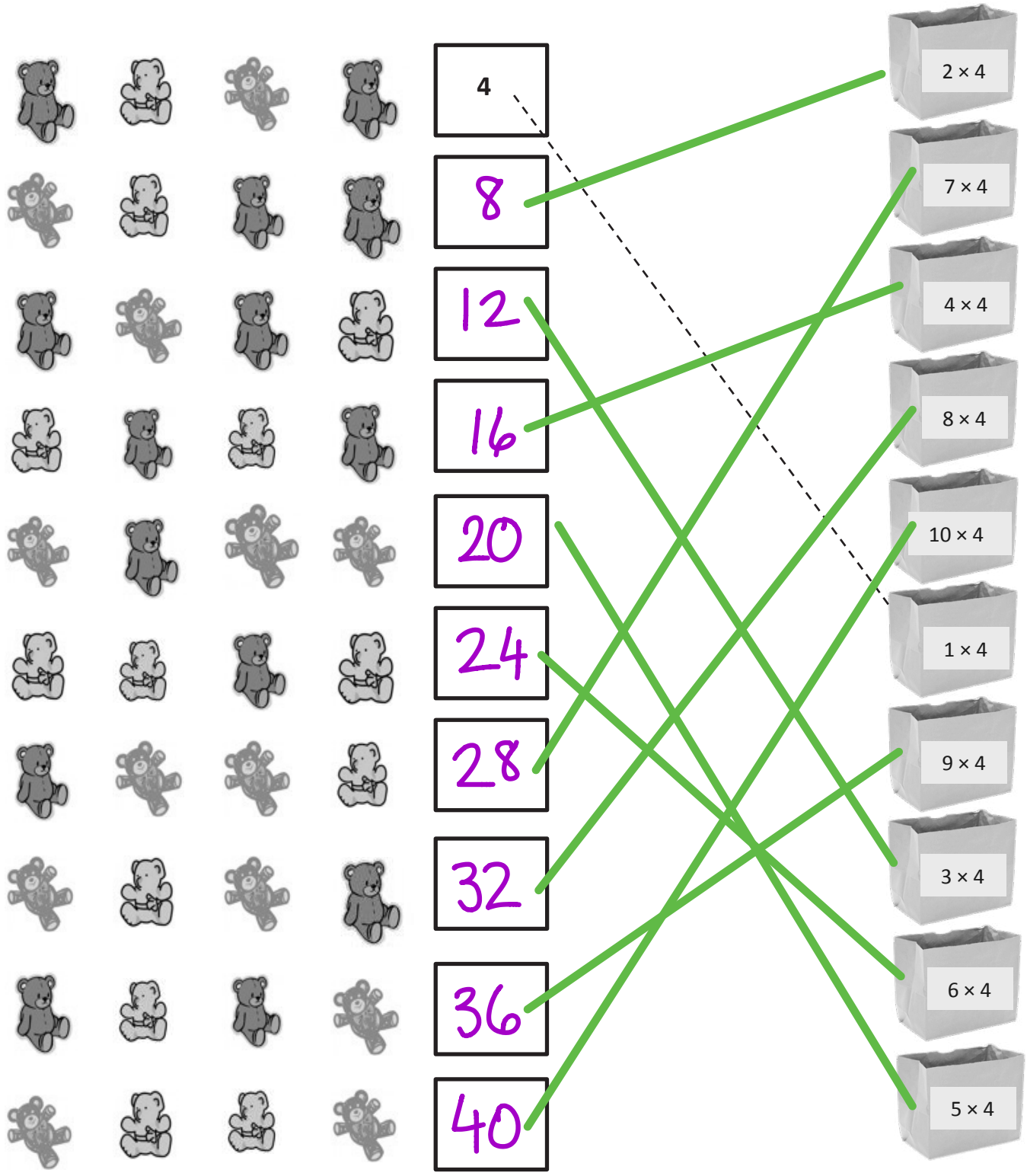

Skip-count by fours. Match each answer to the appropriate expression.

This work is derived from Eureka Math ™ and licensed by Great Minds. ©2015 Great Minds. eureka-math.org
G3-M3-TE-1.3.0-05.2015

2.

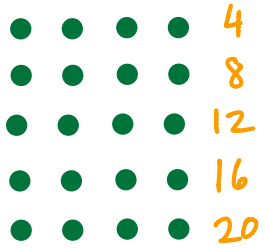

Lisa places 5 rows of 4 juice boxes in the refrigerator. Draw an array and skip-count to find the total number of juice boxes.

$5 \times 4 = 20$

There are 20 juice boxes in total.

3.

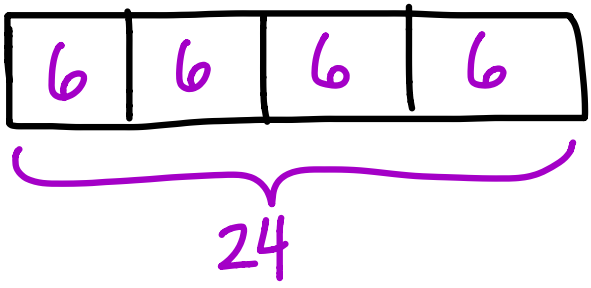

Six folders are placed on each table. How many folders are there on 4 tables? Draw and label a tape diagram to solve.

$4 \times 6 = 24$

There are 24 folders in all.

4.

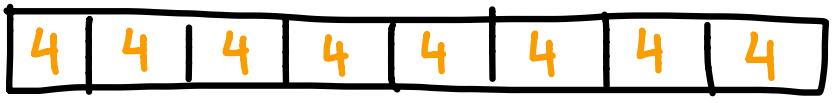

Find the total number of corners on 8 squares.

$8 \times 4 = 32$

There are 32 corners on 8 squares.

This work is derived from Eureka Math ™ and licensed by Great Minds. ©2015 Great Minds. eureka-math.org
G3-M3-TE-1.3.0-05.2015