Name _____ Date _____

1.

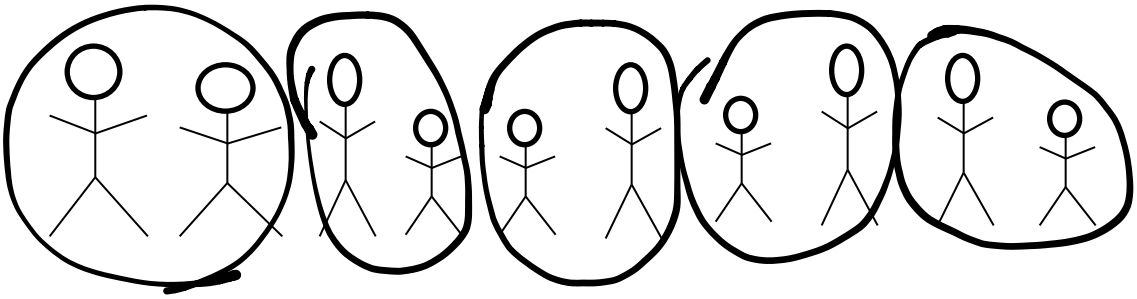

10 people wait in line for the roller coaster. 2 people sit in each car. Find the total number of cars needed.

10 ÷ 2 = 5

There are 5 cars needed.

2.

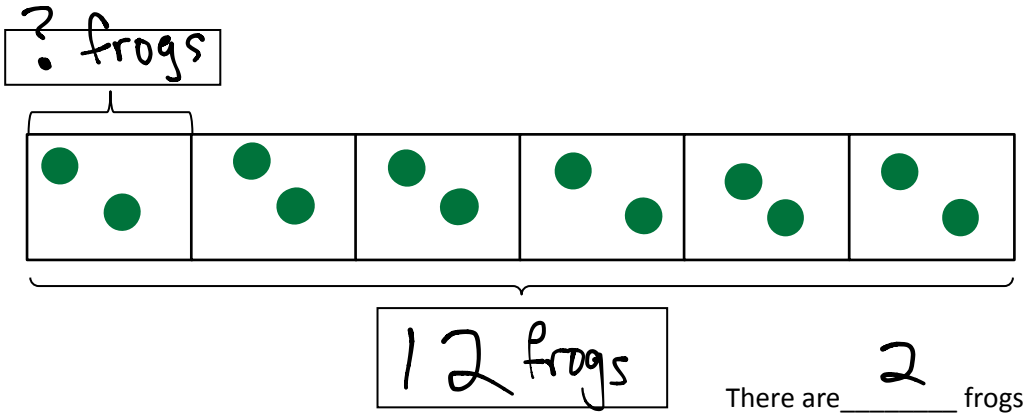

Mr. Ramirez divides 12 frogs equally into 6 groups for students to study. How many frogs are in each group? Label known and unknown information on the tape diagram to help you solve.

There are 2 frogs in each group.

3.

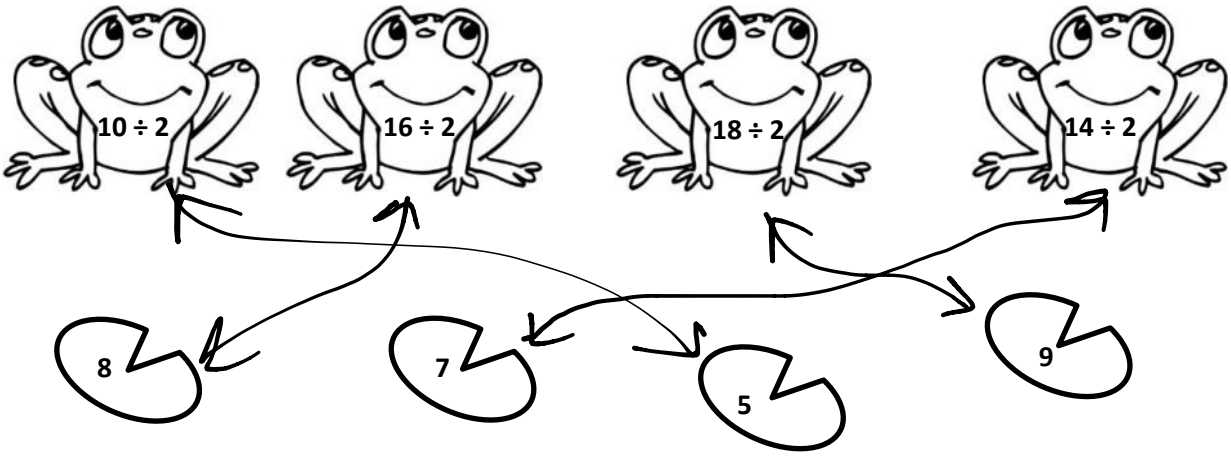

Match.

© 2013 Common Core, Inc. Some rights reserved. commoncore.org
This work is licensed under a Creative Commons Attribution-NonCommercial-ShareAlike 3.0 Unported License.

4.

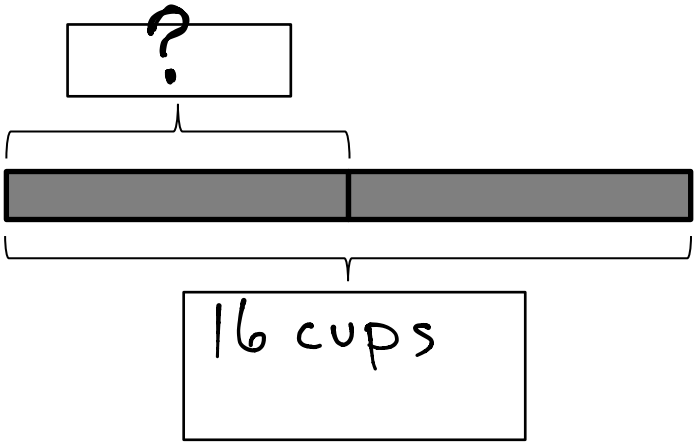

Betsy pours 16 cups of water to equally fill 2 bottles. How many cups of water are in each bottle? Label the tape diagram to represent the problem, including the unknown.

$16 \div 2 = 8$

There are 8 cups of water in each bottle.

5.

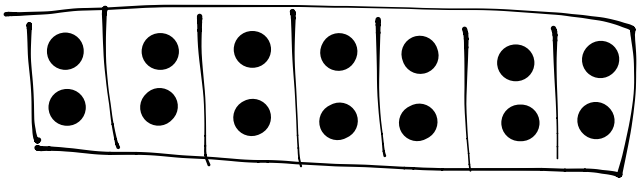

An earthworm tunnels 2 cm into the ground each day. The earthworm tunnels at about the same pace every day. How many days will it take the earthworm to tunnel 14 cm?

7 days

$14 \div 2 = 7$

6.

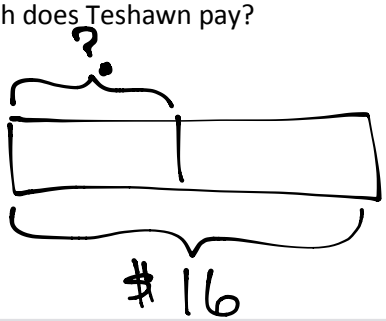

Sebastian and Teshawn go to the movies. The tickets cost $16 in total. The boys share the cost equally. How much does Teshawn pay?

$16 \div 2 = 8$

$8

© 2013 Common Core, Inc. Some rights reserved. commoncore.org
This work is licensed under a Creative Commons Attribution-NonCommercial-ShareAlike 3.0 Unported License.