Name _____ Date _____

1.

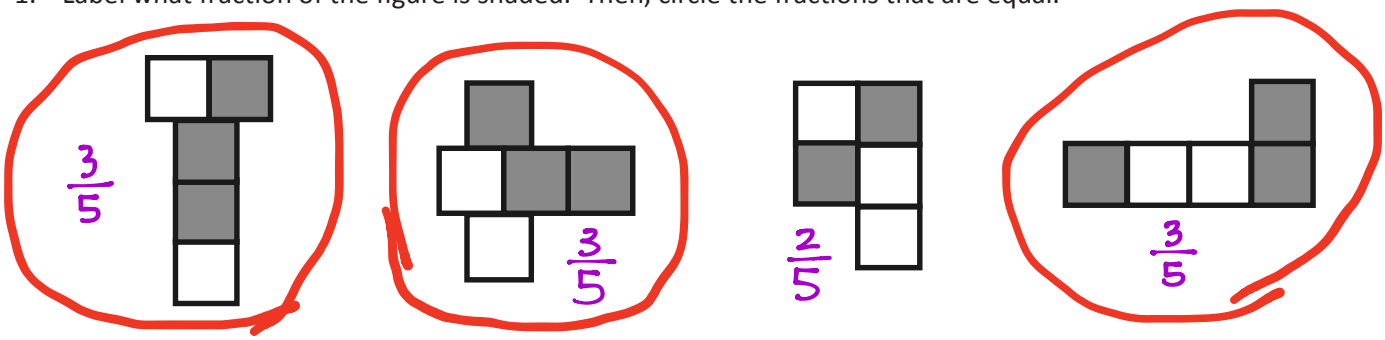

Label what fraction of the figure is shaded. Then, circle the fractions that are equal.

2. Label the shaded fraction. Draw 2 different representations of the same fractional amount.

a.

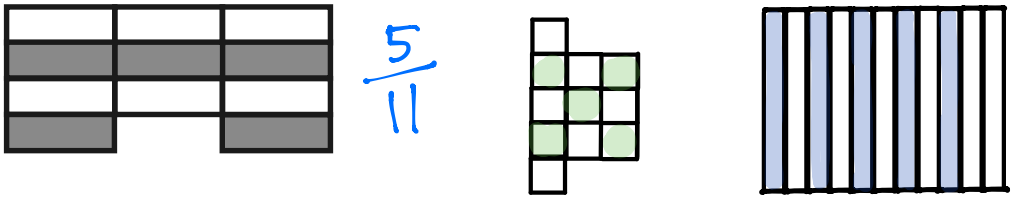

b.

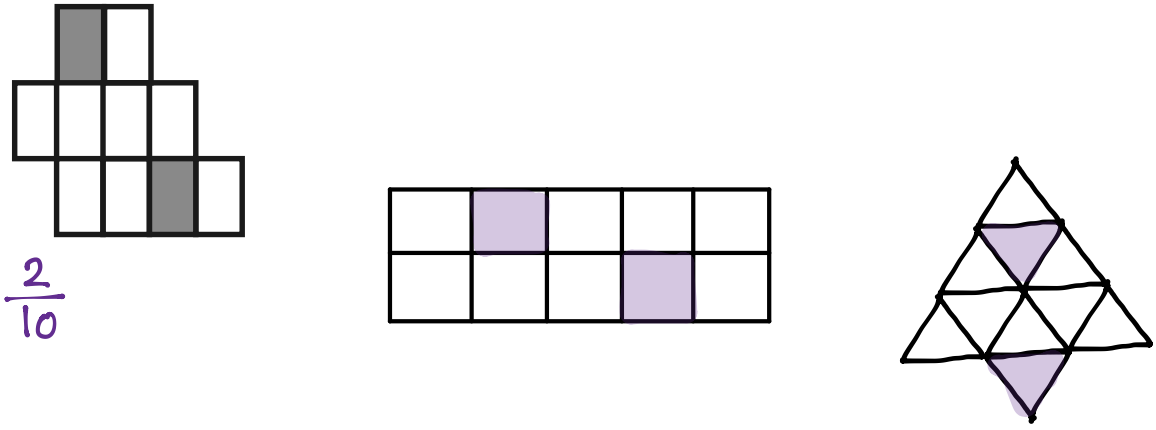

©2015 Great Minds. eureka-math.org
G3-M5-TE-1.3.0-06.2015