Name _____ Date _____

Label the side lengths of each rectangle. Then, match the rectangle to its total area.

a.

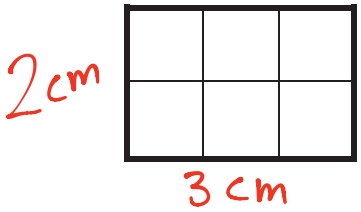

b.

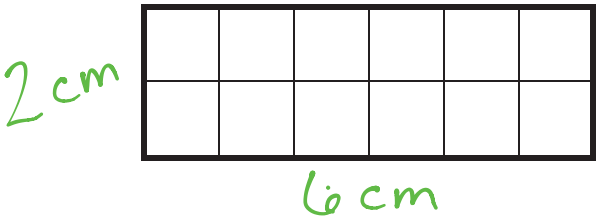

c.

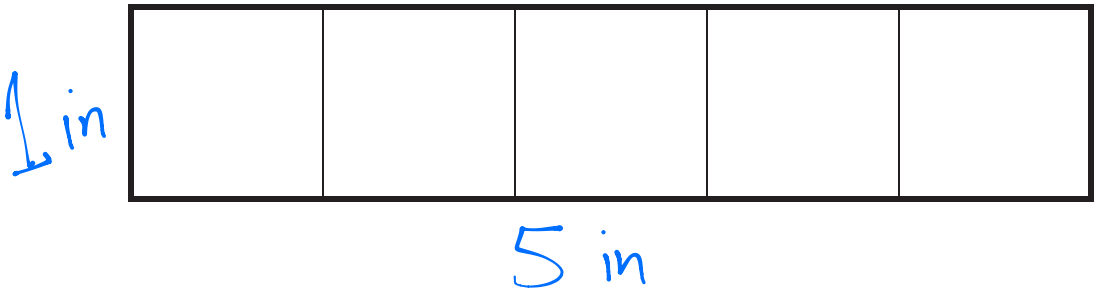

12 square centimeters

5 square inches

6 square centimeters

This work is derived from Eureka Math ™ and licensed by Great Minds. ©2015 Great Minds. eureka-math.org
G3-M4-TE-1.3.0-05.2015