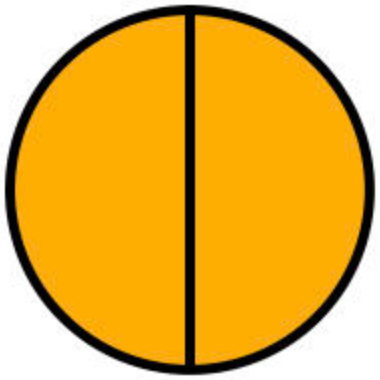

How much of the fraction is shaded?

1

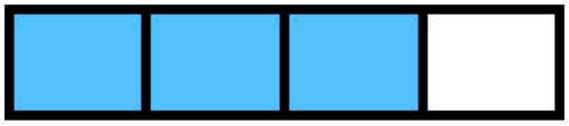

How much of the fraction is shaded?

2

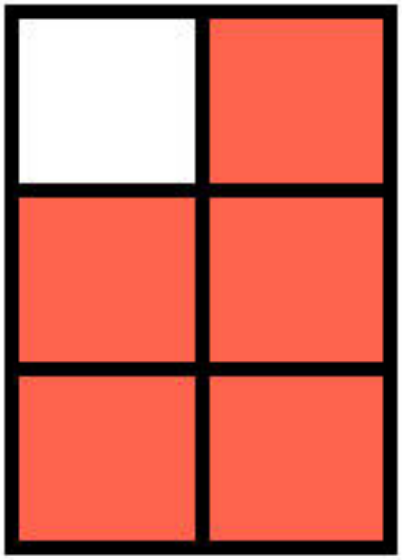

How much of the fraction is shaded?

4

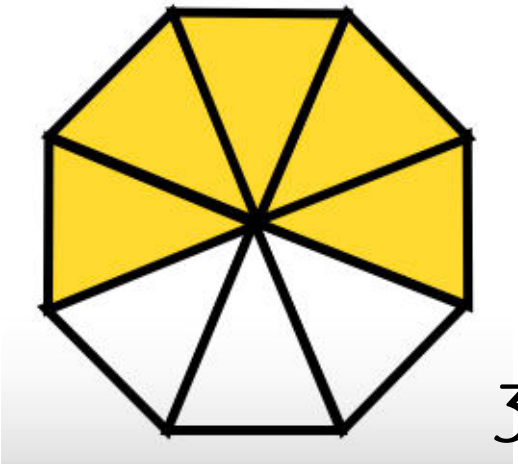

How much of the fraction is shaded?

3

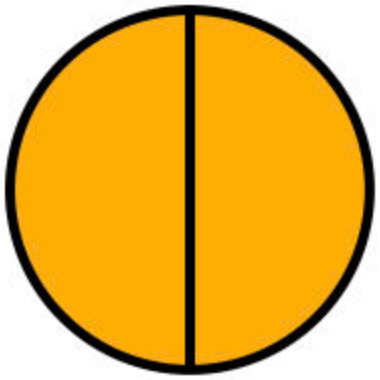

How much of the fraction is not shaded?

5

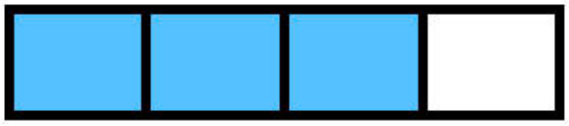

How much of the fraction is not shaded?

6

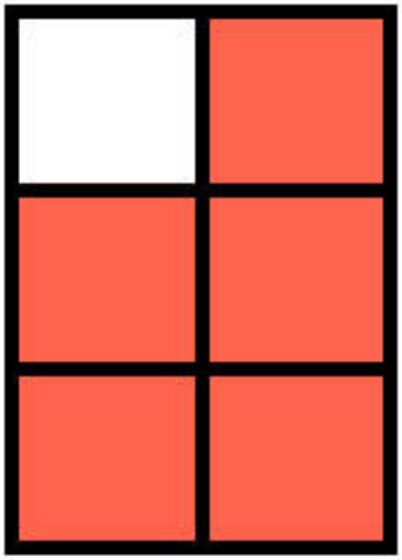

How much of the fraction is not shaded?

7

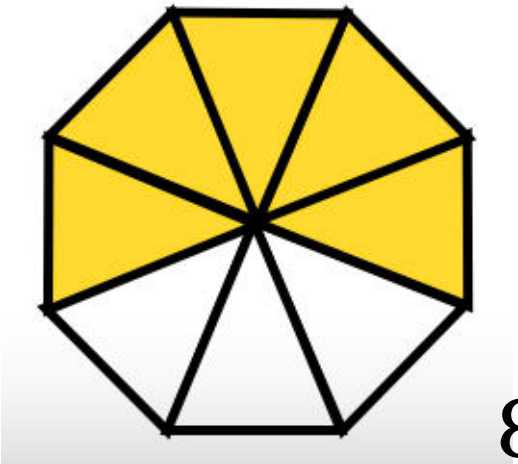

How much of the fraction is not shaded?

8

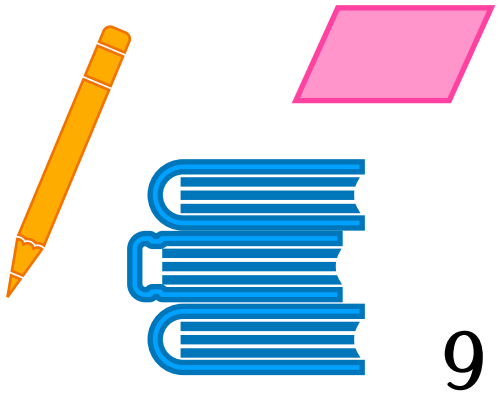

Logan's backpack has 3 pencils, 4 erasers, and 2 books. What fraction of his backpack is pencils?

9

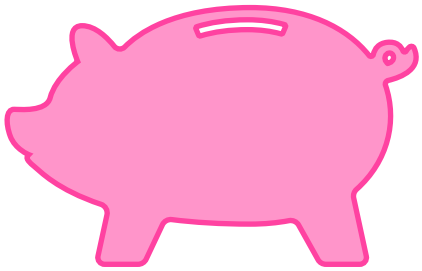

Vera is saving her coins. She has 10 pennies, 8 nickels, and 3 dimes. What fraction of her coins are nickels?

10

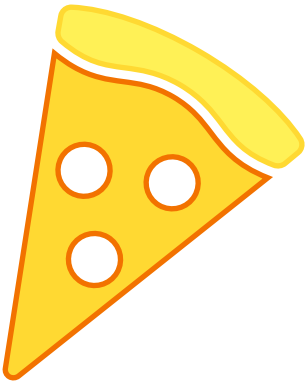

Charlie and Theo ordered a pizza. It was cut into 8 slices. Theo ate 3 slices. What fraction of the pizza Charlie eat?

11

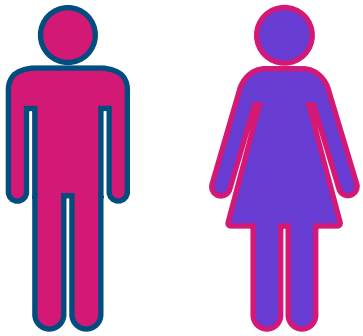

There are 13 girls and 11 boys in our math crew. What fraction of our crew is boys? Girls?

12

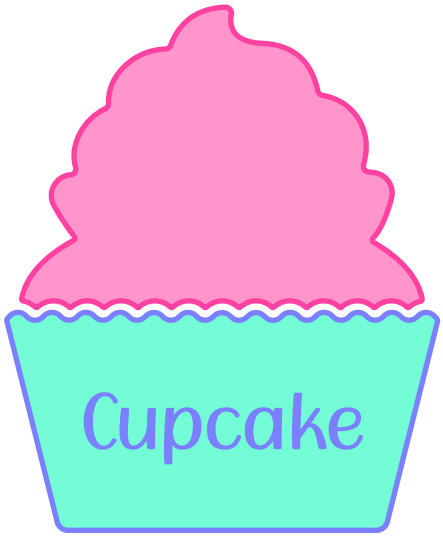

Write the fraction representing the <u>vowels</u> in the word:

13

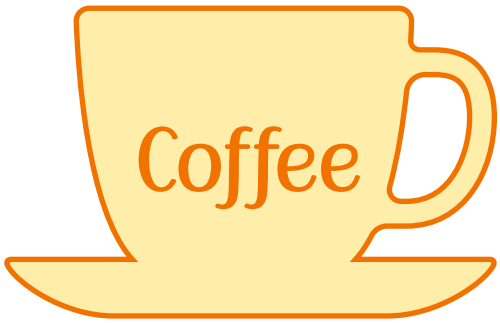

Write the fraction representing the <u>consonants</u> in the word:

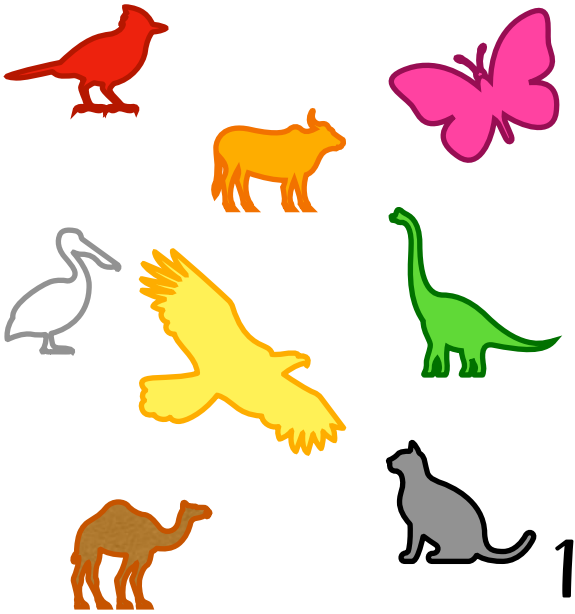

14

What fraction of these animals fly?

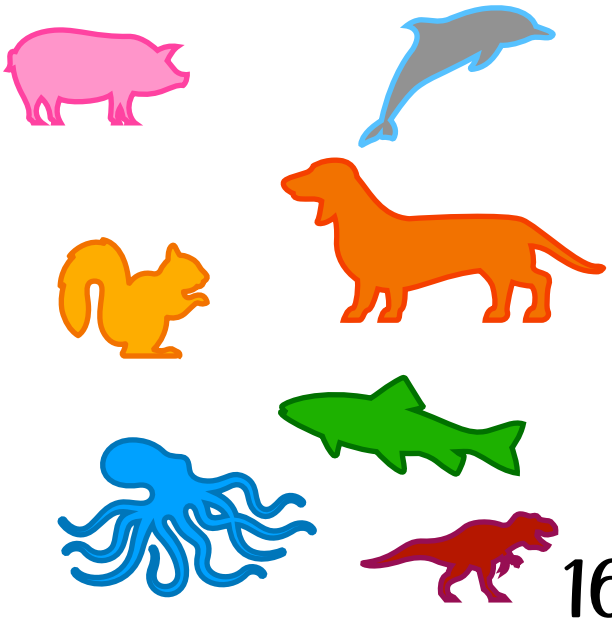

15

What fraction of these animals swim?

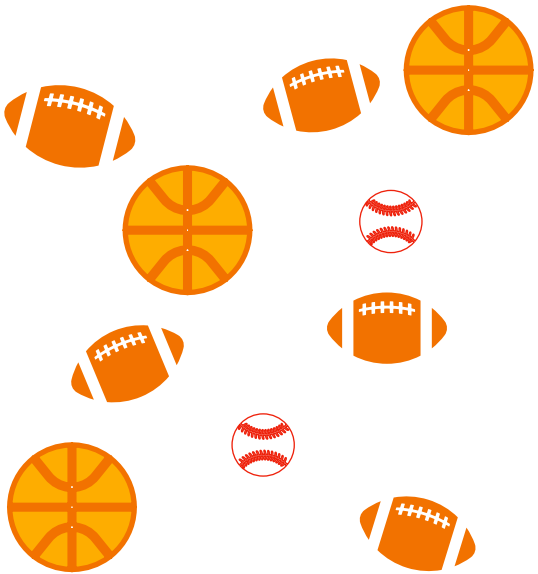

16

What fraction of the balls are footballs?

17

What fraction of the numbers are even?

1 2 3 6 7 9 4 8 5 3 6 4

18

What fraction of the numbers are not even?

1 2 3 6 7 9 4 8 5 3 6 4

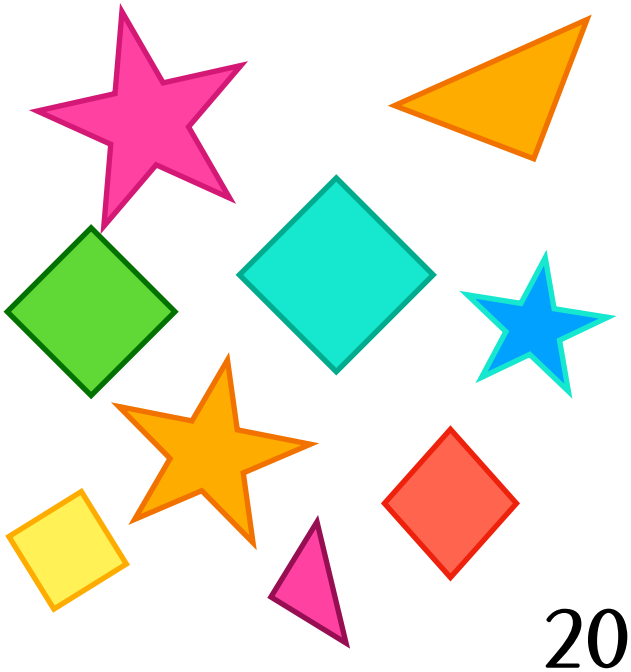

19

What fraction of the shapes are stars?

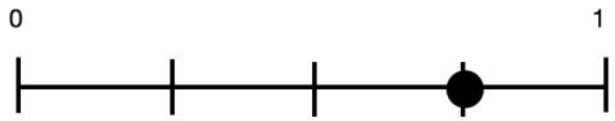

20

What fraction is shown on the number line?

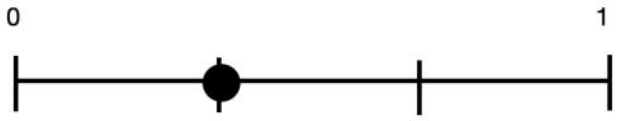

21

What is 1/3 more than what's shown on the number line?

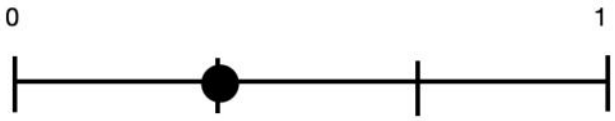

22

How much more do you need to reach 1?

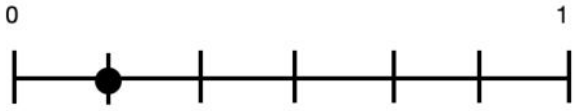

23

What fraction is shown on the number line?

24

Fraction Task Card Recording Sheet

1	2	3	4
5	6	7	8
9	10	11	12
13	14	15	16
17	18	19	20
21	22	23	24