Name _____

Constant Difference Practice

Constant Difference: True or False

1.

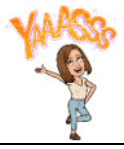

66 – 24 = 63 - 20 **True or False**

2.

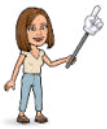

41 – 29 = 43 -31 **True or False?**

3.

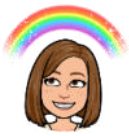

53 – 27 = 56 – 29 **True or False?**

4.

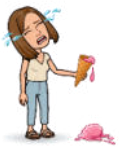

39 – 18 = 37 - 16 **True or False?**

Constant Difference: Fill in the blank

1.

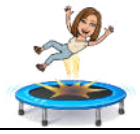

73 – 67 = 72 – ____

2.

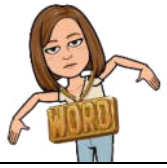

35 – ___ = 38 – 29

3.

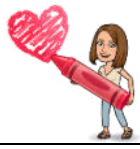

___ – 49 = 75 – 45

4.

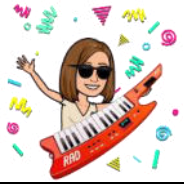

83 – 56 = _____ – 58