Name : _____

Area of Rectangular Paths

L1S1

Find the area of each shape.

1)

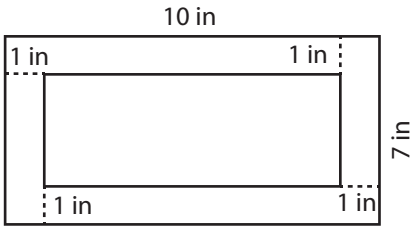

Area = _____

2)

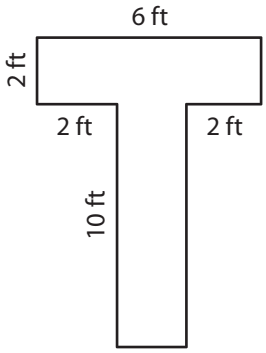

Area = _____

3)

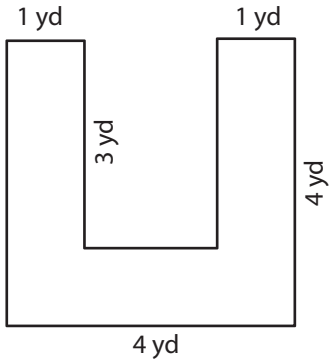

Area = _____

4)

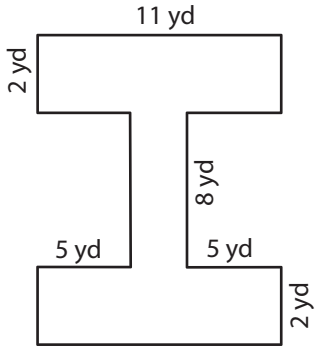

Area = _____

5)

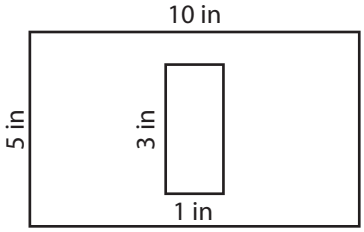

Area = _____

6)

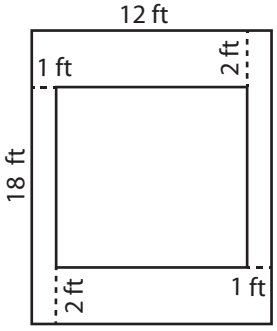

Area = _____

7)

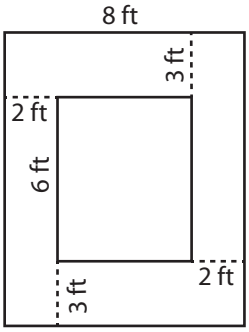

Area = _____

8)

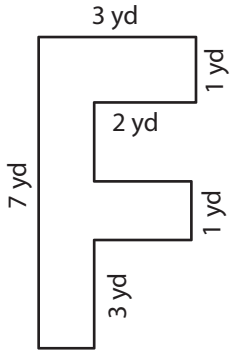

Area = _____

9)

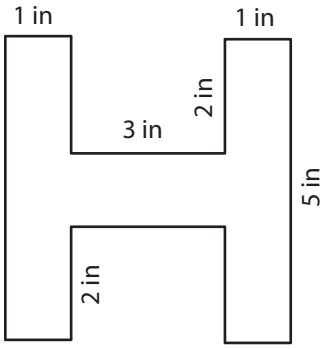

Area = _____

Name : _____

Answer key

Area of Rectangular Paths

L1S1

Find the area of each shape.

1)

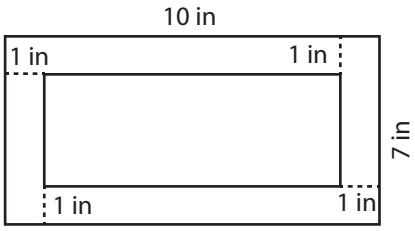

Area = **30 in²**

2)

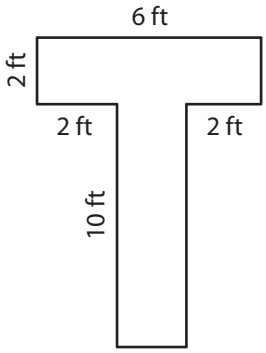

Area = **32 ft²**

3)

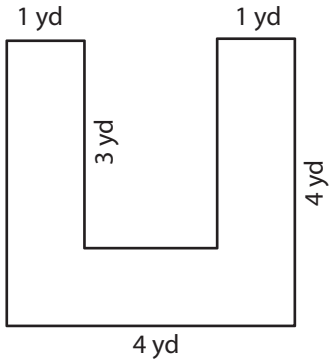

Area = **10 yd²**

4)

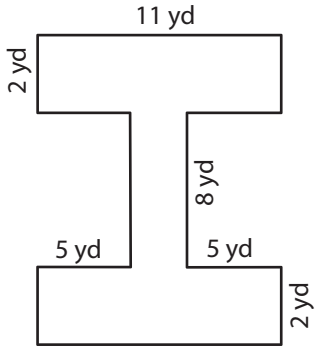

Area = **52 yd²**

5)

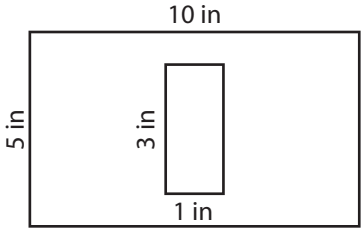

Area = **47 in²**

6)

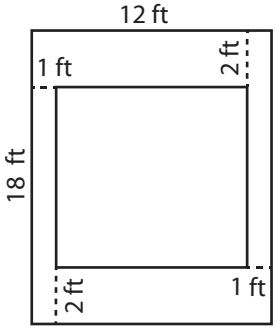

Area = **76 ft²**

7)

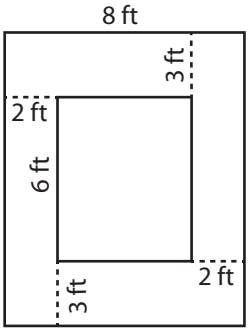

Area = **72 ft²**

8)

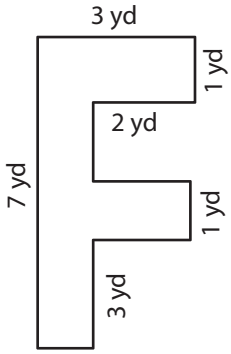

Area = **11 yd²**

9)

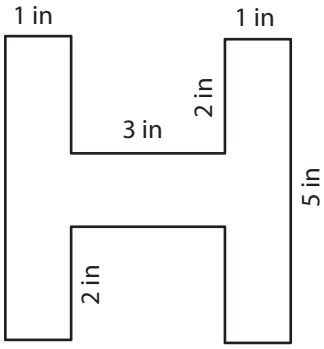

Area = **13 in²**