Name of Website
Centre Signs - Neon
Peter's Tasks
Peter's Card Tricks
Peter's Good Problems
Making Math Moments that Matter
Fostering Math Practices
Illustrative Mathematics
Inside Mathematics
Desmos - Chelsea's Collection
G. Fletchy
Dan Meyer
Robert Kaplinsky
YouCubed
Week of Inspirational Math - YouCube
Non-Curriculum Shared Spreadsheet
Curriculum Shared Spreadsheet
Alicia Burdess
NCTM
Galileo
Math Aware
TES Connect
Nrich Maths
PBS Learning Media
Math Pickle
90thkilmacudscouts
University of Waterloo
Richard Wiseman
Kristen Acosta
Silicon Valley Mathematics
Corwin
TedEd Riddles on YouTube
Virginia Rich Tasks
Costello Math
Steve Wyborney
Beverley Everett
Math Equals Love
Sara VanDerWerf

Link to Website

https://docs.google.com/presentation/d/15QZD6ITbbeI8nLygetfbiGZRRyfjK0ky4XVLCKsv9is/edit?usp=sharing
https://www.peterliljedahl.com/teachers/numeracy-tasks
https://www.peterliljedahl.com/teachers/card-tricks
https://www.peterliljedahl.com/teachers/good-problem
https://learn.makemathmoments.com/tasks/
http://www.fosteringmathpractices.com/
http://tasks.illustrativemathematics.org/practice-standards/
https://www.insidemathematics.org/
https://docs.google.com/presentation/d/1XsX5KAIPg15PvMWBqjJy_qDDs5a_ipXthLfr4iKiLpw/edit#slide=id.g6db
https://gfletchy.com/
https://blog.mrmeyer.com/
https://robertkaplinsky.com/
https://www.youcubed.org/
https://www.youcubed.org/week-inspirational-math/
https://docs.google.com/spreadsheets/d/11U5TqWgHXZOSGTCto0DCpxHOabxS5PxQnTcNBLtl20w/edit?fbclid
https://docs.google.com/spreadsheets/d/1NSR8PlF2UaVT4tLTpCw-AYOfGkFz044lTkhHXb1-sH4/edit?ts=60ed0
https://www.magicalmathjourney.com/
http://www.nctm.org/Classroom-Resources/Browse-All/?cp=1&tx=2682
http://galileo.org/
http://www.mathaware.org/
https://account.tes.co.uk/account
http://nrich.maths.org/frontpage
http://www.pbslearningmedia.org/search/?q=&selected_facets=grades_exact%3A7&selected_facets=grades_ex
http://www.mathpickle.com/K-12/Grade_3.html
http://www.90thkilmacudscouts.com/maths/
http://www.cemc.uwaterloo.ca/resources/potw.php
https://richardwiseman.wordpress.com/
https://kristenacosta.com/3-acts/
https://svmimac.org/
https://us.corwin.com/en-us/nam/math/rich_tasks
https://www.youtube.com/channel/UCsooa4yRKGN_zEE8iknghZA
https://www.doe.virginia.gov/testing/sol/standards_docs/mathematics/2016/rich/index.shtml
https://costellomath.com/?fbclid=IwAR0cGmDlYsxNWLFe4FUH0QTKTHBEwmV7pcMNnQ6S_ST--xcVT2ebrSC
https://stevewyborney.com/2019/02/20-days-of-number-sense-rich-math-talk/?fbclid=IwAR19YZ2LEb_2WiahcW
https://berkeleyeverett.com/activities/number-sense-routines/?fbclid=IwAR19YZ2LEb_2WiahcWozXw0tS3TH2O
http://mathequalslove.net/first-week-of-school-activities/?fbclid=IwAR2aUV1gnDBx3B1DeeqW3181ahQpPxLNG
https://www.saravanderwerf.com/100-numbers-to-get-students-talking/?fbclid=IwAR0aplGJ71BS64U5QBBjQ6kE

print page 9+10 3 times

)731f8d3_0_0

Amazing Resource!	working on
	Done
=IwAR3FqZ-ezxRdD	Done
)f1a#gid=0	Done
	Done

act%3A8&selected_facets=supplemental_curriculum_hierarchy_nodes%3A1184&selected_facets

Gr. 3 Done

)R3Ic
ozXw0tS3TH2O6U23I4FoBrlP304lKfYFx5CaTPfPs
6U23I4FoBrlP304lKfYFx5CaTPfPs
CTBlz_fF0ondNrqgTivtmZ-INc
31Dho9lqVg5cZK_OiW_D9FRG_9foasUbQN50

Task Name	Description of Task	Picture of Task
Lunch Menu	You have been given $5.00 to spend on your	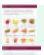
Bull’s eye target	How many different ways can you hit the	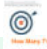
How many 7s?	A "Set"-esque patttern noticing activity that	
Checkerboard	checkerboard? If this is too difficult, begin	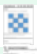
Colored Shapes	are which color.	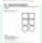
Milk Crate	milk.	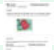
25 Coins	lands on one, and tries to hop onto every	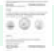
Hot Chocolate	can you make if you have 5 ingredients but	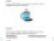
Handshakes	shakes hands with everyone else at the	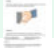
Circle of Students	circle. They are evenly spaced and	
Christmas Gifts	time for each family member to give a gift to	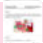
Wardrobe	pairs of jeans, and two pairs of sandals.	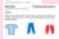
Sail Away	women want to sail to an island. The boat	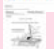
Wold, Sheep, and Cabba	cabbage to the opposite shore by rowing	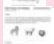
Divide and Conquer	number (between 1 and 100) in seven or	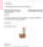
The Professor's Toad	university. He is paying $3 for each toad and	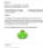
Climbing Steps	steps, 6 steps, 15 steps, n steps?	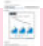
Cycling Shop	unicycles, bicycles, and tricycles for	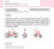

Link to task	Attachments/Videos
https://nzmaths.co.nz/sites/default/files/money-marvels-2.pdf	
https://nzmaths.co.nz/sites/default/files/money-marvels-1.pdf	
https://www.peterlijegani.com/teachers/good-problem	
From Alisha Burgess's 2nd grade curriculum. Begins with many	
From Alisha Burgess's 2nd grade curriculum. Begins with many	
http://www.aliciaburgess.com/uploads/2/4/7/6/24763920/problem_solving_te	
http://www.aliciaburgess.com/uploads/2/4/7/6/24763920/problem_solving_te	
http://www.aliciaburgess.com/uploads/2/4/7/6/24763920/problem_solving_te	
http://www.aliciaburgess.com/uploads/2/4/7/6/24763920/problem_solving_te	
http://www.aliciaburgess.com/uploads/2/4/7/6/24763920/problem_solving_te	
http://www.aliciaburgess.com/uploads/2/4/7/6/24763920/problem_solving_te	
http://www.aliciaburgess.com/uploads/2/4/7/6/24763920/problem_solving_te	
http://www.aliciaburgess.com/uploads/2/4/7/6/24763920/problem_solving_te	
http://www.aliciaburgess.com/uploads/2/4/7/6/24763920/problem_solving_te	
http://www.aliciaburgess.com/uploads/2/4/7/6/24763920/problem_solving_te	
http://www.aliciaburgess.com/uploads/2/4/7/6/24763920/problem_solving_te	
http://www.aliciaburgess.com/uploads/2/4/7/6/24763920/problem_solving_te	
http://www.aliciaburgess.com/uploads/2/4/7/6/24763920/problem_solving_te	

Task Name	Description of Task	Picture of Task
Magic Pencil	Skip Counting Game	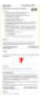
How Many Sevens?	If you write out the numbers from 1 to 1000, how many times will you write the number 7?	
Susie the Snake	Susie the Snake has 20 eggs. She counted her eggs in fours. She had 3 left over. She	
Building 3-Digit Numbers	How many three Digit numbers can you building using the 3 of the base 10 blocks	
Neighbors	Use each of the numbers 1 to 6 once. Write one in each circle	
Queen Esmeralda's Coins	Queen Esmeralda had 20 gold coins. She put them in four piles. The first pile had four more	
Next Door Numbers	Take ten cards numbered 0 to 9. Arrange the cards like this. Do it so that no two	
Consecutive Odd Numbers	What happens when we add consecutive odd numbers? Can you show this with	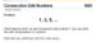
Checkerboards	This activity allows students to explore number patterns they make on a grid. By	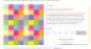
Consecutive Numbers	See the pdf for ideas to use with this 100 chart	
Finger Trails	This activity encourages students to connect multiple representations of the numbers 1-5	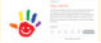
Number Visuals	This activity invites students to investigate a really interesting representation of numbers	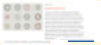
Penny Collection	When the pennies are put in groups of 2 there is one penny left over. When they are put in	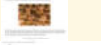
Rod Trains	Find out how many different rod trains can be made from any length of rod	
100 Numbers	Work in groups to find the numbers from 1-100 in order. Each student takes a turn. Do	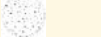

Link to task	Attachments
http://www.aliciaburdess.com/uploads/2/4/7/6/24763920/problem_sol	
http://www.aliciaburdess.com/uploads/2/4/7/6/24763920/problem_sol	
http://www.aliciaburdess.com/uploads/2/4/7/6/24763920/problem_sol	
http://www.aliciaburdess.com/uploads/2/4/7/6/24763920/problem_sol	
http://www.aliciaburdess.com/uploads/2/4/7/6/24763920/problem_sol	
http://www.aliciaburdess.com/uploads/2/4/7/6/24763920/problem_sol	
http://www.aliciaburdess.com/uploads/2/4/7/6/24763920/problem_sol	
https://www.youcubed.org/wim/checkerboards-more-3-5/	https://www.youcubed.org/wim/checkerboards-more-3-
https://www.youcubed.org/wim/consecutive-numbers-3-5/	https://www.youcubed.org/wim/consecutive-numbers-3-
https://www.youcubed.org/wim/finger-trails-3-5/#:~:text=Playlist%3F-	
https://www.youcubed.org/wim/number-visuals-3-	https://www.youcubed.org/wim/number-visuals-3-
https://www.youcubed.org/wim/penny-collection-3-	
https://www.youcubed.org/wim/rod-trains-3-5/#:~:text=Playlist%3F-	
https://www.saravanderwerf.com/100-numbers-to-get-students-	100 task

Task Name	Description of Task	Picture of Task
Thirteens	How many pairs of these numbers add to a multiple of 13?	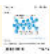
Pigs and Chickens	Farmer Fiona has pigs and chickens. Last Tuesday, she counted 34 eyes and 46 feet. How	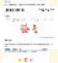
Mash-Up Math intro	Addition and Subtraction puzzle	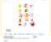
Mash-Up Math 1	Addition and Subtraction puzzle, needs skip counting or mult and div to solve	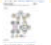
Open Middle: Close to 100	place a digit in each box to make the sum as	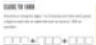
Consecutive Numbers	Choose any four consecutive numbers and place them in a row with space between them	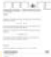
Seed Numbers	Find the missing numbers! The rules are: The first 2 numbers add to the third number. The	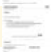
Secret Numbers	A secret number is assigned to each vertex of a triangle. On each side of the triangle is written	
Chico's Card Trick	Chico's cards are all different. There is a number from 1 to 8 on each card. Chico has	
30 Scratch	Choose any 4 digits from 1-9. Using those numbers, in any combinations, using any	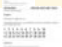
The Last Number	Consider the string 1, 2, 3, 4, 5, 6, 7, 8, 9, 10. Cross out any two numbers in this list	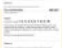
Pattern Block Estimation	Dump a pile of assorted pattern blocks onto the workspace. Assign each pattern block a value	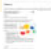
Palindromes	A palindrome is a number, word, phrase, or sequence that reads the same backward as	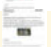
Math Exploration	What whole numbers can you make by adding 3s and 5s? Prove your conjecture!	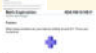
Two Darts	You have two darts that you can throw over and over again. The dart board has 2 rings. One is	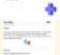
How Many As?	There are less than 30 students in Mrs. Atkins math class. ½ of the students in the class	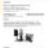
A Mountainous Decision	The bus driver says that it will take about ¾ of a tank of gas to make it the 300 Kilometres to the	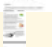
Picnic Tables	There are 36 students attending the end of the year party. Large tables can hold groups of 6	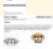
Sum Sum Sum	Place the numbers 1, 2, 3, 4, 5 in the squares so that the sum of the 3 numbers in a vertical or	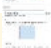
Dice Thrice	Rolling three regular dice, what is the smallest sum that could be rolled? What is the largest	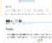
Game of Totals	This activity is a fun way to develop an understanding of quantity and ways to make a	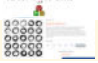

Link to task	Attachments
http://www.alliciaburdess.com/uploads/2/4/7/6/24763920/problem_solving_te	
http://www.alliciaburdess.com/uploads/2/4/7/6/24763920/problem_solving_te	
http://www.alliciaburdess.com/uploads/2/4/7/6/24763920/problem_solving_te	
http://www.alliciaburdess.com/uploads/2/4/7/6/24763920/problem_solving_te	
1000/	
http://www.alliciaburdess.com/uploads/2/4/7/6/24763920/problem_solving_te	
http://www.alliciaburdess.com/uploads/2/4/7/6/24763920/problem_solving_te	
http://www.alliciaburdess.com/uploads/2/4/7/6/24763920/problem_solving_te	
http://www.alliciaburdess.com/uploads/2/4/7/6/24763920/problem_solving_te	
http://www.alliciaburdess.com/uploads/2/4/7/6/24763920/problem_solving_te	
http://www.alliciaburdess.com/uploads/2/4/7/6/24763920/problem_solving_te	
http://www.alliciaburdess.com/uploads/2/4/7/6/24763920/problem_solving_te	
http://www.alliciaburdess.com/uploads/2/4/7/6/24763920/problem_solving_te	
http://www.alliciaburdess.com/uploads/2/4/7/6/24763920/problem_solving_te	
http://www.alliciaburdess.com/uploads/2/4/7/6/24763920/problem_solving_te	
http://www.alliciaburdess.com/uploads/2/4/7/6/24763920/problem_solving_te	
http://www.alliciaburdess.com/uploads/2/4/7/6/24763920/problem_solving_te	
http://www.alliciaburdess.com/uploads/2/4/7/6/24763920/problem_solving_te	
https://www.youcubed.org/wim/game-of-totals-3-5/#:~:text=Playlist%3E-	

Task Name	Description of Task	Picture of Task

Link to task	Attachments

Task Name	Description of Task	Picture of Task
Checkerboard	How many squares are in a 5x5 checkerboard?	
Perfect Numbers	6 is a perfect number because the sum of its factors (other than itself) is equal to itself. 8 is not a perfect	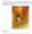
Split 25	Take the number 25, and break it up into as many pieces as you want. 25 = 10+10+5 25 = 2+23 25 =	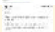
Color Guard	Sammy, the Color Guard Director, is working on organizing her 24 members to march with the band	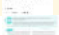
Juice Boxes	Naoko is looking for the best deal on juice boxes for the school picnic. He needs a total of 100 boxes	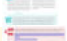
4 Fours	Find the numbers 1 - 20 using only four 4 s and any operation. Students work in groups and come up to	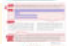 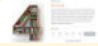

Link to task	Attachments
http://www.aliciaburdess.com/uploads/2/4/7/	
http://www.aliciaburdess.com/uploads/2/4/7/	
http://www.aliciaburdess.com/uploads/2/4/7/	
https://us.corwin.com/en-	
https://us.corwin.com/en-	
https://www.youcubed.org/wim/four-4s-3-	https://www.youcubed.org/wim/four-4s-3-

Task Name	Description of Task	Picture of Task	Link to task	Attachments
How Many As?	There are less than 30 students in Mrs. Atkins math	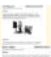	http://www.allcl aburdess.com/	
Picnic Tables	There are 36 students attending the end of the year	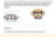	http://www.allcl aburdess.com/	

Task Name	Description of Task	Picture of Task
How Many As?	There are less than 30 students in Mrs. Atkins math class. ¼ of the students in the class received a C on	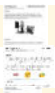
Sharing Bacon	You are a chef at a summer camp and you are frying 30 identical strips of bacon for breakfast. A	
A Piece of Cake	A picture of 3 rectangular cakes are shown. Which would be larger?	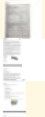
Pizza Peril	It's your turn now! Will you have enough money and will you have a job tomorrow?	
Fraction Talks - Design Talks	Using only three colours of square tiles can you build a shape where	
Water Stations	Raya, Meredith, Vina, and Marco are running a race. Elena is handing out water to the runners at the	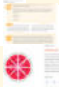
Halving	This task develops the idea of different ways of creating half of a whole	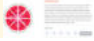

Link to task	Attachments
http://www.aliciaburdess.com/uploads/2/4/7/6/24763	
http://www.aliciaburdess.com/uploads/2/4/7/6/24763	
http://www.aliciaburdess.com/uploads/2/4/7/6/24763	
http://www.aliciaburdess.com/uploads/2/4/7/6/24763	
http://www.aliciaburdess.com/uploads/2/4/7/6/24763	
https://us.corwin.com/en-us/nam/math/rich_tasks	
https://www.youcubed.org/wim/halving-3-	https://www.youcubed.org/wi

Task Name	Description of Task	Picture of Task
New Year's Resolution	Problem: At what time of day will be 2000 seconds after the start of 2019?	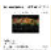
Passage of Time Activitie	Problem: Below are some examples of activities that you can do in your	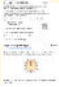
Approaching Midnight	Problem: It's 6:00AM. With a partner, take turns adding 15 min, 30 min, 45 min or 60	

Link to task	Attachments
http://www.aliciaburdess.com/uploads/2/4/7/6/2476392	
http://www.aliciaburdess.com/uploads/2/4/7/6/2476392	
http://www.aliciaburdess.com/uploads/2/4/7/6/2476392	

Task Name	Description of Task	Picture of Task
2-D Views	The 3-D shape consists of 6 solidly coloured cubes. Which one of the four 2-	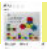
Which One Doesn't Belong	Which one doesn't belong?	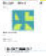
How Many Triangles	How many triangles?	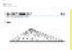
Dividing Shapes	How many ways can you show 1/2?	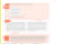
Framing Rectangles	In this activity students get creative with making rectangles out of square tiles.	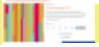
Making Perfect Rectangles	This activity allows students to explore ways to create rectangles using perfect	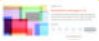
One Cut Geometry	This is a mind-blowing activity! We love it here at Youcubed and every time we	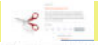
Paper Folding	Fold paper and convince skeptics that you have met the challenges. Also	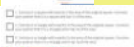
Shape Origami	1. How would you fold this sheet of paper to make a smallerrectangle??	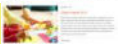

Link to task	Attachments
http://www.aliciaburdess.com/uploads/2/4/7/6/24763920/problem	
http://www.aliciaburdess.com/uploads/2/4/7/6/24763920/problem	
http://www.aliciaburdess.com/uploads/2/4/7/6/24763920/problem	
https://us.corwin.com/en-us/nam/math/rich_tasks	
https://www.youcubed.org/wim/framing-rectangles-3-	
https://www.youcubed.org/wim/making-perfect-rectangles-3-	
https://www.youcubed.org/wim/one-cut-geometry-3-	
https://www.youcubed.org/wim/paper-folding-3-	
https://www.youcubed.org/wim/shape-origami-3-	

Task Name	Description of Task	Picture of Task
Ship Shape	Ship Shape is played in pairs. Each student will need two copies of Ship	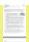
Folding Cubes	Which of the following patterns (A-D) can be folded to create a full 1x1x2 block	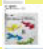
Building Shapes	Students work together using a rope to create 3-D shapes. The teacher plays the	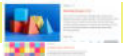
Checkerboards	This activity allows students to explore number patterns they make on a grid. By	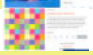

Link to task	Attachments
http://www.alliciaburdess.com/uploads/2/4/7/6/24763920/proble	
http://www.alliciaburdess.com/uploads/2/4/7/6/24763920/proble	
https://www.youcubed.org/wim/building-shapes-3-5/	
https://www.youcubed.org/wim/checkerboards-more-3-5/	https://www.youcubed.org/wi

Task Name	Description of Task	Picture of Task
Crossing a rectangle	This activity provides an integrated opportunity for students to visually explore	

Link to task	Attachments
https://www.youcubed.org/wim/crossing-a-rectangle-3-	

Task Name	Description of Task	Picture of Task	Link to task
Garden Fence	Problem: You are building a rectangular garden. You have 40 meters of fencing. How	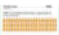	http://www.allcl aburdess.com/
Pentominoes	A pentomino is a plane geometric figure formed by joining five equal squares edge to	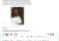	http://www.allcl aburdess.com/
9 Square Tiles	Problem: Nine square tiles are laid out on a table so that they make a solid pattern. Each	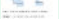	http://www.allcl aburdess.com/

Attachments

Task Name	Description of Task	Picture of Task
Fewest Squares	To get students started ask them to draw an 11x13 rectangle on	
Hide the Pixels	In this visual problem students can be creative in finding different	

Link to task	Attachments
https://www.youcubed.org/wim/fewest-squares-3-	https://www.youcubed.org/wim/fewest-squares-3-
https://www.youcubed.org/wim/hide-the-pixels-3-5/#:~:text=Playlist%3E-	https://www.youcubed.org/wim/hide-the-pixels-3-

Task Name	Description of Task	Picture of Task
City Planner	Problem: Your hometown is growing quickly, and we need your help to plan the	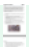

Link to task	Attachments
http://www.aliciapurdess.com/uploads/2/4/7/6/24763920/problem_solvi	

Task Name	Description of Task	Picture of Task
Ping Pong Balls	You have 4 balls that look exactly the same. 4 balls weigh 3 units each, while	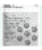

Link to task	Attachments
http://www.aliciapurdess.com/uploads/2/4/7/6/2476392	

Task Name	Description of Task	Picture of Task

Link to task	Attachments

Task Name	Description of T	Picture of Task	Link to task	Attachments

Task Name	Description of Task	Picture of Task
Horse Races	Line up 12 horses along the 12x8 grid game board and label each horse 1-12	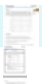
The T-Shirt Order	Your job is to find out how many names fit into each category, and how much it will	
Prize Inside	A cereal company decides to include a free animal sticker inside each box of cereal	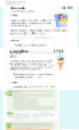
Ice Cream Scoop	n shops with lots of ice-cream flavors there are many different flavor combinations	
Volunteering	Imani helps first graders during homework club. Imani's goal is to volunteer at least 2	
Emoji Graph	This activity is open and gives space for students to learn about representing in a	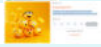

Link to task	Attachments
http://www.aliciapurdess.com/uploads/2/4/7/6/24763920/problem	
http://www.aliciapurdess.com/uploads/2/4/7/6/24763920/problem	
http://www.aliciapurdess.com/uploads/2/4/7/6/24763920/problem	
http://www.aliciapurdess.com/uploads/2/4/7/6/24763920/problem	
https://us.corwin.com/en-us/nam/math/rich_tasks	
https://www.youcubed.org/wim/emoji-graph-3-	

Task Name	Description of Task	Picture of Task
Horse Races	Line up 12 horses along the 12x8 grid game board and label each horse 1-12	

Link to task	Attachments
http://www.aliciapurdess.com/uploads/2/4/7/6/24763920/problem	

Task Name	Description of Task	Picture of Task
Magic Pencil	Number Pattern Game	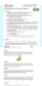
Climbing	Cathy Caterpillar wants to climb to the top of an 8-metre high tree. Each day	
Tile Problem	What would figure 100 look like? 2. Imagine you could continue your pattern	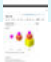
Cubes Tower	What do you notice? What do you wonder? Extension : Sketch what figure	
Pile of Fruit	What do you notice? What do you wonder? Extension : What size of pile	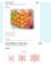
Visual Patterns - Fruit Loops	What do you notice? What do you wonder? Extension : What would	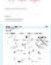
Points on a Circle	How many regions do you get if you connect points on a circle?	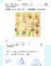
The Twelve Days of Christmas	Problem: How many gifts are given by the twelfth day of Christmas?	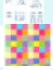
Triangular and Square Number	There are several interesting connections between these 2 sets of	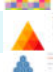
Checkerboards	This activity allows students to explore number patterns they make on a grid	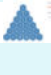
Messing with Pascal	This activity allows students to explore number patterns within Pascal's	
Pascal's Triangle	Find the missing numbers on the Pascal'sTriangle handout	

Link to task	Attachments
http://www.aliciaburdes s.com/uploads/2/4/7/6/2	
http://www.aliciaburdes s.com/uploads/2/4/7/6/2	
http://www.aliciaburdes s.com/uploads/2/4/7/6/2	
http://www.aliciaburdes s.com/uploads/2/4/7/6/2	
http://www.aliciaburdes s.com/uploads/2/4/7/6/2	
http://www.aliciaburdes s.com/uploads/2/4/7/6/2	
http://www.aliciaburdes s.com/uploads/2/4/7/6/2	
http://www.aliciaburdes s.com/uploads/2/4/7/6/2	
https://www.youcubed.org/wim/checkerboards-	https://www.youcubed.org/wi
https://www.youcubed.org/wim/messing-with-	
https://www.youcubed.org/wim/pascals-triangle-	

Task Name	Description of Task	Picture of Task

Link to task	Attachments

Task Name	Description of Task	Picture of Task	Link to task
Classroom Party	You are planning a class party. There are 24 students in the class	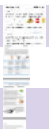	http://www.aliciapurdes s.com/uploads/2/4/7/6/
The Class Pet	Your class wants a class pet. Look at the details of those available and		http://www.aliciapurdes s.com/uploads/2/4/7/6/
A Mountainous Decision	The bus driver says that it will take about ¾ of a tank of gas to make it		http://www.aliciapurdes s.com/uploads/2/4/7/6/

Attachments