Cladistics

Review slide

Kingdom Summary

1. Two Kingdom Classification (Corolus Linnaeus, 1758)	Kingdom: Plantae (All plants) Kingdom: Animalia (All animals)
2. Three Kingdom Classification (Earnst Haeckel, 1866)	Kingdom: Protista (Unicellular organisms) Kingdom: Plantae (Multicellular plants) Kingdom: Animalia (Multicellular animals)
3. Four Kingdom Classification (Copeland, 1966)	Kingdom: Monera (Prokaryotic organisms) Kingdom: Protista (Primitive eukaryotes) Kingdom: Metaphyta (Advanced eukaryotic plants) Kingdom: Metazoa (Advanced eukaryotic animals)
4. Five Kingdom Classification (Whittaker R.H., 1869)	Kingdom: Monera Kingdom: Protista Kingdom: Mycota (Exclusively for fungi) Kingdom: Metaphyta Kingdom: Metazoa

Review slide

Classification

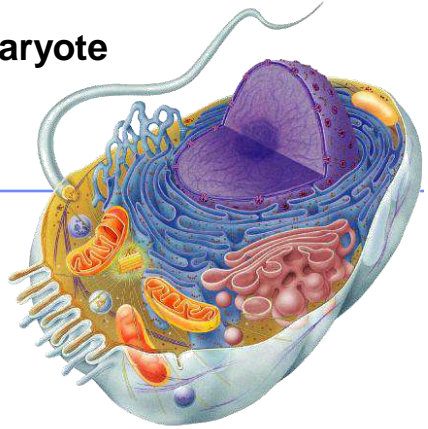

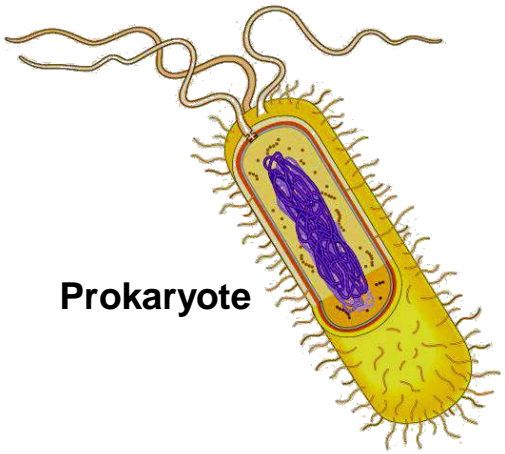

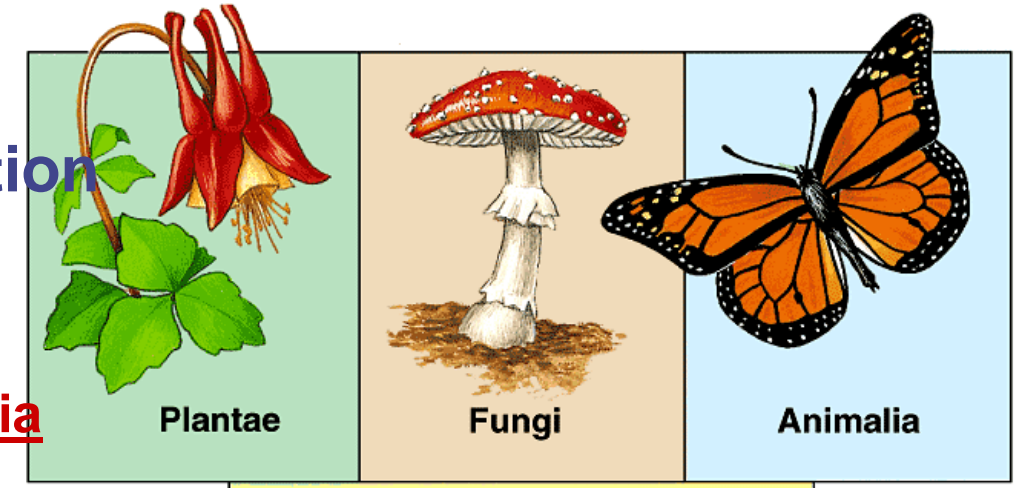

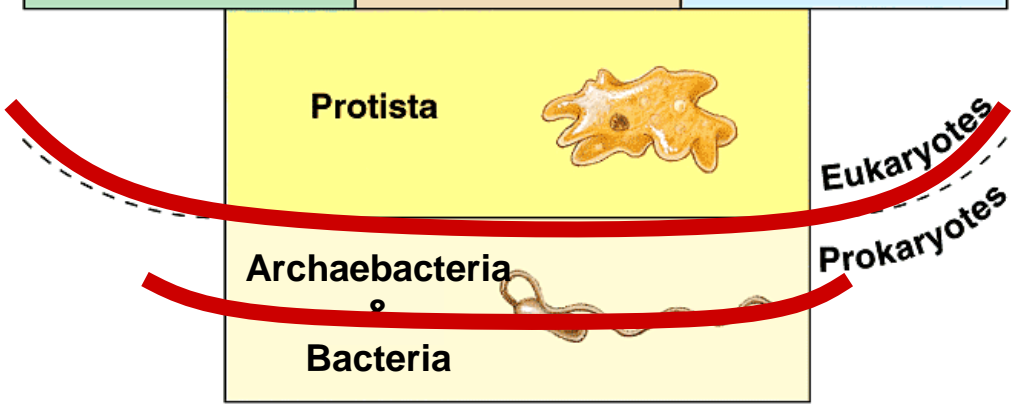

- Old 5 Kingdom system
  - Monera, Protists, Plants, Fungi, Animals
- New 3 Domain system
  - reflects a greater understanding of evolution & molecular evidence
    - Prokaryote: Bacteria
    - Prokaryote: Archaebacteria
    - Eukaryotes
      - Protists
      - Plants
      - Fungi
      - Animals

Classification

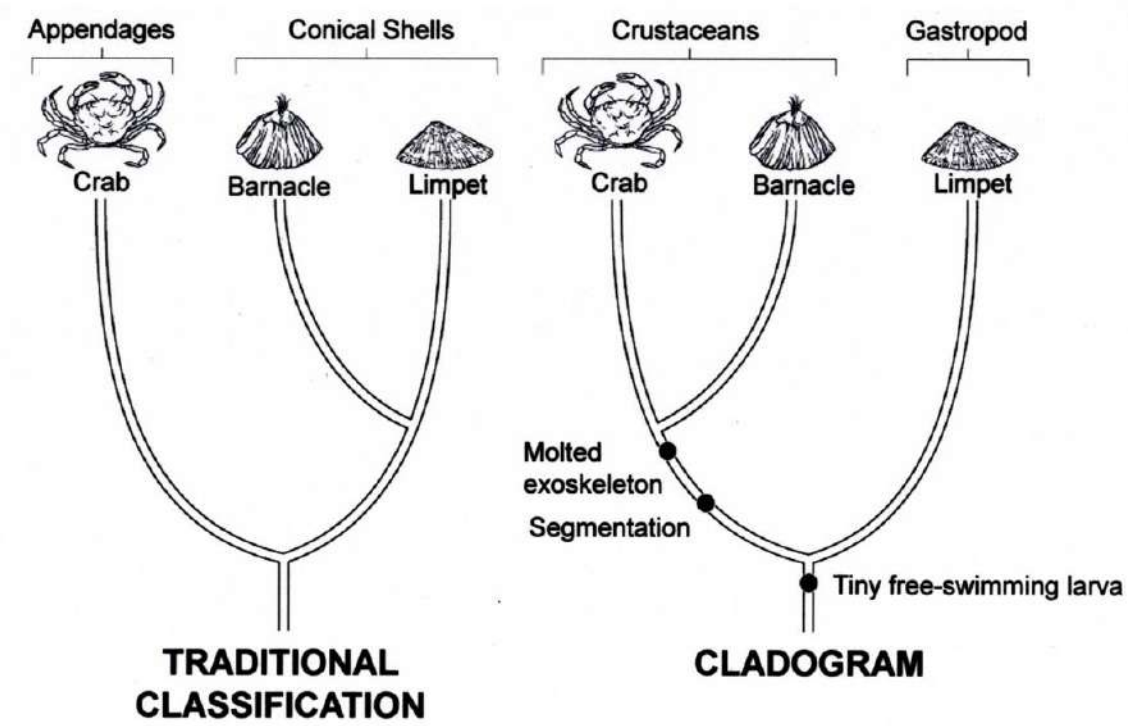

- Traditional vs Phylogenetics
  - (phenetics) (cladistics)
  - Structural data all data: structural, fossil, biochem, etc

Cladograms & Phylogenetic Trees

- hypotheses about evolutionary relationships
- based on <u>all</u> available evidence
- test by looking for further evidence to support/refute
- rework if dictated by new evidence

Evidence for Cladistics

- Comparative anatomy
- Cell structure
- Comparative embryology
- Molecular evidence
- Biochemistry
- Physiology
- Behavior
- Geography
- Ecology
- Fossils

Clade or Taxon

- group of organisms that share common feature
- must include ancestor & all descendants

Understanding phylogenies

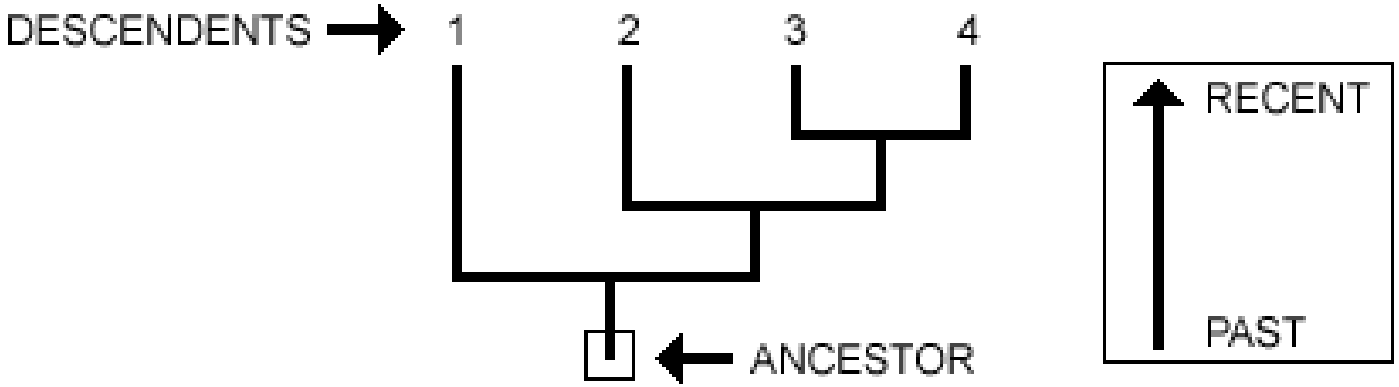

- Understanding a phylogeny is a lot like reading a family tree. The root of the tree represents the ancestral lineage, and the tips of the branches represent the descendents of that ancestor. As you move from the root to the tips, you are moving forward in time.

Understanding phylogenies

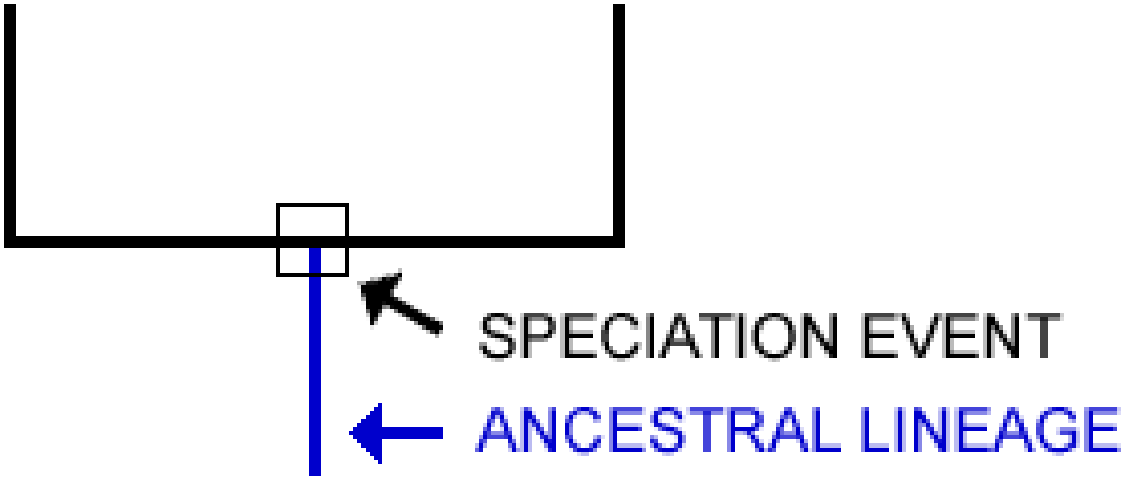

- When a lineage splits (speciation), it is represented as branching on a phylogeny. When a speciation event occurs, a single ancestral lineage gives rise to two or more daughter lineages.

Understanding phylogenies

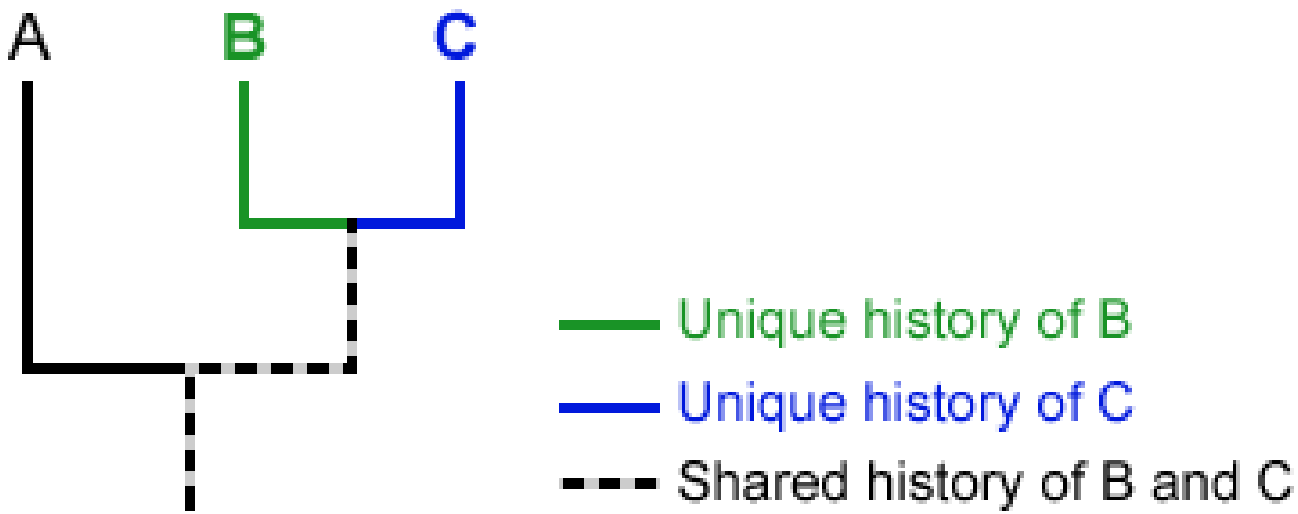

- Phylogenies trace patterns of shared ancestry between lineages. Each lineage has a part of its history that is unique to it alone and parts that are shared with other lineages.

Understanding phylogenies

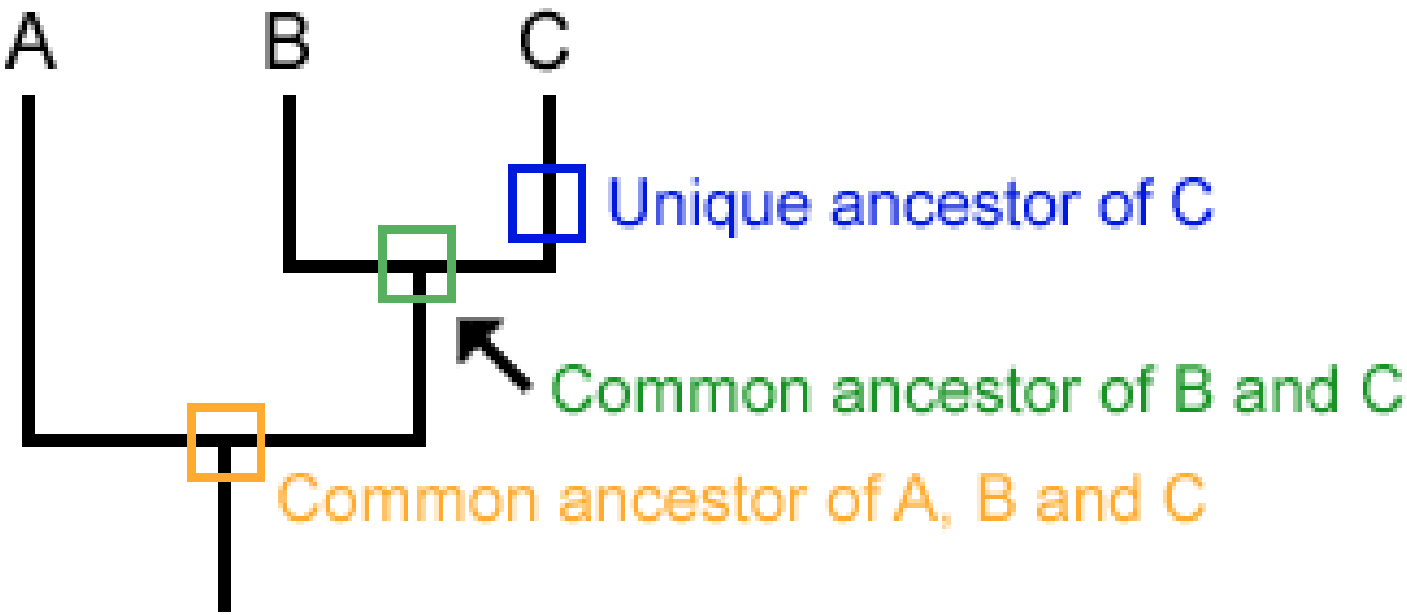

- Similarly, each lineage has ancestors that are unique to that lineage and ancestors that are shared with other lineages — common ancestors.

Clades

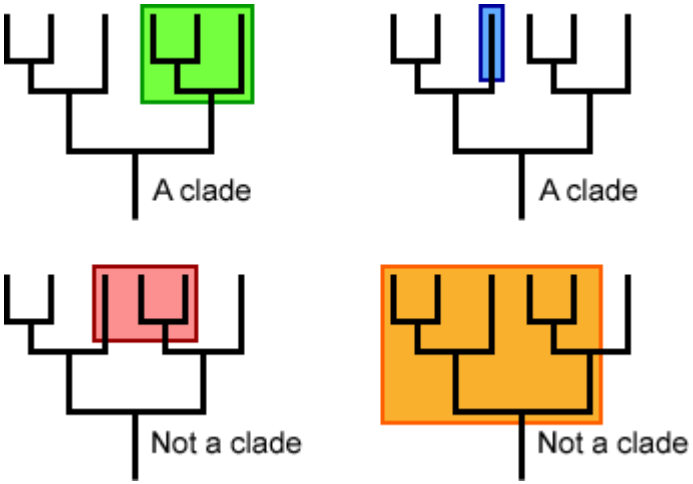

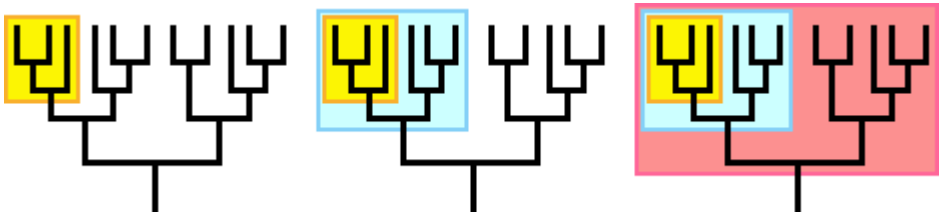

- A clade is a grouping that includes a common ancestor and all the descendants (living and extinct) of that ancestor. Using a phylogeny, it is easy to tell if a group of lineages forms a clade. Imagine clipping a single branch off the phylogeny — all of the organisms on that pruned branch make up a clade

Cladograms

- Distinguish between ancestral & derived traits
  - ancestral
    - shared with common ancestor
  - derived
    - new to a clade
    - differentiates that clade from its ancestors

- Apply principle of parsimony
  - assume simplest hypothesis most likely correct

Cladogram of Vertebrates

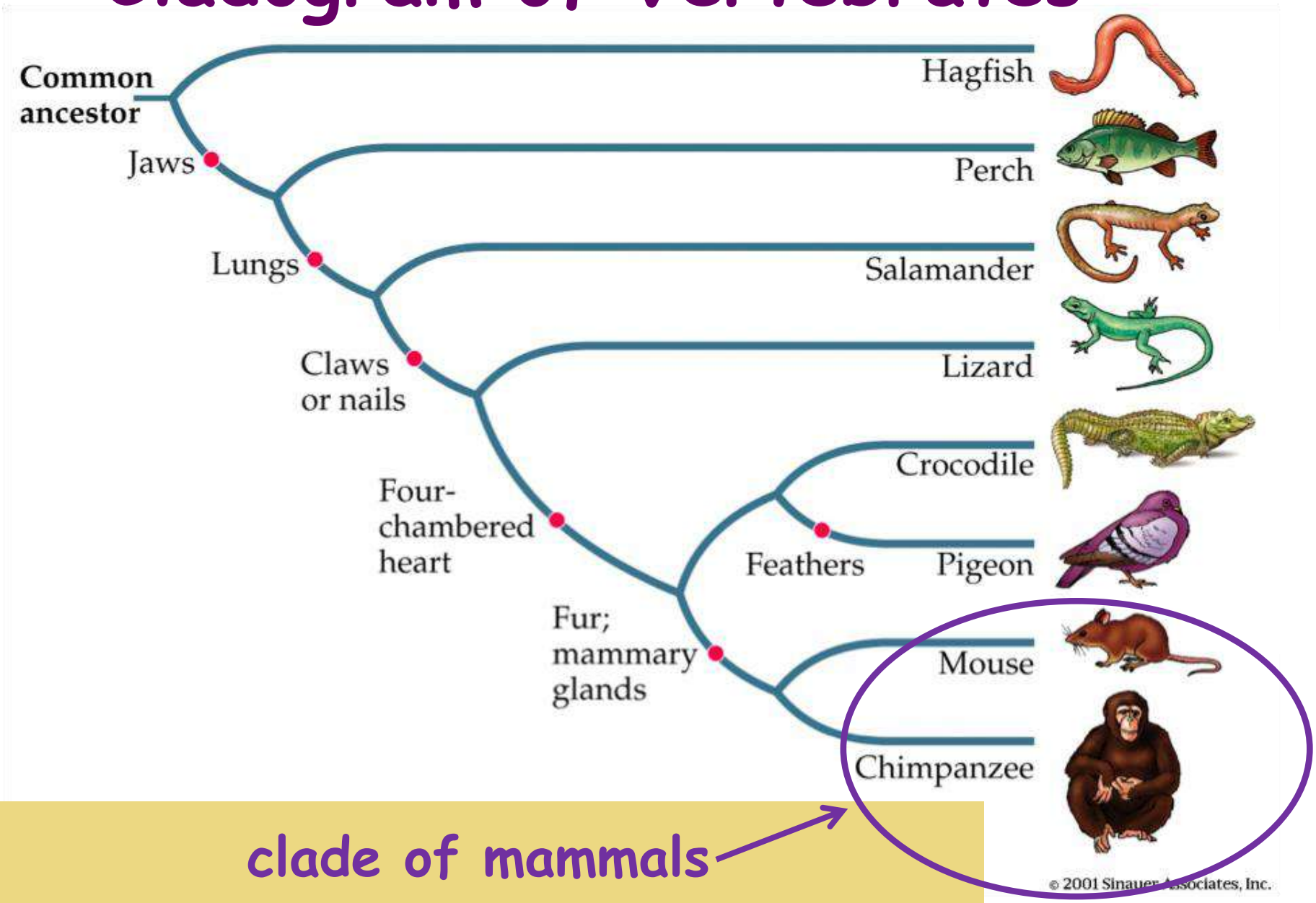

clade of mammals

How to read a phylogenetic tree

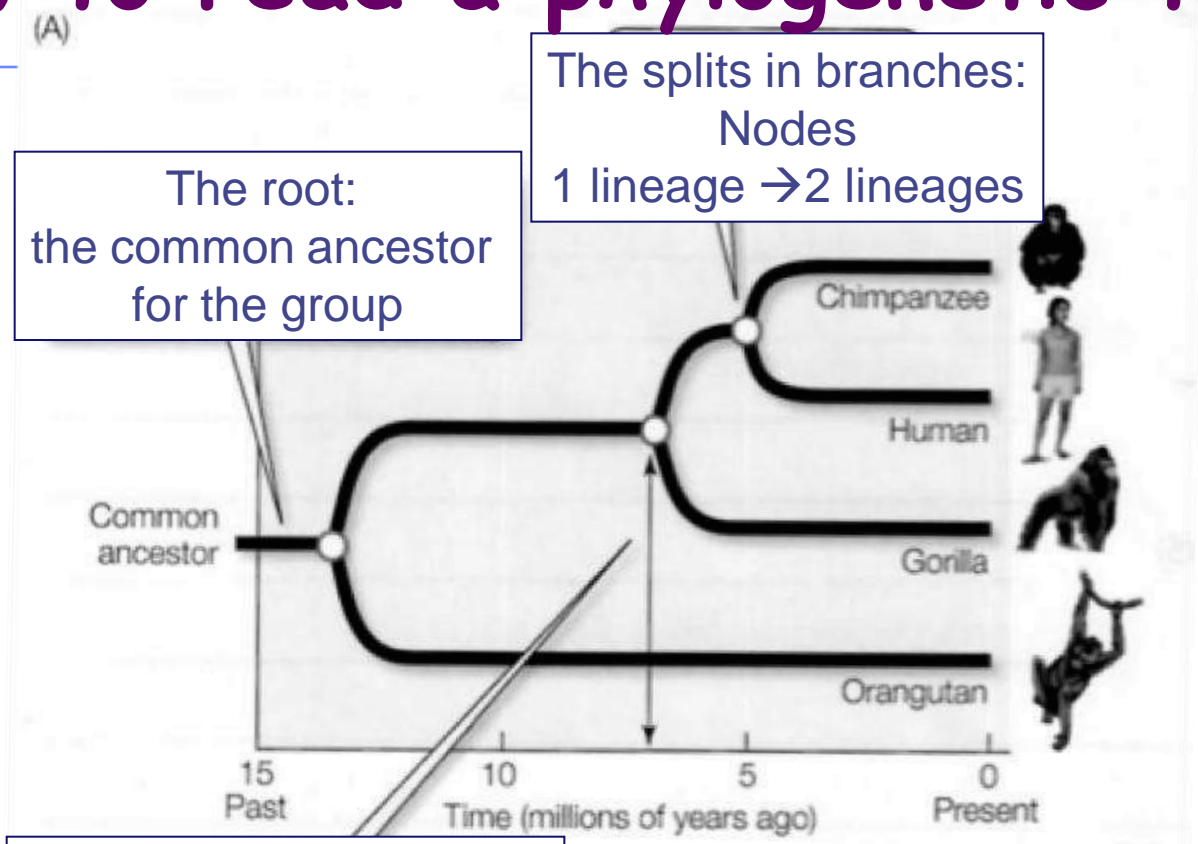

The splits in branches:
Nodes
1 lineage →2 lineages

The root:
the common ancestor
for the group

Positions of nodes
on time scale (if present)
indicate times
of corresponding
speciation events

AP

How to read a phylogenetic tree

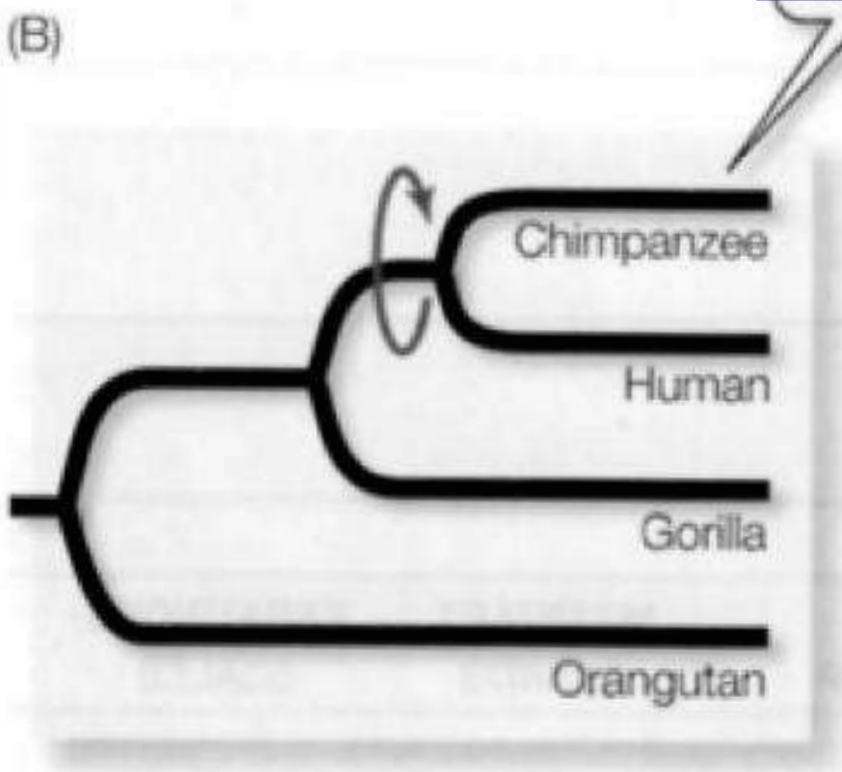

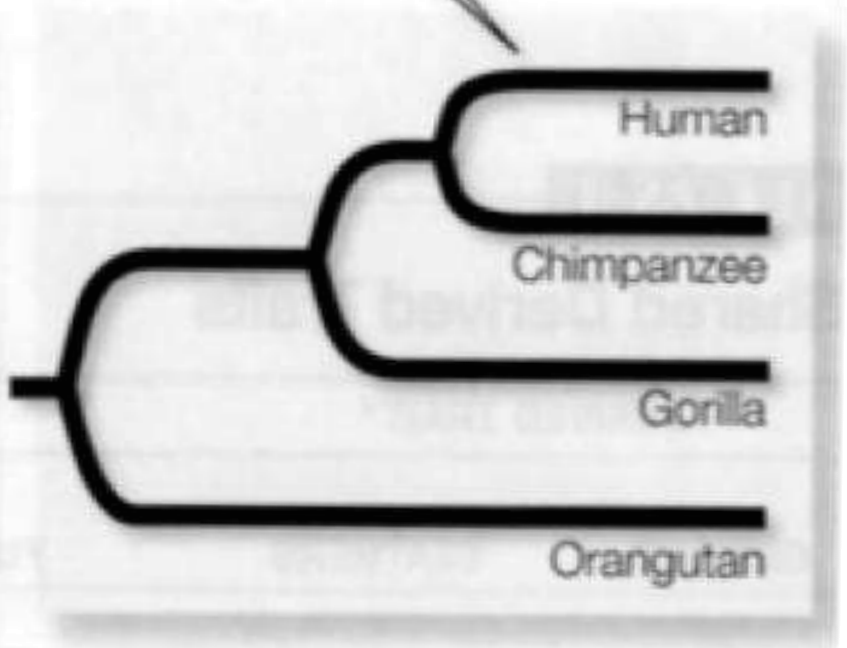

Branches can be rotated around any node without changing the meaning of the tree

Which phylogenetic tree is accurate?

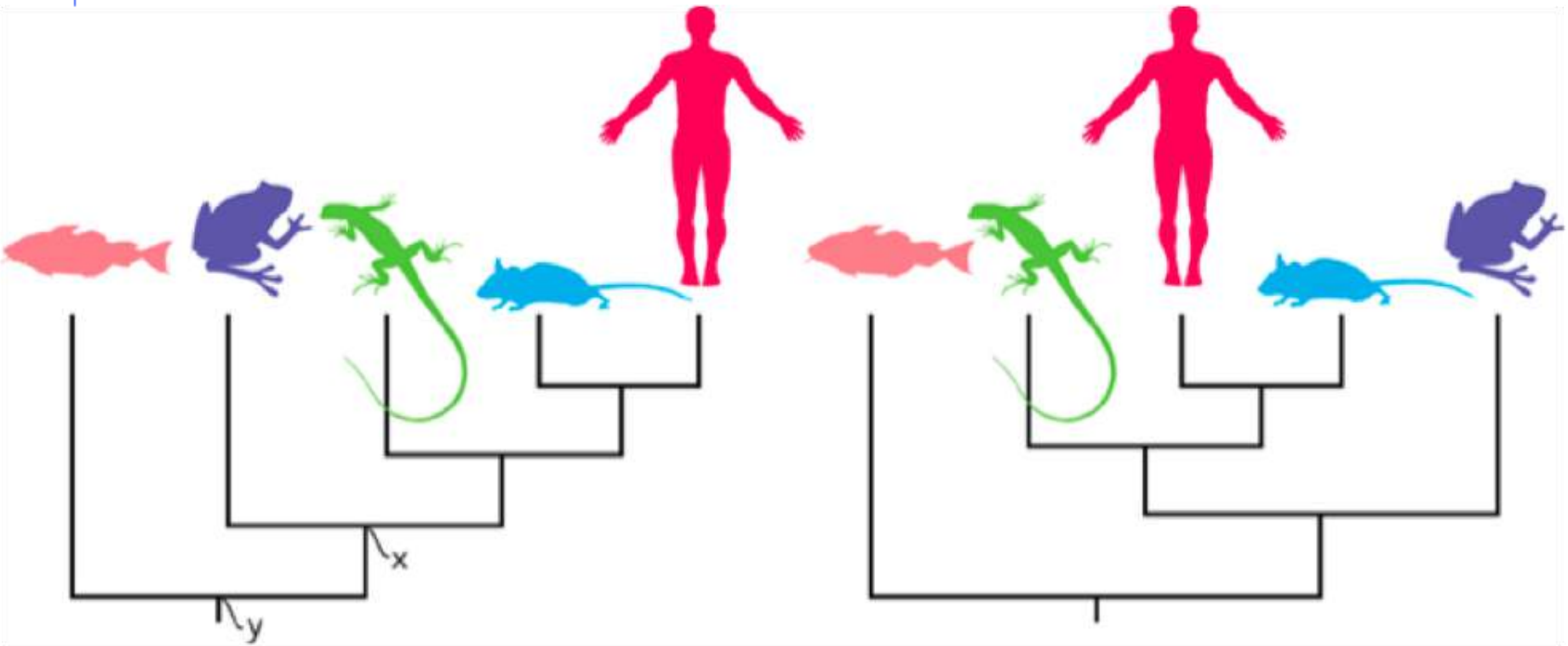

Which phylogenetic tree is accurate?

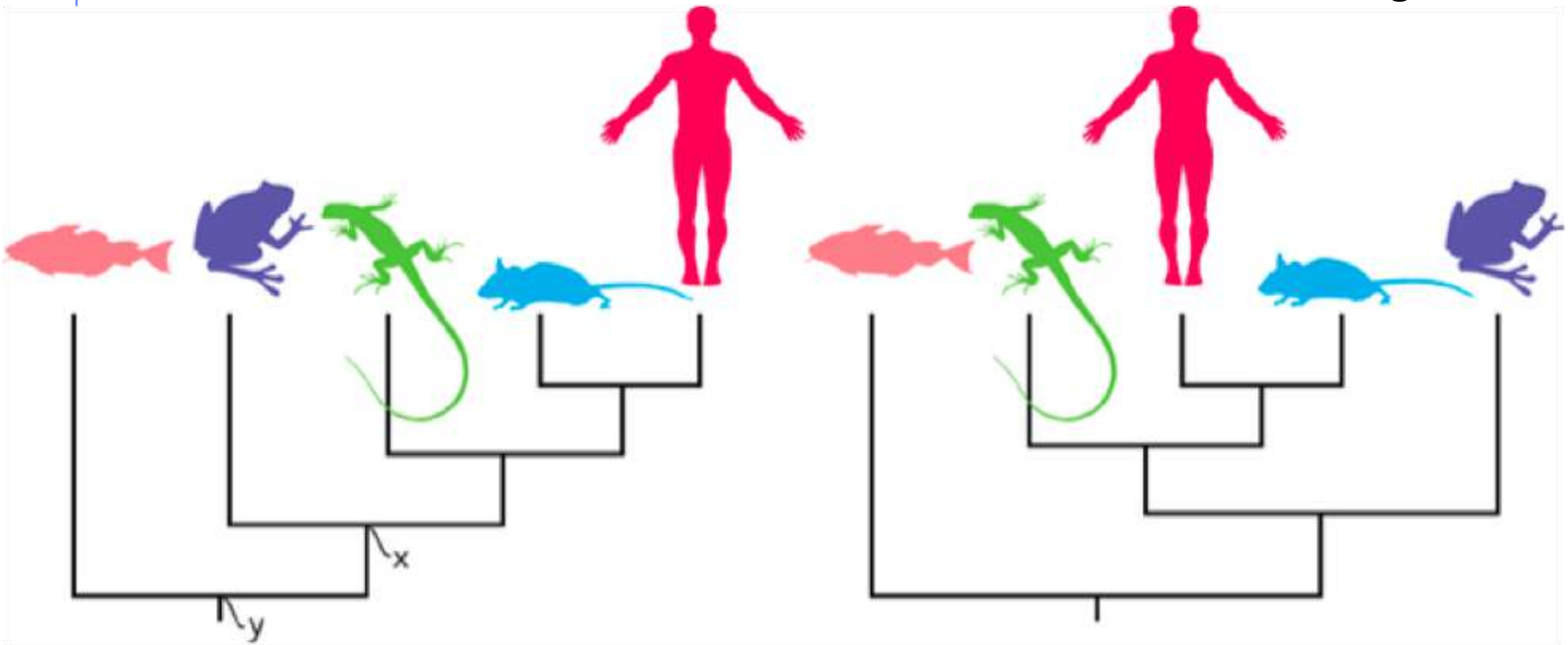

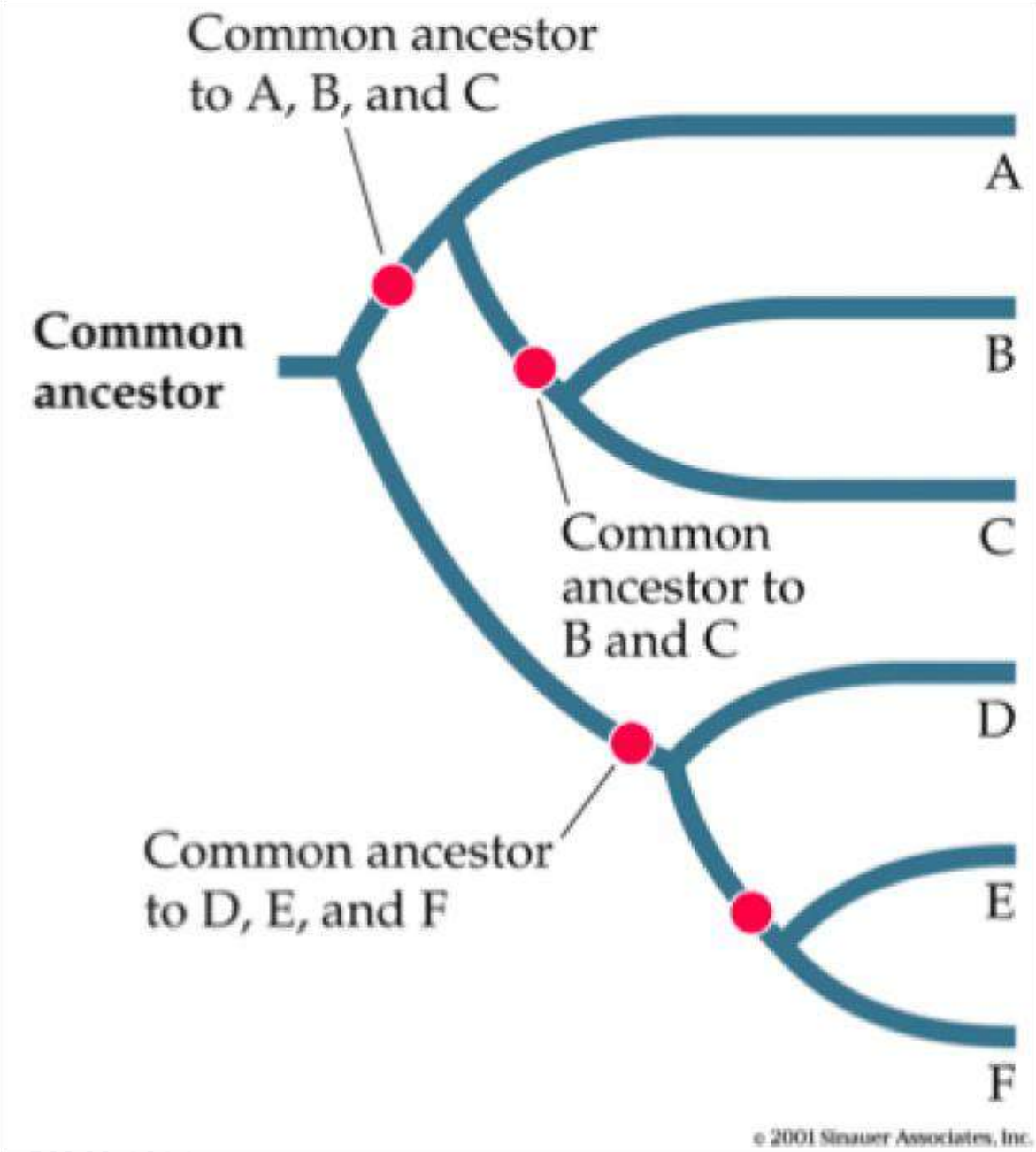

Trees are identical.

Note: Rotation around node x does not affect meaning of tree.

D is equally related to E and F.

Eight Vertebrates Ordered According to Unique Shared Derived Traits

	DERIVED TRAIT[a]							
TAXON	JAWS	LUNGS	CLAWS OR NAILS	GIZZARD	FEATHERS	FUR	MAMMARY GLANDS	KERATINOUS SCALES
Lamprey (outgroup)	–	–	–	–	–	–	–	–
Perch	+	–	–	–	–	–	–	–
Salamander	+	+	–	–	–	–	–	–
Lizard	+	+	+	–	–	–	–	+
Crocodile	+	+	+	+	–	–	–	+
Pigeon	+	+	+	+	+	–	–	+
Mouse	+	+	+	–	–	+	+	–
Chimpanzee	+	+	+	–	–	+	+	–

[a]A plus sign indicates the trait is present, a minus sign that it is absent.

Use to construct a cladogram.

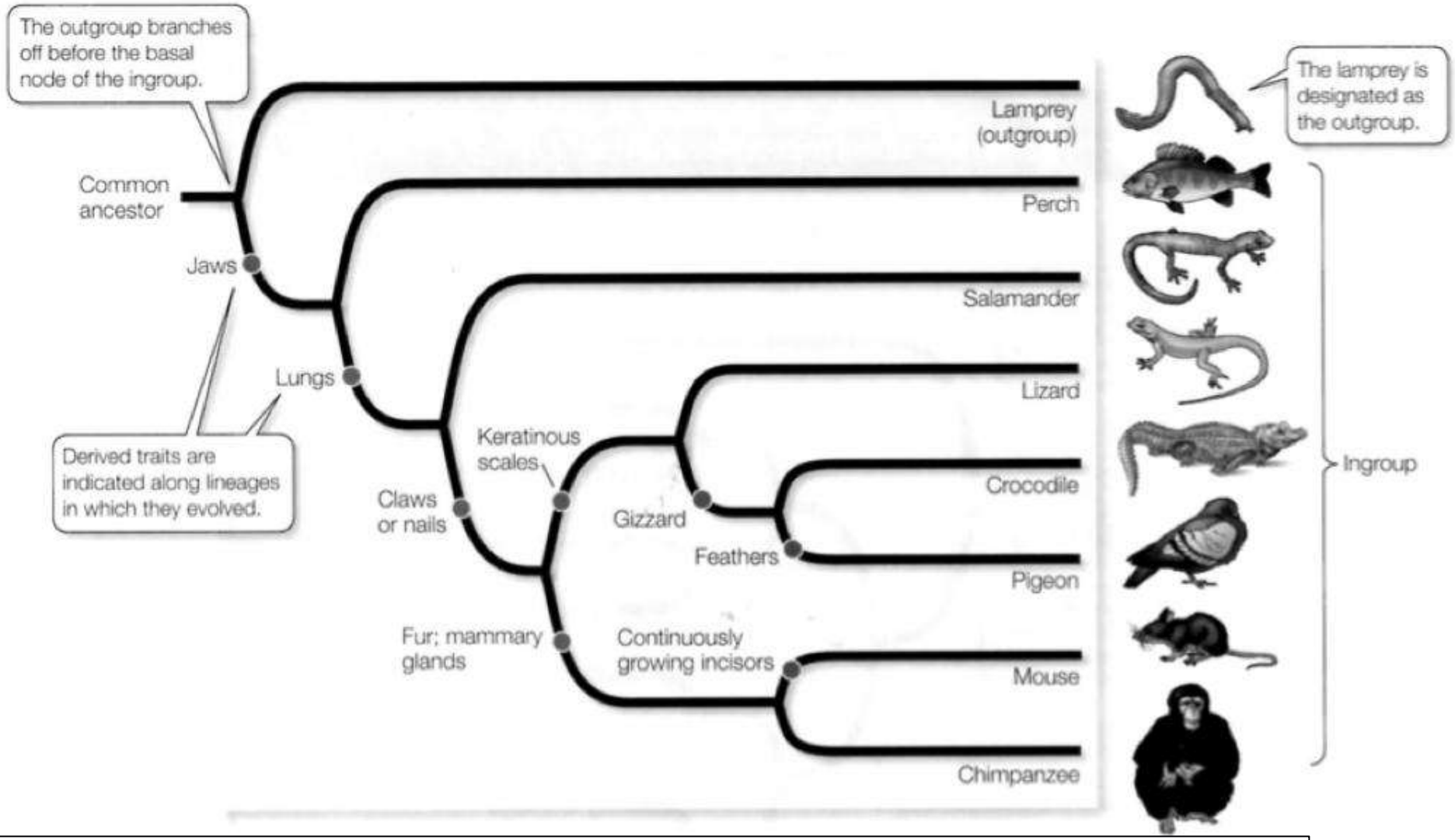

Start with a trait that all organisms share

Nodes indicate traits that “define” a new branch of the tree.

Extinction

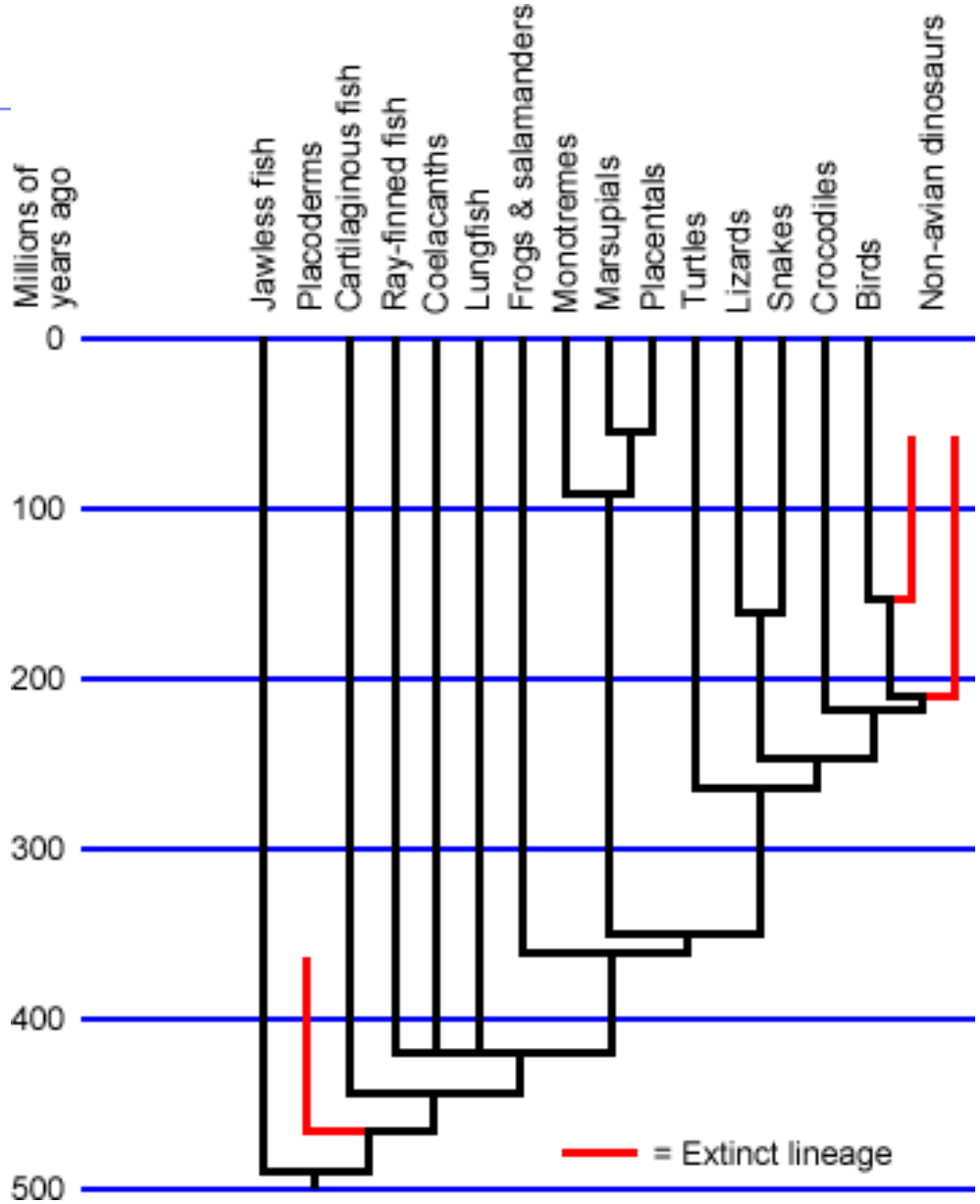

- This phylogeny represents vertebrate evolution. The lengths of the branches have been adjusted to show when lineages split and went extinct.

1. Name an ancestral trait of mammals.

- Name a derived trait of mammals.

CHARACTERS \ TAXA	Lancelet (outgroup)	Lamprey	Tuna	Salamander	Turtle	Leopard
Hair	0	0	0	0	0	1
Amniotic (shelled) egg	0	0	0	0	1	1
Four walking legs	0	0	0	1	1	1
Hinged jaws	0	0	1	1	1	1
Vertebral column (backbone)	0	1	1	1	1	1

(a) Character table

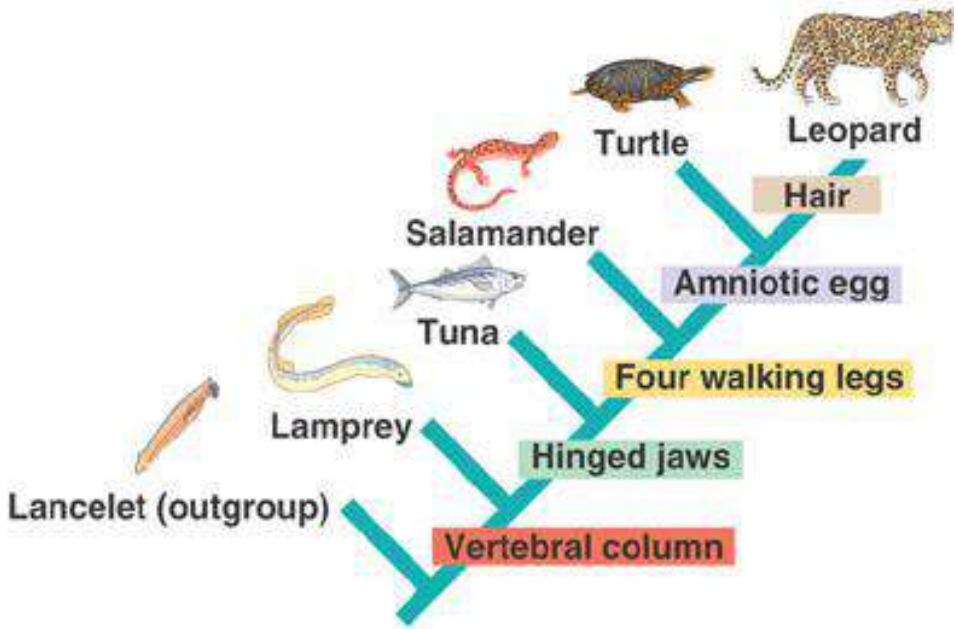

A CLADE *MUST* BE MONOPHYLETIC

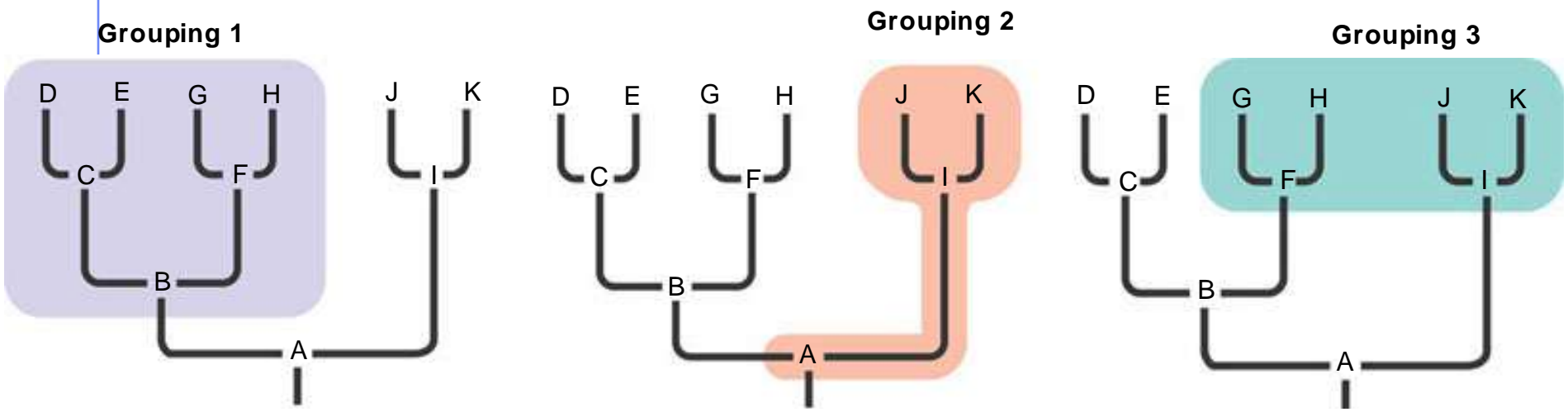

- **Monophyletic group**
  - includes ancestor & all descendants
  - "single tribe"

Which grouping is monophyletic?

A CLADE *MUST* BE MONOPHYLETIC

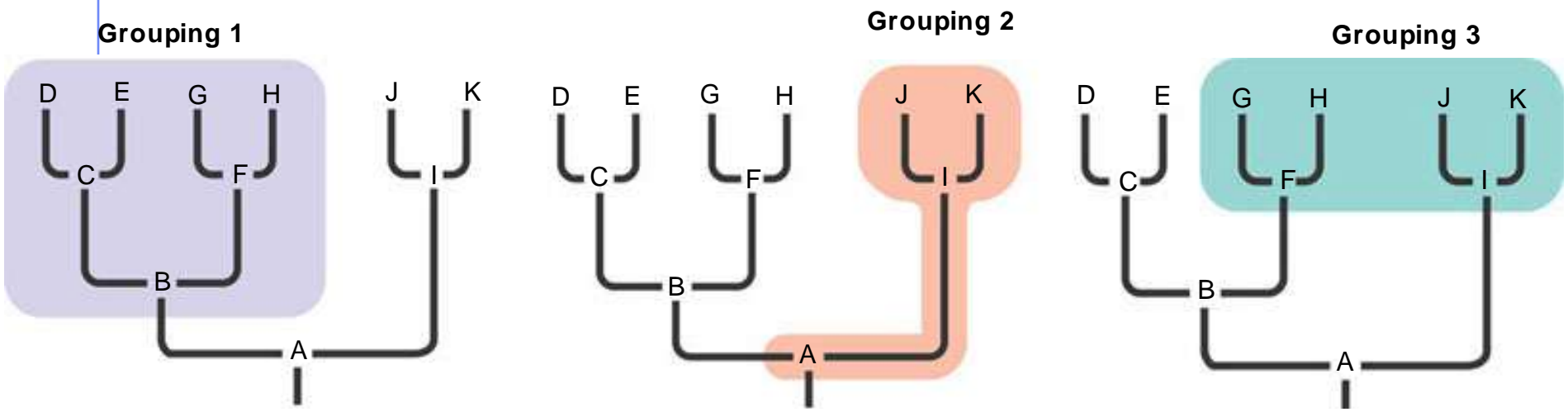

- **Monophyletic group**
  - includes ancestor & all descendants
  - "single tribe"

Which grouping is monophyletic? Grouping 1

Monophyletic

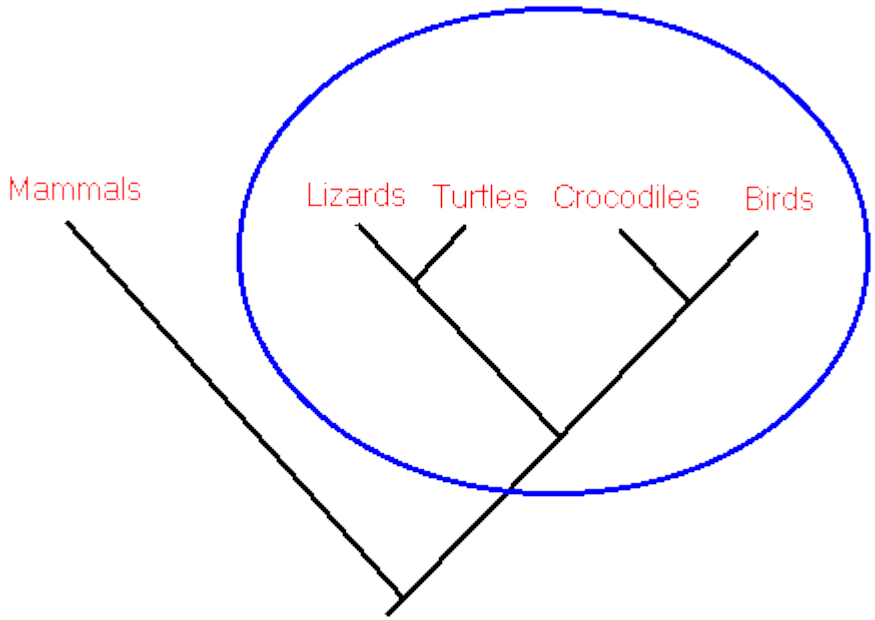

- includes ancestor & all descendants

Monophyletic

PARAPHYLETIC GROUP is *NOT* A CLADE

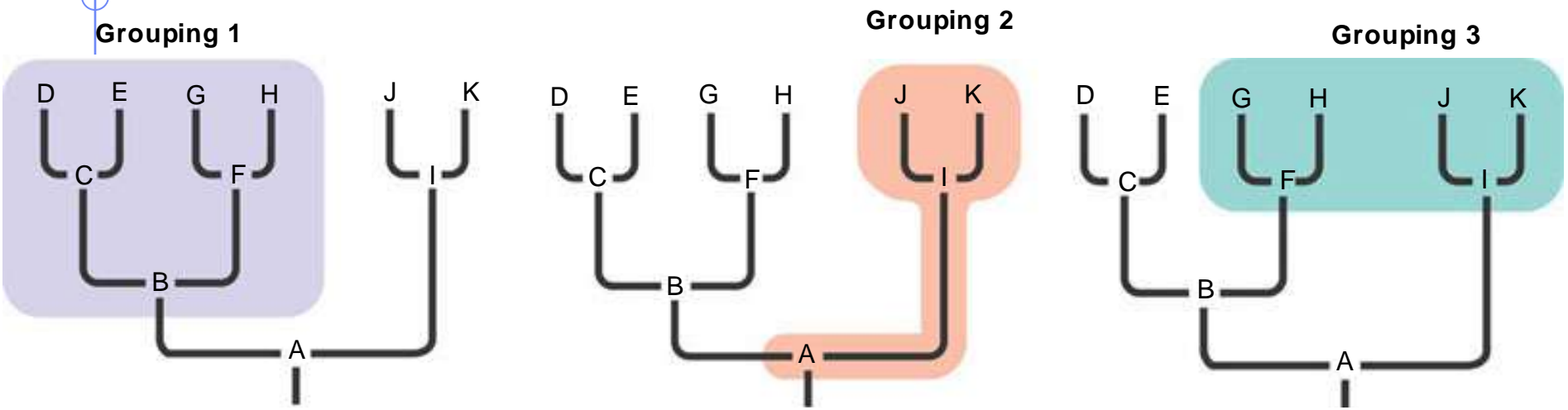

- **Paraphyletic group**
  - ancestral species & some (not ALL) descendants
  - "beside the tribe"

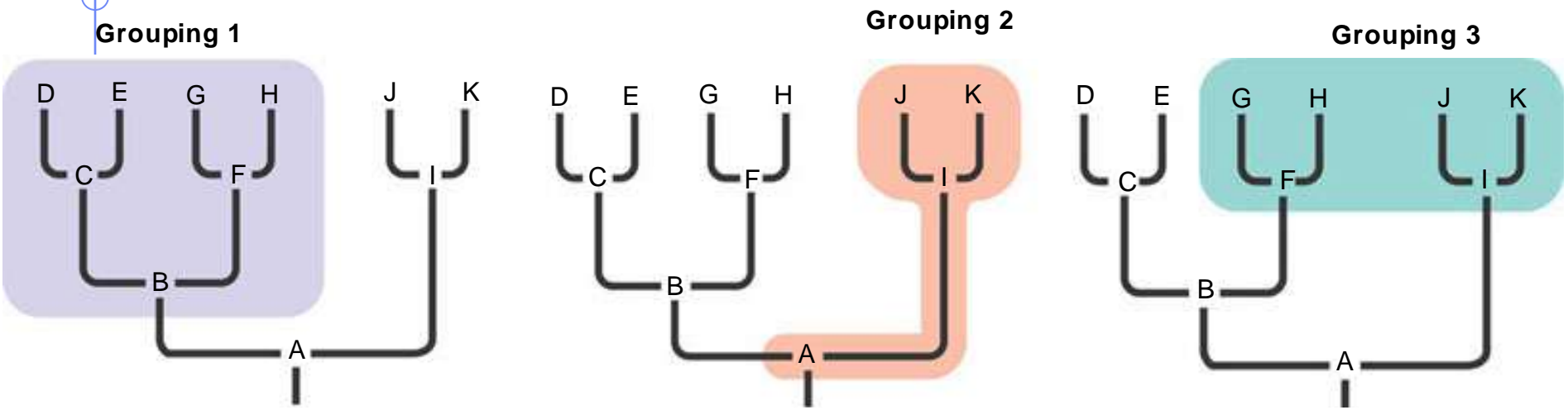

Which grouping is paraphyletic?

PARAPHYLETIC GROUP is *NOT* A CLADE

- **Paraphyletic group**
  - ancestral species & some (not ALL) descendants
  - "beside the tribe"

Which grouping is paraphyletic? Grouping 2

POLYPHYLETIC GROUP is *NOT* A CLADE

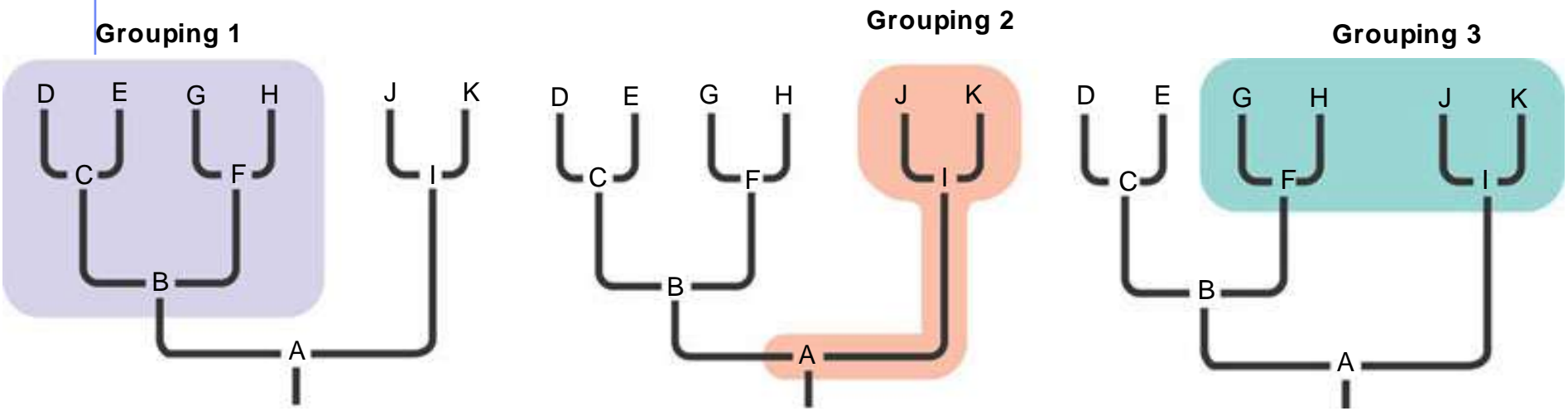

- **polyphyletic group**
  - descendants of > one common ancestor
  - "many tribes"

Which grouping is polyphyletic? Grouping 3

Taxa

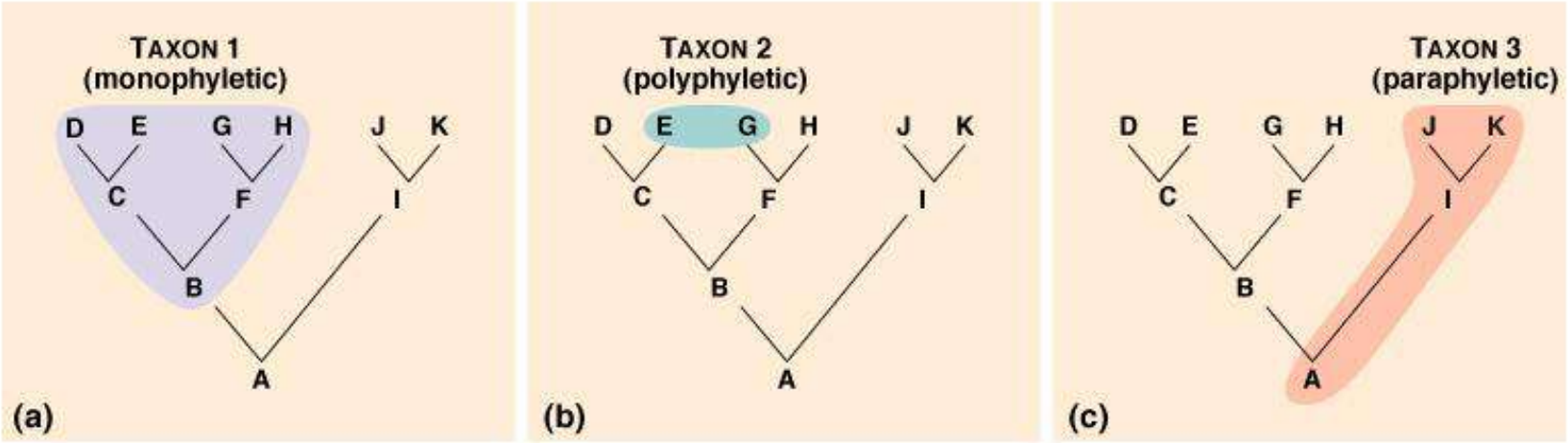

- **Taxon (pl. taxa) = any group of organisms that is given a formal taxonomic name.**
  - **monophyletic taxon = includes the most recent common ancestor of a group of organisms, *and all of its descendents* [as in (a)].**
  - **polyphyletic taxon = *does not include the common ancestor* of all members of the taxon [as in (b)].**
  - **paraphyletic taxon = includes the most recent common ancestor, *but* not *all of its descendents* [as in (c)].**

©1999 Addison Wesley Longman, Inc.

Taxa

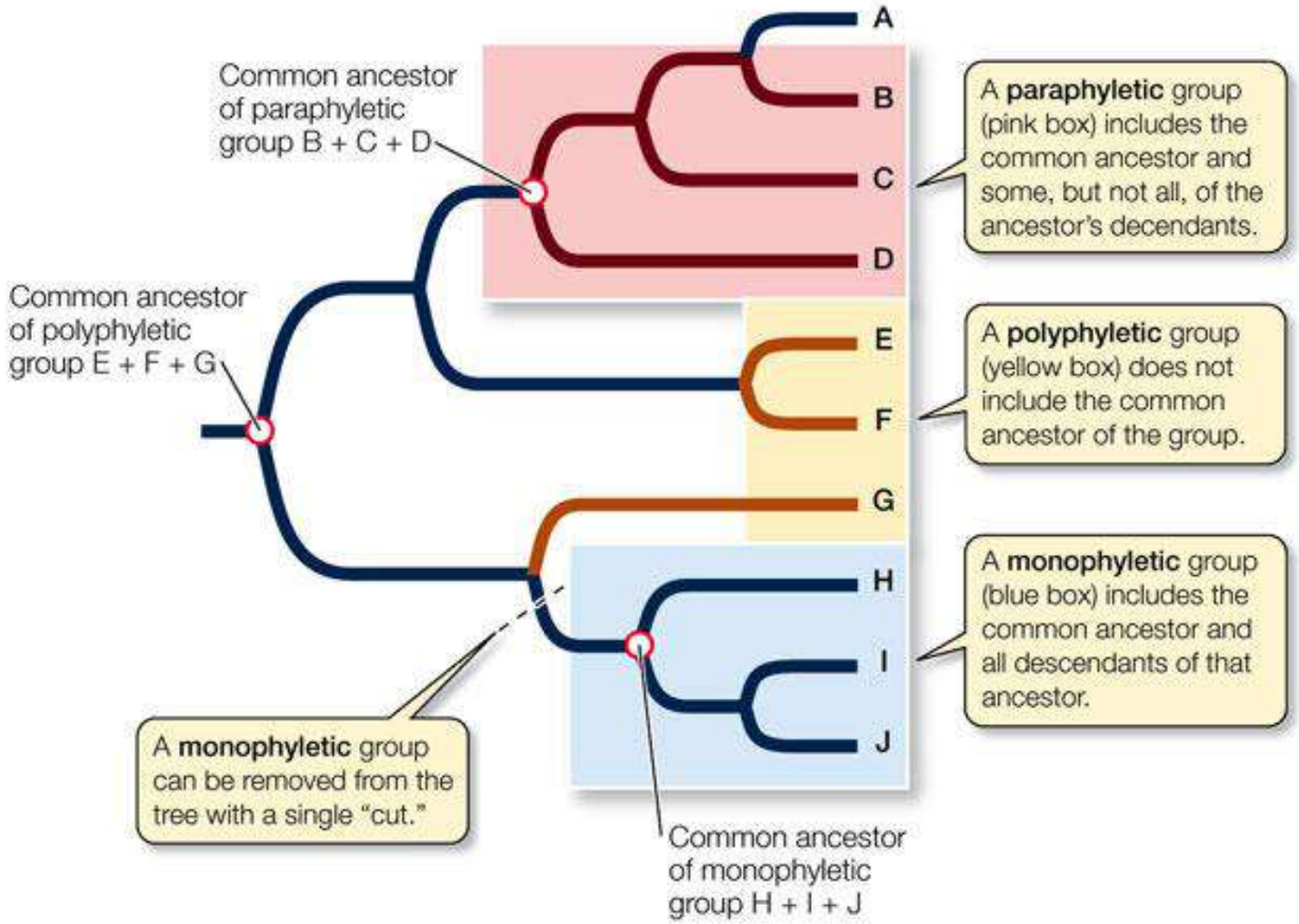

Taxa in modern classifications are expected to be <u>monophyletic groups</u>.

Paraphyletic and polyphyletic groups are not considered appropriate taxonomic units.

LIFE 8e, Figure 25.12

LIFE: THE SCIENCE OF BIOLOGY, Eighth Edition © 2007 Sinauer Associates, Inc. and W. H. Freeman & Co.

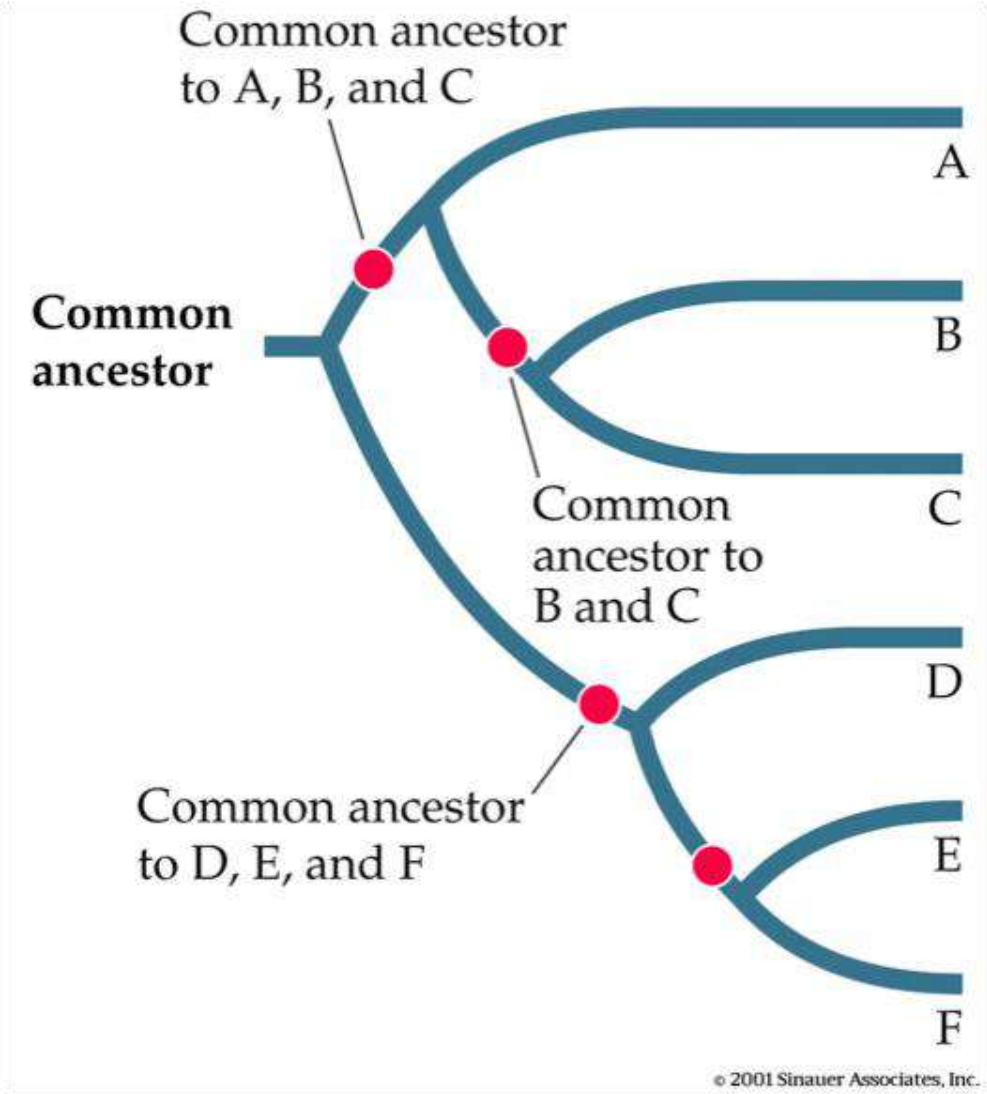

Tip:

Monophyletic group

can be obtained by making a **single cut** in the tree.

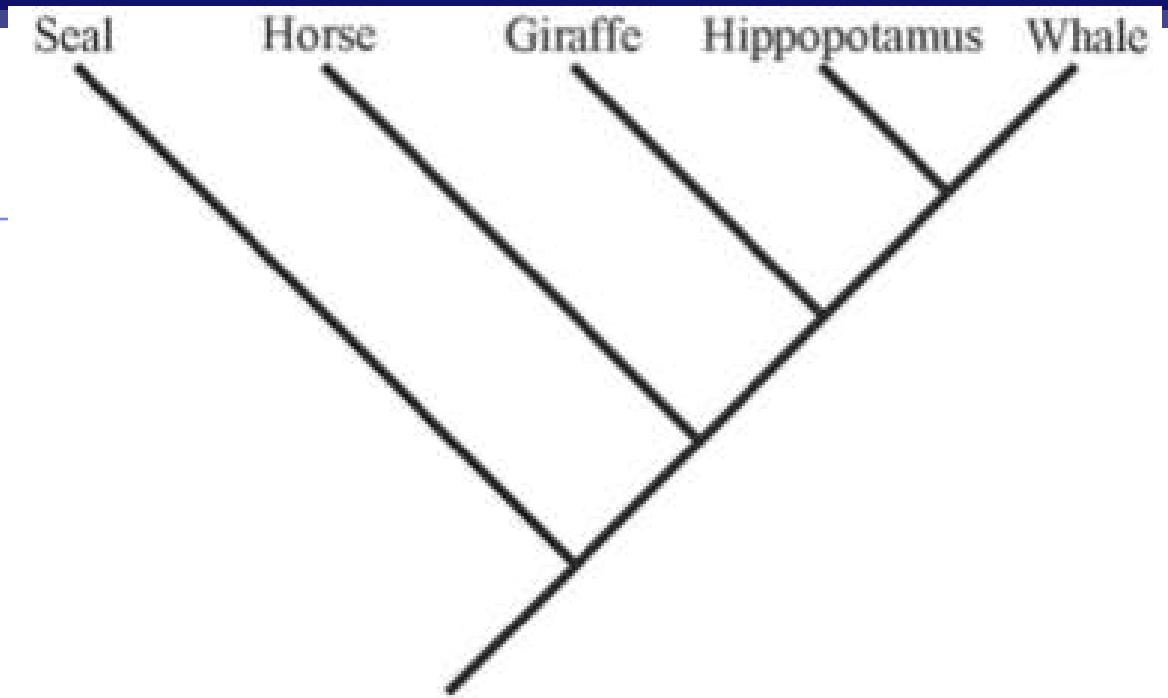

1.

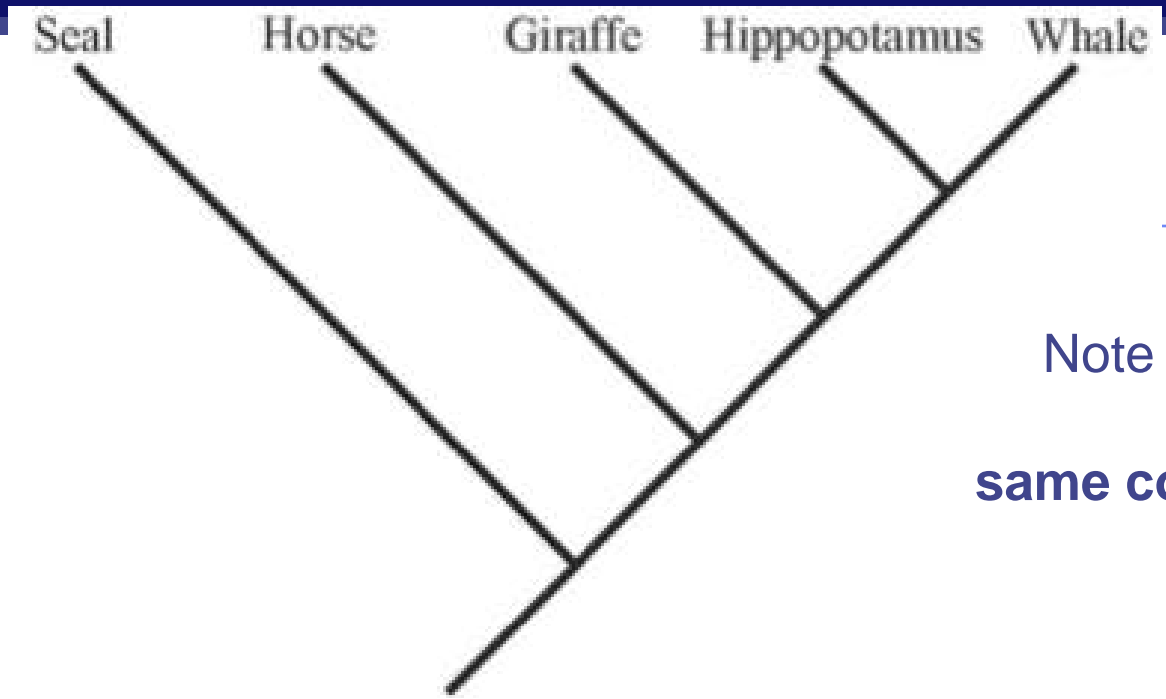

By reference to the tree above, which of the following is an accurate statement of relationships? *Explain your answer.*

a) A seal is more closely related to a horse than to a whale
b) A seal is more closely related to a whale than to a horse
c) A seal is equally related to a horse and a whale
d) A seal is related to a whale, but is not related to a horse

Answer is C.
Note that seal, horse & whale diverge from **same common ancestor** (NODE).

1.

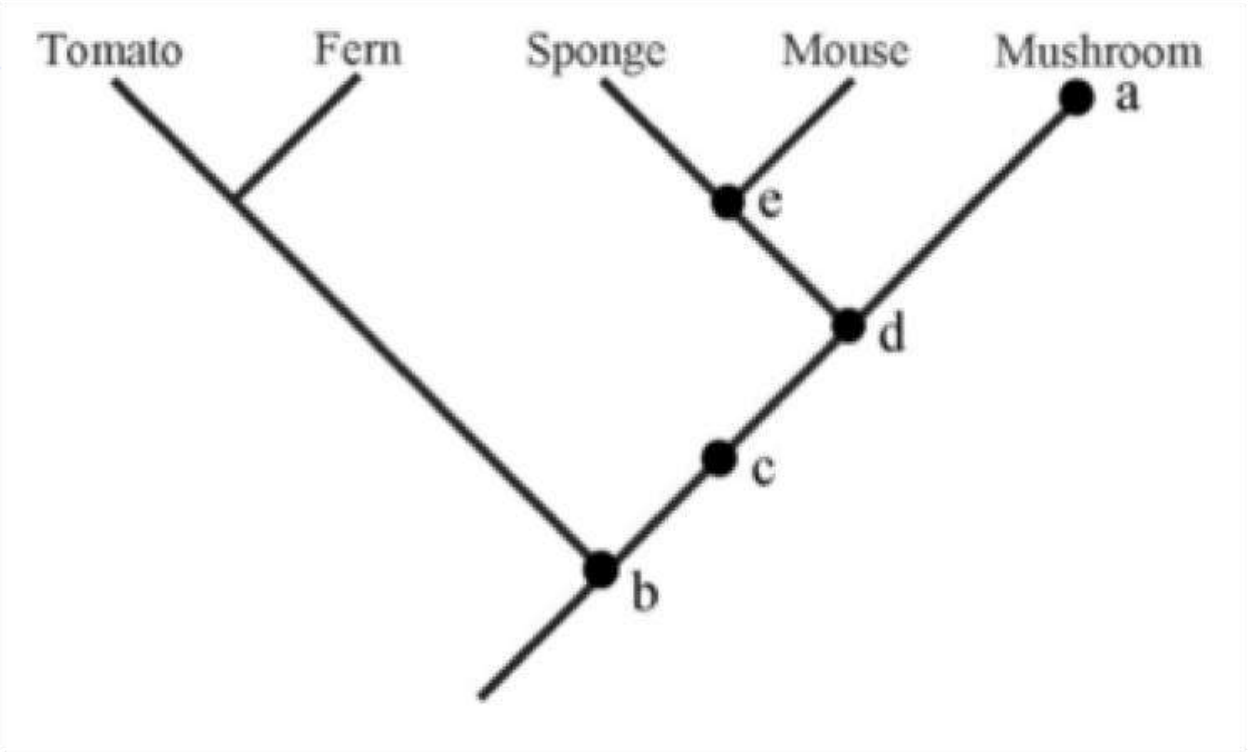

By reference to the tree above, which of the following is an accurate statement of relationships? *Explain your answer.*

a) A seal is more closely related to a horse than to a whale
b) A seal is more closely related to a whale than to a horse
c) A seal is equally related to a horse and a whale
d) A seal is related to a whale, but is not related to a horse

2.

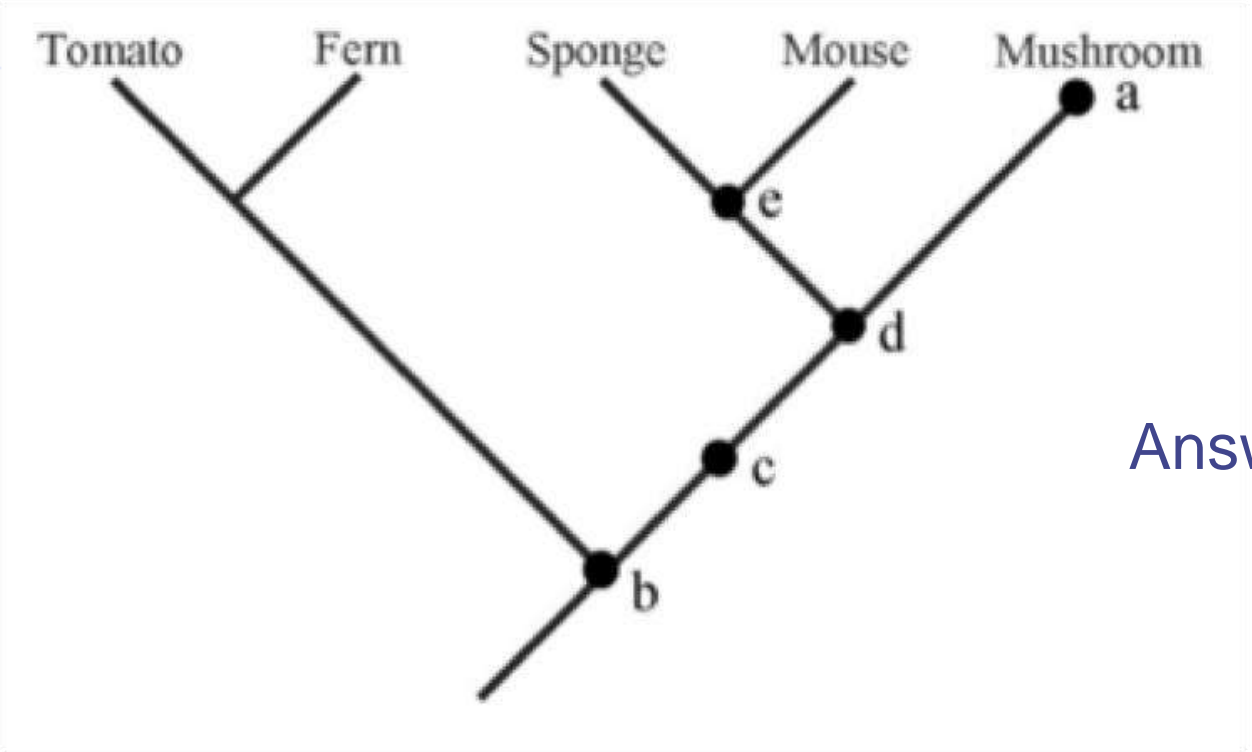

Which of the five marks in the tree above corresponds to the most recent common ancestor of a mushroom and a sponge?

Answer is d.

2. Which of the five marks in the tree above corresponds to the most recent common ancestor of a mushroom and a sponge?

#3 Application Problem

3.

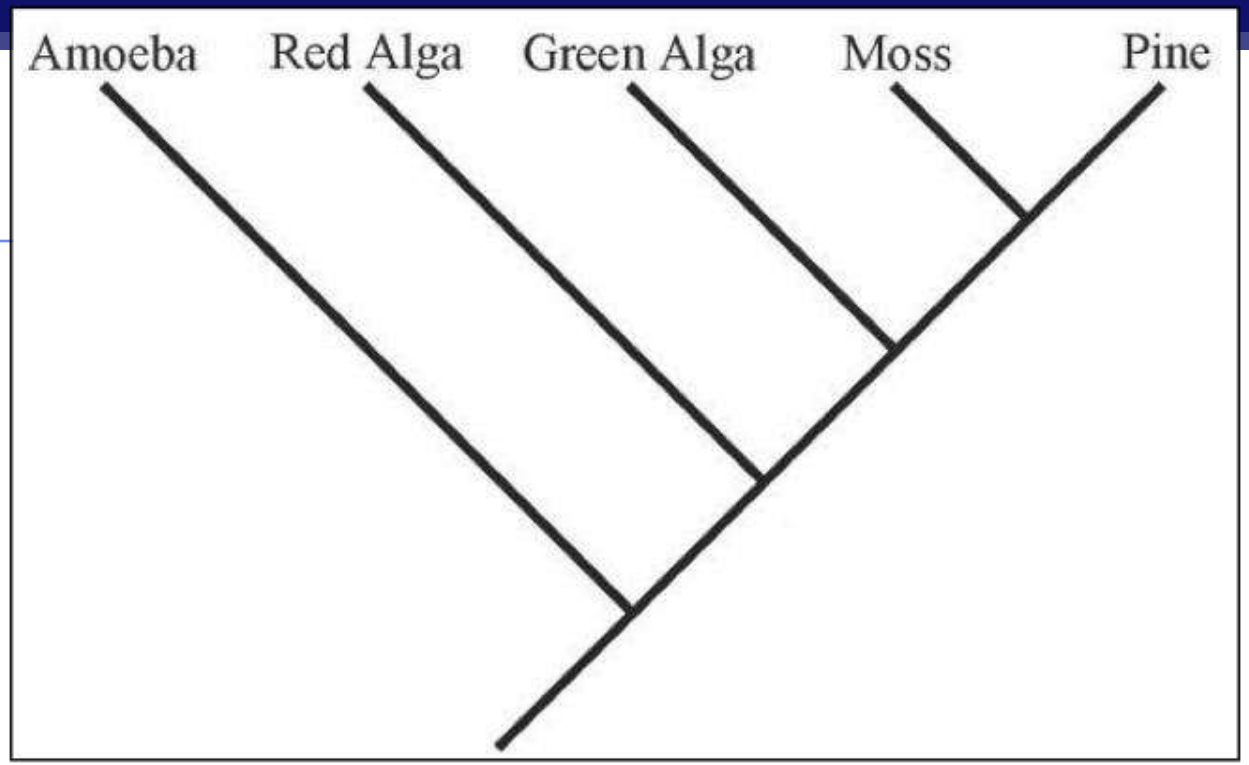

Study the following data regarding shared derived characteristics of various vertebrate animals. (X indicates that the animal possesses the trait.)

Animals

TRAITS	Kangaroo	Lamprey	Rhesus Monkey	Bullfrog	Human	Snapping Turtle	Tuna
Dorsal Nerve Cord Notochord	X	X	X	X	X	X	X
Paired Appendages Vertebral column	X		X	X	X	X	X
Paired legs	X		X	X	X	X	
Amnion (Amniotic sac)	X		X		X	X	
Mammary Glands	X		X		X		
Placenta			X		X		
Canine teeth short Foramen magnum fwd					X		
TOTALS of Xs-------->	5	1	6	3	7	4	2

1. Draw a Venn Diagram to represent how these animals are related. Indicate shared derived traits in each subset of the diagram.
2. Next, construct a rooted cladogram that reflects your hypothesis about the evolutionary relatedness. Indicate the shared derived traits at the appropriate branchpoints.
3. Draw a circle around the clade that includes all mammals.
4. Name a shared ancestral trait for the mammals.
5. Name a shared derived trait for the mammals.

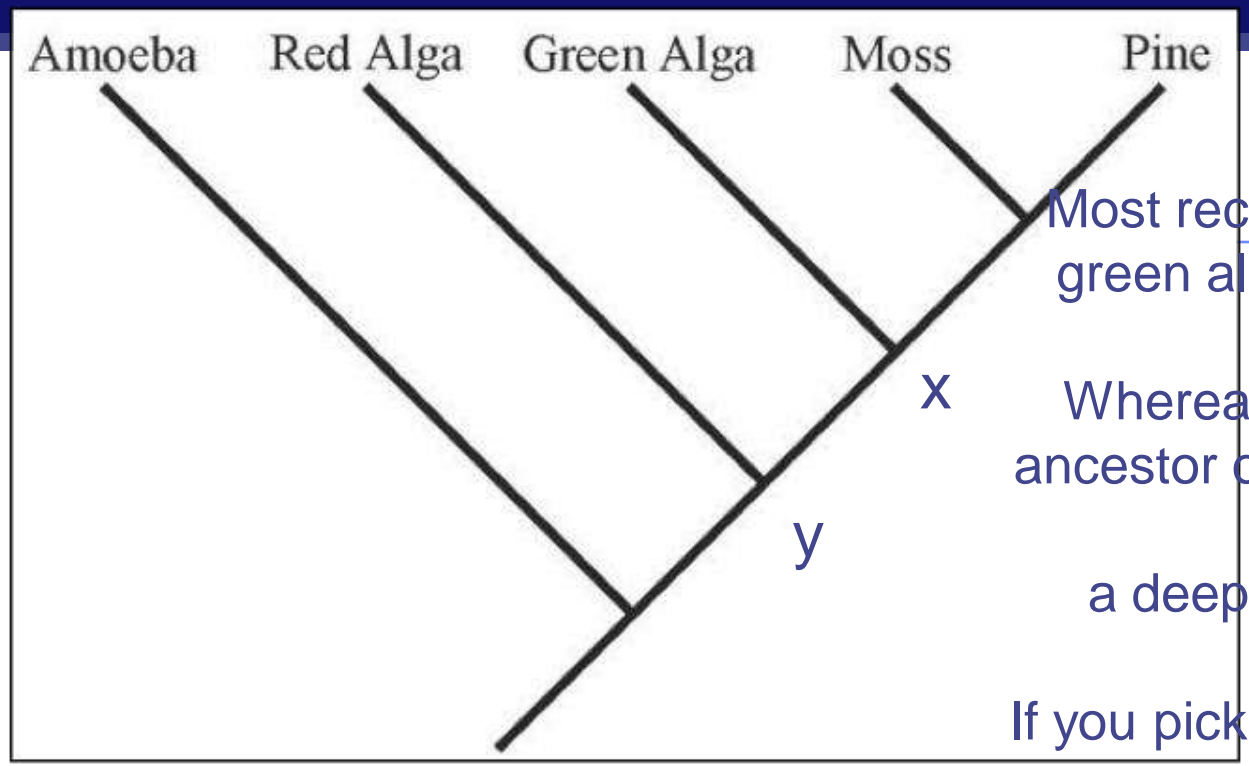

By reference to the tree above, which of the following is an accurate statement of relationships?

a) A green alga is more closely related to a red alga than to a moss

b) A green alga is more closely related to a moss than to a red alga

c) A green alga is equally related to a red alga and a moss

d) A green alga is related to a red alga, but is not related to a moss

Answer is B.
Most recent common ancestor of green alga and moss at node X.

Whereas, most recent common ancestor of green alga and red alga at node Y...
a deeper, more ancient node.

If you picked C, likely reading at tips and not nodes.

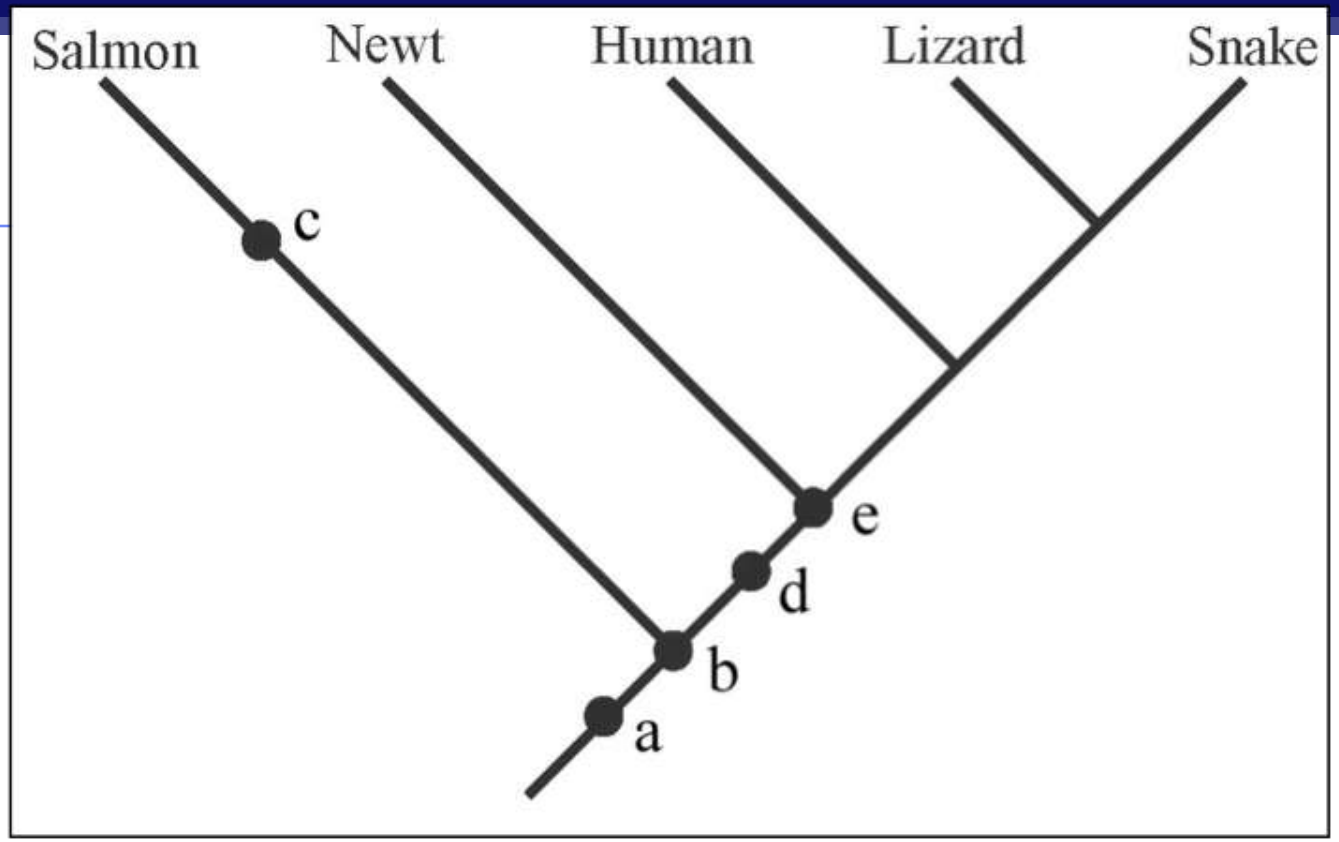

By reference to the tree above, which of the following is an accurate statement of relationships?

a) A green alga is more closely related to a red alga than to a moss

b) A green alga is more closely related to a moss than to a red alga

c) A green alga is equally related to a red alga and a moss

d) A green alga is related to a red alga, but is not related to a moss

If you were to add a *trout* to the phylogeny shown above, where would its lineage attach to the rest of the tree?

Cladogram

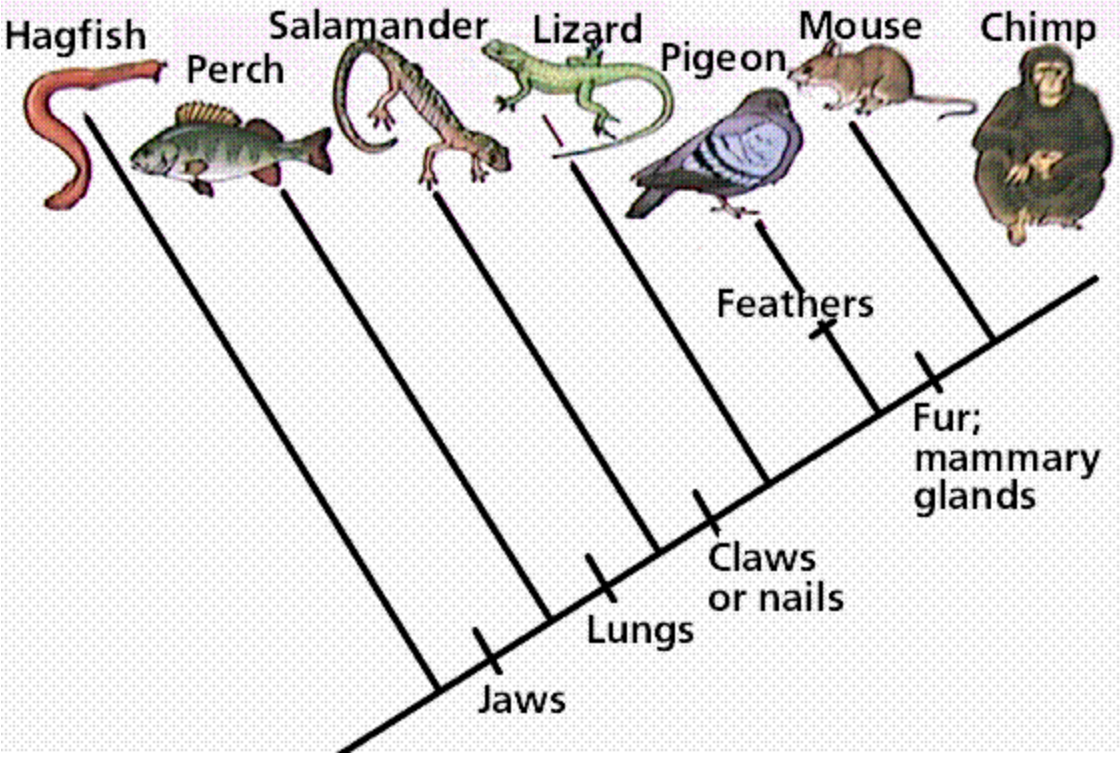

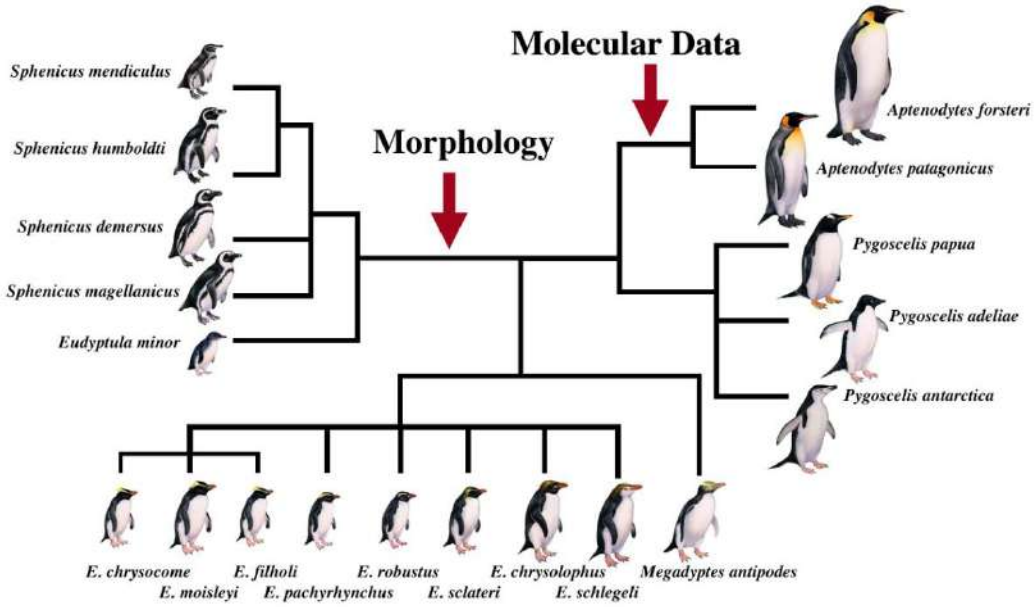

- *Which share a common ancestor?*
- *Which are more/less closely related?*

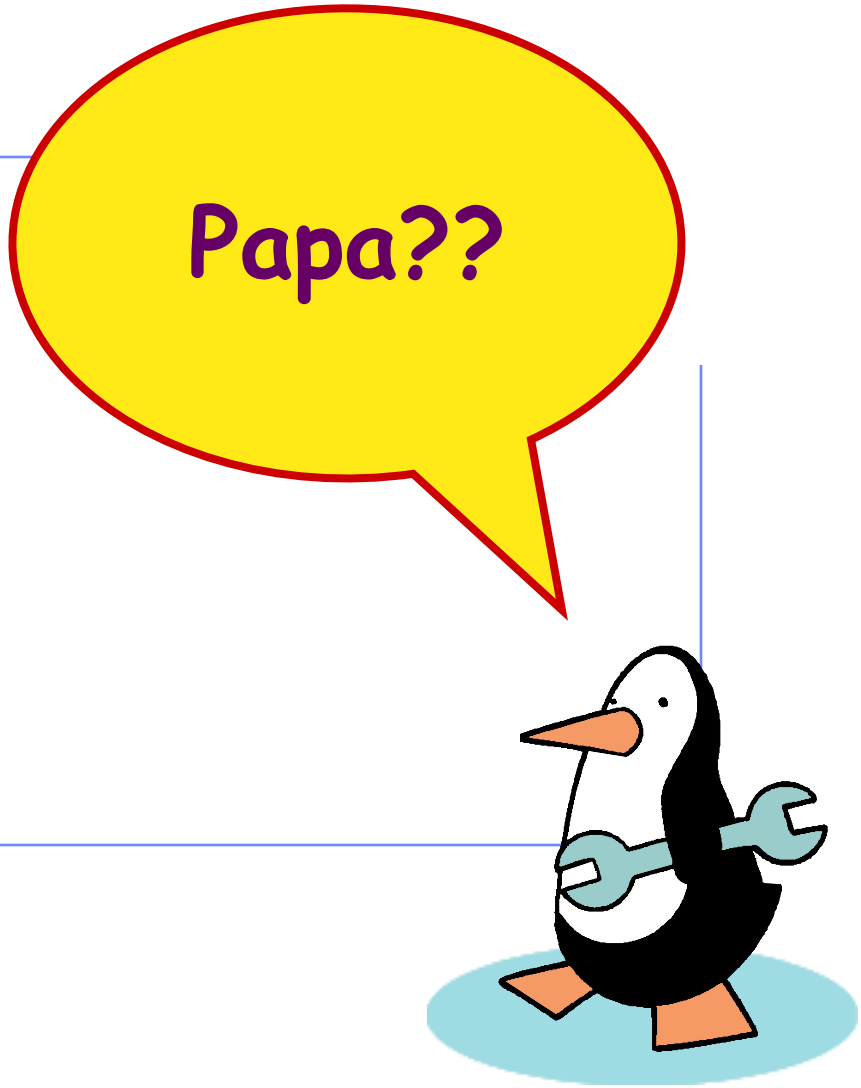

Molecular Data
Morphology
Sphenicus mendiculus
Sphenicus humboldti
Sphenicus demersus
Sphenicus magellanicus
Eudyptula minor
Aptenodytes forsteri
Aptenodytes patagonicus
Pygoscelis papua
Pygoscelis adeliae
Pygoscelis antarctica
E. chrysocome
E. filholi
E. robustus
E. chrysolophus
Megadyptes antipodes
E. moisleyi
E. pachyrhynchus
E. sclateri
E. schlegeli

Papa??