Name _____ Date _____

1.

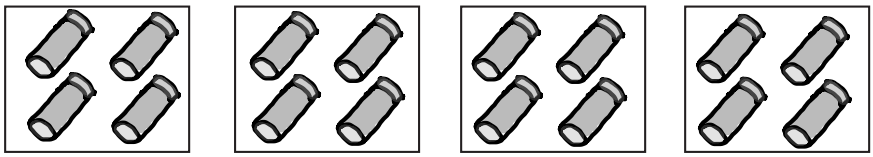

There are 16 glue sticks for the class. The teacher divides them into 4 equal groups. Draw the number of glue sticks in each group.

There are ___4___ glue sticks in each group.

16 ÷ ___4___ = ___4___

2.

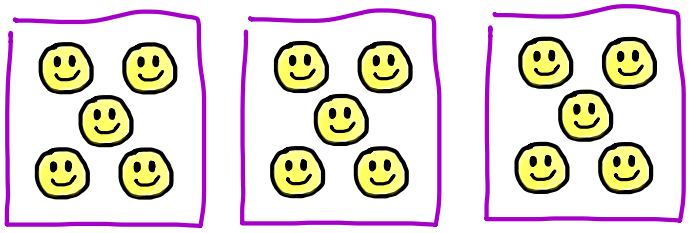

Draw a picture to show 15 ÷ 3. Then, fill in the blank to make a true division sentence.

15 ÷ 3 = ___5___

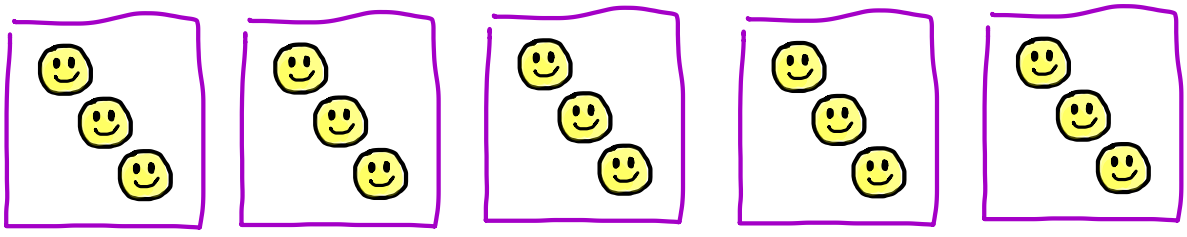

NOTE: students may draw the following. If they do, tell students their drawing is mathematically correct, but we were expecting 3 groups, not 5.

This work is derived from Eureka Math ™ and licensed by Great Minds. ©2015 Great Minds. eureka-math.org
G3-M3-TE-1.3.0-05.2015