3rd Grade- Study Guide #4

The United States

Southwest Region

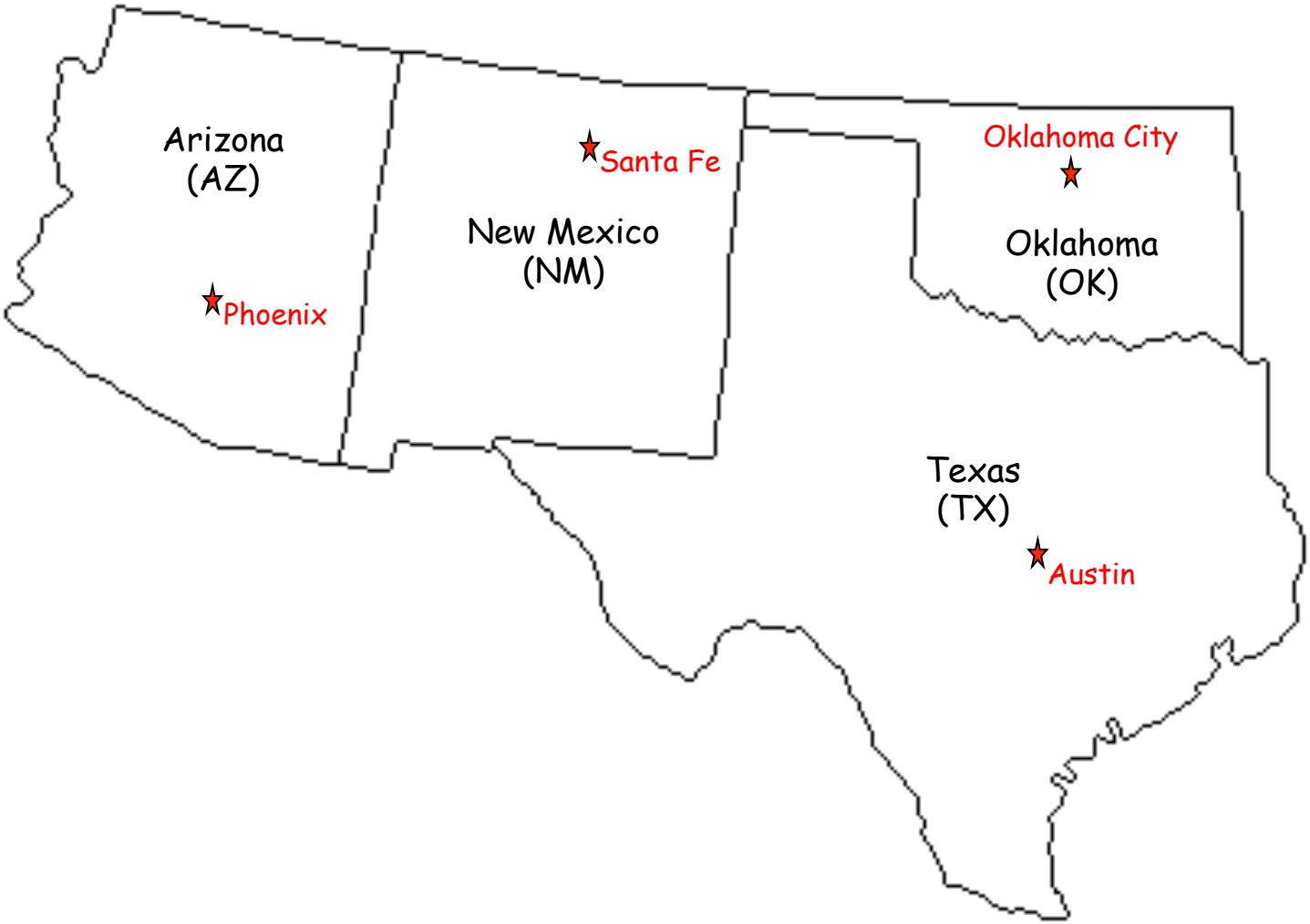

Page 1
(This test has 2 sides)

3rd Grade- Practice Test #4
The United States
Southwest Region

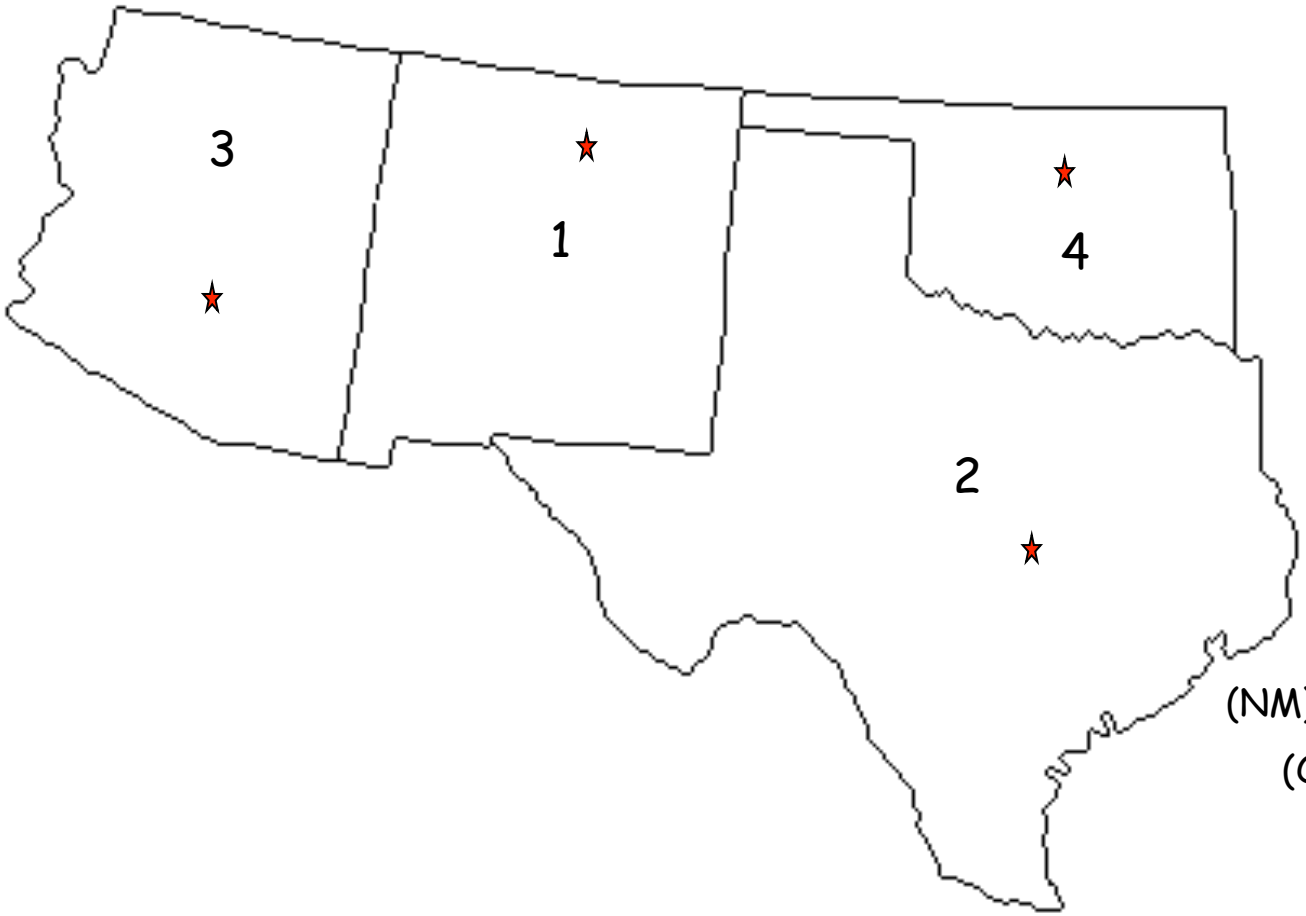

Directions:
Take a look at your map. Write the **number** of each state on the line that is after its name.

(AZ) Arizona _____

(NM) New Mexico _____

(OK) Oklahoma _____

(TX) Texas _____

3rd Grade- Practice Test #4
The United States
Southwest Region

States' Capitals

Directions:
Write the **state abbreviation** next to the correct capital.

Austin _____

Oklahoma City _____

Phoenix _____

Santa Fe _____

AZ (Arizona)

NM (New Mexico)

OK (Oklahoma)

TX (Texas)

Page 1
(This test has 2 sides)

3rd Grade- Practice Test #4
The United States
Southwest Region
(Answer Key)

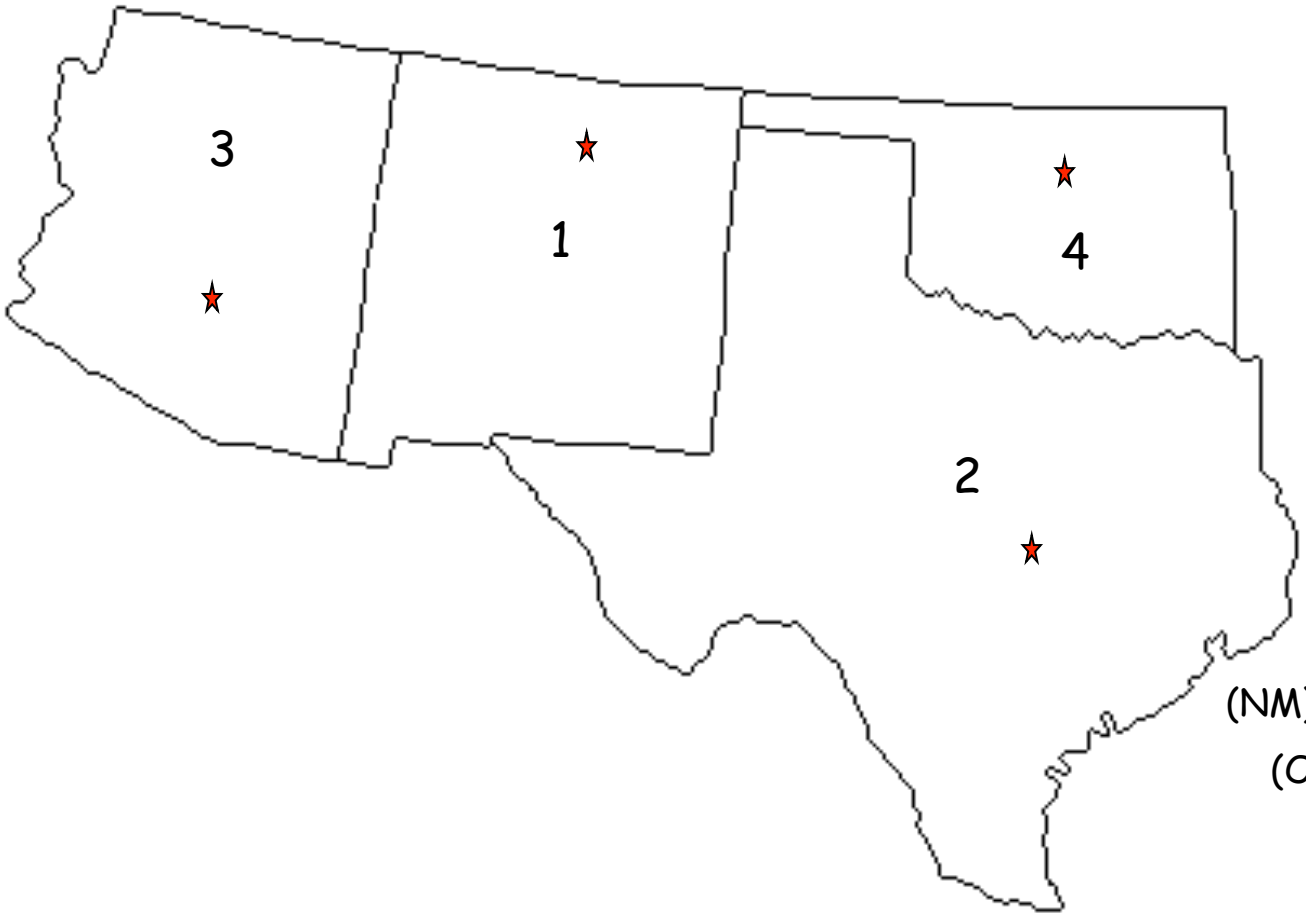

Directions:
Take a look at your map. Write the **number** of each state on the line that is after its name.

(AZ) Arizona 3
(NM) New Mexico 1
(OK) Oklahoma 4
(TX) Texas 2

3rd Grade- Practice Test #4

The United States

Southwest Region

(Answer Key)

States' Capitals

Directions:
Write the **state abbreviation** next to the correct capital.

Austin TX

Oklahoma City OK

Phoenix AZ

Santa Fe NM

AZ (Arizona)

NM (New Mexico)

OK (Oklahoma)

TX (Texas)